# Coimisiún na Scrúduithe Stáit
# State Examinations Commission

## JUNIOR CERTIFICATE EXAMINATION, 2004

## GEOGRAPHY – ORDINARY LEVEL

### SECTION 2

**MONDAY, 14 JUNE - AFTERNOON, 1.30 TO 3.30**

**SECTION 1** of this paper is in a separate folder, where spaces are provided for your answers.

**N.B. PLEASE REMEMBER TO RETURN YOUR FOLDER WITH YOUR ANSWER-BOOK.**

**SECTION 2 ( 90 MARKS)**

Answer **THREE** questions.

All questions carry equal marks.

## 1. USE OF RESOURCES

### A. WATER

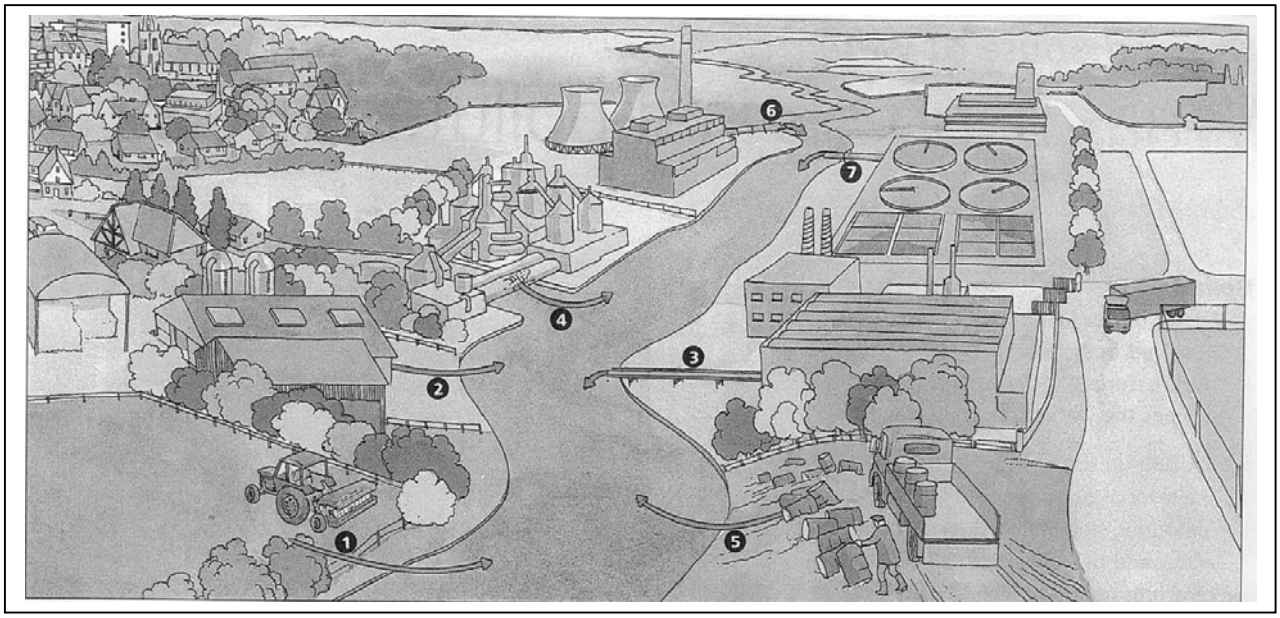


Look at the diagram above. It shows seven sources of river pollution.
Choose **THREE** of these. For each of the ones you have chosen:

- say what is causing the pollution
- describe how it is a problem. (9)

### B. FARMING

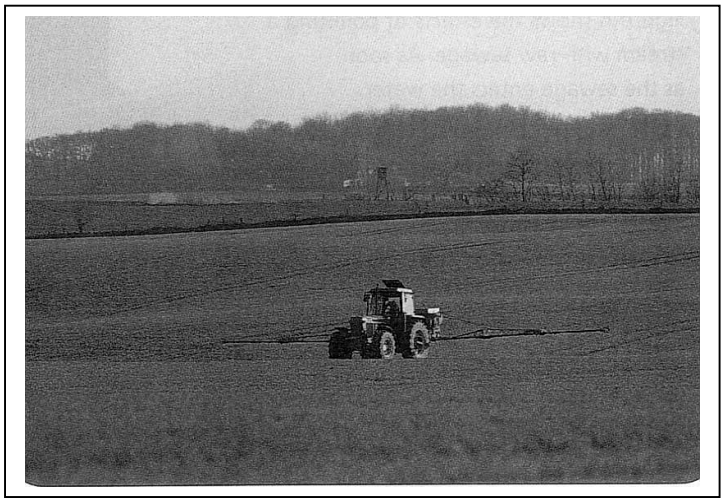

The photograph shows a farmer spraying barley.

Describe the farm as a system, referring to **TWO** inputs, **TWO** processes (apart from the spraying shown) and **ONE** output. (10)

### C. FISHING

**(i)** Over fishing has caused a shortage of fish in many sea areas.
Explain **TWO** ways more modern fishing boats and equipment have led to over fishing. (6)

**(ii)** Describe **ONE** effect of over fishing in the seas around Ireland. (3)

**(iii)** Explain what is meant by a **renewable resource.** (2)

## 2. SHAPING THE EARTH'S SURFACE

**A.** Choose **EITHER** Glaciation **OR** the Sea and then answer the following questions:

**(i)**
- Draw a diagram of **ONE** landform formed by erosion. (2)
- Name the landform and explain how it is formed. (6)

**(ii)**
- Draw a diagram of **ONE** landform formed by erosion. (2)
- Name the feature and explain how it is formed. (6)

**B.** **(i)** Name **ONE** place in the world where earthquakes happen often. (2)
**(ii)** Describe **TWO** results of an earthquake hitting a large city. (6)

**C.**

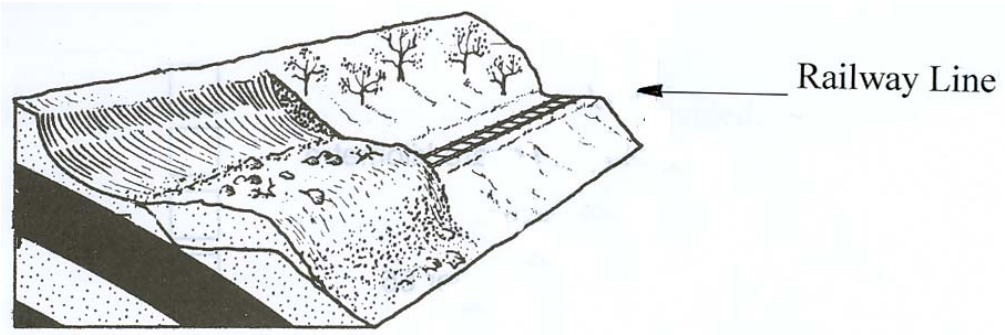


Referring to the diagram above, explain how landslides can happen. (6)

## 3. ORDNANCE SURVEY MAP

**A.** Look at the Ordnance Survey map and legend (key) provided.

Draw a sketch map of the area shown on the **map**.

Mark on the sketch map and identify:

- The Built up Area of Ballina
- The River Moy
- The National Primary and Secondary Routes
- TWO Historical Sites
- The Railway Line (10)

**B.** Look again at the Ordnance Survey map.
'Ballina is a very old town. It has developed at this location for a number of reasons.'

**(i)** Give **TWO** reasons why Ballina originally developed at this location. (6)

**(ii)** What is the distance, in Kilometres, along the N59 from the Tourist Information Centre (**G** 250 190) to the junction with the R297 (**G** 282 220)? (4)

**C.** You have been asked to design a Tourist Guide for the Ballina area shown on the Ordnance Survey map.
Describe **THREE** attractions that might be of use to tourists and **give a Grid reference for each one.** (10)

## 4. AERIAL PHOTOGRAPH OF BALLINA

Study the Aerial Photograph of Ballina supplied with this paper.

{**HINT**: Remember it is an Oblique Photograph therefore you should use the correct terms – i.e. Left Background, Right Foreground}

**A.** Traffic flow is a problem in many Irish towns like Ballina.

**(i)** State **TWO** reasons why traffic jams happen in Ballina. (6)

**(ii)** Imagine that you work for Ballina Urban Council's traffic department. Explain **TWO** measures you would use to reduce traffic jams in Ballina. (6)

**B.** **(i)** List **TWO** land uses in the area on the photograph. (4)

**(ii)** Colour is an advantage when studying Aerial Photographs in geography.
Explain **ONE** way which the use of colour helps you understand Land Use on this Photograph. (4)

**C.** Ballina Urban Council have asked you to build a Leisure Centre and Swimming pool.

**(i)** Choose a suitable location on the photograph. (2)

**(ii)** Explain **TWO** reasons why you chose this site. (6)

**(iii)** Suggest **ONE** disadvantage of this site. (2)

## 5. GEOGRAPHICAL MIX

**Answer ANY THREE of the questions: A, B, C, D.**

(NOTE: This question continues on to the next page)

### A. AID TO DEVELOPING COUNTRIES

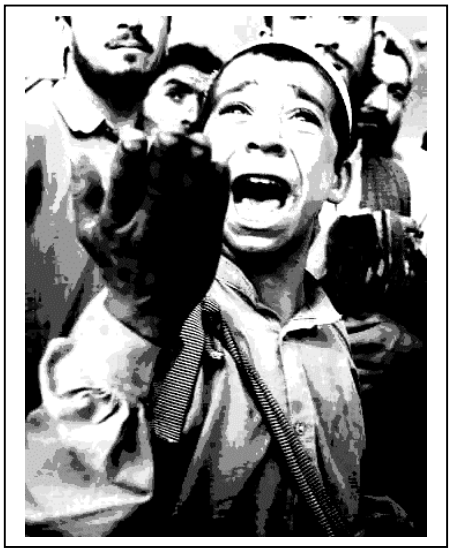

'The boy in this photo lives in a Less Developed Country. War and famine are big problems in his country. There are no schools and the hospitals cannot cope because of the war. Disease is a problem in the capital city because sewer pipes have been blown up'

Describe **TWO** types of AID that may be given to his country. (10)

### B. CLIMATE STUDIES

**BOREAL CLIMATE** OR **TUNDRA CLIMATE**

Choose **ONE** of these climate types that you have studied.

**(i)** Briefly describe the temperature and precipitation (rainfall etc.) (6)

**(ii)** Describe **ONE** way in which this climate has influenced how people earn a living. (4)

## 5. GEOGRAPHICAL MIX (continued from previous page)

### C. SHANTY TOWNS

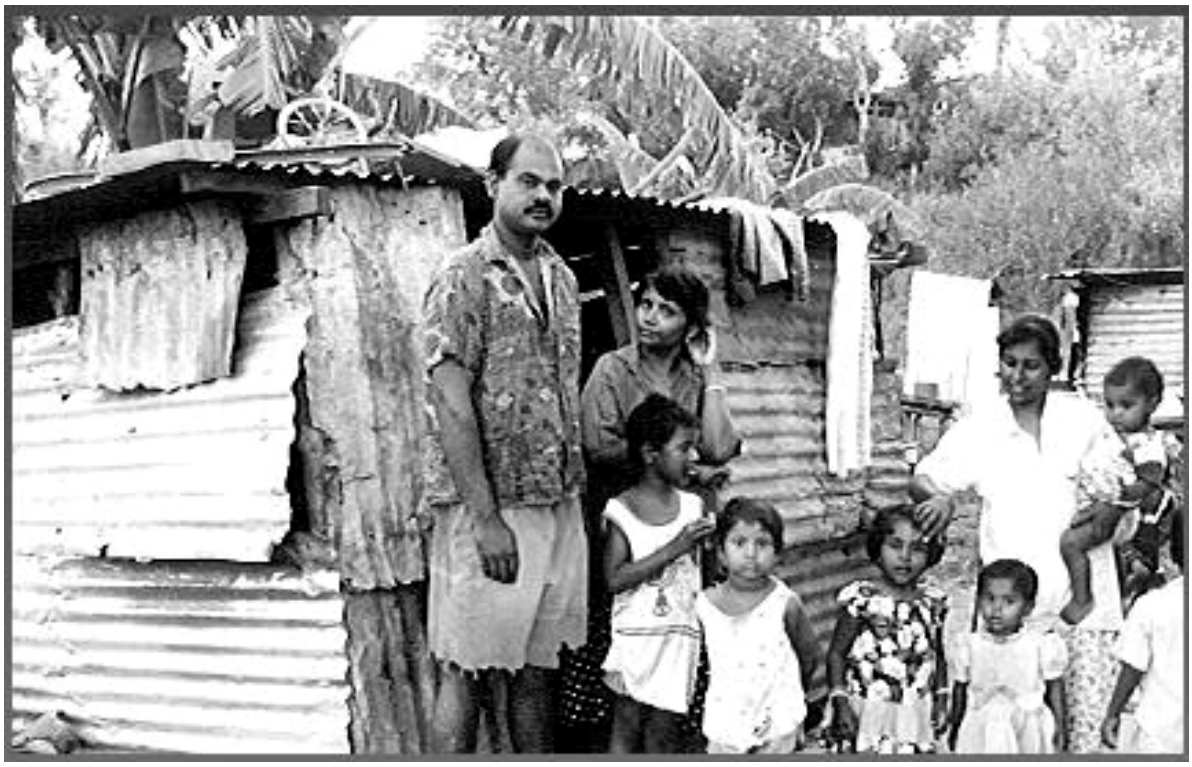

Look at the photograph above and then answer these questions.

**(i)** Name **ONE** city you have studied which has Shanty Towns.

**(ii)** Name and describe **THREE** problems for people living in Shanty Towns. (10)

### D. FACTORY LOCATION

Many new factories are built at the edge of towns and cities.

**(i)** Name **ONE** such factory you have studied.

**(ii)** Explain **THREE** reasons why such factories are built at the edge of towns and cities. (10)

Blank Page