WARNING

You must return this paper with your answerbook, otherwise marks will be lost.

Write your Examination Number here

Coimisiún na Scrúduithe Stáit
State Examinations Commission

JUNIOR CERTIFICATE EXAMINATION, 2003

GEOGRAPHY – ORDINARY LEVEL

SECTION 1 - FOLDER

MONDAY, 9 JUNE - AFTERNOON, 1.30 to 3.30

N.B. SECTION 2 OF THIS PAPER IS SUPPLIED SEPARATELY.

SECTION 1 (60 MARKS)
ALL questions to be answered.
You have an either/or choice **WITHIN 4 questions**.
Be sure to return this folder with your answerbook.
Otherwise, marks will be lost.

1.

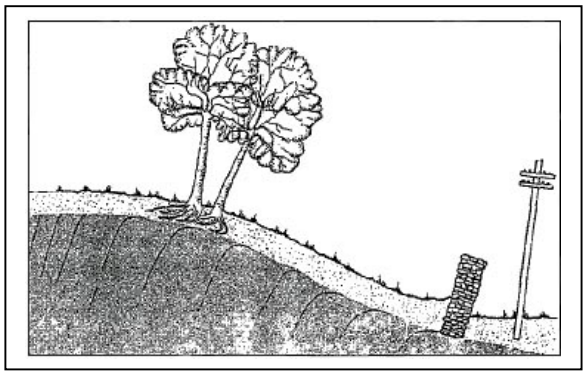

Earth Movements

Which one of the following is shown in the picture?

An earthquake ☐

An avalanche ☐

A volcano ☐

Soil creep ☐

[tick ✓ the correct box]

2.

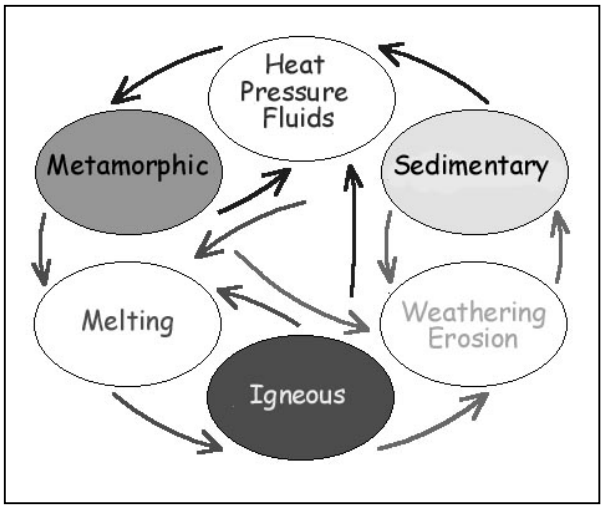

Rocks

An example of an **igneous** rock is:

Marble ☐

Granite ☐

Limestone ☐

Sandstone ☐

[tick ✓ the correct box]

3. **Measuring the Weather**

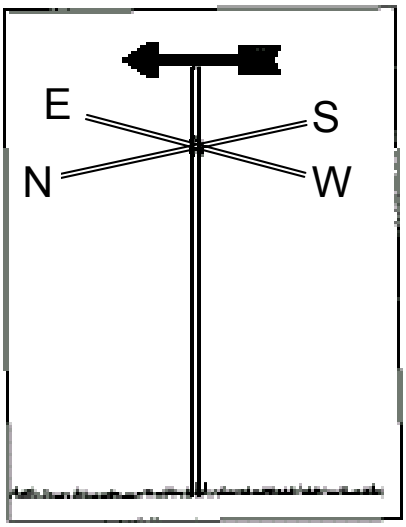

The instrument shown in the diagram is a:

Wind vane ☐

Thermometer ☐

Barometer ☐

Rain gauge ☐

[tick ✓ the correct box]

4. **Weathering**

Chemical Weathering happens when:

The sea erodes a cliff ☐

Carbonic acid in rainwater leads to the break-up of rocks ☐

Frost action leads to the break up of rocks on mountains ☐

Plants and animals burrow into the earth ☐

[tick ✓ the correct box]

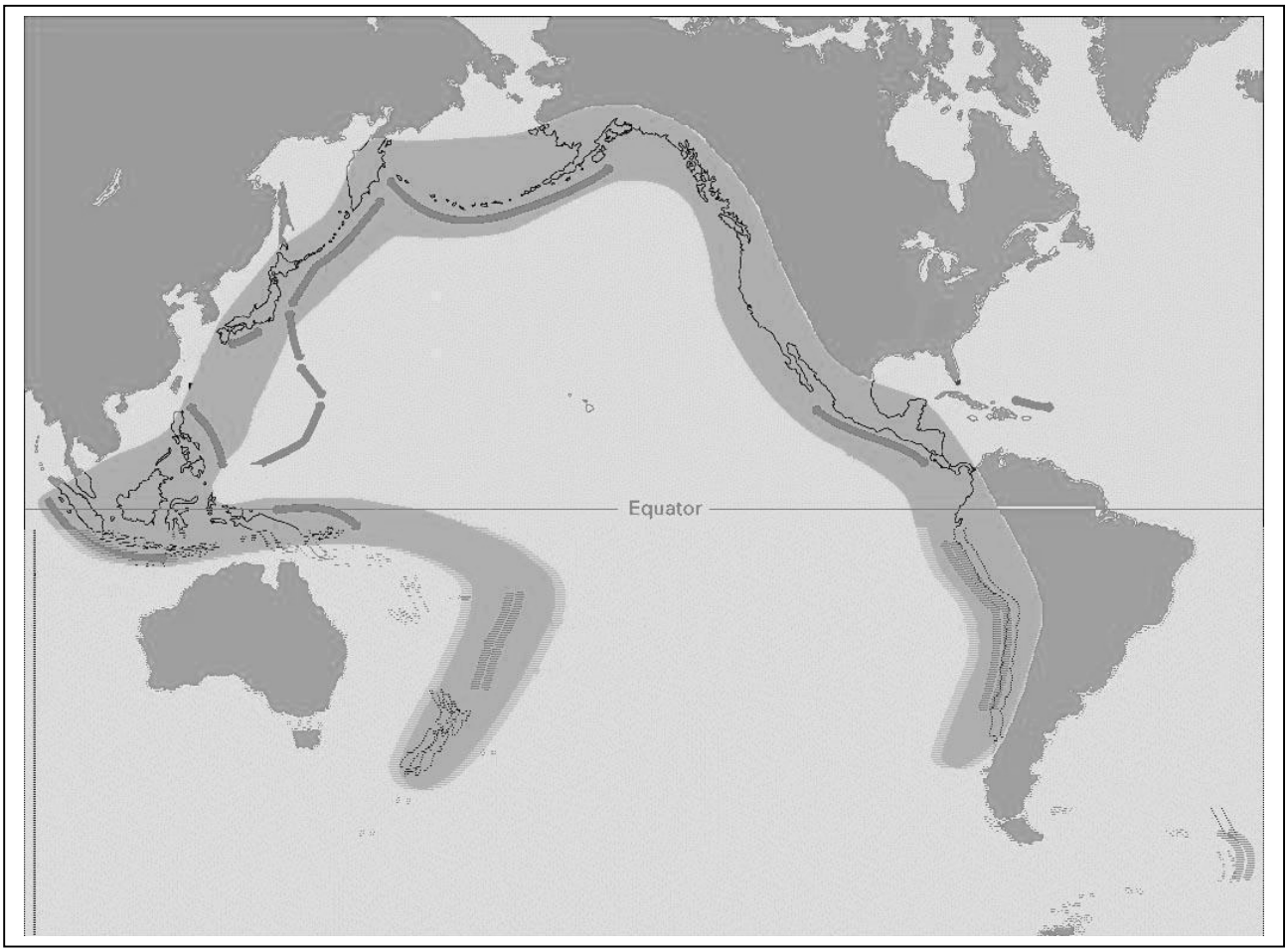

5. **<u>The Earth's Crust</u>**

The pink shaded area on the map above shows:

Desert areas ☐

A zone of flooding ☐

The Pacific Ring of Fire ☐

Tropical rainforests ☐

[tick ✓ the correct box]

6. Answer **EITHER 6a OR 6b**

6a.

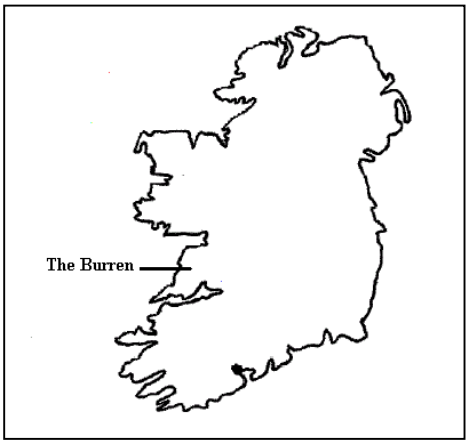

Location Geography

The Burren is located in which **county**?

Cork ☐

Donegal ☐

Kerry ☐

Clare ☐

[tick ✓ the correct box]

OR

6b.

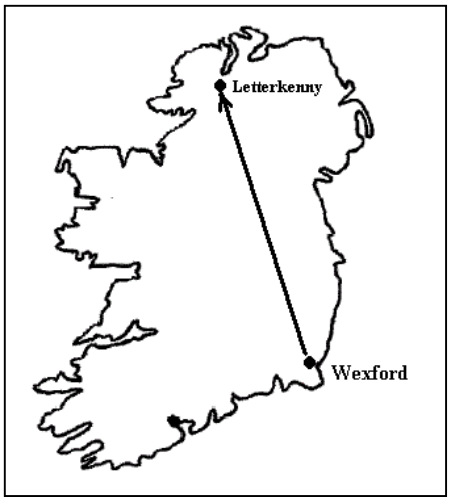

Direction

Look at the map supplied. If you were travelling from Wexford to Letterkenny, you would be going from:

North West to South East ☐

South West to North East ☐

South East to North West ☐

South West to North West ☐

[tick ✓ the correct box]

7.

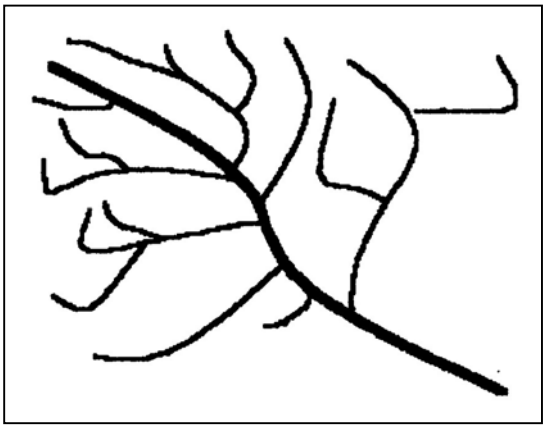

Rivers

Small rivers which join bigger ones as shown in this diagram are called:

Deltas ☐

Meanders ☐

Lakes ☐

Tributaries ☐

[tick ✓ the correct box]

8.

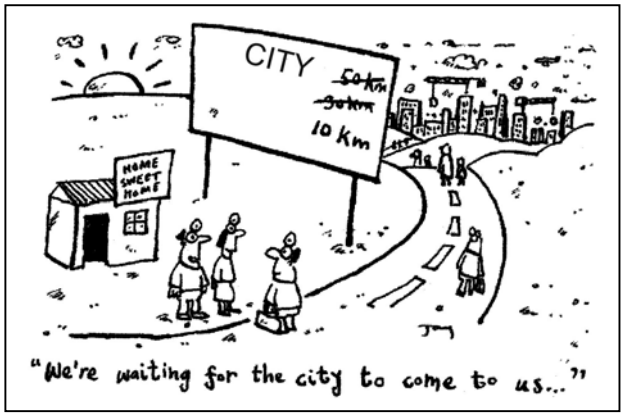

Cities

Look carefully at this cartoon.

The message in it is about:

Industry ☐

Crime ☐

Urban Sprawl ☐

Tourism ☐

[tick ✓ the correct box]

9. Answer **EITHER 9a OR 9b**

9a.

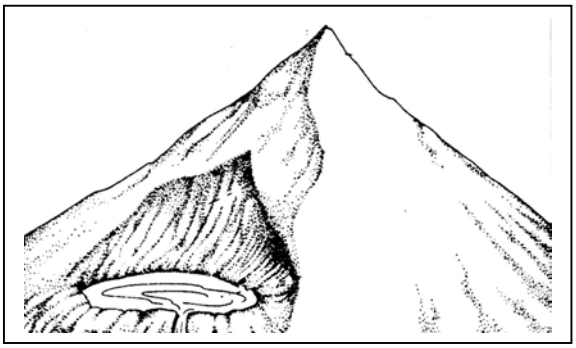

Glaciation

Look at the diagram. A hollow like this on the side of a mountain (often with a lake in it), formed by erosion by ice is called:

A drumlin ☐

An erratic ☐

Moraine ☐

A cirque (or corrie) ☐

[tick ✓ the correct box]

OR

9b.

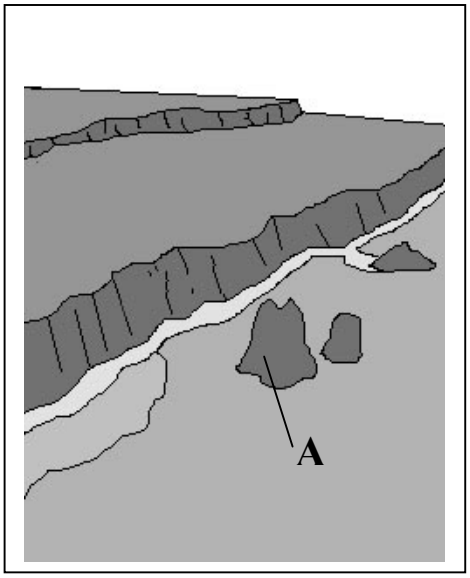

Coasts

The feature marked A on the diagram, formed by the sea eroding, is called a:

Sand spit ☐

Cliff ☐

Sea stack ☐

Beach ☐

[tick ✓ the correct box]

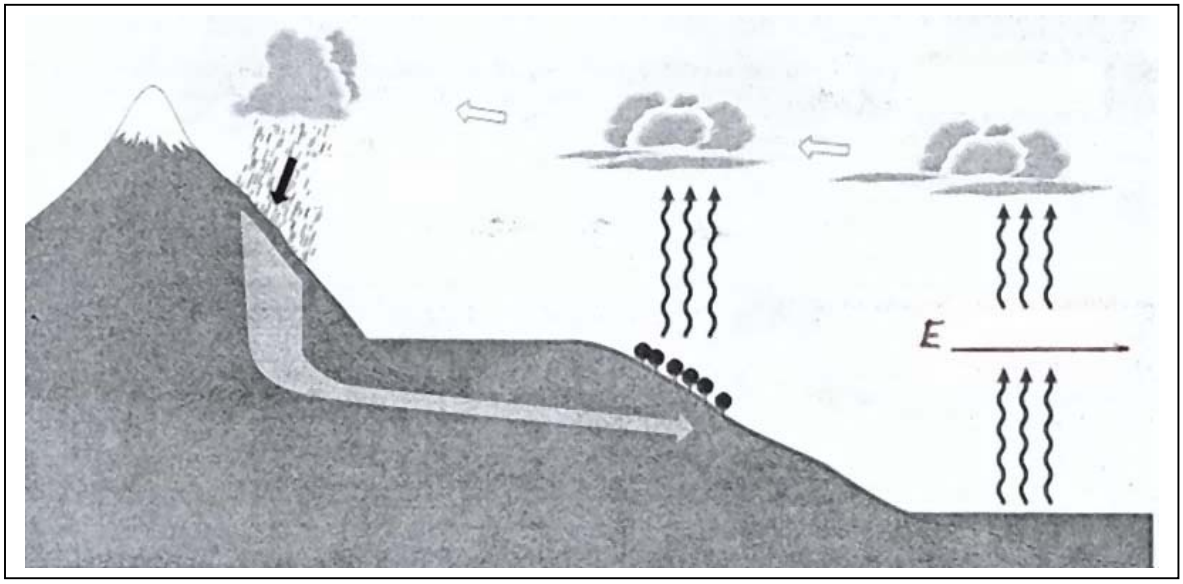

10. **<u>The Water Cycle</u>**

Study this diagram of the Water Cycle. The missing word E……..……. is:

Erosion ☐

Evaporation ☐

Equinox ☐

Equator ☐

[tick ✓ the correct box]

11. **<u>Settlement</u>**

A ruined castle in a town indicates that one of the following functions was important in the past:

Industry ☐

Religious ☐

Market ☐

Defence ☐

[tick ✓ the correct box]

12. Answer **EITHER 12a OR 12b**

12a. **Economic Activities**

An example of a **Footloose Industry** is:

A computer factory ☐

A steel factory ☐

A coal mine ☐

An oil rig ☐

[tick ✓ the correct box]

OR

12b.

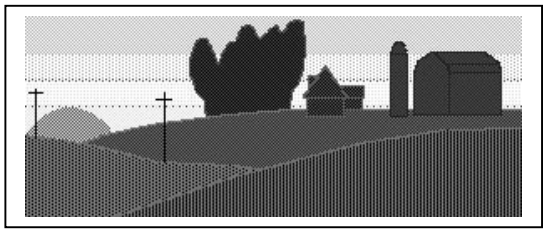

Economic Activities

Farming, as shown in the picture, is an example of:

A primary economic activity ☐

A secondary economic activity ☐

A tertiary economic activity ☐

[tick ✓ the correct box]

13. **Ordnance Survey**

Look at the Ordnance Survey map and legend (key) provided.

Identify the feature located at **S** 665 754.

Deciduous forest ☐

Mountains / upland ☐

Lake ☐

River Barrow ☐

[tick ✓ the correct box]

14. Answer **EITHER 14a OR 14b**

14a. <u>Farming</u>

Which one of these is an example of an **output** from a **farm**?

Milk ☐

Ploughing ☐

Labour ☐

Tractor ☐

[tick ✓ the correct box]

OR

14b. <u>New land</u>

In the Netherlands, land which has been reclaimed from the sea is called:

Humus ☐

Polder ☐

Migration ☐

Shanty towns ☐

[tick ✓ the correct box]

15. **Aid to the South**

Which of the following is an example of a Non-Governmental Organisation (N.G.O.)?

The United Nations ☐

Concern ☐

The Brazilian Government ☐

The European Union ☐

[tick ✓ the correct box]

16. **Natural Resources**

Which one of the following is a **non renewable energy source**?

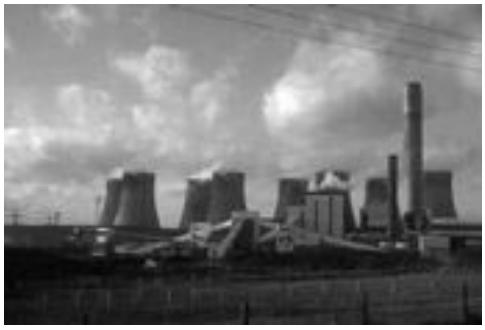

A coal powered electricity station ☐

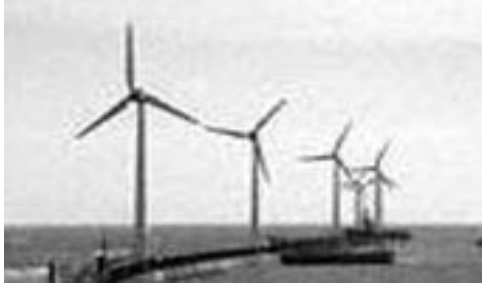

Wind Power ☐

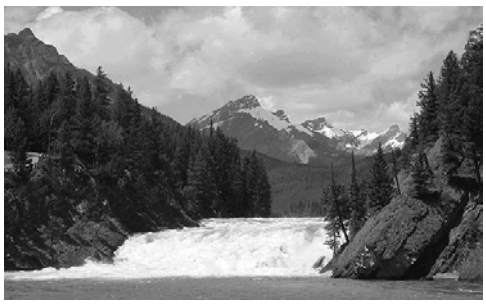

Running Water (Hydro electric power) ☐

[tick ✓ the correct box]

17. Weather Forecasting

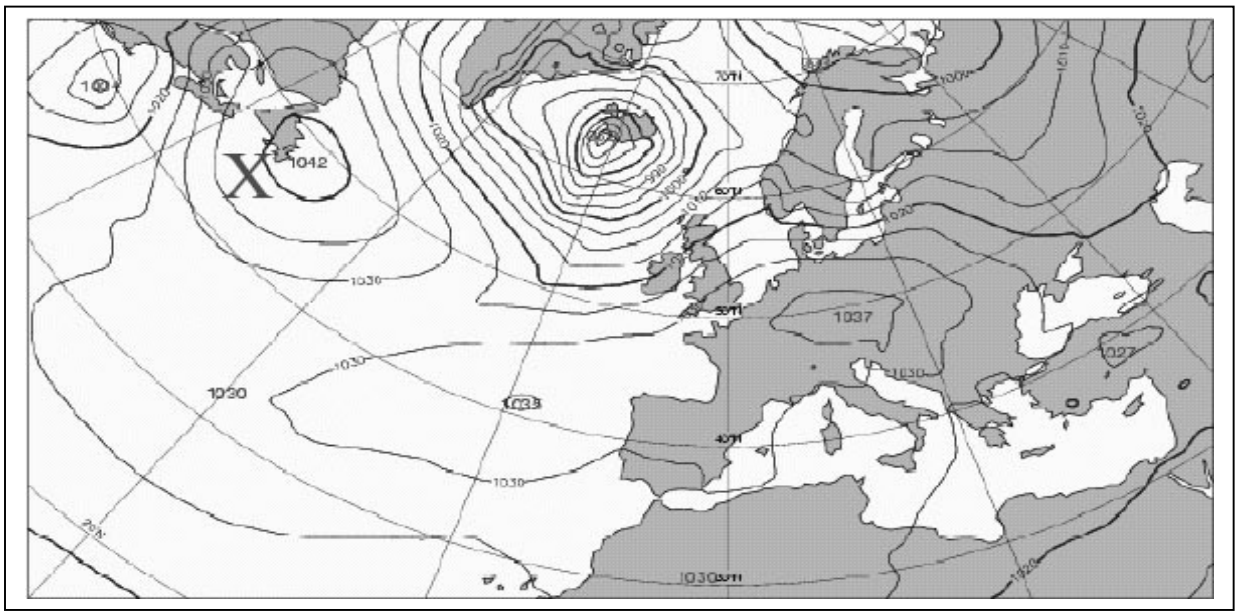

This picture shows a weather chart. **X** is an area of:

High pressure ☐

Warm front ☐

Low Pressure ☐

Cold front ☐

[tick ✓ the correct box]

18. Communications

Look at the Ordnance Survey map and legend (key) provided.

Which of the following is located at **S** 724 730?

Regional road ☐

National Primary road ☐

National Secondary road ☐

Railway line ☐

[tick ✓ the correct box]

19. **Waste Disposal**

Composition of household waste sent to landfill in Ireland in 1998:

Paper	19.5%
Glass	5.5%
Plastic	11.9%
Metals	3.5%
Textiles	2.9%
Organics	32.9%
Other	23.8%

Study the above table and show which one of the following is correct:

The amount of paper was highest ☐

The amount of glass was higher than paper. ☐

The amount of plastic was higher than textiles. ☐

The amount of textiles was higher than organics. ☐

[tick ✓ the correct box]

20. **Statistical diagrams – Women at Work**

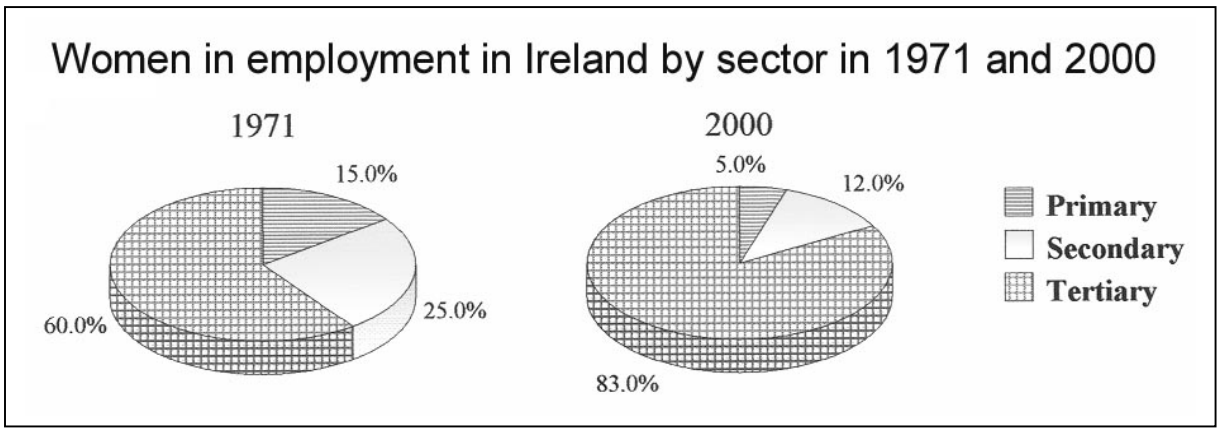

Look at the statistical diagrams above. In the **three** parts of the question write, in the spaces provided, the correct answers.

In 1971 the percentage of women employed in **Primary** was _____%.

In 2000 the percentage of women employed in **Secondary** was _____%.

The sector which had an increase of 23% between 1971 and 2000 was _____.

Blank Page

Blank Page

Blank Page