WARNING

You must return this paper with your answerbook, otherwise marks will be lost.

Write your Examination Number here

AN ROINN OIDEACHAIS AGUS EOLAÍOCHTA

JUNIOR CERTIFICATE EXAMINATION, 2001

GEOGRAPHY – ORDINARY LEVEL

SECTION 1 - FOLDER

MONDAY, 11 JUNE - AFTERNOON, 1.30 to 3.30

N.B. SECTION 2 OF THIS PAPER IS SUPPLIED SEPARATELY.

SECTION 1 (60 MARKS)
ALL questions to be answered.
You have an either/or choice **WITHIN** 4 questions.
Be sure to return this folder with your answerbook.
Otherwise, marks will be lost.

1. **Rocks**

An example of an igneous rock in this list is:

Granite ☐

Limestone ☐

Sandstone ☐

Coal ☐

[tick ✓ the correct box]

2.

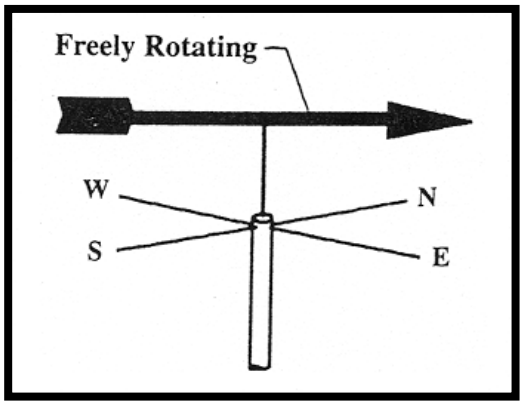

Measuring the Weather

The instrument shown in the diagram above is a:

Sunshine recorder ☐

Anemometer ☐

Thermometer ☐

Wind Vane ☐

[tick ✓ the correct box]

3. **Ocean Currents**

Choose the **cold** ocean current from this list of currents which flow in the North Atlantic:

Gulf Stream ☐

North Equatorial ☐

Labrador ☐

North Atlantic Drift ☐

[tick ✓ the correct box]

4. Answer **EITHER 4a OR 4b**

4a. Soil

Leaching in soil means:

Evaporating upwards of minerals ☐

Washing down of minerals by water ☐

The adding of minerals to the soil ☐

Bacteria breaking down dead vegetation ☐

[tick ✓ the correct box]

OR

4b.

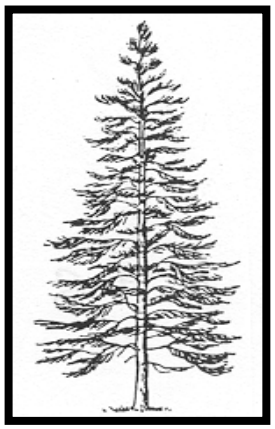

Natural Vegetation

Trees like the one in the diagram are found in:

Equatorial forests ☐

Savanna lands ☐

Temperate Deciduous forests ☐

Northern (Boreal) coniferous forests ☐

[tick ✓ the correct box]

5.

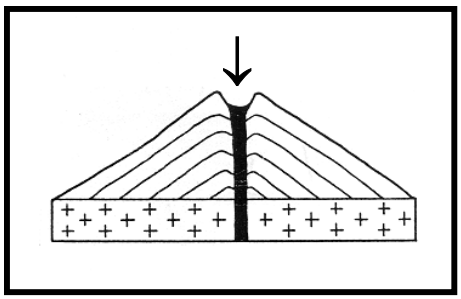

Volcano

The **hollow** in the top of a volcano as shown in the diagram is called a:

Crater ☐

Basalt ☐

Vent ☐

Lava flow ☐

[tick ✓ the correct box]

6. **Water**

Irrigation means:

Bringing water to dry land ☐

Draining water from wet land ☐

Protecting coastlines ☐

Using rivers for transport ☐

[tick ✓ the correct box]

7. **Air Pollution**

Acid rain is mainly caused by:

Rain water mixing with oxygen ☐

Farmers using fertiliser ☐

Growing too many trees ☐

Burning fossil fuels ☐

[tick ✓ the correct box]

8. Answer **EITHER 8a OR 8b**

8a.

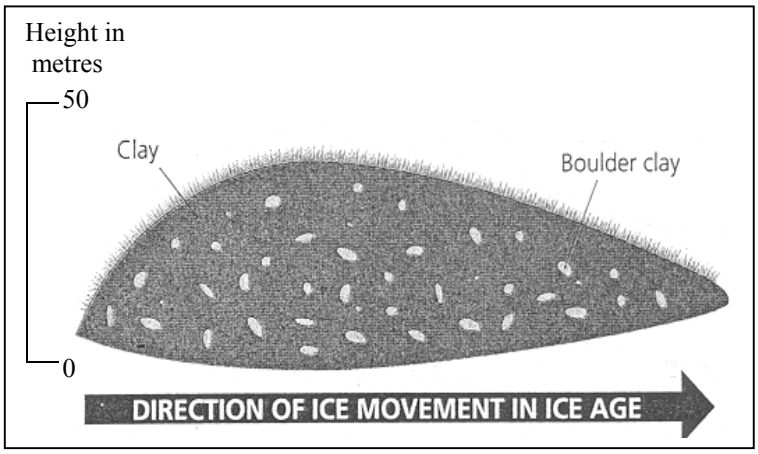

<u>Glacial deposition</u>

The feature in the diagram, formed by Glacial deposition is a:

Drumlin ☐

Delta ☐

Esker ☐

Flood plain ☐

[tick ✓ the correct box]

OR

8b.

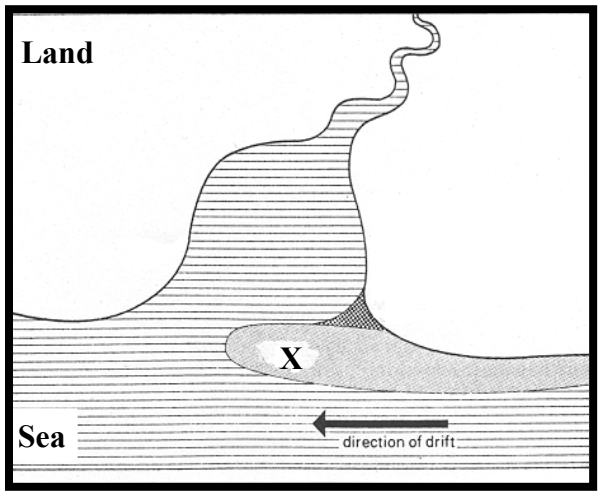

<u>Coastal deposition</u>

The feature marked '**X**' in the diagram, formed by coastal deposition is a:

Meander ☐

Spit ☐

Alluvium ☐

Cliff ☐

[tick ✓ the correct box]

9.

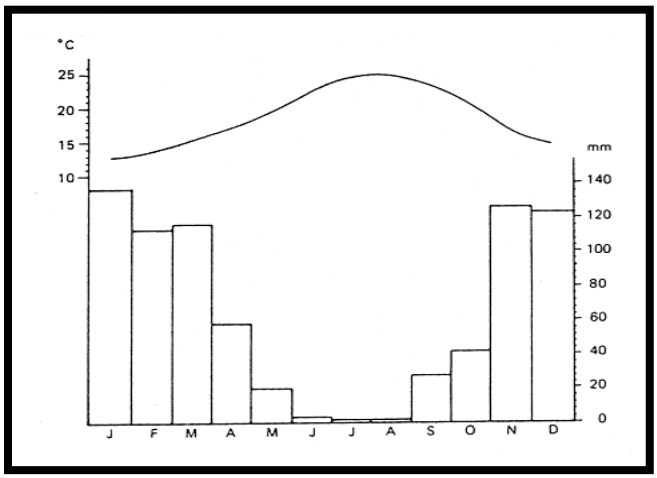

Answer **EITHER 9a OR 9b**

Look at the **Temperature and Rainfall graph**

9a. <u>Statistics</u>

Which one of the following describes the climate of the place shown on the graph:

Hot summers, rain all year round ☐

Hot summers, rain only in spring ☐

Hot summers, most rain in the summer ☐

Hot summers, most rain in winter ☐

[tick ✓ the correct box]

OR

9b. <u>Type of climate</u>

The type of climate shown by the above graph is:

Mediterranean ☐

Savanna ☐

Desert ☐

Tundra ☐

[tick ✓ the correct box]

10. **Economic activities**

One of these is a **Tertiary (Service)** economic activity:

Mining ☐

Fishing ☐

Teaching ☐

Making computers ☐

[tick ✓ the correct box]

11. **Photograph** Study the photograph provided.

The use of farmland in the background of the aerial photograph is best described as:

Arable farming only ☐

Mixed farming ☐

Pastoral farming only ☐

Forestry ☐

[tick ✓ the correct box]

12.

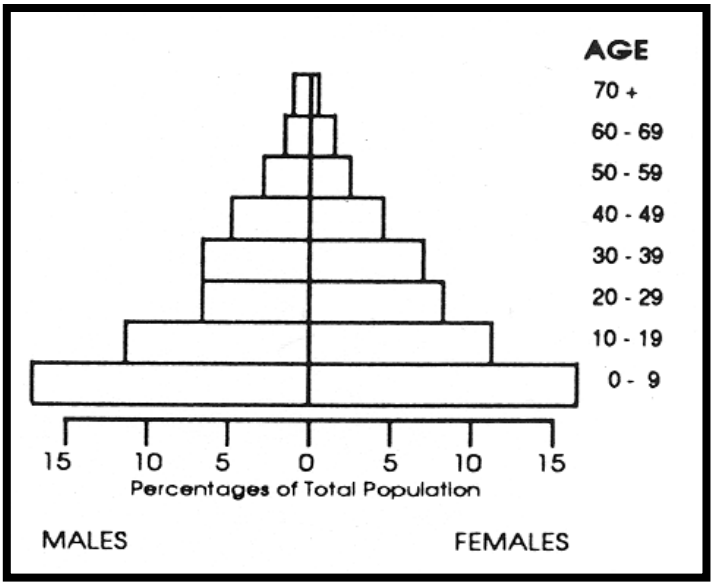

Population

Look at the age-sex pyramid:

This pyramid shows the population of a

DEVELOPED COUNTRY or **DEVELOPING COUNTRY**

[circle the correct answer]

13. City land values

In large cities like Dublin, London and New York land is more expensive:

At industrial estates ☐

At the edge of the city ☐

At the city centre ☐

At parks ☐

[tick ✓ the correct box]

14. **<u>Pie Chart</u>**

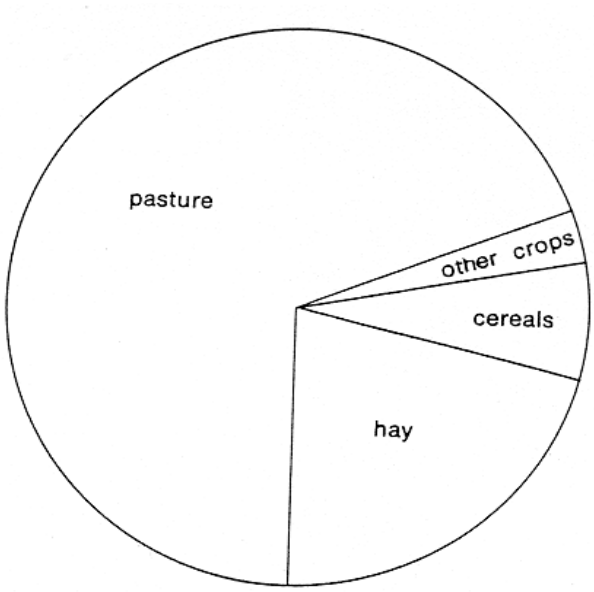

Look at the pie chart of the use of farmland in Ireland:
20% (one fifth) of the land is used for:

Pasture ☐

Hay ☐

Cereals ☐

Other crops ☐

[tick ✓ the correct box]

15. **<u>Trade and Aid</u>**

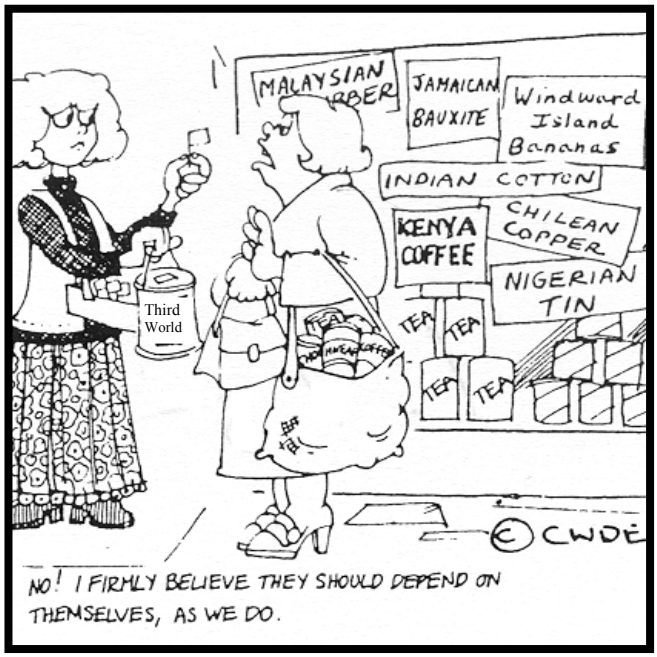

Look at the cartoon. Which of these statements is fully correct, **according to the advertisements in the shop window**?

Malaysian tea and cotton from India ☐

Nigerian tin and Chilean copper ☐

Jamaican bananas and Indian cotton ☐

Chilean coffee and Jamaican bauxite ☐

[tick ✓ the correct box]

16. **<u>Trade and Aid</u>**

Look again at the cartoon above.

The message of this cartoon is:

Europe does not import food. ☐

We import tin from Kenya ☐

Countries depend on each other ☐

Aid should only be for emergencies ☐

[tick ✓ the correct box]

17.

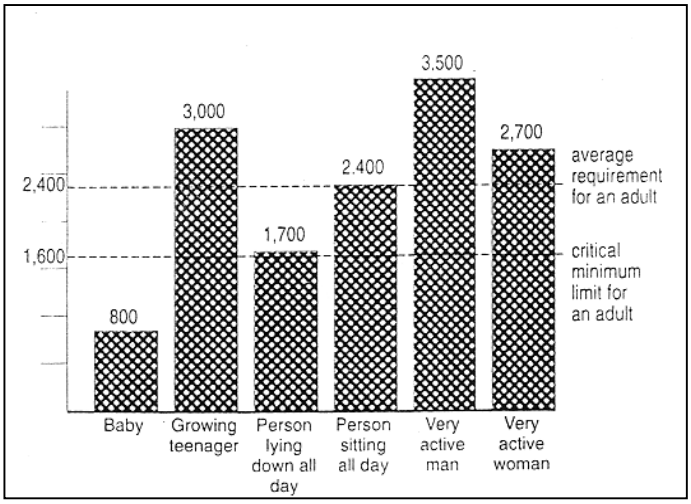

Food amounts

Examine the graph which shows the number of calories needed each day by different people. The **average requirement for an adult** is:

2,700 calories ☐

3,500 calories ☐

3,000 calories ☐

2,400 calories ☐

[tick ✓ the correct box]

18. **Ordnance Survey**

Study the Ordnance Survey map and legend (key) provided.
There are **standing stones** at grid reference:

N 993 947 ☐

N 956 852 ☐

N 948 873 ☐

N 953 956 ☐

[tick ✓ the correct box]

19. **<u>Ordnance Survey</u>**

At **N** 956 852 the spot height is:

85 metres ☐

95 metres ☐

170 metres ☐

184 metres ☐

[tick ✓ the correct box]

20. Answer **EITHER 20a OR 20b**

20a. <u>Ordnance Survey</u>

Bogtown at **N** 97 94 is likely to be so called because:

It is high up and has blanket bog ☐

It is flat, low lying and likely to be marshy ☐

There is a peat burning power station shown ☐

A large built up area is shown ☐

[tick ✓ the correct box]

OR

20b. <u>Ordnance Survey</u>

The R171 road **from** Ardee (**N** 96 91) heads mainly:

North ☐

North-east ☐

North-west ☐

South ☐

[tick ✓ the correct box]

AN ROINN OIDEACHAIS AGUS EOLAÍOCHTA

JUNIOR CERTIFICATE EXAMINATION, 2001

GEOGRAPHY – ORDINARY LEVEL

SECTION 2

MONDAY, 11 JUNE - AFTERNOON, 1.30 TO 3.30

SECTION 1 of this paper is in a separate folder, where spaces are provided for your answers.

N.B. PLEASE REMEMBER TO RETURN YOUR FOLDER WITH YOUR ANSWER-BOOK.

SECTION 2 (90 MARKS)

Answer **THREE** questions.

All questions carry equal marks.

1. **RIVERS**

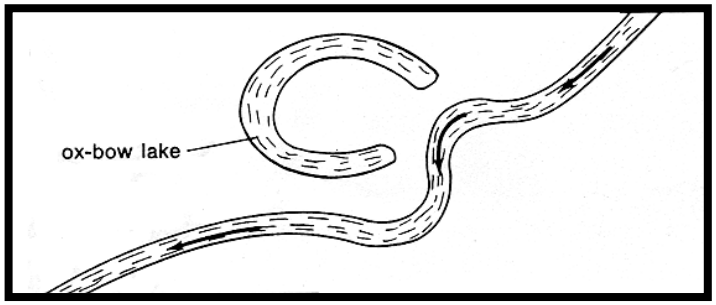

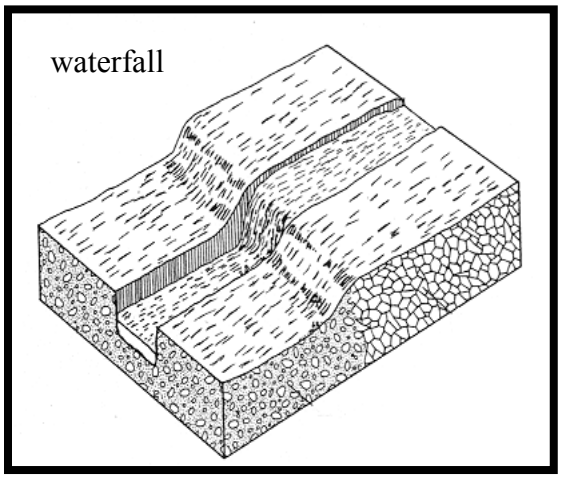

A. Using one of the diagrams above, explain how **waterfalls OR ox-bow lakes** are formed. [6]

B. (i) Name and describe **TWO** ways rivers are used by people.

(ii) Name and describe **ONE** way rivers cause problems for people. [12]

C. Look at the Ordnance Survey map and legend (key) provided.

Draw a sketch map of the area shown on the map.

Mark on **and** identify

- the River Dee
- a named tributary of the River Dee
- the town of Ardee
- a castle near the river
- a main road in Ardee which crosses the River Dee [12]

(Make sure to include a frame, title or heading and direction arrow on your sketch map.)

2. A GEOGRAPHICAL MIX

Answer ANY THREE of the questions: A, B, C, D.

A. TOURISM

'Climate attracts Irish people to tourist areas in many European countries for their holidays.'

(i) Name **ONE** such tourist area you have studied.

(ii) Explain why the climate attracts tourists.

(iii) Give **ONE** other reason why the area you have chosen is important for tourism.

[10]

B. TRAFFIC CONGESTION

(i) Give **TWO** reasons why traffic congestion happens so often in our towns and cities.

(ii) Briefly describe **TWO** methods which have been used to ease such congestion.

[10]

C. POPULATION DENSITY

Choose a European country you have studied (for example Ireland, Sweden, Italy).

(i) Name the country you have chosen.
(ii) Name **ONE** part of it that is heavily populated.
(iii) Name **ONE** part of it that is lightly populated.

(iv) Explain **TWO reasons** why the heavily populated area has more people than the lightly populated area.

[10]

D. THE DEVELOPING WORLD

Imagine you are on a visit to an African village with an aid agency such as GOAL.

Write a letter to a friend and in it briefly describe **FIVE** things that are different from home.

[10]

3. Read the newspaper heading and answer the questions below:

'OVER 50 KILLED AS LANDSLIDE HITS SHANTY TOWN IN INDIA'

A. What is a landslide? Explain how it happens. [8]

B. (i) Describe **TWO** ways in which shanty towns are different from other towns.

(ii) Explain briefly why so many people would be killed by a landslide in a shanty town. [12]

C. The population of a shanty town is high because people migrate (move) to it from the countryside.
Explain why such people leave the country areas **and** why they are attracted to towns. [10]

4. **<u>AERIAL PHOTOGRAPH</u>**

Study the photograph of Ardee.

A. Draw a sketch map of the whole area shown on the photograph.
Mark on and identify

- two connecting roads
- a Church
- a row of houses
- a group of trees
- a castle

[12]

B. Imagine it is suggested to build a new shopping centre at the site of the timber yard in the centre foreground of the photograph.

(i) Explain **ONE** reason why some people might be in favour of **this** site.

(ii) Explain **ONE** reason why some people might be against **this** site.

[10]

C. (i) At what time of year was this picture taken?

(ii) Using evidence from the photograph, give **ONE** reason for your answer.
[8]

5. ORDNANCE SURVEY

Look at the Ordnance Survey map and legend (key) provided.

A. Using the legend (key) supplied, from within the built up area of Ardee (**N** 96 90) list **THREE** services which are provided.

[9]

B. It has been decided to build a factory at **N** 958 917, near the junction of the N2 and R171 roads.

Using information from the map explain **TWO** reasons for this choice of site.

[10]

C. Compared with other areas shown on the map, there are less houses around the River Dee between **N** 98 91 and **O** 01 91. Using information from the map explain **TWO** reasons why this area has a lower population.

[11]