StudentBounty.com

Subject: DIGITAL COMMUNICATIONS

Time: 3 Hours **JUNE 2011** **Max. Marks: 100**

NOTE: There are 9 Questions in all.

- **Question 1 is compulsory and carries 20 marks. Answer to Q.1 must be written in the space provided for it in the answer book supplied and nowhere else.**
- **The answer sheet for the Q.1 will be collected by the invigilator after 45 Minutes of the commencement of the examination.**
- **Out of the remaining EIGHT Questions answer any FIVE Questions. Each question carries 16 marks.**
- **Any required data not explicitly given, may be suitably assumed and stated.**

Q.1 Choose the correct or the best alternative in the following: (2×10)

a. The Nyquist sampling rate for the signal $g(t) = 200\cos(200\pi t) + 60\cos(500\pi t)$ is _____

(A) 400 samples/sec **(B)** 1000 samples/sec
(C) 200 samples/sec **(D)** 500 samples/sec

b. The average code word length of a discrete memoryless source is 1.8 bits/ source–symbol and entropy is 1.5 bits/symbol. The efficiency of the source encoder is _____

(A) 12% **(B)** 83%
(C) 18% **(D)**15%

c. A 10 bit binary PCM system uses a uniform quantizer of step size of 0.24 volts. The quantization noise power is _____

(A) 4.8 m Watts **(B)** 24 m Watts
(C) 2.4 m Watts **(D)**10 m Watts

d. A binary data of rate 10 Kbps is transmitted using a base band binary PAM system designed to have a raised cosine spectrum. Transmission band width is 10 KHz. The roll off factor of the spectrum is _____

(A) 0.0 **(B)** 0.5
(C) 1.0 **(D)** 2.0

e. The only one signal waveform that produces zero inter symbol interference (ISI) is _____

(A) $\sin(2\pi B_o t)$ **(B)** $\cos(2\pi B_o t)$
(C) $\text{sinc}(2 B_o t)$ **(D)** $\sin(B_o t)$

f. In a T-1 carrier system 24 voice signals are multiplexed. Each time frame consists of

(A) 192 bits **(B)** 193 bits
(C) 48 bits **(D)** 24 bits

www.StudentBounty.com
Homework Help & Pastpapers

StudentBounty.com

g. The correlation receiver or optimum receiver of a digital communication system consists of two subsystems. The first subsystem is detector. The second subsystem is _____.

(A) Non coherent Receiver **(B)** Vector Receiver
(C) Gaussian Receiver **(D)** Scalar Receiver

h. The probability of bit error for a coherent PSK receiver is _____.

(A) $P_e = \frac{1}{2}\text{erfc}\left(\sqrt{\frac{E_b}{N_o}}\right)$ **(B)** $P_e = \frac{1}{2}\text{erfc}\left(\sqrt{\frac{2E_b}{N_o}}\right)$

(C) $P_e = \frac{1}{2}\text{erfc}\left(\sqrt{\frac{E_b}{2N_o}}\right)$ **(D)** $P_e = \frac{1}{2}\text{erfc}\left(E_b/N_o\right)$

i. In a spread spectrum communication system the information bit duration $T_b = 20\text{m sec}$ and PN chip duration, $T_c = 0.01\text{m sec}$. The processing gain of the system is _____.

(A) 5000 **(B)** 1000
(C) 4000 **(D)** 2000

j. A spread spectrum communication system using coherent binary PSK receiver has the processing gain of 2048 and the bit energy-to-noise ratio of 10. Hence the Jamming margin is _____.

(A) 23.10 dB **(B)** 10 dB
(C) 20.48 dB **(D)** 48 dB

Answer any FIVE Questions out of EIGHT Questions.
Each question carries 16 marks.

Q.2 a. A source emits one of five possible symbols s_0, s_1, s_2, s_3 and s_4 with probabilities $\frac{1}{3}, \frac{1}{6}, \frac{1}{4}, \frac{1}{8}$ and $\frac{1}{8}$ respectively. The successive symbols emitted by the source are statistically independent. Find the entropy of the source. **(4)**

b. A discrete memoryless source has an alphabet of five symbols with their probabilities for its output as given below:

Symbol	s_1	s_2	s_3	s_4	s_5
Probability	0.4	0.2	0.2	0.1	0.1

Compute the Huffman code for this source. Hence find the average code word length and the variance of the average code word length. **(8)**

c. A voice- grade channel has a bandwidth of 3.4 KHz. Calculate the channel capacity of the channel for a signal-to- noise ratio of 30 dB Also find the minimum SNR required to support information transmission through the channel at the rate of 4800 bits per second. **(4)**

www.StudentBounty.com
Homework Help & Pastpapers

StudentBounty.com

Q.3

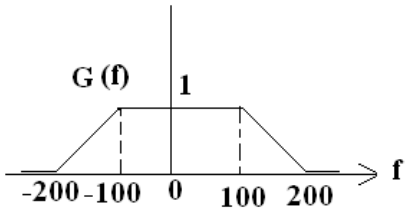

Fig.1

a. State low pass sampling theorem.
The spectrum of a message signal, g(t) is given in Fig.1. Sketch the spectrum of the sampled signal if the sampling frequency is (i) f_s = 300 Hz (ii) f_s = 500 Hz.

b. Six independent message sources of bandwidths B, B, 2B, 2B, 3B and 3B hertz are to be transmitted on a time- division multiplexed basis using a common communication channel.
(i) Set up a scheme for accomplishing this multiplexing requirement, with each signal being sampled at its Nyquist rate.
(ii) Determine the minimum transmission bandwidth of the channel. **(8)**

Q.4 a. Derive an expression for the quantization noise power of the quantization noise produced by a uniform quantizer in a PCM system. **(6)**

b. Define slope over load error in a delta modulation scheme. Obtain an expression for the no slope over load error condition for the input message signal, $x(t) = A \cos(2\pi f_o t)$. **(6)**

c. A PCM system uses a uniform quantizer followed by a 7-bit binary encoder. The bit rate of the system is equal to 56×10^6 bps. Find the maximum message bandwidth for which the system operates satisfactorily. **(4)**

Q.5 a. Consider a random binary sequence where bits are statistically independent and equally likely. Determine the power spectral density for the NRZ- polar representation of the sequence. **(8)**

b. The binary data 001101001 is applied to the input of a duobinary system. Construct the duobinary coder output and corresponding receiver output for
(i) Without precoder (ii) With precoder. **(8)**

Q.6 a. In a coherent FSK system, the signals $s_1(t)$ and $s_2(t)$ representing symbols 1 and 0, respectively , are defined by,

$$s_1(t), s_2(t) = A_c \cos\left[2\pi\left(\mathbf{f_c} \pm \frac{\Delta f}{2}\right)t\right], \; 0 \le t \le T_b$$

Assuming fc >> Δ f, show that the correlation coefficient of the signals $s_1(t)$ and $s_2(t)$ is given by, $\rho = \text{sinc}(2\Delta f\, T_b)$. Also find the minimum value of frequency shift Δf for which signal $s_1(t)$ and $s_2(t)$ are orthogonal. **(8)**

b. The binary sequence 1100100110 is applied to a DPSK transmitter. Illustrate the generation of DPSK signal. Sketch the resulting waveform at the transmitter output. During the transmission, due to error this waveform is

www.StudentBounty.com
Homework Help & Pastpapers

inverted. Show that the original binary sequence is reconstructed at receiver output inspite of the inversion. **(6)**

Q.7

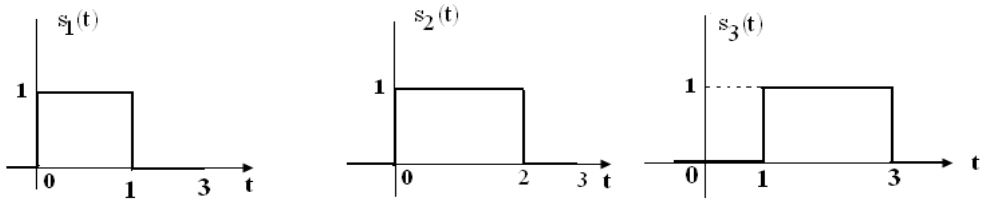

Fig.2

a. Consider three signals $s_1(t)$, $s_2(t)$ and $s_3(t)$ shown in the Fig.2. Apply the Gram-schmidt orthogonalization procedure, find a set of orthonormal basis function to represent these signals. Also, express these signals in terms of the set of basis functions. **(8)**

b.

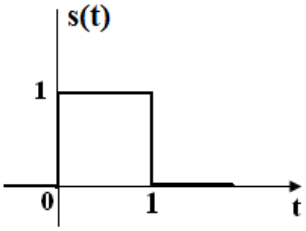

Fig.3

Consider the signal s(t) shown in the Fig.3. Determine the impulse response of a filter matched to this signal and sketch it as a function of time. Also, find and plot the matched filter output as a function of time. Choose T = 1 secs. **(8)**

Q.8 a. Explain the properties of maximum-length sequences used in spread spectrum communication. **(6)**

b. Describe the working of a direct-sequence spread binary PSK system with a block diagram of the model of the system. **(6)**

c. What is frequency hop spread spectrum? A slow FH/MFSK system has the following parameters:
Number of bits per MFSK symbol = 4
Number of MFSK symbols per hop = 5
Calculate the processing gain of the system. **(4)**

Q.9 Write explanatory notes on:-

(i) Light wave transmission.
(ii) Diversity techniques in digital radio.
(iii) Advantages of CDMA over TDMA. **(6+6+4)**

StudentBounty.com
www.StudentBounty.com
Homework Help & Pastpapers