UNIVERSITY OF CAMBRIDGE INTERNATIONAL EXAMINATIONS
International General Certificate of Secondary Education

| | |
|---|---|
| CANDIDATE NAME | |

| | | | | | | | | | | |
|---|---|---|---|---|---|---|---|---|---|---|
| CENTRE NUMBER | | | | | | CANDIDATE NUMBER | | | | |

* 4 9 5 5 0 3 4 1 6 4 *

**MATHEMATICS** **0581/41**

Paper 4 (Extended) **May/June 2012**

**2 hours 30 minutes**

Candidates answer on the Question Paper.

Additional Materials: Electronic calculator
Mathematical tables (optional)
Geometrical instruments
Tracing paper (optional)

**READ THESE INSTRUCTIONS FIRST**

Write your Centre number, candidate number and name on all the work you hand in.
Write in dark blue or black pen.
You may use a pencil for any diagrams or graphs.
Do not use staples, paper clips, highlighters, glue or correction fluid.
DO **NOT** WRITE IN ANY BARCODES.

Answer **all** questions.
If working is needed for any question it must be shown below that question.
Electronic calculators should be used.
If the degree of accuracy is not specified in the question, and if the answer is not exact, give the answer to three significant figures. Give answers in degrees to one decimal place.
For $\pi$ use either your calculator value or 3.142.

At the end of the examination, fasten all your work securely together.
The number of marks is given in brackets [ ] at the end of each question or part question.
The total of the marks for this paper is 130.

This document consists of **16** printed pages.


© UCLES 2012

For Examiner's Use

**1** Anna, Bobby and Carl receive a sum of money.
They share it in the ratio $12:7:8$.
Anna receives \$504.

**(a)** Calculate the **total** amount.

*Answer(a)* \$ ..... [3]

**(b)** **(i)** Anna uses 7% of her \$504 to pay a bill.
Calculate how much she has left.

*Answer(b)*(i) \$ ..... [3]

**(ii)** She buys a coat in a sale for \$64.68.
This was 23% less than the original price.
Calculate the original price of the coat.

*Answer(b)*(ii) \$ ..... [3]

**(c)** Bobby uses \$250 of his share to open a bank account.
This account pays compound interest at a rate of 1.6% per year.
Calculate the amount in the bank account after 3 years.
Give your answer correct to 2 decimal places.

*Answer(c)* \$ ..... [3]

**(d)** Carl buys a computer for \$288 and sells it for \$324.
Calculate his percentage profit.

*Answer(d)* ..... % [3]

© UCLES 2012

**2**

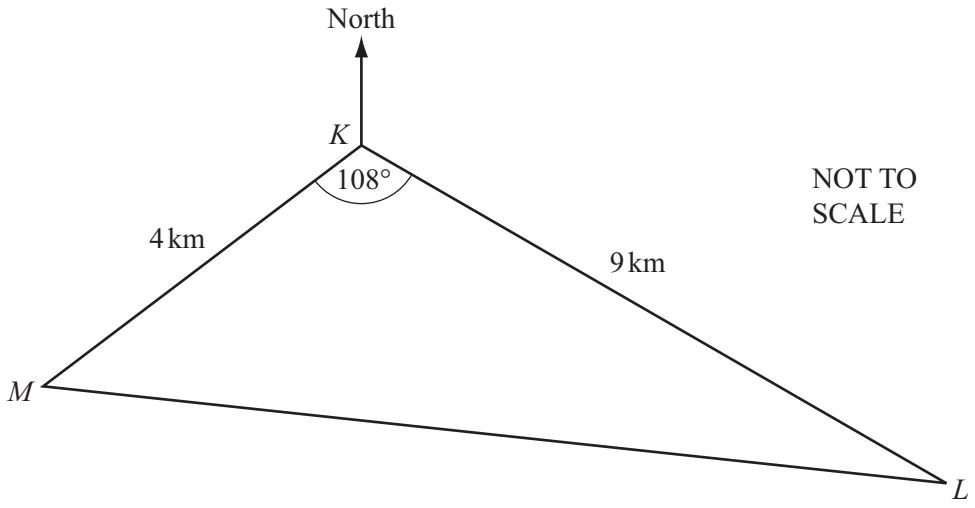


Three buoys $K$, $L$ and $M$ show the course of a boat race.
$MK = 4$ km, $KL = 9$ km and angle $MKL = 108°$.

**(a)** Calculate the distance $ML$.

*Answer(a)* $ML$ = ..... km [4]

**(b)** The bearing of $L$ from $K$ is 125°.

**(i)** Calculate how far $L$ is south of $K$.

*Answer(b)*(i) ..... km [3]

**(ii)** Find the three figure bearing of $K$ from $M$.

*Answer(b)*(ii) ..... [2]

*For Examiner's Use*

For Examiner's Use

**3** The table shows some values for the equation $y = x^3 - 2x$ for $-2 \leqslant x \leqslant 2$.

| $x$ | –2 | –1.5 | –1 | –0.6 | –0.3 | 0 | 0.3 | 0.6 | 1 | 1.5 | 2 |
|---|---|---|---|---|---|---|---|---|---|---|---|
| $y$ | –4 | –0.38 | | | 0.57 | | –0.57 | | | 0.38 | 4 |

**(a)** Complete the table of values. [3]

**(b)**

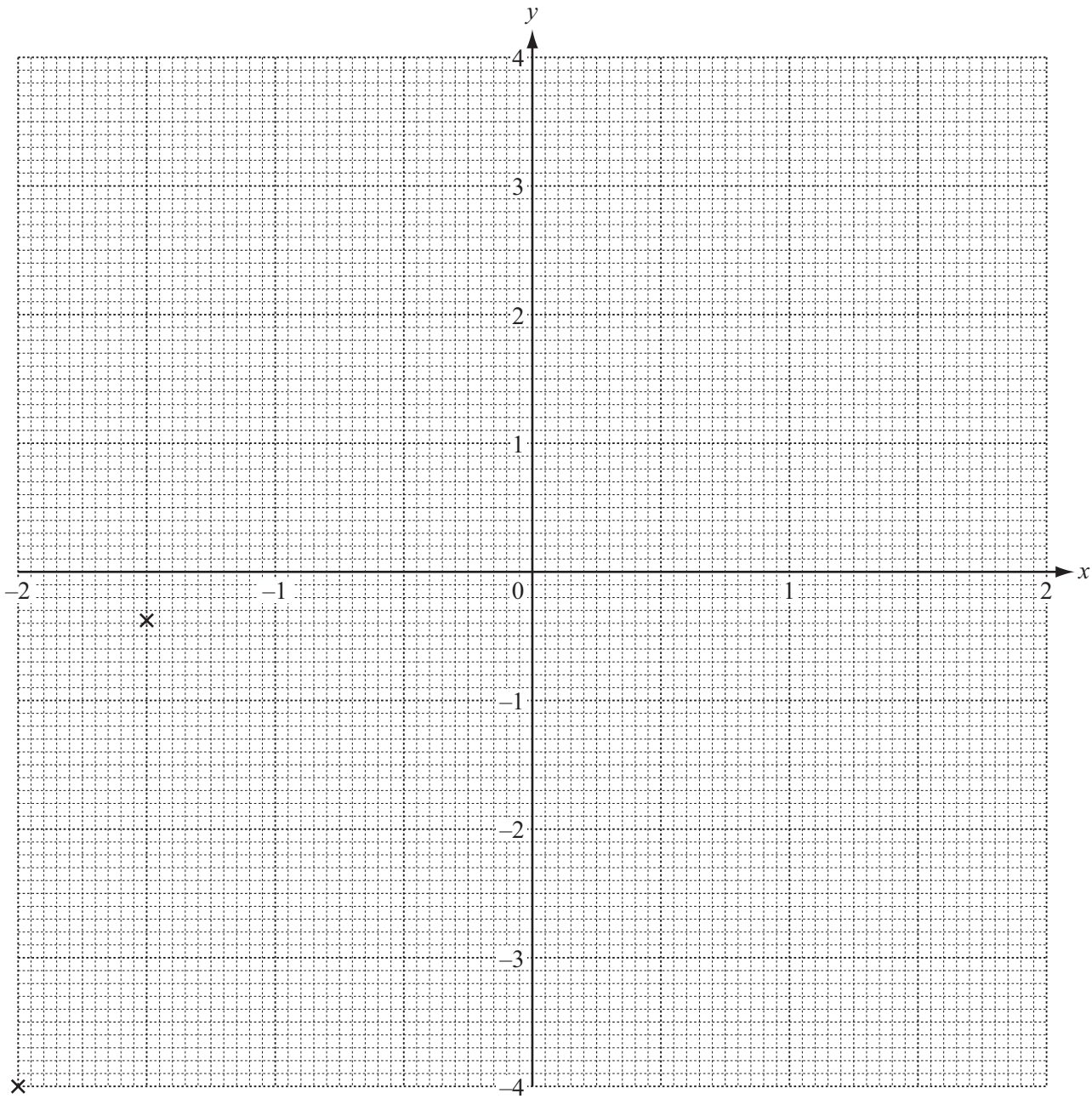

On the grid below, draw the graph of $y = x^3 - 2x$ for $-2 \leqslant x \leqslant 2$.
The first two points have been plotted for you.

[4]

For Examiner's Use

**(c)** **(i)** On the grid, draw the line $y = 0.8$ for $-2 \leqslant x \leqslant 2$. [1]

**(ii)** Use your graph to solve the equation $x^3 - 2x = 0.8$.

*Answer(c)*(ii) $x =$ ..... or $x =$ ..... or $x =$ ..... [3]

**(d)** By drawing a suitable tangent, work out an estimate for the gradient of the graph of $y = x^3 - 2x$ where $x = -1.5$.

You must show your working.

*Answer(d)* ..... [3]

**4**

For Examiner's Use

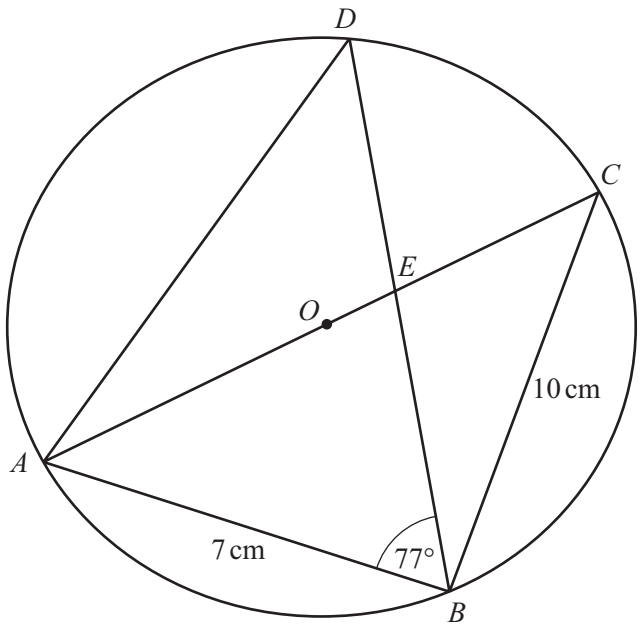


NOT TO SCALE

$A$, $B$, $C$ and $D$ lie on a circle, centre $O$.
$AB = 7$ cm, $BC = 10$ cm and angle $ABD = 77°$.
$AOC$ is a diameter of the circle.

**(a)** Find angle $ABC$.

*Answer(a)* Angle $ABC$ = ..... [1]

**(b)** Calculate angle $ACB$ and show that it rounds to 35° correct to the nearest degree.

*Answer(b)*

[2]

**(c)** Explain why angle $ADB$ = angle $ACB$.

*Answer(c)* ..... [1]

For Examiner's Use

**(d)** **(i)** Calculate the length of *AD*.

*Answer(d)*(i) *AD* = ..... cm [3]

**(ii)** Calculate the area of triangle *ABD*.

*Answer(d)*(ii) ..... $cm^2$ [2]

**(e)** The area of triangle *AED* = 12.3 $cm^2$, correct to 3 significant figures.

Use similar triangles to calculate the area of triangle *BEC*.

*Answer(e)* ..... $cm^2$ [3]

For Examiner's Use

**5**

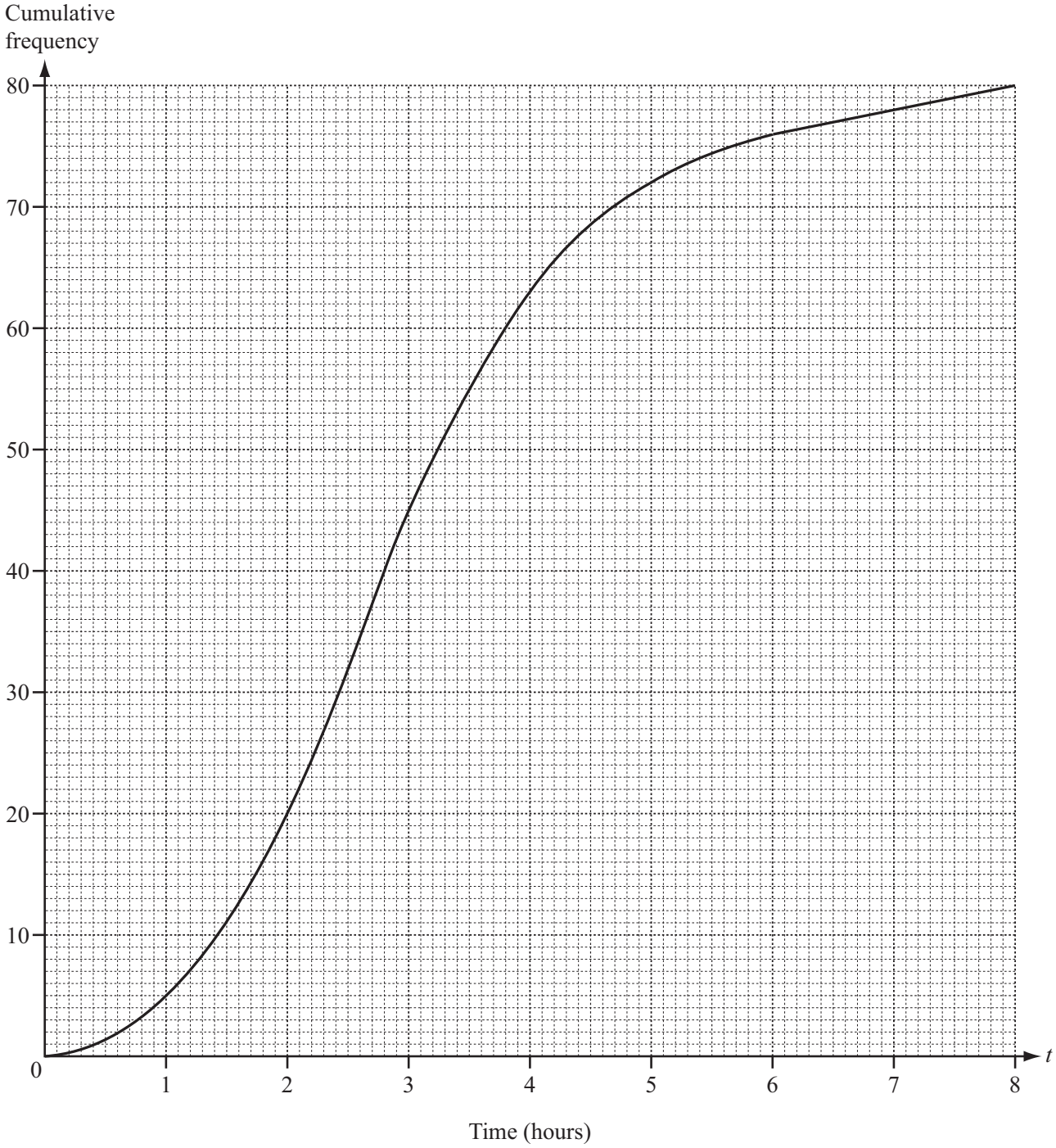

Felix asked 80 motorists how many hours their journey took that day.
He used the results to draw a cumulative frequency diagram.

**(a)** Find

**(i)** the median,

*Answer(a)*(i) ..... h [1]

**(ii)** the upper quartile,

*Answer(a)*(ii) ..... h [1]

**(iii)** the inter-quartile range.

*Answer(a)*(iii) ..... h [1]

For Examiner's Use

**(b)** Find the number of motorists whose journey took more than 5 hours but no more than 7 hours.

*Answer(b)* ..... [1]

**(c)** The frequency table shows some of the information about the 80 journeys.

| Time in hours ($t$) | $0 < t \leqslant 2$ | $2 < t \leqslant 3$ | $3 < t \leqslant 4$ | $4 < t \leqslant 5$ | $5 < t \leqslant 6$ | $6 < t \leqslant 8$ |
|---|---|---|---|---|---|---|
| Frequency | 20 | 25 | 18 | | | |

**(i)** Use the cumulative frequency diagram to complete the table above. [2]

**(ii)** Calculate an estimate of the mean number of hours the 80 journeys took.

*Answer(c)*(ii) ..... h [4]

**(d)**

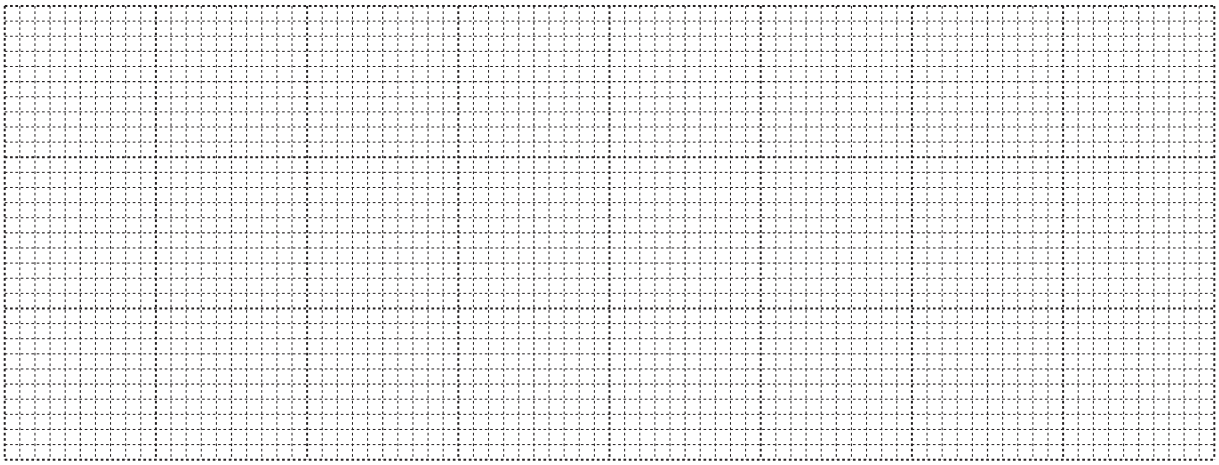

On the grid, draw a histogram to represent the information in your table in **part (c)**.

[5]

*For Examiner's Use*

**6** **(a)** A parallelogram has base $(2x - 1)$ metres and height $(4x - 7)$ metres.
The area of the parallelogram is $1\,\text{m}^2$.

**(i)** Show that $4x^2 - 9x + 3 = 0$.

*Answer (a)*(i)

[3]

**(ii)** Solve the equation $4x^2 - 9x + 3 = 0$.

Show all your working and give your answers correct to 2 decimal places.

*Answer(a)*(ii) $x =$ ..... or $x =$ ..... [4]

**(iii)** Calculate the height of the parallelogram.

*Answer(a)*(iii) ..... m [1]

For Examiner's Use

**(b)** **(i)** Factorise $x^2 - 16$.

*Answer(b)*(i) ..... [1]

**(ii)** Solve the equation $\frac{2x+3}{x-4} + \frac{x+40}{x^2-16} = 2$.

*Answer(b)*(ii) $x =$ ..... [4]

**7**

For Examiner's Use

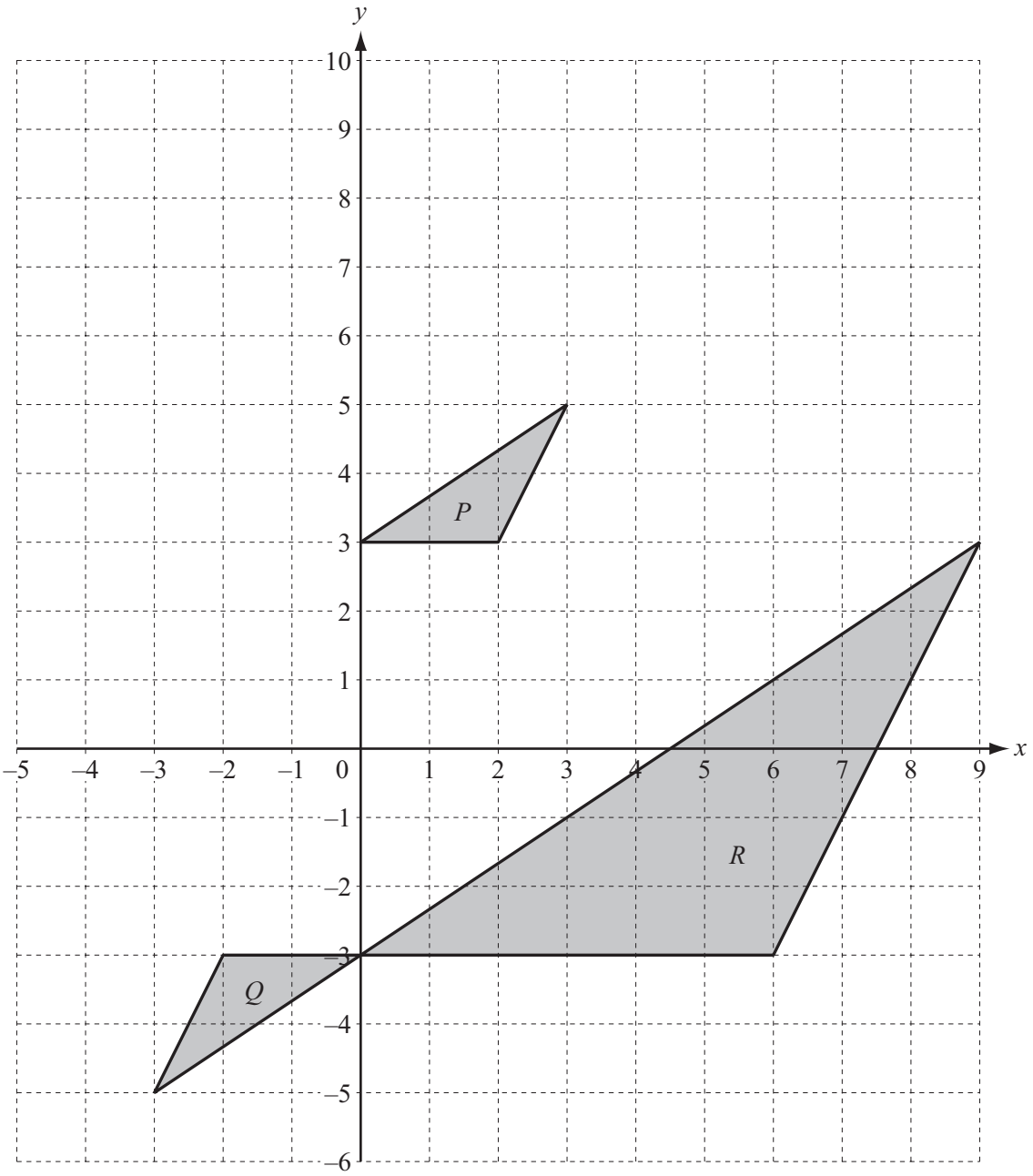


**(a)** Describe fully

**(i)** the **single** transformation which maps **triangle *P*** onto triangle *Q*,

*Answer(a)*(i) ..... [3]

**(ii)** the **single** transformation which maps **triangle *Q*** onto triangle *R*,

*Answer(a)*(ii) ..... [3]

**(iii)** the **single** transformation which maps **triangle *R*** onto triangle *P*.

*Answer(a)*(iii) ..... [3]

For Examiner's Use

**(b)** On the grid, draw the image of

**(i)** **triangle *P*** after translation by $\begin{pmatrix} -4 \\ -5 \end{pmatrix}$, [2]

**(ii)** **triangle *P*** after reflection in the line $x = -1$. [2]

**(c)** **(i)** On the grid, draw the image of **triangle *P*** after a stretch, scale factor 2 and the $y$-axis as the invariant line. [2]

**(ii)** Find the matrix which represents this stretch.

*Answer(c)*(ii) $\begin{pmatrix} \quad & \quad \\ \quad & \quad \end{pmatrix}$ [2]

For Examiner's Use

**8** $\mathscr{E} = \{1,\ 2,\ 3,\ 4,\ 5,\ 6,\ 7,\ 8,\ 9\}$

$E = \{x : x \text{ is an even number}\}$

$F = \{2,\ 5,\ 7\}$

$G = \{x : x^2 - 13x + 36 = 0\}$

**(a)** List the elements of set $E$.

*Answer(a)* $E = \{$ $\}$ [1]

**(b)** Write down $\text{n}(F)$.

*Answer(b)* $\text{n}(F) =$ ..... [1]

**(c)** **(i)** Factorise $x^2 - 13x + 36$.

*Answer(c)*(i) ..... [2]

**(ii)** Using your answer to **part (c)(i)**, solve $x^2 - 13x + 36 = 0$ to find the two elements of $G$.

*Answer(c)*(ii) $x =$ ..... or $x =$ ..... [1]

**(d)**

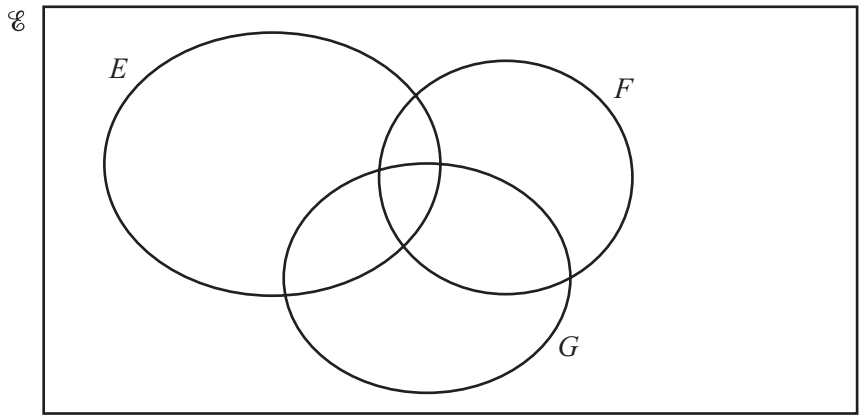

Write all the elements of $\mathscr{E}$ in their correct place in the Venn diagram.

[2]

**(e)** Use set notation to complete the following statements.

**(i)** $F \cap G =$ ..... [1]

**(ii)** 7 .... $E$ [1]

**(iii)** $\text{n}(E$ ..... $F) = 6$ [1]

For Examiner's Use

**9** $f(x) = 3x + 5$ $g(x) = 7 - 2x$ $h(x) = x^2 - 8$

**(a)** Find

**(i)** f(3),

*Answer(a)*(i) ..... [1]

**(ii)** $g(x - 3)$ in terms of $x$ in its simplest form,

*Answer(a)*(ii) ..... [2]

**(iii)** $h(5x)$ in terms of $x$ in its simplest form.

*Answer(a)*(iii) ..... [1]

**(b)** Find the inverse function $g^{-1}(x)$.

*Answer(b)* $g^{-1}(x) =$ ..... [2]

**(c)** Find $hf(x)$ in the form $ax^2 + bx + c$.

*Answer(c)* $hf(x) =$ ..... [3]

**(d)** Solve the equation $ff(x) = 83$.

*Answer(d)* $x =$ ..... [3]

**(e)** Solve the inequality $2f(x) < g(x)$.

*Answer(e)* ..... [3]

**Question 10 is printed on the next page.**

**10**

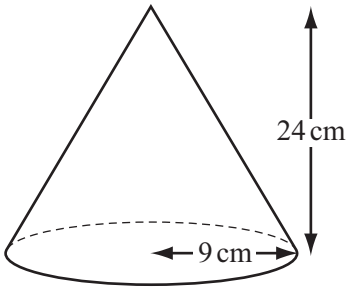

For Examiner's Use

NOT TO SCALE

A solid metal cone has base radius 9 cm and vertical height 24 cm.

**(a)** Calculate the volume of the cone.

[The volume, $V$, of a cone with radius $r$ and height $h$ is $V = \frac{1}{3}\pi r^2 h$.]

*Answer(a)* ..... $cm^3$ [2]

**(b)**

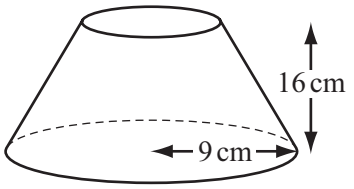


NOT TO SCALE

A cone of height 8 cm is removed by cutting parallel to the base, leaving the solid shown above. Show that the volume of this solid rounds to 1960 $cm^3$, correct to 3 significant figures.

*Answer (b)*

[4]

**(c)** The 1960 $cm^3$ of metal in the solid in **part (b)** is melted and made into 5 identical cylinders, each of length 15 cm.
Show that the radius of each cylinder rounds to 2.9 cm, correct to 1 decimal place.

*Answer (c)*

[4]

Permission to reproduce items where third-party owned material protected by copyright is included has been sought and cleared where possible. Every reasonable effort has been made by the publisher (UCLES) to trace copyright holders, but if any items requiring clearance have unwittingly been included, the publisher will be pleased to make amends at the earliest possible opportunity.

University of Cambridge International Examinations is part of the Cambridge Assessment Group. Cambridge Assessment is the brand name of University of Cambridge Local Examinations Syndicate (UCLES), which is itself a department of the University of Cambridge.

© UCLES 2012