Centre Number	Candidate Number	Name

UNIVERSITY OF CAMBRIDGE INTERNATIONAL EXAMINATIONS
International General Certificate of Secondary Education

GEOGRAPHY **0460/02**

Paper 2

October/November 2004

1 hour 30 minutes

INSERT 1

READ THESE INSTRUCTIONS FIRST

This insert contains Fig. 1 for Question 1, Fig. 2 for Question 2, Fig. 5 for Question 6 and Fig. 6 for Question 7.

Write your Centre number, candidate number and name in the spaces provided and attach it to your answer paper/answer booklet.

This document consists of **4** printed pages.

SP (DR) S60439/4
© UCLES 2004

UNIVERSITY *of* CAMBRIDGE
International Examinations

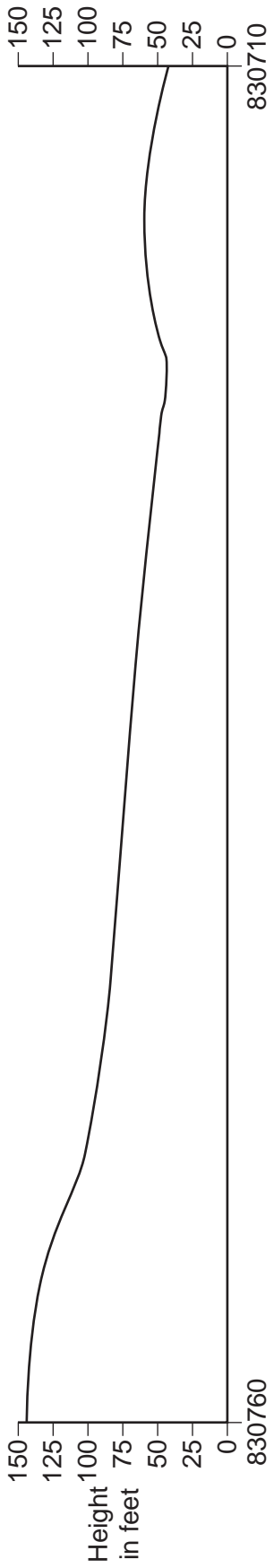

Fig. 1 for Question 1

© UCLES 2004

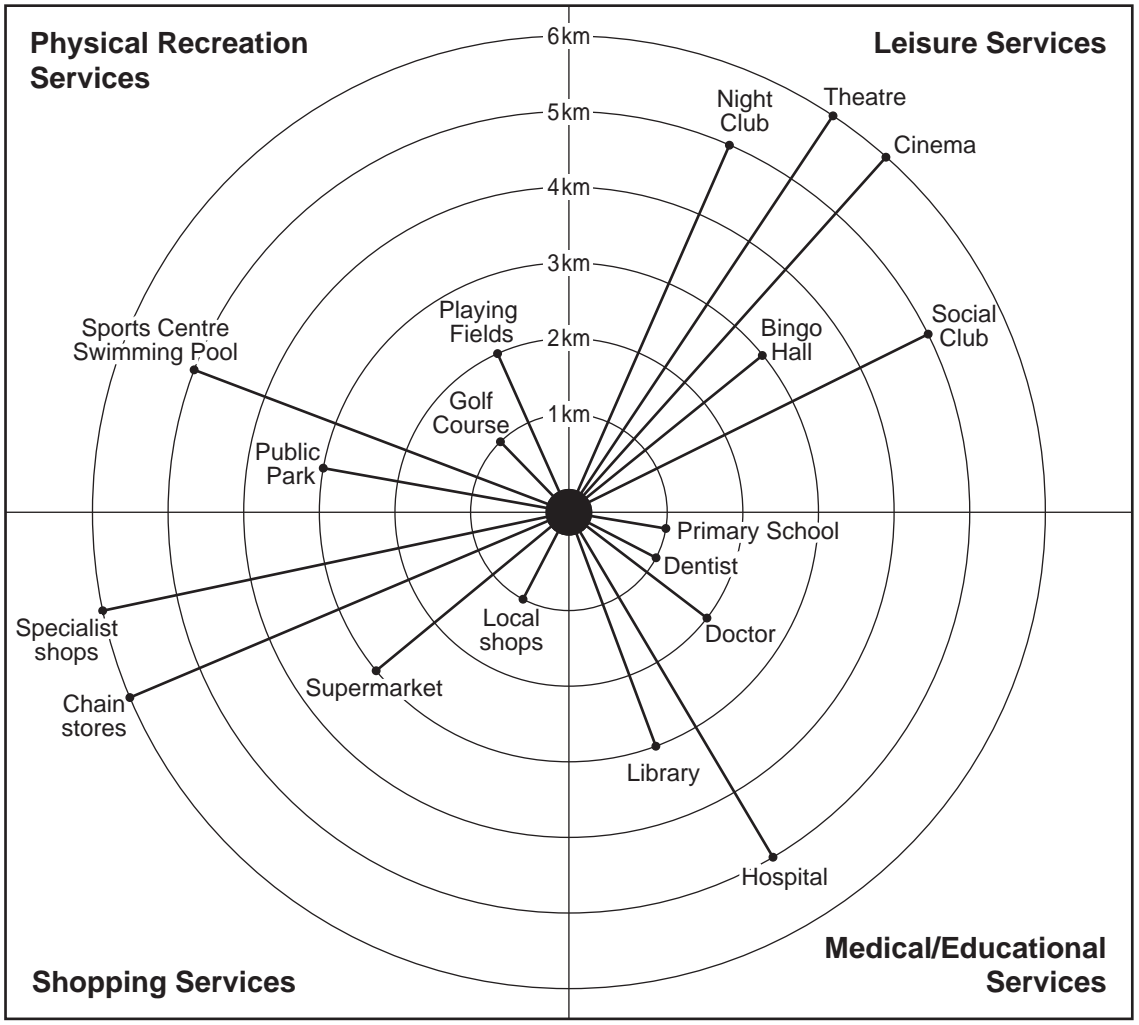

Fig. 2 for Question 2

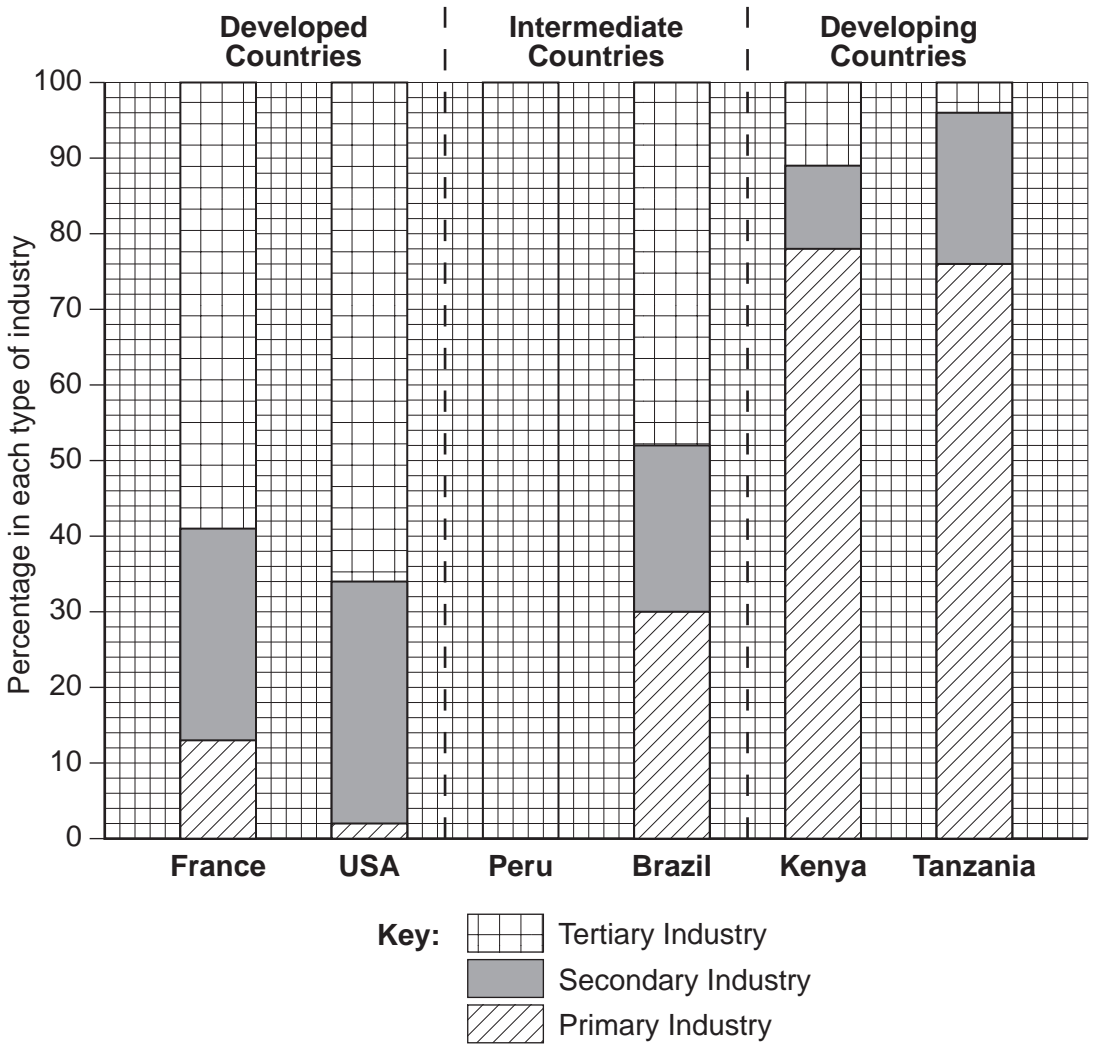

Fig. 5 for Question 6

Residential area A
Inner city redevelopment

Total population	2000
Area (approx)	500 hectares

Residential area B
Older inner city

Total population	3500
Area (approx)	500 hectares

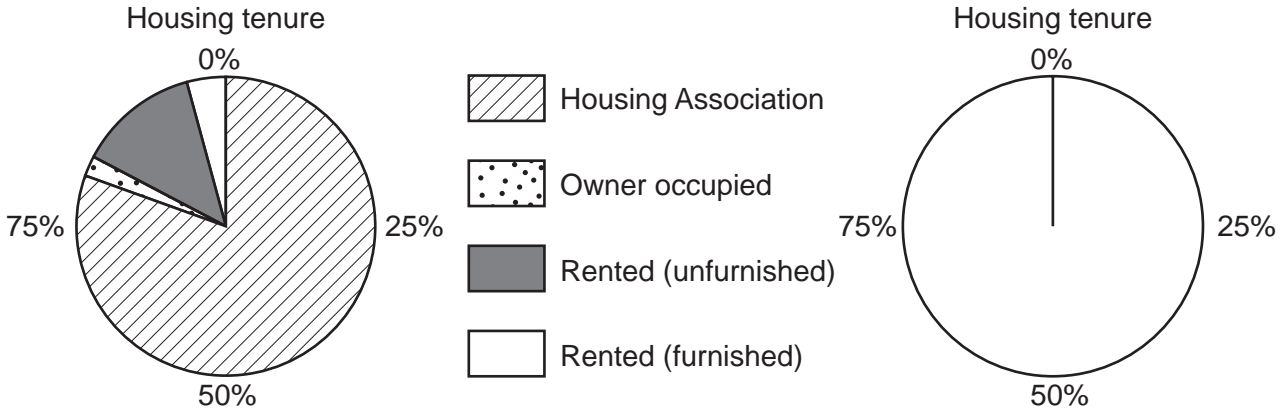

Fig. 6 for Question 7

© UCLES 2004

UNIVERSITY OF CAMBRIDGE INTERNATIONAL EXAMINATIONS
International General Certificate of Secondary Education

GEOGRAPHY **0460/02**

Paper 2

October/November 2004

1 hour 30 minutes

INSERT 2

READ THESE INSTRUCTIONS FIRST

This insert contains Photograph A for Question 3.

This document consists of **2** printed pages.

SP (DR) S60439/4
© UCLES 2004

UNIVERSITY of CAMBRIDGE
International Examinations

[Turn over

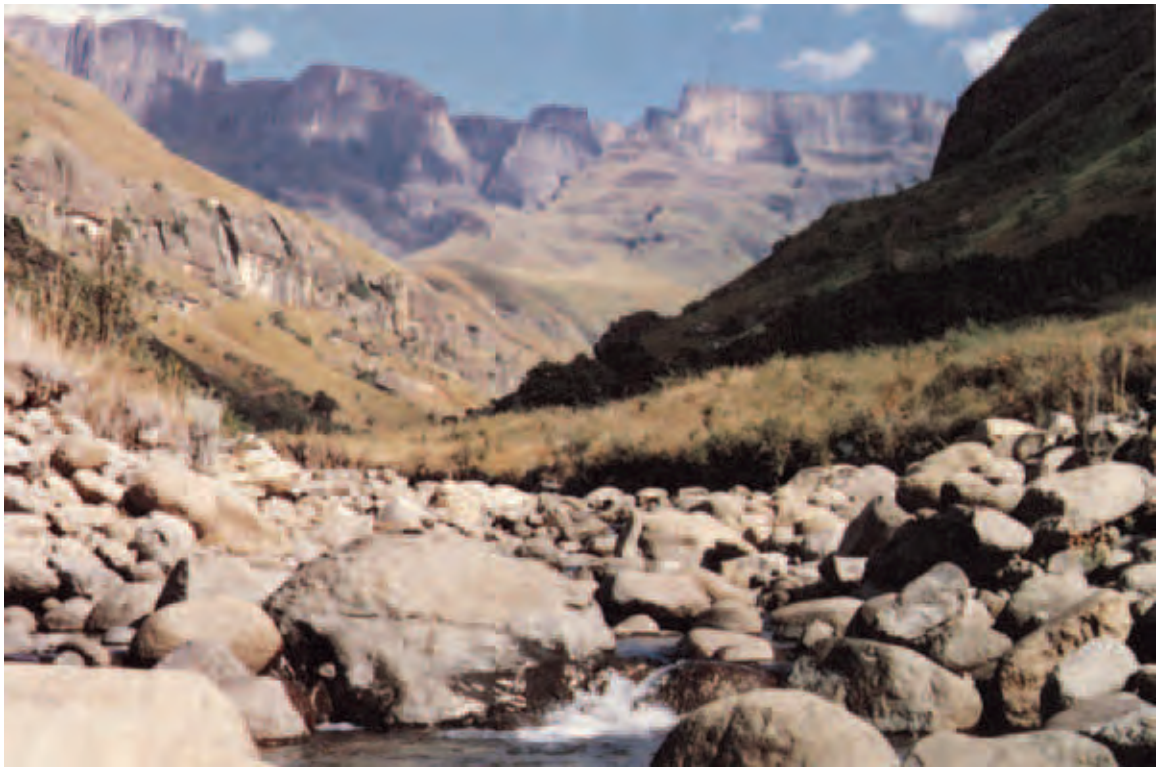

Photograph A for Question 3