CAMBRIDGE INTERNATIONAL EXAMINATIONS
International General Certificate of Secondary Education

GEOGRAPHY **0460/02**

Paper 2

October/November 2003

1 hour 45 minutes

INSERT

READ THESE INSTRUCTIONS FIRST

This insert contains Photograph A for Question 2 and Fig. 8 for Question 6.

This document consists of **3** printed pages and **1** blank page.

MML 3328 5/02 S40495/1
© CIE 2003

UNIVERSITY *of* CAMBRIDGE
Local Examinations Syndicate

[Turn over

Photograph A for Question 2

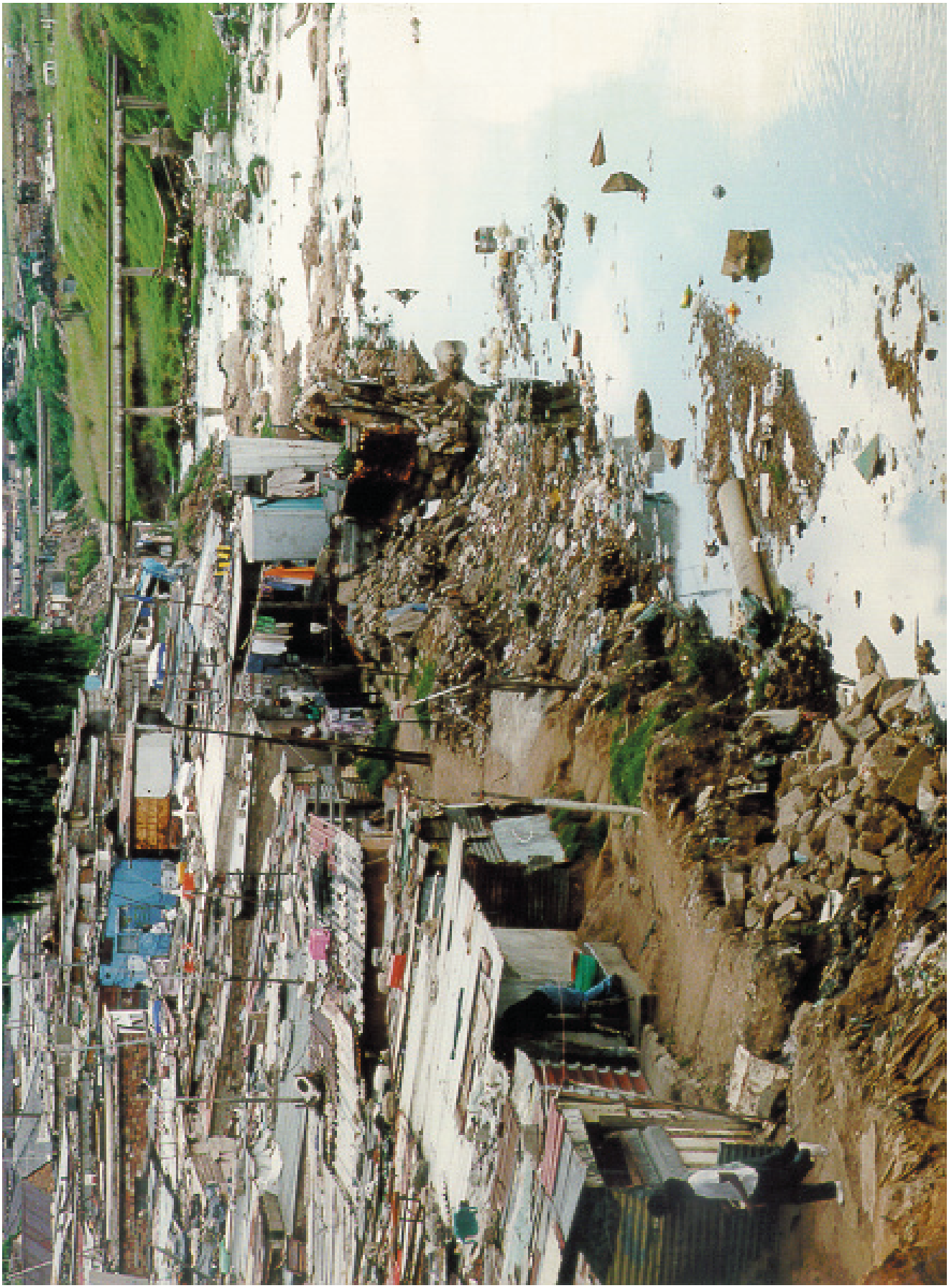

Fig. 8 for Question 6

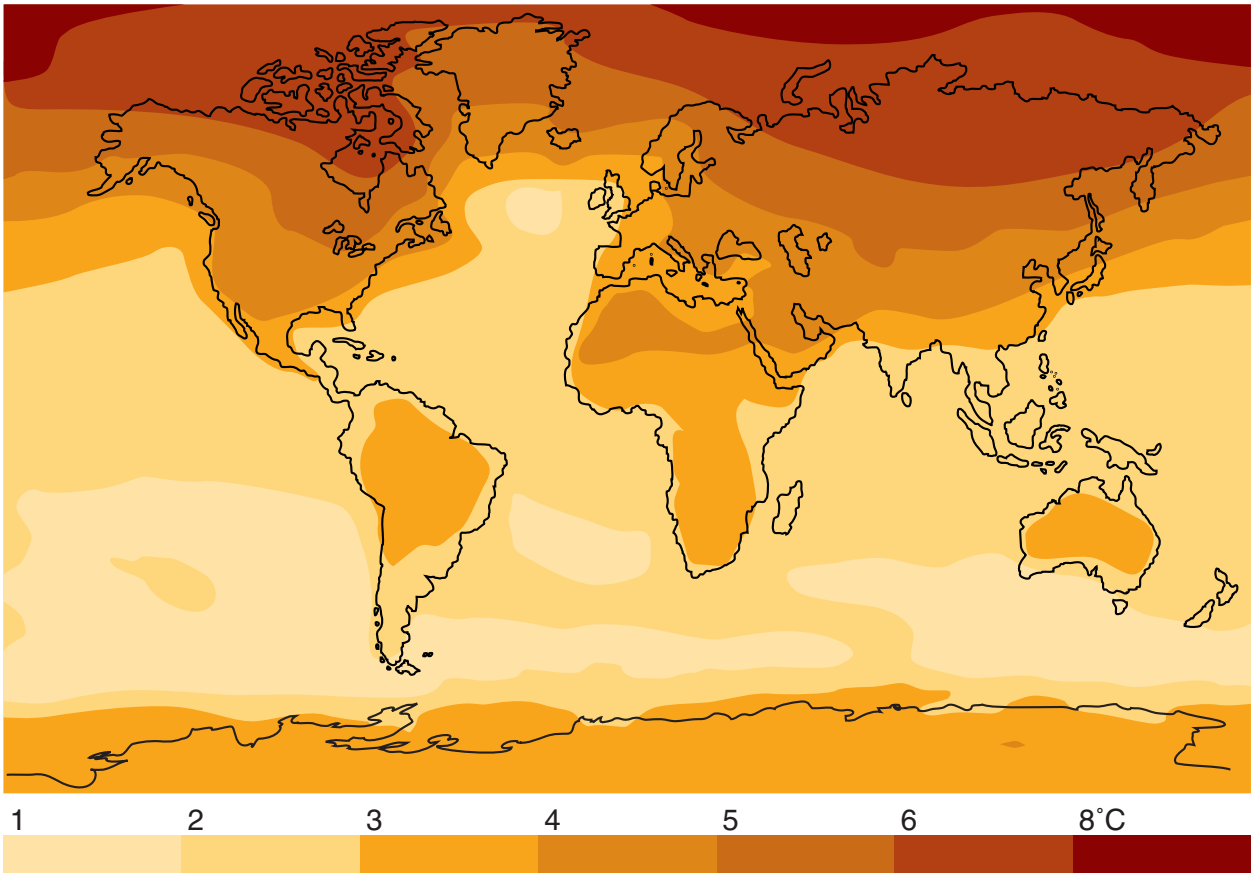

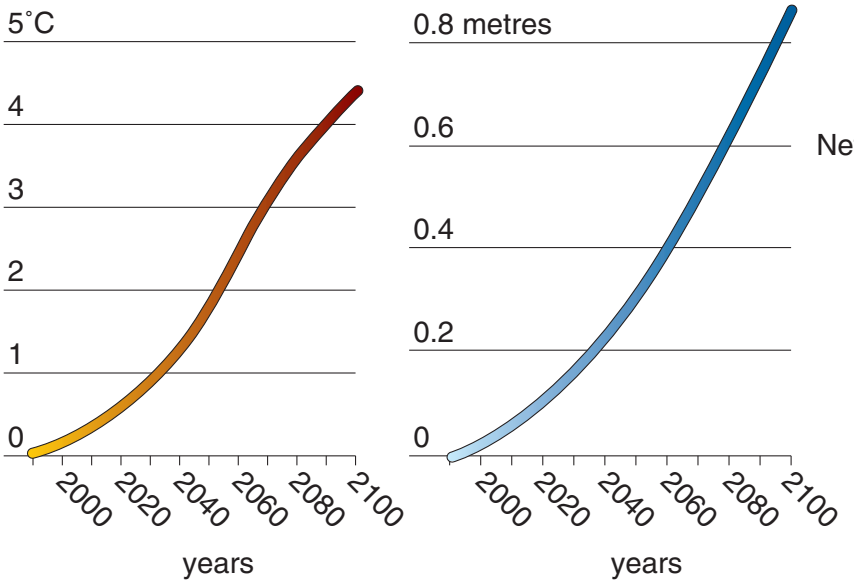

The annual mean change of the temperature between now and 2100 if the world does not act on warnings. Some areas could be 8˚C hotter

Temperature change and sea level rise
without political action to cut emissions

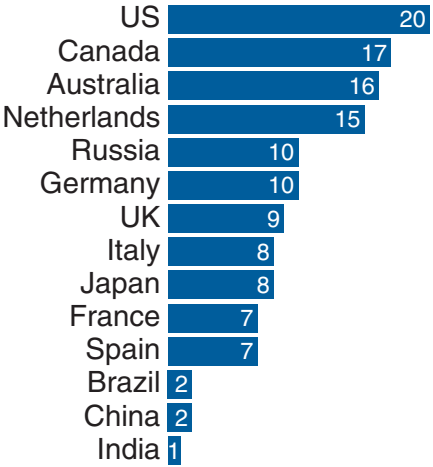

CO_2 emissions
tonnes CO_2 emissions from fossil fuel combustion, per capita, 1998

BLANK PAGE