CAMBRIDGE INTERNATIONAL EXAMINATIONS
International General Certificate of Secondary Education

GEOGRAPHY **0460/01**

Paper 1

May/June 2003

1 hour 45 minutes

INSERT

READ THESE INSTRUCTIONS FIRST

This insert contains Fig. 4 for Question 2 and Fig. 8 for Question 4.

If you have answered Question 2 and/or Question 4, write your Centre number, candidate number and name in the spaces provided and attach the diagram(s) to your answer paper/answer booklet.

This document consists of **2** printed pages.

SP (SC/KN) S51882/5
© CIE 2003

UNIVERSITY of CAMBRIDGE
Local Examinations Syndicate

[Turn over

Candidate Name	Centre Number	Candidate Number

Fig. 4 for Question 2

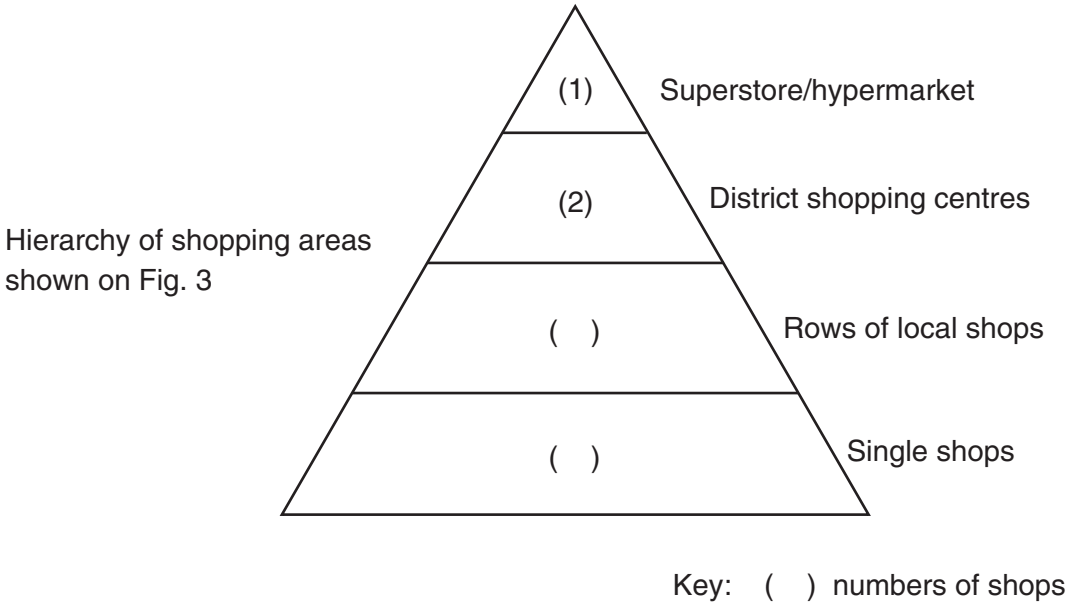

Fig. 8 for Question 4

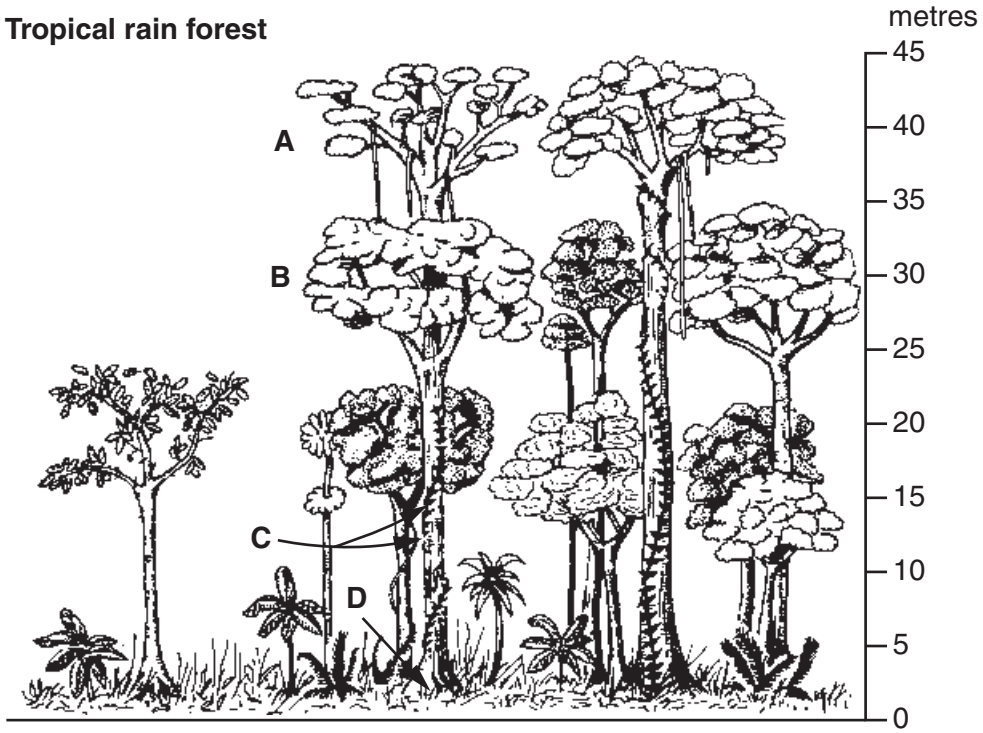

A		B		C		D	