UNIVERSITY OF CAMBRIDGE INTERNATIONAL EXAMINATIONS
International General Certificate of Secondary Education

CO-ORDINATED SCIENCES **0654/11**

Paper 1 Multiple Choice **May/June 2011**

45 minutes

Additional Materials: Multiple Choice Answer Sheet
Soft clean eraser
Soft pencil (type B or HB is recommended)

READ THESE INSTRUCTIONS FIRST

Write in soft pencil.
Do not use staples, paper clips, highlighters, glue or correction fluid.
Write your name, Centre number and candidate number on the Answer Sheet in the spaces provided unless this has been done for you.

There are **forty** questions on this paper. Answer **all** questions. For each question there are four possible answers **A**, **B**, **C** and **D**.
Choose the **one** you consider correct and record your choice in **soft pencil** on the separate Answer Sheet.

Read the instructions on the Answer Sheet very carefully.

Each correct answer will score one mark. A mark will not be deducted for a wrong answer.
Any rough working should be done in this booklet.
A copy of the Periodic Table is printed on page 16.

This document consists of **15** printed pages and **1** blank page.

© UCLES 2011

www.XtremePapers.net

1

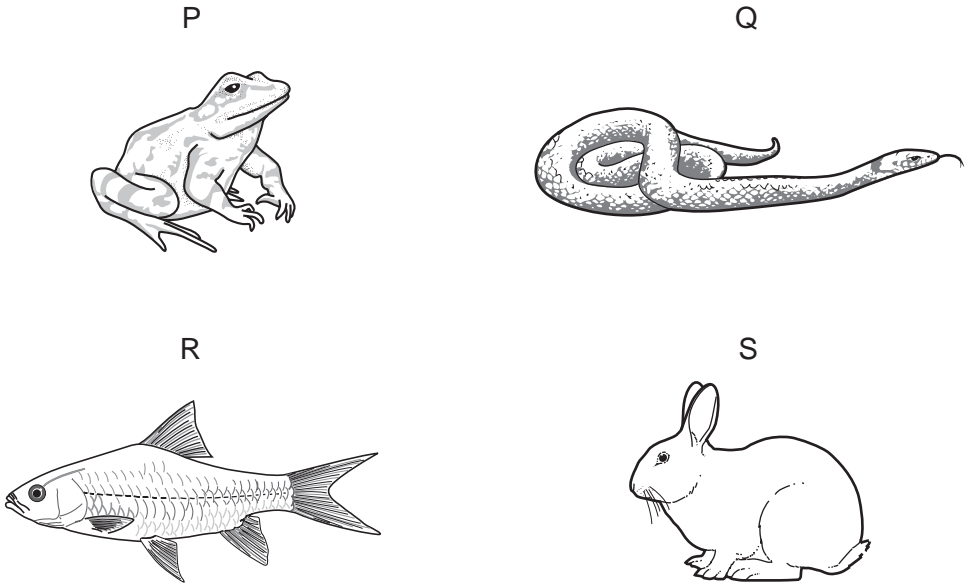

The diagram shows four vertebrate animals.

Which animals have lungs?

A P, Q and R **B** Q, R and S **C** R, S and P **D** S, P and Q

2

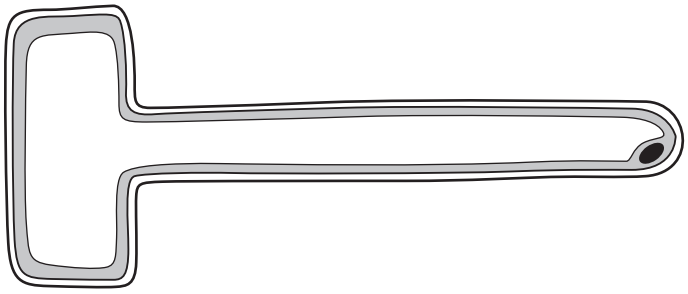

The diagram shows a root hair cell.

What shows that it is a plant cell?

A It has a large surface area.

B It has a large vacuole.

C It has no cell membrane.

D It has no cell wall.

© UCLES 2011

www.XtremePapers.net

3 Which molecule carries energy into a cell and which is a process that uses this energy?

	molecule	process
A	glucose	growth
B	iron	movement
C	protein	digestion
D	starch	storage

4

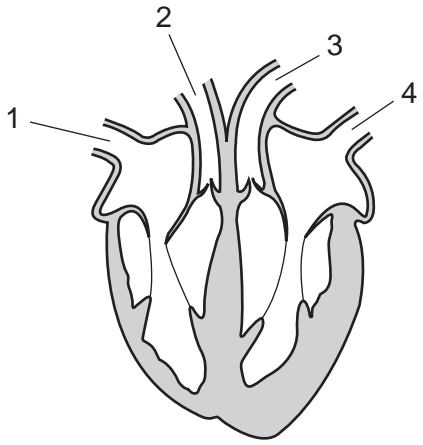

The diagram shows a section through the heart.

Which two blood vessels are arteries?

A 1 and 2 **B** 2 and 3 **C** 3 and 4 **D** 4 and 1

5 Which process releases energy in all living things?

A breathing

B digestion

C muscle contraction

D respiration

www.XtremePapers.net

6 Tests were carried out on a clear liquid. The table shows the results.

test	result
biuret	purple colour
ethanol	white colour
iodine	brown colour

What did the clear liquid contain?

	fat	protein	starch
A	✓	✓	✓
B	✓	✓	✗
C	✓	✗	✓
D	✗	✓	✓

key
✓ = yes
✗ = no

7

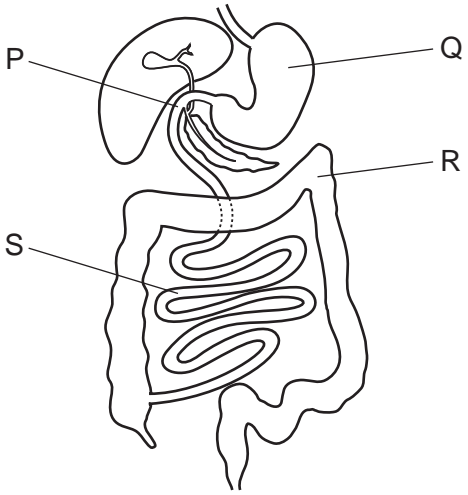

The diagram shows part of the alimentary canal.

Where is bile added and where is acid released?

	addition of bile	release of acid
A	P	Q
B	Q	R
C	R	S
D	S	P

www.XtremePapers.net

8 What happens shortly after eating a large amount of sugar?

A More insulin is secreted by the pancreas.

B More urea is made in the liver.

C More urine is excreted by the kidneys.

D More water is removed from the blood.

9 What passes from a mother to a fetus in her uterus?

A blood platelets

B mineral ions

C plasma

D red blood cells

10 Why is seed dispersal important?

A It causes the development of a fruit.

B It makes seeds more fertile.

C It prevents asexual reproduction.

D It reduces competition between seedlings.

11 Which is an example of cloning?

A pollinating flowers by insects

B producing offspring by sexual intercourse

C producing plants by tissue culture

D seeds forming in an ovary

12 What is an ecosystem?

A a community and its habitat

B a group of organisms and their predators

C all the organisms in a food chain

D where an organism lives

www.XtremePapers.net

13

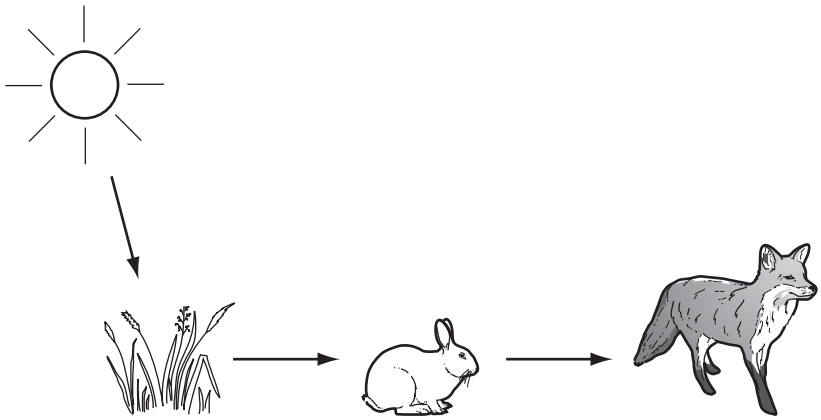

The diagram shows a short food chain.

In the food chain, what is the importance of the rabbit?

A It absorbs carbon dioxide.

B It absorbs the Sun's energy.

C It passes on energy from plants.

D It releases oxygen.

14

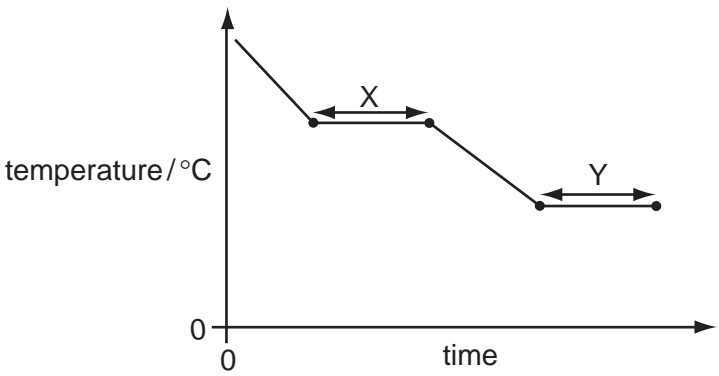

The graph shows the changes in temperature when a substance is cooled.

Which describes the processes occurring at X and Y?

	X	Y
A	boiling	melting
B	condensing	freezing
C	freezing	condensing
D	melting	boiling

www.XtremePapers.net

15 Which trends in physical properties are correct for the alkali metals down Group I?

	hardness	melting point
A	decreases	decreases
B	decreases	increases
C	increases	decreases
D	increases	increases

16 Large hydrocarbons can be ..……1…... to make smaller, more useful molecules.

Small hydrocarbon molecules can be …...2…... to make long molecules.

Which words correctly complete gaps 1 and 2?

	1	2
A	cracked	distilled
B	cracked	polymerised
C	distilled	polymerised
D	distilled	cracked

17 What is made when amino acids join together in a large chain?

A cellulose

B glucose

C protein

D starch

www.XtremePapers.net

18 Some properties of three substances are shown.

substance	melting point / °C	boiling point / °C	electrical conductivity when molten
W	801	1413	good
X	–111	–78	poor
Y	1610	2230	poor

What are the structures of W, X and Y?

	giant covalent structure	giant ionic structure	molecular structure
A	W	Y	X
B	X	W	Y
C	Y	W	X
D	Y	X	W

19 How is carbon (coke) used in the extraction of iron from iron oxide?

A as an anode

B as a cathode

C as an oxidising agent

D as a reducing agent

20 Electrolysis of sodium chloride is used to obtain chlorine.

In what form is sodium chloride electrolysed and at which electrode is the chlorine obtained?

	form of sodium chloride	electrode at which chlorine is obtained
A	in aqueous solution	anode
B	in aqueous solution	cathode
C	solid	anode
D	solid	cathode

© UCLES 2011

www.XtremePapers.net

21 A solution is tested by adding acidified silver nitrate solution.

Which ion causes the white precipitate to form?

A chloride ions, Cl^-

B copper ions, Cu^{2+}

C hydroxide ions, OH^-

D sodium ions, Na^+

22

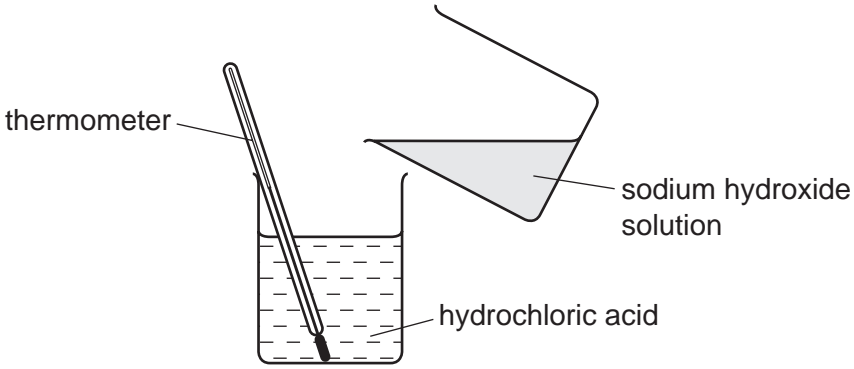

Sodium hydroxide solution is added to hydrochloric acid.

Which shows how the pH and temperature change as the reaction takes place?

	pH	temperature
A	decrease	decrease
B	decrease	increase
C	increase	decrease
D	increase	increase

23 Which statements about a positive test for a nitrate ion are correct?

1 Aluminium is used.

2 The nitrate ion is reduced to ammonia.

3 Ammonia turns damp litmus paper red.

A 1, 2 and 3 **B** 1 and 2 only **C** 1 and 3 only **D** 2 and 3 only

www.XtremePapers.net

24 Aspirin can be used to relieve headaches.

Which terms correctly describe aspirin?

	analgesic	chemotherapy agent	drug
A	✓	✓	✗
B	✓	✗	✓
C	✗	✓	✗
D	✗	✗	✓

key
✓ = yes
✗ = no

25 Which is **not** a colloid?

A cellulose

B milk

C paint

D smoke

26 Which statement about methane is **not** correct?

A Methane burns in air to form carbon dioxide and water.

B Methane can be obtained from the decay of waste material.

C Methane is a fossil fuel.

D When methane burns, an endothermic reaction takes place.

27

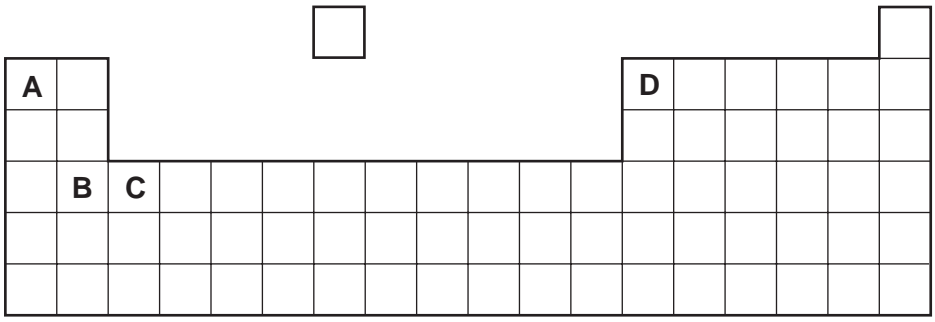

The diagram shows part of the Periodic Table.

Which element has atoms containing three electrons in the outer shell?

www.XtremePapers.net

28 A student needs to find the density of a large cubic block of wood.

Which two pieces of apparatus should she use?

A balance and metre rule

B balance and thermometer

C measuring cylinder and metre rule

D measuring cylinder and thermometer

29 In an experiment, a student measures the time taken for an object to fall to the ground. He carries out the experiment ten times. The table shows his results.

time / s	26.4	26.8	26.4	24.4	24.0	26.8	25.4	23.4	26.4	24.0

Which value should the student use?

A 24.0 s **B** 25.4 s **C** 26.4 s **D** 26.8 s

30

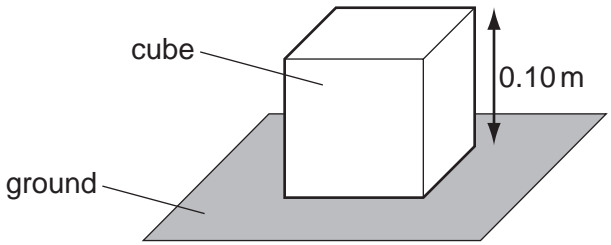

One side of a cube stands on the ground.

The cube weighs 200 N and its sides are 0.10 m long.

How much pressure does the cube exert on the ground?

A 2.0 Pa **B** 20 Pa **C** 2000 Pa **D** 20 000 Pa

31 What is meant by the current in a wire?

A the charge flowing through the wire per second

B the energy the wire can transfer elsewhere per second

C the power the wire can produce per second

D the work the wire does per second

www.XtremePapers.net

32 Which group contains only secondary colours of light?

A cyan, green, magenta

B cyan, green, yellow

C green, magenta, yellow

D yellow, cyan, magenta

33

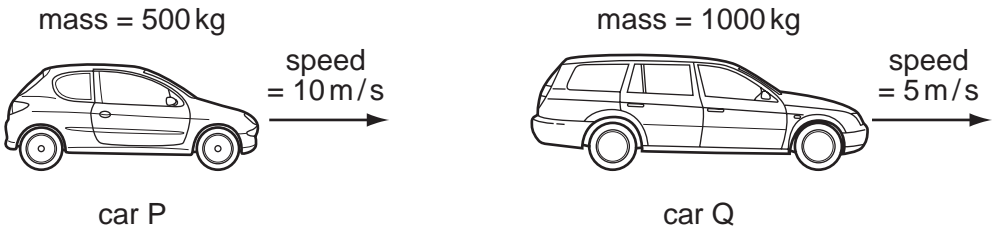

Two cars have different masses and different speeds as shown.

How do the momentum and the kinetic energy of the two cars compare?

	momentum	kinetic energy
A	P greater than Q	P less than Q
B	P equal to Q	P greater than Q
C	P equal to Q	P equal to Q
D	P less than Q	P equal to Q

34 A satellite orbits the Earth.

Is the satellite in a gravitational field and is the satellite in a magnetic field?

	a gravitational field	a magnetic field
A	✓	✓
B	✓	✗
C	✗	✓
D	✗	✗

key
✓ = in field
✗ = not in field

www.XtremePapers.net

35 Microphones and earphones are both used with audio equipment.

Which energy change takes place in a microphone and which takes place in an earphone?

	microphone	earphone
A	electrical to sound	electrical to sound
B	electrical to sound	sound to electrical
C	sound to electrical	electrical to sound
D	sound to electrical	sound to electrical

36

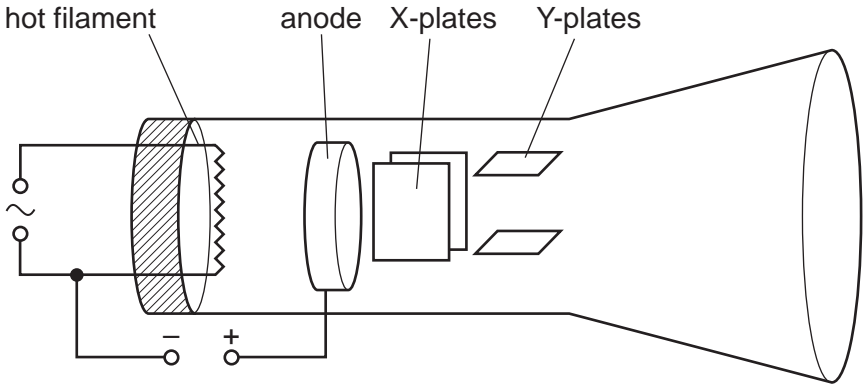

The diagram shows the basic structure of a cathode-ray tube in an oscilloscope.

From which component do the cathode rays start?

A the anode

B the hot filament

C the X-plates

D the Y-plates

37 Which row describes the properties of beta radiation?

	electromagnetic	ionising
A	✓	✓
B	✓	✗
C	✗	✓
D	✗	✗

key
✓ = yes
✗ = no

www.XtremePapers.net

38 Which process is used in a nuclear power station and which nuclear change happens in this process?

	process used	nuclear change
A	fission	heavy nuclei split
B	fission	light nuclei join together
C	fusion	heavy nuclei split
D	fusion	light nuclei join together

39 Electrical energy from a power station is used a long distance away from it.

Which row shows the type of current needed and the device used for efficient transmission?

	type of current	device
A	alternating	dynamo
B	alternating	transformer
C	direct	dynamo
D	direct	transformer

40

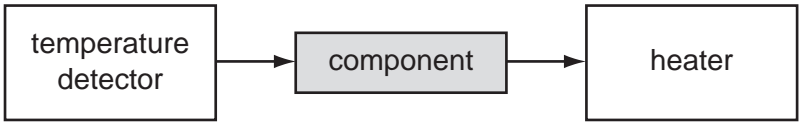

An electronic circuit is used as a temperature detector.

The current in the detector is small. The detector operates a component that allows it to control a larger current in a heater.

Which component is suitable?

A a diode

B a dynamo

C a reed relay

D a transformer

www.XtremePapers.net

BLANK PAGE

www.XtremePapers.net

DATA SHEET
The Periodic Table of the Elements

Group I	Group II											Group III	Group IV	Group V	Group VI	Group VII	Group 0
							1 **H** Hydrogen 1										4 **He** Helium 2
7 **Li** Lithium 3	9 **Be** Beryllium 4											11 **B** Boron 5	12 **C** Carbon 6	14 **N** Nitrogen 7	16 **O** Oxygen 8	19 **F** Fluorine 9	20 **Ne** Neon 10
23 **Na** Sodium 11	24 **Mg** Magnesium 12											27 **Al** Aluminium 13	28 **Si** Silicon 14	31 **P** Phosphorus 15	32 **S** Sulfur 16	35.5 **Cl** Chlorine 17	40 **Ar** Argon 18
39 **K** Potassium 19	40 **Ca** Calcium 20	45 **Sc** Scandium 21	48 **Ti** Titanium 22	51 **V** Vanadium 23	52 **Cr** Chromium 24	55 **Mn** Manganese 25	56 **Fe** Iron 26	59 **Co** Cobalt 27	59 **Ni** Nickel 28	64 **Cu** Copper 29	65 **Zn** Zinc 30	70 **Ga** Gallium 31	73 **Ge** Germanium 32	75 **As** Arsenic 33	79 **Se** Selenium 34	80 **Br** Bromine 35	84 **Kr** Krypton 36
85 **Rb** Rubidium 37	88 **Sr** Strontium 38	89 **Y** Yttrium 39	91 **Zr** Zirconium 40	93 **Nb** Niobium 41	96 **Mo** Molybdenum 42	**Tc** Technetium 43	101 **Ru** Ruthenium 44	103 **Rh** Rhodium 45	106 **Pd** Palladium 46	108 **Ag** Silver 47	112 **Cd** Cadmium 48	115 **In** Indium 49	119 **Sn** Tin 50	122 **Sb** Antimony 51	128 **Te** Tellurium 52	127 **I** Iodine 53	131 **Xe** Xenon 54
133 **Cs** Caesium 55	137 **Ba** Barium 56	139 **La** Lanthanum 57 *	178 **Hf** Hafnium 72	181 **Ta** Tantalum 73	184 **W** Tungsten 74	186 **Re** Rhenium 75	190 **Os** Osmium 76	192 **Ir** Iridium 77	195 **Pt** Platinum 78	197 **Au** Gold 79	201 **Hg** Mercury 80	204 **Tl** Thallium 81	207 **Pb** Lead 82	209 **Bi** Bismuth 83	**Po** Polonium 84	**At** Astatine 85	**Rn** Radon 86
Fr Francium 87	226 **Ra** Radium 88	227 **Ac** Actinium 89 †															

140 **Ce** Cerium 58	141 **Pr** Praseodymium 59	144 **Nd** Neodymium 60	**Pm** Promethium 61	150 **Sm** Samarium 62	152 **Eu** Europium 63	157 **Gd** Gadolinium 64	159 **Tb** Terbium 65	162 **Dy** Dysprosium 66	165 **Ho** Holmium 67	167 **Er** Erbium 68	169 **Tm** Thulium 69	173 **Yb** Ytterbium 70	175 **Lu** Lutetium 71
232 **Th** Thorium 90	**Pa** Protactinium 91	238 **U** Uranium 92	**Np** Neptunium 93	**Pu** Plutonium 94	**Am** Americium 95	**Cm** Curium 96	**Bk** Berkelium 97	**Cf** Californium 98	**Es** Einsteinium 99	**Fm** Fermium 100	**Md** Mendelevium 101	**No** Nobelium 102	**Lr** Lawrencium 103

*58-71 Lanthanoid series
†90-103 Actinoid series

Key

a	
X	a = relative atomic mass
	X = atomic symbol
b	b = proton (atomic) number

The volume of one mole of any gas is 24 dm^3 at room temperature and pressure (r.t.p.).

Permission to reproduce items where third-party owned material protected by copyright is included has been sought and cleared where possible. Every reasonable effort has been made by the publisher (UCLES) to trace copyright holders, but if any items requiring clearance have unwittingly been included, the publisher will be pleased to make amends at the earliest possible opportunity.

University of Cambridge International Examinations is part of the Cambridge Assessment Group. Cambridge Assessment is the brand name of University of Cambridge Local Examinations Syndicate (UCLES), which is itself a department of the University of Cambridge.

© UCLES 2011

www.XtremePapers.net