UNIVERSITY OF CAMBRIDGE INTERNATIONAL EXAMINATIONS
International General Certificate of Secondary Education

CANDIDATE NAME	

CENTRE NUMBER						CANDIDATE NUMBER				

COMBINED SCIENCE **0653/05**

Paper 5 Practical Test **May/June 2009**

1 hour 30 minutes

Candidates answer on the Question Paper.

Additional Materials: As listed in Instructions to Supervisors.

READ THESE INSTRUCTIONS FIRST

Write your Centre number, candidate number and name on all the work you hand in.
Write in dark blue or black pen.
You may use a pencil for any diagrams, graphs or rough working.
Do not use staples, paper clips, highlighters, glue or correction fluid.
DO **NOT** WRITE IN ANY BARCODES.

Answer **all** questions.
Chemistry practical notes for this paper are printed on page 8.

At the end of the examination, fasten all your work securely together.
The number of marks is given in brackets [ ] at the end of each question or part question.

For Examiner's Use	
1	
2	
3	
Total	

This document consists of **8** printed pages.

© UCLES 2009

UNIVERSITY of CAMBRIDGE International Examinations

www.Students-Resource.com

For Examiner's Use

1

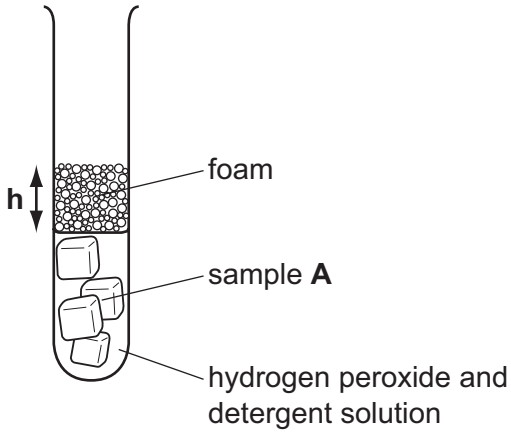

Fig. 1.1

Take care when using hydrogen peroxide. If it gets onto your skin or in your eyes wash it off immediately with cold water.

Hydrogen peroxide is produced in living cells during chemical reactions. It is poisonous if it is not removed quickly. The enzyme catalase is also found in living cells. It speeds up the breakdown of hydrogen peroxide to produce oxygen gas.

The experiment is to compare the activity of catalase in different tissues. You will use tissue **A**, which is potato, and tissue **B**. When the tissue is added to hydrogen peroxide solution, the oxygen given out is trapped in a foam as shown in Fig. 1.1. The height of foam, **h**, shows the activity of the catalase.

(a)

- Measure 10 cm^3 hydrogen peroxide into a large test-tube.
- Add 2 drops of detergent.
- Prepare 2 cubes of sample **A** of side 1 cm length. Cut each cube in half so that you have four equal pieces.
- Add the pieces to the test-tube and immediately start the timer.
- Measure the height, **h**, of the foam after one minute and every minute for 5 minutes.
- Enter your readings in Fig. 1.2.

Repeat the complete procedure with tissue **B**.

time / mins	height of foam **h** / mm	
	tissue **A**	tissue **B**
0	0	0
1		
2		
3		
4		
5		

Fig. 1.2

[2]

The same experiment was carried out earlier with a sample of an animal's liver, tissue **C**. These results are plotted on Fig. 1.3.

www.Students-Resource.com

(b)

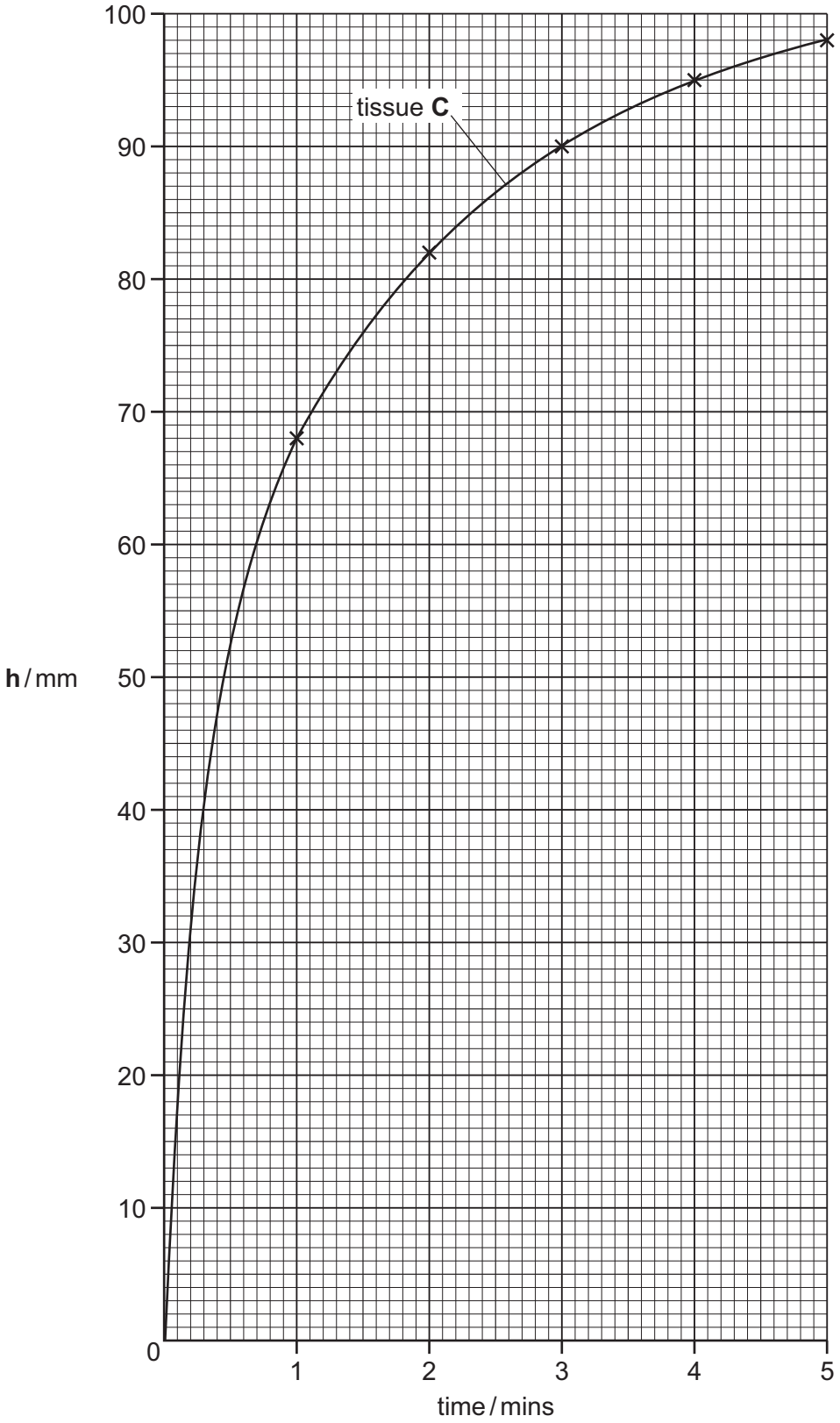

Fig. 1.3

Using the results for tissue **A** plot the height of foam, **h**, against time on Fig. 1.3.

Draw a smooth curve through the points and label the line **A**.
On the same grid plot the results for tissue **B** and label the curve. [4]

For Examiner's Use

www.Students-Resource.com

For Examiner's Use

(c) **(i)** In which tissue, **A**, **B** or **C** was the catalase most active?

.....

How did you decide? .....

..... [2]

(ii) Suggest how the activity of tissue **C** helps the animal.

.....

..... [2]

© UCLES 2009

www.Students-Resource.com

For Examiner's Use

2 Divide the solid **P** into three roughly equal parts.

(a) Describe the appearance of solid **P**.

..... [1]

(b) **(i)** Place a portion of solid **P** on a piece of porcelain and heat it strongly.

Observe and record any change in the space below. Allow the residue to cool.

observation ..... [1]

(ii) Transfer the residue to a test-tube. Add about 2 cm^3 of dilute hydrochloric acid and warm gently. Allow the mixture to cool. Add water to nearly fill the tube.

Record all your observations.

observations .....

.....

..... [3]

(c) Place a fresh portion of solid **P** in the large test-tube. Add about 10 cm^3 of dilute sulfuric acid. Heat until just boiling and place in the rack to cool. When the mixture is cool enough to handle, filter it and collect the filtrate for use later.

(i) Describe the appearance of the residue in the filter paper and the appearance of the filtrate.

residue .....

filtrate ..... [2]

(ii) Place about 2 cm^3 of the cooled filtrate in a test-tube. Add a small portion of the zinc powder. Shake the test-tube and contents and stand in the rack. Observe the contents after a minute or two.

Record all your observations.

observations .....

.....

..... [2]

(d) Name the cation in solid **P**.

name of cation ..... [1]

www.Students-Resource.com

For Examiner's Use

3

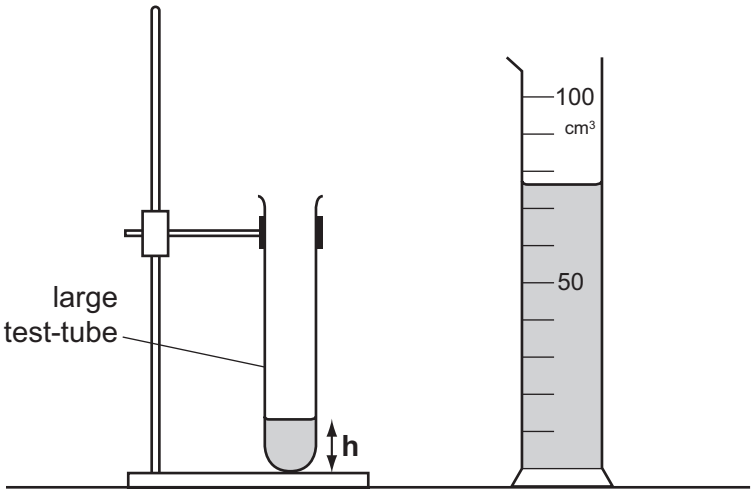

You are going to find the internal diameter, **d**, of the large test-tube provided.

(a)

- Fill the measuring cylinder with water to the 100 cm^3 mark.
- Clamp the test-tube vertically.
- Add water from the measuring cylinder until the test-tube is about one-fifth full.
- Measure to the nearest millimetre the height, **h**, of the water level above the base of the test-tube. Record it in Fig. 3.1.
- Record the reading, **V**, of the water left in the measuring cylinder.

h / mm	**V** / cm^3	(100 – **V**) / cm^3

Fig. 3.1

[3]

(b) (i) Add another portion (about 10 cm^3) of water from the measuring cylinder to the test-tube. Measure and record the new height, **h**, and the reading, **V**, of the water left in the measuring cylinder.

(ii) Repeat **(i)** to obtain three further sets of readings of **h** and **V**. For the last reading the test-tube should be about three quarters full.

Record your readings in Fig. 3.1.

(c) Complete Fig. 3.1 by calculating the values of (100 – **V**) [1]

www.Students-Resource.com

For Examiner's Use

(d)

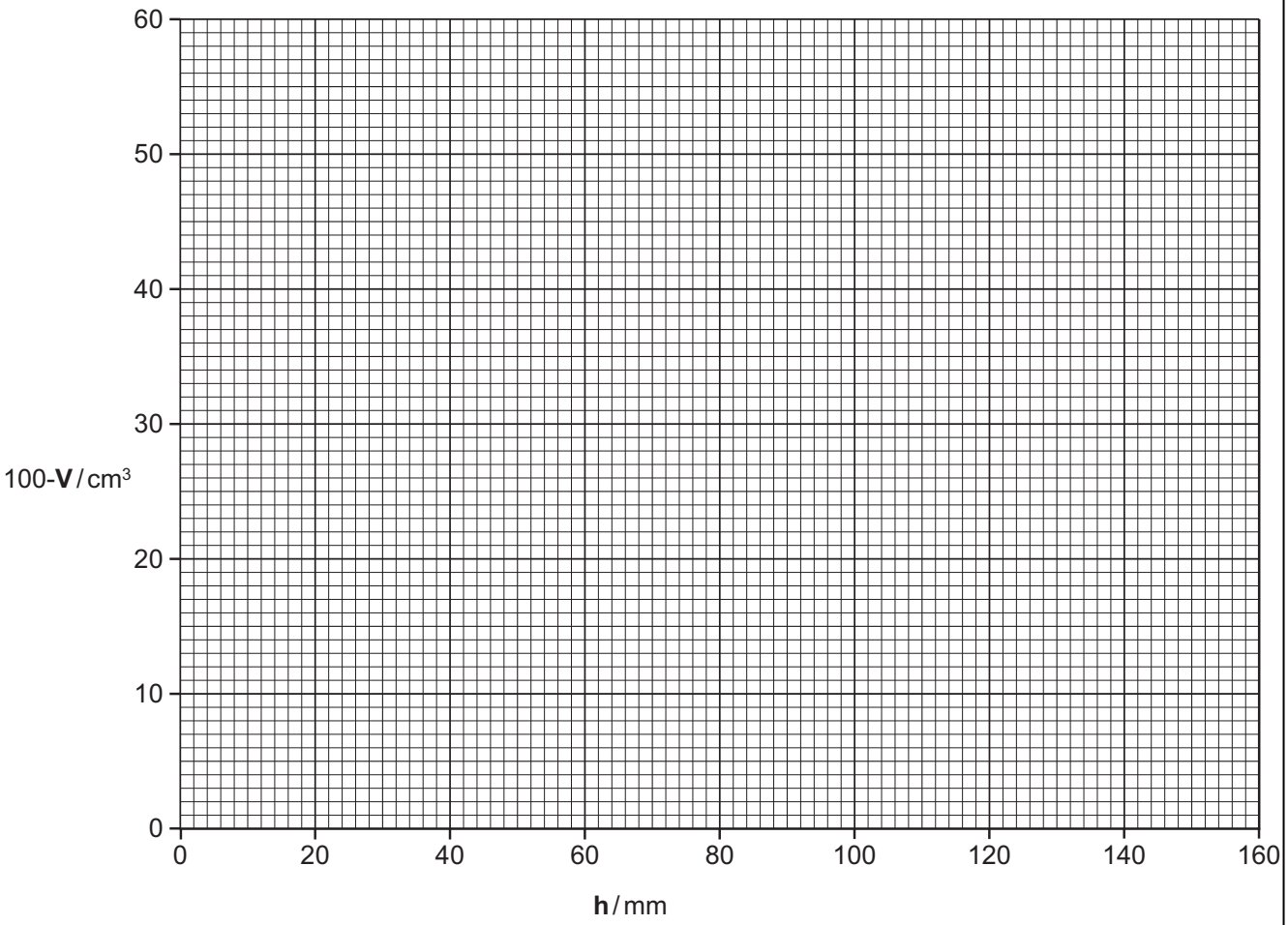

On the grid provided, plot a graph of (100 – **V**) on the vertical axis against **h**.

Draw the best straight line through your points. [2]

(e) Use your graph to find the volume, **Vw**, of water between the heights **h** = 30 mm and **h** = 100 mm.

Show on your graph how you did this.

Vw = ... cm^3 [2]

(f) Calculate the internal diameter, **d**, of the tube using the equation

$$\mathbf{d} = \frac{\sqrt{\mathbf{Vw}}}{0.24}$$

d = ... mm [2]

www.Students-Resource.com

CHEMISTRY PRACTICAL NOTES

Test for anions

anion	*test*	*test result*
carbonate (CO_3^{2-})	add dilute acid	effervescence, carbon dioxide produced
chloride (Cl^-) [in solution]	acidify with dilute nitric acid, then add aqueous silver nitrate	white ppt.
nitrate (NO_3^-) [in solution]	add aqueous sodium hydroxide then aluminium foil; warm carefully	ammonia produced
sulfate (SO_4^{2-}) [in solution]	acidify then add aqueous barium chloride *or* aqueous barium nitrate	white ppt.

Test for aqueous cations

cation	*effect of aqueous sodium hydroxide*	*effect of aqueous ammonia*
ammonium (NH_4^+)	ammonia produced on warming	-
copper(II) (Cu^{2+})	light blue ppt., insoluble in excess	light blue ppt., soluble in excess giving a dark blue solution
iron(II) (Fe^{2+})	green ppt., insoluble in excess	green ppt., insoluble in excess
iron(III) (Fe^{3+})	red-brown ppt., insoluble in excess	red-brown ppt., insoluble in excess
zinc (Zn^{2+})	white ppt., soluble in excess giving a colourless solution	white ppt., soluble in excess giving a colourless solution

Test for gases

gas	*test and test results*
ammonia (NH_3)	turns damp red litmus paper blue
carbon dioxide (CO_2)	turns limewater milky
chlorine (Cl_2)	bleaches damp litmus paper
hydrogen (H_2)	“pops” with a lighted splint
oxygen (O_2)	relights a glowing splint

Permission to reproduce items where third-party owned material protected by copyright is included has been sought and cleared where possible. Every reasonable effort has been made by the publisher (UCLES) to trace copyright holders, but if any items requiring clearance have unwittingly been included, the publisher will be pleased to make amends at the earliest possible opportunity.

University of Cambridge International Examinations is part of the Cambridge Assessment Group. Cambridge Assessment is the brand name of University of Cambridge Local Examinations Syndicate (UCLES), which is itself a department of the University of Cambridge.

© UCLES 2009

www.Students-Resource.com