UNIVERSITY OF CAMBRIDGE INTERNATIONAL EXAMINATIONS
International General Certificate of Secondary Education

CANDIDATE NAME	

CENTRE NUMBER						CANDIDATE NUMBER				

* 2 6 1 4 6 3 2 2 9 5 *

BIOLOGY **0610/06**

Paper 6 Alternative to Practical **May/June 2009**

1 hour

Candidates answer on the Question Paper

No Additional Materials are required.

READ THESE INSTRUCTIONS FIRST

Write your Centre number, candidate number and name on all the work you hand in.
Write in dark blue or black pen.
You may use a pencil for any diagrams or graphs.
Do not use staples, paper clips, highlighters, glue or correction fluid.
DO **NOT** WRITE IN ANY BARCODES.

Answer **all** questions.
At the end of the examination, fasten all your work securely together.
The number of marks is given in brackets [ ] at the end of each question or part question.

For Examiner's Use	
1	
2	
3	
Total	

This document consists of **9** printed pages and **3** blank pages.

© UCLES 2009

UNIVERSITY of CAMBRIDGE International Examinations

[Turn over

www.Students-Resource.com

For Examiner's Use

1

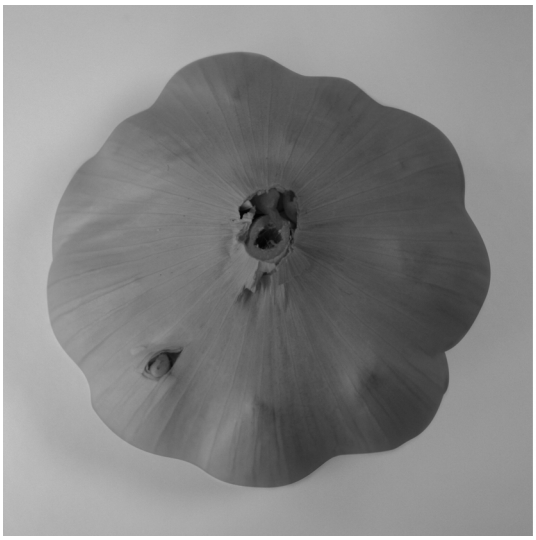

Fig.1.1a

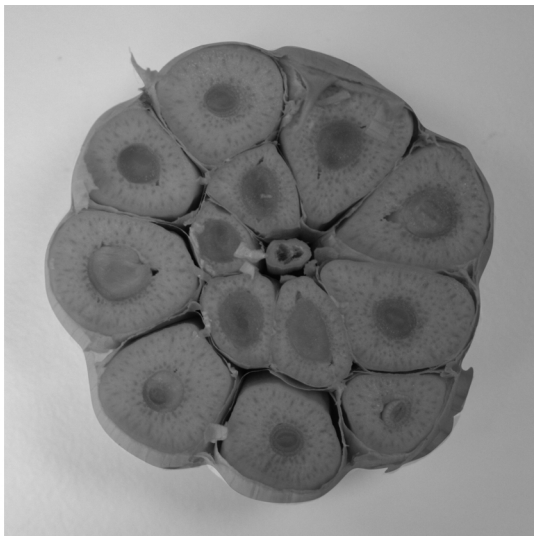

Fig.1.1b

Fig.1.1a shows a whole garlic bulb and Fig.1.1b shows a section with many 'cloves' arranged around a central stem.

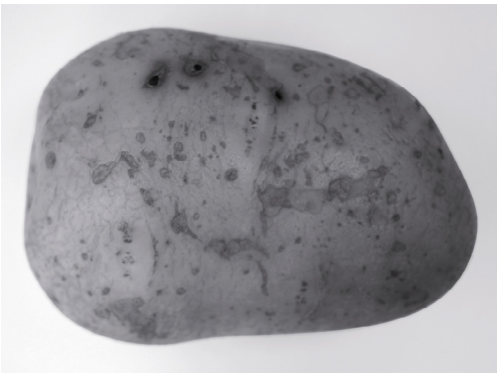

Fig. 1.2a shows a whole potato and Fig. 1.2b shows a section of the potato stem tuber.

Fig.1.2a

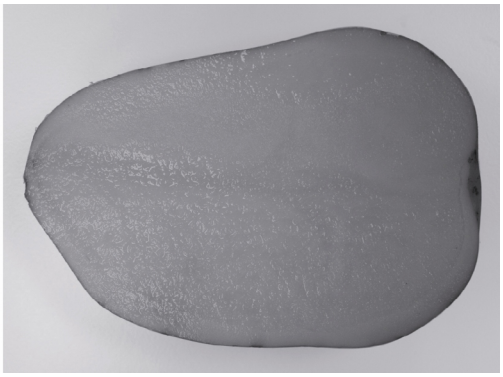

Fig.1.2b

www.Students-Resource.com

(a) Make a large, labelled drawing of Fig. 1.1b. to show the section of the garlic bulb.

For Examiner's Use

[5]

(b) **(i)** Compare **one** visible similarity between the garlic bulb and the potato tuber.

.....

..... [1]

(ii) Describe **two** visible differences between the garlic bulb and the potato tuber.

.....

.....

.....

..... [2]

www.Students-Resource.com

For Examiner's Use

(c) Describe how you would carry out tests on the garlic and the potato to compare the starch content and the reducing sugar content. Include any necessary safety precautions.

starch .....

.....

.....

.....

reducing sugar .....

.....

.....

.....

.....

..... [6]

[Total: 14]

www.Students-Resource.com

For Examiner's Use

2 As the heart pumps blood around the human body, a pulse may be felt at certain sites, such as the one shown in Fig. 2.1.

(a)

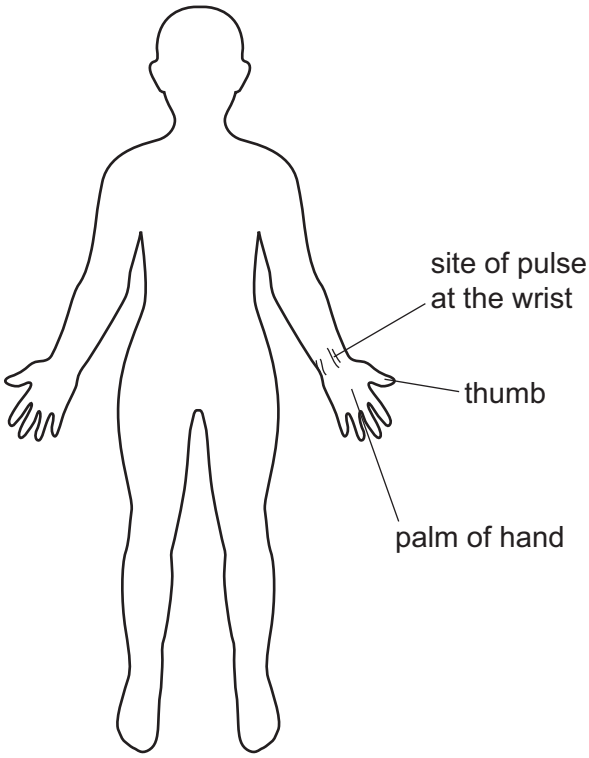

Fig. 2.1

(i) Label on Fig. 2.1, **one** other site where a pulse may be felt.

[1]

(ii) Suggest why it is possible to feel the pulse at these sites.

.....

..... [2]

www.Students-Resource.com

For Examiner's Use

(b) A student counted the number of pulses felt in 15 seconds at the site shown on their wrist. The student did this three times.

The results are recorded in Table 2.1.

Table 2.1

	pulses per 15 seconds	pulses per minute
1st count	18	
2nd count	19	
3rd count	17	
mean		

(i) Complete the righthand column in Table 2.1 to show the number of pulses per minute for each count and the mean pulses per minute. [2]

(ii) Explain why it is advisable to repeat readings at least three times.

.....

..... [1]

(iii) State **two** factors that may affect heart rate. For each factor explain its effect on heart rate.

factor	explanation
1	....
2	....

[4]

www.Students-Resource.com

BLANK PAGE

QUESTION 2 CONTINUES ON PAGE 8

www.Students-Resource.com

For Examiner's Use

(c) Body mass and heart rates for a number of different mammals are shown in Table 2.2.

Table 2.2

mammal	body mass / kg	heart rate / beats per minute
rabbit	1.0	200
cat	1.5	150
dog	5.0	90
human	60.0	
horse	1200.0	44
elephant	5000.0	30

Copy the mean pulses per minute from Table 2.1 into Table 2.2.

www.Students-Resource.com

(i)

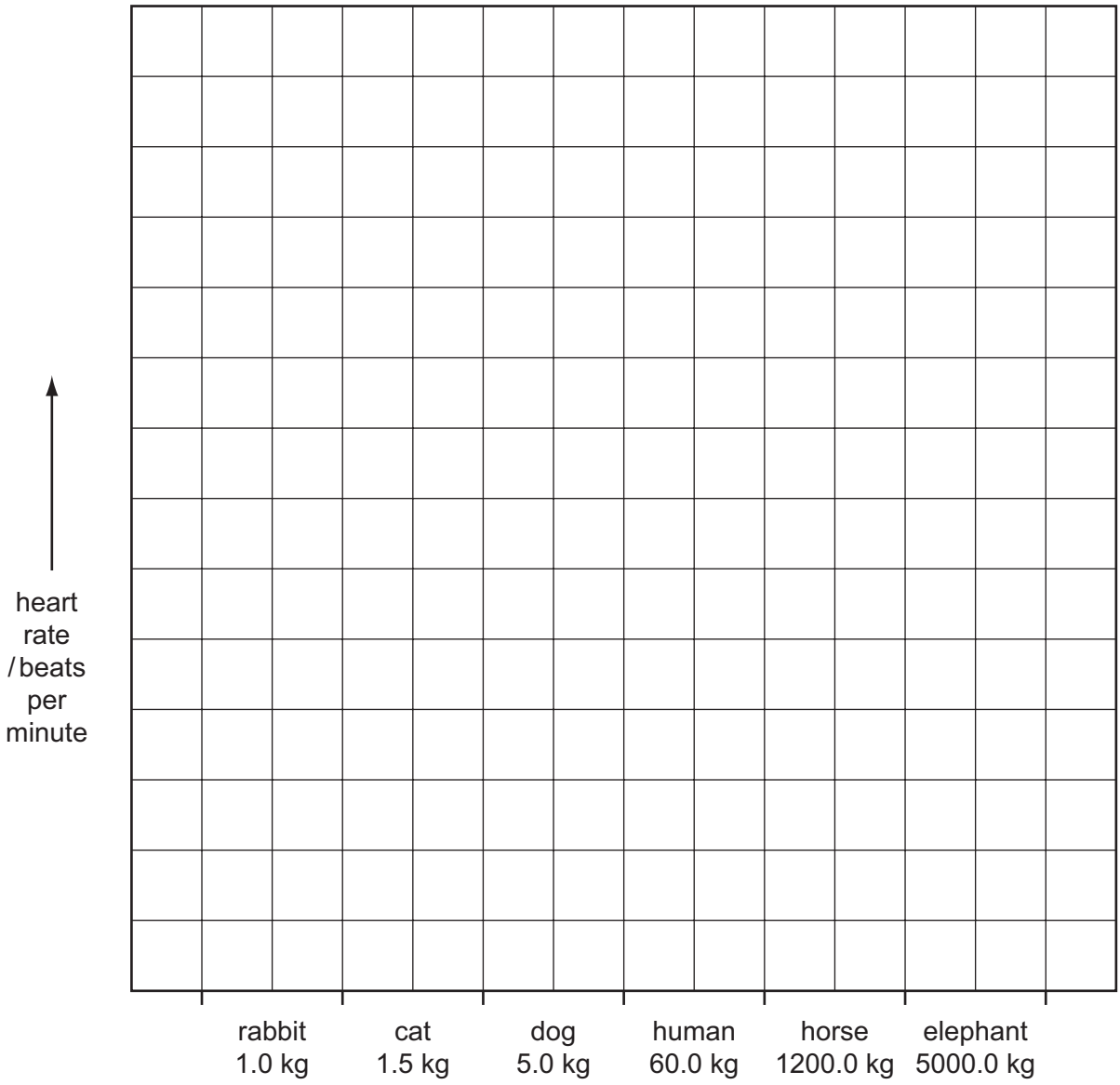

Plot the data in a bar chart to show heart rate for all six mammals.

[5]

(ii) Describe the general trend shown by this data plotted on the bar chart.

.....

..... [1]

(d) An elephant can live for 70 years, a cat for 15 years and a rabbit for 9 years.

Suggest how heart rate and body mass might affect life expectancy of mammals.

..... [1]

[Total: 17]

www.Students-Resource.com

For Examiner's Use

3

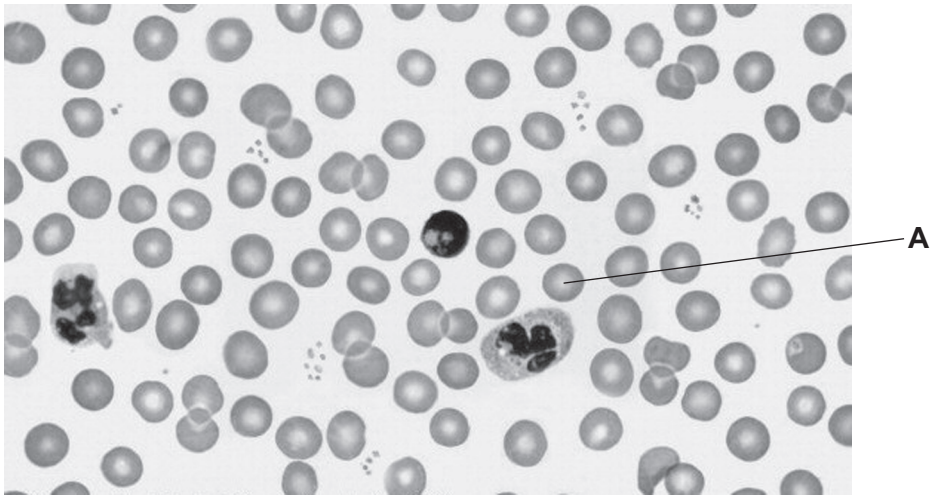

Fig. 3.1 shows a photomicrograph of a human blood smear.

Magnification ×800

Fig. 3.1

(a) **(i)** On Fig. 3.1, draw label lines and name **three** different types of blood cell. [3]

(ii) Name **two** parts of the blood that can pass through the capillary walls.

1. .....

2. ..... [2]

(b) **(i)** Measure the diameter of the blood cell labelled **A**.

.....mm [1]

(ii) The photomicrograph has been enlarged by x 800, calculate the actual size of cell **A**.

show your working

actual size of cell **A** ..... [2]

(iii) State the function of cell **A**.

.....

..... [1]

[Total: 9]

www.Students-Resource.com

BLANK PAGE

www.Students-Resource.com

BLANK PAGE

Permission to reproduce items where third-party owned material protected by copyright is included has been sought and cleared where possible. Every reasonable effort has been made by the publisher (UCLES) to trace copyright holders, but if any items requiring clearance have unwittingly been included, the publisher will be pleased to make amends at the earliest possible opportunity.

University of Cambridge International Examinations is part of the Cambridge Assessment Group. Cambridge Assessment is the brand name of University of Cambridge Local Examinations Syndicate (UCLES), which is itself a department of the University of Cambridge.

www.Students-Resource.com