N13/3/GEOGR/HP2/ENG/TZ0/XX/Q

88135202

International Baccalaureate®
Baccalauréat International
Bachillerato Internacional

GEOGRAPHY
HIGHER LEVEL
PAPER 2

Friday 15 November 2013 (morning)

2 hours

INSTRUCTIONS TO CANDIDATES

- Do not open this examination paper until instructed to do so.
- Answer three questions. Each question is worth *[20 marks]*.
- Each question must be selected from a different optional theme, A – G.
- Do not answer two questions on the same optional theme.
- Use case studies, examples, maps and/or diagrams where relevant.
- A copy of the Geography Paper 2 Resources Booklet is required for this paper.
- The maximum mark for this examination paper is *[60 marks]*.

© International Baccalaureate Organization 2013

*Answer **three** questions. Each question must be selected from a different optional theme. (Do not answer two questions on the same optional theme.)*

Wherever possible, answers should include case studies and examples, and where relevant, large, well drawn maps and diagrams.

Optional Theme A — Freshwater – issues and conflicts

1.

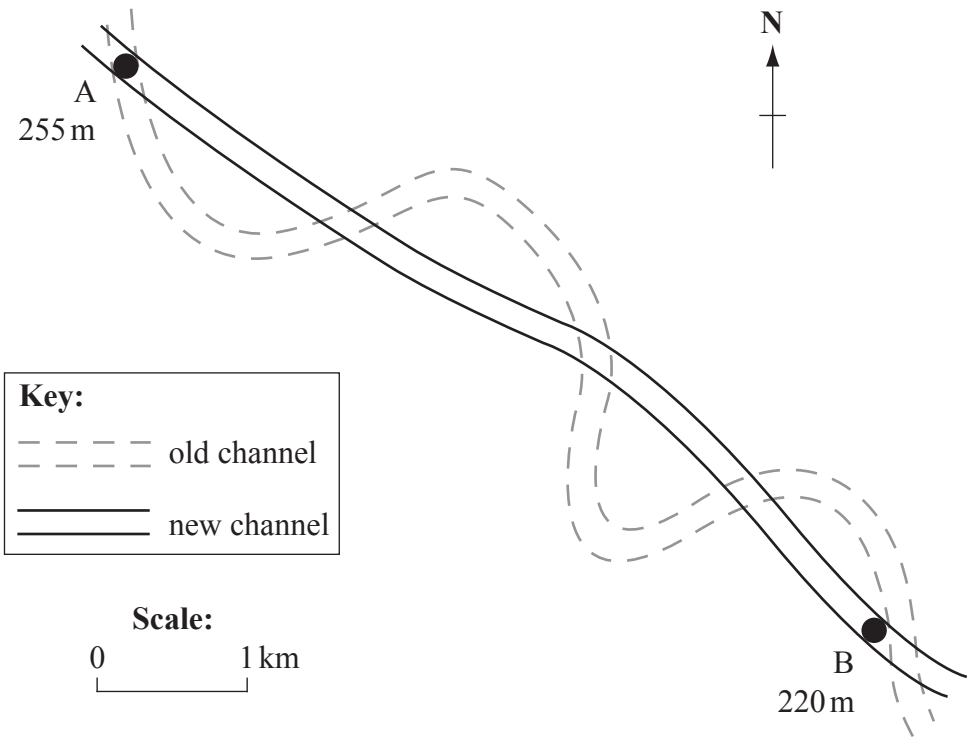

The diagram shows the changes in a river channel following implementation of a management strategy.

(a) Define the term *stream discharge*. *[2]*

(b) (i) State the direction towards which the river is flowing at B. *[1]*

(ii) State **three** changes to the river channel that result from this management strategy. *[3]*

(iii) Explain **one** benefit **and one** problem for people that might result from this management strategy. *[2+2]*

(c) Examine the benefits **and** problems of different river management strategies (**other than** that shown in the diagram). *[10]*

2.

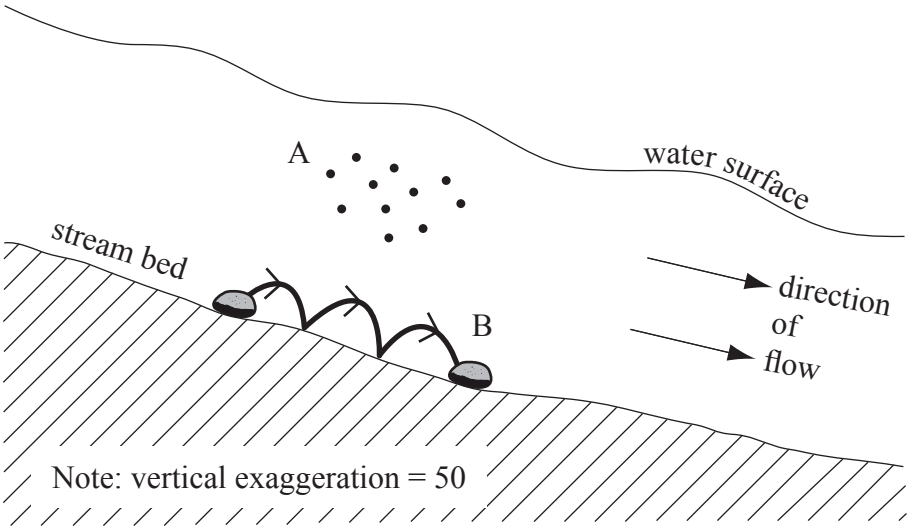

The diagram shows two transport processes that operate in a river channel.

(a) Identify **and** describe process A **and** process B shown in the diagram. *[2+2]*

(b) Draw a labelled diagram to show the main input, outputs, transfers and stores of the hydrological cycle for an **un-vegetated** drainage basin. *[6]*

(c) "Of all the impacts of agriculture on water quality, salinization is the most damaging." Discuss this statement. *[10]*

Optional Theme B — Oceans and their coastal margins

3. *If you choose to answer this question refer to the map on page 2 in the Resources Booklet.* ***Note:*** *refer* ***only*** *to the map (****not*** *the satellite image).*

The map shows the Cape Hatteras area of the east coast of the USA.

(a) Using map evidence, describe **two** depositional landforms found on this coastline. *[2+2]*

(b) Explain how **one** geopolitical conflict has developed in relation to a **named** oceanic resource. *[6]*

(c) "The fishing industry can never be sustainable." Discuss this statement. *[10]*

4. (a) Define the term *exclusive economic zone*. *[2]*

(b) Briefly describe what is meant by continental shelf. *[2]*

(c) Explain the environmental **and** economic value of mangrove swamps. *[3+3]*

(d) Discuss the conflicts that occur from attempts to manage coastal hazards. *[10]*

Optional Theme C — Extreme environments

5. The table shows climate data for Timbuktu, Mali (an extreme environment).

Table removed for copyright reasons

(a) Question removed for copyright reasons *[4]*

(b) With reference to a **named** hot, arid environment, explain **two** geographic factors (**other than** climate) that can make them extreme. *[6]*

(c) Contrast the landforms that result from erosional and depositional glacial processes. *[10]*

6. (a) (i) Define the term *aridity*. *[2]*

(ii) Define the term *infertility.* *[2]*

(b) Explain **three** factors, **other than** aridity and infertility, that affect the sustainability of human activities in extreme environments. *[2+2+2]*

(c) "Periglacial areas offer more opportunities for human activities than hot, arid areas." Discuss this statement. *[10]*

Blank page

Optional Theme D — Hazards and disasters – risk assessment and response

7. *If you choose to answer this question refer to the map **and** satellite image on page 2 in the Resources Booklet.*

The map shows the Cape Hatteras area of the east coast of the USA. The satellite image shows Hurricane Irene (2011), a few days before it reached Cape Hatteras.

(a) (i) State the height in metres of the highest point west of gridline 35. *[1]*

(ii) State the four-figure grid reference for the square in which this point is located. *[1]*

(iii) State the shortest distance by road, in kilometres, between the school and the ferry at Cupola. *[2]*

(b) **Using map evidence only**, explain why the inhabitants of this area were particularly vulnerable to the impacts of Hurricane Irene. *[6]*

(c) "The level of economic development is **not** the main factor affecting the impact of a tectonic hazard event on a community." Discuss this statement, with reference to **either** earthquakes **or** volcanoes. *[10]*

8. (a) (i) Describe what is meant by hazard risk. *[2]*

(ii) Describe what is meant by vulnerability to hazards. *[2]*

(b) Explain how building design and land-use planning can limit the potential damage from one **named** hazard type. *[6]*

(c) "The faster the speed of onset, the greater the impact of the hazard event." Discuss this statement, with reference to examples. *[10]*

Optional Theme E — Leisure, sport and tourism

9. (a) (i) Define the term *leisure*. *[1]*

(ii) Define the term *tourism*. *[1]*

(b) Suggest **two** reasons why demand for international tourist services has increased rapidly in recent decades. *[2+2]*

(c) Explain **two** ways in which environmental damage from tourism has been minimized in **one named** city or large town. *[2+2]*

(d) Examine the view that tourism offers a guaranteed route towards economic development for low-income countries. *[10]*

10. The three maps show the catchment areas (illustrated by visitor "trip lines") for three different sport and recreational facilities located in the settlements of a region.

Map A – youth clubs

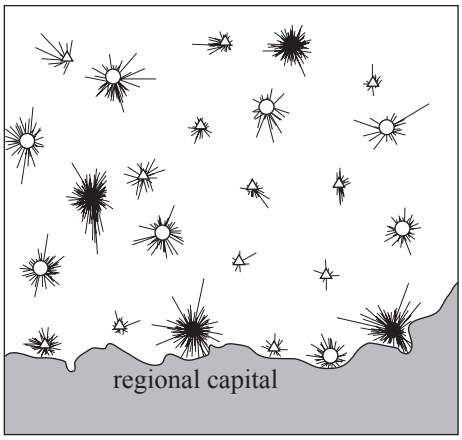

Map B – golf courses

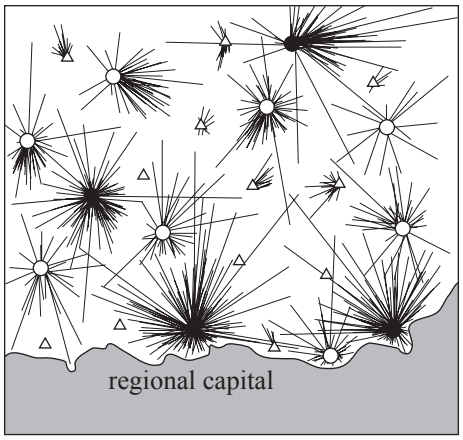

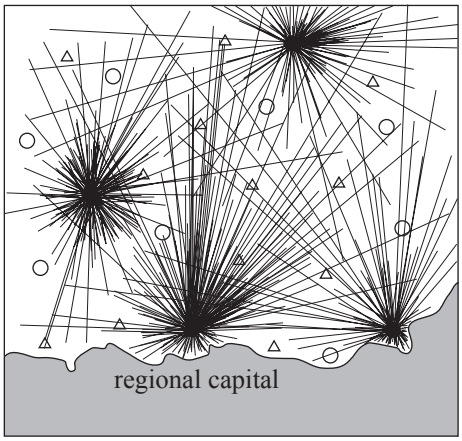

Map C – ?

Key:
● City
○ Large town
△ Small town

Scale:
0 50 km

(a) Identify **two** possible sport or recreational facilities that Map C might be showing. *[2]*

(b) Analyse the maps for evidence of a leisure hierarchy. *[4]*

(c) Explain **two** ways in which ecotourism is a sustainable industry. *[2+2]*

(d) "Leisure, sports and tourism bring more problems than benefits to urban areas." Discuss this statement. *[10]*

Optional Theme F — The geography of food and health

11.

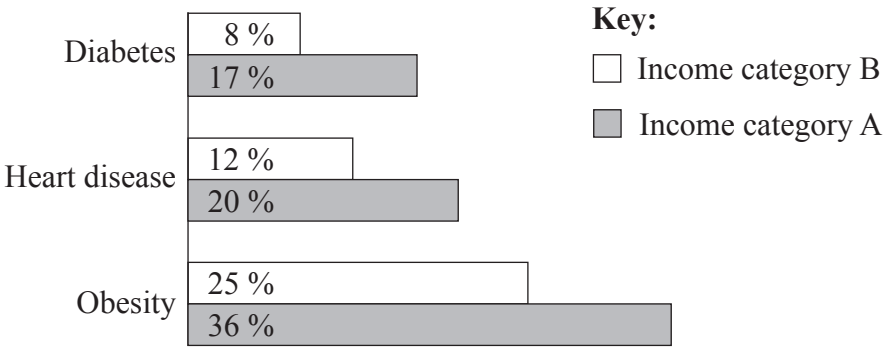

The graph shows the percentages of people, aged 55 to 64, experiencing three major health-related conditions in a developed country.

[Source: J Banks, M Marmot, Z Oldfield, JP Smith, *New Scientist*, 17 July 2010. Original data from the *Journal of the American Medical Association* (JAMA), "Disease and disadvantage in the United States and in England," **295**(17): pages 2037–2045, 3 May 2006]

(a) (i) State which income category is likely to represent the wealthier individuals in this country, and justify your choice. *[1+1]*

(ii) State which of the three health conditions shown on the graph is most related to income category, and justify your choice. *[1+1]*

(b) Using examples of diseases, distinguish between diseases of affluence and diseases of poverty. *[6]*

(c) To what extent was **one** recent **named** famine caused by crop failure? *[10]*

12.

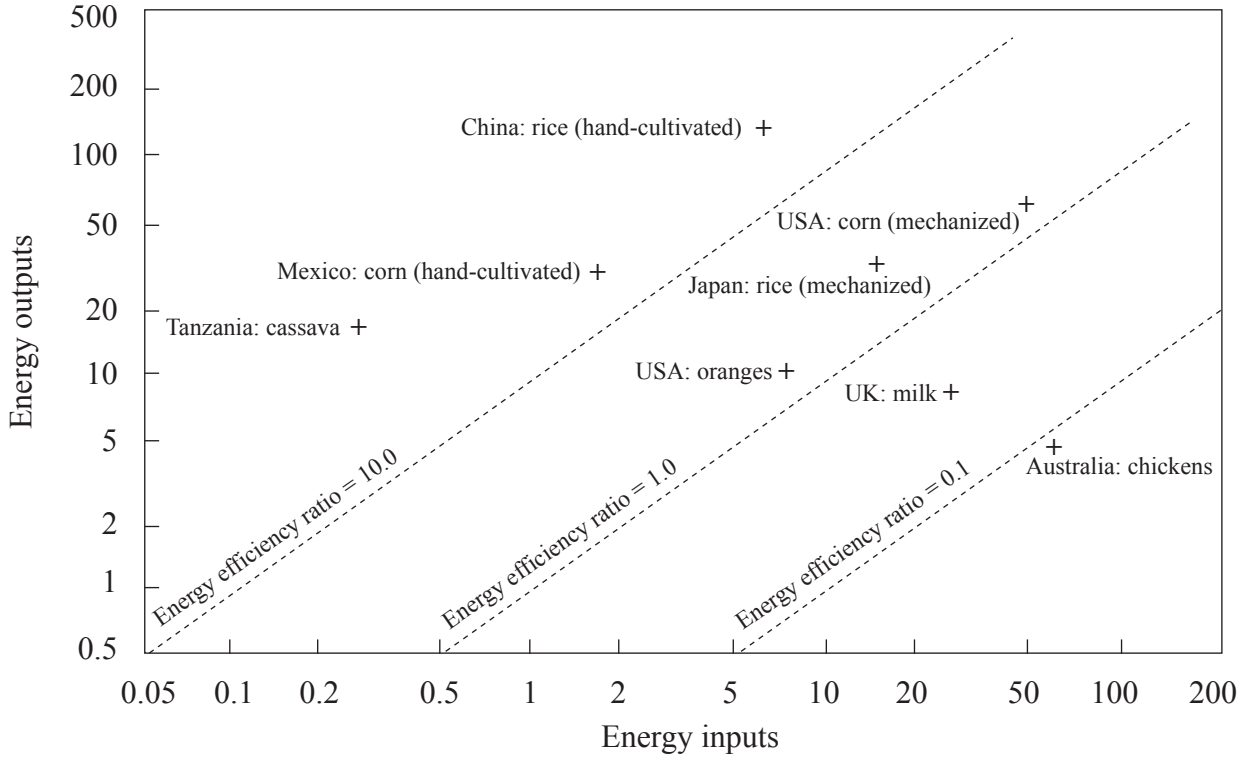

The graph shows the energy inputs and outputs for a number of different farming systems (the units are gigajoules per hectare per year).

[Source: Reprinted from *Food Policy*, volume 1, Gerald Leach, Energy and food production, 1975, with permission from Elsevier]

(a) (i) Identify the farming system shown on the graph which has the highest energy output. *[1]*

(ii) Identify the farming system which has the highest energy efficiency ratio. *[1]*

(b) Referring to the graph, suggest how mechanization contributes to the different energy flows (inputs and outputs) for rice farming systems shown in China and Japan. *[4]*

(c) Explain **two** changes in agriculture, **other than** mechanization, that have helped to boost food production in some areas. *[2+2]*

(d) "Free trade is more important than food aid in helping to solve (alleviate) food shortages." Discuss this statement. *[10]*

Optional Theme G — Urban environments

13.

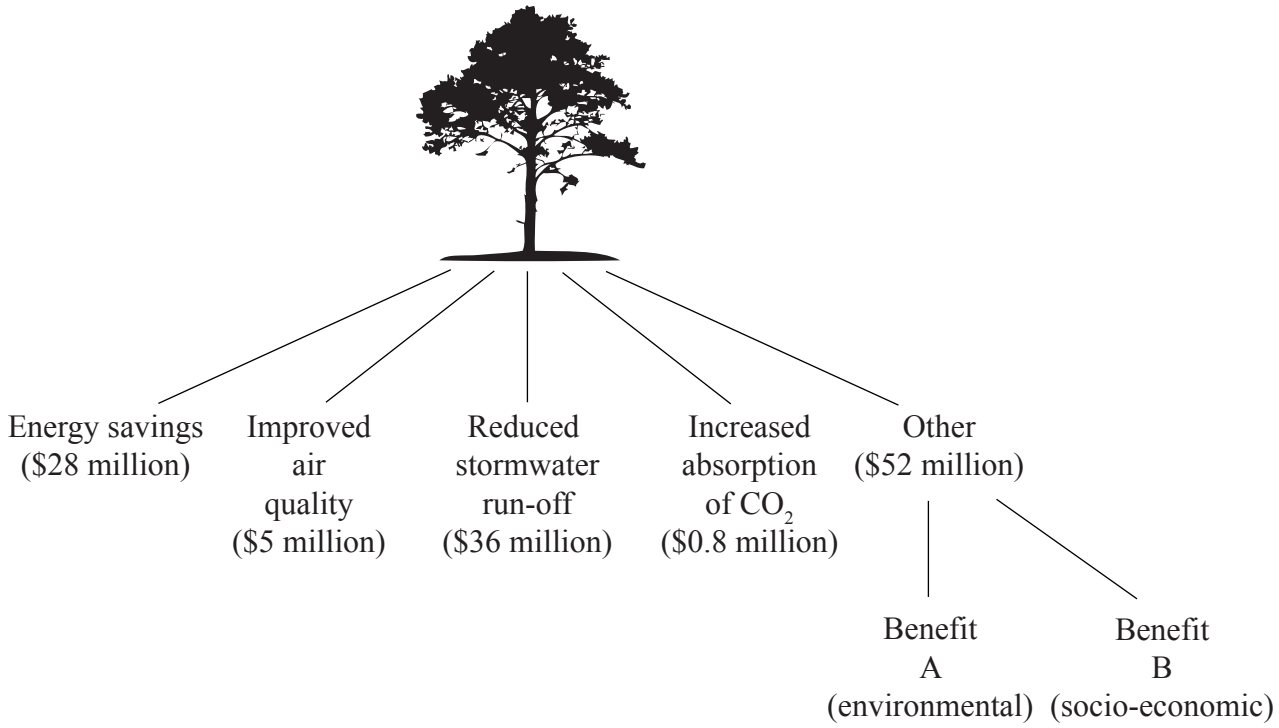

The diagram shows the ways in which urban trees help to reduce environmental and social stress for the inhabitants of a major city. The numbers are the estimated annual value of the benefits, in US dollars (US$).

[Source: adapted from "Tree Count Results"; New York City Department of Parks & Recreation, 2006, http://www.nycgovparks.org]

(a) Identify what Benefit A (environmental) and Benefit B (socio-economic) might be. *[1+1]*

(b) (i) Define the term *urban ecological footprint*. *[2]*

(ii) Explain how **one** of the benefits named on the diagram (excluding "Other") would reduce the city's ecological footprint. *[2]*

(c) Explain how human activity in cities may result in an urban heat island effect. *[4]*

(d) Examine the reasons why economic activities (such as retailing, service and/or manufacturing industries) sometimes change location within an urban area. *[10]*

14. The table shows the 21 megacities in the world in 2010 and their predicted rate of population growth between 2010 and 2025.

Rank	Megacity	Country	% change in population 2010–2025
1	Tokyo	Japan	1
2	Delhi	India	29
3	São Paulo	Brazil	7
4	Mumbai (Bombay)	India	29
5	Mexico City	Mexico	6
6	New York-Newark	USA	6
7	Shanghai	China	21
8	Kolkata (Calcutta)	India	29
9	Dhaka	Bangladesh	43
10	Karachi	Pakistan	43
11	Buenos Aires	Argentina	5
12	Los Angeles (including Long Beach-Santa Ana)	USA	7
13	Beijing	China	21
14	Rio de Janeiro	Brazil	6
15	Manila	Philippines	28
16	Osaka-Kobe	Japan	0
17	Cairo (Al-Qahirah)	Egypt	23
18	Lagos	Nigeria	49
19	Moscow (Moskva)	Russian Federation	1
20	Istanbul	Turkey	15
21	Paris	France	4

[Source: United Nations, "World Urbanization Prospects, the 2009 revision", http://esa.un.org March 2010]

(a) State which megacity is predicted to grow most rapidly. *[1]*

(b) Describe the global distribution of the megacities listed in the table. *[3]*

(c) Using examples, explain why some large urban areas have much higher population growth rates than others. *[6]*

(d) "Sustainable strategies in cities can only succeed when cities have zero population growth." Using examples, discuss this statement. *[10]*