M11/3/GEOGR/HP2/ENG/TZ0/XX/Q

22115202

International Baccalaureate®
Baccalauréat International
Bachillerato Internacional

GEOGRAPHY
HIGHER LEVEL
PAPER 2

Friday 6 May 2011 (morning)

2 hours

INSTRUCTIONS TO CANDIDATES

- Do not open this examination paper until instructed to do so.
- Answer three questions.
- Each question must be selected from a different optional theme, A – G.
- Do not answer two questions on the same optional theme.
- Use case studies, examples, maps and/or diagrams where relevant.

© International Baccalaureate Organization 2011

Blank page

*Answer **three** questions. Each question must be selected from a different optional theme. (Do not answer two questions on the same optional theme.)*

Wherever possible, answers should include case studies and examples, and where relevant, large, well drawn maps and diagrams.

Optional Theme A — Freshwater – issues and conflicts

1. *If you choose to answer this question refer to the diagram on page 3 in the Resources Booklet.*

The diagram shows the main features of the hydrological cycle.

(a) Describe **two** conditions at point A which would make infiltration rates higher than at point B. *[2×2 marks]*

(b) Explain the consequences of a decrease in the amount of water stored in ice in the hydrological cycle at any stage. *[6 marks]*

(c) "Strategies adopted to meet the competing demands for water are not always effective." Discuss this statement with reference to **one** named river basin. *[10 marks]*

2. (a) Draw a labelled diagram to show the main features of an artesian basin. *[4 marks]*

(b) Explain the environmental impacts caused by groundwater abstraction. *[6 marks]*

(c) Evaluate the success of the management strategies used in **one** named wetland area. *[10 marks]*

Optional Theme B — Oceans and their coastal margins

3.

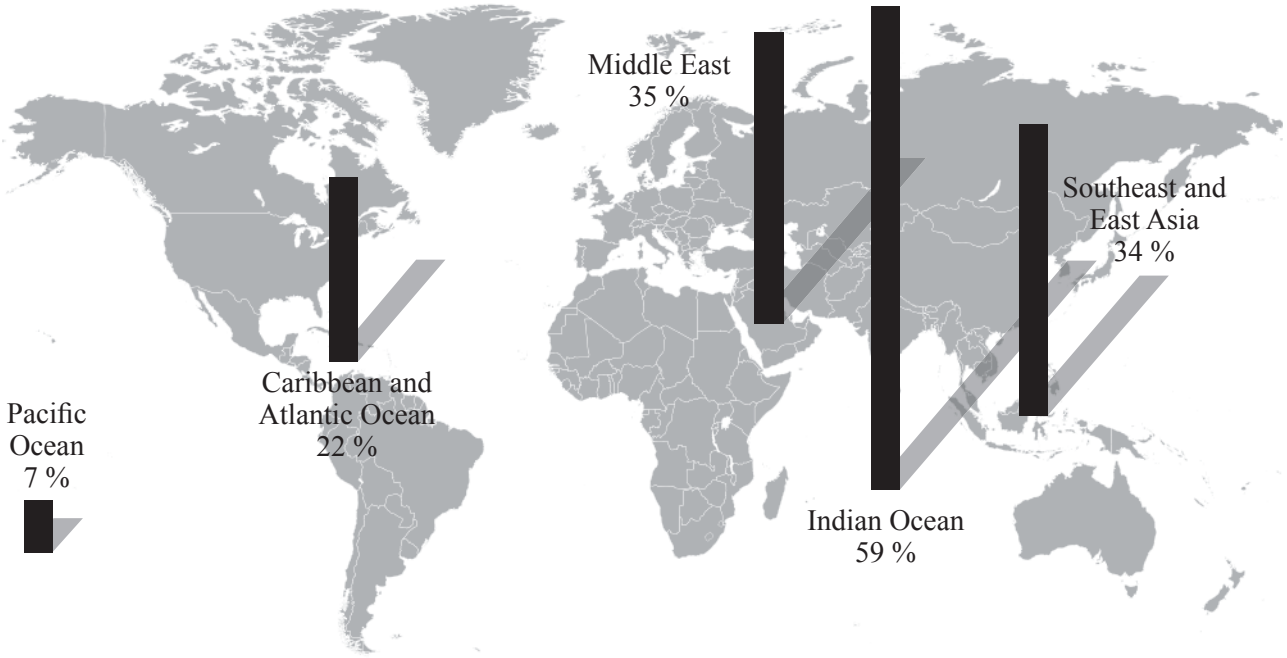

The graph shows the percentage of coral reefs that have been lost since 1960.

[Source: adapted from http://commons.wikimedia.org/wiki/File:World_Blank_Map_(Mercator_projection).svg]

(a) (i) Describe the pattern of loss of coral reefs. *[2 marks]*

(ii) State **two** physical factors which are needed for the development of coral reefs. *[2 marks]*

(b) Explain **three** benefits that coral reefs bring to people. *[3×2 marks]*

(c) Examine the conflicts which arise from competing land uses in coastal margins. *[10 marks]*

4. *If you choose to answer this question refer to the diagram on page 3 in the Resources Booklet.*

The diagram shows some of the main features of the ocean floor.

(a) Referring to the diagram, identify feature A and feature B – B[1]. *[1+1 marks]*

(b) Explain why the ocean floor becomes increasingly older with distance from A. *[2 marks]*

(c) Using an annotated diagram **only**, explain the formation of an ocean trench. *[6 marks]*

(d) Examine why oceans are areas of geopolitical conflict. *[10 marks]*

Optional Theme C — Extreme environments

5. *If you choose to answer this question refer to the photograph on page 4 in the Resources Booklet.*

The photograph shows a periglacial environment.

(a) Name and describe **two** landforms shown on the photograph. *[2+2 marks]*

(b) (i) Explain the process of solifluction. *[3 marks]*

(ii) Explain the formation of pingos. *[3 marks]*

(c) Examine the impacts of permafrost on human activities. *[10 marks]*

6. *If you choose to answer this question refer to the image on page 4 in the Resources Booklet.*

The image shows changes in the melting of the Greenland ice sheet.

(a) Describe the changes that have taken place in the Greenland ice sheet since 1985. *[4 marks]*

(b) Explain how and why glaciers and ice masses have sometimes advanced. *[3+3 marks]*

(c) "Agriculture in hot, arid areas inevitably results in desertification." Discuss this statement. *[10 marks]*

Optional Theme D — Hazards and disasters – risk assessment and response

7. *If you choose to answer this question refer to the map on page 5 in the Resources Booklet.*

The map shows the distribution of volcanoes and areas at risk from earthquakes for part of the west coast of North America.

(a) Describe the pattern of ***either*** the earthquake hazard risk ***or*** the volcanic hazard risk shown on the map. *[4 marks]*

(b) Explain the relationship between the magnitude of a hazard event and the frequency of its occurrence. *[6 marks]*

(c) Examine the impacts of one named disaster and possible strategies for preventing its recurrence. *[10 marks]*

8. (a) Describe the difference between a hazard and a disaster. *[2+2 marks]*

(b) Explain why some sections of a community are more vulnerable to hazards than others. *[6 marks]*

(c) Compare the effectiveness of the methods used to predict the occurrence of **two** different natural hazard types. *[10 marks]*

Optional Theme E — Leisure, sport and tourism

9. *If you choose to answer this question refer to the map on pages 6 and 7 in the Resources Booklet.*

The map extract shows the Lantau Country Park in Hong Kong.

(a) Identify **two** primary and **two** secondary tourism resources found in the area south of gridline 62. *[2+2 marks]*

(b) Referring to map evidence, explain **three** problems related to tourism that are likely to develop in Area B, around Ngong Ping. *[3×2 marks]*

(c) Discuss the strategies designed to manage tourism in **one** named urban area. *[10 marks]*

10. (a) Describe the main characteristics of sustainable tourism. *[4 marks]*

(b) Explain **three** different impacts of tourist developments on the environment. *[3×2 marks]*

(c) Examine how tourism has had social and economic impacts on **one** country. *[10 marks]*

Optional Theme F — The geography of food and health

11.

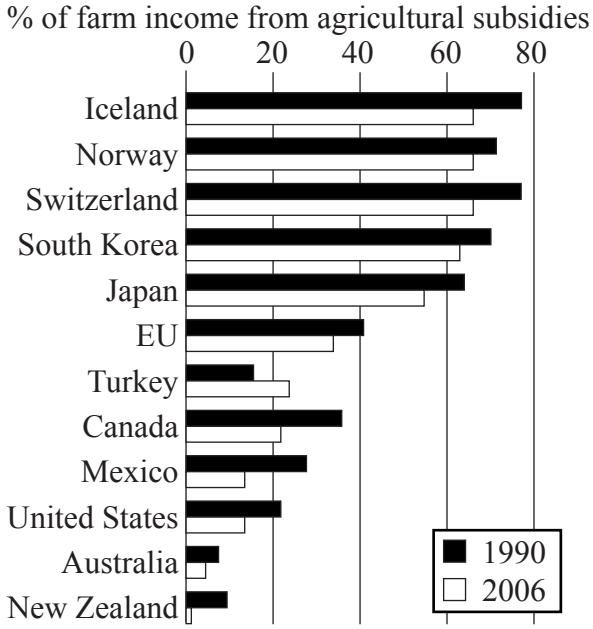

The graph shows the percentage of farm income from agricultural subsidies in 1990 and 2006 for 11 countries and the European Union (EU).

[Source: OECD data, cited in *The Economist*, 10 November 2007]

(a) (i) Describe the pattern of agricultural subsidies in 2006. *[2 marks]*

(ii) State **two** reasons why agricultural subsidies have declined in most countries since 1990. *[2 marks]*

(b) Explain how the actions of TNCs can reduce the availability of food. *[6 marks]*

(c) To what extent were human factors responsible for a recent famine? *[10 marks]*

12.

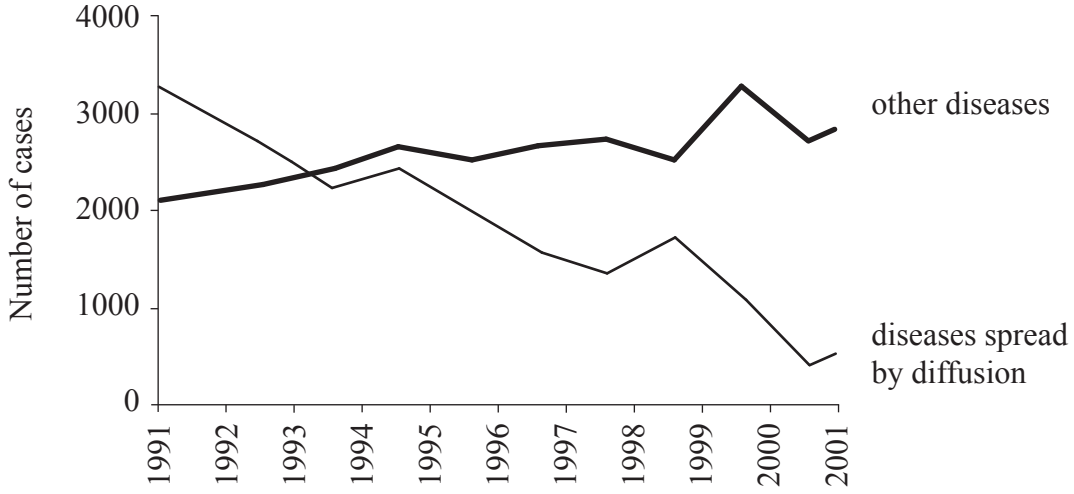

The graph shows the rates of disease in a city in India between 1991 and 2001.

[Source: Jayasree De, (2007), This Changing World: Development, Environment and Urban Health in India. *Geography*, volume 92, issue 2, pages 158–160]

(a) (i) Describe the trend in diseases spread by diffusion between 1991 and 2001. *[2 marks]*

(ii) Describe what is meant by "diffusion by relocation" with reference to a disease. *[2 marks]*

(b) Explain the global distribution of diseases of poverty. *[6 marks]*

(c) Referring to **one or more** diseases, discuss the factors that determine the relative importance of policies of disease prevention as opposed to policies of treatment. *[10 marks]*

Optional Theme G — Urban environments

13.

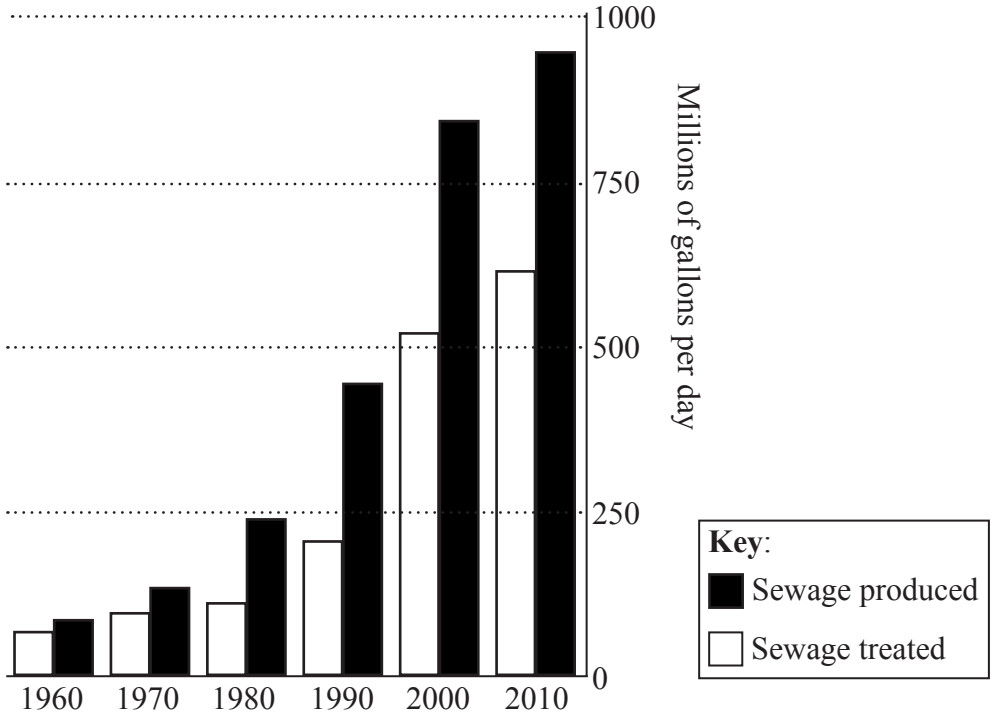

The graph shows changes in the amount of sewage produced and treated in a rapidly growing megacity.

[Source: adapted from http://www.nytimes.com/imagepages/2006/09/29/world/20060929_WATER_GRAPHIC.html]

(a) Describe the trends shown in the graph. *[4 marks]*

(b) Explain **three** symptoms of urban stress. *[3×2 marks]*

(c) "Urban poverty and deprivation are widespread in all cities." Discuss this statement. *[10 marks]*

14. (a) Describe what is meant by a "sustainable city". *[4 marks]*

(b) Explain **three** ways in which human activities can modify the microclimate of an urban area. *[3×2 marks]*

(c) Examine reasons why cities in some parts of the world have higher rates of population growth than others. *[10 marks]*