22126013

International Baccalaureate®
Baccalauréat International
Bachillerato Internacional

BIOLOGY
HIGHER LEVEL
PAPER 1

Thursday 17 May 2012 (afternoon)

1 hour

INSTRUCTIONS TO CANDIDATES

- Do not open this examination paper until instructed to do so.
- Answer all the questions.
- For each question, choose the answer you consider to be the best and indicate your choice on the answer sheet provided.
- The maximum mark for this examination paper is *[40 marks]*.

© International Baccalaureate Organization 2012

1.

Content removed for copyright reasons.

2. How do cells in multicellular organisms differentiate?

A. Some cell types divide by mitosis more often than others.

B. They express some of their genes but not others.

C. Some of their proteins denature but not others.

D. Their DNA content changes with time.

3. What is an example of the therapeutic use of stem cells?

A. Sequencing the human genome

B. Forensic investigations of paternity

C. Production of genetically modified crops

D. Restoration of insulation tissue in neurons

4.

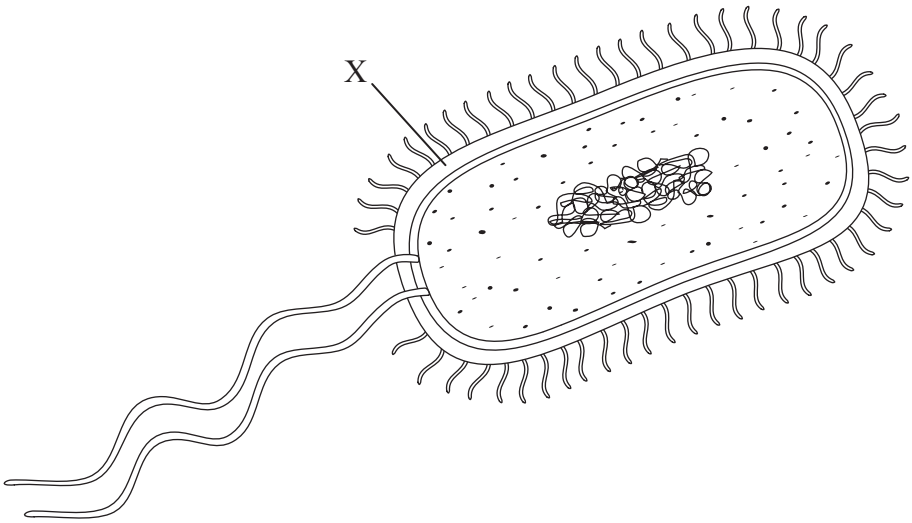

The diagram shows the structure of a bacterium.

What is the structure labelled X?

A. Pilus

B. Cell wall

C. Cytoplasm

D. Cell membrane

5. What is the approximate thickness of the plasma membrane of a cell?

A. 10 nm

B. 50 nm

C. 10 μm

D. 50 μm

6. What is a role of iron in living organisms?

A. Helps build stronger, denser bones and teeth

B. Helps maintain the tertiary structure of proteins

C. Strengthens the cell wall in plants

D. Forms part of oxygen carrier proteins such as hemoglobin and myoglobin

7.

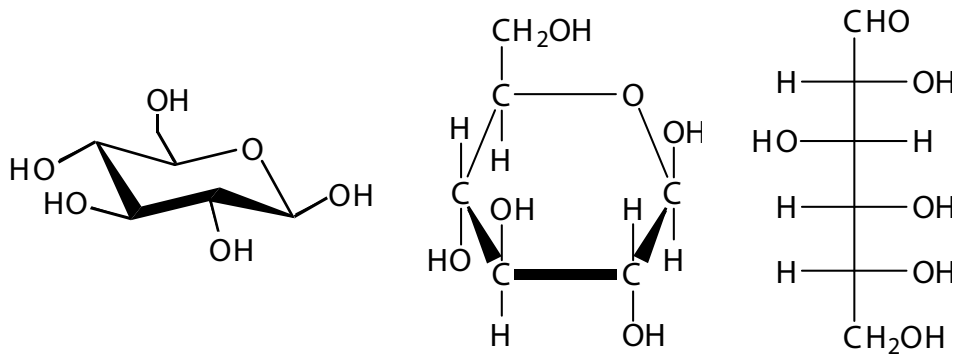

The diagrams show three representations of the structure of the **same** chemical substance.

What chemical substance is shown?

A. Ribose

B. Glucose

C. Fatty acid

D. Amino acid

8.

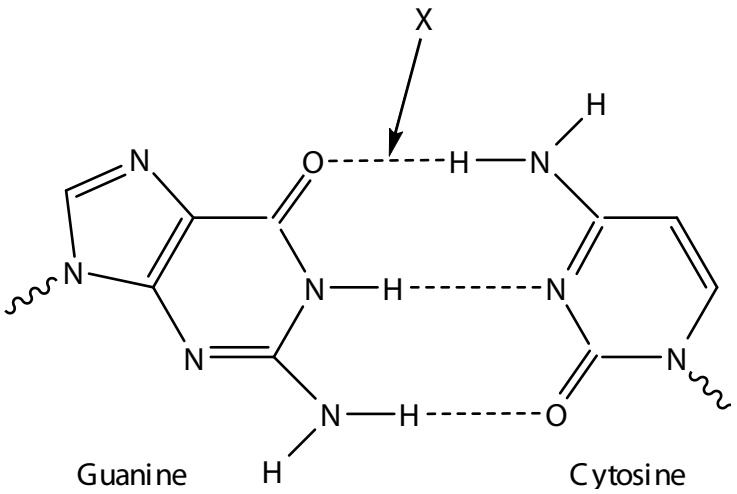

What type of bond is labelled X?

A. Ionic

B. Peptide

C. Covalent

D. Hydrogen

9.

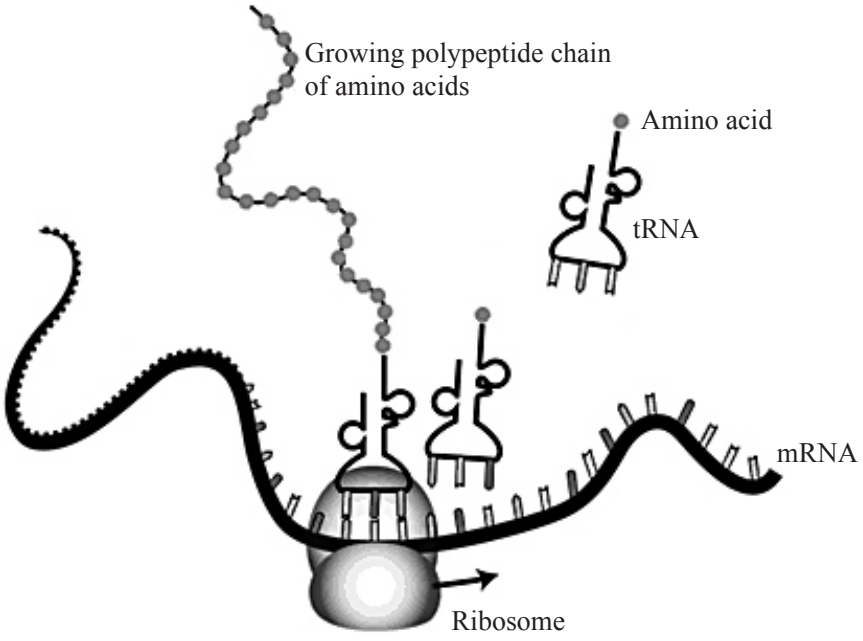

The diagram shows the translation of a mRNA molecule.

[Source: National Human Genome Research Institute]

A tRNA molecule with anticodon CAG carries the amino acid phenylalanine. Which codon of mRNA will the tRNA join?

A. CTG

B. CAG

C. GTC

D. GUC

10. The graph shows the absorption spectrum of three different pigments.

Content removed for copyright reasons.

[Please refer to the graph at http://www.uic.edu/classes/bios/bios100/lecturesf04am/lect10.htm under the heading of "The light-dependent reactions"]

What is shown in the graph?

A. The pigments absorb almost all green and yellow light.

B. Carotenoids absorb best in orange light.

C. The rate of photosynthesis is lowest in blue light.

D. Chlorophyll b absorbs best in blue light.

11. What is a gene mutation?

A. Failure of chromosome pairs to separate properly during cell division

B. Changes to genes caused by natural selection

C. Changes to the nucleotide sequence of the genetic material

D. Changes in karyotypes

12. What is meiosis?

A. Division of a diploid nucleus to form diploid nuclei

B. Reduction division of a haploid nucleus to form diploid nuclei

C. Reduction division of a diploid nucleus to form haploid nuclei

D. Division of a haploid nucleus to form haploid nuclei

13. Which is a source of chromosomes for pre-natal diagnosis of abnormalities by karyotyping?

A. Sperm

B. Ovaries

C. Erythrocytes

D. Chorionic villi

14. What is a plasmid?

A. Chloroplast DNA

B. Mitochondrial DNA

C. Small circle of DNA that can transfer genes to or from a prokaryote

D. The bacterial chromosome

15. What best describes the mode of nutrition of a heterotroph?

A. It ingests only non-living organic matter.

B. It obtains organic molecules from other organisms.

C. It synthesizes its organic molecules from inorganic substances.

D. It produces its organic molecules from chemical reactions using light.

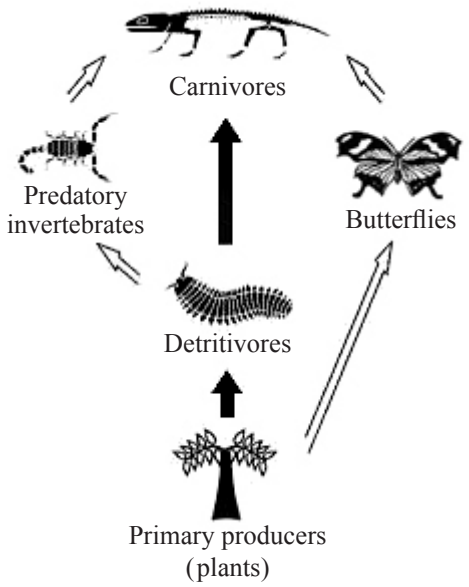

Questions 16 and 17 refer to the following food web.

[Adapted with permission from http://jogginsfossilcliffs.net/cliffs/biodiversity/]

16. The energy passing from the detritivores to the predatory invertebrates in this food web is $14\,000\,\text{kJ}\,\text{m}^{-2}\,\text{year}^{-1}$. Approximately how much energy (in $\text{kJ}\,\text{m}^{-2}\,\text{year}^{-1}$) passes from the predatory invertebrates to the carnivores?

A. 140

B. 1400

C. 14 000

D. 140 000

17. To which trophic level do the butterflies belong?

A. Producers

B. Primary consumers

C. Secondary consumers

D. Tertiary consumers

18. What type of process causes antibiotic resistance to develop in bacteria?

A. Competition with viruses

B. Overproduction of offspring

C. Evolution due to environmental change

D. Response by bacteria to an epidemic

19. What is an important function of the lacteal in the villus?

A. Secretion of mucus

B. Secretion of enzymes

C. Transport of glucose

D. Transport of fats

20. Which blood vessel directly supplies oxygen to the heart muscle?

A. Aorta

B. Coronary artery

C. Pulmonary artery

D. Pulmonary vein

21. What is a long-term effect of HIV on the immune system?

A. Increase in leucocytes

B. Reduction in erythrocytes

C. Increase in antibody production

D. Reduction in active lymphocytes

22.

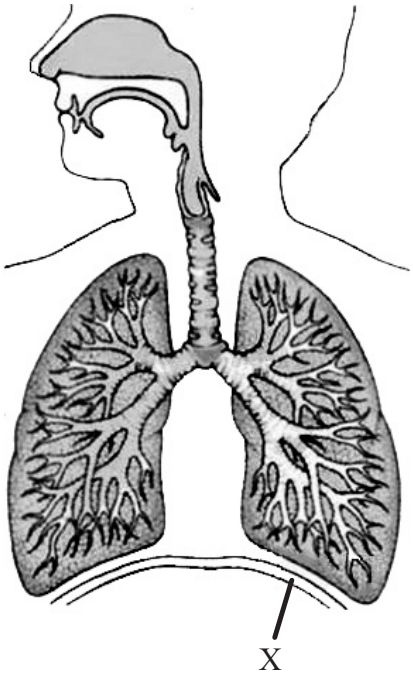

The diagram shows the ventilation system in humans.

What is the function of the structure labelled X?

A. Protect the lungs

B. Contract to cause inhalation

C. Become flatter to move the ribcage up

D. Relax in order to increase the thoracic capacity

23. Which of the following are controlled by homeostasis?

I. Blood pH

II. Water balance

III. Blood glucose concentration

A. I and II only

B. I and III only

C. II and III only

D. I, II and III

24. Which of the following help to control body temperature on a very hot day?

I. Shivering

II. Sweating

III. Skin arteriole dilation

A. I and II only

B. I and III only

C. II and III only

D. I, II and III

25. What is a nucleosome?

A. A region in a prokaryotic cell where DNA is found

B. A DNA molecule wrapped around histone proteins

C. A ribosome of a prokaryotic cell

D. A molecule consisting of a sugar, a base and a phosphate

26.

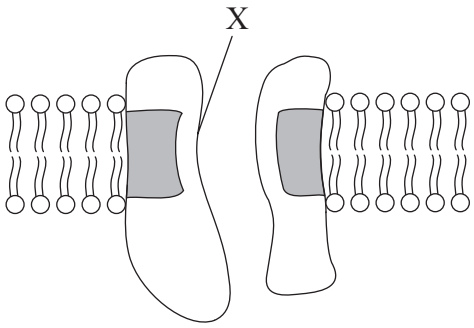

The diagram shows the cross section of a plasma membrane.

What is found in area X?

A. Glycolipid

B. Glycoprotein

C. Polar amino acid

D. Non-polar amino acid

27. How does a competitive inhibitor interact with an enzyme?

A. It binds to the active site, denaturing the enzyme.

B. It binds to the active site, preventing substrate binding.

C. It binds to an allosteric site, causing conformational change of the enzyme.

D. It binds to the allosteric site, causing competition with the substrate.

28. What occurs during oxidative phosphorylation?

A. ATP production using electrons from NADP

B. Coupling of ATP synthesis to electron transport

C. Chemiosmosis in the matrix of the mitochondrion

D. Release of energy as ATP reacts with oxygen

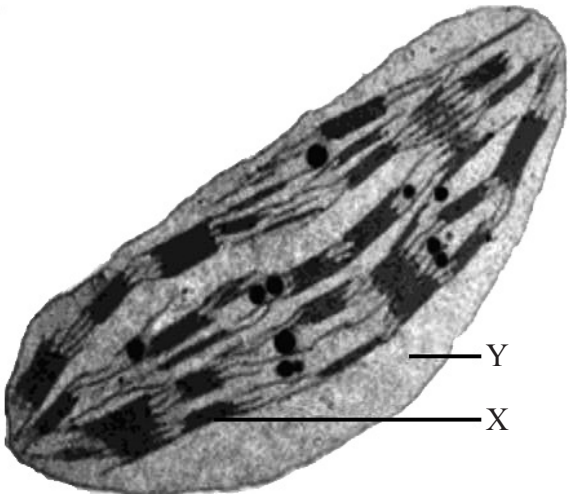

Questions 29 and 30 refer to the following electron micrograph of a chloroplast.

[Source: www.uic.edu/classes/bios/bios100/lecturesf04am/lect10.htm]

29. What is the structure labelled X?

A. Stroma

B. Granum

C. Crista

D. Starch granule

30. What is a function of Y?

A. Carbon fixation

B. Absorption of light

C. Storage of glucose

D. Production of ATP

31. What is a tendril?

A. Needle-like extension of the cortex and epidermis for protection

B. Modified leaf to prevent evaporation

C. Thread-like structure used by climbing plants for support and attachment

D. Seed coat used for protection

32.

Content removed for copyright reasons.

33. What does far-red absorbing phytochrome (P_{fr}) cause in flowering plants?

A. It inhibits flowering in long-day plants when nights are long.

B. It promotes flowering in short-day plants when nights are long.

C. It promotes flowering in short-day plants when nights are short.

D. It promotes flowering in long-day plants when nights are short.

34. What causes genetic variety in the formation of gametes during meiosis?

A. Crossing over in prophase I and random orientation of homologous chromosomes in metaphase I

B. Crossing over in metaphase I and random orientation of homologous chromosomes in metaphase II

C. Linkage of genes in prophase I and crossing over in metaphase I

D. Linkage of genes in metaphase I and random orientation of homologous chromosomes in metaphase II

35. What is clonal selection?

A. Production of memory B cells

B. Production of a group of identical organisms

C. Passive immunity as a result of inoculation with antibodies

D. Mitotic division of B cells activated in response to an infection

36. What is the role of ligaments in humans?

A. To hold bones together

B. To hold muscles together

C. To attach bones to muscles

D. To attach nerves to muscles

37.

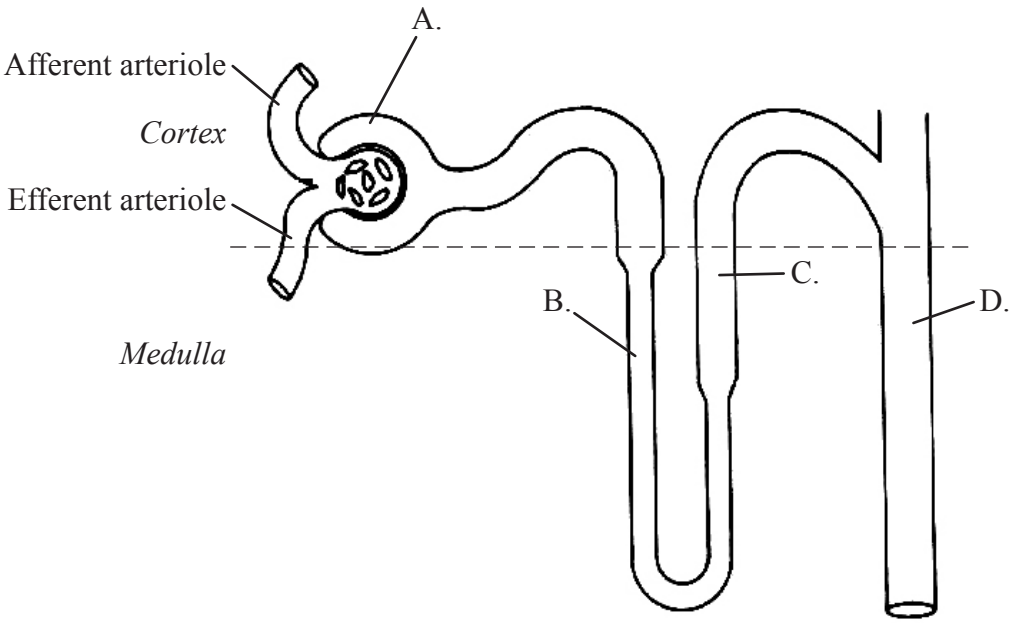

The diagram shows the nephron in a kidney. Which labelled part is permeable to sodium and not to water?

[Source: www.medcyclopaedia.com/upload/book%20of%20radiology/chapter25/nic_k251_295.jpg]

38.

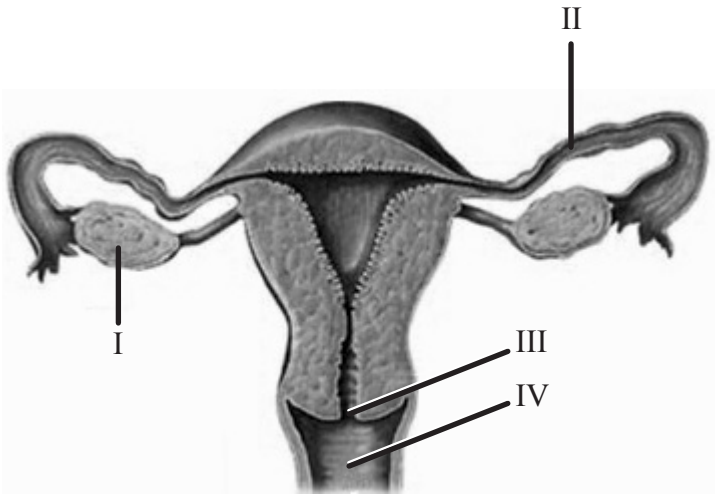

The diagram shows the adult female reproductive system. Which label shows the cervix and which shows the usual site of fertilization?

	Cervix	Site of fertilization
A.	I	II
B.	II	IV
C.	III	II
D.	IV	III

39.

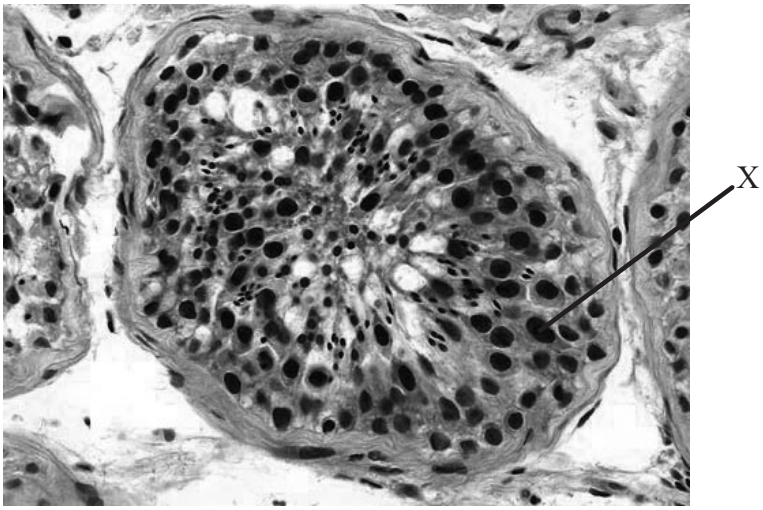

The micrograph shows the structure of a testis undergoing spermatogenesis.

[Image courtesy of WebPathology.com]

What is the structure labelled X?

A. Sperm

B. Sertoli cell

C. Leydig cell

D. Germinal epithelium cell

40. Which is the correct sequence of stages in fertilization?

A. cortical reaction → penetration of the egg membrane → acrosome reaction

B. cortical reaction → acrosome reaction → penetration of the egg membrane

C. acrosome reaction → cortical reaction → penetration of the egg membrane

D. acrosome reaction → penetration of the egg membrane → cortical reaction