22096013

International Baccalaureate®
Baccalauréat International
Bachillerato Internacional

BIOLOGY
HIGHER LEVEL
PAPER 1

Wednesday 6 May 2009 (afternoon)

1 hour

INSTRUCTIONS TO CANDIDATES

- Do not open this examination paper until instructed to do so.
- Answer all the questions.
- For each question, choose the answer you consider to be the best and indicate your choice on the answer sheet provided.

22096013

© International Baccalaureate Organization 2009

1. The *t*-test is used to test the statistical significance of a difference. What is that difference?

A. Between observed and expected results

B. Between the means of two samples

C. Between the standard deviation of two samples

D. Between the size of two samples

2. By what process do most bacteria divide?

A. Mitosis

B. Meiosis

C. Conjugation

D. Binary fission

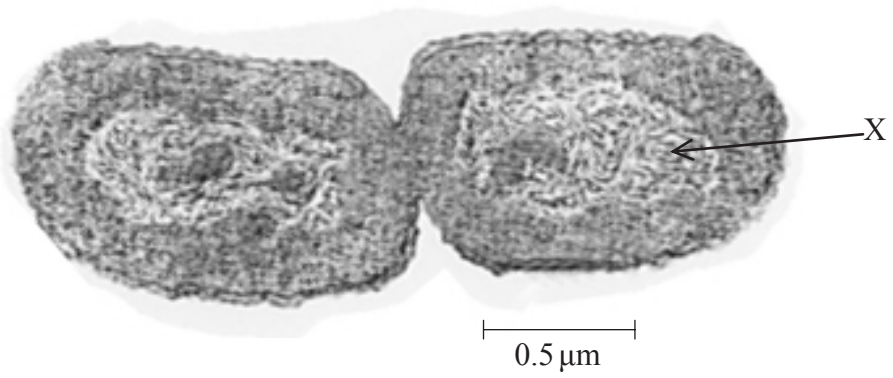

Questions 3 and 4 refer to the following micrograph of an E.coli bacterium undergoing reproduction.

[Source: www.bio.mtu.edu/campbell/prokaryo.htm]

3. The scale bar represents 0.5 μm. How long are both cells in total?

A. 5.0×10^{-6} m

B. 5.0×10^{-9} m

C. 2.5×10^{-6} m

D. 2.5×10^{-9} m

4. In the diagram what does label X identify?

A. Nucleoid region

B. Chromatin

C. Histones

D. Endoplasmic reticulum

5. What is a difference between a cell in the G_1 phase and a cell in the G_2 phase of the cell cycle?

A. A cell in the G_2 phase would be smaller than a cell in the G_1 phase.

B. A cell in the G_2 phase would have more mitochondria than a cell in the G_1 phase.

C. A cell in the G_1 phase would have more DNA in its chromosomes than a cell in the G_2 phase.

D. DNA replication occurs in the G_1 phase but not in the G_2 phase.

6. Which of the following is **true** about a polar amino acid and cellulose?

A. Both are polysaccharides.

B. Both contain nitrogen.

C. Both are hydrophobic.

D. Both contain hydrogen atoms.

7.

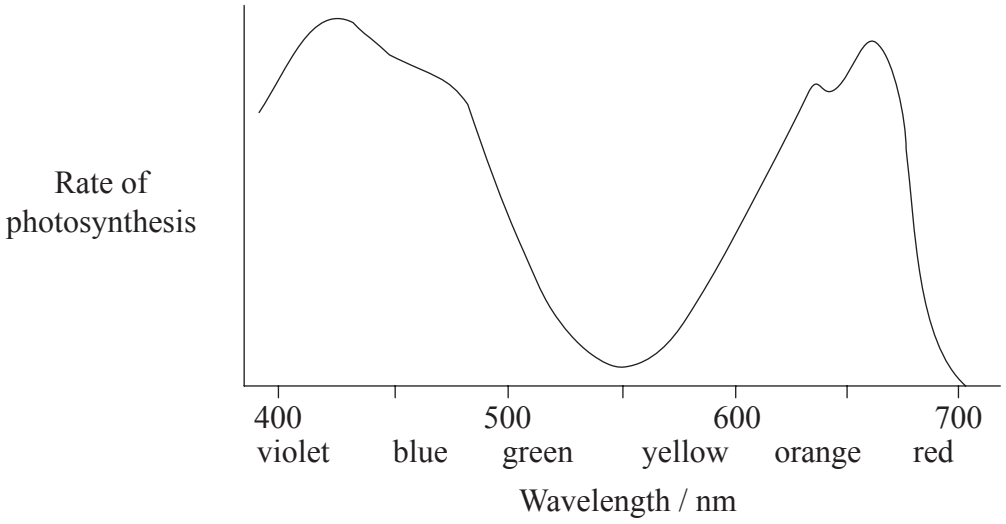

What conclusion can be drawn from examining the action spectrum for a green plant shown below?

A. Yellow light is the most effective at promoting photosynthesis.

B. Every colour of light is equally effective at promoting photosynthesis.

C. Light of wavelength 550 nm is least effective at promoting photosynthesis.

D. Light in the green range is the most effective at promoting photosynthesis.

8. Where in the cell does the Calvin cycle take place?

A. Stroma of chloroplast

B. Mitochondrial matrix

C. Cytoplasm

D. Inside thylakoid

9. Blood is a water-based transport medium. Which property of water makes it a good transport medium?

A. High specific heat

B. Transparency

C. Versatility as a solvent

D. It has its greatest density at 4 °C

10. If 15 % of a sample of DNA is thymine, what percentage of the DNA is guanine?

A. 15 %

B. 30 %

C. 35 %

D. It cannot be determined from the information given.

11. On which molecule is a codon found?

A. Polypeptide

B. mRNA

C. tRNA

D. rRNA

12. What do **all** human males inherit from their mother?

I. An X chromosome
II. A Y chromosome
III. Mitochondrial DNA

A. I and II only

B. II only

C. I and III only

D. I, II and III

13. Which structure releases glucagon?

A. α cells of the pancreas

B. β cells of the pancreas

C. Liver cells

D. Hypothalamus

14. Which muscle action is associated with an increase in the volume of the thoracic cavity during inspiration?

A. The diaphragm contracts.

B. The external intercostal muscles relax.

C. The internal intercostal muscles contract.

D. The abdominal muscles contract.

15. When a pathogen is ingested by a phagocyte, which event occurs first?

A. T-cell activation

B. Memory cell proliferation

C. Antigen presentation by the phagocyte

D. B-cell activation

16. Which of the following describes arteries?

A. They have thick muscular walls.

B. They usually contain valves.

C. They carry blood towards the heart.

D. They carry blood from the lungs.

17. What is the main function of the large intestine?

A. Absorption of water

B. Digestion of fats and proteins

C. Absorption of nutrients

D. Recycling of digestive enzymes

18. To which group do sponges belong?

A. Cnidaria

B. Filicinophyta

C. Porifera

D. Mollusca

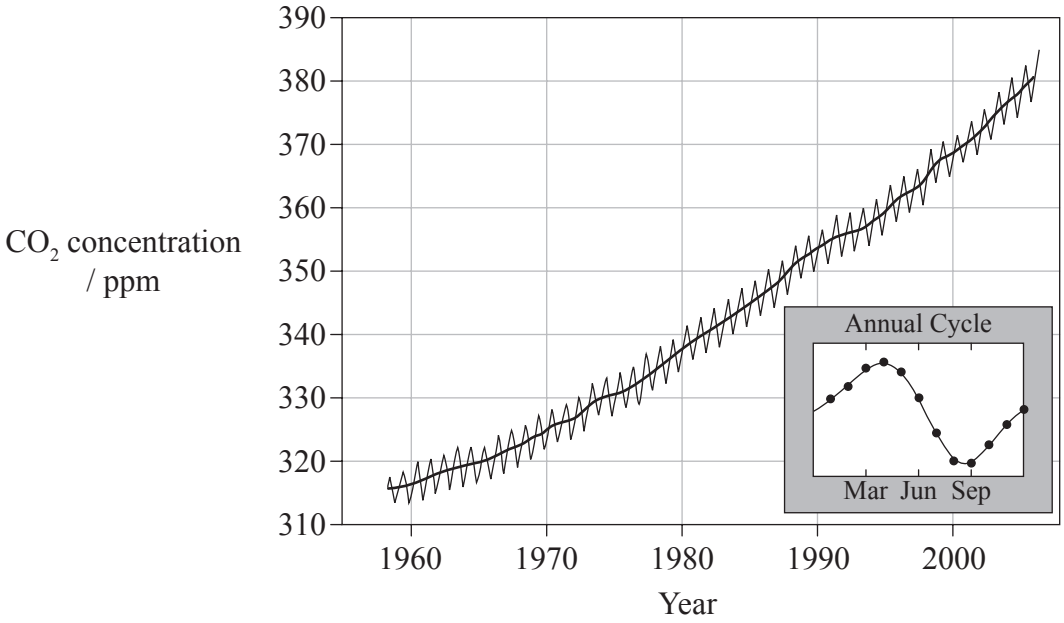

The following graph refers to questions 19 and 20. It shows variation in the concentration of CO_2 in the atmosphere as measured at Mauna Loa in Hawai'i. The small inset graph shows the variations in CO_2 during a one year period.

[Source: adapted from Dr P Tans, NOAA Earth System Research Laboratory]

19. What is the main cause of the increase in CO_2 levels from 1960 to 2000?

A. Burning fossil fuels

B. Destruction of the ozone layer

C. Increases in ultraviolet light penetrating the Earth's atmosphere

D. Reforestation

20. Why does the amount of CO_2 fall between April and August?

A. Seasonal increase in the rate of photosynthesis in the northern hemisphere forests

B. Seasonal decrease in the rate of photosynthesis in the northern hemisphere forests

C. Seasonal decrease in the rate of fossil fuel consumption

D. Seasonal increase in the amount of CO_2 dissolved in the oceans

21. The scarlet cup fungus (*Sarcoscypha coccinea*) obtains its nutrition from decaying wood by releasing digestive enzymes into the wood and absorbing the digested products.

Which of the following terms describe(s) the fungus?

I. Autotroph

II. Heterotroph

III. Saprotroph

A. III only

B. II and III only

C. I and III only

D. I, II and III

22. What could be achieved by DNA profiling using gel electrophoresis?

A. The chromosome number of an organism could be counted.

B. It could be shown that human tissue found at the site of a crime did not come from a person suspected of having committed the crime.

C. A karyotype could be produced.

D. Extinct species of living organisms could be brought back to life.

23. Which of the following conclusions did Mendel make from his experiments?

A. Dominant genes are more frequent than recessive genes.

B. Genes are composed of DNA.

C. Genes for two different characteristics are inherited separately.

D. Segregation occurs through meiosis.

24.

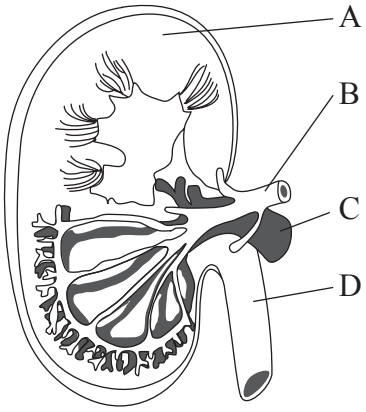

In the following diagram of the kidney, which structure contains urine?

25. Which structure is acted upon by ADH (vasopressin)?

A. Proximal convoluted tubule

B. Bowman's capsule

C. Loop of Henle

D. Collecting duct

26. What is the distinction between highly repetitive DNA sequences and single-copy genes?

A. The highly repetitive sequences have greater amounts of guanine.

B. The highly repetitive sequences have greater amounts of cytosine.

C. The highly repetitive sequences are not transcribed.

D. The highly repetitive sequences are not replicated.

27.

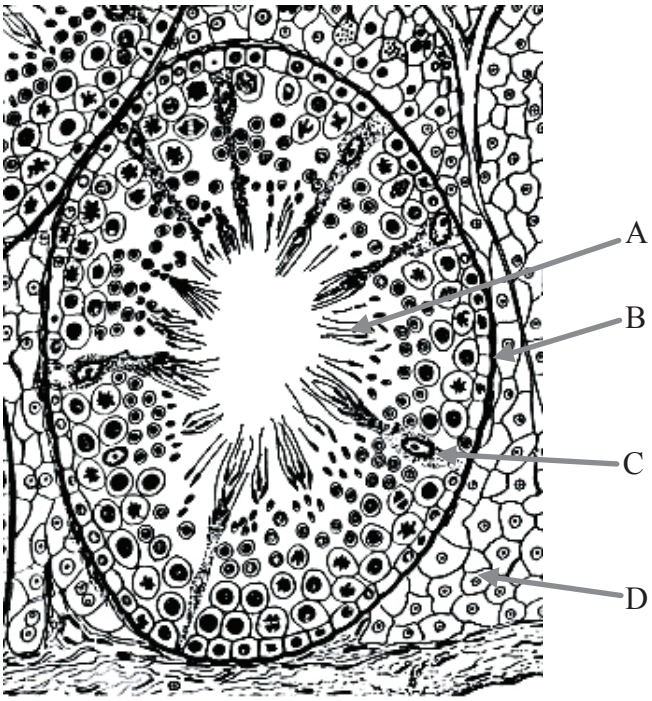

Which of the cells labelled in the diagram below provides nourishment for developing sperm cells?

[Source: Freeman & Bracegirdle, *An Atlas of Histology*, (Heinemann: 1976) p. 91, Copyright holder unknown.]

28. What is the advantage of CAM (crassulacean acid metabolism) and other adaptations of xerophytes in plants?

A. It helps the plant to survive high humidity.

B. It helps the plant prevent water loss.

C. It helps the plant survive low light intensities.

D. It helps the plant survive when there are low nutrients in soil.

29. Which plant hormone is responsible for the closing of the stomata?

A. Gibberellic acid

B. Abscisic acid

C. Phytochromes

D. Ethylene

Questions 30 and 31 refer to the following information.

> In fruit flies (*Drosophila melanogaster*) grey body is dominant to black body and normal wings are dominant to vestigial wings.

30. If a heterozygous grey fruit fly is mated with a black-bodied fruit fly, what proportion of the offspring would be black?

A. 0 %

B. 25 %

C. 50 %

D. 100 %

31. Male flies, heterozygous for both grey body and normal wings, were mated with black-bodied, vestigial-winged females. 2000 offspring were counted. The resulting percentage of each type of offspring is shown in the table below.

Resulting offspring	Frequency
Grey body, normal wings	40 %
Black body, vestigial wings	40 %
Grey body, vestigial wings	10 %
Black body, normal wings	10 %

What conclusion can be drawn from the information given above?

A. The genes assort independently.

B. A mistake has been made.

C. The genes are linked.

D. The genes are on separate chromosomes.

32. What structure within muscle tissue is surround by membrane and has multiple nuclei?

A. Muscle bundle

B. Muscle fibre

C. Myofibril

D. Sarcomere

33. Which of the following are features of the dicotyledonous plants?

I. Parallel leaf veins

II. Flower parts in groups of three

III. Two seed-leaves (cotyledons)

A. III only

B. II and III only

C. I and II only

D. I, II and III

34. Which of the following statements is **true** about enzymes?

A. They are used up in the reactions they catalyse.

B. Allosteric inhibitors bind to the active site.

C. They lower the energy of activation for a reaction.

D. They supply the energy of activation for a reaction.

35. Which of the following is **not** a function performed by a membrane protein?

A. Hormone binding sites

B. Cell adhesion

C. Enzyme synthesis

D. Pumps for active transport

36.

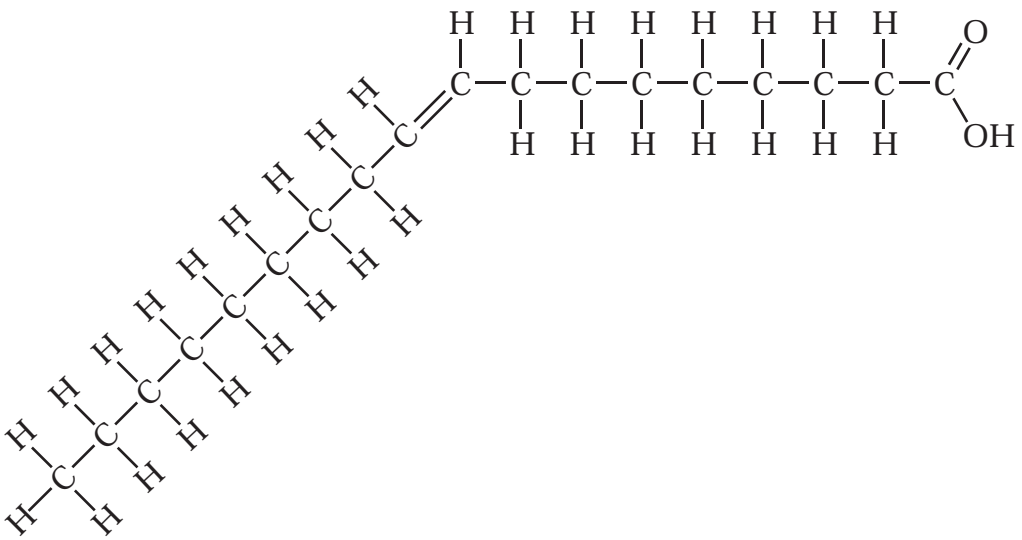

Which chemical is shown in the diagram below?

A. Monosaccharide

B. Triglyceride

C. Fatty acid

D. Amino acid

37. Which of the following chemicals is a component of eukaryotic chromosomes?

A. Protein

B. Triglyceride

C. Fatty acid

D. RNA

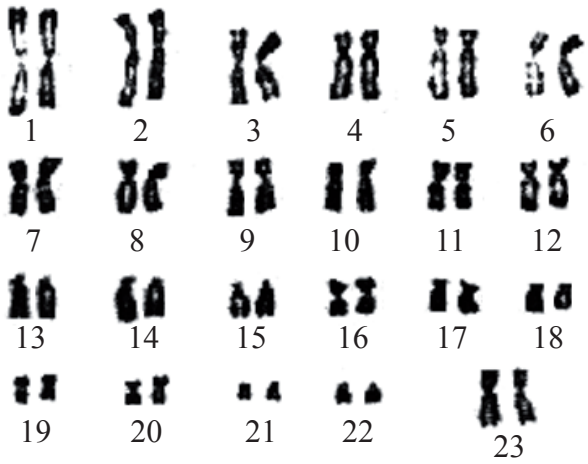

Questions 38 and 39 refer to the following karyotype.

[Source: www.ds-health.com/trisomy.htm]

38. What procedure(s) could have been involved in the creation of the karyotype?

I. Chorionic villus sampling

II. DNA profiling

III. Amniocentesis

A. I only

B. II only

C. I and III only

D. I, II and III

39. What can be concluded from the karyotype provided?

A. There was non-disjunction during meiosis in the mother.

B. There was non-disjunction during meiosis in the father.

C. The fetus is male.

D. The fetus is female.

40. Which of the following is an inherited disease that is due to a base substitution mutation in a gene?

A. Trisomy 21

B. Sickle cell anemia

C. AIDS

D. Type II diabetes
