StudentBounty.com

HONG KONG EXAMINATIONS AND ASSESSMENT AUTHORITY

HONG KONG DIPLOMA OF SECONDARY EDUCATION EXAMINATION

# CHEMISTRY PAPER 2

## (Sample Paper)

Time allowed: 1 hour

This paper must be answered in English.

**INSTRUCTIONS**

(1) Answer **TWO** questions in this paper.

(2) Each question carries 20 marks.

(3) Answers are to be written in the Answer Book provided.

(4) A Periodic Table is printed on the back of this Question Book. Atomic numbers and relative atomic masses of elements can be obtained from the Periodic Table.

Not to be taken away before the end of the examination session



www.StudentBounty.com
Homework Help & Pastpapers

StudentBounty.com

Answer any **TWO** questions.

**(1) Industrial Chemistry**

(a) In acid solution, chlorate ions ($ClO_3^-$) slowly oxidize chloride ions to chlorine. The following kinetic data are obtained at 25°C :

| $[ClO_3^-(aq)]$ /mol dm$^{-3}$ | $[Cl^-(aq)]$ /mol dm$^{-3}$ | $[H^+(aq)]$ /mol dm$^{-3}$ | Initial rate /mol dm$^{-3}$ s$^{-1}$ |
|---|---|---|---|
| 0.08 | 0.15 | 0.20 | $1.0 \times 10^{-5}$ |
| 0.08 | 0.15 | 0.40 | $4.0 \times 10^{-5}$ |
| 0.16 | 0.15 | 0.40 | $8.0 \times 10^{-5}$ |
| 0.08 | 0.30 | 0.20 | $2.0 \times 10^{-5}$ |

(i) Write the balanced equation for this reaction.

(ii) Determine the order of the reaction with respect to each reactant.

(iii) Determine the rate constant at this temperature.

(iv) If the rate of the reaction is found to be doubled when the temperature is raised by 10°C, deduce the activation energy of the reaction.
(Gas constant R = 8.31 $JK^{-1}mol^{-1}$)

(10 marks)



www.StudentBounty.com
Homework Help & Pastpapers

StudentBounty.com

(b) For the industrial preparation of nitric acid from nitrogen, give the chemical reactions and conditions under which they take place.

(6 marks)

(c)

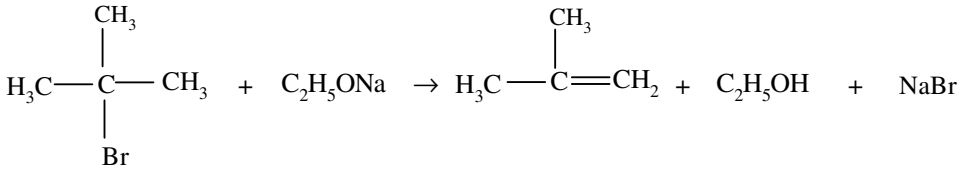

The reaction for the production of methylpropene from 2-bromo-2-methylpropane is represented by the following equation :

(i) With reference to green chemistry, calculate the atom economy of the reaction.

(ii) Apart from atom economy, suggest TWO other factors that scientists should consider in order to conduct a green production process.

(4 marks)



www.StudentBounty.com
Homework Help & Pastpapers

StudentBounty.com

**(2) Materials Chemistry**

(a)

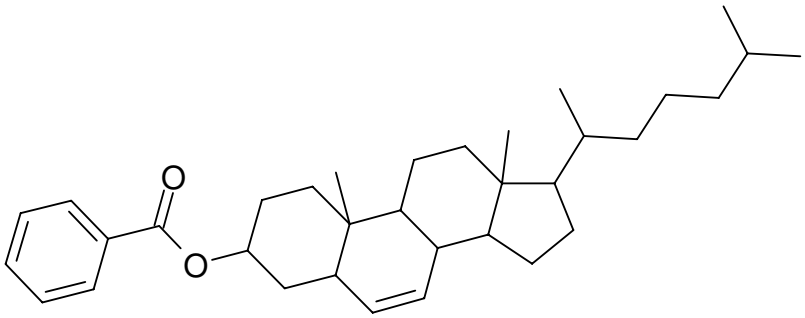

The structure of compound **A** , which exhibits liquid-crystalline behaviour, is shown below :

(i) Compound **A** can be formed by condensation of benzoic acid with cholesterol. Draw the structure of cholesterol.

(ii) What is the difference between 'true liquid' and 'liquid crystal' ?

(iii) Describe briefly the arrangement of the molecules in cholesteric phase liquid crystals.

(iv) Outline the working principle of cholesteric phase liquid crystals in Liquid Crystal Display (LCD).

(10 marks)



www.StudentBounty.com
Homework Help & Pastpapers

StudentBounty.com

(b) Plastics can be classified into thermoplastics and thermosetting plastics according to their thermal properties.

(i) Explain, in terms of bonding and structure, why thermoplastics and thermosetting plastics behave differently upon heating.

(ii) Polyethene (PE) is a thermoplastic commonly used in making shopping bags.

(I) Write the chemical equation for the formation of PE from its monomer.

(II) State the repeating unit of PE.

(iii)

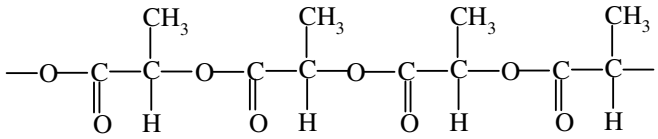

Some scientists suggested using polylactic acid (PLA) instead of PE to make shopping bags as this can help reduce environmental problems. Part of the structure of PLA is shown below:

(I) Draw the structure of the monomer used to make PLA.

(II) Give the systematic name of the monomer.

(III) Name the type of polymerisation for making PLA.

(IV) Explain, in chemical terms, why the disposal of PLA poses less harm to the environment than that of PE.

(10 marks)



www.StudentBounty.com
Homework Help & Pastpapers

StudentBounty.com

**(3) Analytical Chemistry**

(a)

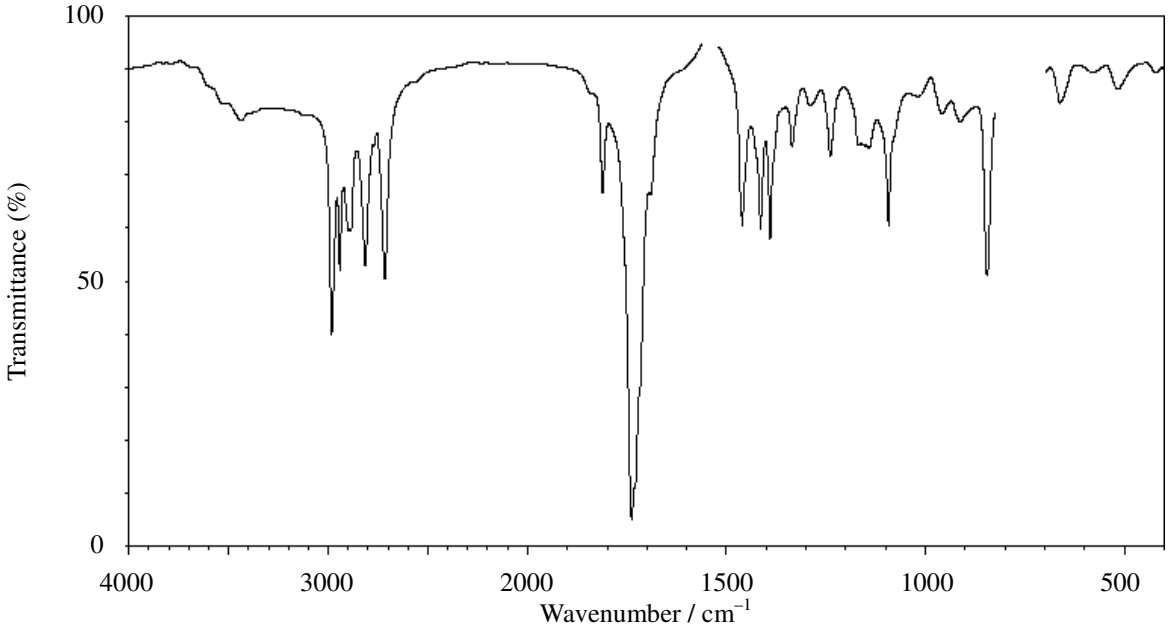

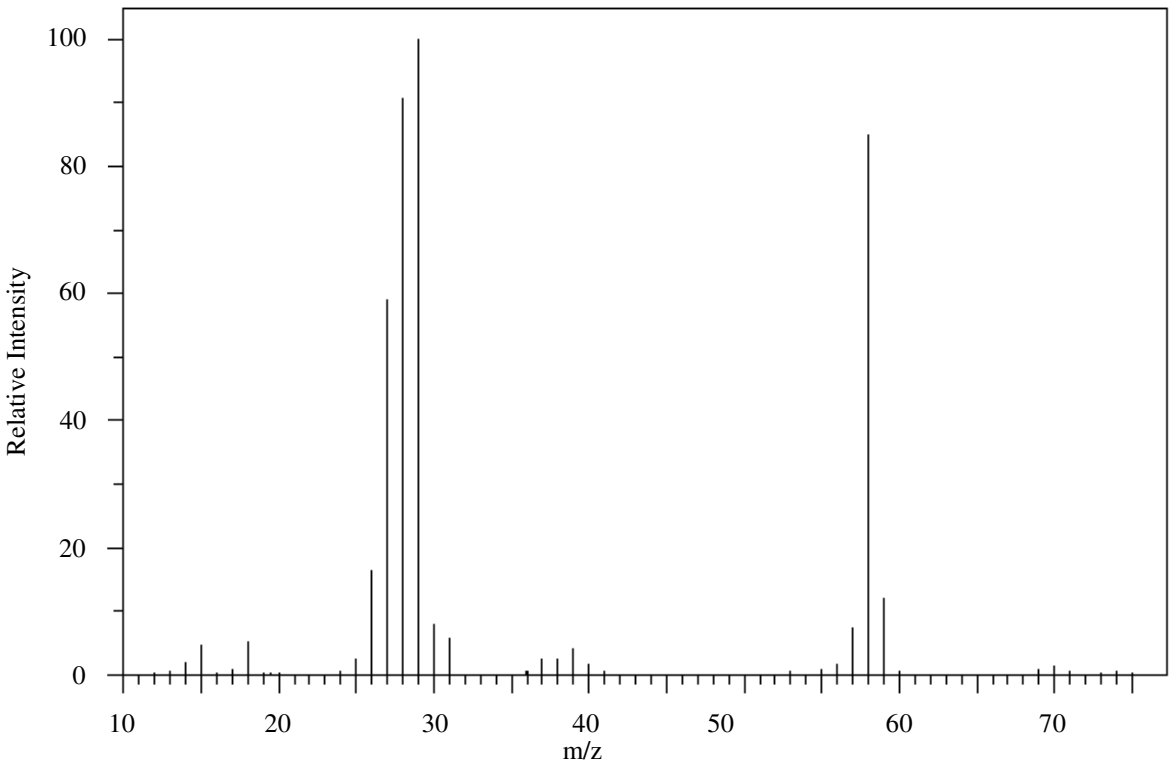

Compound **G** , with relative molecular mass of 58, has the following composition by mass :

C : 62.1% H : 10.3% O : 27.6%

The infrared and mass spectra of compound **G** are given below.

www.StudentBounty.com
Homework Help & Pastpapers

StudentBounty.com

**Characteristic Infra-red Absorption Wavenumber Ranges**
**(Stretching modes)**

| Bond | Compound type | Wavenumber range /$cm^{-1}$ |
|---|---|---|
| C=C | Alkenes | 1610 to 1680 |
| C=O | Aldehydes, ketones, carboxylic acids and derivatives | 1680 to 1800 |
| C≡C | Alkynes | 2070 to 2250 |
| C≡N | Nitriles | 2200 to 2280 |
| O–H | Acids (hydrogen-bonded) | 2500 to 3300 |
| C–H | Alkanes, alkenes, arenes | 2840 to 3095 |
| O–H | Alcohols, phenols (hydrogen-bonded) | 3230 to 3670 |
| N–H | Amines | 3350 to 3500 |

(i) Deduce the molecular formula of compound **G .**

(ii) From the given spectral information and the molecular formula obtained in (i), deduce the structural formula of compound **G**.

(iii) Suggest an experiment, with detailed procedures, to support the structure of compound **G** you have deduced in (ii).

(10 marks)

(b) In an experiment to determine the concentration of ethanol in a brand of spirit, 10.0 $cm^3$ of a sample of the spirit was diluted to 250.0 $cm^3$. 25.0 $cm^3$ portions of the diluted spirit were withdrawn. To each portion, 25.0 $cm^3$ of 0.156 M $K_2Cr_2O_7$(aq) and excess dilute $H_2SO_4$ were added. The mixtures obtained were allowed to stand at room temperature overnight. The excess $K_2Cr_2O_7$ in each mixture was then titrated against 0.118 M $(NH_4)_2Fe(SO_4)_2$(aq) with an appropriate indicator. The mean titre was 12.23 $cm^3$.

(i) Write an equation for the reaction of ethanol with dichromate ions under acidic condition.

(ii) Give TWO properties of $(NH_4)_2Fe(SO_4)_2$ rendering it to be used as a primary standard in volumetric analysis.

(iii) Suggest a method to test whether the oxidation of ethanol has been completed.

(iv) Calculate the concentration of ethanol, in mol $dm^{-3}$, in this brand of spirit.

(10 marks)

**END OF PAPER**



www.StudentBounty.com
Homework Help & Pastpapers

StudentBounty.com

## PERIODIC TABLE 週期表

**GROUP 族**

atomic number 原子序

relative atomic mass 相對原子質量

| I | II | | | | | | | | | | | III | IV | V | VI | VII | 0 |
|---|---|---|---|---|---|---|---|---|---|---|---|---|---|---|---|---|---|
| | | | | 1 **H** 1.0 | | | | | | | | | | | | | 2 **He** 4.0 |
| 3 **Li** 6.9 | 4 **Be** 9.0 | | | | | | | | | | | 5 **B** 10.8 | 6 **C** 12.0 | 7 **N** 14.0 | 8 **O** 16.0 | 9 **F** 19.0 | 10 **Ne** 20.2 |
| 11 **Na** 23.0 | 12 **Mg** 24.3 | | | | | | | | | | | 13 **Al** 27.0 | 14 **Si** 28.1 | 15 **P** 31.0 | 16 **S** 32.1 | 17 **Cl** 35.5 | 18 **Ar** 40.0 |
| 19 **K** 39.1 | 20 **Ca** 40.1 | 21 **Sc** 45.0 | 22 **Ti** 47.9 | 23 **V** 50.9 | 24 **Cr** 52.0 | 25 **Mn** 54.9 | 26 **Fe** 55.8 | 27 **Co** 58.9 | 28 **Ni** 58.7 | 29 **Cu** 63.5 | 30 **Zn** 65.4 | 31 **Ga** 69.7 | 32 **Ge** 72.6 | 33 **As** 74.9 | 34 **Se** 79.0 | 35 **Br** 79.9 | 36 **Kr** 83.8 |
| 37 **Rb** 85.5 | 38 **Sr** 87.6 | 39 **Y** 88.9 | 40 **Zr** 91.2 | 41 **Nb** 92.9 | 42 **Mo** 95.9 | 43 **Tc** (98) | 44 **Ru** 101.1 | 45 **Rh** 102.9 | 46 **Pd** 106.4 | 47 **Ag** 107.9 | 48 **Cd** 112.4 | 49 **In** 114.8 | 50 **Sn** 118.7 | 51 **Sb** 121.8 | 52 **Te** 127.6 | 53 **I** 126.9 | 54 **Xe** 131.3 |
| 55 **Cs** 132.9 | 56 **Ba** 137.3 | 57 * **La** 138.9 | 72 **Hf** 178.5 | 73 **Ta** 180.9 | 74 **W** 183.9 | 75 **Re** 186.2 | 76 **Os** 190.2 | 77 **Ir** 192.2 | 78 **Pt** 195.1 | 79 **Au** 197.0 | 80 **Hg** 200.6 | 81 **Tl** 204.4 | 82 **Pb** 207.2 | 83 **Bi** 209.0 | 84 **Po** (209) | 85 **At** (210) | 86 **Rn** (222) |
| 87 **Fr** (223) | 88 **Ra** (226) | 89 ** **Ac** (227) | 104 **Rf** (261) | 105 **Db** (262) | | | | | | | | | | | | | |

| | | | | | | | | | | | | | | | |
|---|---|---|---|---|---|---|---|---|---|---|---|---|---|---|---|
| * | 58 **Ce** 140.1 | 59 **Pr** 140.9 | 60 **Nd** 144.2 | 61 **Pm** (145) | 62 **Sm** 150.4 | 63 **Eu** 152.0 | 64 **Gd** 157.3 | 65 **Tb** 158.9 | 66 **Dy** 162.5 | 67 **Ho** 164.9 | 68 **Er** 167.3 | 69 **Tm** 168.9 | 70 **Yb** 173.0 | 71 **Lu** 175.0 |
| ** | 90 **Th** 232.0 | 91 **Pa** (231) | 92 **U** 238.0 | 93 **Np** (237) | 94 **Pu** (244) | 95 **Am** (243) | 96 **Cm** (247) | 97 **Bk** (247) | 98 **Cf** (251) | 99 **Es** (252) | 100 **Fm** (257) | 101 **Md** (258) | 102 **No** (259) | 103 **Lr** (260) |



www.StudentBounty.com
Homework Help & Pastpapers