Rewarding Learning

Centre Number	
71	

Candidate Number

General Certificate of Secondary Education
2011–2012

Science: Single Award (Modular)

Electricity, Waves and Communication

Module 5

Foundation Tier

[GSC51]

THURSDAY 24 MAY 2012, MORNING

GSC51

TIME

45 minutes.

INSTRUCTIONS TO CANDIDATES

Write your Centre Number and Candidate Number in the spaces provided at the top of this page.
Write your answers in the spaces provided in this question paper.
Answer **all six** questions.

INFORMATION FOR CANDIDATES

The total mark for this paper is 45.
Figures in brackets printed down the right-hand side of pages indicate the marks awarded to each question or part question.

For Examiner's use only	
Question Number	Marks
1	
2	
3	
4	
5	
6	
Total Marks	

Examiner Only	
Marks	Remark

1

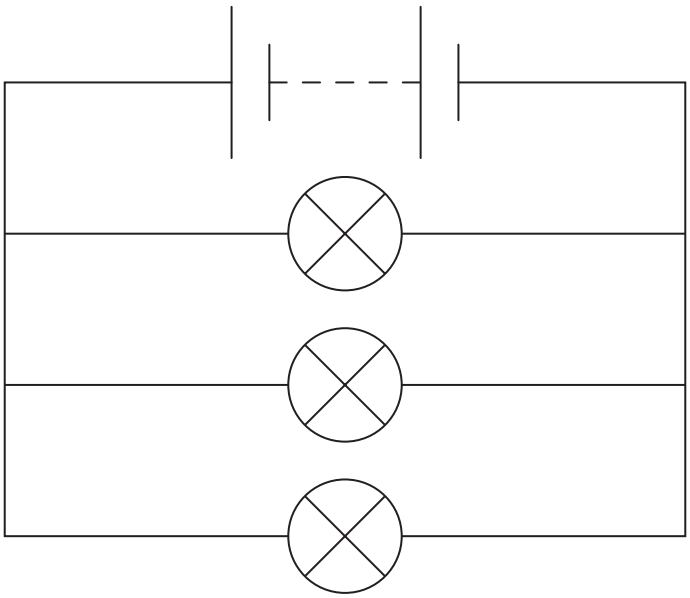

The diagram below shows some bulbs connected in parallel.

(a) Give two advantages of connecting bulbs in parallel rather than in series.

1. _____ [1]

2. _____ [1]

(b) **(i)** The battery supplies a voltage of 6 V in the circuit above. How much voltage will each bulb receive?

Choose from:

3 V **6 V** **2 V**

Answer _____ [1]

(ii) What would happen to the brightness of the bulbs if more batteries were added to the circuit?

_____ [1]

(iii) Suggest two other changes that would occur in the circuit if more batteries were added.

1. _____ [1]

2. _____ [1]

(c) **(i)** Name the type of meter that should be used to measure the current flowing in the circuit.

_____ [1]

(ii) Name the unit of electric current.

Choose from:

volt **watt** **amp** **joule**

Answer _____ [1]

Examiner Only	
Marks	Remark

Examiner Only	
Marks	Remark

2 **(a)** Use lines to match each energy source with the correct description below.

energy source	description
coal	A renewable source used directly to turn turbines
wind	A fuel that is burned in power stations
light	A source that releases energy through radioactive decay
nuclear	A source used by solar cells to produce electricity

[3]

(b)

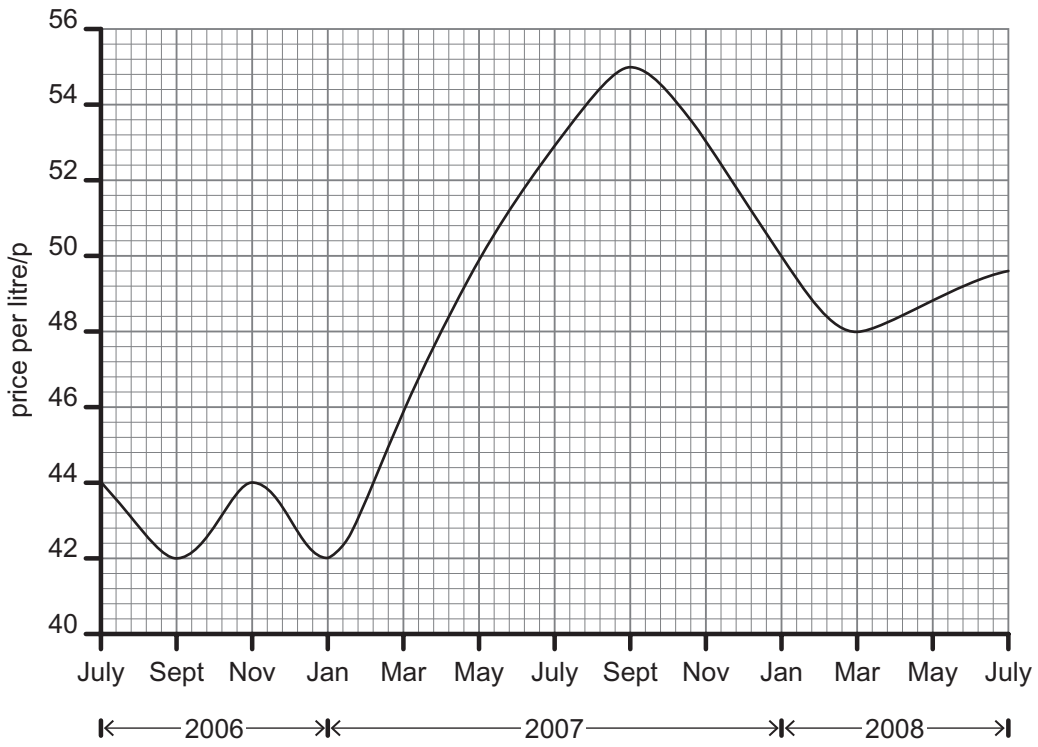

Kilroot power station in Northern Ireland can use oil or gas depending on the cost. The graph below shows the price of gas per litre from July 2006 to July 2008.

(i) How much did 1 litre of gas cost in November 2006?

Answer _____ p [1]

(ii) During which period of time did gas cost more than 50 p per litre?

from _____ to _____ [1]

(iii) Oil and gas are both described as non-renewable energy sources. What is meant by the term “non-renewable”?

_____ [1]

(iv) Explain fully an environmental disadvantage to using oil or gas in power stations.

_____

_____

_____ [2]

Examiner Only	
Marks	Remark

3

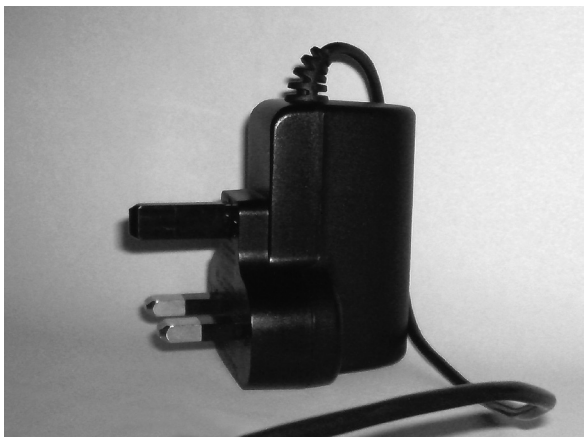

The picture below shows a mobile phone charger.

Examiner Only	
Marks	Remark

(a) (i) When the charger is being used it supplies a voltage of 6 V and current of 3 A to the phone.

Use the equation:

power = **voltage** × **current**

to calculate the power supplied to the phone.

(Show your working out.)

Answer _____ [2]

(ii) Name the unit of power.

Choose from:

joule **ohm** **watt**

Answer _____ [1]

Examiner Only	
Marks	Remark

(b) Mobile phones use microwaves to transmit signals.

(i) Name a possible health risk associated with the use of microwaves in mobile phones.

_____ [1]

(ii) Suggest **one** way to reduce this health risk.

_____ [1]

(c) Mobile phones can use both digital and analogue signals.

(i)

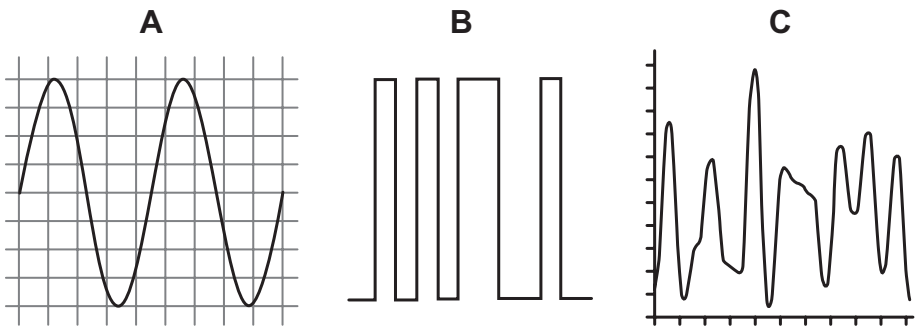

Which diagram (**A**, **B** or **C**) below shows a digital signal?

© CCEA GCSE Single Award in Science Foundation Tier by A G McFarland, C Murphy & J Napier, page 113, published by Hodder Education, 2009. ISBN 978 0340 974728. 'Reproduced by permission of Hodder Education'

Answer _____ [1]

(ii) Give **one** reason why digital signals are better than analogue signals.

_____

_____ [1]

4

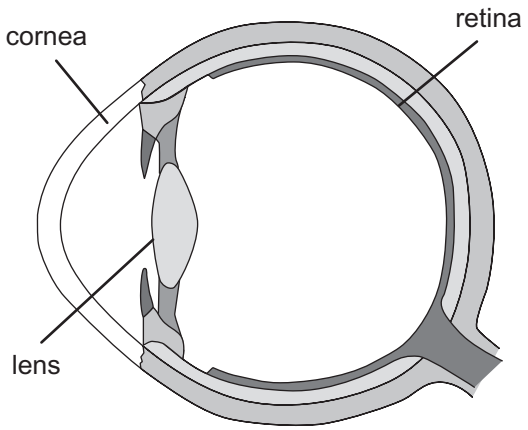

The diagram below shows the human eye.

© CCEA GCSE Single Award in Science Foundation Tier by A G McFarland, C Murphy & J Napier, page 114, published by Hodder Education, 2009. ISBN 978 0340 974728. 'Reproduced by permission of Hodder Education'

(a) Use the diagram and your knowledge to answer the following questions.

(i) Name the part of the eye where the image is formed.

_____ [1]

(ii) Name the part of the eye that refracts light most.

_____ [1]

(iii) What does the term "refract" mean?

_____ [1]

(b) The type of lens found in the eye is a convex lens. Name the other type of lens and describe what it does to parallel rays of light.

Name _____

Description _____

_____ [2]

Examiner Only	
Marks	Remark

(c) Tommy walks into the opticians and explains:

"when I hold a book close the words appear clear but when I hold it at arms length the words appear blurry"

(i) What common eyesight problem is Tommy suffering from?

_____ [1]

(ii) Suggest what is wrong with the lens in Tommy's eye that might cause this problem.

_____ [1]

Examiner Only	
Marks	Remark

5

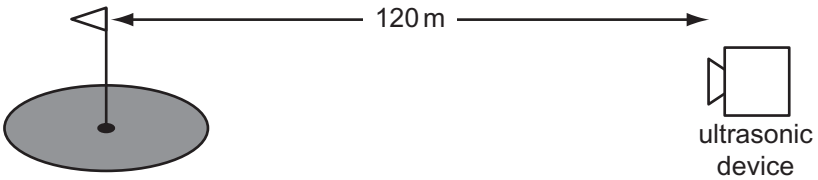

The diagram below shows how a golfer can use an ultrasonic (ultrasound) device to measure the distance to the flag.

(a) The device shows a distance of 120 m and the return time for the signal was 0.8 s.

Use the equation:

$$\textbf{speed} = \frac{\textbf{distance}}{\textbf{time}}$$

to calculate the speed of sound in air.

(Show your working out.)

Answer _____ m/s [3]

(b) **(i)** Explain fully what is meant by the term "ultrasound".

_____

_____

_____ [2]

(ii) Apart from measuring distance give another use of ultrasound.

_____ [1]

Examiner Only	
Marks	Remark

(c) Ultrasound is a longitudinal wave and light is an example of the other type of wave.

(i) Name this other **type** of wave.

_____ [1]

(ii) State **one** feature both light and sound waves have in common.

_____ [1]

Examiner Only	
Marks	Remark

6 The table below shows the cost per unit of generating electricity from some energy sources available in the UK.

Energy source	Building cost/p	Fuel cost/p	Running cost/p	Decommissioning cost/p	Total cost/p
Coal	1.1	1.5	0.3	0.1	3.0
Gas	0.4	2.5	0.5	0.1	3.5
Nuclear	1.5	0.5	0.5	2.5	5.0
Wind	4.2	none	0.9	0.2	5.3
Tidal	4.9	none	1.7	0.2	

(a) Calculate the total cost per unit of using **tidal** energy.

Answer _____ p [1]

(b) Use the information in the table to state two differences between the costs of using renewable sources compared to using non-renewable sources for electricity generation.

1. _____

_____

2. _____

_____ [2]

Nuclear power has the most expensive decommissioning cost.

(c) Describe fully what happens during decommissioning and suggest **one** reason why it is so expensive.

_____

_____

_____

_____

_____ [3]

(d) Apart from cost give **one** disadvantage of using tidal energy.

_____

_____ [1]

Examiner Only

Marks	Remark

THIS IS THE END OF THE QUESTION PAPER

Permission to reproduce all copyright material has been applied for.
In some cases, efforts to contact copyright holders may have been unsuccessful and CCEA will be happy to rectify any omissions of acknowledgement in future if notified.

112910