Rewarding Learning

Centre Number	
71	

Candidate Number

General Certificate of Secondary Education
2010–2011

Science: Single Award (Modular)

Electricity, Waves and Communication Module 5

Foundation Tier

[GSC51]

THURSDAY 24 FEBRUARY 2011, MORNING

GSC51

TIME

45 minutes.

INSTRUCTIONS TO CANDIDATES

Write your Centre Number and Candidate Number in the spaces provided at the top of this page.
Write your answers in the spaces provided in this question paper.
Answer **all six** questions.

INFORMATION FOR CANDIDATES

The total mark for this paper is 45.
Figures in brackets printed down the right-hand side of pages indicate the marks awarded to each question or part question.

For Examiner's use only	
Question Number	Marks
1	
2	
3	
4	
5	
6	
Total Marks	

1 The diagrams below show two different electrical meters (A and B).

Examiner Only	
Marks	Remark

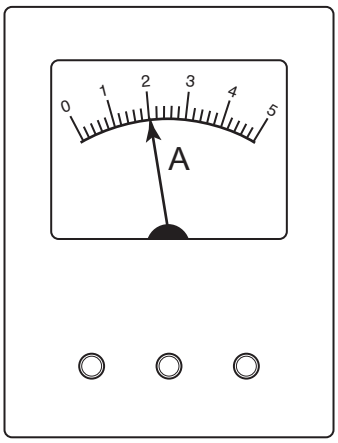

A

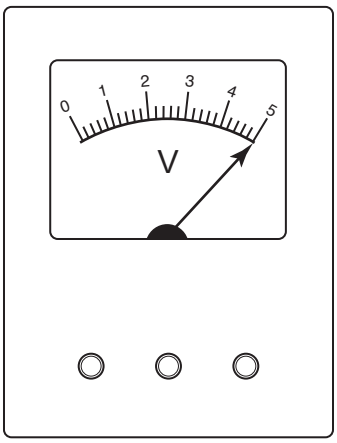

B

(a) For each meter (**A** and **B**) state the type of meter and the reading shown on it.

(i) Meter A

Type _____ [1]

Reading _____ A [1]

(ii) Meter B

Type _____ [1]

Reading _____ V [1]

(b)

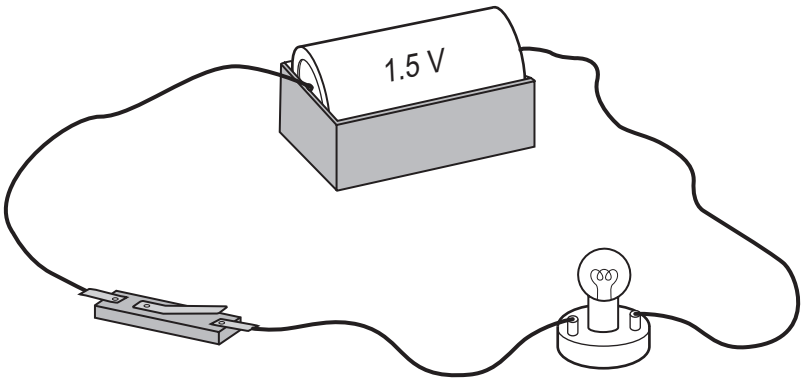

Shown below is a simple electric circuit.

(i) Complete the following sentence.

Choose from:

parallel **series** **short**

The circuit shown above is a _____ circuit. [1]

(ii) Using the correct symbols draw the diagram for this electrical circuit.

[3]

Examiner Only	
Marks	Remark

Examiner Only	
Marks	Remark

2 **(a)** Below are features of waves and their descriptions. Using lines, match each feature with the correct description.

Feature	Description
	Length of one complete wave
Amplitude	
	The height of a wave
Wavelength	
	A reflected sound wave
Frequency	
	Number of vibrations per second

[3]

(b) Complete the following sentences.

Choose from:

audible **ultrasound** **noise** **frequency**

Humans can hear sounds with a _____ between

20 Hz and 20 kHz. This is called the _____ range.

Unwanted sound or sound that is too loud is called _____ .

[3]

(c) Give two factors which can affect our hearing.

1. _____

2. _____ [2]

(d) Suggest **one** way we can protect ourselves against hearing damage.

_____ [1]

3

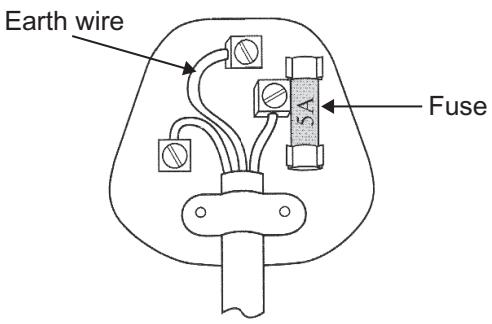

The diagram below shows a plug used on an electrical appliance.

(a) Why has an earth wire been connected?

Choose from:

gives more power : for double insulation : for safety

_____ [1]

(b) Which of the following statements about fuses is **not** true?

A fuse breaks the circuit when there is a fault.
A fuse should be connected to the earth wire.
A fuse melts if the current becomes too high.

_____ [1]

(c) The plug has a 5 A fuse but the appliance uses a maximum of 6 A in normal use. Complete the following sentence.

Choose from:

too high : correct : too small

The value of the fuse is _____ [1]

(d) Complete the table to give the missing name and colour of the wires inside the plug.

Name	Colour
Earth	Green + Yellow
Neutral	
	Brown

[2]

Examiner Only	
Marks	Remark

4

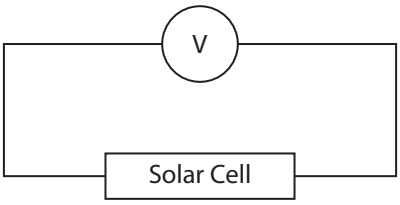

(a) To investigate the electricity produced by a solar cell pupils set up the following circuit.

The circuit was taken outside and different percentages of the solar cell were covered in black paper.

The voltage was then recorded. The results are given below.

% panel covered	voltage/mV
20	60
40	45
60	30
80	15
100	0

(i)

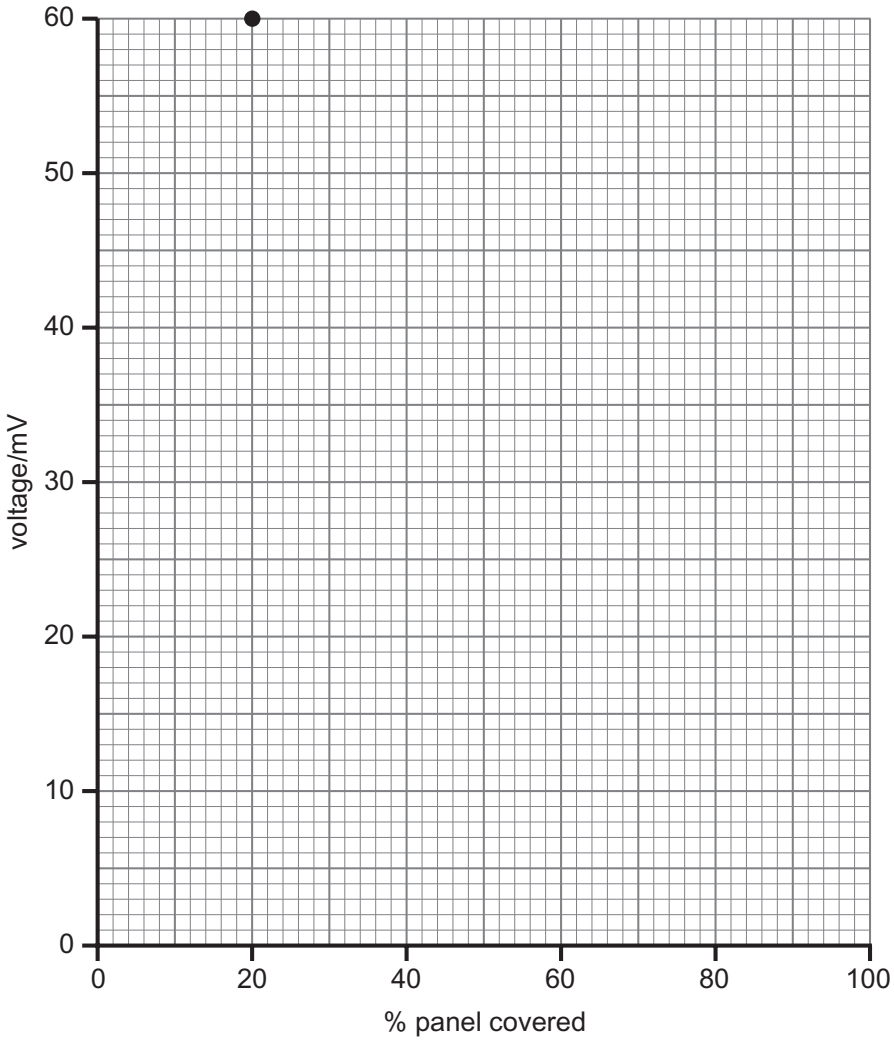

Complete the graph for these results on the grid below.

[2]

Examiner Only	
Marks	Remark

(ii) State a conclusion from this investigation.

_____

_____ [1]

(iii) When this experiment was carried out the next day by the same people using the same equipment a different set of results were found.
Explain fully what might have caused the results to be different.

_____

_____

_____ [2]

(b) Visible light is one part of the electromagnetic spectrum.

(i) Name another wave type from the electromagnetic spectrum.

_____ [1]

(ii) State **one** feature all electromagnetic waves have in common.

_____ [1]

Examiner Only	
Marks	Remark

5

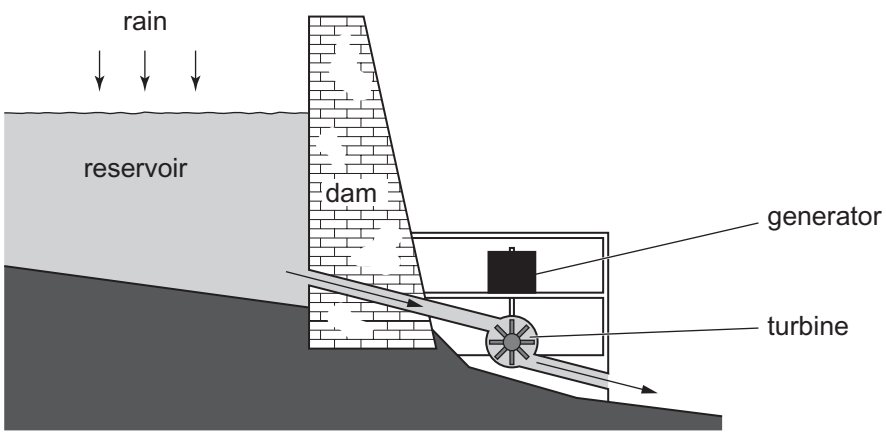

The diagram below shows a hydroelectric power station.

© CCEA GCSE Single Award Science Foundation Tier by A McFarland, C Murphy & J Napier, page 107, published by Hodder Education, 2009. ISBN 9780340974728. "Reproduced by permission of Hodder Education".

(a) (i) Hydroelectric power is a renewable energy source.

Use the diagram and your knowledge to explain fully why hydroelectric power is a renewable energy source.

_____

_____

_____ [2]

(ii) Suggest **one** reason why hydroelectric power stations are usually built in mountainous areas.

_____ [1]

(iii) Name **two** other renewable energy sources.

_____ and _____ [1]

(b) Describe and explain **one** environmental disadvantage of using hydroelectric power stations.

_____

_____

_____ [2]

Examiner Only	
Marks	Remark

(c)

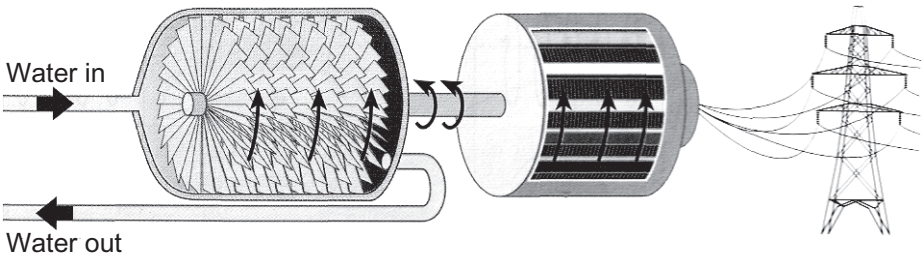

The diagram below shows the operation of a turbine and generator.

© GCSE Single Award Science for CCEA by T Laverty, J Napier & R White, page 204, published by Hodder Education, 2006, ISBN 9780340926000. "Reproduced by permission of Hodder Education".

Explain fully how the turbine and generator produce electricity.

_____

_____

_____

_____ [3]

Examiner Only	
Marks	Remark

Examiner Only	
Marks	Remark

6 **(a)** The pictures below show a bathroom and a bedroom.

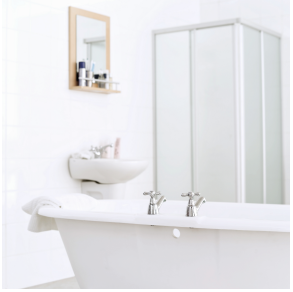

© George Doyle/Stockbyte/Thinkstock

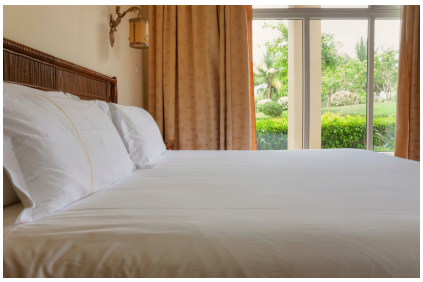

© istockphoto/Thinkstock

Suggest why your voice will sound more powerful in the bathroom rather than the bedroom.

_____

_____

_____

_____ [3]

(b)

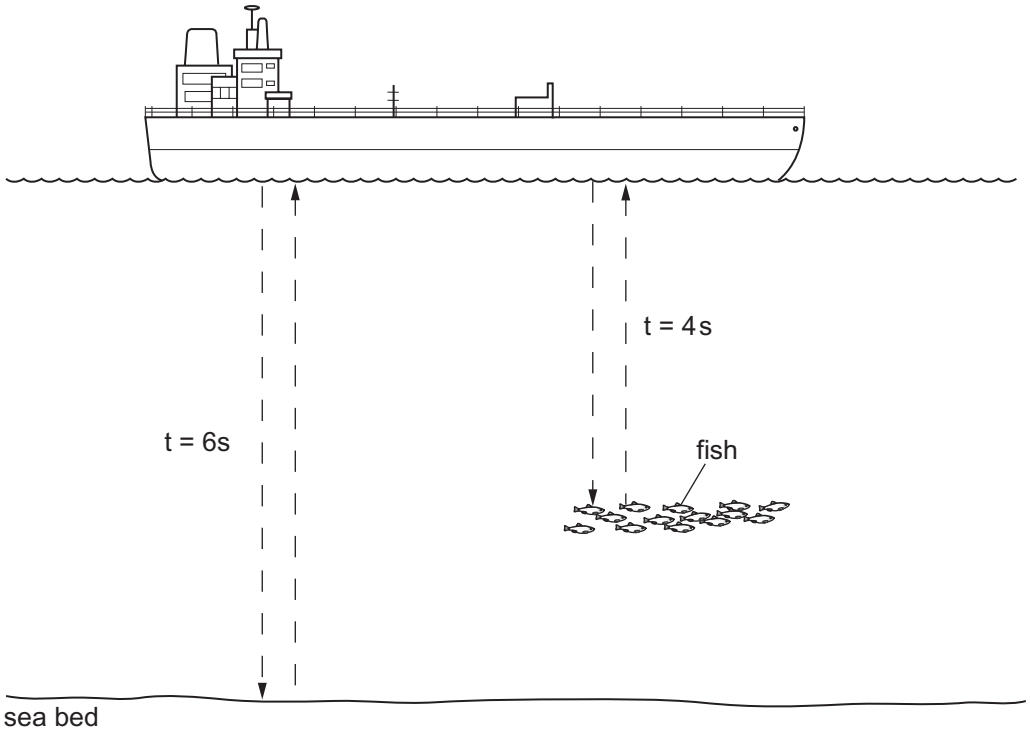

Ultrasound can be used for both depth measurement and locating fish as shown in the diagram below.

The times shown on the diagram are the **return times** for the ultrasound and the speed of sound in water is 1500 m/s.

Use the equation:

$$\text{speed} = \frac{\text{distance}}{\text{time}}$$

to calculate the height of the fish above the sea bed.

Answer _____ m [4]

Examiner Only	
Marks	Remark

THIS IS THE END OF THE QUESTION PAPER

Permission to reproduce all copyright material has been applied for.
In some cases, efforts to contact copyright holders may have been unsuccessful and CCEA will be happy to rectify any omissions of acknowledgement in future if notified.

111811