StudentBounty.com

Rewarding Learning

Centre Number

71

Candidate Number

General Certificate of Secondary Education
2011

Science: Physics

Paper 2
Foundation Tier

[G7603]

G7603

WEDNESDAY 15 JUNE, MORNING

TIME

1 hour 15 minutes.

INSTRUCTIONS TO CANDIDATES

Write your Centre Number and Candidate Number in the spaces provided at the top of this page.
Write your answers in the spaces provided in this question paper.
Answer **all five** questions.

INFORMATION FOR CANDIDATES

The total mark for this paper is 100.
Quality of written communication will be assessed in Question **4(a)(iii)**.
Figures in brackets printed down the right-hand side of pages indicate the marks awarded to each question or part question.
Details of calculations should be shown.
Units must be stated with numerical answers where appropriate.

For Examiner's use only	
Question Number	Marks
1	
2	
3	
4	
5	
Total Marks	

6348

www.StudentBounty.com

Examiner Only	
Marks	Remark

1 **(a)** Albert carries out an experiment using the apparatus shown in the diagram below, to see how the compression of a spring depends on the load applied. He measures the total length of the spring when different loads are applied.

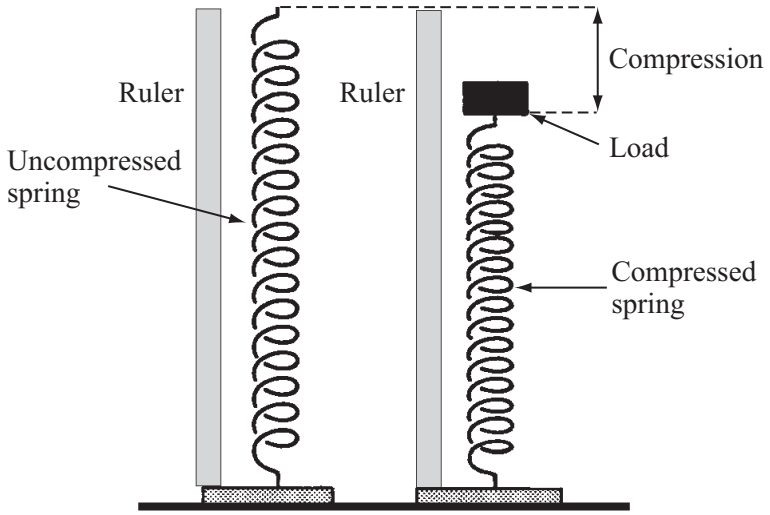

A graph of his results is shown below.

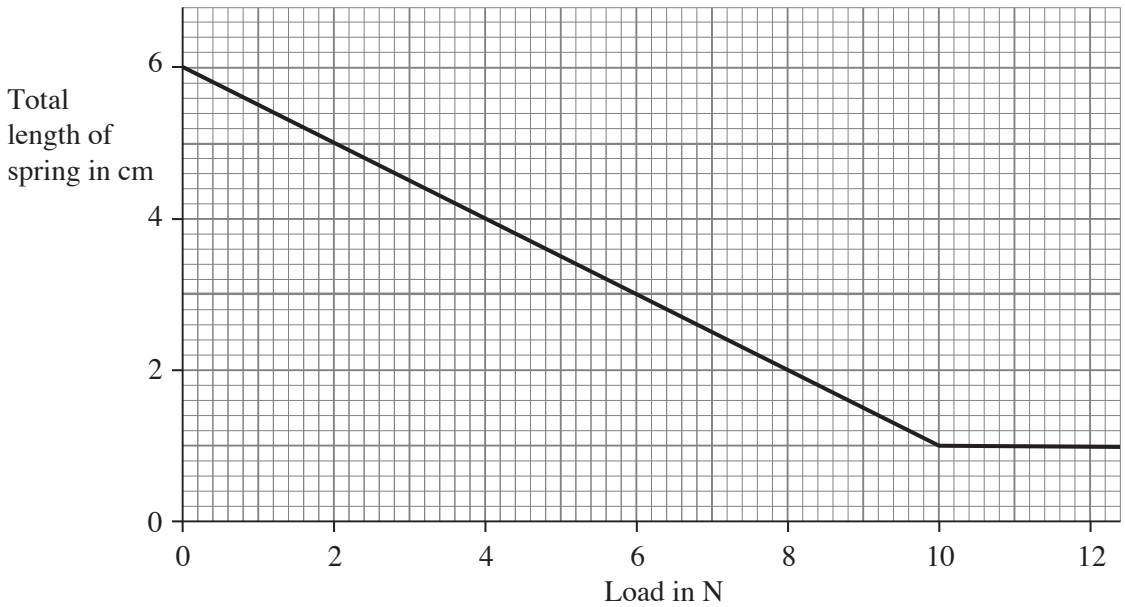

(i) Explain why the total length of the spring remains constant when the applied load is 10 N or more.

_____

_____ [1]

www.StudentBounty.com

(ii) What was the length of the spring when no load was placed on it?

_____ [1]

For a given load placed on the spring the compression is defined as;

Compression of spring	=	*Length of spring with no load*	– *Length of spring with a load*

(iii) Complete the table below to show how the compression changes for different loads.

Load in N	0	2	4	8
Compression in cm	0			

[3]

(iv) What relationship between compression and load does Albert's measurements indicate? Explain your answer.

Relationship _____

Explanation _____

_____ [2]

(b)

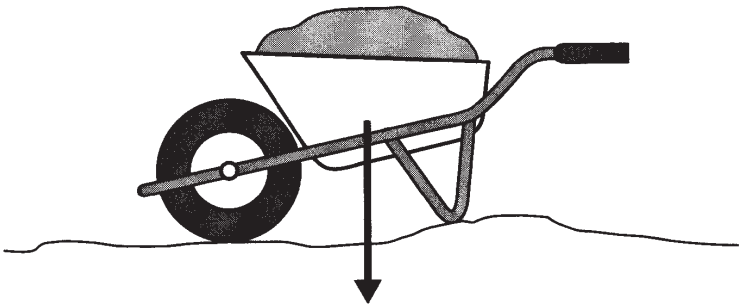

A wheelbarrow, shown in the diagram below, is an example of a lever. The total weight of the wheelbarrow and the load is marked.

(i) On the diagram below, mark, carefully:
- the position of the pivot with the letter P
- the position of the centre of gravity of the wheelbarrow and its load, with the letter X
- the position where the effort is applied and its direction. [3]

Examiner Only	
Marks	Remark

www.StudentBounty.com

Examiner Only	
Marks	Remark

(ii) What feature of the design of the wheelbarrow makes it possible to lift it and its load using a smaller effort?

_____

_____

_____ [1]

(c) The diagram below shows Miriam holding a bucket. Miriam's forearm is stationary and horizontal.

(i)

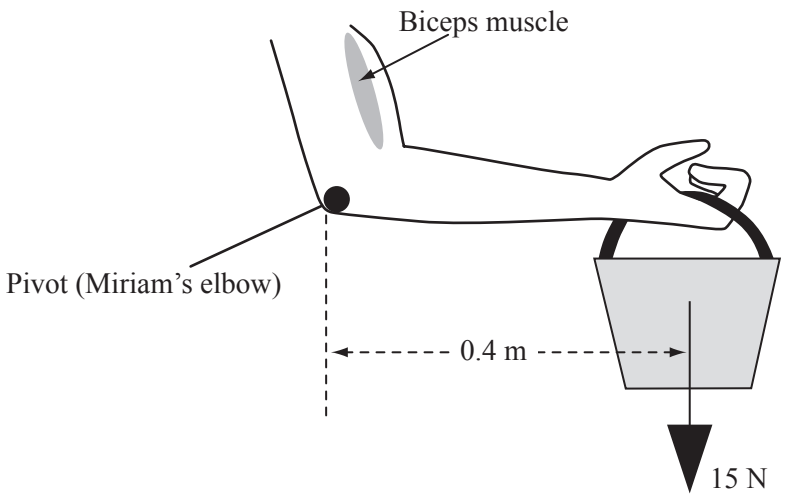

Calculate the moment of the 15 N force about the pivot and state its direction.
Remember to include the correct unit for moment.
You are advised to show clearly how you get your answer.

Moment = _____

Direction = _____ [4]

(ii) The biceps muscle exerts a force. This force creates an anticlockwise moment about the pivot, which is Miriam's elbow. On the diagram mark the position and direction of this force. [1]

www.StudentBounty.com

(iii) Miriam's forearm acts like a lever. In the diagram opposite it is horizontal and stationary. What does this tell you about the clockwise and anticlockwise moments of the forces acting on her forearm?

_____ [1]

(d)

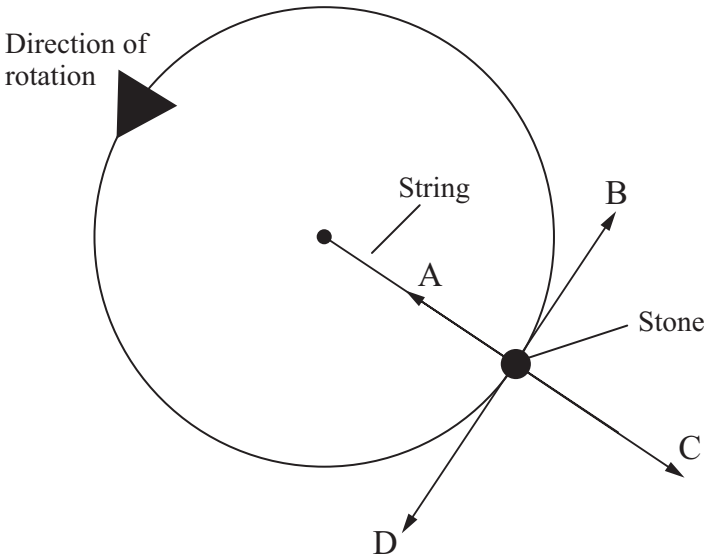

A stone is tied to a length of string. The diagram below shows the stone being made to move in a circle.

(i) When it moves in a circle a centripetal force acts on the stone. Which of the arrows labelled A, B, C or D shows the direction of this force?

_____ [1]

(ii) What provides this centripetal force?

_____ [1]

(iii) If the string broke which of the arrows shows the direction the stone would then move?

_____ [1]

Examiner Only	
Marks	Remark

www.StudentBounty.com

2 **(a)** **(i)** Devices convert energy from one form to another.
Complete the table below for some common devices.
The first one has been done for you.

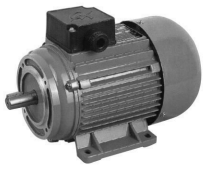 © http://www.china-electric-motor.com	An electric motor is designed to change *Electrical* energy to *kinetic* energy
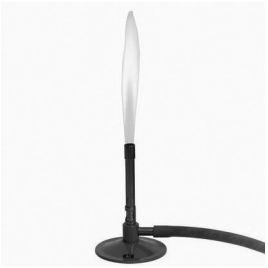 © Stockbyte/Getty Images	**(i)** A Bunsen burner is designed to change _____ energy to _____ energy
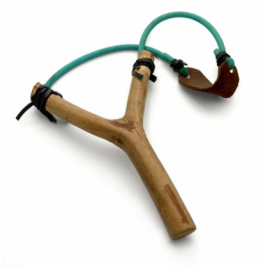 © iStockphoto/Thinkstock	**(ii)** A catapult is designed to change _____ energy to _____ energy
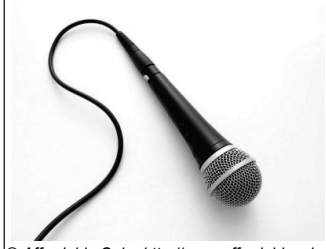 © Affordable Cebu http://www.affordablecebu.com/load/technology/8_effective_ways_in_using_your_microphone_up_to_more_than_5_years/7-1-0-1451	**(iii)** A microphone is designed to change _____ energy to _____ energy

[3]

Examiner Only

Marks	Remark

www.StudentBounty.com

All energy transfers obey the Principle of Conservation of Energy.

(ii) State the Principle of Conservation of Energy.

_____

_____ [2]

(b) Most fuels used today are fossil fuels. One such fuel is coal.

(i) Explain how the energy stored in coal was dependent on the Sun's energy.

_____

_____

_____ [3]

(ii) Name two **other** fossil fuels widely used in Britain and Ireland.

_____

_____ [2]

Many people today are concerned about global warming.

(iii) Describe how energy from the Sun is trapped in the Earth's atmosphere.

_____

_____

_____

_____ [3]

(iv) Outline one harmful effect on the environment of Northern Ireland if global warming was to continue unchecked.

_____

_____

_____ [1]

Examiner Only	
Marks	Remark

www.StudentBounty.com

Recently the UK government gave approval for the construction of more nuclear power stations. This has been met with approval from some people and disapproval from others.

(v) State one **environmental** reason why building nuclear power stations may be a **good** idea.

_____

_____ [1]

(vi) State one **environmental** reason why building nuclear power stations may be a **bad** idea.

_____

_____ [1]

(c)

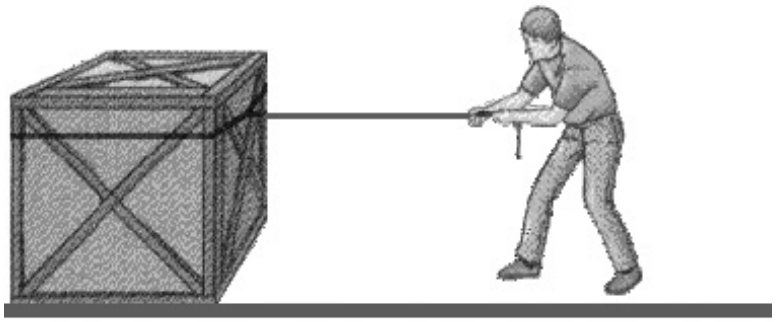

John pulls a crate over rough ground using a force of 200 N.
He moves the crate 3 m.

Calculate the work done by John.
You are advised to show clearly how you get your answer.

Work done = _____ J [3]

Examiner Only	
Marks	Remark

www.StudentBounty.com

(d)

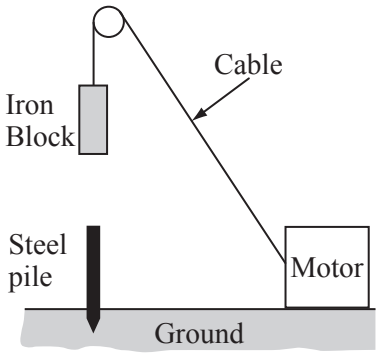

On building sites, a steel pile is driven into the ground by allowing a heavy iron block to fall vertically onto the pile. The diagram below shows the main parts of this arrangement.

The motor does 30 **kJ** of **useful** work in raising the iron block above the steel pile. The electrical energy required to do this is 40 **kJ**.

(i) Calculate the efficiency of the motor.
You are advised to show clearly how you get your answer.

Efficiency = _____ [3]

(ii) The motor takes 12 seconds to raise the iron block above the pile. Calculate the **output power** of the motor.
You are advised to show clearly how you get your answer.

Output power of the motor = _____ kW [3]

Examiner Only	
Marks	Remark

www.StudentBounty.com

Examiner Only	
Marks	Remark

3 **(a)** **(i)** Waves can be described as transverse or longitudinal. Give an example of each type.

Transverse _____

Longitudinal _____ [2]

(ii) State the difference between transverse and longitudinal waves in terms of the vibrations of the atoms of a material as they pass through the material.

_____

_____

_____

_____ [3]

(b)

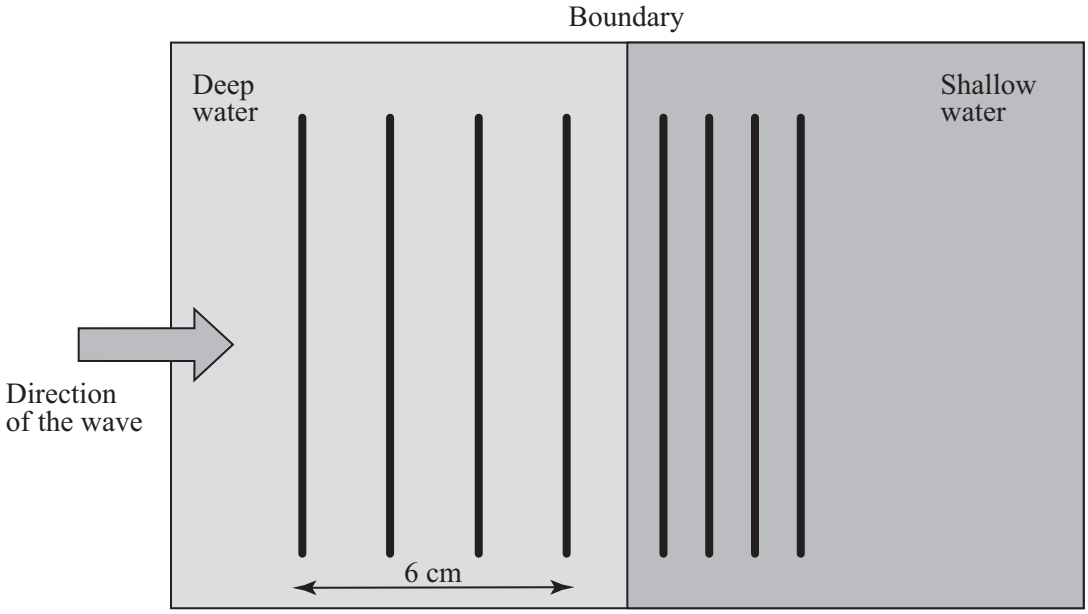

The diagram below shows what happens when a water wave moves from deep water to shallow water. The diagram is not full scale.

(i) What is the wavelength of the water wave in the deep water?

Wavelength in deep water = _____ cm [1]

www.StudentBounty.com

The water wave is made by a long bar vibrating in the water.

Examiner Only	
Marks	Remark

(ii) The long bar makes 20 vibrations in 5 seconds.
Calculate the frequency of the water wave produced.
You are advised to show clearly how you get your answer.
Include the appropriate unit in your answer.

Frequency = _____ [3]

(iii) Using your answers to parts **(i)** and **(ii)** calculate the speed of the water wave in the deep water.
You are advised to show clearly how you get your answer.

Speed in deep water = _____ cm/s [4]

www.StudentBounty.com

The direction of the boundary is now changed so that the water wave enters the shallow water at an angle as shown in the diagram below.

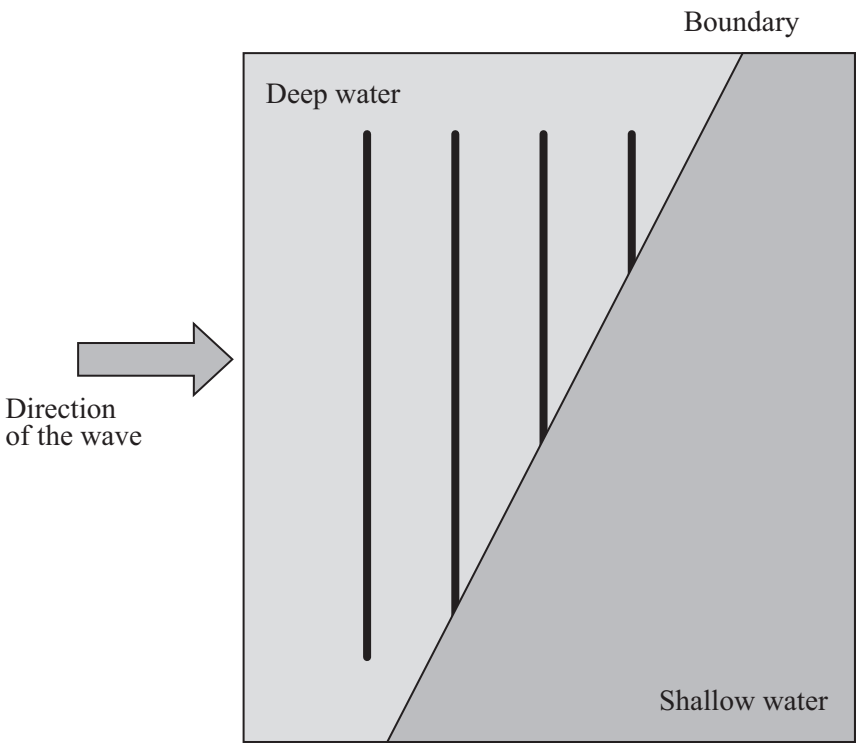

(iv) Complete the diagram to show the water wave in the shallow water. [4]

(v) What is the name for this change in direction of the water wave?

_____ [1]

(vi) State what causes this change of direction.

_____ [2]

Examiner Only	
Marks	Remark

www.StudentBounty.com

BLANK PAGE

(Questions continue overleaf)

www.StudentBounty.com

4 **(a)** The diagram below shows a simple make and break electric doorbell.

(i)

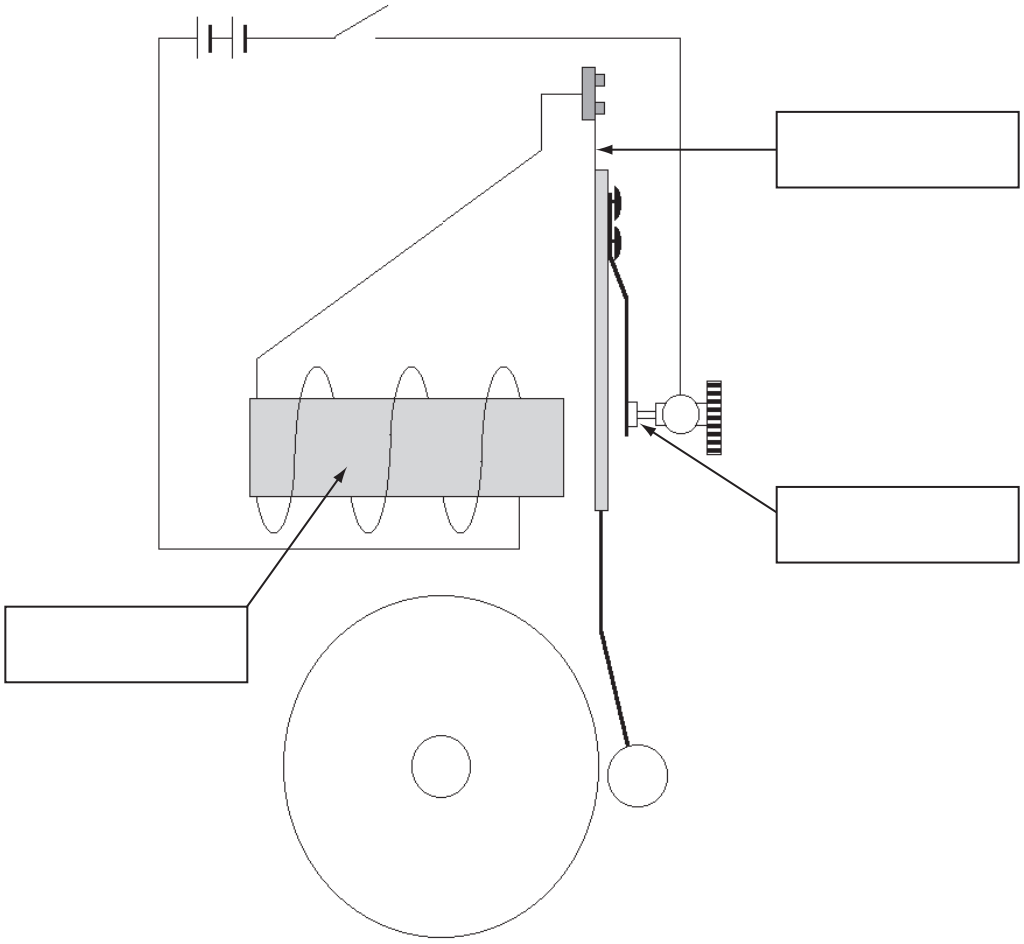

Label the parts marked by arrows and write the name inside the box. Choose your labels from the list below.

Armature	**Soft iron core**	**Springy metal strip**
Make and break contact	**Hammer**	**Gong**

[3]

Examiner Only	
Marks	Remark

www.StudentBounty.com

(ii) Explain why the hammer strikes the gong when the switch is closed.

_____

_____

_____

_____ [3]

(iii) Although the switch remains closed, the hammer moves back to its starting position. There are two reasons why this happens. State what they are.

_____

_____

_____

_____ [2]

Quality of written communication [1]

(iv) When the hammer returns to its starting position it again moves towards the gong.
What action causes this to happen?

_____

_____ [1]

(b) **(i)** Describe the difference between alternating current (a.c.) and direct current (d.c.).

_____

_____

_____ [2]

Examiner Only	
Marks	Remark

www.StudentBounty.com

Examiner Only	
Marks	Remark

(ii)

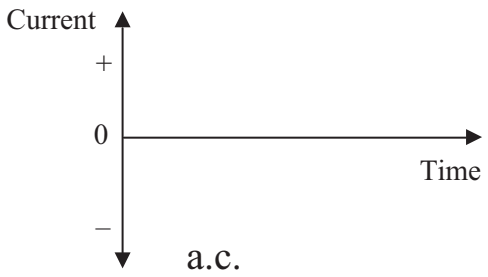

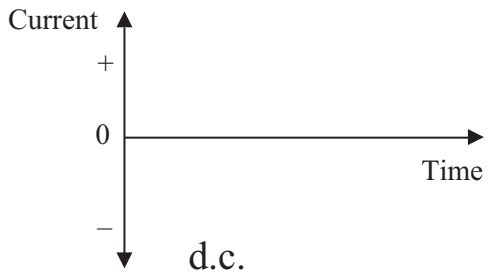

On the axes below show how an a.c. and a d.c. might vary, if at all, with time.

[2]

(iii) Name the type of current, alternating or direct, produced by the following.

A battery _____

Mains electricity _____ [2]

(c) An electric fire has a power rating of 1kW.

(i) How many joules of electrical energy does it use every second?

_____ J [1]

(ii) How many kWh does it use in 3 hours?

No of kWh = _____ [1]

(iii) Electricity costs 13p per kWh. How much does it cost to run this electric fire for the three hours?

Cost = _____ pence [1]

www.StudentBounty.com

(d)

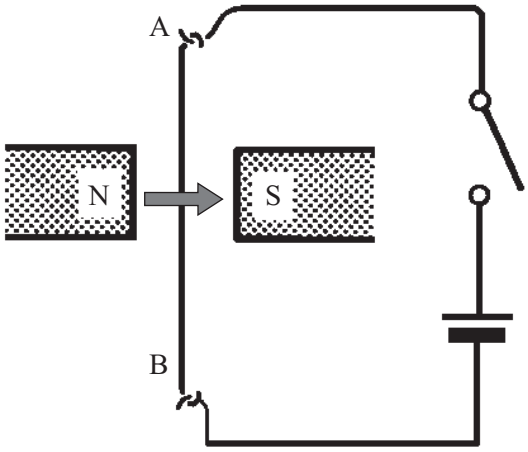

The diagram shows a wire suspended between the poles of a magnet. The wire is free to move in any direction.
The magnetic field direction is shown by the arrow from the north pole (N) to the south pole (S).

When a current is passed along the wire from A to B what will the wire do?
Tick the correct response from those listed below.

The wire will not move. ☐

The wire will move towards the south (S) pole. ☐

The wire will move towards the north (N) pole. ☐

The wire moves out of the page towards you. ☐ [1]

Examiner Only	
Marks	Remark

www.StudentBounty.com

Examiner Only	
Marks	Remark

5 **(a)** The list below contains several statements about the Solar System. Some of these are true and others false. Tick (✓) those that are true.

1. The Sun is a star. ☐
2. All planets move around the Sun. ☐
3. The space between the Earth and Sun is mostly oxygen. ☐
4. Our solar system is larger than the Milky Way galaxy. ☐
5. Mercury is the planet closest to the Sun. ☐
6. Jupiter is closer to the Earth than Mars. ☐
7. Some comets orbit the Sun. ☐
8. Our Solar System is part of the Milky Way galaxy. ☐ [5]

(b) **(i)** What is the name of the Earth's natural satellite? _____ [1]

(ii) State two uses of man-made satellites orbiting the Earth.

_____

_____ [2]

(c) **(i)** What is a light year?

_____

_____

_____ [2]

(ii) Give one reason why, at present, it is not possible for humans to travel to a planet which orbits a star that is 5 light years away.

_____

_____

_____ [1]

www.StudentBounty.com

Examiner Only	
Marks	Remark

(d) Nebulae are clouds of gas in space. Nebulae are places where stars are formed.

(i) Describe and explain what happens in nebulae in the first stage of a star's formation.

Description _____

Explanation _____ [2]

In the later stages of star formation the nebula flattens as it spins with a bulge in the centre as shown below. The bulge eventually becomes a star.

(ii) What has to happen to the gas in this bulge at this stage before the star gives out light?

_____

_____ [1]

(iii) What is the name of the process by which the star produces energy?

_____ [1]

THIS IS THE END OF THE QUESTION PAPER

www.StudentBounty.com

Permission to reproduce all copyright material has been applied for.
In some cases, efforts to contact copyright holders may have been unsuccessful and CCEA will be happy to rectify any omissions of acknowledgement in future if notified.

111060

www.StudentBounty.com