OCR
RECOGNISING ACHIEVEMENT

**F**

**B261B**

**GENERAL CERTIFICATE OF SECONDARY EDUCATION**

**MATHEMATICS B (MEI)**

Paper 1 Section B (Foundation Tier)

**MONDAY 19 MAY 2008**

Morning

Time: 45 minutes

Candidates answer on the question paper
**Additional materials (enclosed):** None

**Additional materials (required):**
Geometrical instruments
Scientific or graphical calculator
Tracing paper (optional)

*CUP/T48329*

| Candidate Forename | | Candidate Surname | |
|---|---|---|---|

| Centre Number | | | | | | Candidate Number | | | | |
|---|---|---|---|---|---|---|---|---|---|---|

**INSTRUCTIONS TO CANDIDATES**

- Write your name in capital letters, your Centre Number and Candidate Number in the boxes above.
- Use blue or black ink. Pencil may be used for graphs and diagrams only.
- Read each question carefully and make sure that you know what you have to do before starting your answer.
- Answer **all** the questions.
- Show all your working. Marks may be given for a correct method even if the answer is incorrect.
- Do **not** write in the bar codes.
- Write your answer to each question in the space provided.

**INFORMATION FOR CANDIDATES**

- The number of marks is given in brackets [ ] at the end of each question or part question.
- You are expected to use a calculator for this section of the paper.
- Use the $\pi$ button on your calculator or take $\pi$ to be 3.142 unless the question says otherwise.
- The total number of marks for this Section is **36**.
- Section B starts with question 10.

| FOR EXAMINER'S USE | |
|---|---|
| SECTION B | |

This document consists of **12** printed pages.


© OCR 2008 [100/1143/2] OCR is an exempt Charity

**Formulae Sheet: Foundation Tier**

**Area of trapezium** $= \frac{1}{2}(a + b)h$

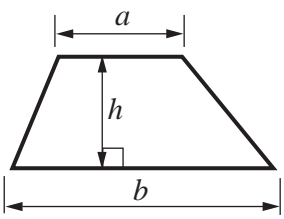


**Volume of prism** = (area of cross-section) × length

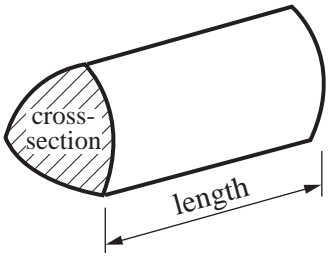


**PLEASE DO NOT WRITE ON THIS PAGE**

© OCR 2008

**10** Which **metric** unit would it be best to use for measuring

**(a)** the distance from London to Liverpool,

**(a)** ..... [1]

**(b)** the mass of a slice of bread,

**(b)** ..... [1]

**(c)** the length of a football pitch,

**(c)** ..... [1]

**(d)** the capacity of a car's fuel tank?

**(d)** ..... [1]

**11** **(a)** The full price of a car is £24 000.
In a sale this price is reduced by 15%.

Work out 15% of £24 000.

**(a)** £ ..... [2]

**(b)** Raj has a car for sale at £1800.

Liz offers to pay $\frac{4}{5}$ of this price.

Work out how much Liz offers to pay.

**(b)** £ ..... [2]

**(c)** A "take away" sandwich costs £2.80.
If it is eaten in the café, VAT at 17.5 % is added to this cost.

Work out 17.5% of £2.80 .

**(c)** ..... p [2]

© OCR 2008

**12**

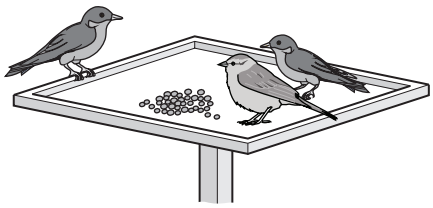

Each day Sam records the types of birds visiting his bird feeder while he is having breakfast.

Here is Tuesday's list.

| | | | | |
|---|---|---|---|---|
| Great tit | Chaffinch | Sparrow | Great tit | Sparrow |
| Blue tit | Blue tit | Robin | Blue tit | Great tit |
| Sparrow | Sparrow | Chaffinch | Sparrow | Blue tit |
| Blue tit | Chaffinch | Sparrow | Blue tit | Sparrow |

**(a)** Complete the frequency table.

| Type of Bird | Tally | Frequency |
|---|---|---|
| Blue tit | | |
| Chaffinch | | |
| Great tit | | |
| Robin | | |
| Sparrow | | |

[2]

© OCR 2008

**(b)**

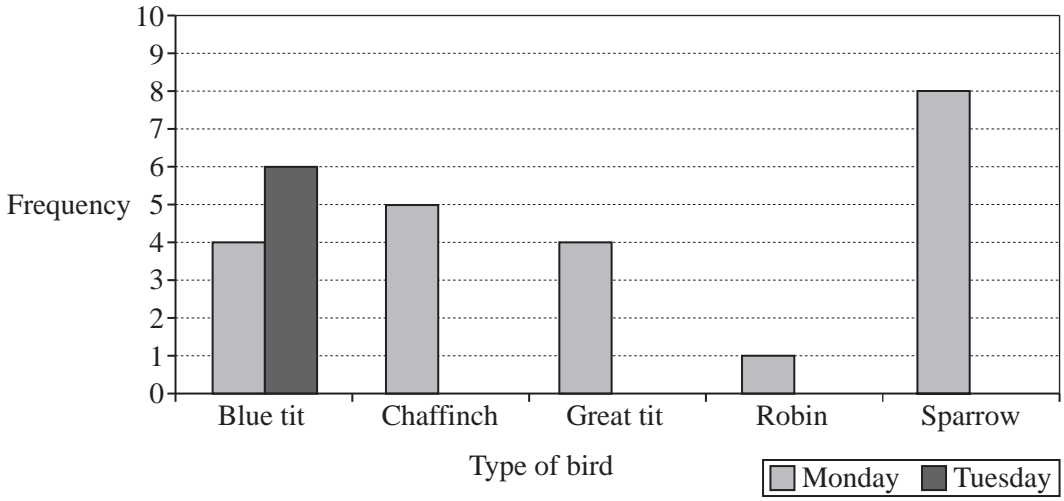

Complete the bar chart to show his results for Monday and Tuesday.

[1]

**(c)** How many birds were recorded on Monday?

**(c)** ..... [2]

**(d)** Which type of bird did Sam see the least number of times during the two days?

**(d)** ..... [1]

**(e)** After collecting results for a month, Sam works out that the probability that the next bird to visit the feeder will be a Chaffinch is 0.2.

What is the probability that the next bird will **not** be a Chaffinch?

**(e)** ..... [1]

© OCR 2008

**13**

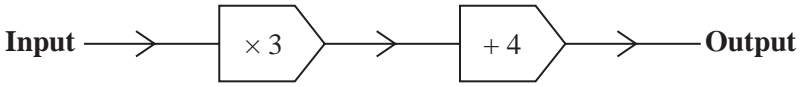

Here is a number machine.

**(a)** What is the **output** when the **input** is 2?

**(a)** ..... [1]

**(b)** What is the **output** when the **input** is –5?

**(b)** ..... [1]

**(c)** What is the **input** when the **output** is 25?

**(c)** ..... [2]

© OCR 2008

**14**

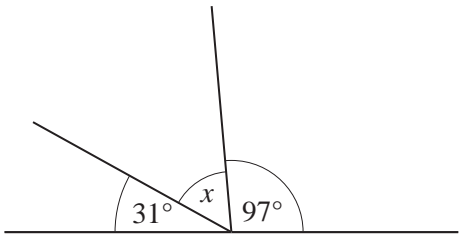


**Not to scale**

Calculate angle $x$.
Give a reason for your answer.

$x$ = ..... ° because .....

.....

..... [2]

© OCR 2008

**15**

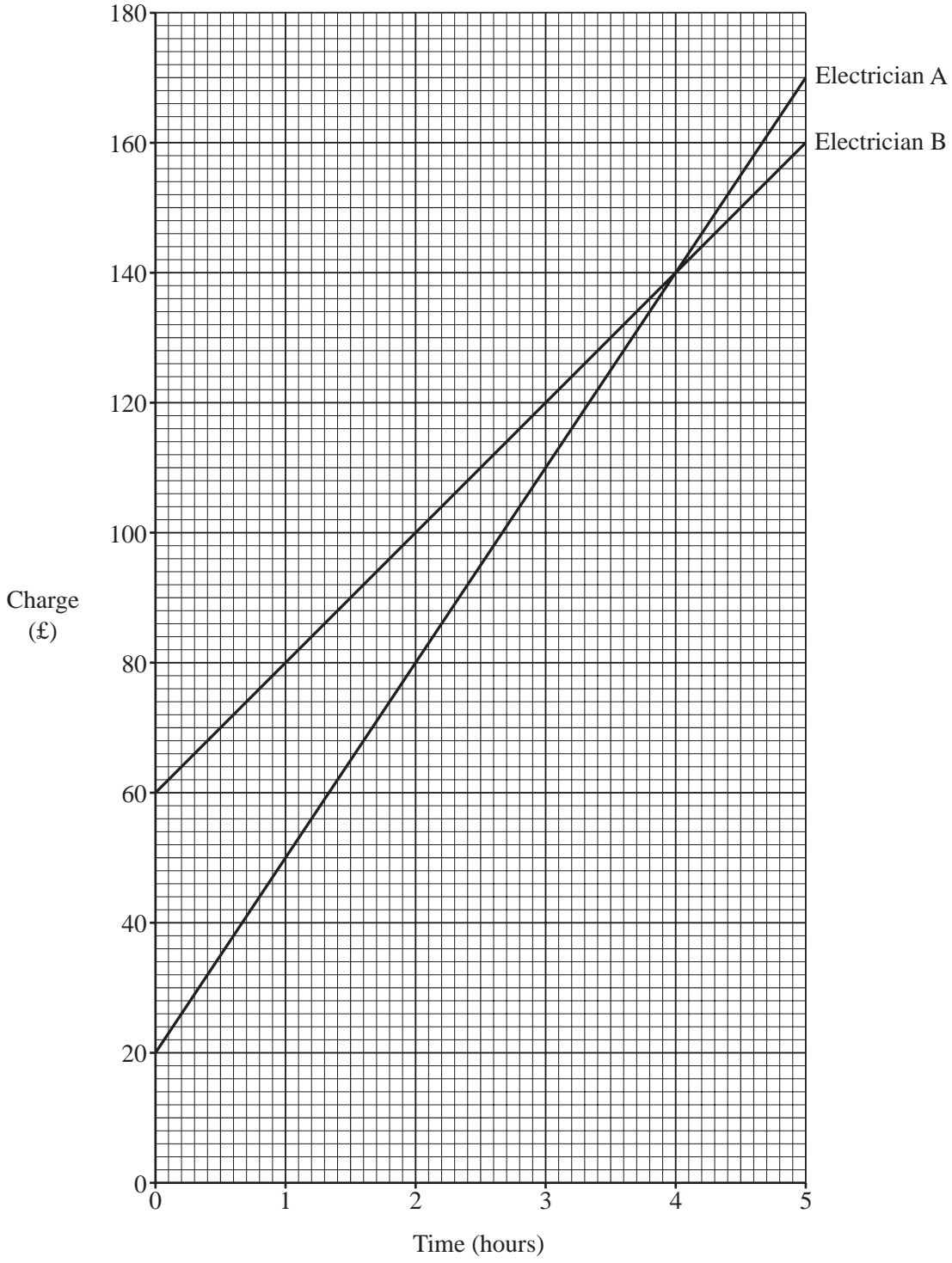

Katy asked for details of charges from two different electricians.
She drew two lines on a grid to represent their charges for jobs up to 5 hours.

© OCR 2008

**(a)** Fill in the information for electrician B to complete the table of charges.

| | **Call out fee** | **Rate per hour** |
|---|---|---|
| Electrician A | £20 | £30 |
| Electrician B | £ | £ |

[2]

**(b)** For what length of job do the two electricians charge the same amount?

**(b)** ..... hours [1]

**(c)** Katy's job will take 2 hours to complete.

Which electrician is cheaper and by how much?

**(c)** Electrician ..... by £..... [2]

© OCR 2008

**16**

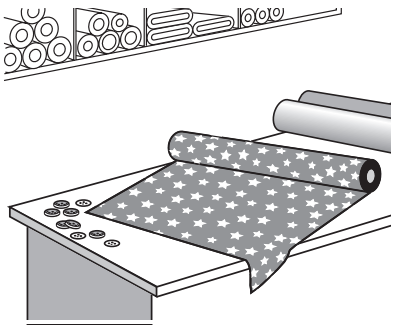

Jan goes shopping to buy the things she needs to make a dress.

Work out the three missing values in her bill.

| **DRESS MATERIALS** | | |
|---|---|---|
| 8 buttons | @ £1.45 each | £..... |
| 2.6 m of fabric | @ ..... per metre | £..... |
| | **Total cost** | **£ 20 . 83** |

[4]

© OCR 2008

**17**

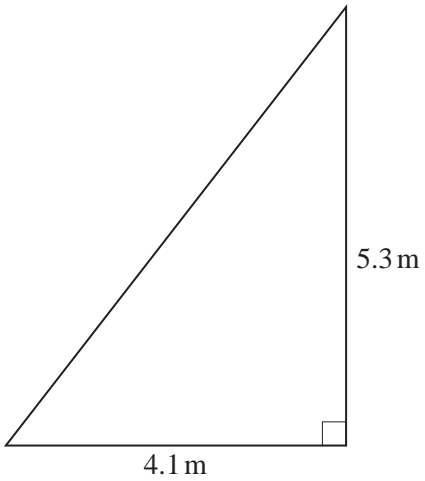

The diagram shows a plot of land.

**Not to scale**

A fence is to be put along the perimeter of the plot.

What is the length of the fence?

..... m [4]

© OCR 2008

**PLEASE DO NOT WRITE ON THIS PAGE**

Permission to reproduce items where third-party owned material protected by copyright is included has been sought and cleared where possible. Every reasonable effort has been made by the publisher (OCR) to trace copyright holders, but if any items requiring clearance have unwittingly been included, the publisher will be pleased to make amends at the earliest possible opportunity.

OCR is part of the Cambridge Assessment Group. Cambridge Assessment is the brand name of University of Cambridge Local Examinations Syndicate (UCLES), which is itself a department of the University of Cambridge.

© OCR 2008