GCSE

4284/01

HISTORY

UNIT 3: The Development of Germany, 1919-1991

A.M. FRIDAY, 16 May 2014

1 hour 15 minutes plus your additional time allowance

Surname _____

Other Names _____

Centre Number _____

Candidate Number 0 _____

© WJEC CBAC Ltd.

Questions answered	Maximum Mark	Mark Awarded
Question	20	
Question	20	
Question	10	
SPaG	3	
Total	53	

INSTRUCTIONS TO CANDIDATES

Use black ink, black ball-point pen or your usual method.

Write your name, centre number and candidate number in the spaces provided on the front cover.

Answer TWO questions from Section A and ONE question from Section B.

Write your answers in the spaces provided in this booklet. Use supplementary sheets when there is insufficient room in this booklet. Write your name at the top of each supplementary sheet, indicating clearly the number of the question you answer. Put the supplementary sheets inside this booklet.

INFORMATION FOR CANDIDATES

The number of marks is given in brackets at the end of each question or part-question.

You are reminded that assessment will take into account the quality of written communication used in your answers that involve extended writing. These are the questions in Section B.

In addition, your ability to spell, punctuate and use grammar accurately will be assessed in your answer to your chosen question in Section B.

SOURCE A

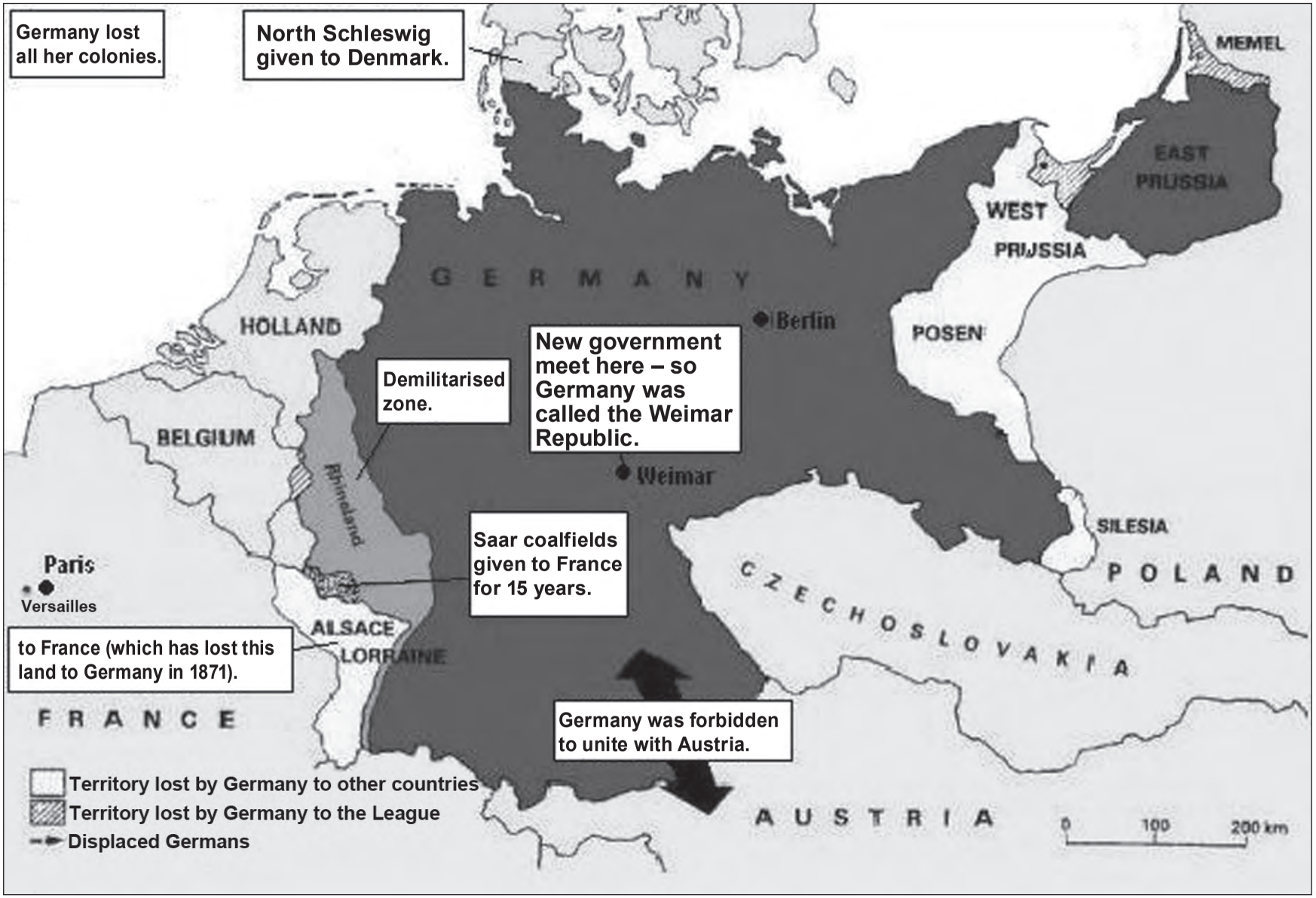

[A map showing some of the terms of the Treaty of Versailles]

SECTION A

Answer TWO questions from this section.

1. This question is about political developments in Germany since 1919. **[20]**

Look at Source A opposite and answer the question that follows.

(a) What does Source A opposite show you about how Germany was affected by the Treaty of Versailles? [2]

1(b) Describe how the Allies dealt with Germany at the end of the Second World War. [4]

SOURCE B

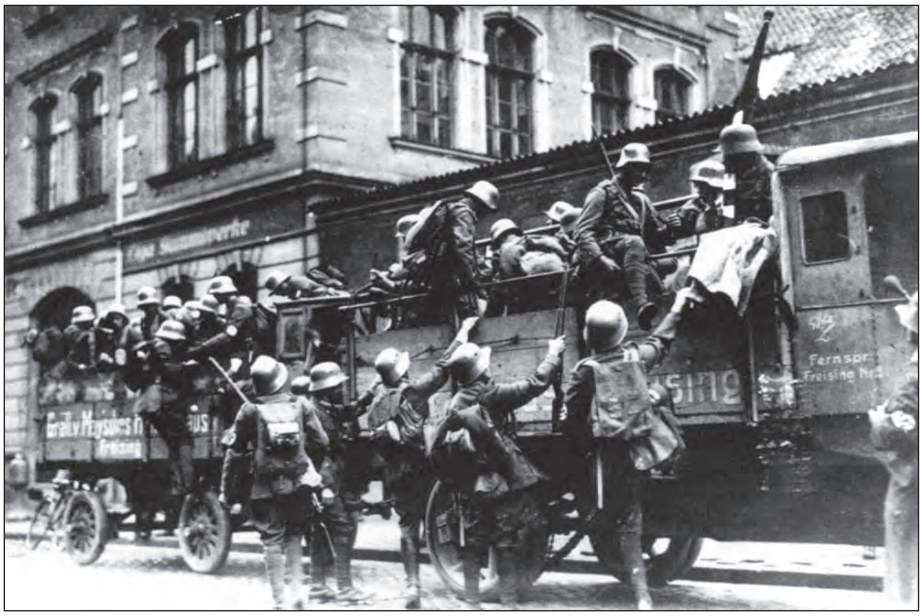

[A photograph taken during the Munich Putsch of 1923. It shows men in uniform, wearing helmets and carrying rifles climbing onto a truck in a street]

SOURCE C

The Nazis were the largest party in the Reichstag and Hitler was invited by President Hindenburg to become Chancellor on January 30th 1933. He had achieved his aim of becoming Chancellor by legal and democratic means.

[From a school textbook]

Look at the two sources opposite about methods used by the Nazis in their attempts to achieve power between 1923 and 1933 and answer the question that follows.

1(c) Use Sources B and C opposite and your own knowledge to explain why the Nazis changed their methods of achieving power between 1923 and 1933. [6]

1(d) How successfully did the Nazis consolidate their power in Germany between 1933 and 1939? [8]

END OF QUESTION 1

20

SOURCE A

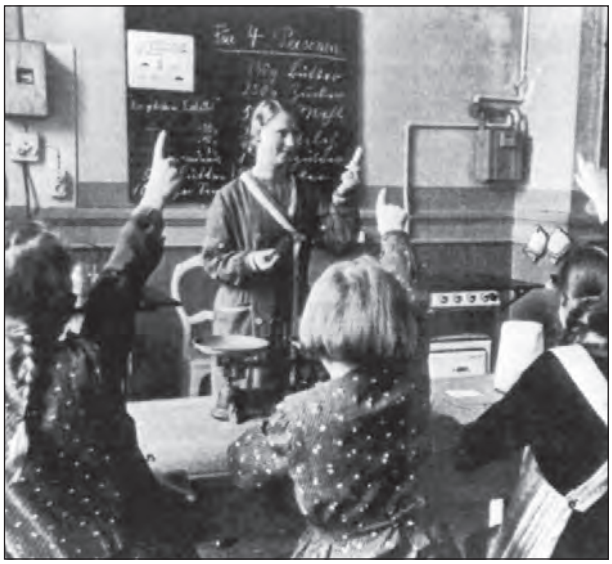

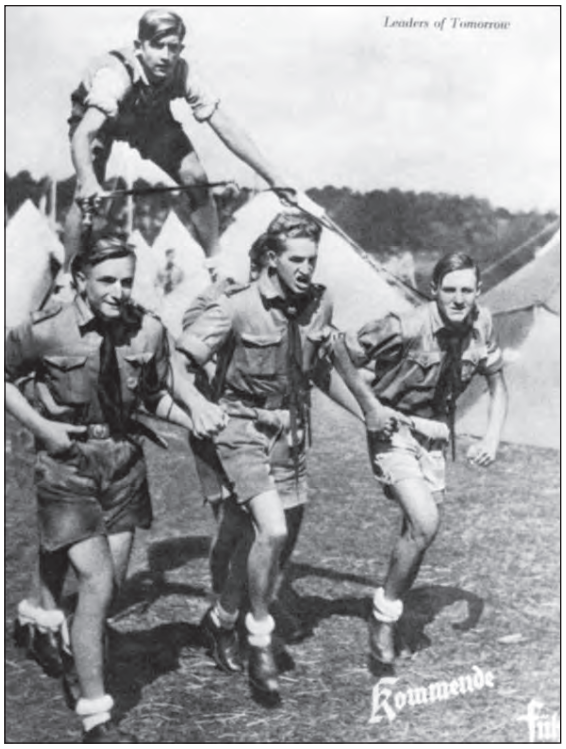

[Photographs of young Germans in the 1930s. The photograph on the left shows girls, who are wearing aprons, listening to a teacher in a classroom. There is a stove in the corner and a set of weighing scales on a bench.
The photograph on the right shows boys, in uniform and wearing shorts, linking hands and running forward together. Another boy is standing balanced on the shoulders of two of them and holding reins attached to the boys in front]

2. This question is about changes in the lives of the German people since 1919. [20]

Look at Source A opposite and answer the question that follows.

(a) What does Source A opposite show you about the lives of young Germans in the 1930s? [2]

2(b) Describe the treatment of the Jews by the Nazis during the Second World War. [4]

SOURCE B

The growth of the economy from 1924 was spectacular. Huge companies grew up and wages and living standards of many workers improved massively. Germany at the time seemed to be the most modern and prosperous country in Europe.

[From a school textbook]

SOURCE C

Germany was in deep depression by 1932. In just three years industrial production halved and unemployment rose to 6.5 million. Some 17 million people – a third of the population – were supported by dole payments.

[From a television series]

Look at the two sources opposite about the German economy between 1924 and 1932 and answer the question that follows.

2(c) Use Sources B and C opposite and your own knowledge to explain why the economic situation changed in Germany between 1924 and 1932. [6]

2(d) Why was Konrad Adenauer important in the lives of the people of West Germany between 1949 and 1963? [8]

END OF QUESTION 2

20

SOURCE A

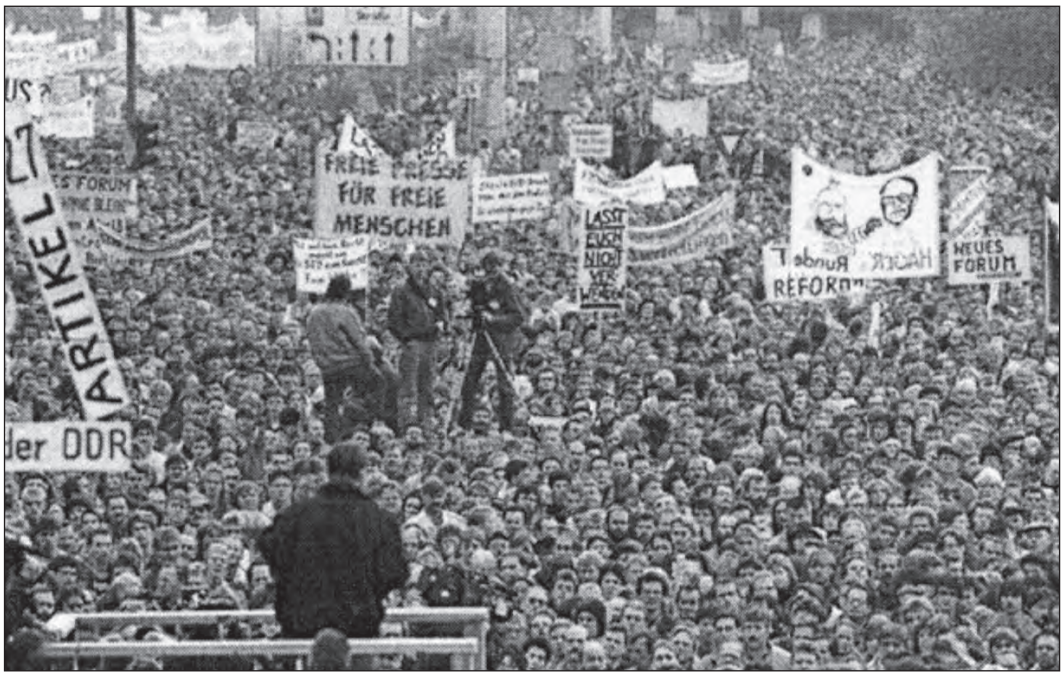

[A photograph of demonstrators in East Berlin in November 1989. An enormous crowd of people are facing a man who is standing on a platform. Many of them are holding up posters which call for more freedom and reform.]

3. This question is about Germany in world affairs since 1919. [20]

Look at Source A opposite and answer the question that follows.

(a) What does Source A opposite show you about East Berlin in November 1989? [2]

3(b) Describe the Berlin Blockade and the Berlin Airlift. [4]

SOURCE B

Germany is a torn and defeated country. We have no control over our own future. The Treaty of Versailles will cause fresh hatred among the nations. Germany will now be seen as an outcast nation.

[From a German newspaper of 1919]

SOURCE C

By the end of the 1920s Germany seemed to be a changed country and the burdens of the Treaty of 1919 were much easier. Germany was again a major European power, ready and willing to take an active role in foreign affairs.

[From a school textbook]

Look at the two sources opposite about the position of Germany in foreign affairs between 1919 and 1929 and answer the question that follows.

3(c) Use Sources B and C opposite and your own knowledge to explain why Germany's position in foreign affairs changed between 1919 and 1929.

[6]

3(d) What were the Nazis' main aims in foreign policy between 1933 and 1939? [8]

END OF QUESTION 3

20

SECTION B

Answer ONE question only from this section.

Marks for spelling, punctuation and the accurate use of grammar are allocated to this question. [3]

EITHER,

4. How successful was Germany's political and economic development between 1919 and 1991? [10]

In your answer you may wish to discuss the following:

The years of the Weimar Republic
The rise of the Nazis
Developments in post-war Germany
The reunification of Germany in 1991
and any other relevant factors.

OR,

5. Did the lives of the German people always improve between 1919 and 1991? [10]

In your answer you may wish to discuss the following:

Life during the Weimar Republic
Life under the Nazis
The impact of the Second World War
Life in post-war Germany
and any other relevant factors.

OR,

6. How far did Germany's role in foreign affairs change between 1919 and 1991? [10]

In your answer you may wish to discuss the following:

Germany's position in the world during the Weimar period
Hitler's foreign policy and the Second World War
Germany during the Cold War
The reunification of Germany in 1991
and any other relevant factors.

YOU MAY ONLY ANSWER ONE QUESTION FROM SECTION B.

Number of the question chosen

in Section B: _____

END OF PAPER

10

SPaG 3