Surname	Centre Number	Candidate Number
Other Names		0

GCSE

4232/02

GEOGRAPHY

(Specification A)
HIGHER TIER
UNIT 2 Options Geography

A.M. MONDAY, 18 June 2012

1 hour 15 minutes

	For Examiner's Use Only	
Section A	Theme 7	
	Theme 8	
	Theme 9	
Section B	Theme 10	
	Theme 11	
	Theme 12	
	TOTAL	

4232 020001

INSTRUCTIONS TO CANDIDATES

Use black ink or black ball-point pen.

Write your name, centre number and candidate number in the spaces at the top of this page.

Answer **one** question from Section A, **one** from Section B and **one other**.

Answer **no more** than **three** questions.

Write your answers in the spaces provided in this booklet.

INFORMATION FOR CANDIDATES

The number of marks is given in brackets at the end of each question or part-question.

You are reminded that assessment will take into account the quality of written communication used in your answers that involve extended writing.

© WJEC CBAC Ltd.

Examiner only

SECTION A - PHYSICAL OPTIONS

Answer at least **one** *question from this section, but no more than* **two**.

Theme 7 – Our Changing Coastline

1.

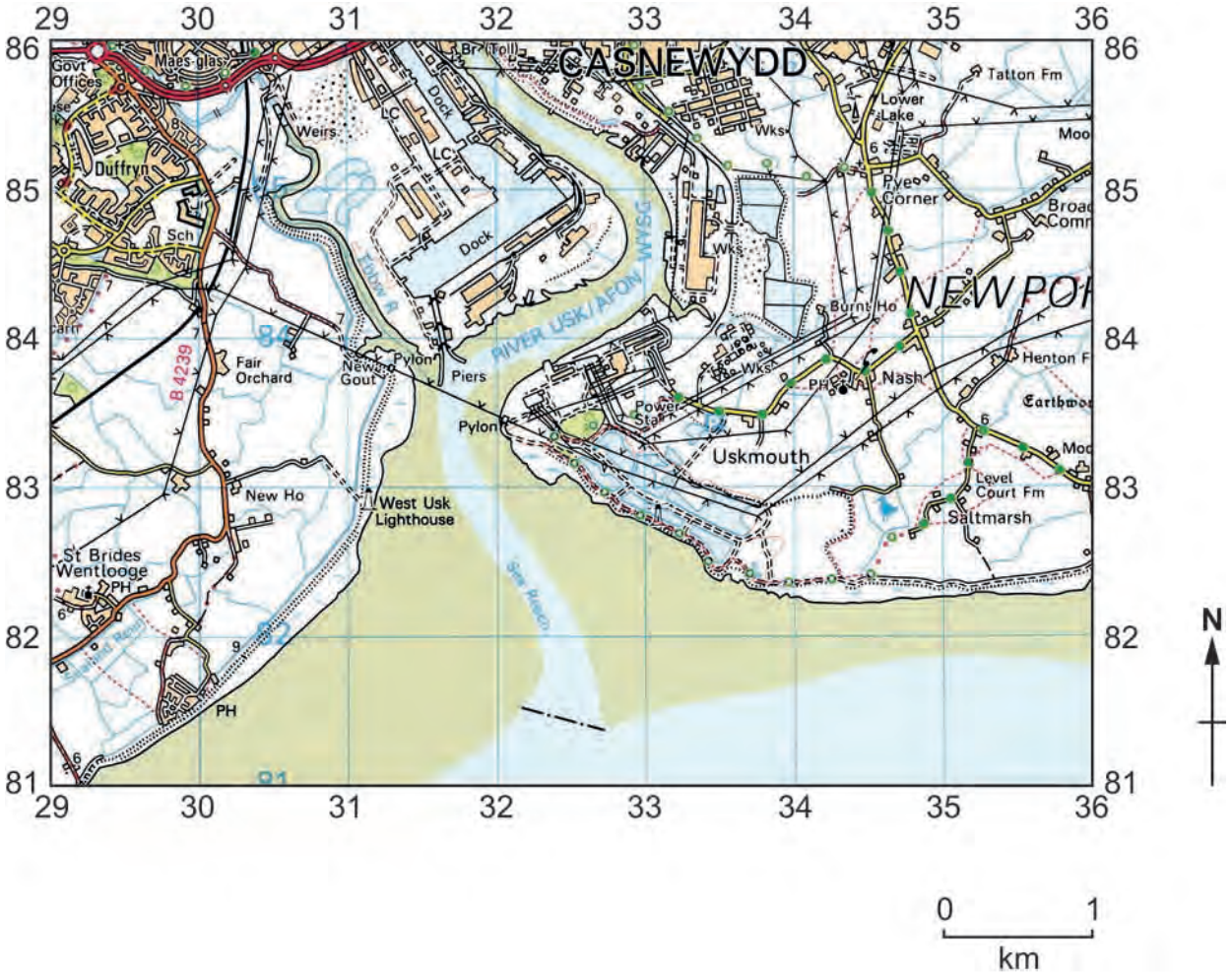

(a) Study the **OS map extract** below. A full key appears at the back of the booklet.

Source: © Crown copyright and/or database right.
All rights reserved. Licence number 100020034

(i) Describe the location of the dock. [2]

.....

.....

.....

Examiner only

(ii)

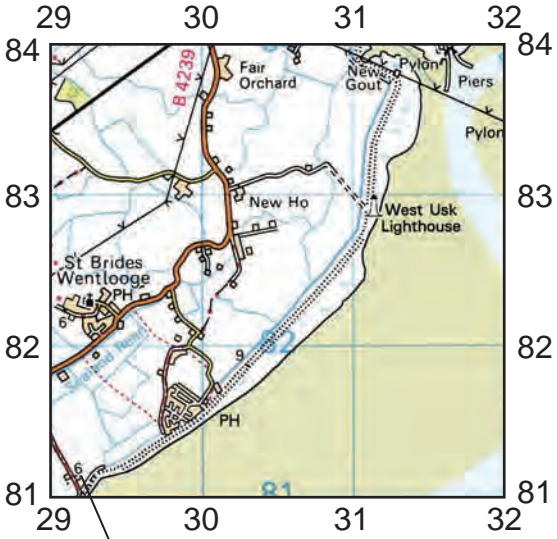

Annotate the map below to suggest why the area shown has a high risk of flooding. One annotation has been done for you. [4]

Spot height of 6 metres shows area is close to sea level

4232 020003

Examiner only

(b) Explain how named processes lead to the formation of one coastal landform.

You **must** use one or more labelled diagrams to support your answer. [6]

Name of coastal landform: .....

.....

.....

.....

.....

.....

.....

.....

.....

Examiner only

(c) Rising sea-levels pose a threat to many coastal areas.

Explain how different coastal management strategies along the coastline can be used to reduce this threat. Refer to named places. [8]

4232 020005

Examiner only

Theme 8 – Weather and Climate

2.

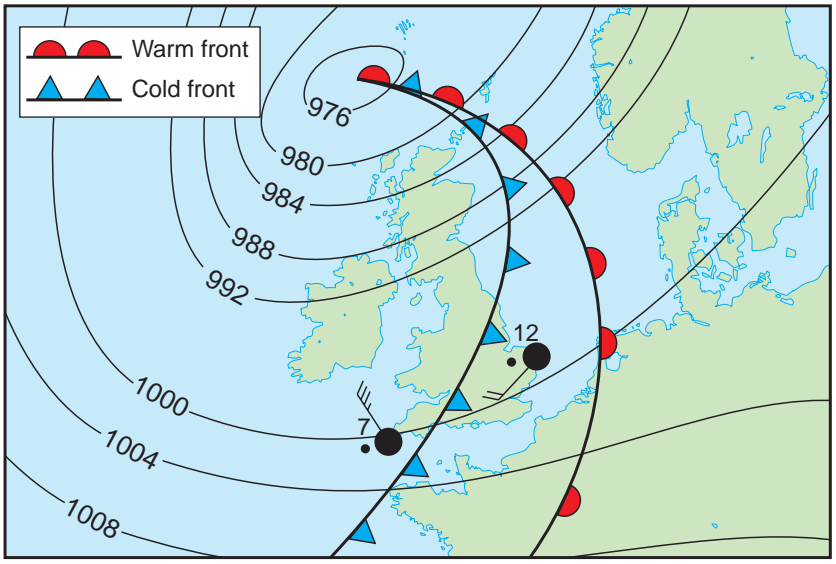

(a) Study the weather map below which shows a low pressure system in March 2011.

(i) Complete the weather map by

1. writing the word **LOW** in the centre of the low pressure system
2. drawing accurately the **996 millibar** isobar. [2]

Examiner only

(ii)

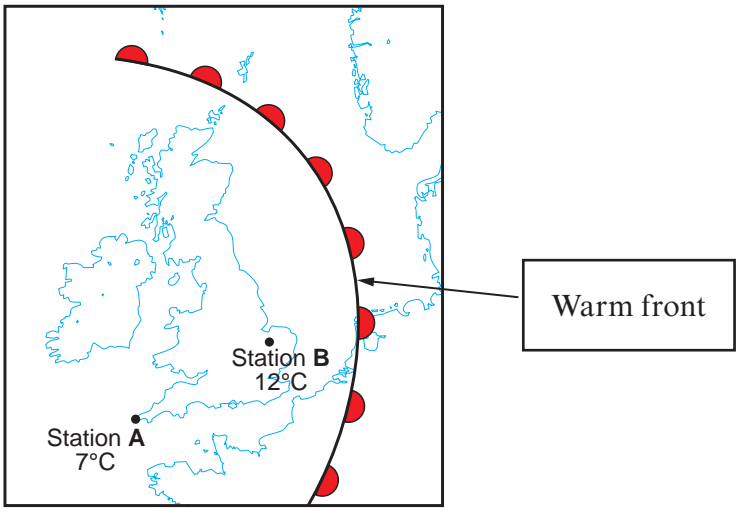

Use information from the previous page to annotate the map below. Your annotations should suggest reasons for the difference in temperature between weather station A and weather station B. [4]

4232 020007

Examiner only

(b) Explain how different types of technology can be used to reduce the impacts of storms. [6]

.....

.....

.....

.....

.....

.....

.....

.....

.....

.....

.....

.....

.....

.....

.....

.....

.....

.....

Examiner only

(c) Explain how long periods of high pressure over the British Isles can cause difficulties for people at different times of the year. [8]

4232 020009

Theme 9 – Living Things

Examiner only

3.

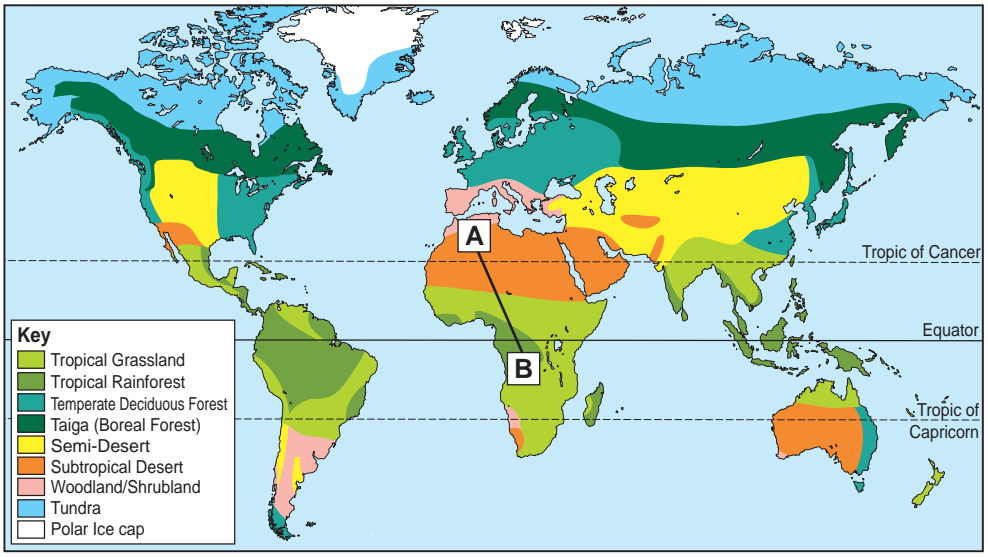

(a) Study the map below which shows large scale global ecosystems called biomes.

MAJOR BIOMES OF THE WORLD

(i) Describe the global distribution of the tropical rainforest biome. [2]

.....

.....

.....

(ii)

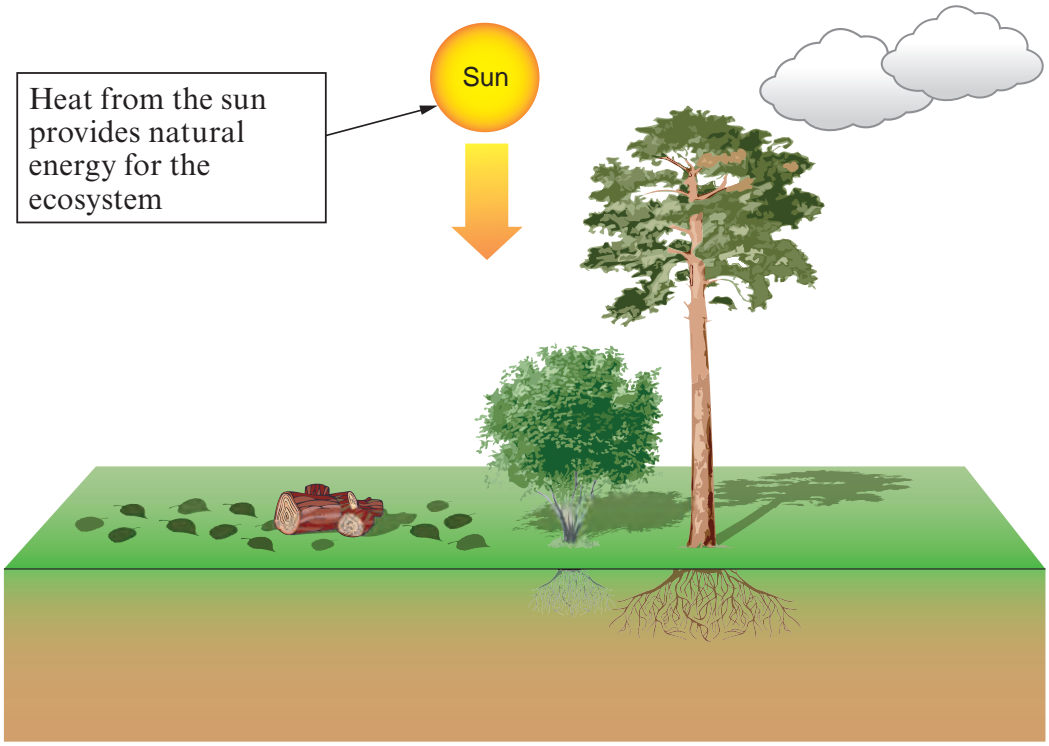

How does the physical environment interact with living things in an ecosystem? Annotate the diagram below to explain some of these interactions. One annotation has been done for you. [4]

Examiner only

(b)

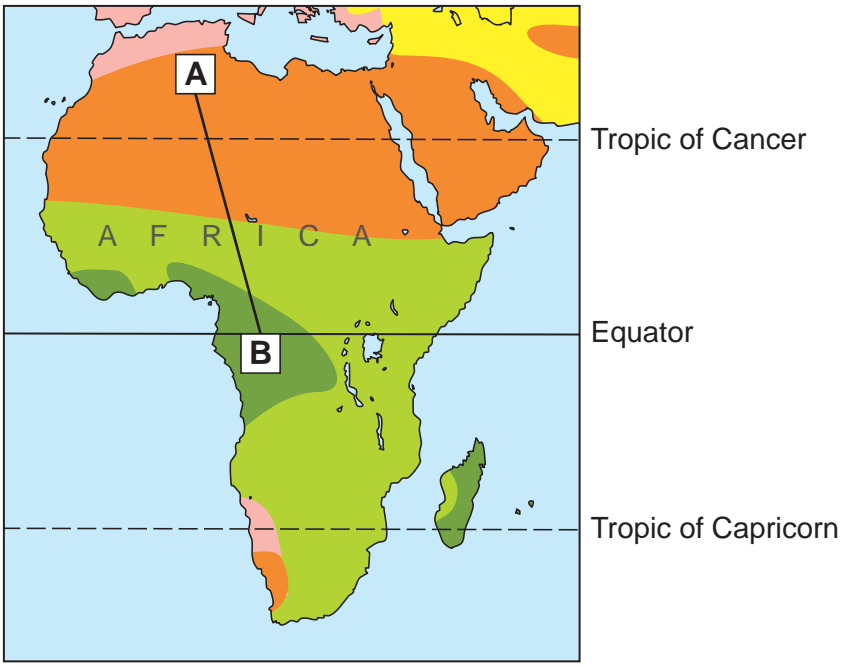

Look again at the world map in part *(a)*. It shows a transect line through Northern Africa. This is shown on the enlarged map below.

Use information from the map and your own knowledge to suggest how climate influences the type of biome from A to B in this part of Africa. [6]

.....

.....

.....

.....

.....

.....

.....

.....

.....

.....

.....

.....

.....

.....

4232 020011

Examiner only

(c) To what extent have people been successful in managing their use of natural ecosystems? Use one or more examples to help your answer. [8]

4232
020013

BLANK PAGE

Examiner only

SECTION B – HUMAN OPTIONS

Answer at least **one** *question from this section, but no more than* **two**.

Theme 10 – Tourism

4.

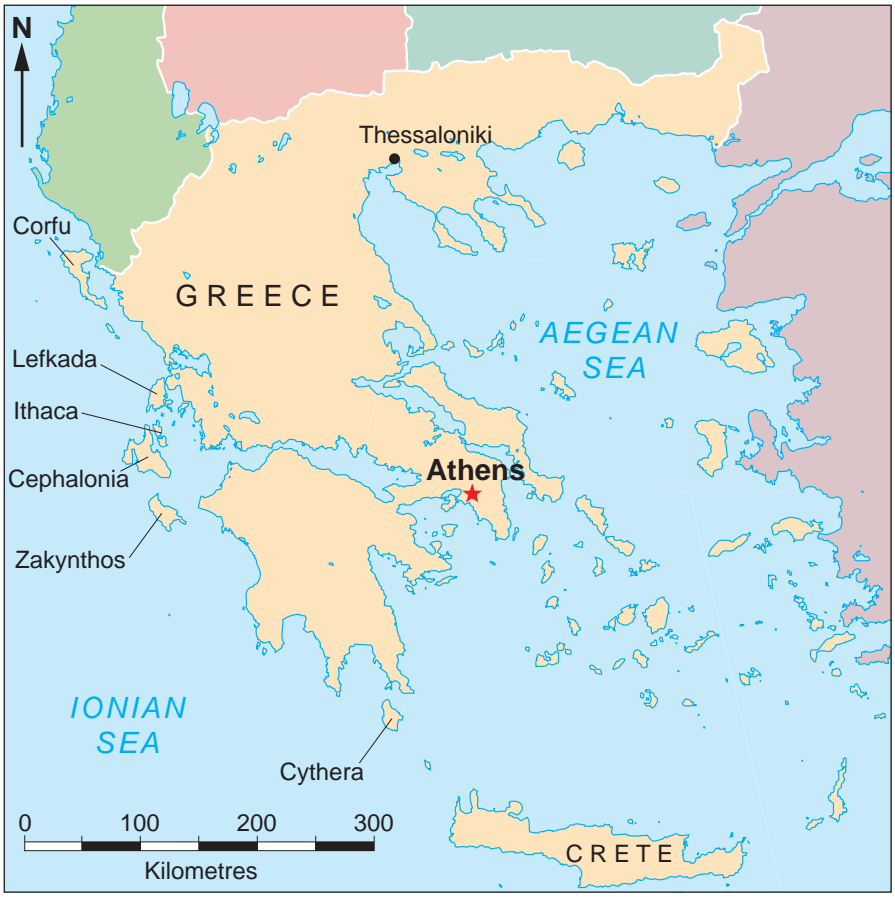

(a) Study the map of Greece, a Mediterranean country.

(i) Describe the location of Athens, the capital city of Greece. [2]

.....

.....

.....

Examiner only

(ii)

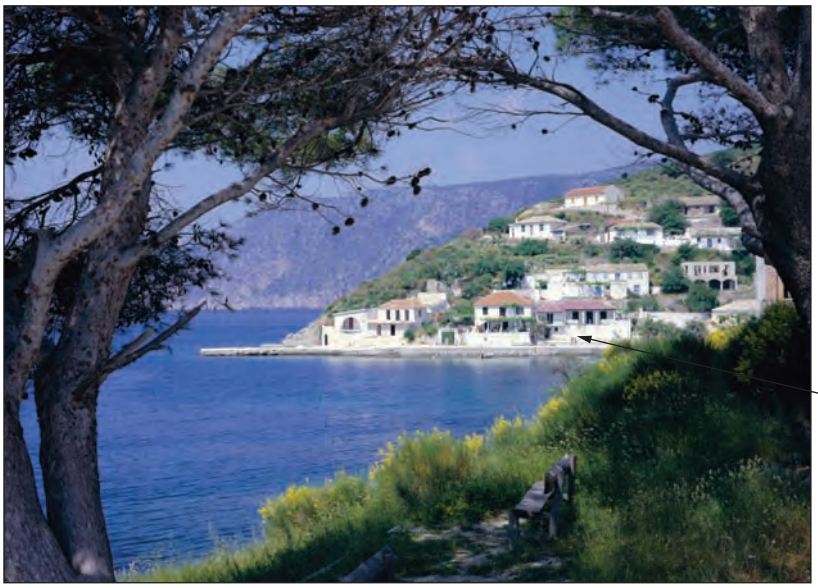

What are the factors that affect the nature of tourism in the place shown in the photograph below?

Annotate the photograph to show these factors.
One annotation has been done for you. [4]

Source: © Robert Harding Picture Library Ltd/Alamy

Examiner only

(b) Explain how tourism can have different impacts on one MEDC region you have studied. [6]

.....

.....

.....

.....

.....

.....

.....

.....

.....

.....

.....

.....

.....

.....

Examiner only

(c) Explain how tourism can be managed sustainably.

Use one or more examples to support your answer. [8]

Examiner only

Theme 11 – Retail and Urban Change

5. *(a)* Study the table and photographs below.

Percentage of different types of stores of one supermarket chain in a large city

Largest 'Extra' Stores	'Superstores'	'Metro' Stores	Smallest 'Express' Stores
10%	29%	11%	50%

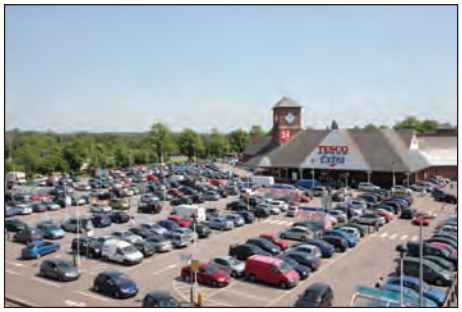

Source: ©Dead Shot Keen/Alamy

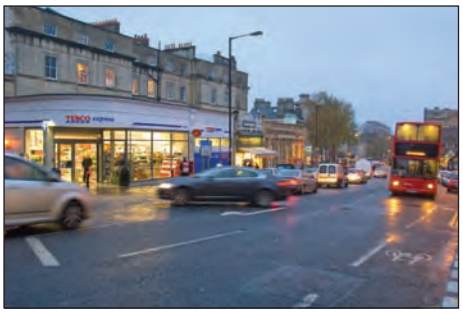

Source: ©Bernd Tschakert Ltd/Alamy

(i)

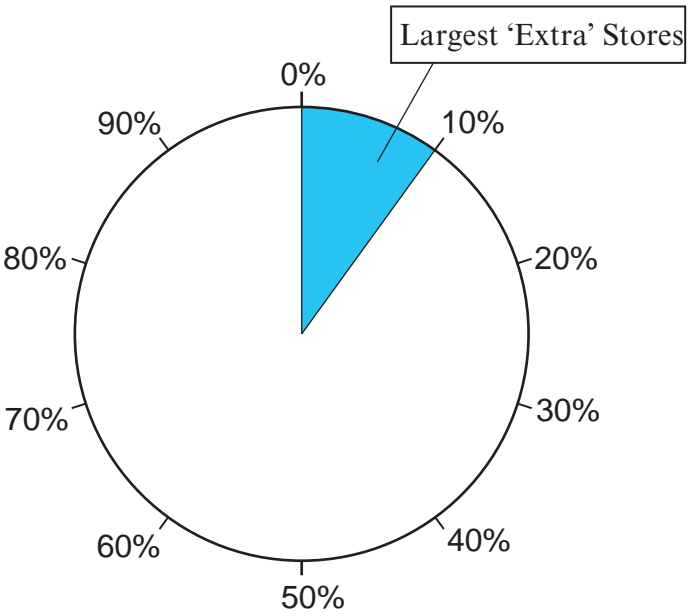

Complete the pie chart below to show the different types of stores one supermarket chain has in a city. [2]

Examiner only

(ii)

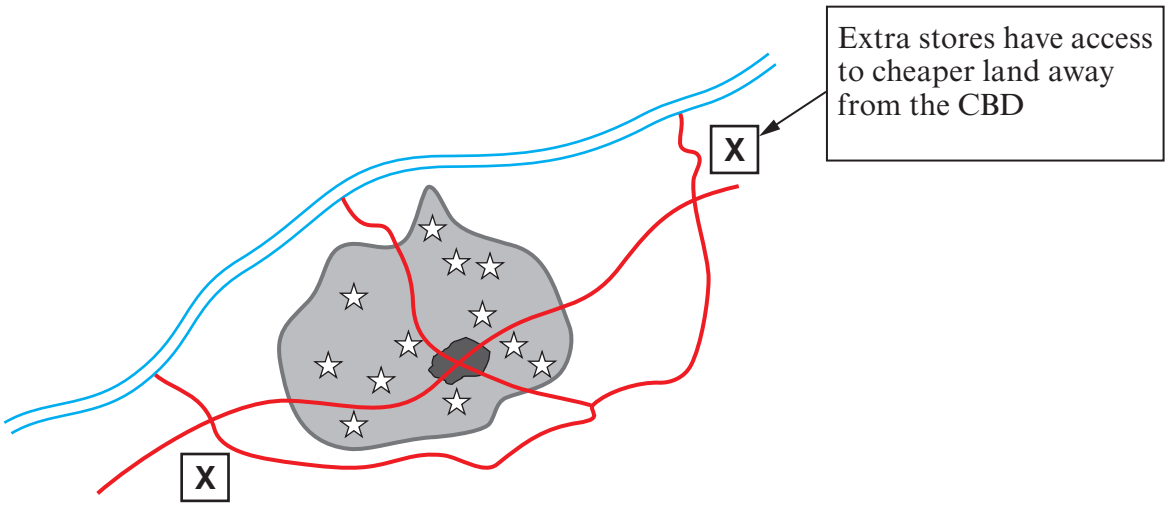

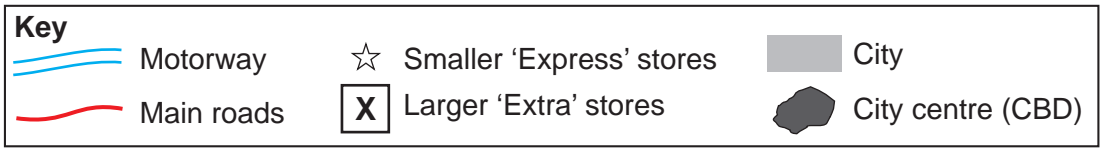

Annotate the sketch map below to suggest different reasons for the location of the larger 'Extra' stores and smaller 'Express' stores.
One annotation has been done for you. [4]

Examiner only

(b)

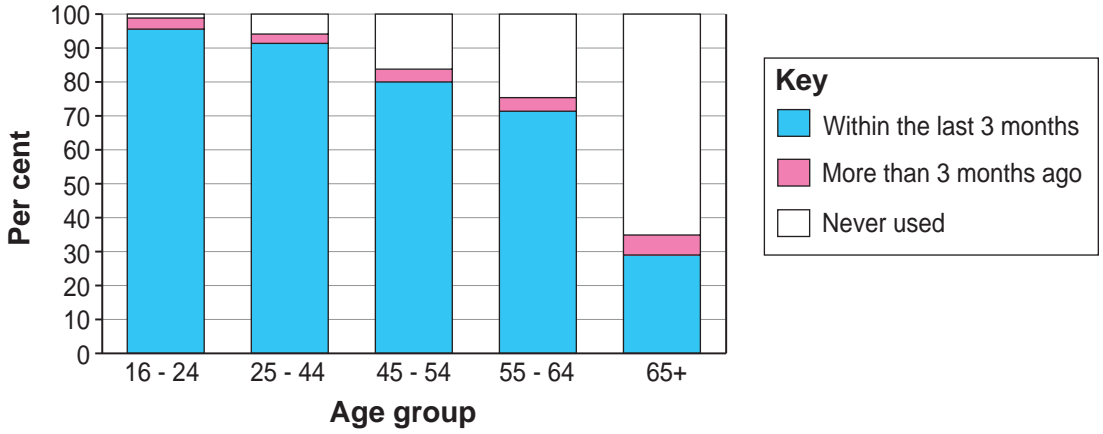

Study the information below which shows how often people of different age groups used the internet in the UK in 2009.

How often people of different age groups use the Internet

To what extent could the increasing use of the internet be a concern for traditional retail outlets in towns and cities?

Use one or more examples to help your answer. [6]

.....

.....

.....

.....

.....

.....

.....

.....

.....

.....

.....

.....

.....

.....

.....

Examiner only

(c) **As consumers demand a greater choice when they go shopping, supermarkets are buying products from all over the world.**

Explain how this global trade can have advantages and disadvantages for people in developing countries.

Use one or more examples to help your answer. [8]

Examiner only

Theme 12 – Economic Change and Wales

6.

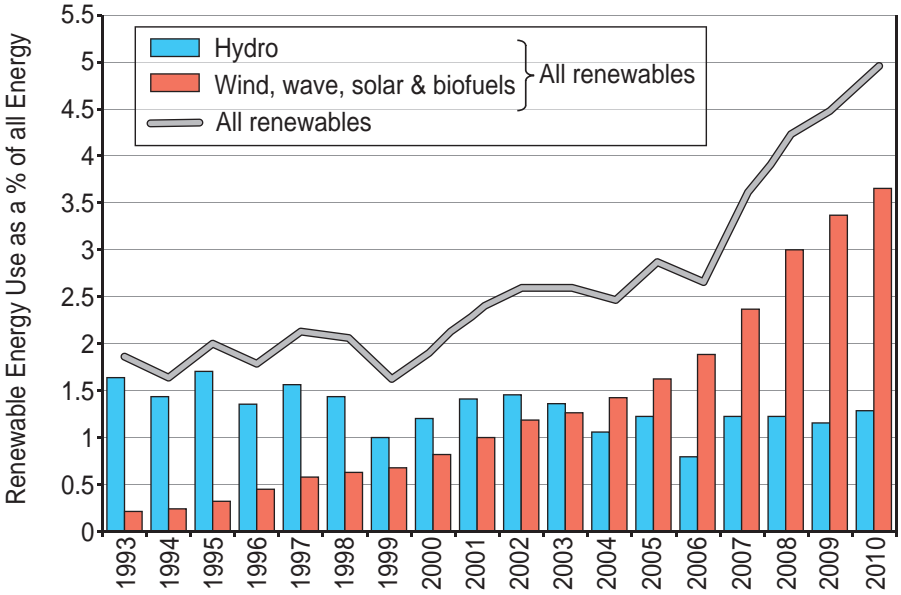

(a) Study the graph below.

Renewable Energy Use in the UK - 1993 to 2010

(i) Describe how the use of 'all renewables' has changed from 1993 to 2010. [2]

.....

.....

.....

Examiner only

(ii)

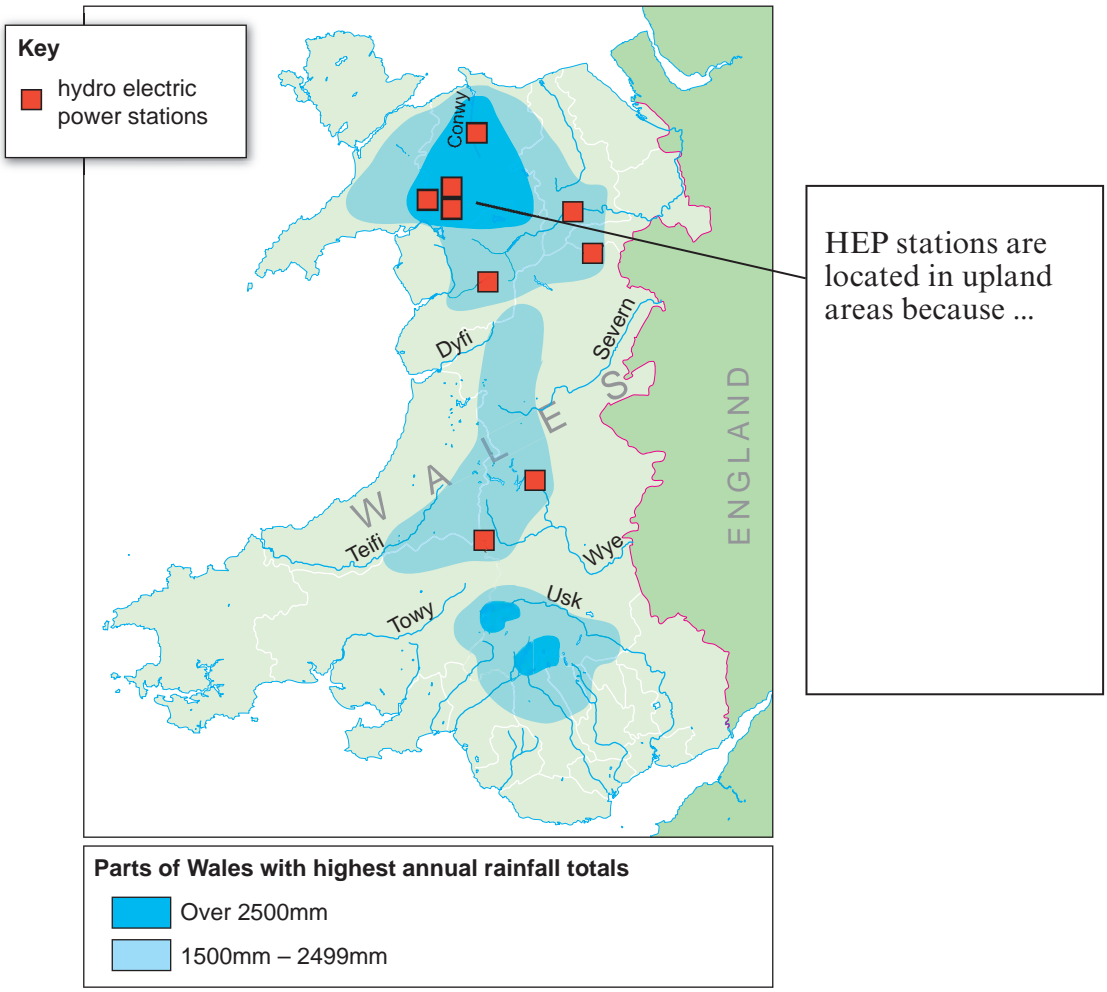

The map below shows the location of Hydro Electric power stations in Wales. Annotate the map to suggest reasons for their location.

One annotation has been started for you. [4]

Examiner only

(b) Explain why some people are concerned about the impact on the environment when developing renewable energy in Wales. [6]

.....

.....

.....

.....

.....

.....

.....

.....

.....

.....

.....

.....

.....

.....

.....

Examiner only

(c) Describe and explain how energy may be generated in Wales in the future. Use one or more examples to help your answer. [8]

Examiner only

For continuation only

BLANK PAGE

OS Landranger® (1:50 000 scale)
Map symbols

ROADS AND PATHS

Not necessarily rights of way

Junction number
Service area
Elevated
A 11
Unfenced
Footbridge
A 470
Dual carriageway
A 493
B 4518
A 855
Bridge
B 885
Ferry P
Ferry V

- Motorway (dual carriageway)
- Motorway under construction
- Primary Route
- Main road
- Primary Route / Main road under construction
- Secondary road
- Narrow road with passing places
- Road generally more than 4m wide
- Road generally less than 4m wide
- Path / Other road, drive or track
- Gradient: 20% (1 in 5) and steeper, 14% (1 in 7) to 20% (1 in 5)
- Gates / Road Tunnel
- Ferry (passenger) / Ferry (vehicle)

RAILWAYS

- Track multiple or single
- Track under construction
- Siding
- Tunnel
- Light rapid transit system, narrow gauge or tramway
- Bridges / Footbridge
- Level crossing (LC)
- Viaduct
- Station, (a) principal
- Light rapid transit system station

PUBLIC RIGHTS OF WAY

- Footpath
- Bridleway
- Road used as a public path
- Byway open to all traffic

The symbols show the defined route so far as the scale of mapping will allow. Rights of way are not shown on maps of Scotland.

The representation on this map of any other road, track or path is no evidence of the existence of a right of way

Danger Area — Firing and Test Ranges in the area. Danger! Observe warning notices.

OTHER PUBLIC ACCESS

- Other route with public access (not normally shown in urban areas). Alignments are based on the best information available. These routes are not shown on maps of Scotland.
- National Trail, European Long Distance Route, Long Distance Route, selected Recreational Routes
- National/Regional Cycle Network
- Surfaced cycle route
- National/Regional Cycle Network number

WATER FEATURES

Marsh or salting
Towpath
Lock
Aqueduct
Weir
Footbridge
Normal tidal limit
Bridge
Canal (dry)
Slopes
Ford
Beacon
Cliff
Flat rock
Sand Dunes
Lighthouse (disused)
Shingle
Lighthouse (in use)
Low water mark
Mud
High water mark

HEIGHTS

1 metre = 3·2808 feet

- Contours are at 10 metres vertical interval
- 144 — Heights are to the nearest metre above mean sea level

Heights shown close to a triangulation pillar refer to the ground at the base of the pillar and not necessarily to the summit.

ROCK FEATURES

Outcrop
Cliff
Scree

LAND FEATURES

- Electricity transmission line (pylons shown at standard spacing)
- Pipe line (arrow indicates direction of flow)
- Buildings (ruin)
- Public building (selected)
- Bus or coach station
- Place of worship: with tower; with spire, minaret or dome; without such additions
- Chimney or tower
- Glass structure
- Heliport
- Triangulation pillar
- Mast
- Wind pump / wind generator
- Windmill with or without sails
- Graticule intersection at 5' intervals
- Cutting / embankment
- Quarry
- Spoil heap, refuse tip or dump
- Coniferous wood
- Non-coniferous wood
- Mixed wood
- Orchard / Park or ornamental ground
- Forestry Commission access land
- National Trust-always open
- National Trust-limited access, observe local signs
- National Trust for Scotland

BOUNDARIES

- National
- District
- County, Unitary Authority, Metropolitan District or London Borough
- National Park

ANTIQUITIES

- Site of monument
- Stone monument
- Battlefield (with date)
- Visible earthwork
- VILLA — Roman
- Castle — Non-Roman

TOURIST INFORMATION

- Camp site
- Caravan site
- Garden
- Golf course or links
- Information centre, all year / seasonal
- Nature reserve
- Parking, Park and ride, all year / seasonal
- Picnic site
- Selected places of tourist interest
- Telephone, public / motoring organisation
- Viewpoint
- Visitor centre
- Walks / Trails
- Youth hostel

ABBREVIATIONS

CG	Coastguard	P	Post office
CH	Clubhouse	PC	Public convenience (in rural areas)
MP	Milepost	PH	Public house
MS	Milestone	TH	Town Hall, Guildhall or equivalent