| Surname | Centre Number | Candidate Number |
|---|---|---|
| Other Names | | 0 |

# GCSE

4232/02

S16-4232-02

# GEOGRAPHY

**(Specification A)**
**HIGHER TIER**
**UNIT 2: Options Geography**

P.M. WEDNESDAY, 8 June 2016

1 hour 15 minutes

| | For Examiner's use only | | | | | |
|---|---|---|---|---|---|---|
| | **Theme** | **Max Mark** | **Mark /20** | **SPaG** | **SPaG mark/4** | **Total /24** |
| **Section A** | **7.** | **20** | | **4** | | |
| | **8.** | **20** | | **4** | | |
| | **9.** | **20** | | **4** | | |
| **Section B** | **10.** | **20** | | **4** | | |
| | **11.** | **20** | | **4** | | |
| | **12.** | **20** | | **4** | | |
| | | | | | **Overall Total** | **72** |

4232 020001

## INSTRUCTIONS TO CANDIDATES

Use black ink or black ball-point pen.

Write your name, centre number and candidate number in the spaces at the top of this page.

Answer **one** question from Section A, **one** from Section B and **one other**.

Answer **no more** than **three** questions.

Write your answers in the spaces provided in this booklet. Where the space is not sufficient for your answer, continue the answer at the back of the book, taking care to number the continuation correctly.

## INFORMATION FOR CANDIDATES

The number of marks is given in brackets at the end of each question or part-question.

You are reminded that assessment will take into account the quality of written communication used in your answers that involve extended writing.

In addition, your ability to spell, punctuate and use grammar accurately will be assessed in your answer to the last sub-question of each theme.

© WJEC CBAC Ltd.

Examiner only

## SECTION A - PHYSICAL OPTIONS

*Answer at least* **one** *question from this section, but no more than* **two**.

### Theme 7 – Our Changing Coastline

**1.** *(a)* Study the resources below which show the Holderness coastline in Yorkshire.

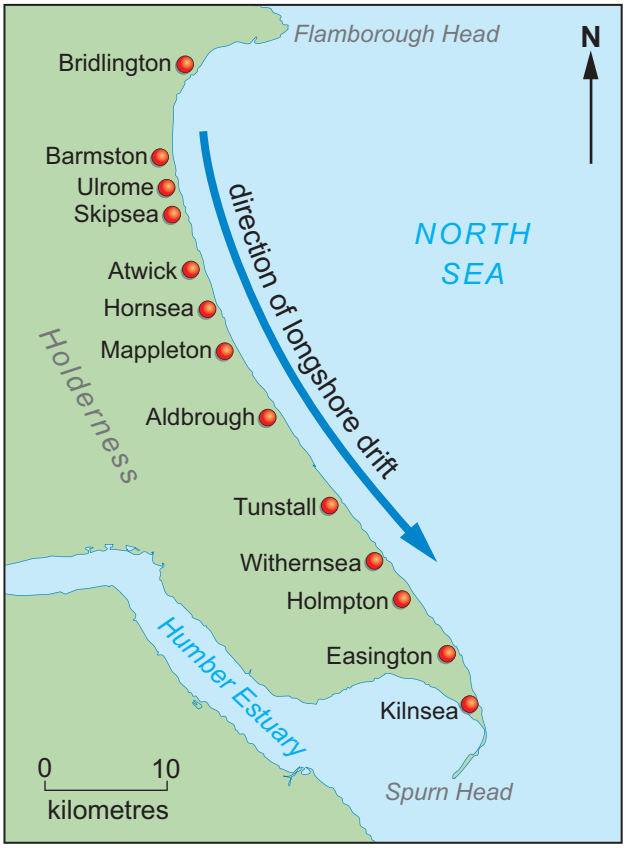


**Erosion rates along the Holderness coast**

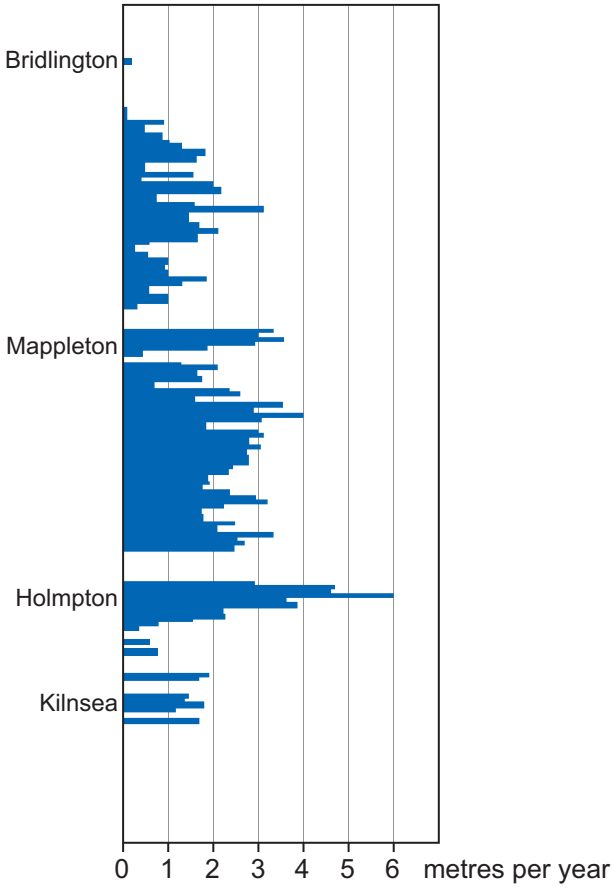


(i) Use this information to describe the erosion rates along this part of the coastline. [2]

.....

.....

.....

.....

Examiner only

(ii) Describe **one** advantage and **one** disadvantage of a named hard engineering strategy that could be used to manage this coastline. [4]

Name of Strategy .....

.....

.....

.....

.....

.....

.....

.....

.....

4232 020003

Examiner only

*(b)*

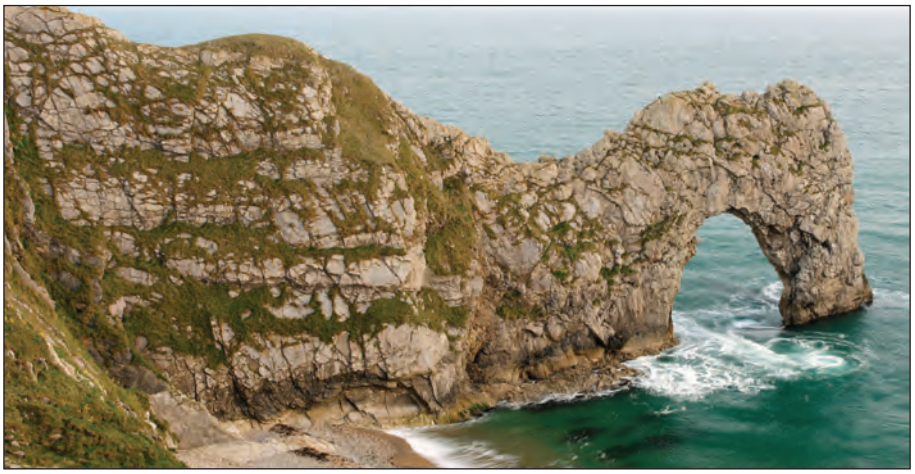

Study the photograph below. It shows Durdle Door, a natural coastal arch on the South coast of England.

Describe how a natural arch such as Durdle Door is formed.
You must draw an annotated diagram and refer to named processes in your answer. [6]

.....

.....

.....

.....

.....

.....

.....

.....

Examiner only

*(c)* Evidence shows that coastal environments may need to be managed differently in the future.

Describe how the coastline may be managed sustainably in the face of rising sea-levels. Use named examples to justify your answer. [8+4]

*Marks for spelling, punctuation and the accurate use of grammar are allocated to this question.*

| | |
|---|---|
| 8 | 4 |

**End of Theme 7 question**



4232 020005

Examiner only

## Theme 8 – Weather and Climate

**2.**

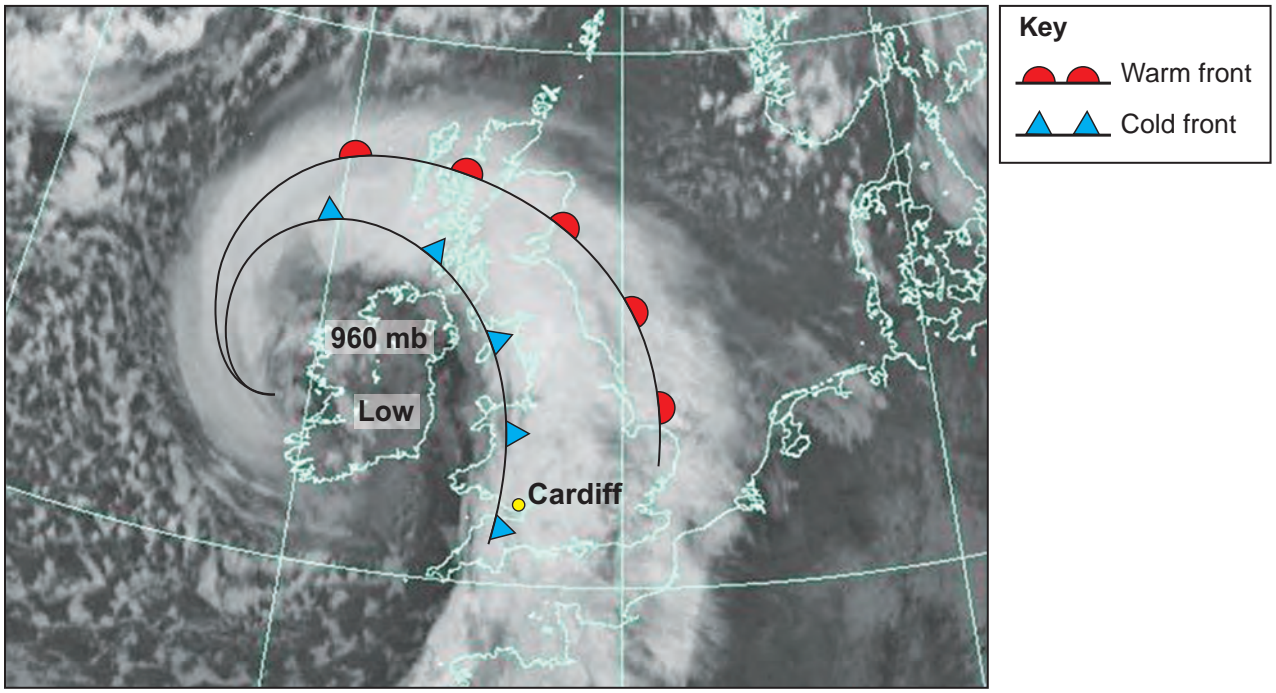

*(a)* Study the satellite image below. It shows a depression which caused a severe storm over the UK on February 14th, 2014.

(i) Describe the location of the centre of the low pressure. [2]

.....

.....

.....

.....

Examiner only

(ii)

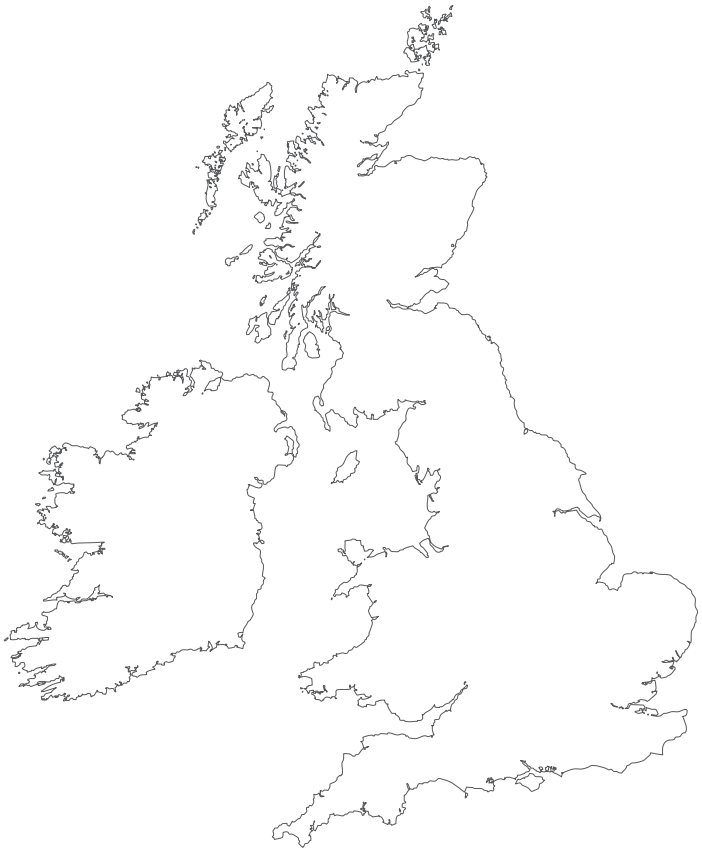

Add information to the map below to explain why the UK experienced a severe storm on February 14th, 2014. Use information from the satellite image opposite. [4]

4232 020007

Examiner only

*(b)* Describe how weather hazards affect people in the UK. Use examples of named places to support your answer. [6]

.....

.....

.....

.....

.....

.....

.....

.....

.....

.....

.....

.....

Examiner only

*(c)* Describe how technology can be used to reduce impacts of extreme weather in different parts of the world. [8+4]

*Marks for spelling, punctuation and the accurate use of grammar are allocated to this question.*

| | |
|---|---|
| 8 | 4 |

**End of Theme 8 question**



4232 020009

Examiner only

## Theme 9 – Living Things

**3.**

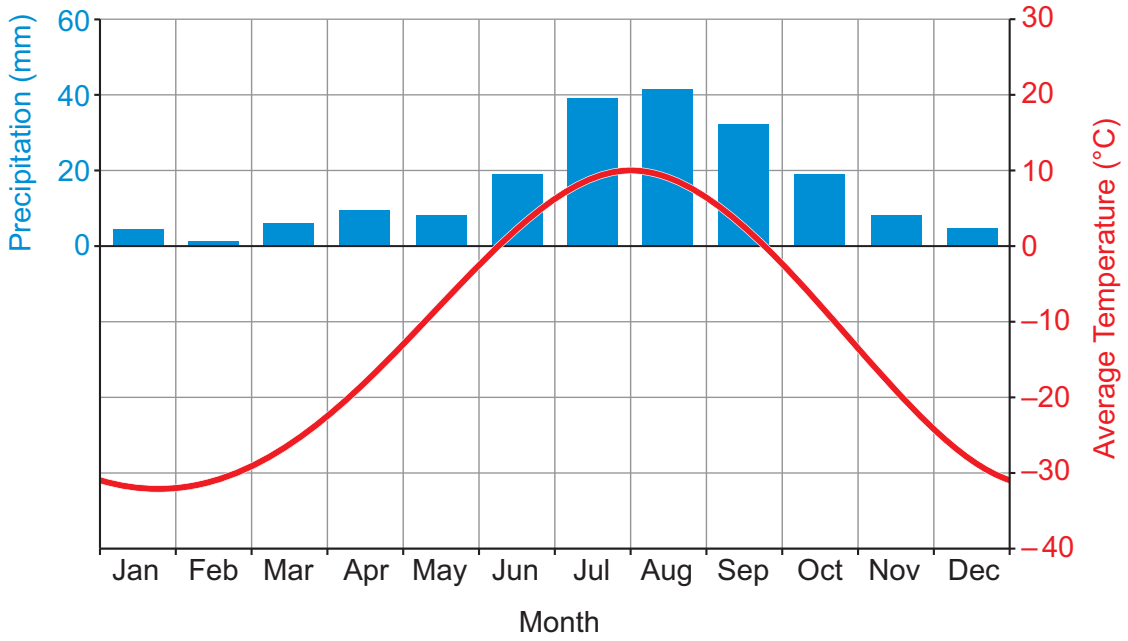

*(a)* Study the climate graph of a tundra biome.

(i) Describe the annual temperature pattern shown by the graph. [2]

.....

.....

.....

.....

Examiner only

(ii)

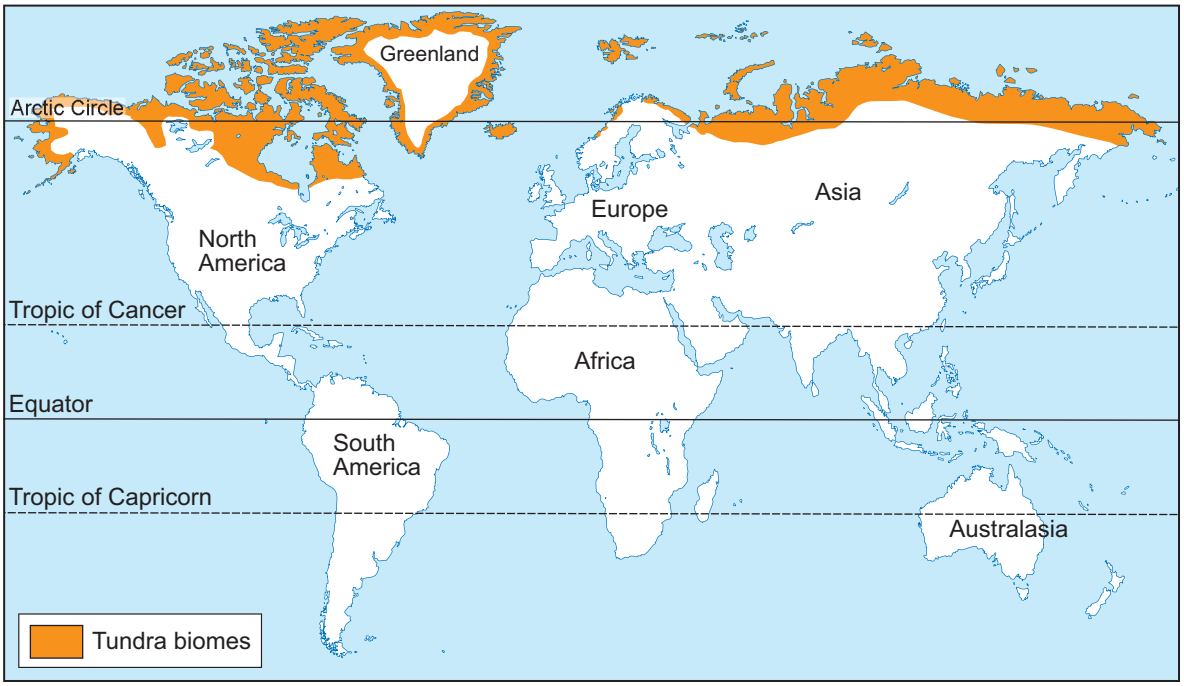

Annotate the map below to explain why the tundra biome is located in this part of the world. Use information from the climate graph opposite to help your answer. [4]

4232 020011

Examiner only

*(b)* Describe different ways in which people use **one** named ecosystem. [6]

Name of ecosystem .....

.....

.....

.....

.....

.....

.....

.....

.....

.....

.....

.....

.....

Examiner only

*(c)* Describe evidence that shows that **one** ecosystem is being used unsustainably. Use examples of named places to support your answer. [8+4]

*Marks for spelling, punctuation and the accurate use of grammar are allocated to this question.*

| | |
|---|---|
| 8 | 4 |

**End of Theme 9 question**



4232 020013

Examiner only

## SECTION B – HUMAN OPTIONS

*Answer at least* **one** *question from this section, but no more than* **two**.

### Theme 10 – Tourism

**4.**

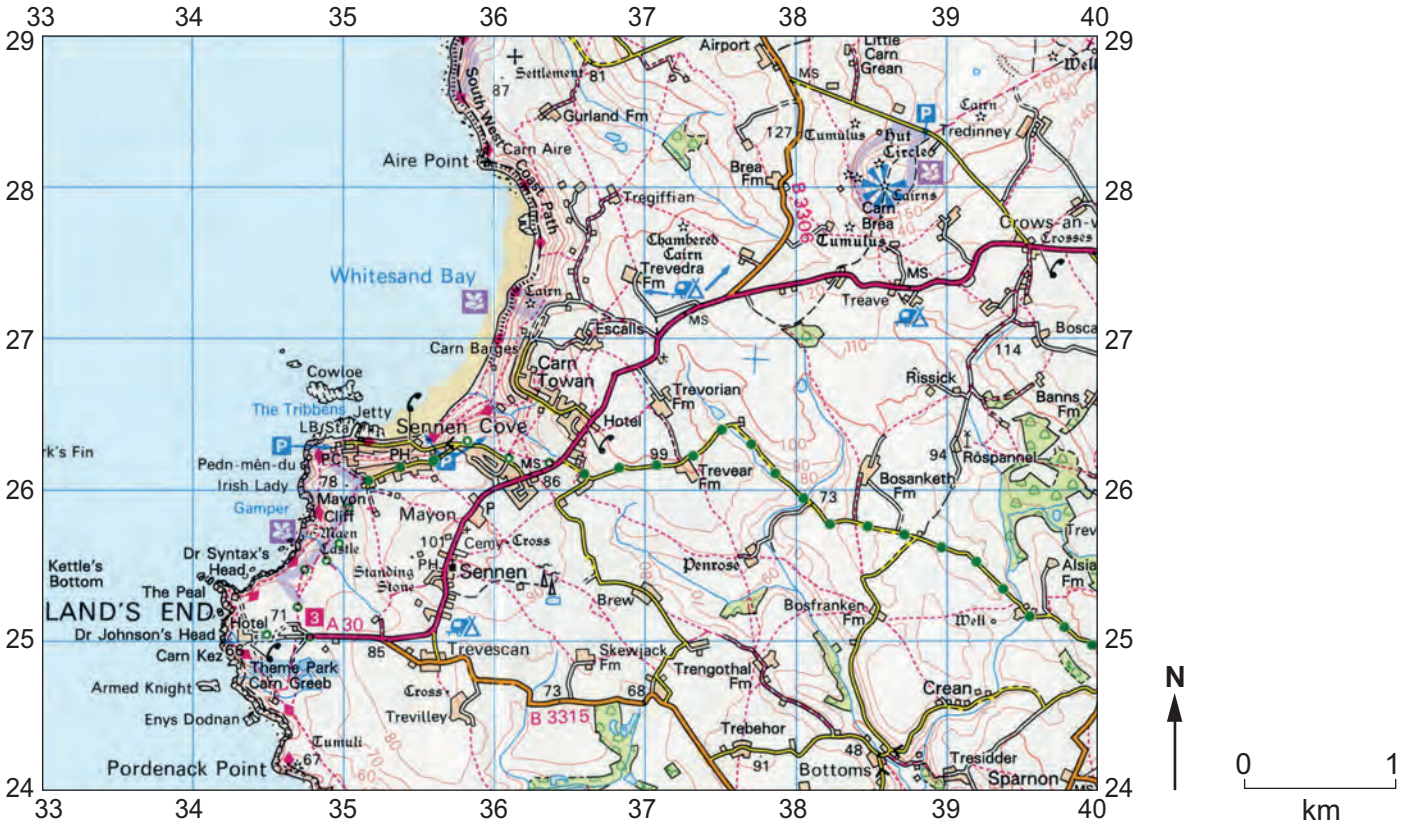

*(a)* Study the OS map below of Cornwall in the SW of England.
OS map at a scale of 1:50 000. A full key appears on page 28.

(i) Compare the relief in grid squares 3627 and 3524. [2]

.....

.....

.....

.....

Examiner only

(ii)

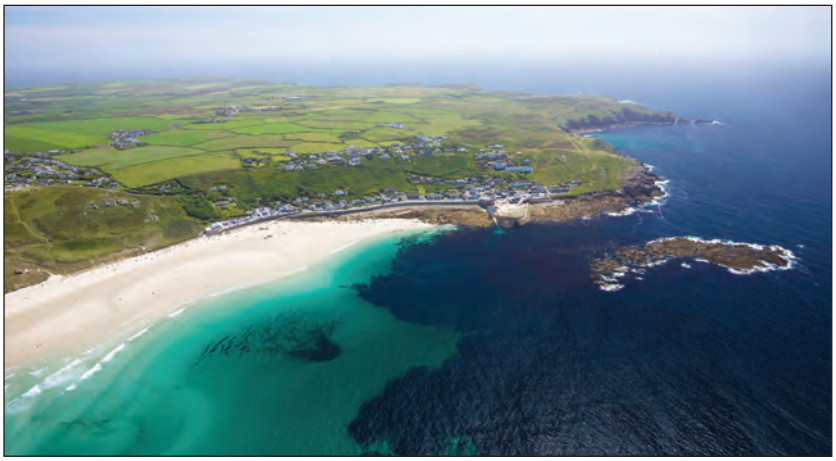

Annotate the photograph below of Sennen Cove to explain the link between physical factors and different types of tourist activities. [4]

**Sennen Cove which is in grid square 3526 of the OS map**

Examiner only

*(b)* Read the information below about the type of holiday people in the UK are choosing.

> **Two in three families plan a summer staycation boosting UK tourism to £12billion.**
> **The number of people staying in the UK has risen to 65 per cent.**
> **London and Edinburgh top the 'Staycation' list followed by Cornwall.**
> **The survey by hotel chain Travelodge says the 2012 Olympics helped.**
>
> *Daily Mail, May 2013*

Use the information and your own knowledge to help explain recent changes in holidays taken by UK residents. [6]

.....

.....

.....

.....

.....

.....

.....

.....

.....

.....

.....

.....

Examiner only

*(c)* Describe how the growth of tourism has impacted on the environment in **two** places at different levels of economic development.
Use named places to support your answer. [8+4]

*Marks for spelling, punctuation and the accurate use of grammar are allocated to this question.*

| 8 | 4 |
|---|---|

**End of Theme 10 question**

Examiner only

## Theme 11 – Retail and Urban Change

**5.**

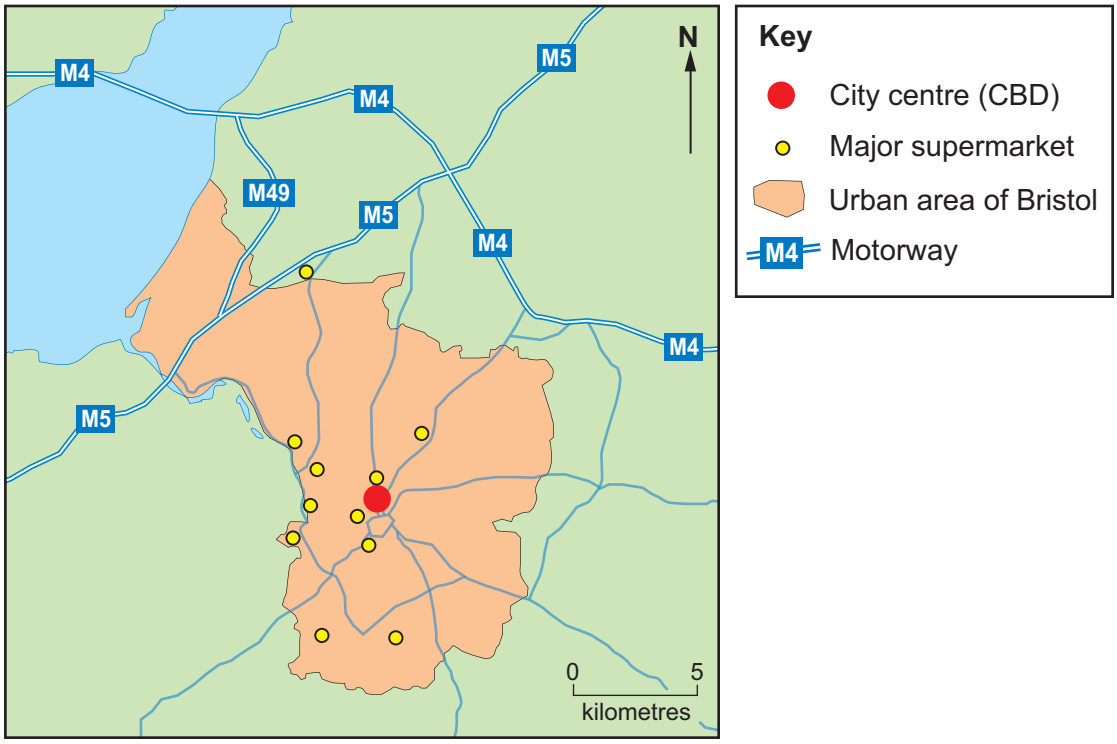

*(a)* Study the map of Bristol. It shows the locations of major supermarkets.

(i) Describe the distribution of major supermarkets in Bristol. [2]

.....

.....

.....

.....

Examiner only

(ii)

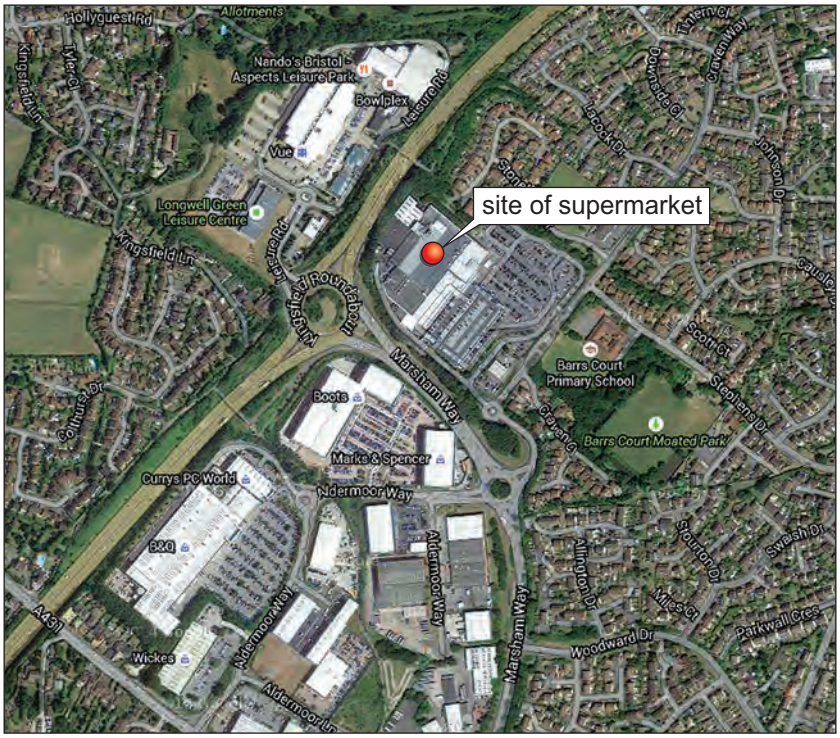

Annotate the image to show why this is a favourable site for a supermarket. [4]

Examiner only

*(b)* Read the information about UK Town and City Purple Flag status.

> ***Purple Flag***
>
> *Purple Flag is a scheme that recognises excellence in the management of town and city centres at night. Entertainment areas that achieve the standard will benefit from an improved night-time environment and a reputation that offers 'a better night out' to visitors. Many locations around the UK and Ireland are already involved.*

Describe how changes made to city centres at night-time can have advantages for people and the economy. [6]

.....

.....

.....

.....

.....

.....

.....

.....

.....

.....

.....

.....

Examiner only

*(c)* Describe how changes in retailing are having an effect on people and the environment. [8+4]

*Marks for spelling, punctuation and the accurate use of grammar are allocated to this question.*

| | |
|---|---|
| 8 | 4 |

**End of Theme 11 question**

Examiner only

## Theme 12 – Economic Change and Wales

**6.**

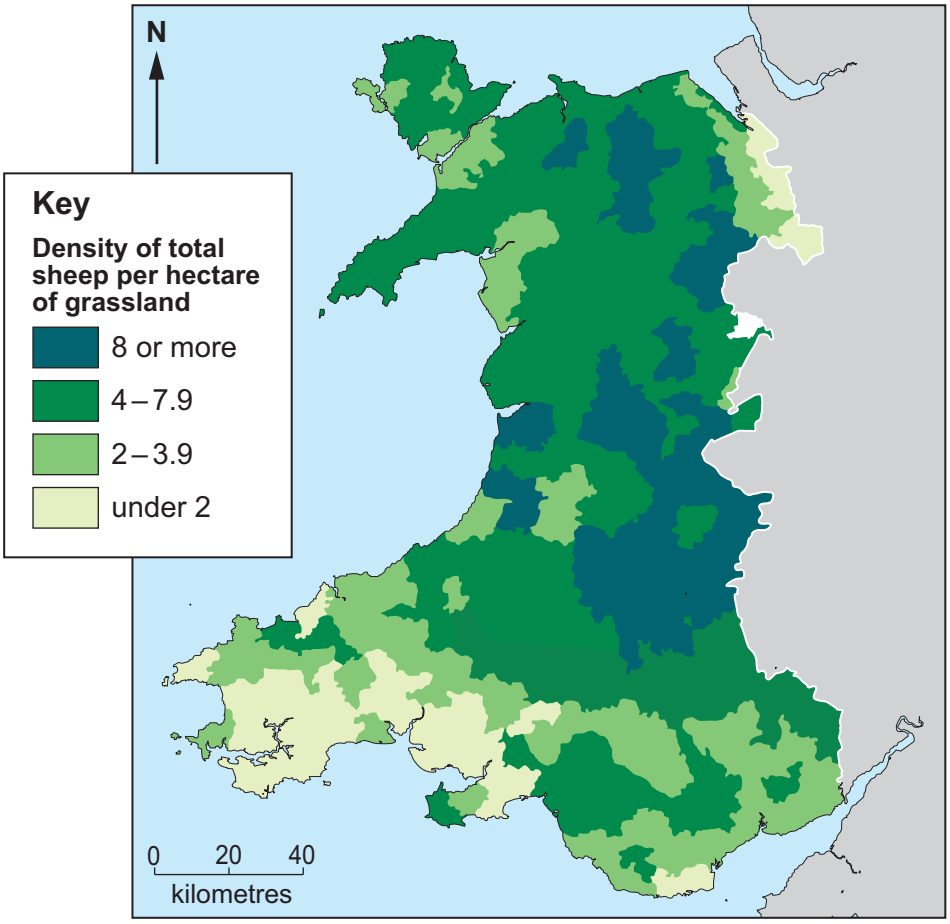

*(a)* Study the map below. It shows the number of sheep per hectare of grassland in Wales (2011).

(i) Describe the distribution of areas in Wales where sheep density per hectare is at its highest. [2]

.....

.....

.....

.....

Examiner only

(ii)

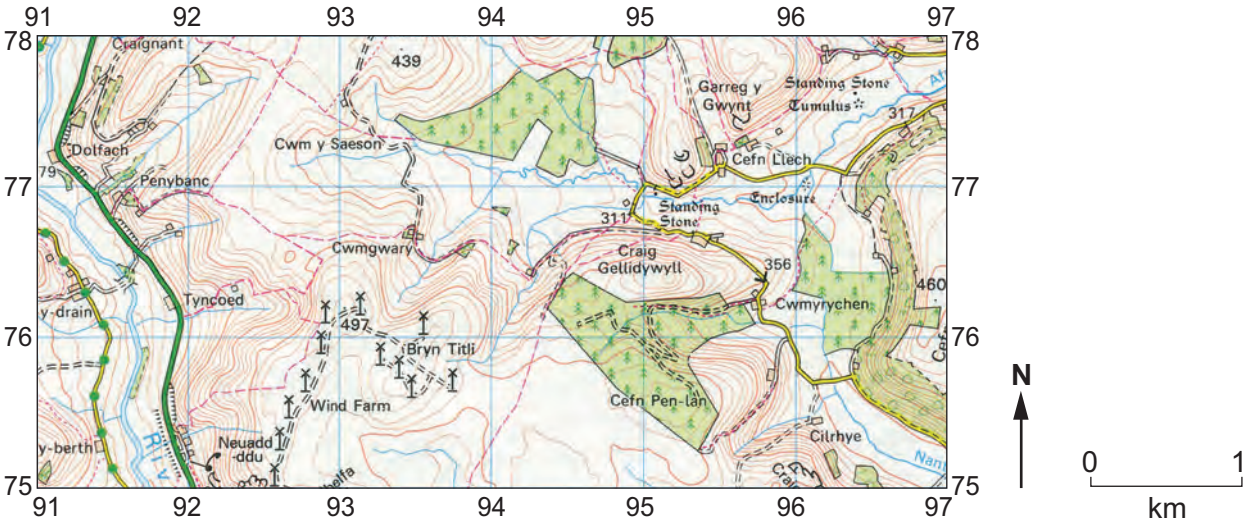

The OS map below shows an area of mid Wales. Annotate the map to explain why farming and forestry is located in this part of Wales. OS map at a scale of 1:50 000. A full key is printed on page 28. [4]

Examiner only

*(b)*

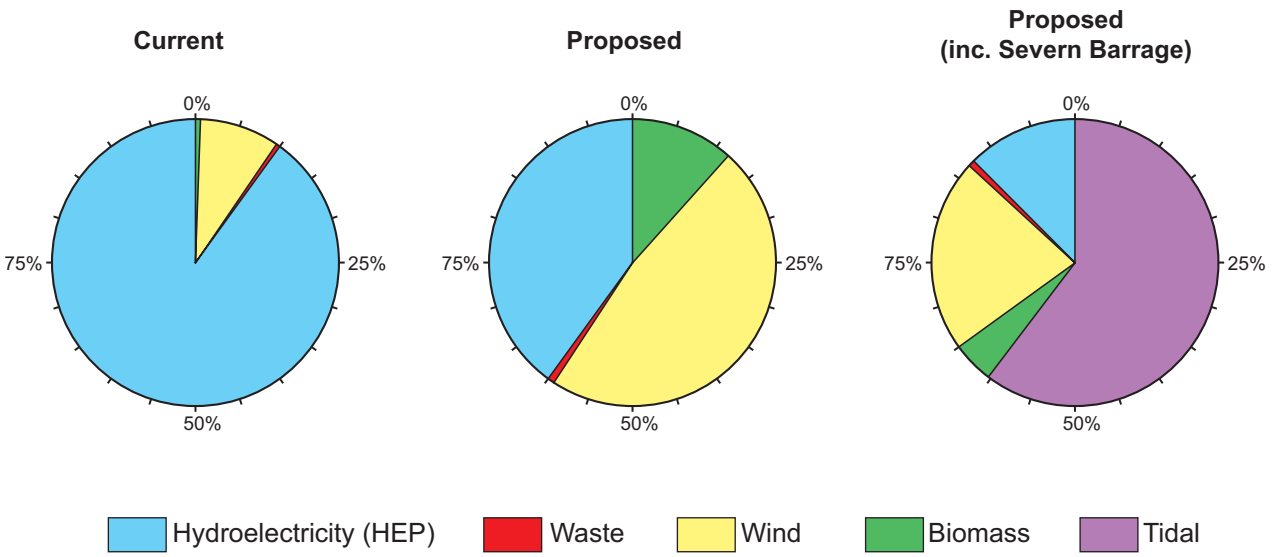

Study the information below. It shows current and proposed plans by the Welsh Government for the development of renewable energy over the next 20 years.

**Renewable energy production in Wales**

Suggest why the Welsh Government is proposing the changes shown. [6]

.....

.....

.....

.....

.....

.....

.....

.....

.....

.....

.....

.....

Examiner only

*(c)* Explain what conflicts of opinion may arise as a result of these proposed changes by the Welsh Government. [8+4]

*Marks for spelling, punctuation and the accurate use of grammar are allocated to this question.*

| | |
|---|---|
| 8 | 4 |

**End of Theme 12 question**

**END OF PAPER**

Examiner only

**For continuation only.**

Examiner only

# OS Landranger® (1:50 000 scale)
# Map symbols

## ROADS AND PATHS

**Not necessarily rights of way**

Junction number
Service area
Elevated
M1
Motorway (dual carriageway)
Motorway under construction
Unfenced
Footbridge
A 470
Dual carriageway
Primary Route
A 493
Main road
Primary Route / Main road under construction
B 4518
Secondary road
A 855
Bridge
B 885
Narrow road with passing places
Road generally more than 4m wide
Road generally less than 4m wide
Path / Other road, drive or track
Gradient: 20% (1 in 5) and steeper, 14% (1 in 7) to 20% (1 in 5)
Gates / Road Tunnel
Ferry P
Ferry V
Ferry (passenger) / Ferry (vehicle)

## RAILWAYS

Track multiple or single
Track under construction
Siding
Tunnel
Light rapid transit system, narrow gauge or tramway
Bridges / Footbridge
LC
Level crossing
Viaduct
a
Station, (a) principal
Light rapid transit system station

## PUBLIC RIGHTS OF WAY

Footpath
Bridleway
Road used as a public path
Byway open to all traffic

The symbols show the defined route so far as the scale of mapping will allow. Rights of way are not shown on maps of Scotland.

**The representation on this map of any other road, track or path is no evidence of the existence of a right of way**

Danger Area — Firing and Test Ranges in the area. Danger! Observe warning notices.

## OTHER PUBLIC ACCESS

Other route with public access (not normally shown in urban areas). Alignments are based on the best information available. These routes are not shown on maps of Scotland.
National Trail, European Long Distance Route, Long Distance Route, selected Recreational Routes
National/Regional Cycle Network
Surfaced cycle route
4 8 National/Regional Cycle Network number

## WATER FEATURES

Marsh or salting
Towpath
Lock
Slopes
Cliff
Shingle
Aqueduct
Canal
Ford
Beacon
Flat rock
Lighthouse (in use)
Lighthouse (disused)
Weir
Normal tidal limit
Sand Dunes
Low water mark
Lake
Footbridge
Bridge
Mud
High water mark
Canal (dry)

## HEIGHTS

1 metre = 3·2808 feet

Contours are at 10 metres vertical interval
144 — Heights are to the nearest metre above mean sea level

Heights shown close to a triangulation pillar refer to the ground at the base of the pillar and not necessarily to the summit.

## ROCK FEATURES

Outcrop
Cliff
Scree

## LAND FEATURES

Electricity transmission line (pylons shown at standard spacing)
Pipe line (arrow indicates direction of flow)
ruin
Buildings
Public building (selected)
Bus or coach station
Place of worship: with tower; with spire, minaret or dome; without such additions
Chimney or tower
Glass structure
H
Heliport
Triangulation pillar
Mast
Wind pump / wind generator
Windmill with or without sails
Graticule intersection at 5' intervals
Cutting / embankment
Quarry
Spoil heap, refuse tip or dump
Coniferous wood
Non-coniferous wood
Mixed wood
Orchard / Park or ornamental ground
Forestry Commission access land
National Trust-always open
National Trust-limited access, observe local signs
National Trust for Scotland

## BOUNDARIES

National
District
County, Unitary Authority, Metropolitan District or London Borough
National Park

## ANTIQUITIES

Site of monument
Stone monument
Battlefield (with date)
Visible earthwork
VILLA Roman
Castle Non-Roman

## TOURIST INFORMATION

Camp site
Caravan site
Garden
Golf course or links
Information centre, all year / seasonal
Nature reserve
P P&R P&R
Parking, Park and ride, all year / seasonal
Picnic site
Selected places of tourist interest
Telephone, public / motoring organisation
Viewpoint
V
Visitor centre
Walks / Trails
Youth hostel

## ABBREVIATIONS

| | | | |
|---|---|---|---|
| CG | Coastguard | P | Post office |
| CH | Clubhouse | PC | Public convenience (in rural areas) |
| MP | Milepost | PH | Public house |
| MS | Milestone | TH | Town Hall, Guildhall or equivalent |