Surname	Centre Number	Candidate Number
Other Names		0

GCSE

4232/02

S15-4232-02

GEOGRAPHY

(Specification A)
HIGHER TIER
UNIT 2: Options Geography

P.M. WEDNESDAY, 3 June 2015

1 hour 15 minutes

	For Examiner's use only					
	Theme	**Max Mark**	**Mark /20**	**SPaG**	**SPaG mark/4**	**Total /24**
Section A	**7.**	**20**		**4**		
	8.	**20**		**4**		
	9.	**20**		**4**		
Section B	**10.**	**20**		**4**		
	11.	**20**		**4**		
	12.	**20**		**4**		
					Overall Total	**/72**

4232 020001

INSTRUCTIONS TO CANDIDATES

Use black ink or black ball-point pen.

Write your name, centre number and candidate number in the spaces at the top of this page.

Answer **one** question from Section A, **one** from Section B and **one other**.

Answer **no more** than **three** questions.

Write your answers in the spaces provided in this booklet. Where the space is not sufficient for your answer, continue the answer at the back of the book, taking care to number the continuation correctly.

INFORMATION FOR CANDIDATES

The number of marks is given in brackets at the end of each question or part-question.

You are reminded that assessment will take into account the quality of written communication used in your answers that involve extended writing.

In addition, your ability to spell, punctuate and use grammar accurately will be assessed in your answer to the last sub-question of each theme.

© WJEC CBAC Ltd.

Examiner only

SECTION A - PHYSICAL OPTIONS

Answer at least **one** *question from this section, but no more than* **two**.

Theme 7 – Our Changing Coastline

1.

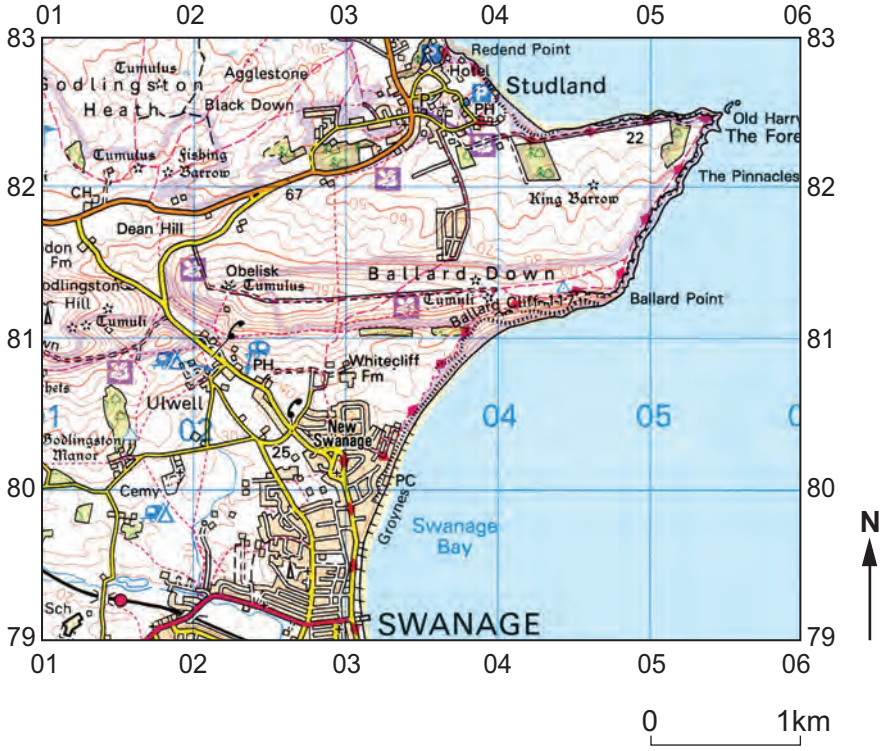

(a) Study the OS map of part of the Dorset coastline in southern England.

A full key appears on page 32.

(i) Describe the relief in grid square 0381. [2]

.....

.....

Examiner only

(ii)

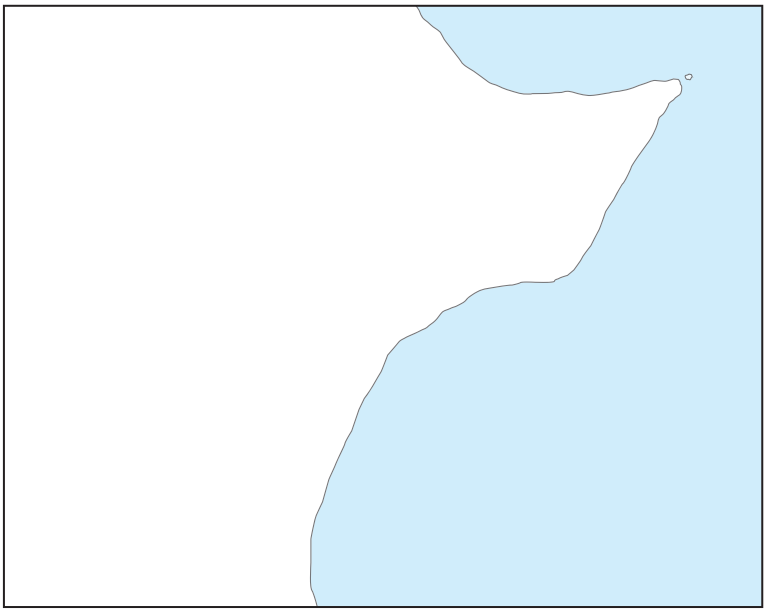

Using evidence from the OS map, and your own knowledge, annotate the sketch below to explain why headlands and bays form along this coastline. [4]

4232 020003

Examiner only

(b)

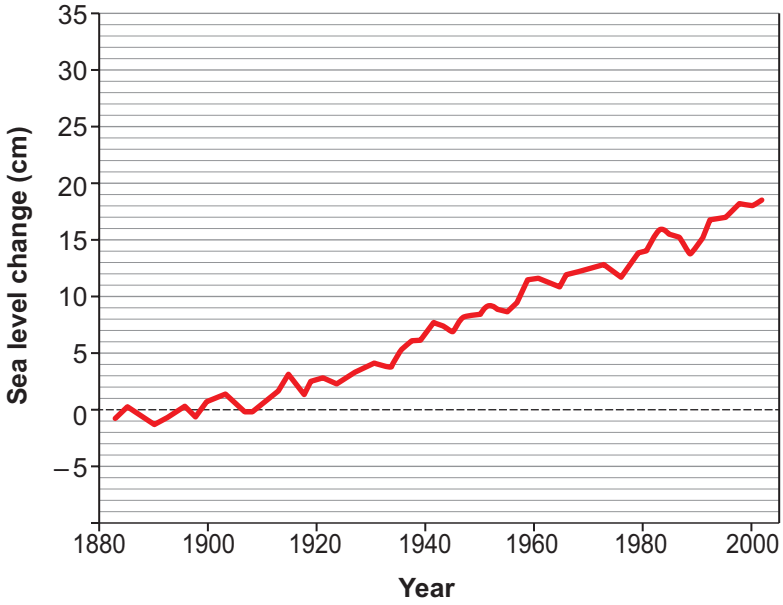

Study the information below that shows recent changes in global sea level.

Explain the changes in global sea level shown by the graph. [6]

.....

.....

.....

.....

.....

.....

.....

.....

.....

.....

.....

.....

.....

.....

.....

Examiner only

(c) Describe how soft engineering can be used to manage the coastline.
Explain the *advantages* and *disadvantages* of soft engineering in an area (or areas) of coastline you have studied. [8 + 4]

Marks for spelling, punctuation and the accurate use of grammar are allocated to this question.

8	4

4232 020005

End of Theme 7 question

Turn over.

Examiner only

Theme 8 – Weather and Climate

2.

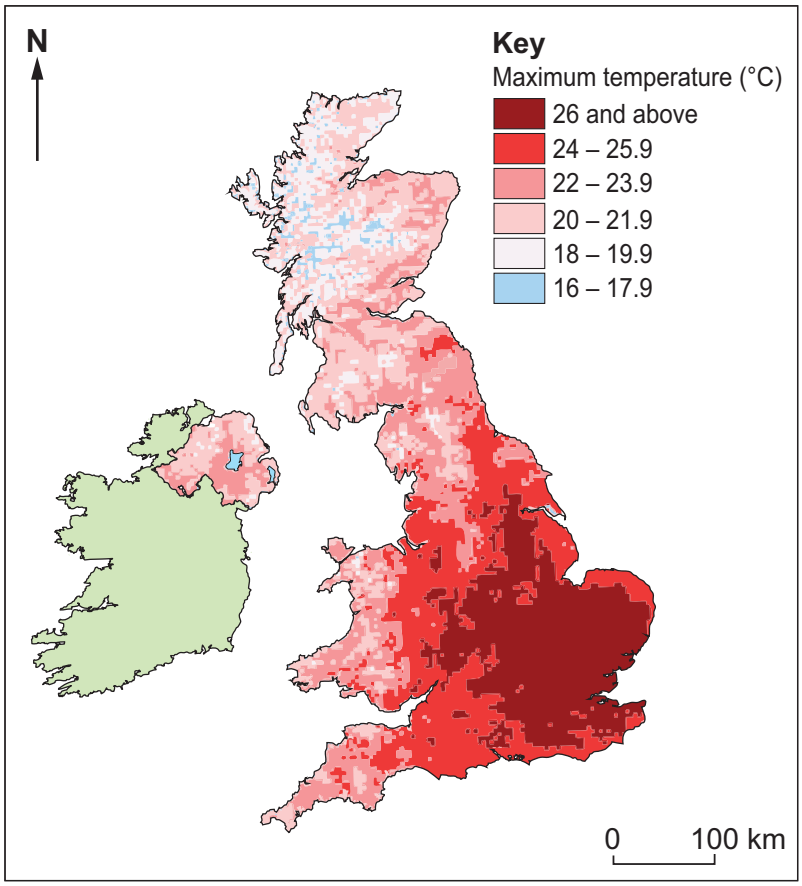

(a) Study the map below. It shows the maximum temperatures experienced in the UK in July 2006.

(i) Describe the pattern shown on the map. [2]

.....

.....

.....

.....

Examiner only

(ii)

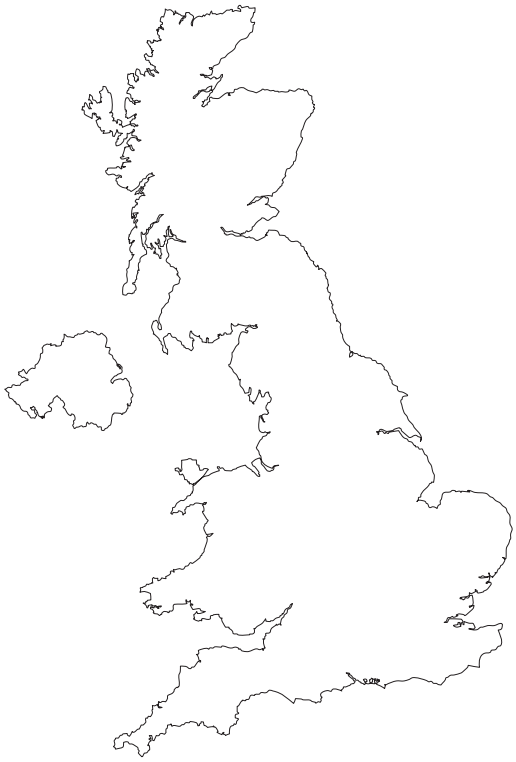

Using information from the map and your own knowledge, annotate the map below to explain the pattern of July temperatures. [4]

4232 020007

Examiner only

(b)

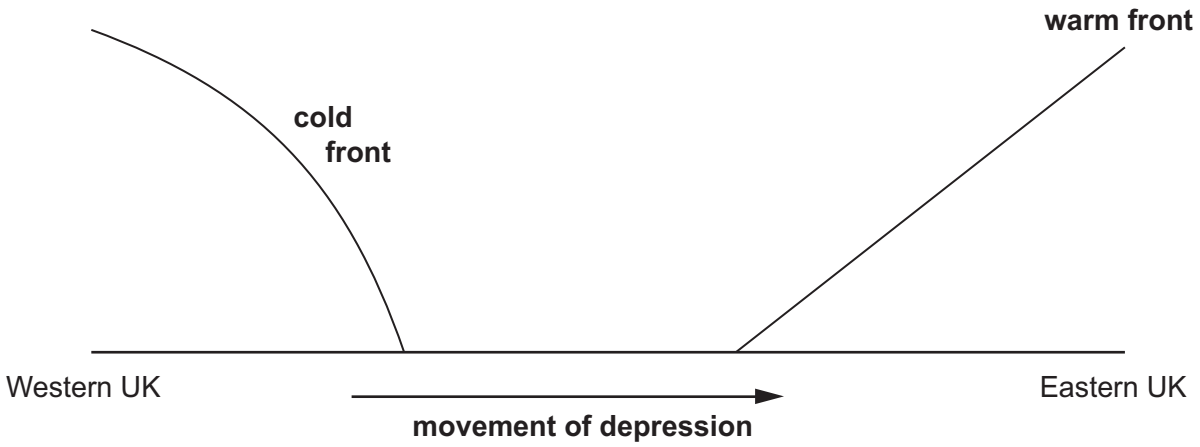

Explain why low pressure systems (depressions) bring variations in the weather as they move across the UK.

You **must** add information to the diagram to support your answer. [6]

Examiner only

(c) Describe how weather hazards can affect the environment and economy of a country (or countries) you have studied. [8 + 4]

Marks for spelling, punctuation and the accurate use of grammar are allocated to this question.

8	4

End of Theme 8 question

Turn over.

4232 020009

Examiner only

Theme 9 – Living Things

3.

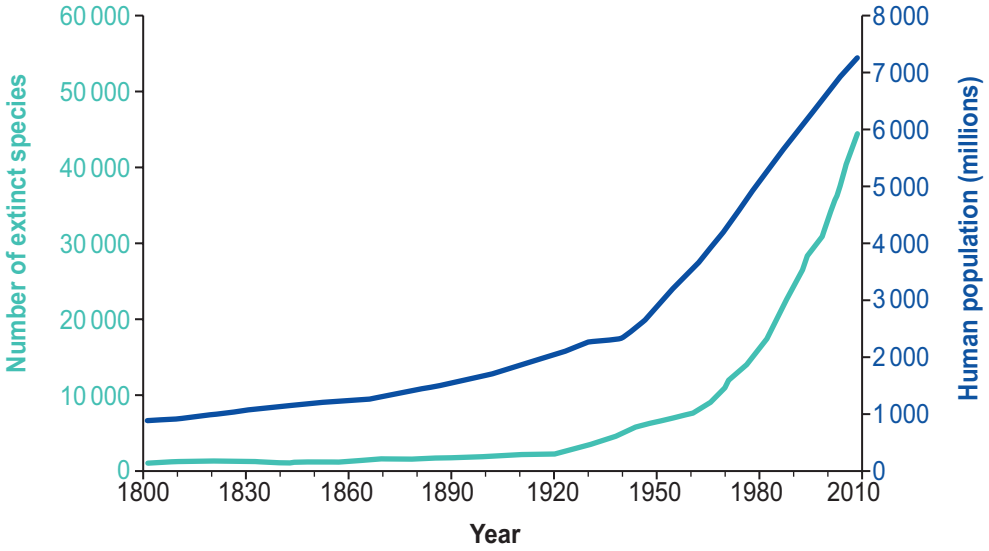

(a) Study the graph which shows the relationship between population growth and the number of species that have become extinct between 1800 and 2010.

(i) Describe the relationship shown in the graph. [2]

.....

.....

Examiner only

(ii)

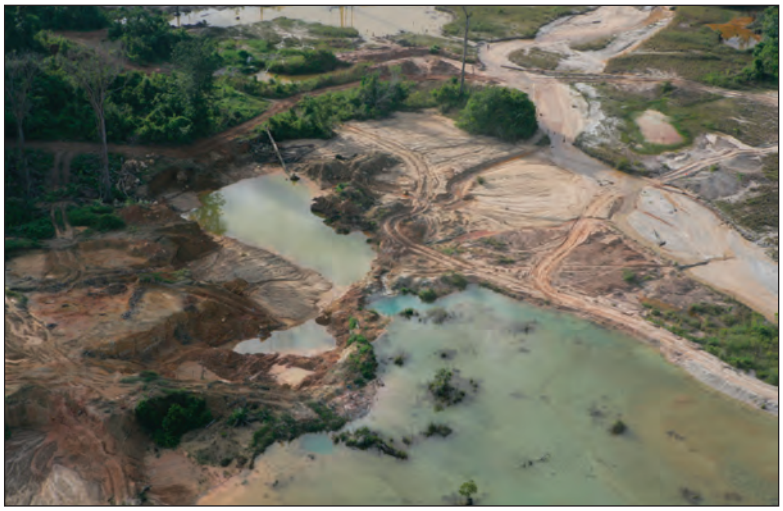

Study the photograph below which shows an area that has been mined in a tropical rainforest. Annotate the photograph to describe how people can have a negative impact on the environment within this ecosystem. [4]

4232 020011

Examiner only

(b) Explain why a named ecosystem needs to be managed more sustainably in the future. [6]

.....

.....

.....

.....

.....

.....

.....

.....

.....

.....

.....

.....

.....

.....

.....

Examiner only

(c) Explain why the global distribution of large scale ecosystems (biomes) is influenced by climate.

You **must** refer to more than one large scale ecosystem (biome) in your answer. [8 + 4]

Marks for spelling, punctuation and the accurate use of grammar are allocated to this question.

8	4

4232 020013

End of Theme 9 question

Turn over.

Examiner only

SECTION B – HUMAN OPTIONS

Answer at least **one** *question from this section, but no more than* **two**.

Theme 10 – Tourism

4.

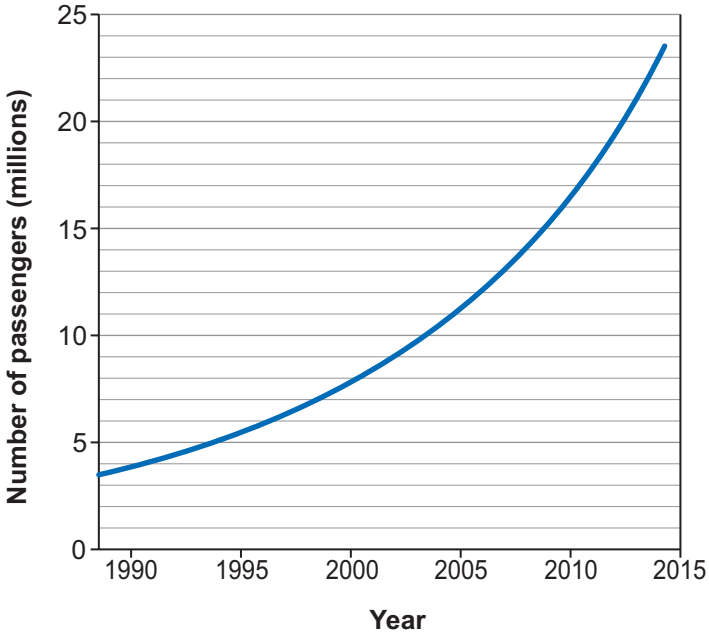

(a) Study the graph below which shows the number of cruise ship passengers carried worldwide between 1990 and 2015.

The number of cruise ship passengers worldwide

(i) Describe the trend shown on the graph. [2]

.....

.....

Examiner only

(ii)

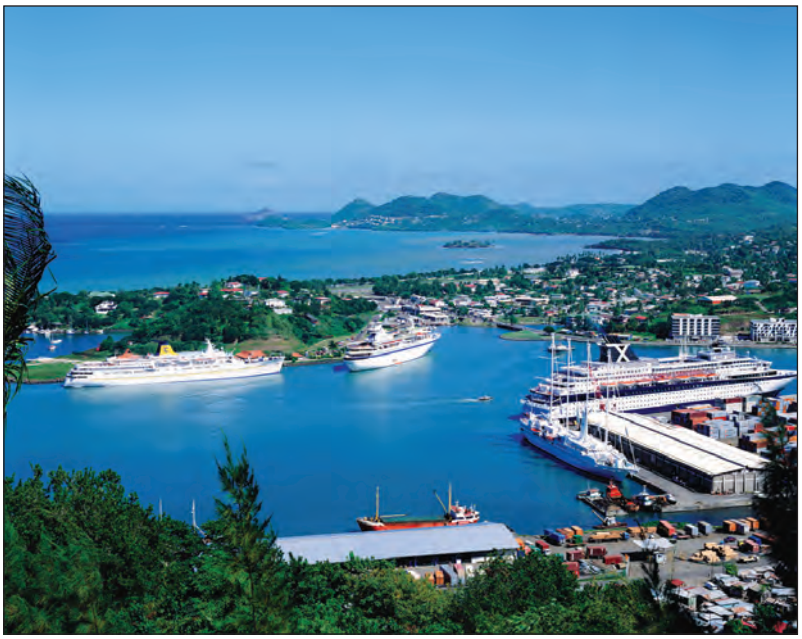

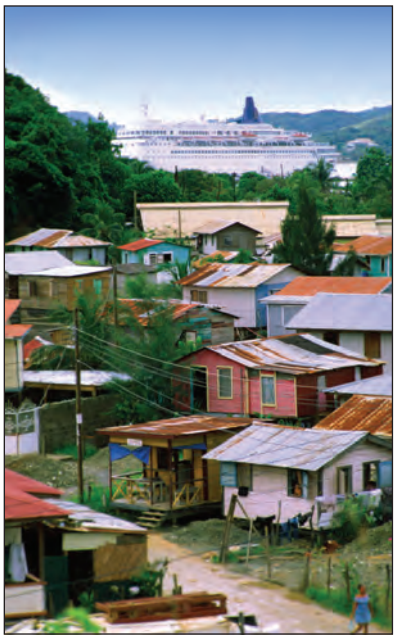

Study the photographs below which show cruise ships at ports in a Caribbean island. Annotate the photographs to suggest some impacts of cruise holidays in this region. [4]

4232 020015

Examiner only

(b) Describe how tourism has changed in recent years.
Use one or more named locations to support your answer. [6]

.....

.....

.....

.....

.....

.....

.....

.....

.....

.....

.....

.....

.....

.....

.....

Examiner only

(c)

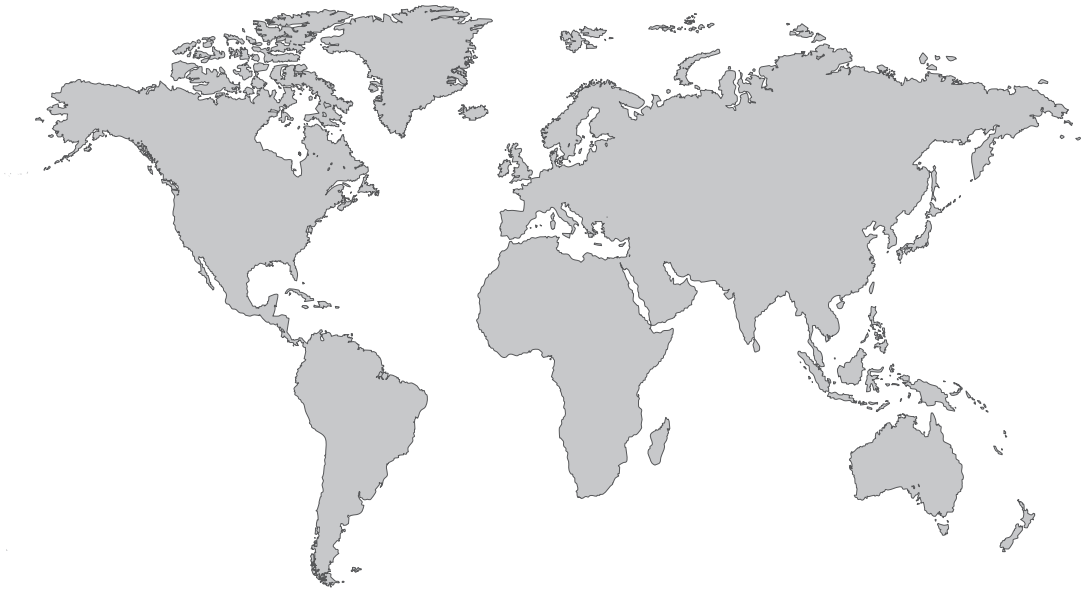

What are the impacts of the development of tourism on people in **two** regions at different levels of economic development?

Use named regions to support your answer. Label the regions correctly on the map.
[8 + 4]

Marks for spelling, punctuation and the accurate use of grammar are allocated to this question.

8	4

.....

.....

.....

.....

.....

.....

.....

.....

.....

.....

.....

.....

.....

.....

Examiner only

.....

.....

.....

.....

.....

.....

.....

.....

.....

.....

End of Theme 10 question

BLANK PAGE

Examiner only

Theme 11 – Retail and Urban Change

5.

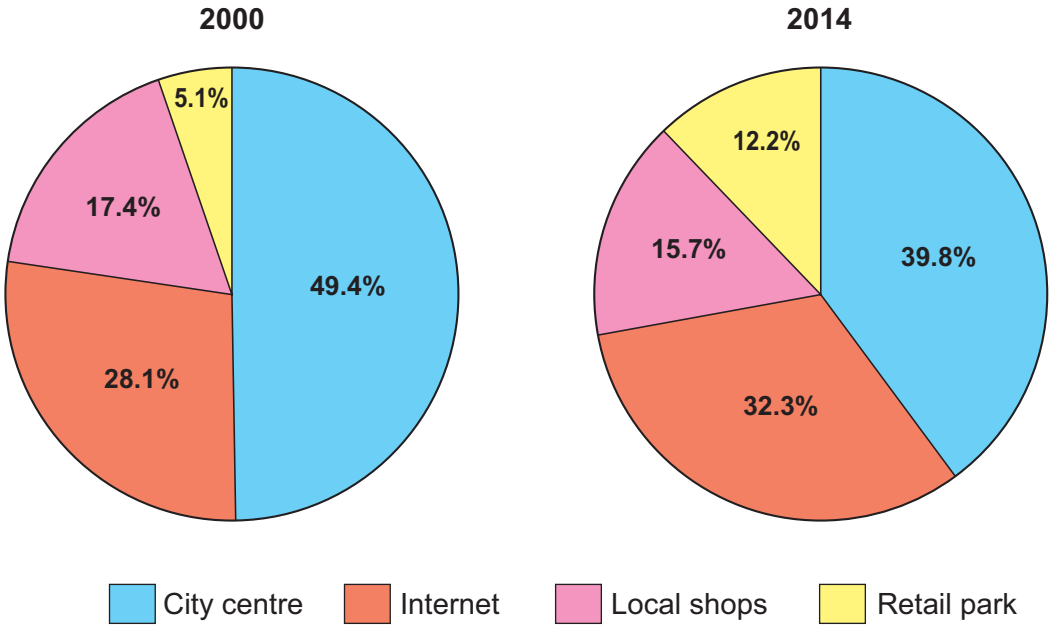

(a) Study the graphs below. They show where retailing occurs in a city and the changes that have taken place.

Percentage of shopping in different parts of the city

(i) Describe the main changes shown by the graphs. [2]

.....

.....

.....

.....

Examiner only

(ii)

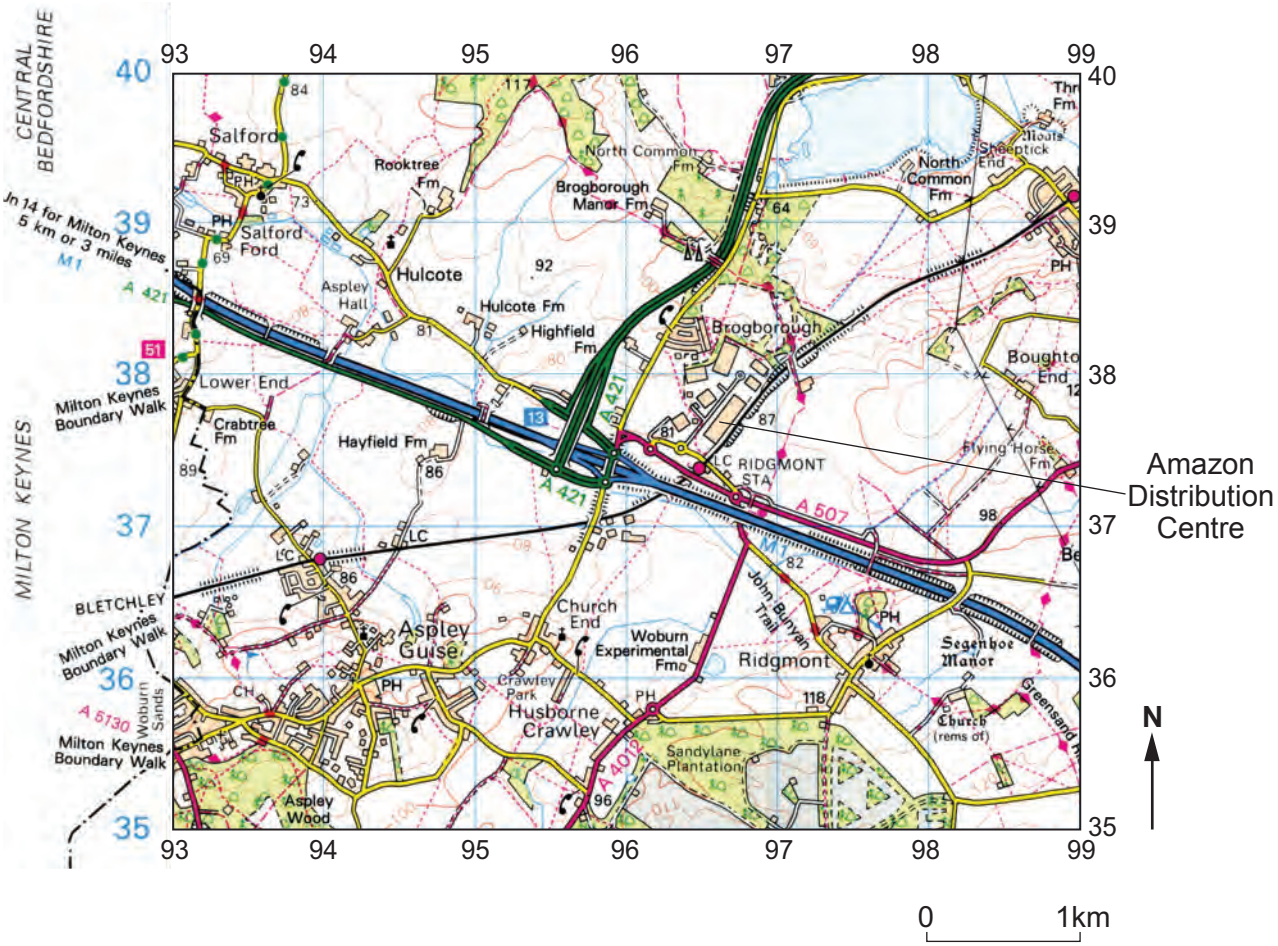

Amazon is a large internet retailer. Look at the map which shows the location of the Amazon Distribution Centre on the outskirts of Milton Keynes in England.

A full key appears on page 32.

Annotate the map to suggest why this site was chosen by Amazon for a Distribution Centre. [4]

Examiner only

(b) Study the map and photograph below. They show part of Liverpool city centre which has been regenerated in recent years.

Liverpool City Centre

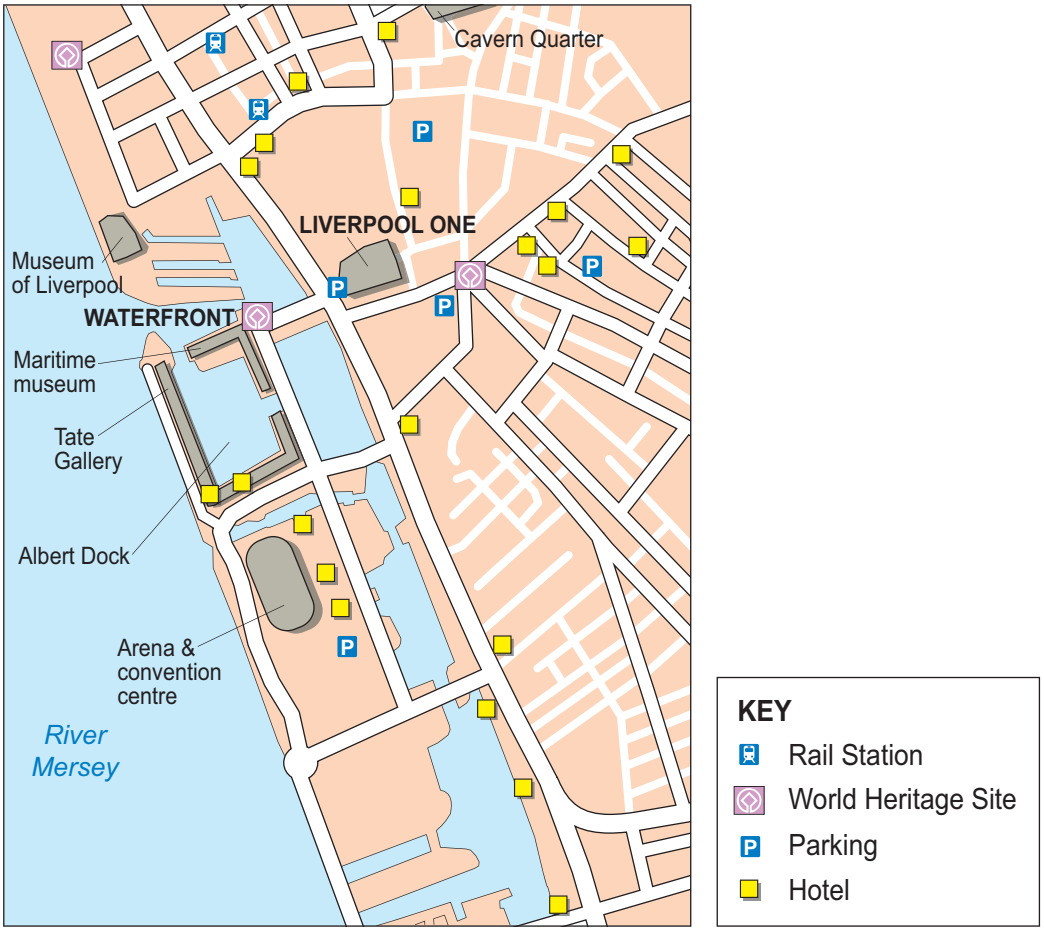

Liverpool One Shopping Centre

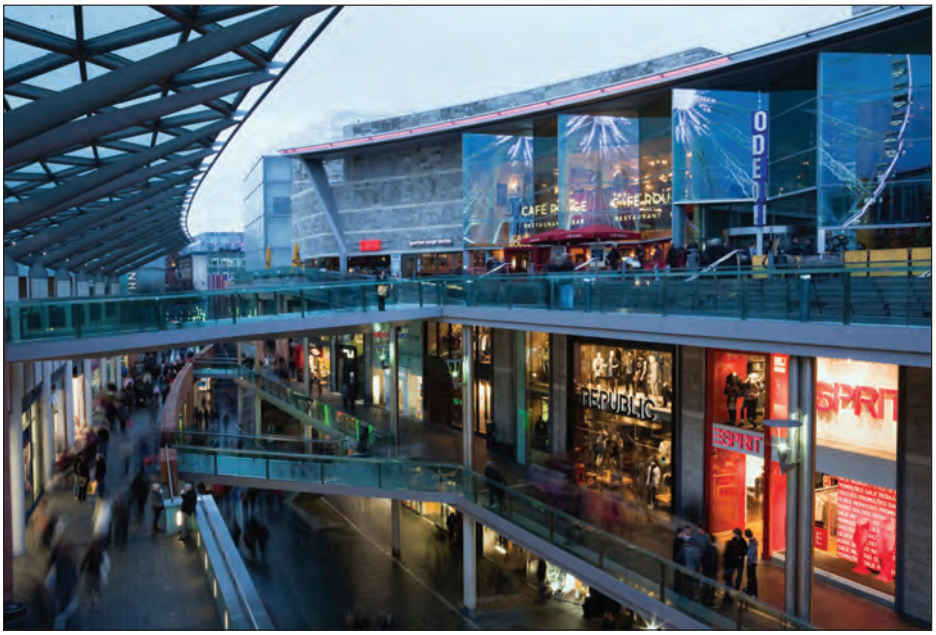

Examiner only

Use this information and your own knowledge of a European city to describe how regenerating a city centre can bring advantages to people. [6]

.....

.....

.....

.....

.....

.....

.....

.....

.....

.....

.....

.....

.....

.....

.....

.....

.....

.....

Examiner only

(c) Describe how increasing consumer choice in Europe can have impacts on people in developing countries. [8 + 4]

Marks for spelling, punctuation and the accurate use of grammar are allocated to this question.

8	4

End of Theme 11 question

Examiner only

Theme 12 – Economic Change and Wales

6.

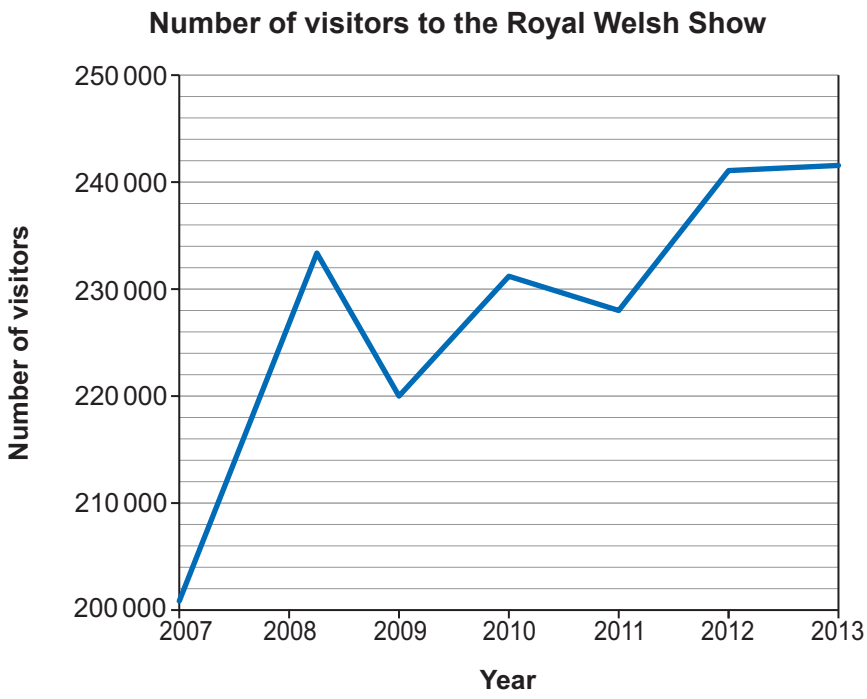

(a) Study the graph below.

(i) Describe the changes shown by the graph. [2]

.....

.....

.....

.....

Examiner only

(ii)

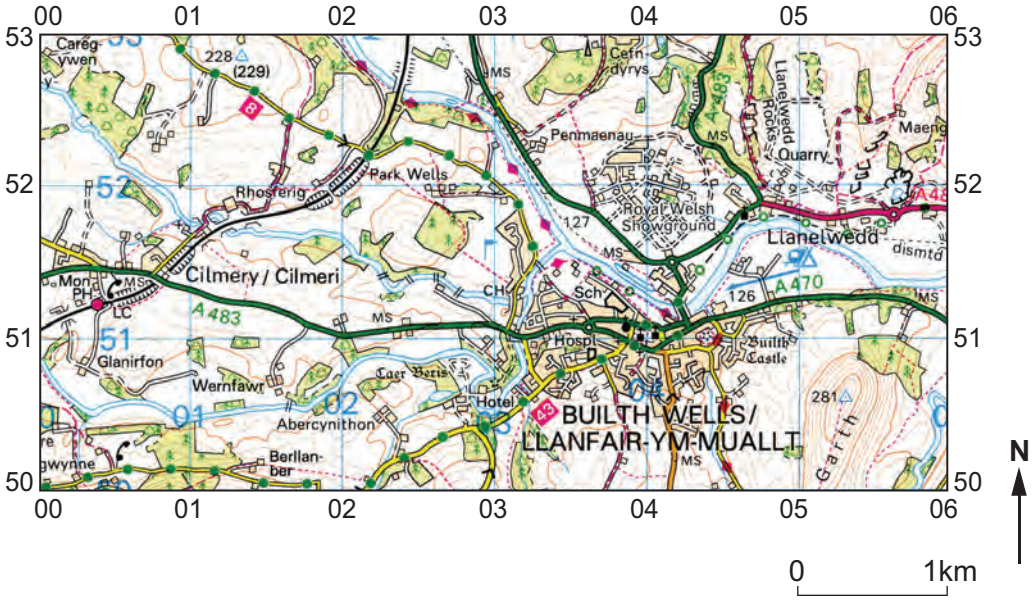

The OS map shows the location of the Royal Welsh Showground in Llanelwedd.

A full key appears on page 32.

Annotate the map to identify **two** advantages of this location as the permanent site for the Show. [4]

Examiner only

(b)

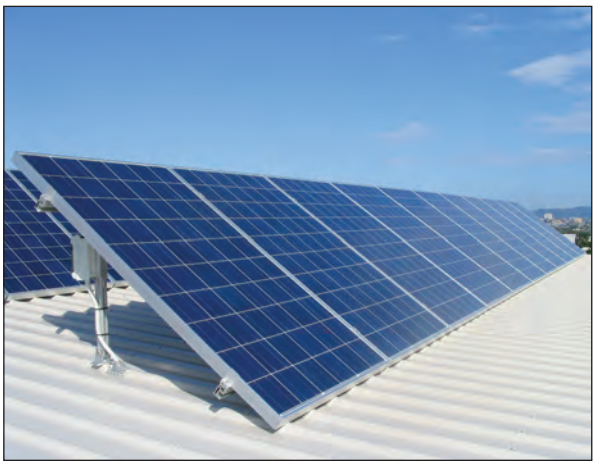

Read the information below about investment in renewable energy in Wales.

Royal Welsh Show: Welsh investing millions in renewables

Monday 23 July 2012

Farmers in Wales are investing millions of pounds in income-generating renewable energy schemes.

It is predicted that renewable energy will play an increasingly crucial role in the future of Welsh farming as a secondary income.

Describe the physical factors that are encouraging people in Wales to invest in renewable energy schemes. [6]

.....

.....

.....

.....

.....

.....

.....

.....

.....

.....

.....

.....

.....

.....

Examiner only

(c) Describe ways in which farming has changed in Wales.
Explain the social impact of such changes. [8 + 4]

Marks for spelling, punctuation and the accurate use of grammar are allocated to this question.

8	4

End of Theme 12 question

END OF PAPER

© WJEC CBAC Ltd.

Examiner only

For continuation only.

Examiner only

BLANK PAGE

OS Landranger® (1:50 000 scale)
Map symbols

ROADS AND PATHS

Not necessarily rights of way

Junction number
Service area
Elevated
M1
Motorway (dual carriageway)
Motorway under construction
Unfenced
Footbridge
A 470
Dual carriageway
Primary Route
A 493
Main road
Primary Route / Main road under construction
B 4518
Secondary road
A 855
Bridge
B 885
Narrow road with passing places
Road generally more than 4m wide
Road generally less than 4m wide
Path / Other road, drive or track
Gradient: 20% (1 in 5) and steeper, 14% (1 in 7) to 20% (1 in 5)
Gates / Road Tunnel
Ferry P
Ferry V
Ferry (passenger) / Ferry (vehicle)

RAILWAYS

Track multiple or single
Track under construction
Siding
Tunnel
Light rapid transit system, narrow gauge or tramway
Bridges / Footbridge
LC
Level crossing
Viaduct
a
Station, (a) principal
Light rapid transit system station

PUBLIC RIGHTS OF WAY

Footpath
Bridleway
Road used as a public path
Byway open to all traffic

The symbols show the defined route so far as the scale of mapping will allow. Rights of way are not shown on maps of Scotland.

The representation on this map of any other road, track or path is no evidence of the existence of a right of way

Danger Area — Firing and Test Ranges in the area. Danger! Observe warning notices.

OTHER PUBLIC ACCESS

Other route with public access (not normally shown in urban areas). Alignments are based on the best information available. These routes are not shown on maps of Scotland.
National Trail, European Long Distance Route, Long Distance Route, selected Recreational Routes
National/Regional Cycle Network
Surfaced cycle route
4 8 National/Regional Cycle Network number

WATER FEATURES

Marsh or salting
Towpath
Lock
Slopes
Cliff
Shingle
Aqueduct
Canal
Ford
Beacon
Flat rock
Lighthouse (in use)
Lighthouse (disused)
Weir
Sand Dunes
Normal tidal limit
Lake
Footbridge
Bridge
Low water mark
Mud
High water mark
Canal (dry)

HEIGHTS

1 metre = 3·2808 feet

Contours are at 10 metres vertical interval
·144 Heights are to the nearest metre above mean sea level

Heights shown close to a triangulation pillar refer to the ground at the base of the pillar and not necessarily to the summit.

ROCK FEATURES

Outcrop
Cliff
Scree

LAND FEATURES

Electricity transmission line (pylons shown at standard spacing)
Pipe line (arrow indicates direction of flow)
ruin
Buildings
Public building (selected)
Bus or coach station
Place of worship: with tower; with spire, minaret or dome; without such additions
Chimney or tower
Glass structure
Heliport
Triangulation pillar
Mast
Wind pump / wind generator
Windmill with or without sails
Graticule intersection at 5' intervals
Cutting / embankment
Quarry
Spoil heap, refuse tip or dump
Coniferous wood
Non-coniferous wood
Mixed wood
Orchard / Park or ornamental ground
Forestry Commission access land
National Trust-always open
National Trust-limited access, observe local signs
National Trust for Scotland

BOUNDARIES

National
District
County, Unitary Authority, Metropolitan District or London Borough
National Park

ANTIQUITIES

Site of monument
Stone monument
Battlefield (with date)
Visible earthwork
VILLA Roman
Castle Non-Roman

TOURIST INFORMATION

Camp site
Caravan site
Garden
Golf course or links
Information centre, all year / seasonal
Nature reserve
P P&R Parking, Park and ride, all year / seasonal
Picnic site
Selected places of tourist interest
Telephone, public / motoring organisation
Viewpoint
V Visitor centre
Walks / Trails
Youth hostel

ABBREVIATIONS

CG	Coastguard	P	Post office
CH	Clubhouse	PC	Public convenience (in rural areas)
MP	Milepost	PH	Public house
MS	Milestone	TH	Town Hall, Guildhall or equivalent