Surname	Centre Number	Candidate Number
Other Names		0

GCSE

4232/01

S15-4232-01

GEOGRAPHY

(Specification A)
FOUNDATION TIER
UNIT 2: Options Geography

P.M. WEDNESDAY, 3 June 2015

1 hour 15 minutes

	For Examiner's use only					
	Theme	**Max Mark**	**Mark /20**	**SPaG**	**SPaG mark/4**	**Total /24**
Section A	**7.**	**20**		**4**		
	8.	**20**		**4**		
	9.	**20**		**4**		
Section B	**10.**	**20**		**4**		
	11.	**20**		**4**		
	12.	**20**		**4**		
					Overall Total	**72**

4232 010001

INSTRUCTIONS TO CANDIDATES

Use black ink or black ball-point pen.

Write your name, centre number and candidate number in the spaces at the top of this page.

Answer **one** question from Section A, **one** from Section B and **one other**.

Answer **no more** than **three** questions.

Write your answers in the spaces provided in this booklet. Where the space is not sufficient for your answer, continue the answer at the back of the book, taking care to number the continuation correctly.

INFORMATION FOR CANDIDATES

The number of marks is given in brackets at the end of each question or part-question.

You are reminded that assessment will take into account the quality of written communication used in your answers that involve extended writing.

In addition, your ability to spell, punctuate and use grammar accurately will be assessed in your answer to the last sub-question of each theme.

© WJEC CBAC Ltd.

SECTION A - PHYSICAL OPTIONS

Answer at least **one** *question from this section, but no more than* **two**.

Theme 7 – Our Changing Coastline

1.

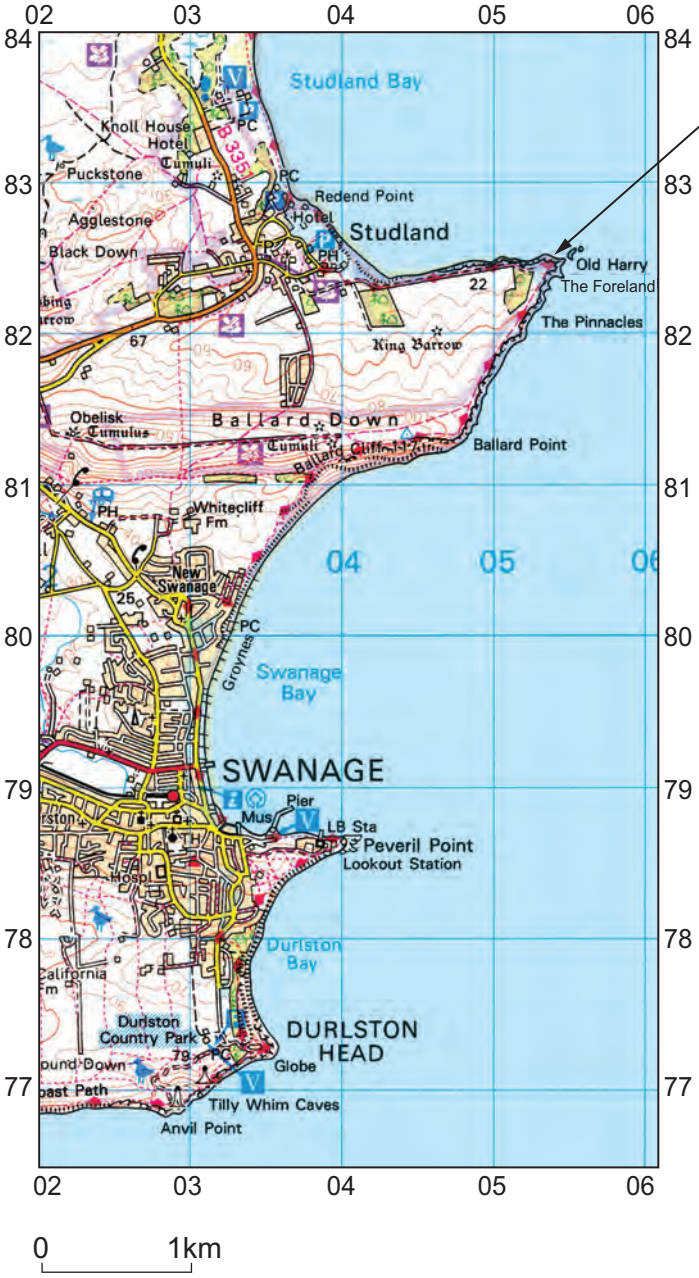

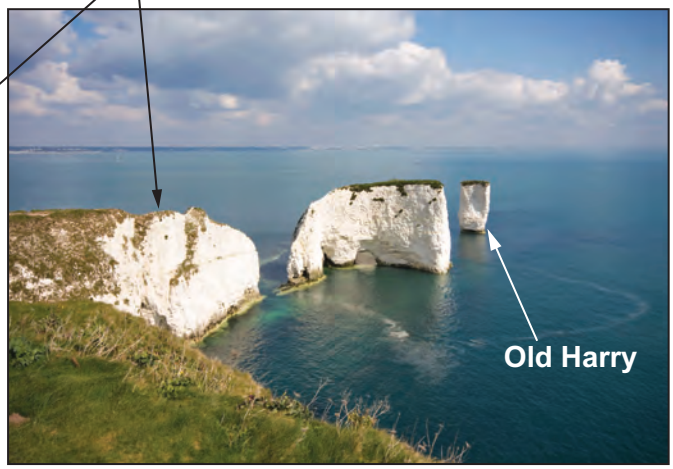

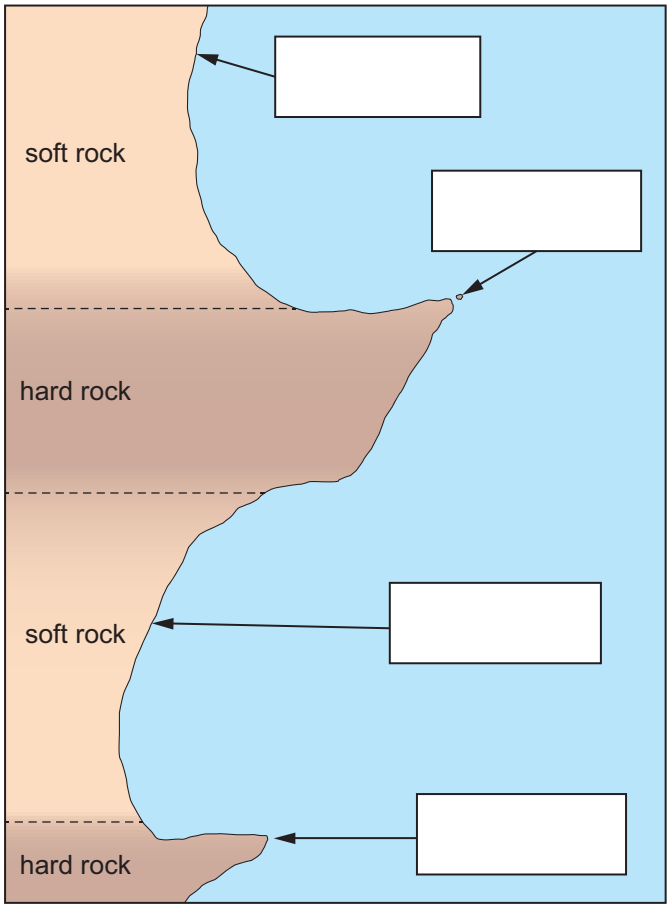

(a) Study the OS map extract and the photograph below. They show part of the Dorset coastline in southern England.

A full key appears on page 28.

Examiner only

(i) Give the **four** figure grid reference for The Foreland. Underline the correct answer below. [1]

0481 0582 8205

(ii) The Foreland is a headland. Use the photograph **only** to identify **two** other landforms along this coastline. [2]

.....

.....

(iii) Attrition is **one** coastal process that occurs along this coastline. Describe the process of attrition. [3]

.....

.....

.....

.....

.....

.....

4232 010003

(b) The map opposite is a sketch of the coastline shown on the OS map extract.

(i) Use the OS map to put the following names or words in the correct box to identify some of the features of this coastline. [4]

Peveril Point *sandy beach* *beach with groynes* *Old Harry*

(ii) This coastline is made up of hard and soft rock.
Use the sketch map and your own knowledge to explain how these rock types have helped to create the headlands and bays of this coastline. [4]

.....

.....

.....

.....

.....

.....

.....

.....

Examiner only

(c) Describe how soft engineering has been used to manage the coastline in an area (or areas) you have studied. [6 + 4]

Marks for spelling, punctuation and the accurate use of grammar are allocated to this question.

6	4

.....

.....

.....

.....

.....

.....

.....

.....

.....

.....

.....

.....

.....

.....

.....

End of Theme 7 question

Examiner only

Theme 8 – Weather and Climate

2.

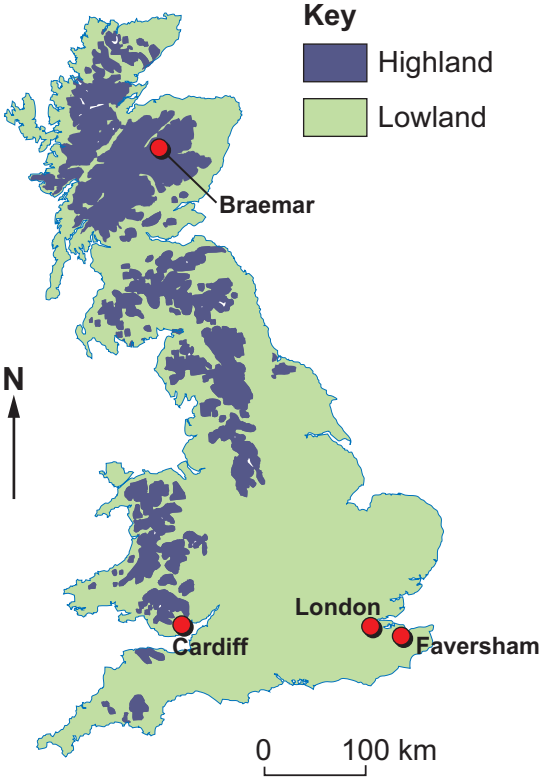

(a) Study the table and the map below.

UK temperature records

Highest daily temperature	38·5°C	August 2003, Faversham
Lowest daily temperature	–27·2°C	January 1982, Braemar

(i) Temperature is one element of the weather. Name **one** other. [1]

.....

(ii) Describe the location of Faversham. [2]

.....

.....

.....

(iii) Explain why the lowest temperature is at Braemar. Use the map to help you. [3]

.....

.....

.....

.....

.....

.....

4232 010005

Examiner only

(b) Suggest how very low temperatures can affect both the transport system and power supplies in the UK. [4]

Transport: .....

.....

.....

.....

Power supplies: .....

.....

.....

.....

(c)

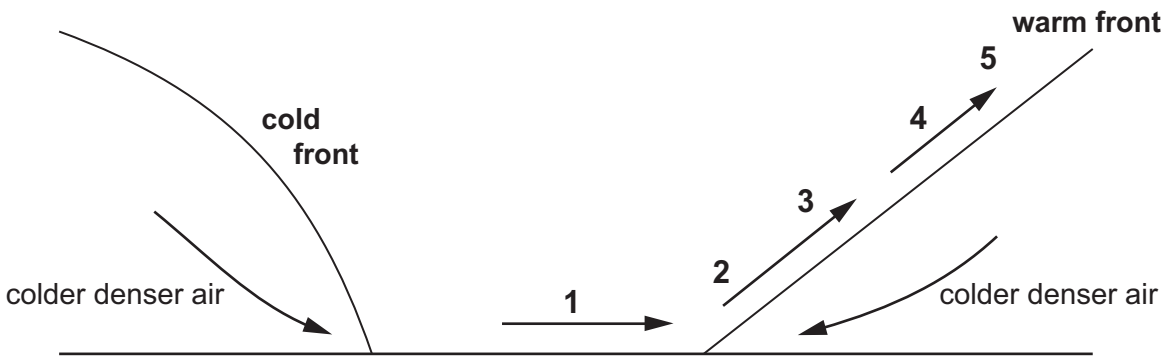

Study the diagram below. It shows a cross-section through a depression. Depressions (low pressure) are associated with wind, cloud and rain.

(i) Match the numbers on the diagram to the correct label below to explain how rain is formed along the warm front of a depression. [4]

the moist air cools	
clouds are formed	
warmer moist air	
water vapour in the air condenses	
the moist air rises	

Examiner only

(ii) Describe how stormy conditions associated with depressions can affect people in an area (or areas) you have studied. [6 + 4]

Marks for spelling, punctuation and the accurate use of grammar are allocated to this question.

6	4

.....

.....

.....

.....

.....

.....

.....

.....

.....

.....

.....

.....

.....

.....

.....

End of Theme 8 question

4232 010007

Theme 9 – Living Things

3.

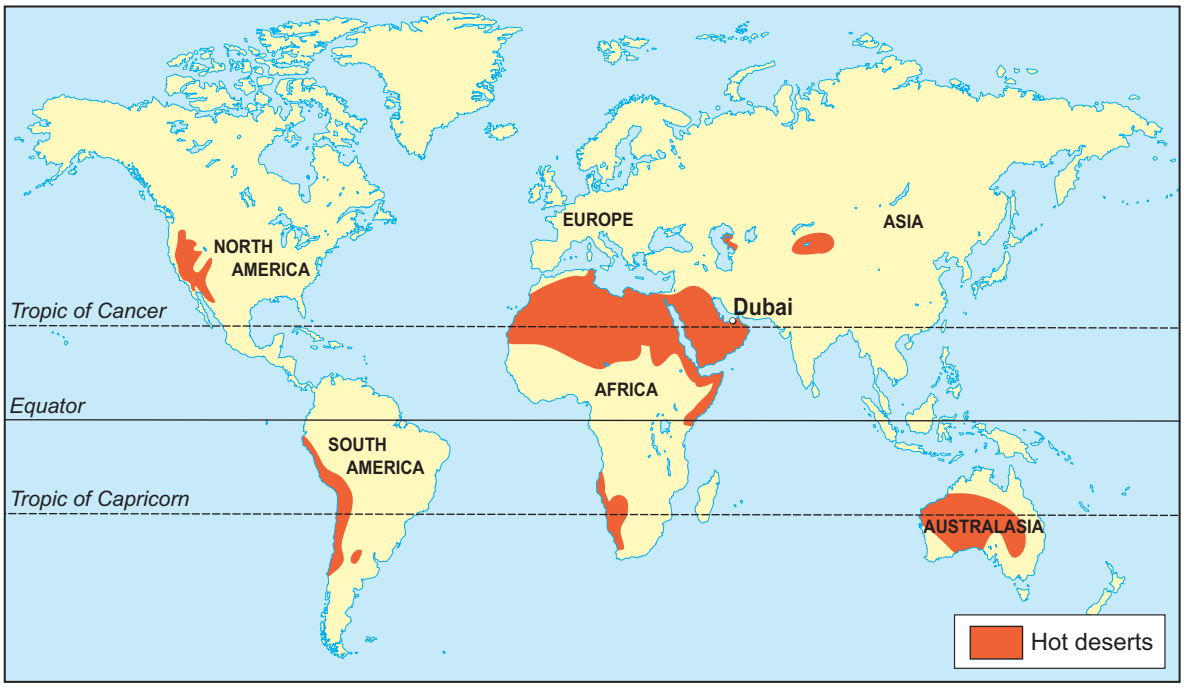

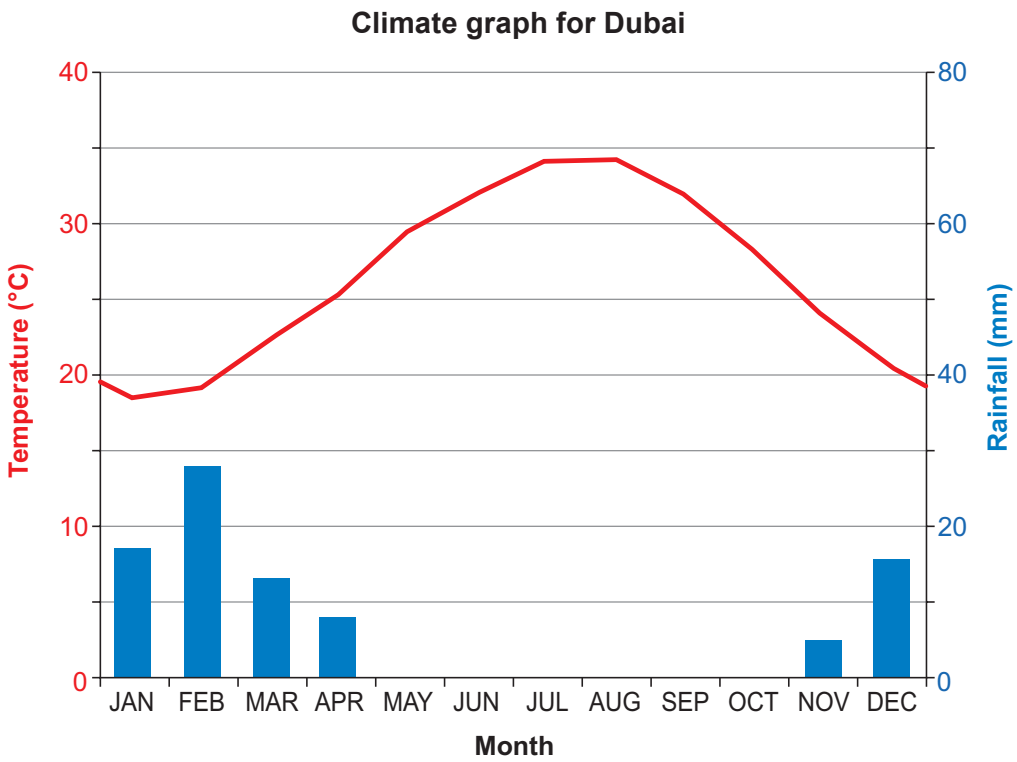

(a) Study the map and the graph below.

Examiner only

(i) Name the continent which has the largest hot desert. [1]

.....

(ii) Describe the pattern of temperature shown on the graph. [2]

.....

.....

.....

.....

(iii) Use the graph to suggest how the rainfall pattern in a hot desert makes it difficult for living things to survive. [3]

.....

.....

.....

.....

.....

.....

4232 010009

Examiner only

(b)

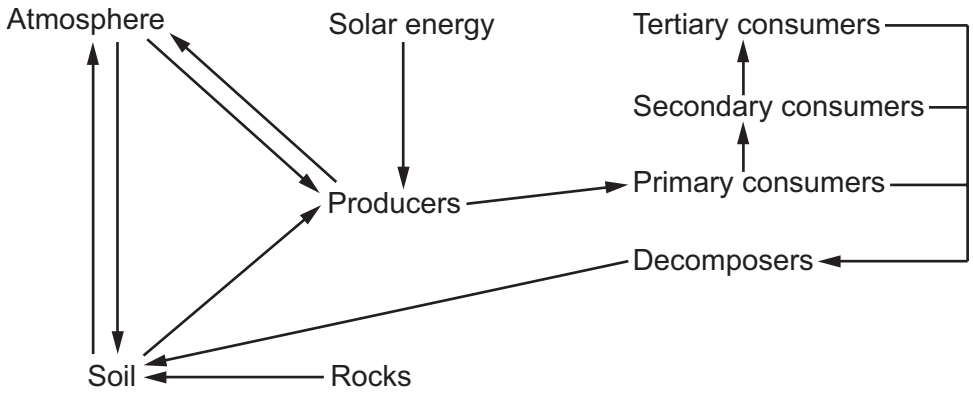

Study the diagram below which shows that ecosystems include both living and non-living parts.

Links within an ecosystem

(i) Identify **two** living parts and **two** non-living parts of an ecosystem in the diagram. Write your answers in the correct columns below using only the terms in the diagram. [4]

Living	Non-living
1.	1.
2.	2.

(ii) Explain the following links shown in the diagram. [4]

The link between solar energy and producers:

.....

.....

.....

.....

The link between producers and primary consumers:

.....

.....

.....

.....

Examiner only

(c) For **one** large scale ecosystem (biome) you have studied describe how climate influences its living parts. [6 + 4]

Marks for spelling, punctuation and the accurate use of grammar are allocated to this question.

6	4

Name of large scale ecosystem: .....

.....

.....

.....

.....

.....

.....

.....

.....

.....

.....

.....

.....

.....

.....

End of Theme 9 question

4232 010011

Examiner only

SECTION B – HUMAN OPTIONS

Answer at least **one** *question from this section, but no more than* **two**.

Theme 10 – Tourism

4. *(a)* A tourist resort that is completely separated from the local community is known by which term? Underline the correct answer below. [1]

mass tourism *ecotourism* *tourist enclave*

(b) Study the graph and the map below.

The number of cruise ship passengers worldwide

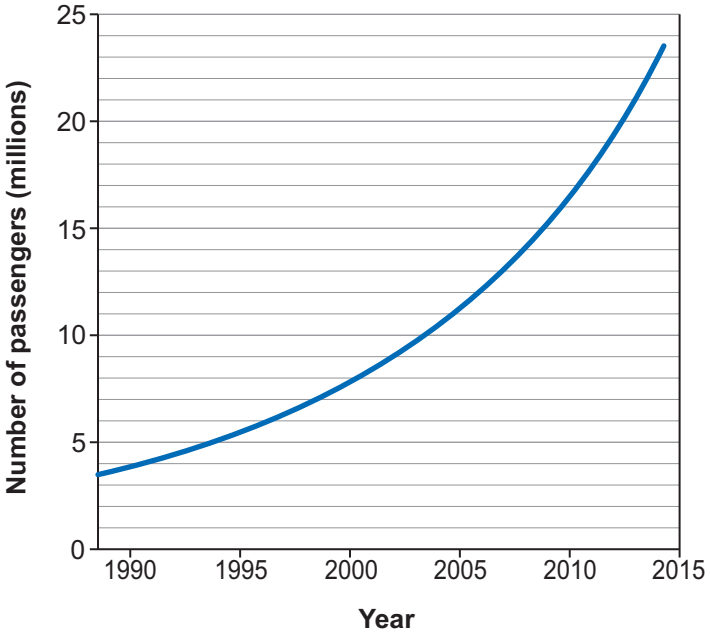

Route taken by a cruise ship in the Caribbean

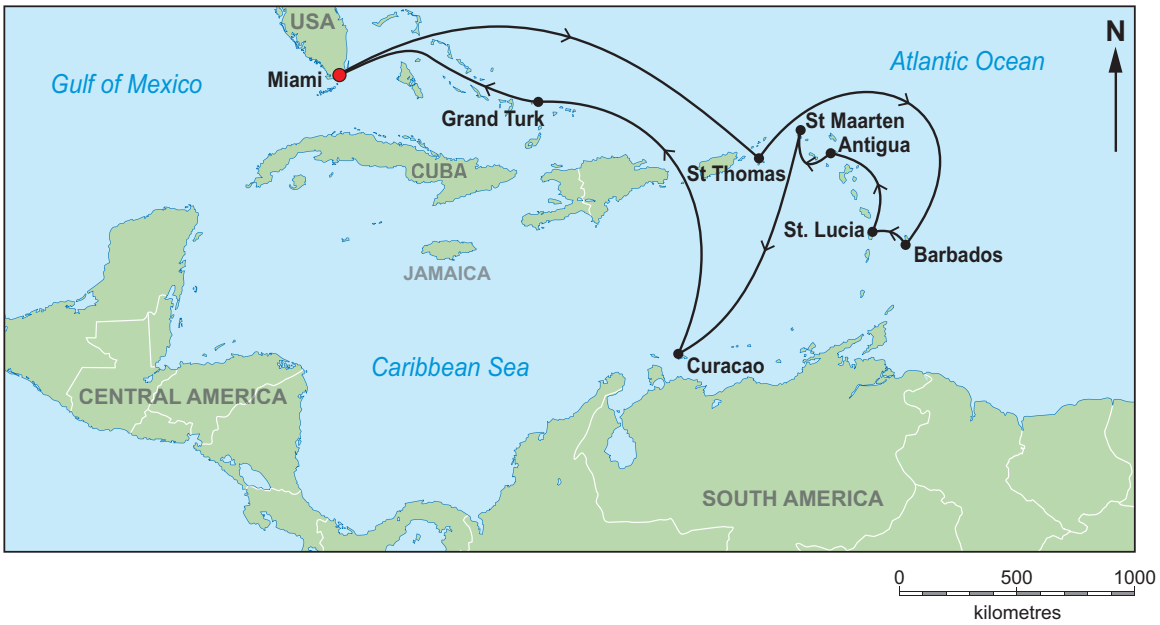

Examiner only

(i) Describe the trend shown on the graph. [2]

.....

.....

.....

.....

(ii) Use the map to describe the location of Grand Turk. [3]

.....

.....

.....

.....

.....

.....

4232 010013

Examiner only

(c)

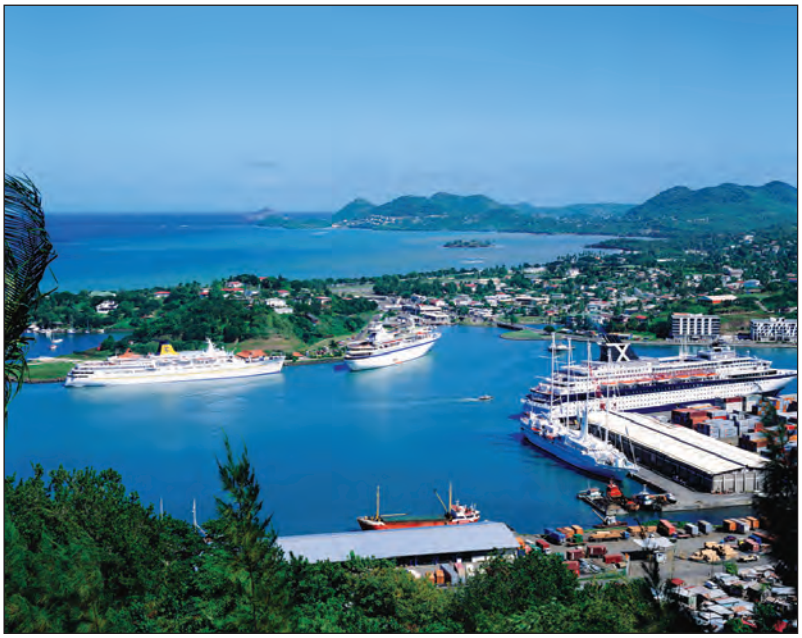

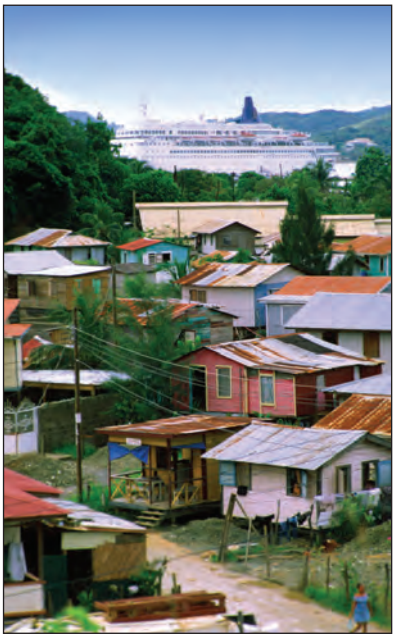

Study the photographs below which show cruise ships at ports in the Caribbean.

(i) Cruise holidays are an example of package holidays.
Suggest how package holidays may cause problems for people and the environment in places such as the Caribbean. You may use the photographs to support your answer. [4]

.....

.....

.....

.....

.....

.....

.....

.....

Examiner only

(ii) Tourism can also create benefits in areas such as the Caribbean.
Match the following statements to show some of these benefits. One has been completed for you. [4]

Nature Reserves are established	so that standards of living improve.
Main roads are constructed	so local culture is preserved.
More schools and hospitals are built	so infrastructure is improved.
Beaches are kept clean	so wildlife is protected.
Traditional crafts are promoted	so they get 'Blue Flag' status.

(d) Describe how tourism has changed in recent years. Use one or more named locations to help your answer. [6 + 4]

Marks for spelling, punctuation and the accurate use of grammar are allocated to this question.

6	4

.....

.....

.....

.....

.....

.....

.....

.....

.....

.....

.....

.....

.....

.....

.....

End of Theme 10 question

Turn over.

Examiner only

Theme 11 – Retail and Urban Change

5.

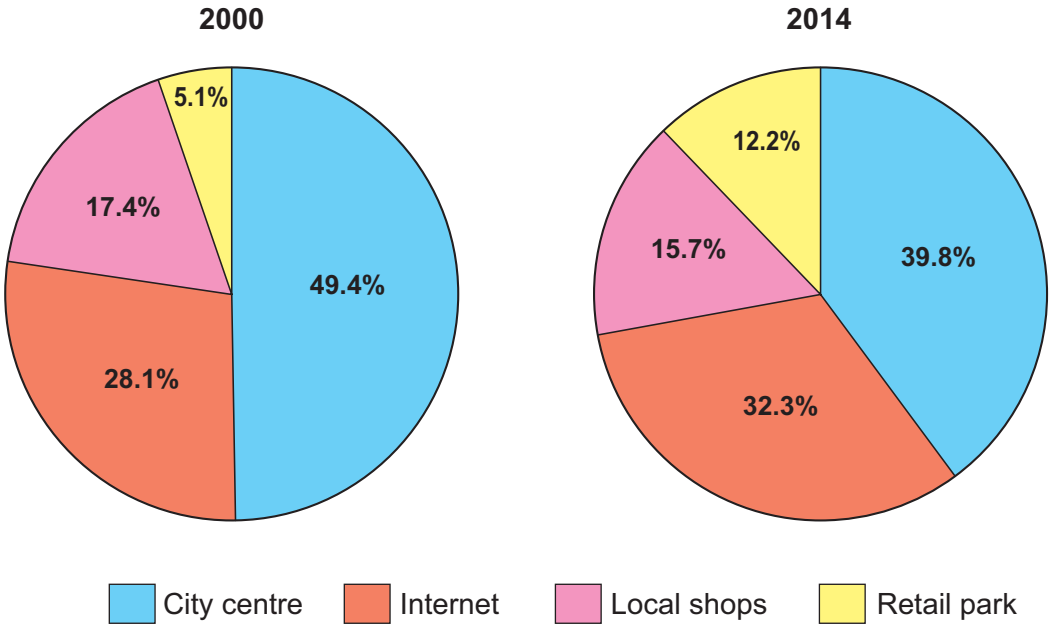

(a) Study the graphs below. They show where retailing occurs in a city and the changes that have taken place.

Percentage of shopping in different parts of the city

(i) By what other term is the central area of retailing in a town or city known? Underline the correct answer below. [1]

Inner suburbs *CBD* *Inner city*

(ii) Describe the change in city centre sales. [2]

.....

.....

.....

.....

(iii) Suggest why there has been a change in the percentage of people who shop on the internet. [3]

.....

.....

.....

.....

.....

.....

Examiner only

(b) Study the map and the photograph below. They show part of Liverpool city centre which has been regenerated in recent years.

Liverpool City Centre

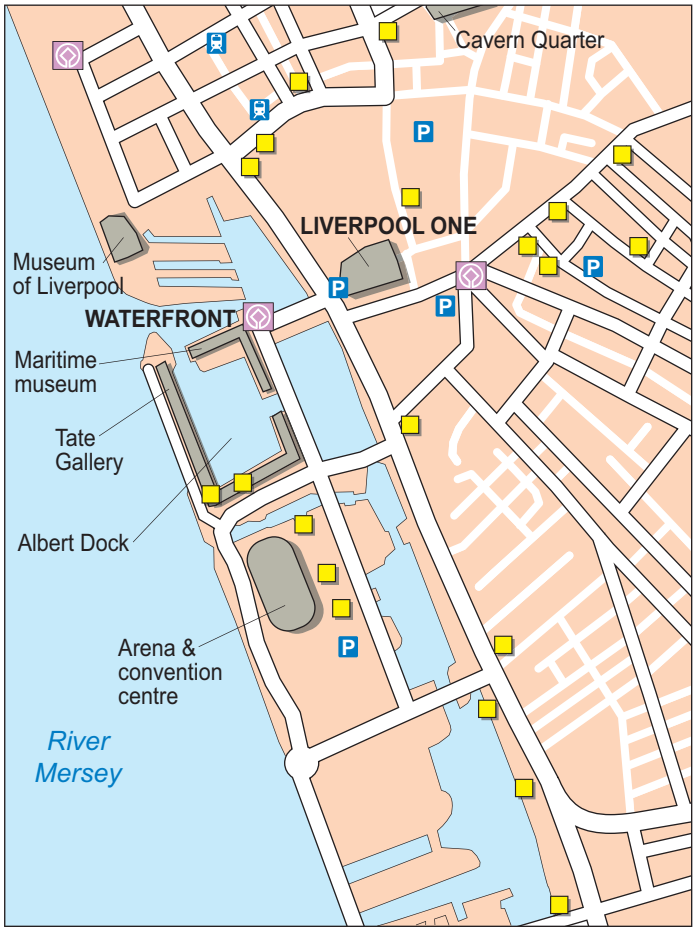

Liverpool One Shopping Centre

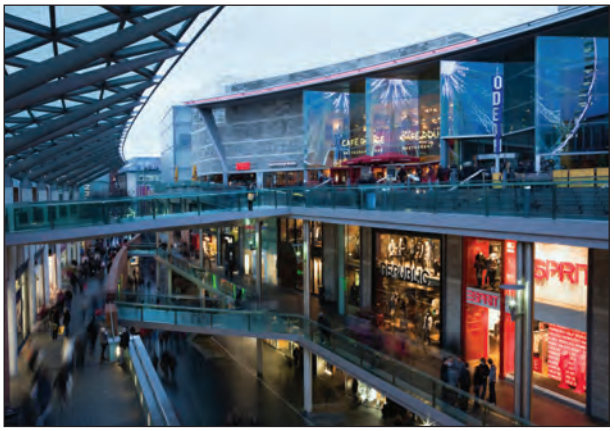

KEY

- Rail Station
- World Heritage Site
- Parking
- Hotel

(i) Complete the table below to identify different examples of the **four** features that may attract more people to this city centre. Use map evidence only. [4]

Features	Examples
Public transport	
Culture	
Accommodation	
Retailing	

Examiner only

(ii) Explain how regenerating city centres can make them more appealing for shoppers. [4]

.....

.....

.....

.....

.....

.....

.....

.....

(c) European countries import products like bananas from the Caribbean and clothes from Bangladesh. Increasing consumer choice in Europe has effects on people who live in developing countries. Describe these effects using examples. [6 + 4]

Marks for spelling, punctuation and the accurate use of grammar are allocated to this question.

6	4

.....

.....

.....

.....

.....

.....

.....

.....

.....

.....

.....

.....

.....

.....

.....

End of Theme 11 question

BLANK PAGE

Examiner only

Theme 12 – Economic Change and Wales

6. *(a)* Study the OS map extract and the graph below.

A full key appears on page 28.

The site of the Royal Welsh Showground

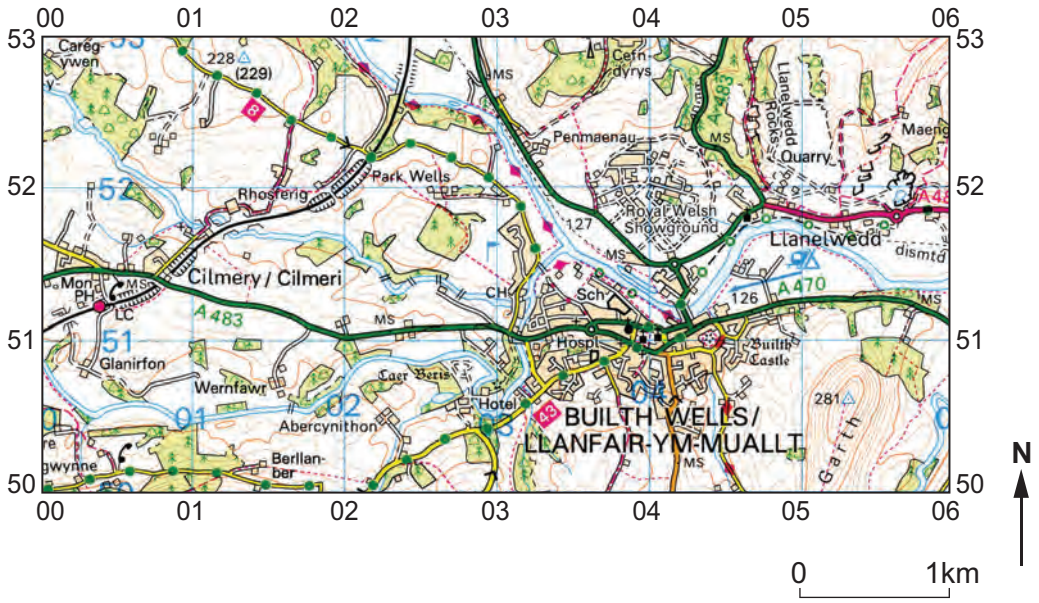

Number of visitors to the Royal Welsh Show

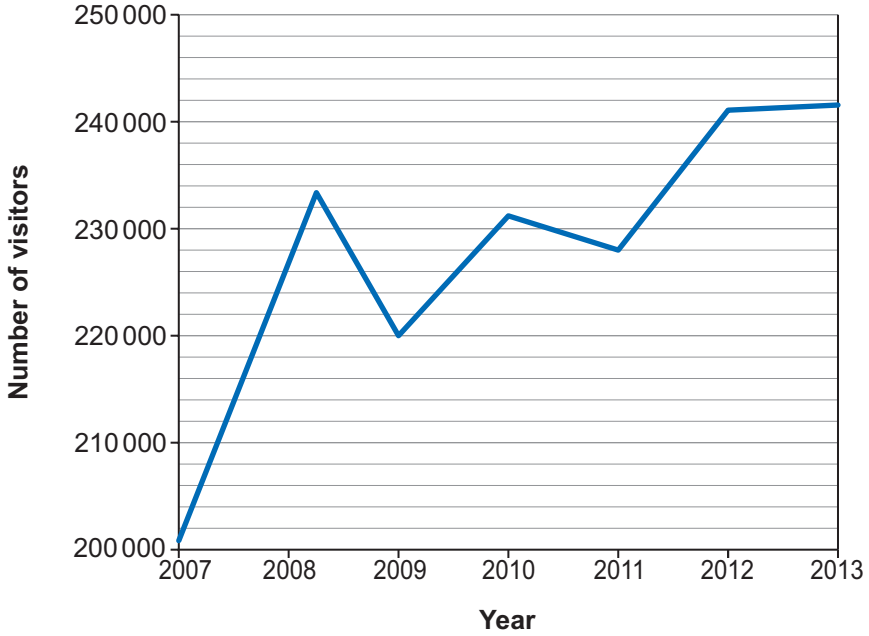

Examiner only

(i)

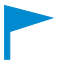

Use the key on page 28 to identify the following OS map symbol in grid square 0251. [1]

.....

(ii) Use the OS map extract **only** to describe the site of the Royal Welsh Showground. [2]

.....

.....

.....

.....

(iii) Describe the trend in the number of visitors to the Royal Welsh Show. [3]

.....

.....

.....

.....

.....

.....

Examiner only

(b)

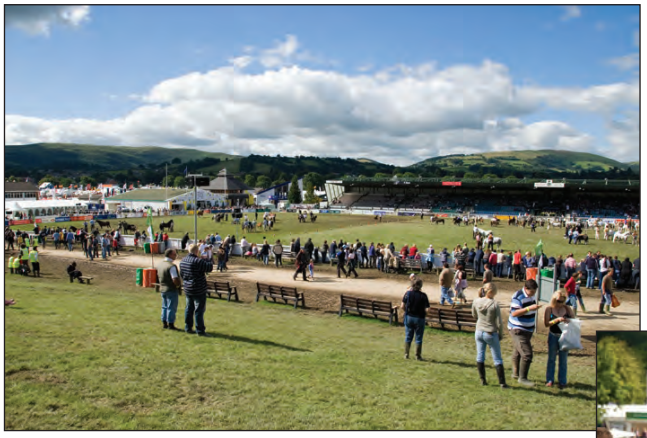

The Royal Welsh Show promotes farming, forestry, conservation and rural industries. Study the information and the photographs below.

The Royal Welsh Show

The Royal Welsh Show has played a role in the development of farming and the rural (countryside) economy in Wales since 1904.

It aims to:

- promote farming, forestry and other rural industries
- promote conservation
- advance science and research

The Grand Parade in the main ring

Some of the companies who exhibited at last year's show

AB Tools
Abbey Machines
Cowpots (dairy ice cream)
Snowdonia Cheese
Cywain Fisheries
Aeolus Power

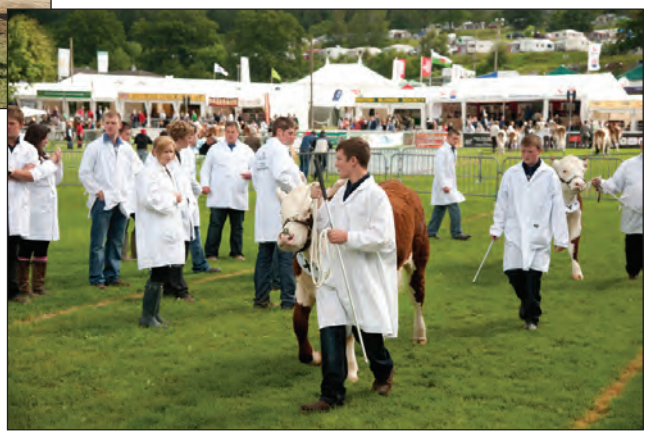

Young Handlers Competition

Suggest how the Royal Welsh Show benefits the rural economy of Wales. [4]

.....

.....

.....

.....

.....

.....

.....

.....

Examiner only

(c) (i) Wales uses both non-renewable and renewable sources of energy to supply its current energy needs.

Put the following types of energy in the correct columns below. [4]

biomass *coal* *wind* *tidal* *solar*

nuclear *natural gas* *waste*

Non-renewable	**Renewable**

Examiner only

(ii) Explain why Wales is well-suited to produce energy from renewable sources. Use a named place or places to help your answer. [6 + 4]

Marks for spelling, punctuation and the accurate use of grammar are allocated to this question.

6	4

.....

.....

.....

.....

.....

.....

.....

.....

.....

.....

.....

.....

.....

.....

.....

End of Theme 12 question

END OF PAPER

Examiner only

For continuation only.

Examiner only

BLANK PAGE

OS Landranger® (1:50 000 scale)
Map symbols

ROADS AND PATHS

Not necessarily rights of way

Junction number
Service area
Elevated
M1
Motorway (dual carriageway)
Motorway under construction
Unfenced
Footbridge
A 470
Dual carriageway
Primary Route
A 493
Main road
Primary Route / Main road under construction
B 4518
Secondary road
A 855
Bridge
B 885
Narrow road with passing places
Road generally more than 4m wide
Road generally less than 4m wide
Path / Other road, drive or track
Gradient: 20% (1 in 5) and steeper, 14% (1 in 7) to 20% (1 in 5)
Gates / Road Tunnel
Ferry P
Ferry V
Ferry (passenger) / Ferry (vehicle)

RAILWAYS

Track multiple or single
Track under construction
Siding
Tunnel
Light rapid transit system, narrow gauge or tramway
Bridges / Footbridge
Level crossing
LC
Viaduct
a
Station, (a) principal
Light rapid transit system station

PUBLIC RIGHTS OF WAY

Footpath
Bridleway
Road used as a public path
Byway open to all traffic

The symbols show the defined route so far as the scale of mapping will allow. Rights of way are not shown on maps of Scotland.

The representation on this map of any other road, track or path is no evidence of the existence of a right of way

Danger Area — Firing and Test Ranges in the area. Danger! Observe warning notices.

OTHER PUBLIC ACCESS

Other route with public access (not normally shown in urban areas). Alignments are based on the best information available. These routes are not shown on maps of Scotland.
National Trail, European Long Distance Route, Long Distance Route, selected Recreational Routes
National/Regional Cycle Network
Surfaced cycle route
National/Regional Cycle Network number

WATER FEATURES

Marsh or salting
Towpath
Lock
Slopes
Cliff
Shingle
Aqueduct
Canal
Ford
Beacon
Flat rock
Lighthouse (in use)
Lighthouse (disused)
Weir
Normal tidal limit
Sand Dunes
Low water mark
Lake
Footbridge
Bridge
Mud
High water mark
Canal (dry)

HEIGHTS

1 metre = 3·2808 feet

Contours are at 10 metres vertical interval
·144 — Heights are to the nearest metre above mean sea level

Heights shown close to a triangulation pillar refer to the ground at the base of the pillar and not necessarily to the summit.

ROCK FEATURES

Outcrop
Cliff
Scree

LAND FEATURES

Electricity transmission line (pylons shown at standard spacing)
Pipe line (arrow indicates direction of flow)
ruin
Buildings
Public building (selected)
Bus or coach station
Place of worship: with tower; with spire, minaret or dome; without such additions
Chimney or tower
Glass structure
Heliport
Triangulation pillar
Mast
Wind pump / wind generator
Windmill with or without sails
Graticule intersection at 5' intervals
Cutting / embankment
Quarry
Spoil heap, refuse tip or dump
Coniferous wood
Non-coniferous wood
Mixed wood
Orchard / Park or ornamental ground
Forestry Commission access land
National Trust-always open
National Trust-limited access, observe local signs
National Trust for Scotland

BOUNDARIES

National
District
County, Unitary Authority, Metropolitan District or London Borough
National Park

ANTIQUITIES

Site of monument
Stone monument
Battlefield (with date)
Visible earthwork
VILLA Roman
Castle Non-Roman

TOURIST INFORMATION

Camp site
Caravan site
Garden
Golf course or links
Information centre, all year / seasonal
Nature reserve
Parking, Park and ride, all year / seasonal
Picnic site
Selected places of tourist interest
Telephone, public / motoring organisation
Viewpoint
Visitor centre
Walks / Trails
Youth hostel

ABBREVIATIONS

CG	Coastguard	P	Post office
CH	Clubhouse	PC	Public convenience (in rural areas)
MP	Milepost	PH	Public house
MS	Milestone	TH	Town Hall, Guildhall or equivalent