Surname	Centre Number	Candidate Number
Other Names		0

WJEC CBAC

GCSE

4241/02

GEOGRAPHY

SPECIFICATION B
HIGHER TIER
UNIT 1

P.M. TUESDAY, 4 June 2013

1 hour

For examiner's use only		
Question 1	/30	/3
Question 2	/30	/3
Total Marks	/60	/6

4241 020001

INSTRUCTIONS TO CANDIDATES

Use black ink or black ball-point pen. Do not use gel pen or correction fluid.

Write your name, centre number and candidate number in the spaces at the top of this page.

Answer **both** questions. At the end of each question there is a choice of case studies.

Write your answers in the spaces provided in this booklet.

If you run out of space, use the continuation pages at the back of the booklet, taking care to number the question(s) correctly.

INFORMATION FOR CANDIDATES

The number of marks is given in brackets [ ] at the end of each question or part-question.

You are reminded that assessment will take into account the quality of written communication used in the case study question of each theme.

In addition, your ability to spell, punctuate and use grammar accurately will be assessed in your answers to questions 1*(e)* and 2*(d)*.

J U N 1 3 4 2 4 1 0 2 0 1

© WJEC CBAC Ltd.

Examiner only

Theme 1: Challenges of Living in a Built Environment

Answer **all** *parts of (a) to (d). There is a choice of questions in (e).*

1.

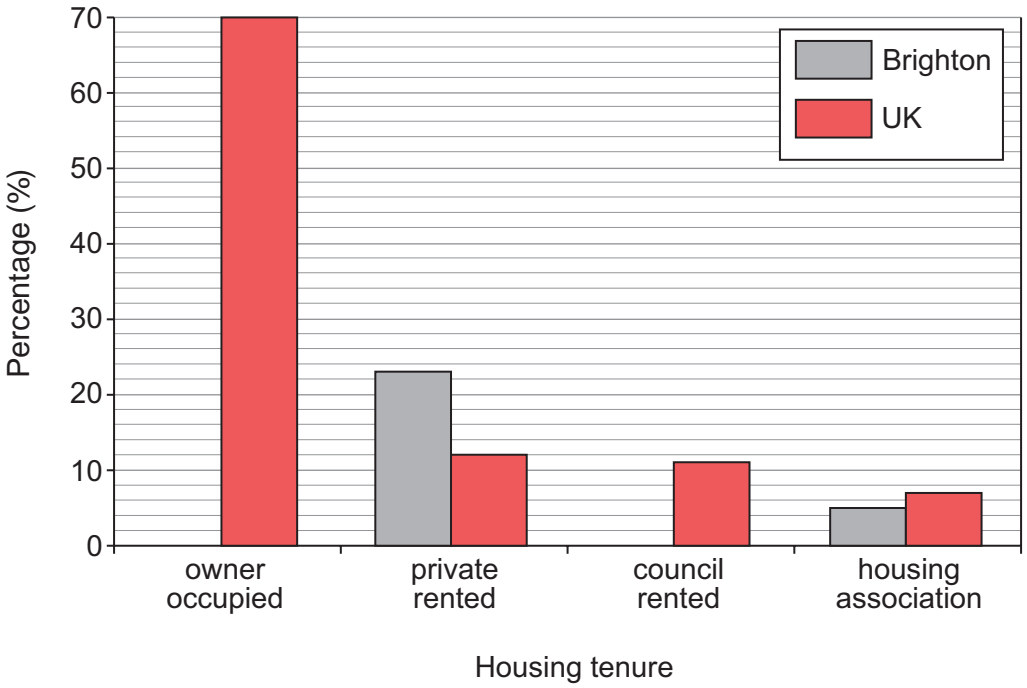

(a) Brighton is a city on the south coast of England. It has about 220 000 households. The tenure of these households, compared to UK averages, is shown on the graph below.

Source: Brighton & Hove District Council 'Joint Strategic Needs Assessment Summary', 2010. Taken from its 2007 'Housing Condition' survey

(i) What is meant by housing tenure? [1]

.....

.....

.....

(ii) Complete the graph to show the following information. [2]

Housing tenure in Brighton	%
Owner occupied	62
Council rented	10

© WJEC CBAC Ltd.

Examiner only

(iii) Compare the housing tenure in Brighton to the average figures for the UK. [3]

.....

.....

.....

.....

.....

.....

.....

.....

(iv) Suggest **one** reason for any difference in housing tenure between Brighton and the UK as a whole. [1]

.....

.....

.....

4241 020003

© WJEC CBAC Ltd.

Examiner only

(b)

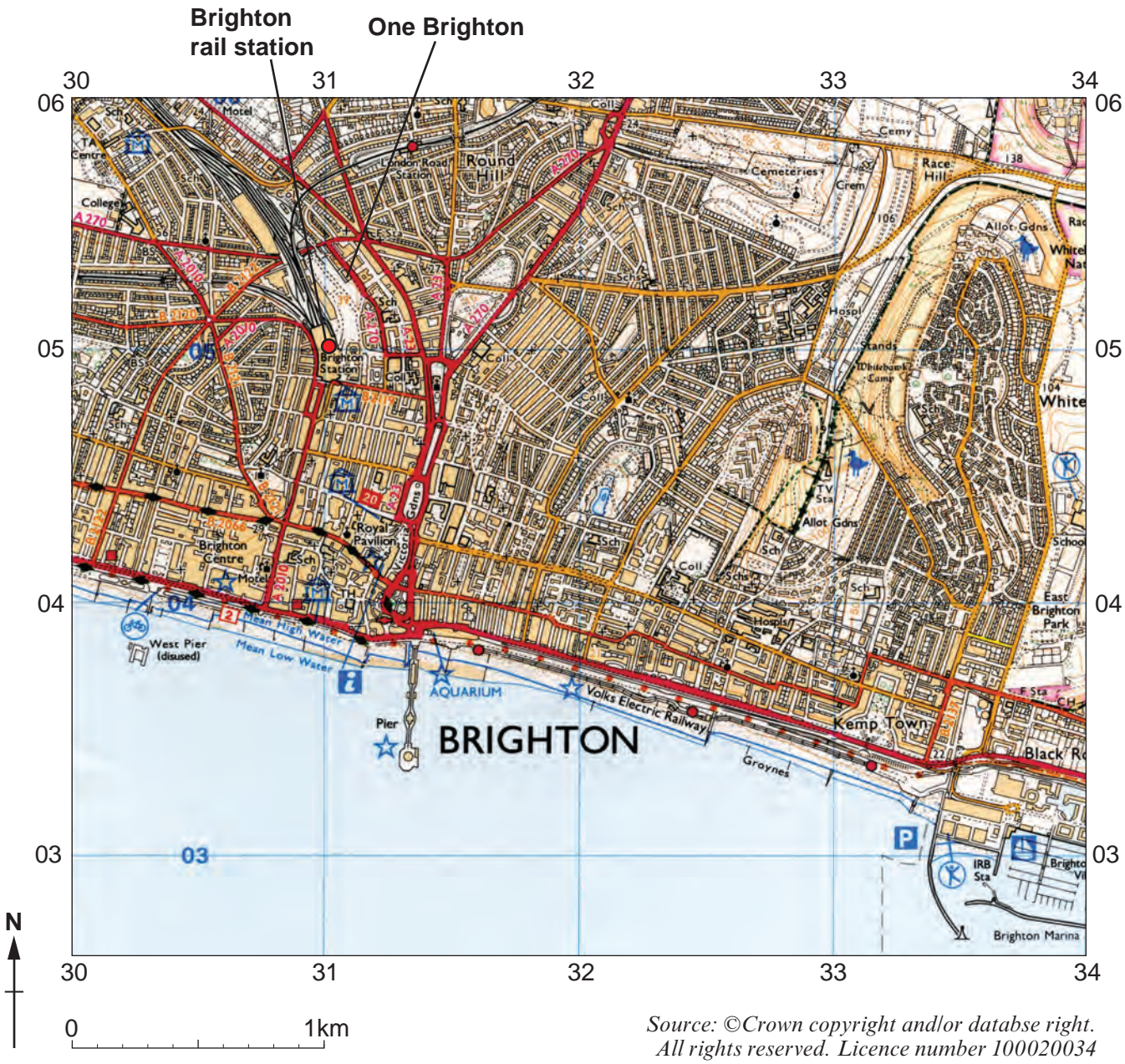

One Brighton is a new housing development. It is shown on the OS map extract below. A full key appears at the back of the booklet (on page 20).

Source: ©Crown copyright and/or databse right. All rights reserved. Licence number 100020034

(i) Give the six figure grid reference for One Brighton. [1]

.....

© WJEC CBAC Ltd.

Examiner only

(ii) Residents of One Brighton are encouraged to use sustainable transport. Use map evidence to explain **one** way they could achieve this. [2]

.....

.....

.....

.....

.....

(iii) Many residents of One Brighton rent their home from a housing association. Explain **two** advantages of renting your home. [4]

.....

.....

.....

.....

.....

.....

.....

.....

.....

.....

4241 020005

© WJEC CBAC Ltd.

Examiner only

(c)

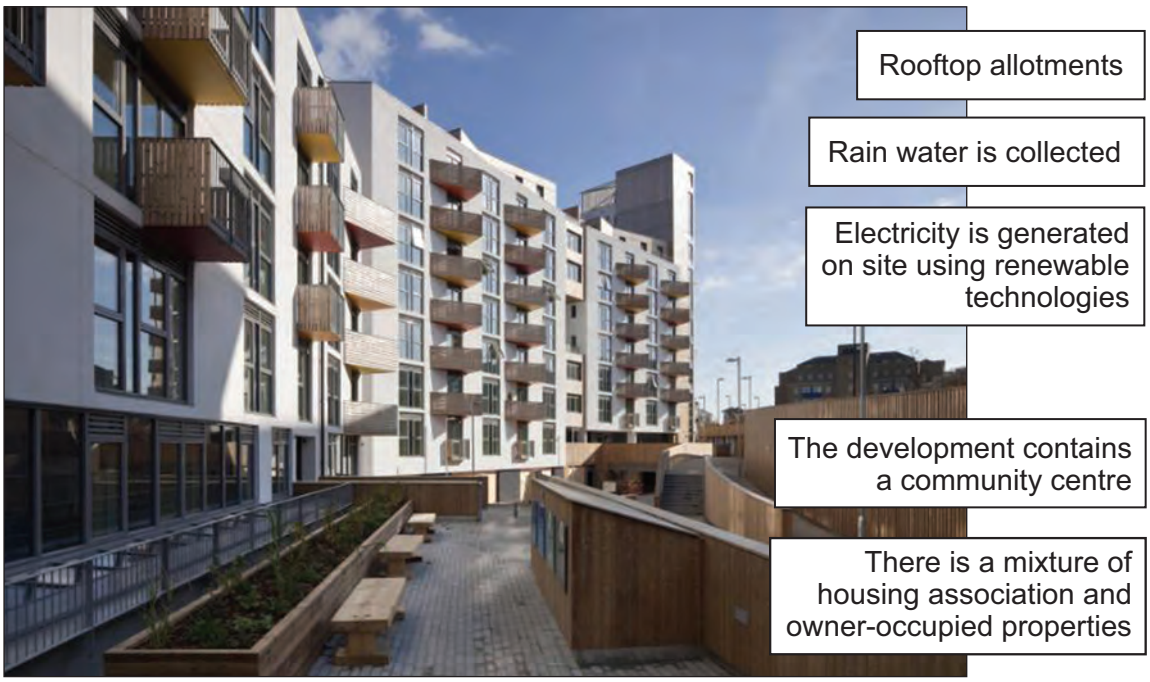

One Brighton has been designed to be a sustainable housing community. Study the photograph and its features below.

Suggest how **one** of these features helps to make One Brighton a sustainable housing community. [3]

.....

.....

.....

.....

.....

.....

.....

.....

.....

© WJEC CBAC Ltd.

Examiner only

(d) One Brighton is built on the site of an old railway yard. Explain why many local authorities prefer to give planning permission to housing developments on Brownfield sites rather than Greenfield sites. [5]

.....

.....

.....

.....

.....

.....

.....

.....

.....

.....

.....

.....

.....

.....

.....

4241 020007

© WJEC CBAC Ltd.

Examiner only

(e) **Case studies**

Answer only **one** *of the questions, either (i) or (ii).*

You will be assessed on your spelling, punctuation and accurate use of grammar in this question.

Either, **Tick (✓) your choice**

(i) For an area of a town or city that has changed recently:

- Name the area and the town/city;
- Describe how the area has changed;
- Explain why different groups of people have a range of views on the changes.

Or,

(ii) For a rural area where the environment is under pressure from visitors:

- Name the area;
- Describe ways the environment is managed to reduce the pressure caused by visitors.
- Explain why this management is needed.

[8+3]

8 3

© WJEC CBAC Ltd.

Examiner only

End of Theme 1

© WJEC CBAC Ltd.

Examiner only

Theme 2: People and the Natural World Interactions

Answer **all** *parts of (a) to (c). There is a choice of question in (d).*

2.

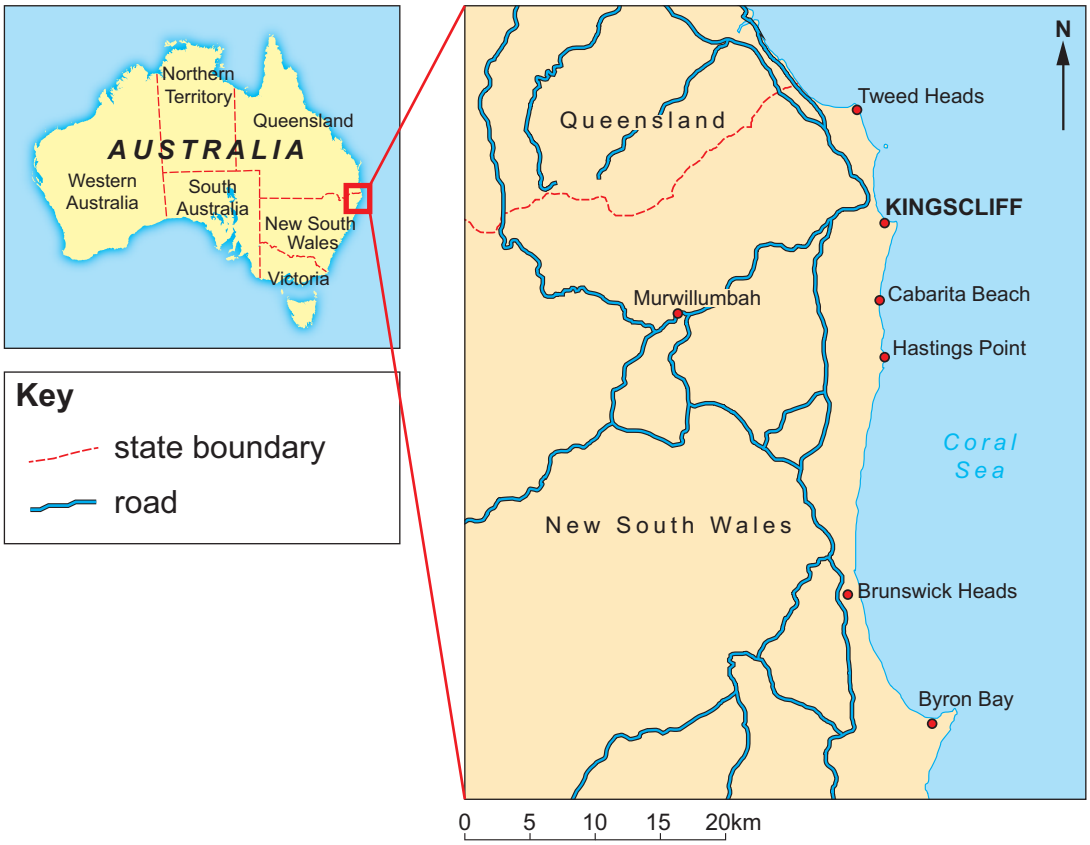

(a) Study the maps below.

Source: Google maps

(i) Describe the location of Kingscliff. [3]

.....

.....

.....

.....

.....

.....

.....

© WJEC CBAC Ltd.

Examiner only

(ii)

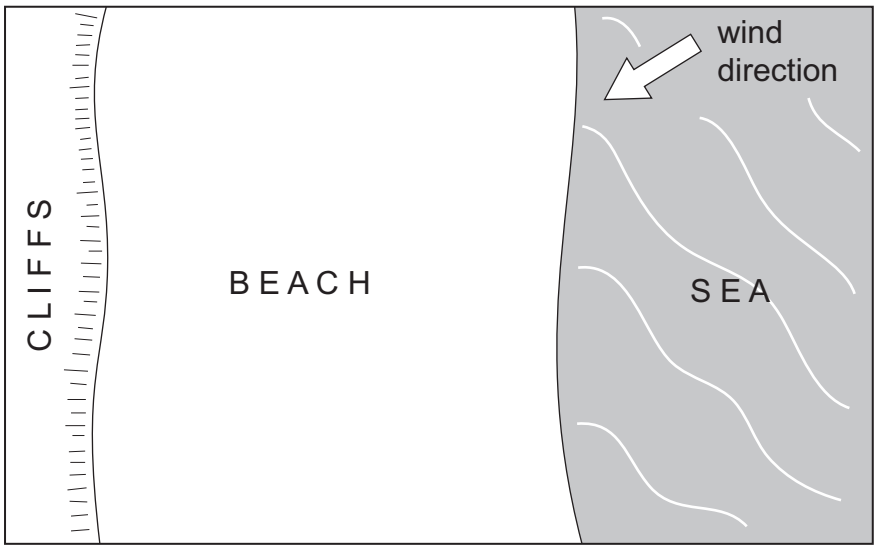

Longshore drift operates on the coast at Kingscliff. Complete and label the diagram to show how longshore drift moves material along the beach. [4]

© WJEC CBAC Ltd.

Examiner only

(b) The coastal settlement of Kingscliff is very popular with tourists. Read the information below.

> The Kingscliff coastline is made up of a series of golden beaches and sand dunes where tourists can relax with a picnic or barbecue. The more adventurous can swim, fish or take part in water sports. This area also has world-class surfing waves.

Source: www.visitnsw.com

(i) Give **two** possible impacts, on the beach and sand dunes, of the tourist activities shown in the information above. [2]

.....

.....

.....

.....

(ii) Suggest **one or more** strategies that could be used to manage tourist activities in a sustainable way. [4]

.....

.....

.....

.....

.....

.....

.....

.....

.....

.....

.....

.....

© WJEC CBAC Ltd.

BLANK PAGE

PLEASE DO NOT WRITE ON THIS PAGE

© WJEC CBAC Ltd.

Examiner only

(c)

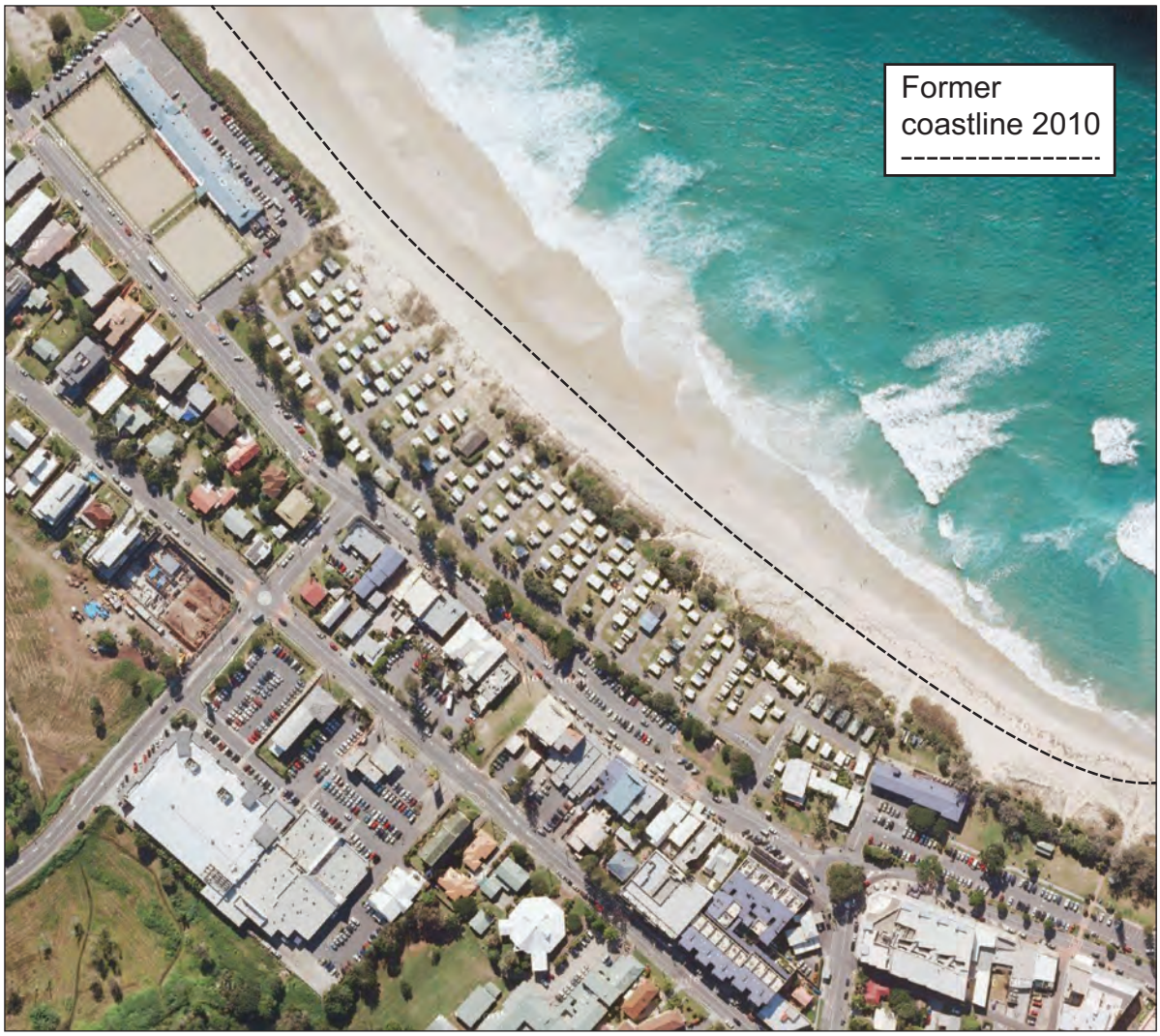

Study the photograph below. It was taken in 2011. It shows an area of Kingscliff that has been affected by erosion.

0 50 100m

Source: Google maps

(i) Kingscliff's coastline suffers from coastal erosion. What is erosion? [1]

.....

.....

.....

© WJEC CBAC Ltd.

Examiner only

(ii) Use the photograph to measure how far the coastline has retreated between 2010 and 2011. Circle the correct answer. [1]

10 metres 30 metres 70 metres

(iii) Beach nourishment involves adding sand to the beach. Explain **one** advantage **or one** disadvantage of beach nourishment as a way to protect the coast from erosion. [2]

.....

.....

.....

.....

.....

(iv) Other than using beach nourishment, explain how **one or more** methods may be used to protect land from coastal erosion. [5]

.....

.....

.....

.....

.....

.....

.....

.....

.....

.....

.....

.....

.....

.....

.....

© WJEC CBAC Ltd.

Examiner only

(d) Case studies

Answer only **one** *of the questions, either (i) or (ii).*

You will be assessed on your spelling, punctuation and accurate use of grammar in this question.

Either, **Tick (✓) your choice**

(i) For a climate you have studied:

- Describe the main features of this climate.
- Explain ways it affects the activities of different groups of people.

☐

Or,

(ii) For an area that has suffered from a river flood:

- Name the area that suffered from a river flood.
- Describe how the flood affected different groups of people.
- Explain the reasons for the flood.

☐ [8+3]

8	3

© WJEC CBAC Ltd.

Examiner only

End of Theme 2

END OF PAPER

© WJEC CBAC Ltd.

Question number	Additional page, if required. Write the question numbers in the left-hand margin.	Examiner only

© WJEC CBAC Ltd.

Question number	Additional page, if required. Write the question numbers in the left-hand margin.	Examiner only

© WJEC CBAC Ltd.

Explorer™ series (1:25 000 scale)

Explorer Map symbols

ROADS AND PATHS — Not necessarily rights of way

- Motorway — Service Area — Junction Number
- A 35 — Dual carriageway
- A 31(T) or A35 — Trunk or Main road
- B 3074 — Secondary road
- Narrow road with passing places
- Road under construction
- Road generally more than 4 m wide
- Road generally less than 4 m wide
- Other road, drive or track, fenced and unfenced
- Gradient: steeper than 20% (1 in 5); 14% (1 in 7) to 20% (1 in 5)
- Ferry — (V) Vehicle; (P) Passenger
- Path

RAILWAYS

- Multiple track / Single track — Standard gauge
- Narrow gauge / Light Rapid Transit System with station
- Road over; road under; level crossing
- Cutting; tunnel; embankment
- Station; open to passengers; siding

PUBLIC RIGHTS OF WAY — Not shown on maps of Scotland

- Footpath
- Bridleway
- Byway open to all traffic
- Road used as a public path

The representation on this map of any other road, track or path is no evidence of the existence of a right of way

OTHER PUBLIC ACCESS

- Other routes with public access

The exact nature of the rights on these routes and the existence of any restrictions may be checked with the local highway authority. Alignments are based on the best information available.

- National Trail / Long Distance Route; Recreational route
- Permitted footpath / Permitted bridleway — See note below

Footpaths and bridleways along which landowners have permitted public use but which are not rights of way. The agreement may be withdrawn.

- Off road cycle routes

BOUNDARIES

- National
- County
- Constituency (Const), Electoral Region (ER) or Burgh Const
- Civil Parish (CP) or Community (C)
- Unitary Authority (UA), Metropolitan District (Met Dist), London Borough (LB) or District
- National Park

ARCHAEOLOGICAL AND HISTORICAL INFORMATION

- Site of antiquity
- 1066 — Site of battle (with date)
- VILLA — Roman
- Castle — Non-Roman
- Visible earthwork

NB. Due to changes in specification there are differences on some sheets

Ordnance Survey, OS and the OS Symbol are registered trademarks, and Explorer is a trademark of Ordnance Survey, the national mapping agency of Great Britain.

Made, printed and published by Ordnance Survey, Southampton, United Kingdom. **For educational use only.**

September 2004 © Crown copyright 2004. All rights reserved

GENERAL FEATURES

- Gravel pit
- Sand pit
- Other pit or quarry
- Landfill site or slag heap
- Current or former Place of worship — with tower / with spire, minaret, or dome
- Place of worship
- Building; important building
- Glasshouse
- Youth hostel
- Bunkhouse/camping barn/ other hostel (selected areas only)
- Bus or coach station
- Lighthouse; disused lighthouse;
- Beacon
- Triangulation pillar
- Mast
- Windmill; with or without sails
- Wind pump; wind generator
- pylon pole — Electricity transmission line
- Slopes
- BP — Boundary post
- BS — Boundary stone
- CH — Clubhouse
- FB — Footbridge
- MP; MS — Milepost; milestone
- Mon — Monument
- PO — Post office; Pol Sta — Police station (selected areas only)
- Sch — School
- TH — Town Hall
- NTL — Normal tidal limit
- Well; spring

HEIGHTS AND NATURAL FEATURES

- 52 — Ground survey height
- Air survey height

Surface heights are to the nearest metre above mean sea level. Heights shown close to a triangulation pillar refer to the ground level height at the pillar and not necessarily at the summit

- Vertical face/cliff
- Loose rock
- Boulders
- Outcrop
- Scree
- Water
- Mud
- Sand; sand and shingle

VEGETATION

Vegetation limits are defined by positioning of symbols

- Coniferous trees
- Non-coniferous trees
- Coppice
- Orchard
- Scrub
- Bracken, heath or rough grassland
- Marsh, reeds or saltings.

ACCESS LAND

- Access land boundary and tint
- Access land in wooded area
- Access information point
- DANGER AREA — Firing and test ranges in the area. Danger! Observe warning notices
- MANAGED ACCESS — Access permitted within managed controls, for example, local byelaws

Portrayal of access land on this map is intended as a guide to land which is normally available for access on foot, for example access land created under the Countryside and Rights of Way Act 2000, and land managed by the National Trust, Forestry Commission and Woodland Trust. Access for other activities may also exist. Some restrictions will apply; some land will be excluded from open access rights. The depiction of rights of access does not imply or express any warranty as to its accuracy or completeness. Observe local signs and follow the Countryside Code.

TOURIST AND LEISURE INFORMATION

- Building of historic interest
- Cadw (Welsh heritage)
- Camp site
- Caravan site
- Camping and caravan site
- Castle / fort
- Cathedral / Abbey
- Country park
- Cycle trail
- English Heritage property
- Fishing
- Forestry Commission visitor centre
- Garden / arboretum
- Golf course or links
- Information centre
- Information centre, seasonal
- Horse riding
- Museum
- Nature reserve
- National Trust property
- Other tourist feature
- Parking
- P&R — Park and ride, all year / seasonal
- Picnic site
- Preserved railway
- PC — Public Convenience
- Public house/s
- Recreation / leisure / sports centre
- Slipway
- Telephone (public / motoring organisation / emergency)
- Theme / pleasure park
- Viewpoint
- Visitor centre
- National Park Information Point
- Walks / trails
- Water activites

© WJEC CBAC Ltd.