Surname	Centre Number	Candidate Number
Other Names		0

GCSE

4232/02

GEOGRAPHY

(Specification A)
HIGHER TIER
UNIT 2: Options Geography

A.M. WEDNESDAY, 12 June 2013

1 hour 15 minutes

Suitable for Modified Language Candidates

	For Examiner's Use Only		
Section A	Theme 7	/20	/4
	Theme 8	/20	/4
	Theme 9	/20	/4
Section B	Theme 10	/20	/4
	Theme 11	/20	/4
	Theme 12	/20	/4
	TOTAL	/60	/12

4232 020001

INSTRUCTIONS TO CANDIDATES

Use black ink or black ball-point pen.

Write your name, centre number and candidate number in the spaces at the top of this page.

Answer **one** question from Section A, **one** from Section B and **one other**.

Answer **no more** than **three** questions.

Write your answers in the spaces provided in this booklet. Where the space is not sufficient for your answer, continue the answer at the back of the book, taking care to number the continuation correctly.

INFORMATION FOR CANDIDATES

The number of marks is given in brackets at the end of each question or part-question.

You are reminded that assessment will take into account the quality of written communication used in your answers that involve extended writing.

In addition, your ability to spell, punctuate and use grammar accurately will be assessed in your answer to the last sub-question of each theme.

© WJEC CBAC Ltd.

Examiner only

SECTION A - PHYSICAL OPTIONS

Answer at least **one** *question from this section, but no more than* **two**.

Theme 7 – Our Changing Coastline

1. *(a)* Look at the information in the table below.

Wind speed (knots)	Wave height (metres)
30	2.1
40	4.0
50	5.6

(i) Use the information to describe the relationship between wind speed and wave height. [2]

.....

.....

.....

.....

Examiner only

(ii)

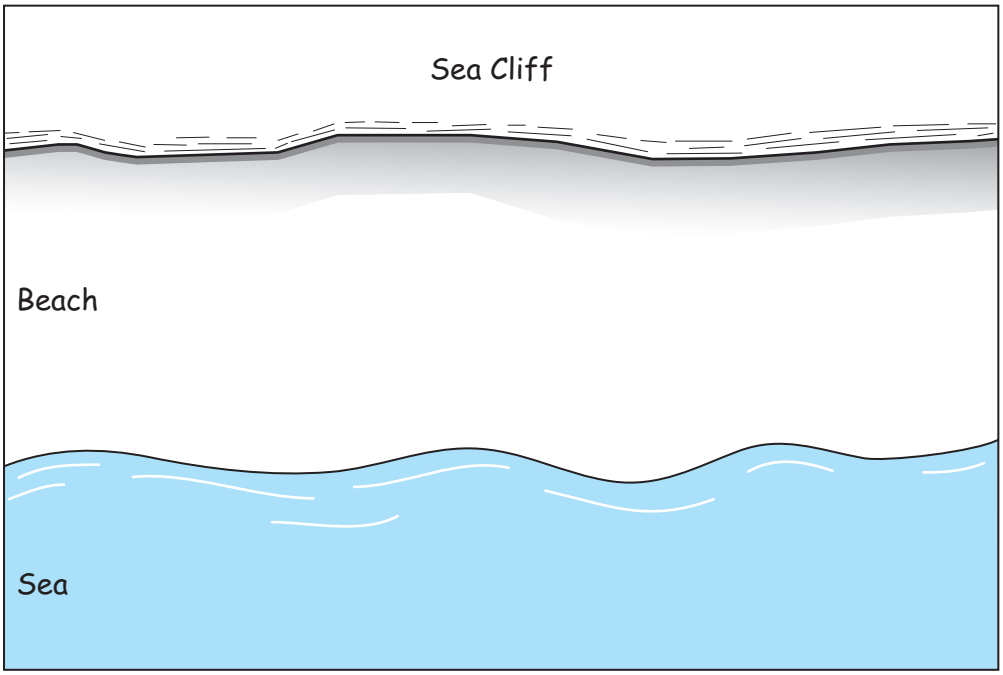

Annotate the diagram below to explain how waves transport material **along** a beach. [4]

4232 020003

Examiner only

(b)

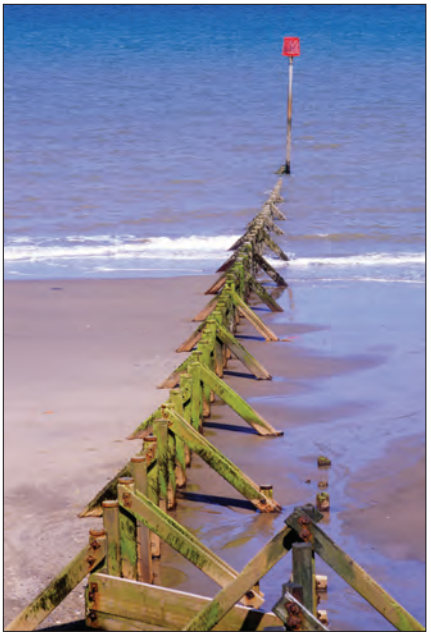

Look at the photograph below of groynes on the beach at Tywyn in North Wales.

How can hard engineering strategies, like the use of groynes, help protect the coastline from erosion by the waves? [6]

.....

.....

.....

.....

.....

.....

.....

.....

.....

.....

.....

.....

.....

.....

.....

Examiner only

(c) Evidence shows that coastal environments may need to be managed differently in the future.
What do you think is the most sustainable way to manage coastlines as sea levels rise? Explain your reasons for recommending this strategy. [8+4]

Marks for spelling, punctuation and the accurate use of grammar are allocated to this question.

8	4

4232 020005

Examiner only

Theme 8 – Weather and Climate

2.

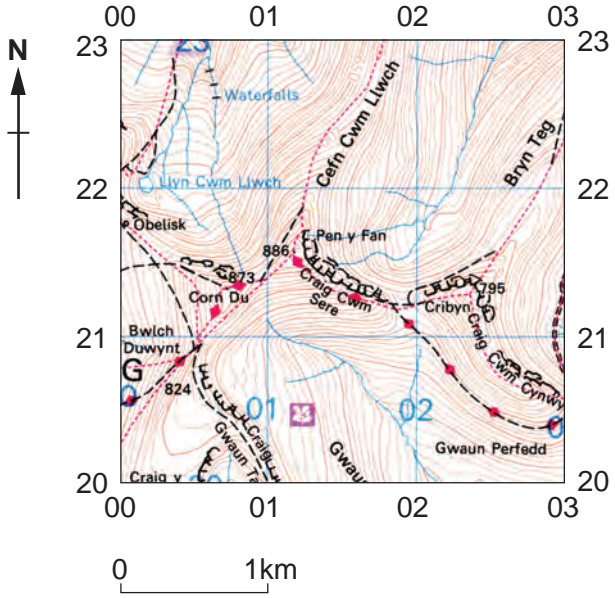

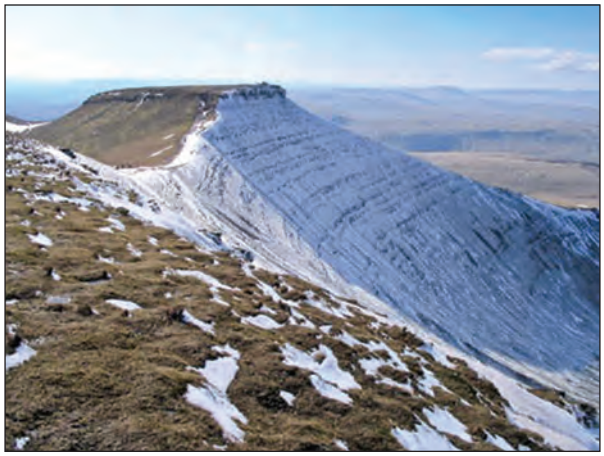

(a) Study the map and photograph below of Pen y Fan, the highest mountain in the Brecon Beacons (a full key is given on page 28).

(i) Describe the relief of the area shown by the map. [2]

.....

.....

.....

.....

Examiner only

(ii)

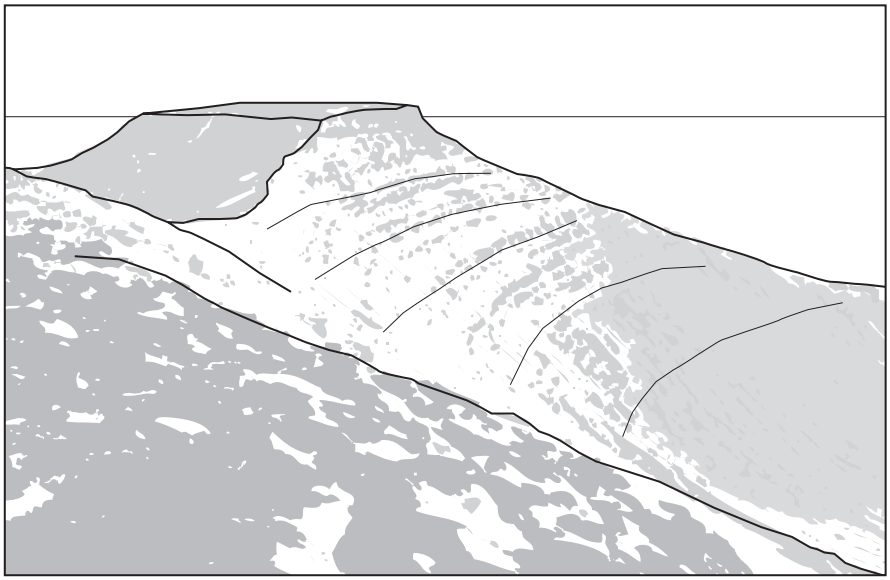

The photograph shows the summit at 11am one morning in December.

Annotate the sketch below to explain why one side of the mountain is covered in frost. [4]

4232 020007

Examiner only

(b)

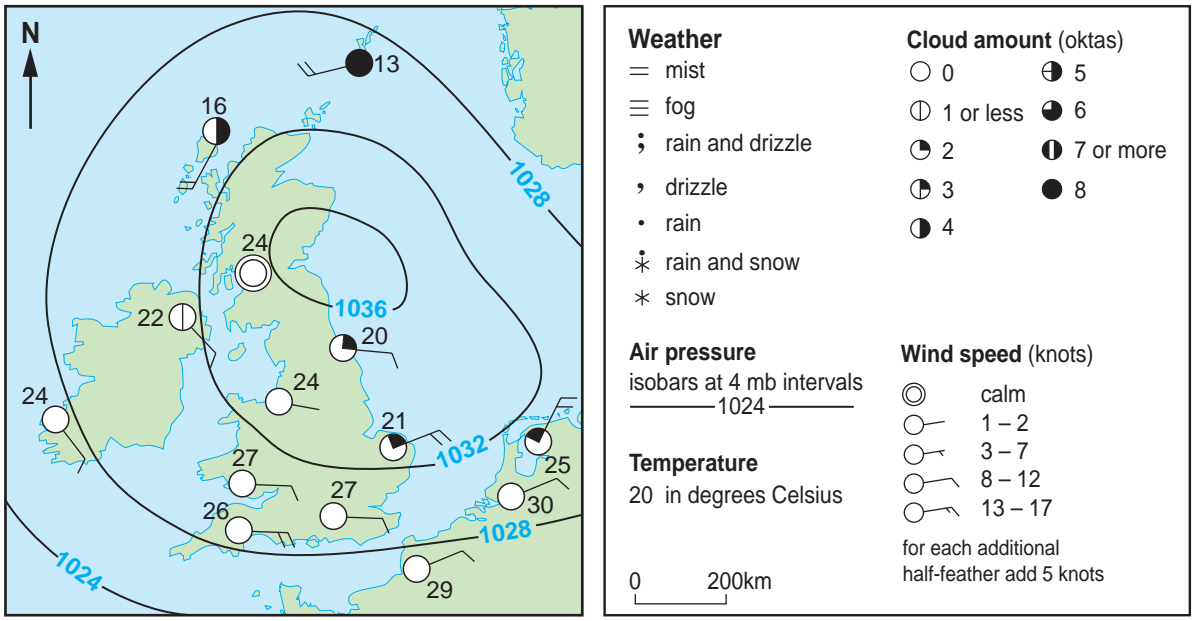

Look at the weather map which shows a high pressure system over the UK.

Use the map **and your own knowledge** to describe the weather associated with a summer anticyclone. [6]

.....

.....

.....

.....

.....

.....

.....

.....

.....

.....

.....

Examiner only

(c) Weather hazards may not always have the same impact.

Explain how different strategies can be used to reduce the impact of these hazards in different parts of the world.
Use examples to help your answer. [8+4]

8	4

Marks for spelling, punctuation and the accurate use of grammar are allocated to this question.

4232 020009

Examiner only

Theme 9 – Living Things

3.

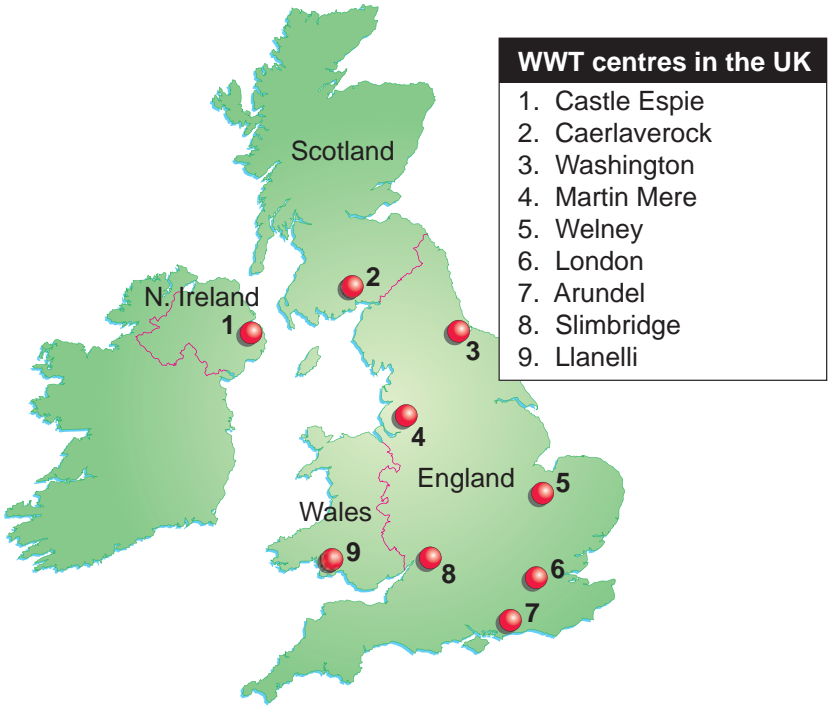

(a) The Wildfowl and Wetland Trust (WWT) conserves wetland ecosystems in the UK. Study the information about Wildfowl and Wetland Trust centres in the UK.

(i) Describe the distribution of Wildfowl and Wetland Trust centres in the UK. [2]

.....

.....

.....

.....

Examiner only

(ii)

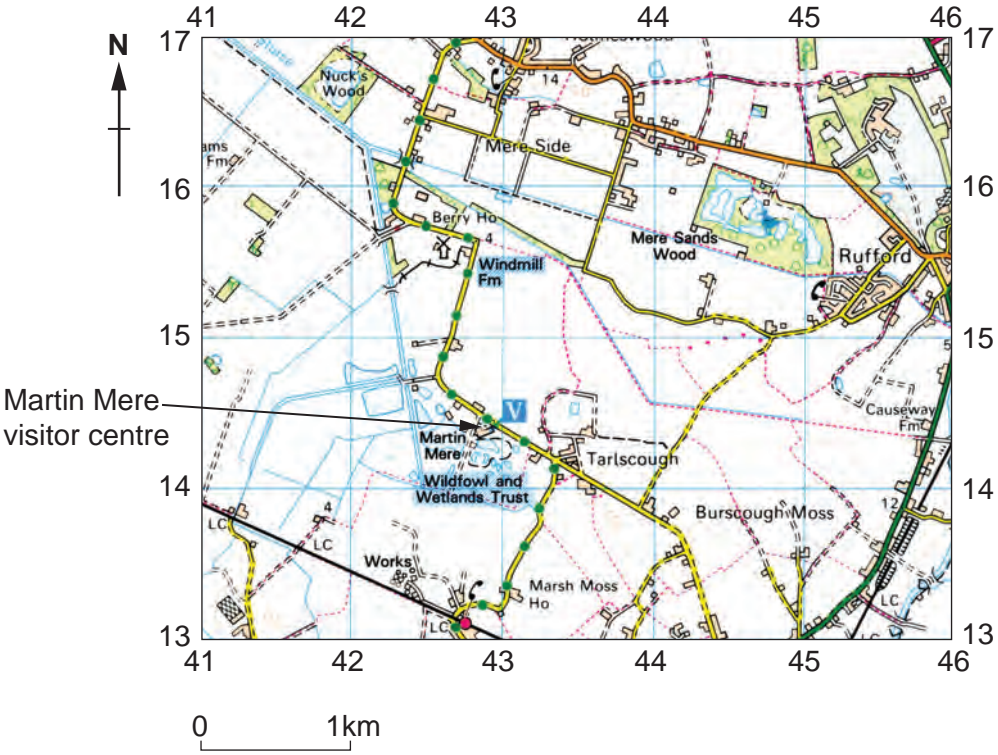

Martin Mere is one of the Wildfowl and Wetland Trust centres in the UK.

Annotate the OS map below to explain why this location has become a Wildfowl and Wetland Trust centre (a full key is given on page 28). [4]

4232 020011

Examiner only

(b) Describe how people can manage ecosystems sustainably. [6]

.....

.....

.....

.....

.....

.....

.....

.....

.....

.....

.....

.....

.....

.....

.....

Examiner only

(c) Explain the consequences of unsustainable use of an ecosystem on local people and the local environment.
Use examples to help your answer. [8+4]

Marks for spelling, punctuation and the accurate use of grammar are allocated to this question.

8	4

4232 020013

Examiner only

SECTION B - HUMAN OPTIONS

Answer at least **one** *question from this section, but no more than* **two**.

Theme 10 – Tourism

4.

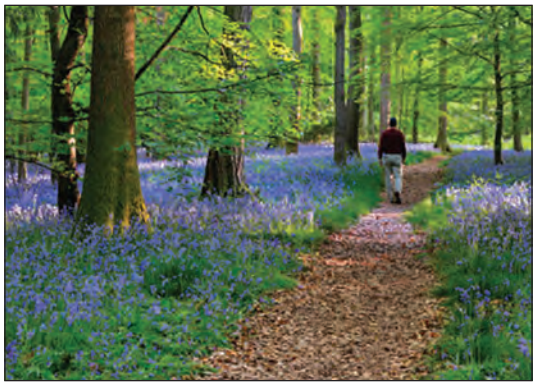

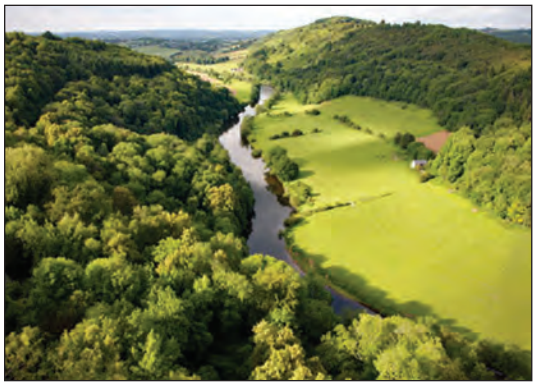

(a) Study the information below. It refers to a popular tourist destination called the Forest of Dean. This is located on the border between Wales and England.

Table of most popular visitor activities in the Forest of Dean

Type of activity	% of people doing the activity
Walking	25
Sightseeing/Visitor attractions	22
Pub/Café/Restaurant	16
Picnic	15
Observe wildlife	8
Cycling	10
Canoeing and Caving	4

(i)

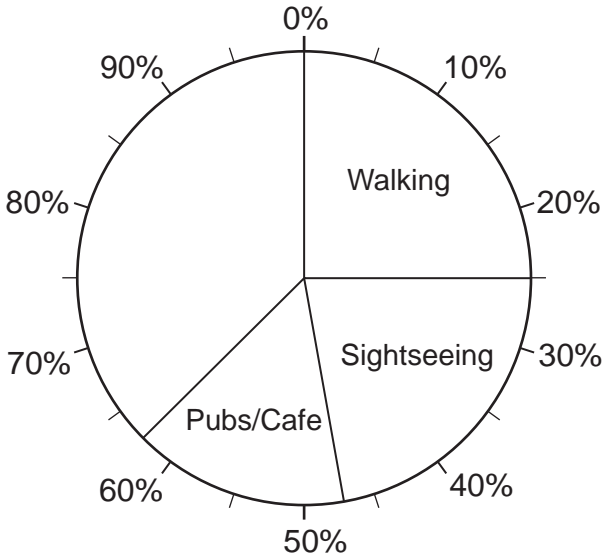

Complete the pie chart to show the most popular tourist activities. [2]

Examiner only

(ii) Use the information to explain how **two** physical factors attract tourists to the Forest of Dean. [4]

.....

.....

.....

.....

.....

.....

.....

.....

(b) Describe how tourism can be developed in a sustainable way. [6]

.....

.....

.....

.....

.....

.....

.....

.....

.....

.....

.....

.....

.....

.....

.....

Examiner only

8	4

(c) Explain how tourism can bring **disadvantages** for people and the environment. Use a located example to help your answer. [8+4]

Marks for spelling, punctuation and the accurate use of grammar are allocated to this question.

Examiner only

Theme 11 – Retail and Urban Change

5. *(a)* Look at the information below. It shows how the number of pedestrians has changed in the CBD area of UK cities between 2009 and 2011 in different months of the year.

Month of the Year	Change in number of pedestrians using CBD area of UK cities
January	–7.5%
February	–5.5%
March	–3.0%
April	+0.8%
May	–3.2%
June	+0.4%
July	–1.9%
August	–3.9%

(i)

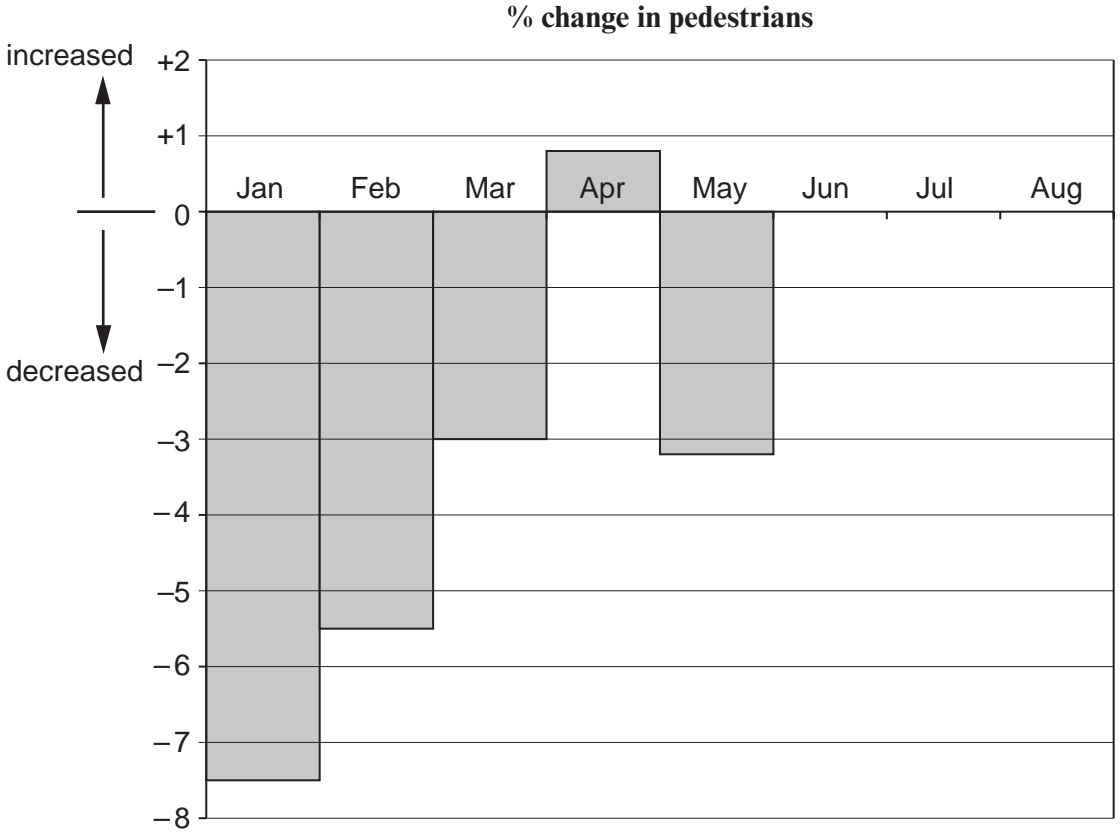

Complete the graph below to show the % change in pedestrians within the CBD of UK cities. [2]

Examiner only

(ii)

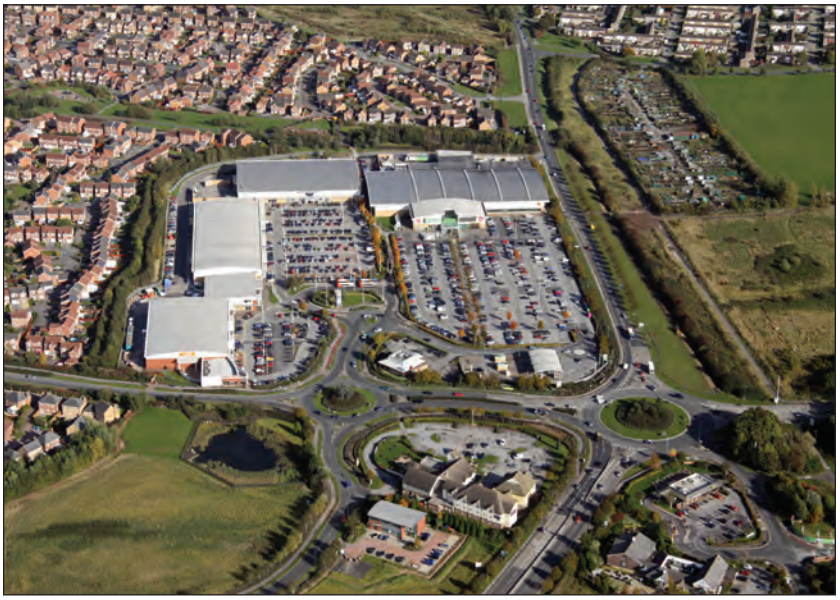

Many people now prefer to visit out-of-town shopping centres.
Use evidence from the photograph below. Give **two** factors to explain why people prefer these locations to city centres. [4]

.....

.....

.....

.....

.....

.....

.....

.....

Examiner only

(b)

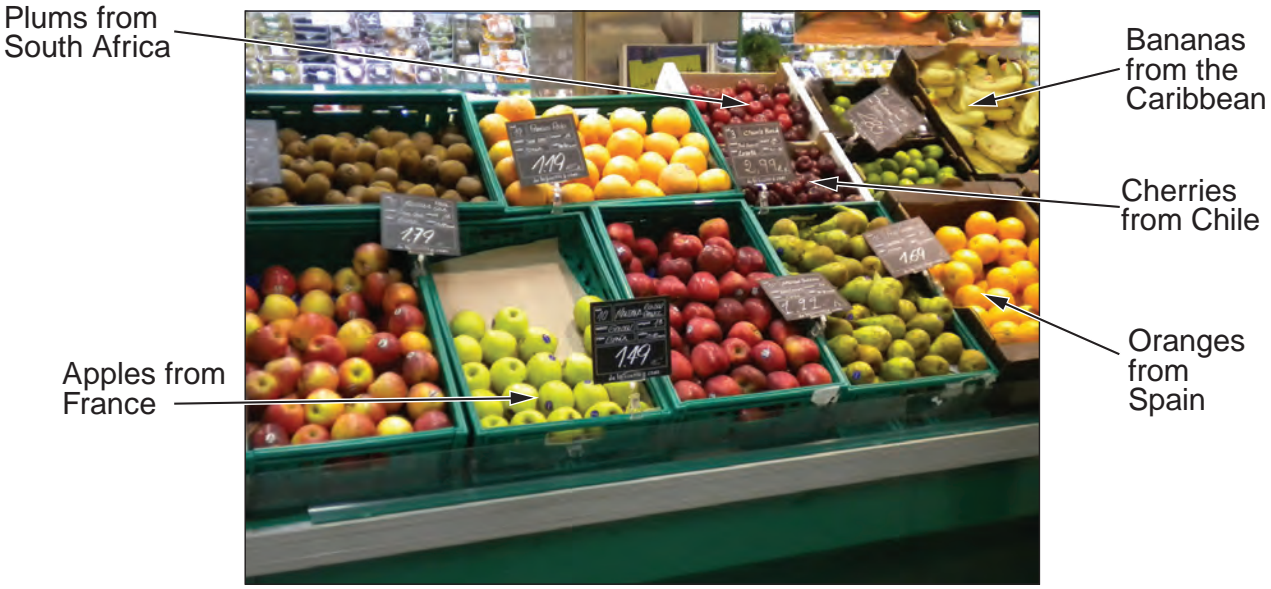

Study the photograph below.

Describe how changes in customer choice are having an impact on the global environment. [6]

.....

.....

.....

.....

.....

.....

.....

.....

.....

.....

.....

.....

.....

.....

.....

Examiner only

(c) Explain the advantages and disadvantages linked to the regeneration of one European city centre.
Use an example of a named place to help your answer. [8+4]

Marks for spelling, punctuation and the accurate use of grammar are allocated to this question.

8	4

BLANK PAGE

Examiner only

Theme 12 – Economic Change and Wales

6.

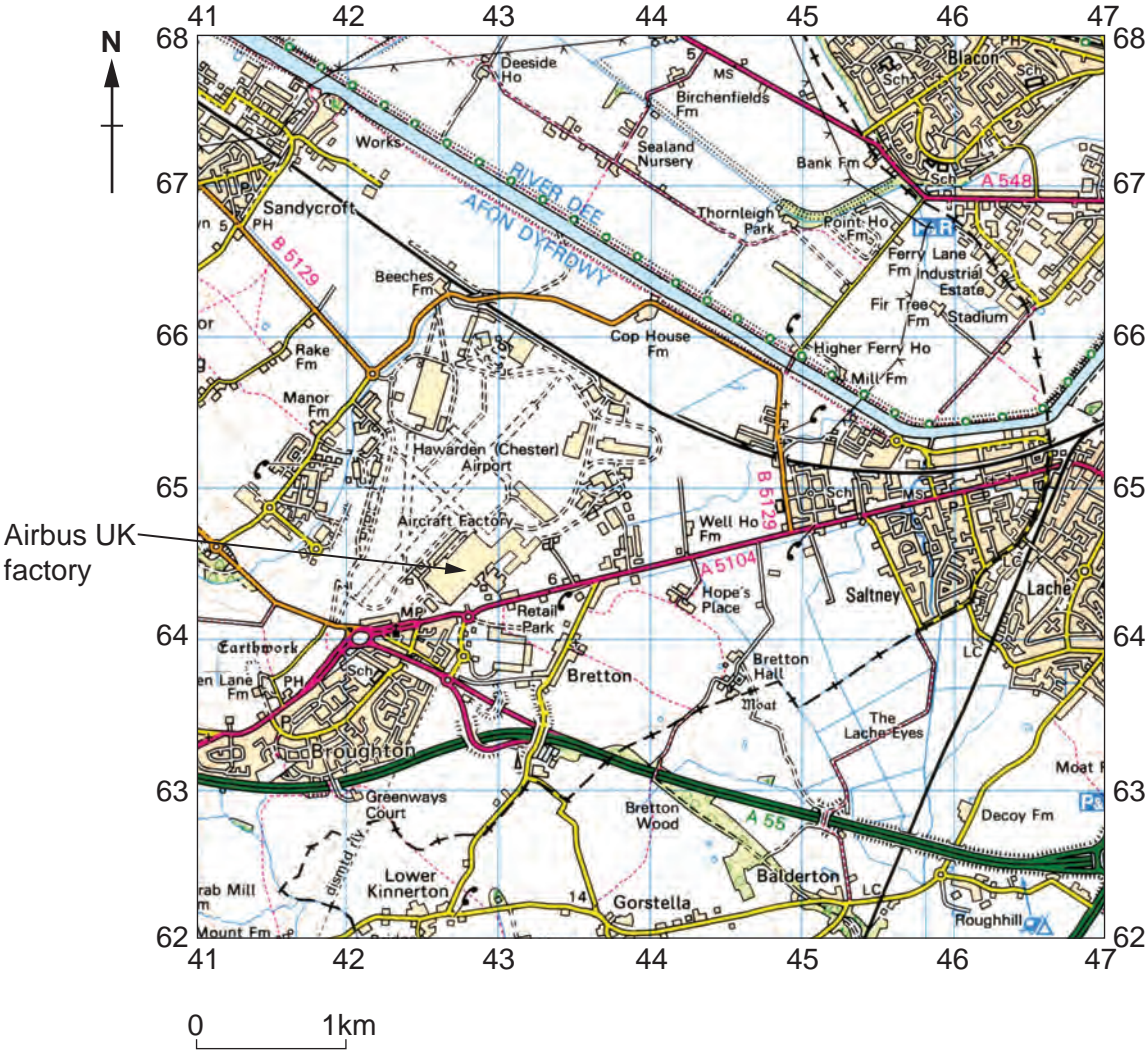

(a) Study the information below about the Airbus UK factory in Broughton, North Wales (a full key is given on page 28).

(i) Use map evidence to describe the location of the Airbus UK factory. [2]

.....

.....

.....

.....

Examiner only

(ii) Use map evidence only. Give **two** factors which explain why this is a good location for the Airbus UK factory. [4]

.....

.....

.....

.....

.....

.....

.....

.....

Examiner only

(b) Study the information below. The table shows the percentage of workers employed in different industries in Wales in 2011. Figures are provided for two regions and for Wales as a whole.

Region	**Public sector (eg. health and education**	**Agriculture, forestry and fishing**	**Manufacturing**	**Construction**	**Retail and tourism**	**Finance and banking**	**TOTAL**
Mid Wales	32	13	10	11	24	10	100
South East Wales	36	2	12	8	24	18	100
All Wales	34	8	10	8	25	15	100

Use this information **and your own knowledge**. Explain why the percentage of workers employed in different industries is not spread evenly across Wales. [6]

.....

.....

.....

.....

.....

.....

.....

.....

.....

.....

.....

.....

.....

.....

.....

Examiner only

8	4

(c) Explain why different groups of people may disagree when decisions are made about the future use of renewable sources of energy in Wales. [8+4]

Marks for spelling, punctuation and the accurate use of grammar are allocated to this question.

END OF PAPER

© WJEC CBAC Ltd.

Examiner only

Continuation only

Acknowledgements

Section A

©Holmes Garden Photos/Alamy

©Crown copyright and/or database right
All rights reserved. Licence number 100020034

Section B

©Robert Garrigus/Alamy

©Steve Taylor ARPS/Alamy

©A.P.S. (UK)/Alamy

©Crown copyright and/or database right
All rights reserved. Licence number 100020034

OS Landranger® (1:50 000 scale)
Map symbols

ROADS AND PATHS

Not necessarily rights of way

Junction number
Service area
Elevated
M1
Unfenced
Footbridge
A 470
Dual carriageway
A 493
B 4518
A 855
Bridge
B 885
Ferry P
Ferry V

- Motorway (dual carriageway)
- Motorway under construction
- Primary Route
- Main road
- Primary Route / Main road under construction
- Secondary road
- Narrow road with passing places
- Road generally more than 4m wide
- Road generally less than 4m wide
- Path / Other road, drive or track
- Gradient: 20% (1 in 5) and steeper, 14% (1 in 7) to 20% (1 in 5)
- Gates / Road Tunnel
- Ferry (passenger) / Ferry (vehicle)

RAILWAYS

- Track multiple or single
- Track under construction
- Siding
- Tunnel
- Light rapid transit system, narrow gauge or tramway
- Bridges / Footbridge
- Level crossing (LC)
- Viaduct
- Station, (a) principal
- Light rapid transit system station

PUBLIC RIGHTS OF WAY

- Footpath
- Bridleway
- Road used as a public path
- Byway open to all traffic

The symbols show the defined route so far as the scale of mapping will allow. Rights of way are not shown on maps of Scotland.

The representation on this map of any other road, track or path is no evidence of the existence of a right of way

Danger Area — Firing and Test Ranges in the area. Danger! Observe warning notices.

OTHER PUBLIC ACCESS

- Other route with public access (not normally shown in urban areas). Alignments are based on the best information available. These routes are not shown on maps of Scotland.
- National Trail, European Long Distance Route, Long Distance Route, selected Recreational Routes
- National/Regional Cycle Network
- Surfaced cycle route
- National/Regional Cycle Network number

WATER FEATURES

Marsh or salting
Towpath
Lock
Aqueduct
Weir
Footbridge
Bridge
Ford
Normal tidal limit
Slopes
Cliff
Beacon
Sand Dunes
Flat rock
Lighthouse (disused)
Shingle
Lighthouse (in use)
Low water mark
Mud
High water mark
Canal (dry)

HEIGHTS

1 metre = 3·2808 feet

- Contours are at 10 metres vertical interval
- ·144 — Heights are to the nearest metre above mean sea level

Heights shown close to a triangulation pillar refer to the ground at the base of the pillar and not necessarily to the summit.

ROCK FEATURES

Outcrop
Cliff
Scree

LAND FEATURES

- Electricity transmission line (pylons shown at standard spacing)
- Pipe line (arrow indicates direction of flow)
- Buildings (ruin)
- Public building (selected)
- Bus or coach station
- Place of worship: with tower; with spire, minaret or dome; without such additions
- Chimney or tower
- Glass structure
- Heliport
- Triangulation pillar
- Mast
- Wind pump / wind generator
- Windmill with or without sails
- Graticule intersection at 5' intervals
- Cutting / embankment
- Quarry
- Spoil heap, refuse tip or dump
- Coniferous wood
- Non-coniferous wood
- Mixed wood
- Orchard / Park or ornamental ground
- Forestry Commission access land
- National Trust-always open
- National Trust-limited access, observe local signs
- National Trust for Scotland

BOUNDARIES

- National
- District
- County, Unitary Authority, Metropolitan District or London Borough
- National Park

ANTIQUITIES

- Site of monument
- Stone monument
- Battlefield (with date)
- Visible earthwork
- VILLA Roman
- Castle Non-Roman

TOURIST INFORMATION

- Camp site
- Caravan site
- Garden
- Golf course or links
- Information centre, all year / seasonal
- Nature reserve
- Parking, Park and ride, all year / seasonal
- Picnic site
- Selected places of tourist interest
- Telephone, public / motoring organisation
- Viewpoint
- Visitor centre
- Walks / Trails
- Youth hostel

ABBREVIATIONS

CG	Coastguard	P	Post office
CH	Clubhouse	PC	Public convenience (in rural areas)
MP	Milepost	PH	Public house
MS	Milestone	TH	Town Hall, Guildhall or equivalent