OCR

Tuesday 13 May 2014 – Afternoon

GCSE GEOGRAPHY A

A731/01/02/I Contemporary Themes in Geography
(Foundation and Higher Tier)

INSERT

Duration: 1 hour 45 minutes

* 3 1 4 9 3 7 5 2 7 9 *

INFORMATION FOR CANDIDATES

- This document consists of **12** pages. Any blank pages are indicated.

INSTRUCTION TO EXAMS OFFICER / INVIGILATOR

- Do not send this Insert for marking; it should be retained in the centre or recycled. Please contact OCR Copyright should you wish to re-use this document.

© OCR 2014 [Y/504/1401]
DC (SJF/SW) 83536/4

OCR is an exempt Charity

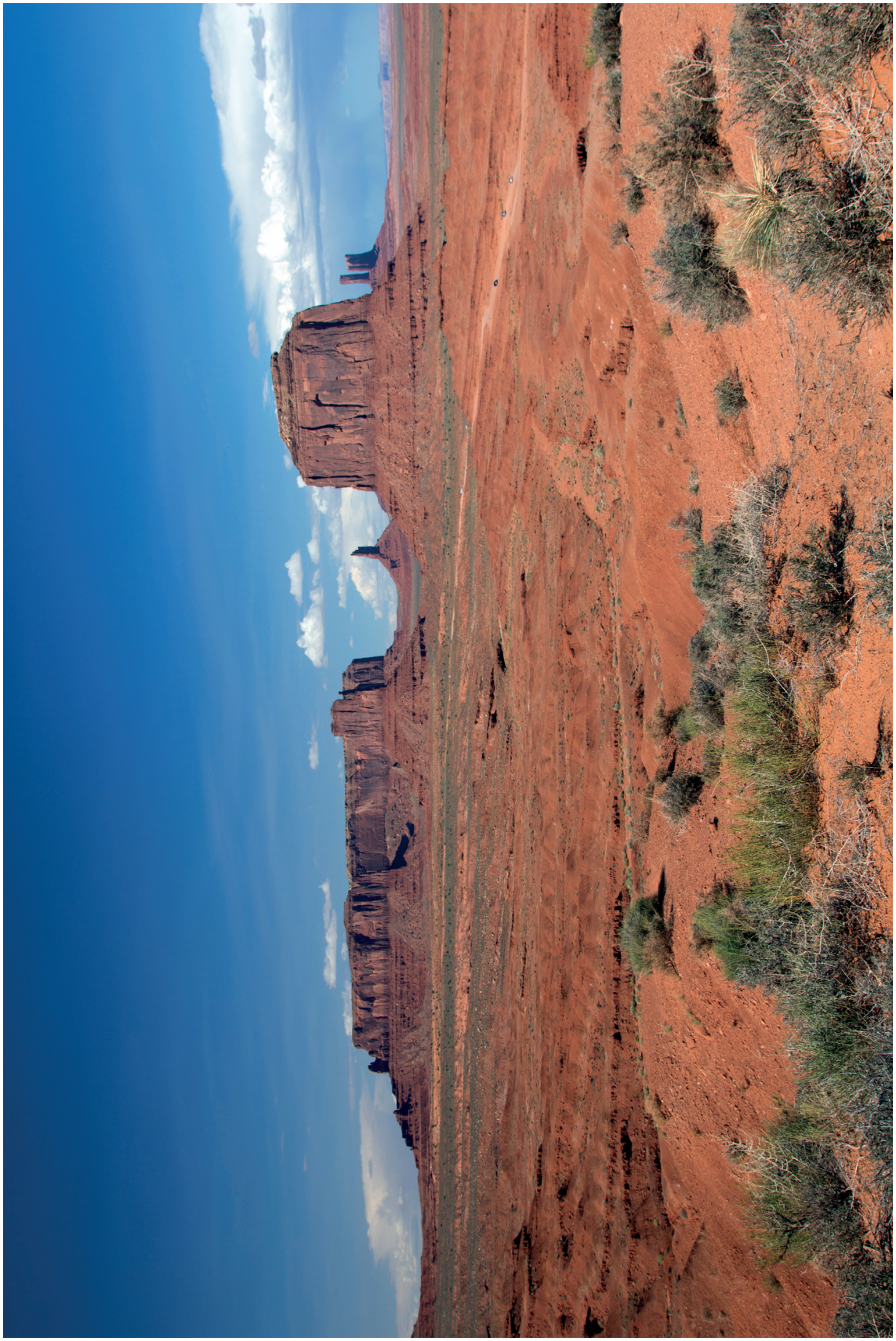

Fig. 1a

© OCR 2014

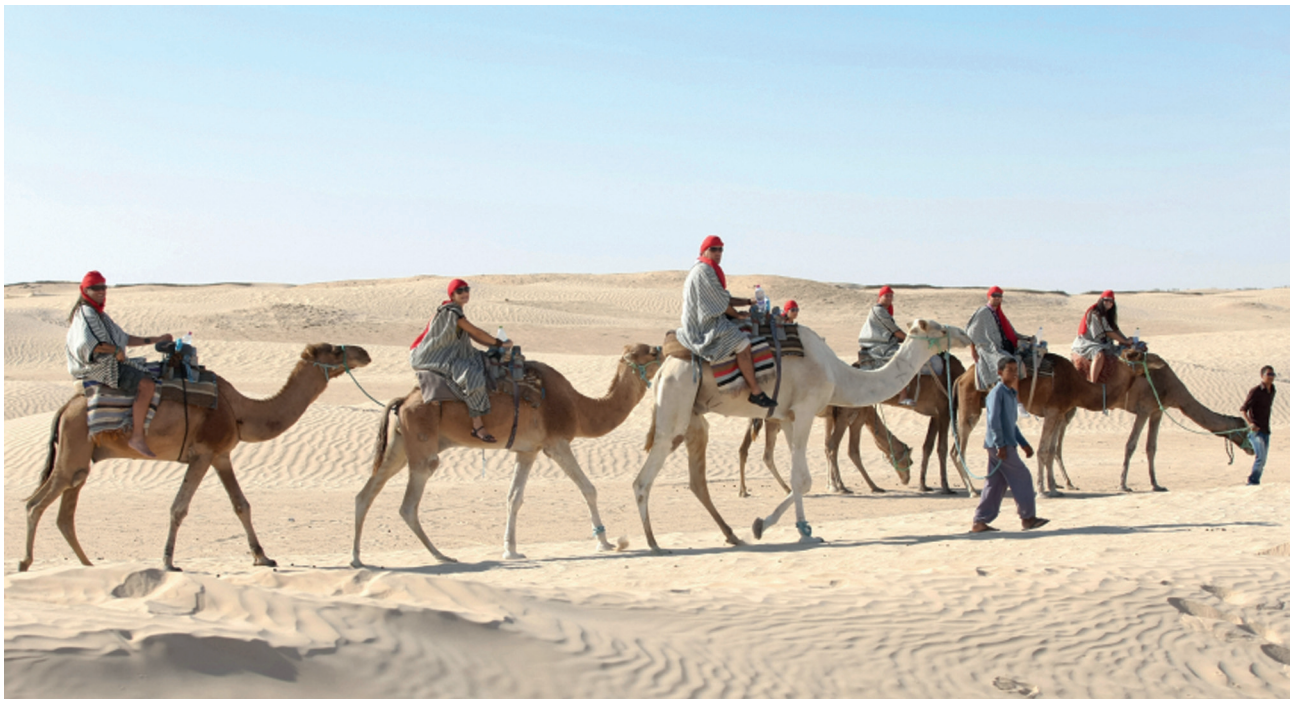

Fig. 1b

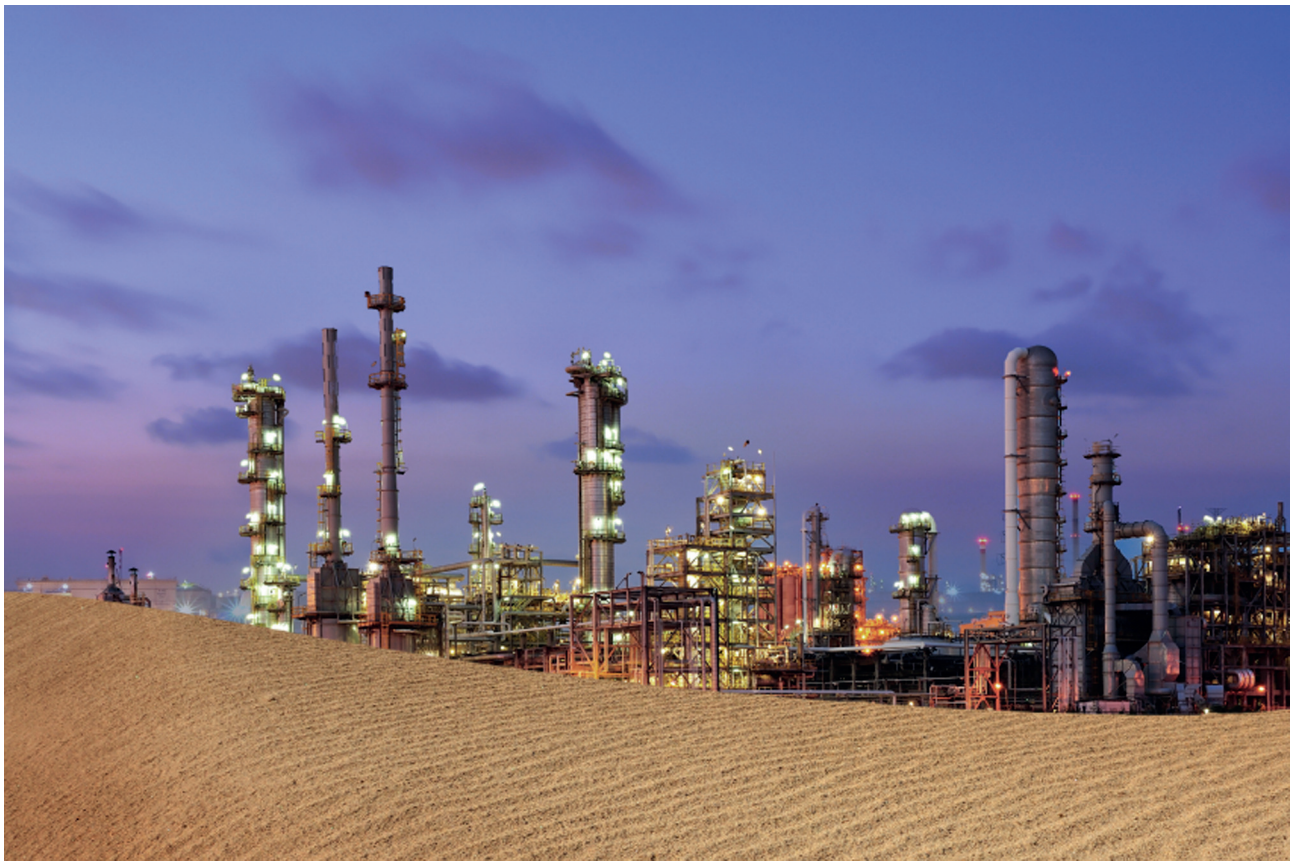

Fig. 1c

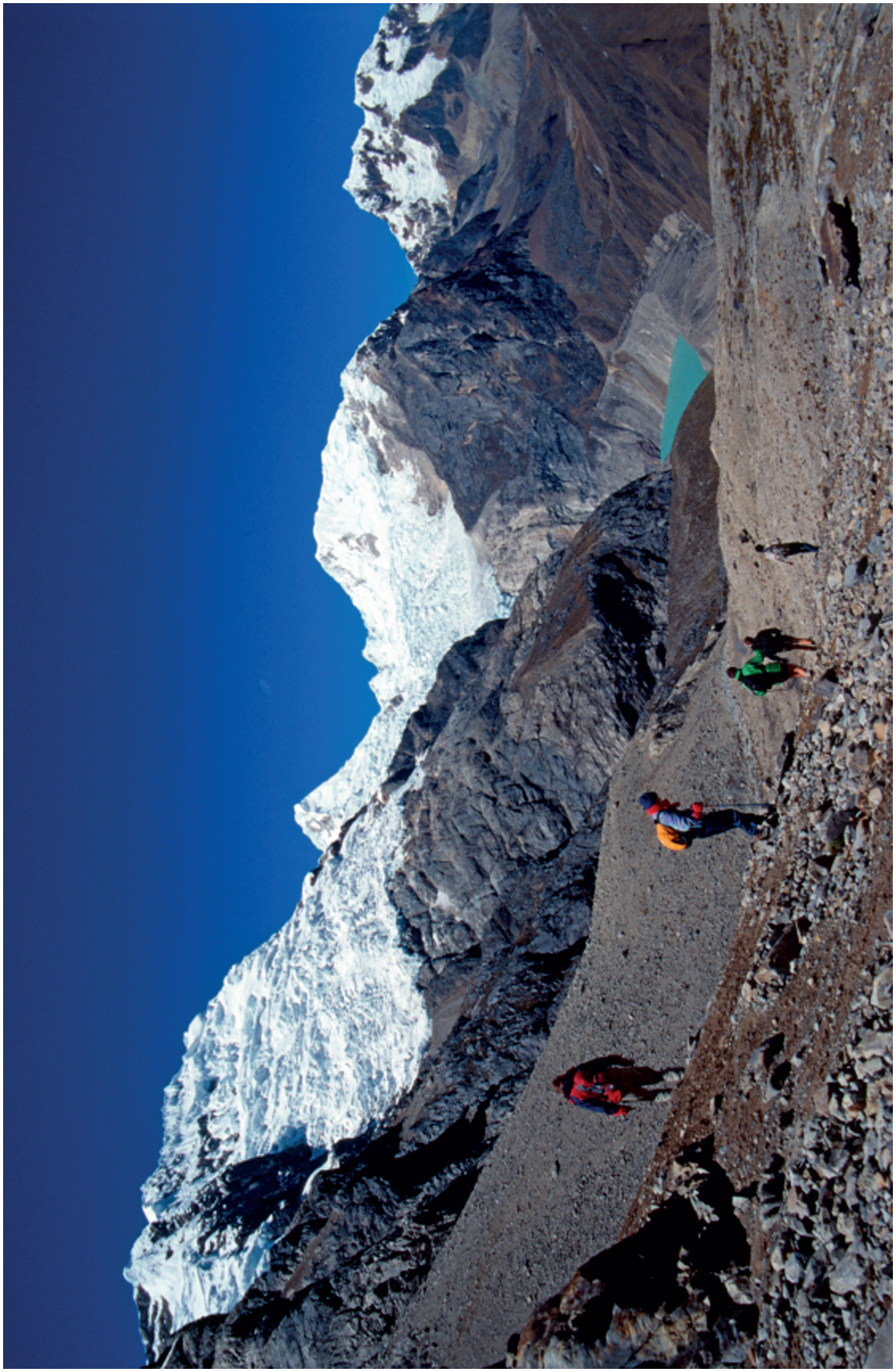

Fig. 2

© OCR 2014

We left our friend at base camp. From our position high above on the mountain he looked abandoned. He was in for a lonely time.

‘Take care!’ he called up to us from below. ‘Don’t worry,’ Simon shouted, ‘we’ll be back in time. See you . . .’

The lonely figure was soon lost as we headed up towards the first crevasses*. The glacier edge was cracked, and we looked back at our route to fix the features in our minds. Neither of us wanted to forget it on the way down. Our tracks would certainly have disappeared under fresh snow by then.

As a cold clear night came over the mountains, we settled in our snow hole beneath the face of the mountain. It would be a freezing early-morning start tomorrow.

*A crevasse is a deep open crack in a glacier

Fig. 3 Adapted extract from *Touching the Void*, a book about a mountain expedition

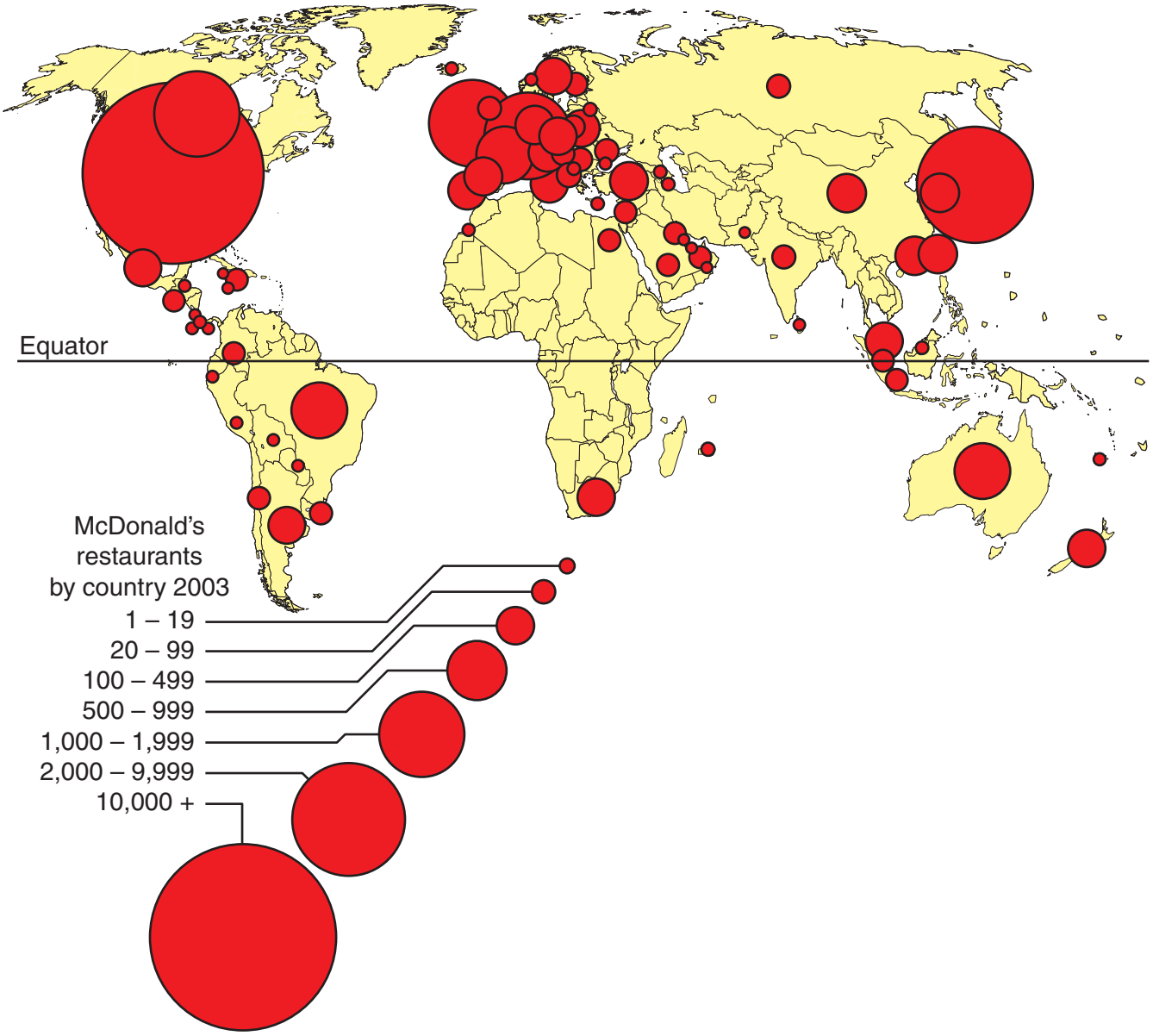

Fig. 4 Number of McDonald's restaurants worldwide

© OCR 2014

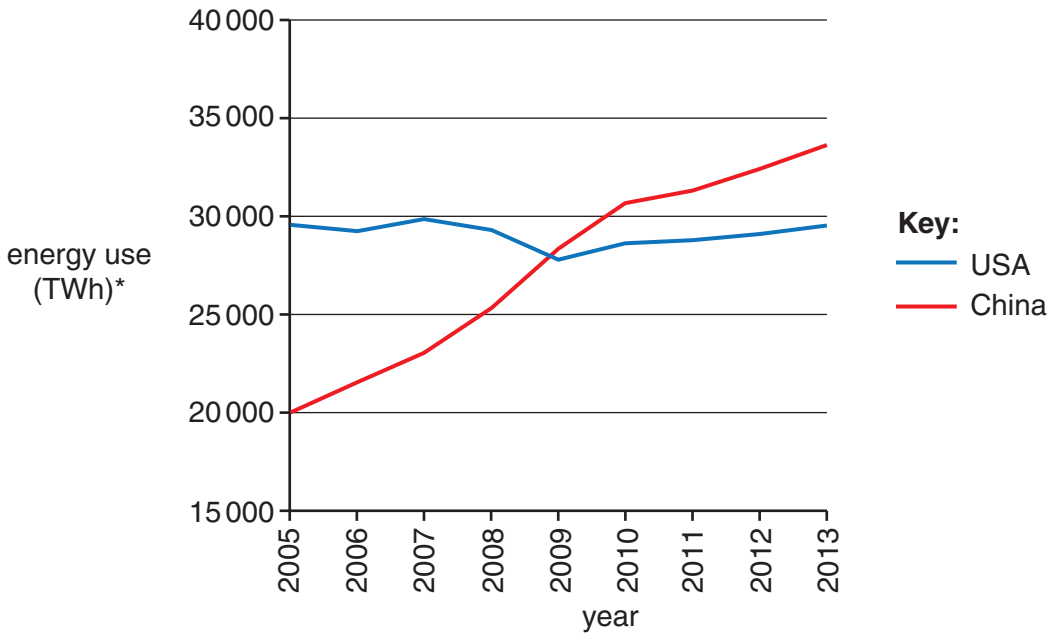

*Terawatt Hours (TWh) is a standard unit of energy use

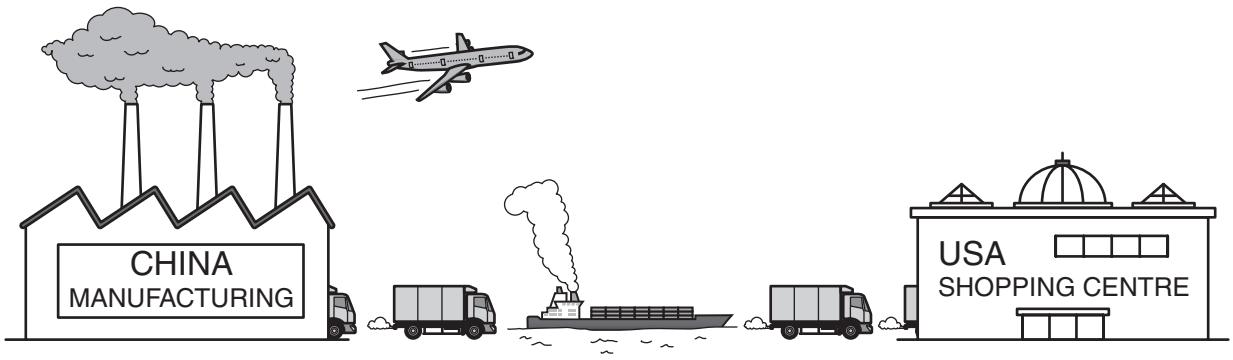

Fig. 5a Energy use in USA and China

Fig. 5b A cartoon about China's energy use

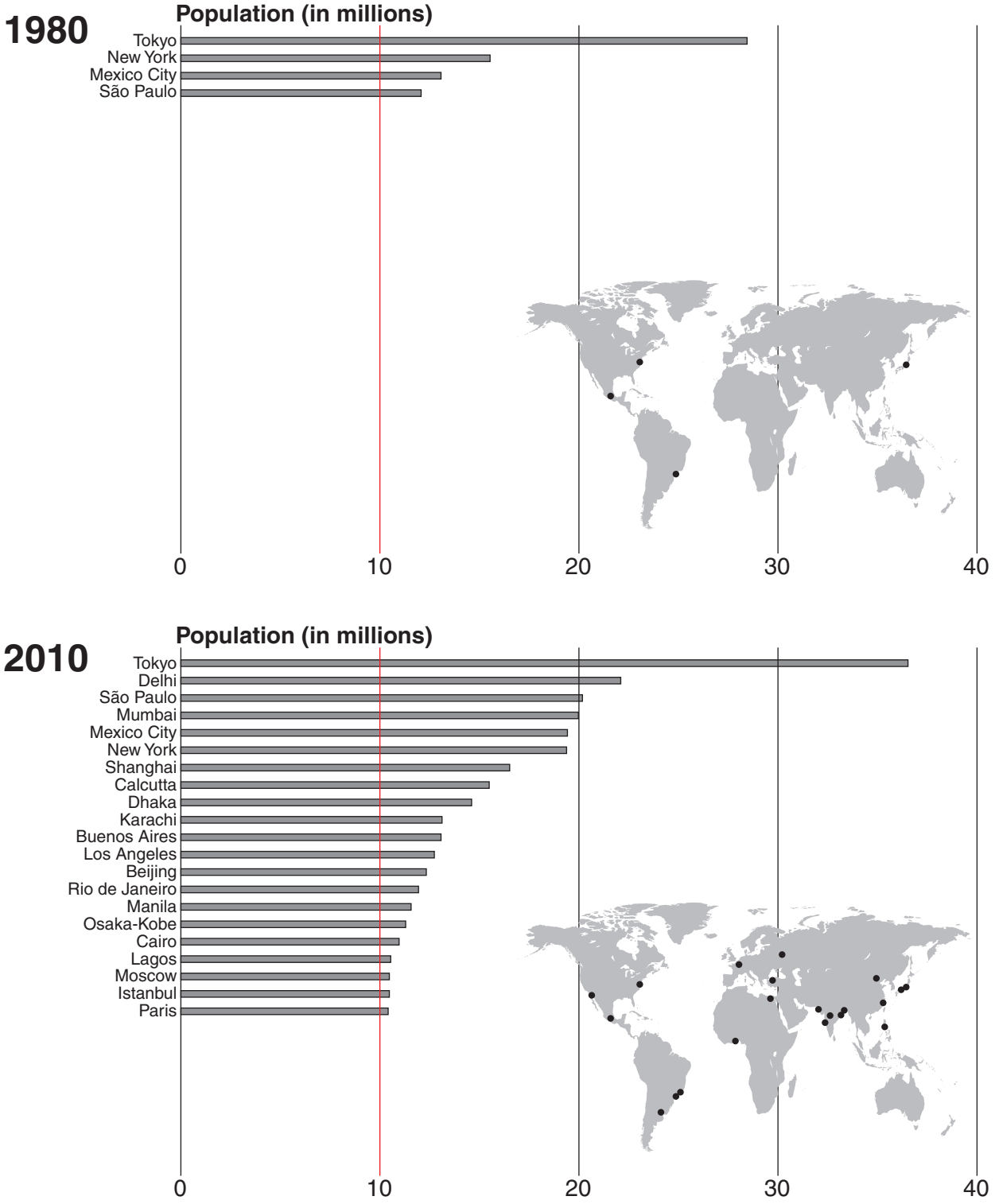

Fig. 6 The growth of mega cities

© OCR 2014

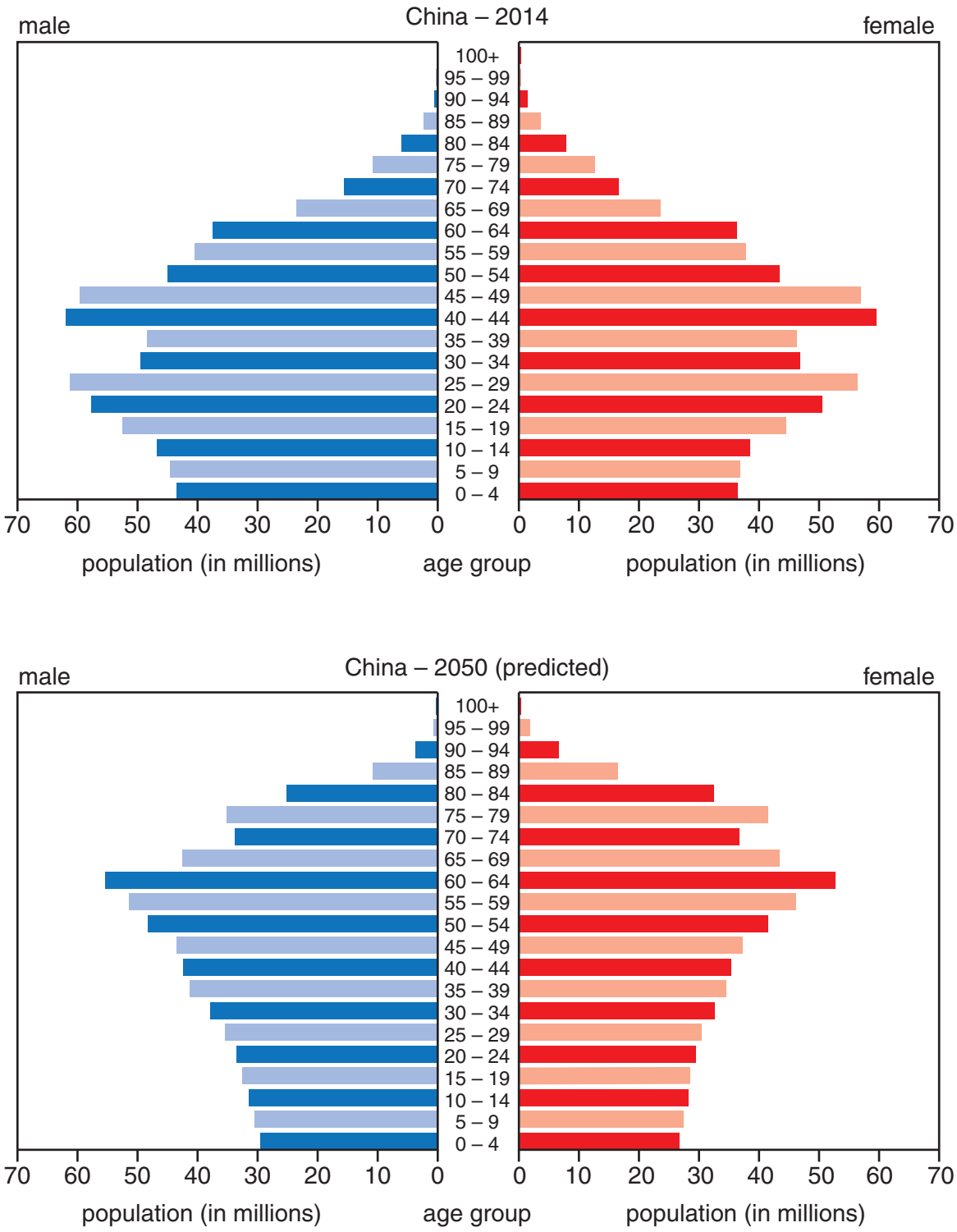

Fig. 7 China's changing population structure

© OCR 2014

BLANK PAGE

BLANK PAGE

Copyright Information

OCR is committed to seeking permission to reproduce all third-party content that it uses in its assessment materials. OCR has attempted to identify and contact all copyright holders whose work is used in this paper. To avoid the issue of disclosure of answer-related information to candidates, all copyright acknowledgements are reproduced in the OCR Copyright Acknowledgements Booklet. This is produced for each series of examinations and is freely available to download from our public website (www.ocr.org.uk) after the live examination series.

If OCR has unwittingly failed to correctly acknowledge or clear any third-party content in this assessment material, OCR will be happy to correct its mistake at the earliest possible opportunity.

For queries or further information please contact the Copyright Team, First Floor, 9 Hills Road, Cambridge CB2 1GE.

OCR is part of the Cambridge Assessment Group; Cambridge Assessment is the brand name of University of Cambridge Local Examinations Syndicate (UCLES), which is itself a department of the University of Cambridge.

© OCR 2014