Write your name here

| Surname | Other names |
|---|---|
| | |

Centre Number | Candidate Number

# Edexcel GCSE

# Geography A

## Unit 3: The Human Environment

**Higher Tier**

Wednesday 30 January 2013 – Morning
**Time: 1 hour**

Paper Reference
**5GA3H/01**

**You must have:**
Resource Booklet (enclosed)

Total Marks

## Instructions

- Use **black** ink or ball-point pen.
- **Fill in the boxes** at the top of this page with your name, centre number and candidate number.
- In Section **A** answer only **one** question from questions 1, 2, 3 **or** 4.
- In Section **B** answer **either** question 5 **or** 6.
- Answer the questions in the spaces provided – *there may be more space than you need.*

## Information

- The total mark for this paper is 53.
- The marks for **each** question are shown in brackets – *use this as a guide as to how much time to spend on each question.*
- Questions labelled with an **asterisk** (*) are ones where the quality of your written communication will be assessed.
- The marks available for spelling, punctuation and grammar are clearly indicated.

## Advice

- Read each question carefully before you start to answer it.
- Keep an eye on the time.
- Check your answers if you have time at the end.

*Turn over* ▶

P41349A

©2013 Pearson Education Ltd.

6/8/6/6

P 4 1 3 4 9 A 0 1 3 2

PEARSON

## SECTION A – THE HUMAN WORLD

**Answer only ONE question from Section A.**

**Indicate which question you are answering by marking a cross in the box ☒. If you change your mind, put a line through the box ☒ and then indicate your new question with a cross ☒.**

### Topic 1 – Economic Change

**If you answer Question 1 put a cross in the box** ☒

**1**

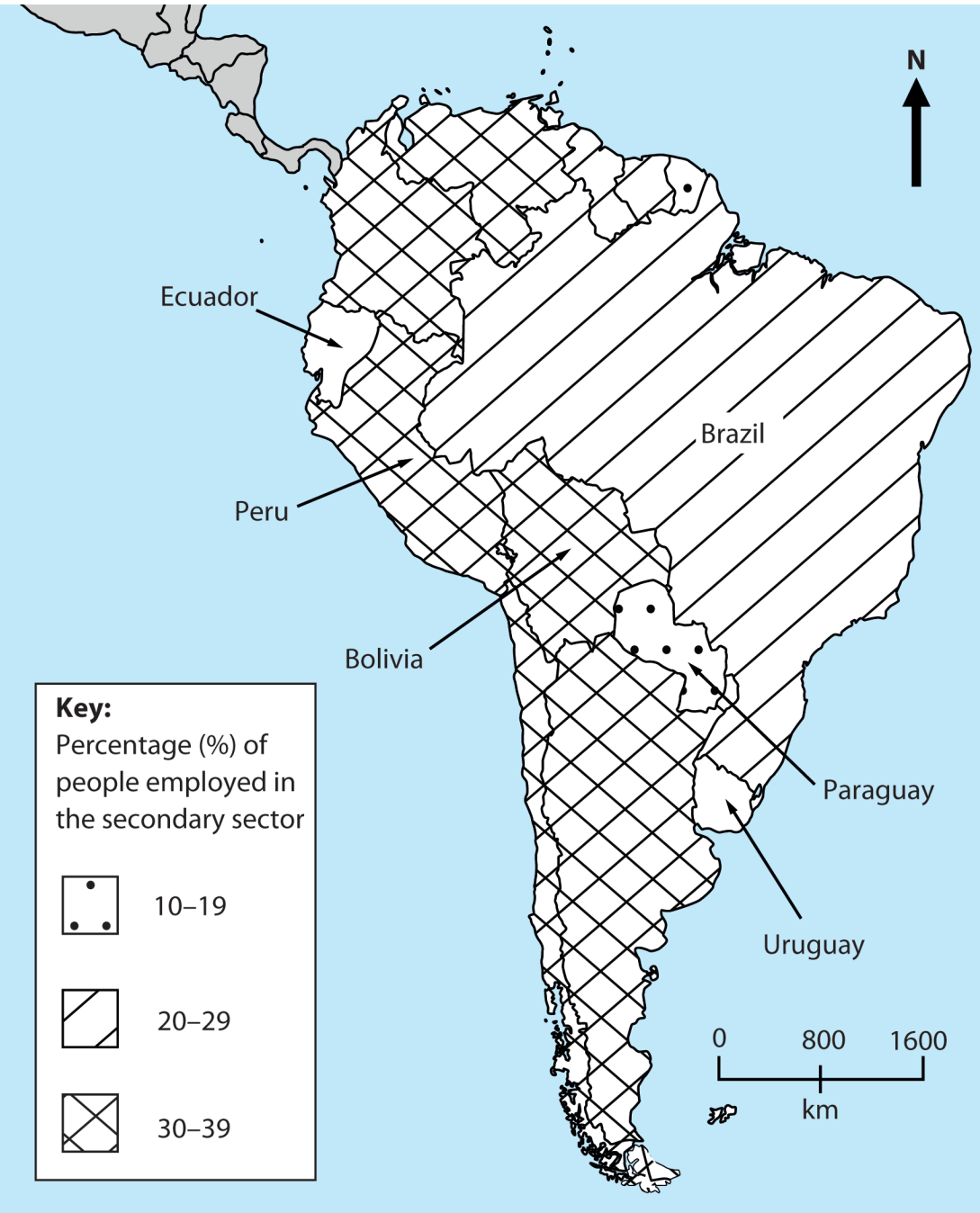

**Figure 1a**

(a) Study Figure 1a.

It shows the percentage (%) of people employed in the secondary sector for each country in South America.

P 4 1 3 4 9 A 0 2 3 2

(i) Complete Figure 1a.

Use the data in the table below.

**(2)**

| Country | Percentage (%) of people employed in the secondary sector |
|---|---|
| Uruguay | 14 |
| Ecuador | 36 |

(ii) Describe the distribution shown in Figure 1a.

Use percentage (%) employment data in your answer.

**(4)**

.....

.....

.....

.....

.....

.....

.....

.....

(iii) Outline the factors affecting the location of **one** activity in the secondary sector.

Use an example in your answer.

**(4)**

.....

.....

.....

.....

.....

.....

.....

.....

.....

.....

(b) Study Figure 1b (photograph) in the Resource Booklet.

It shows a retail park which is a tertiary activity.

(i) Name **one** tertiary activity shown on Figure 1b.

**(1)**

.....

(ii) Identify the factors affecting the location of the retail park shown on Figure 1b.

Use evidence from Figure 1b in your answer.

**(4)**

.....

.....

.....

.....

.....

.....

.....

.....

(c) De-industrialisation is a process that is happening in rural areas.

Explain the benefits of de-industrialisation in rural areas.

Use examples in your answer.

**(4)**

.....

.....

.....

.....

.....

.....

.....

.....

.....

.....

(d) Choose a study you have made of the growth of the secondary sector in **one** Low Income Country (LIC) or **one** Middle Income Country (MIC).

Explain the effects of this growth.

**(6)**

Chosen LIC or MIC .....

**(Total for Question 1 = 25 marks)**

**BLANK PAGE**

**Question 2 is on the next page**

**Topic 2 – Farming and the Countryside**

**If you answer Question 2 put a cross in the box** ☒

**2**

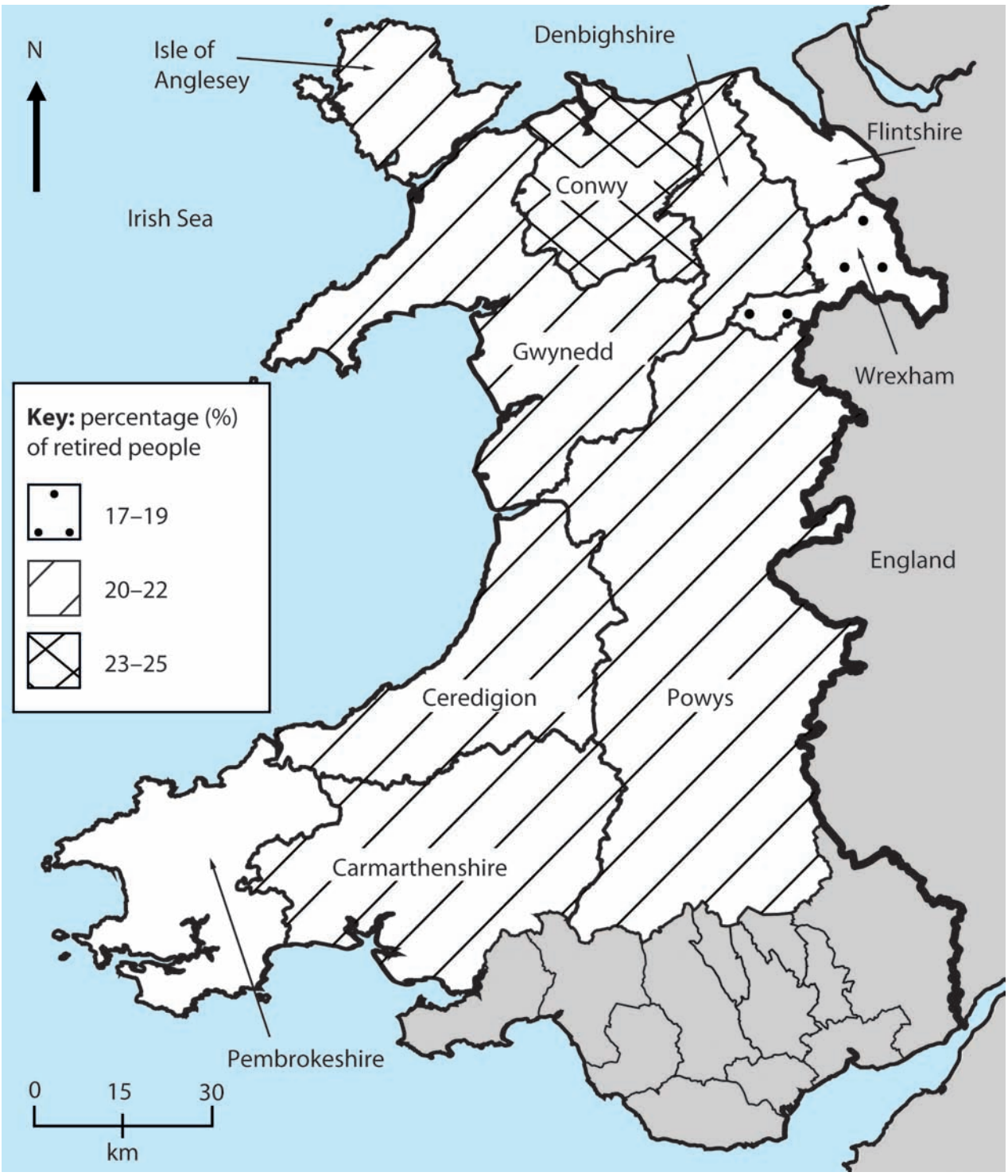

**Figure 2a**

(a) Study Figure 2a.

It shows the percentage (%) of retired people in some areas of Wales.

P 4 1 3 4 9 A 0 8 3 2

(i) Complete Figure 2a.

Use the data in the table below.

**(2)**

| Area | Percentage (%) of retired people |
|---|---|
| Flintshire | 17 |
| Pembrokeshire | 21 |

(ii) Describe the distribution of retired people shown in Figure 2a.

Use percentage (%) of retired people data in your answer.

**(4)**

.....

.....

.....

.....

.....

.....

.....

.....

.....

.....

(b) Study Figure 2b (photograph) in the Resource Booklet.

It shows Kettlewell, a tourist 'honeypot' in the Yorkshire Dales.

(i) Give **one** reason shown on Figure 2b why Kettlewell has developed as a tourist honeypot.

**(1)**

.....

.....

(ii) Outline the consequences of villages becoming tourist honeypots.

You may use evidence from Figure 2b in your answer.

**(4)**

.....

.....

.....

.....

.....

.....

.....

.....

(c) Diversification is happening in the UK countryside.

Describe how farms can diversify.

Use an example or examples in your answer.

**(4)**

(d) There has been an increase in the growth of biofuel crops in recent years.

Explain the disadvantages of biofuel crops.

Use examples in your answer.

**(4)**

.....

.....

.....

.....

.....

.....

.....

.....

.....

.....

.....

.....

.....

.....

(e) Choose a UK National Park that you have studied.

Explain how pressures and conflicts are managed in this National Park.

**(6)**

Chosen National Park .....

**(Total for Question 2 = 25 marks)**

**Topic 3 – Settlement Change**

**If you answer Question 3 put a cross in the box** ☒

**3**

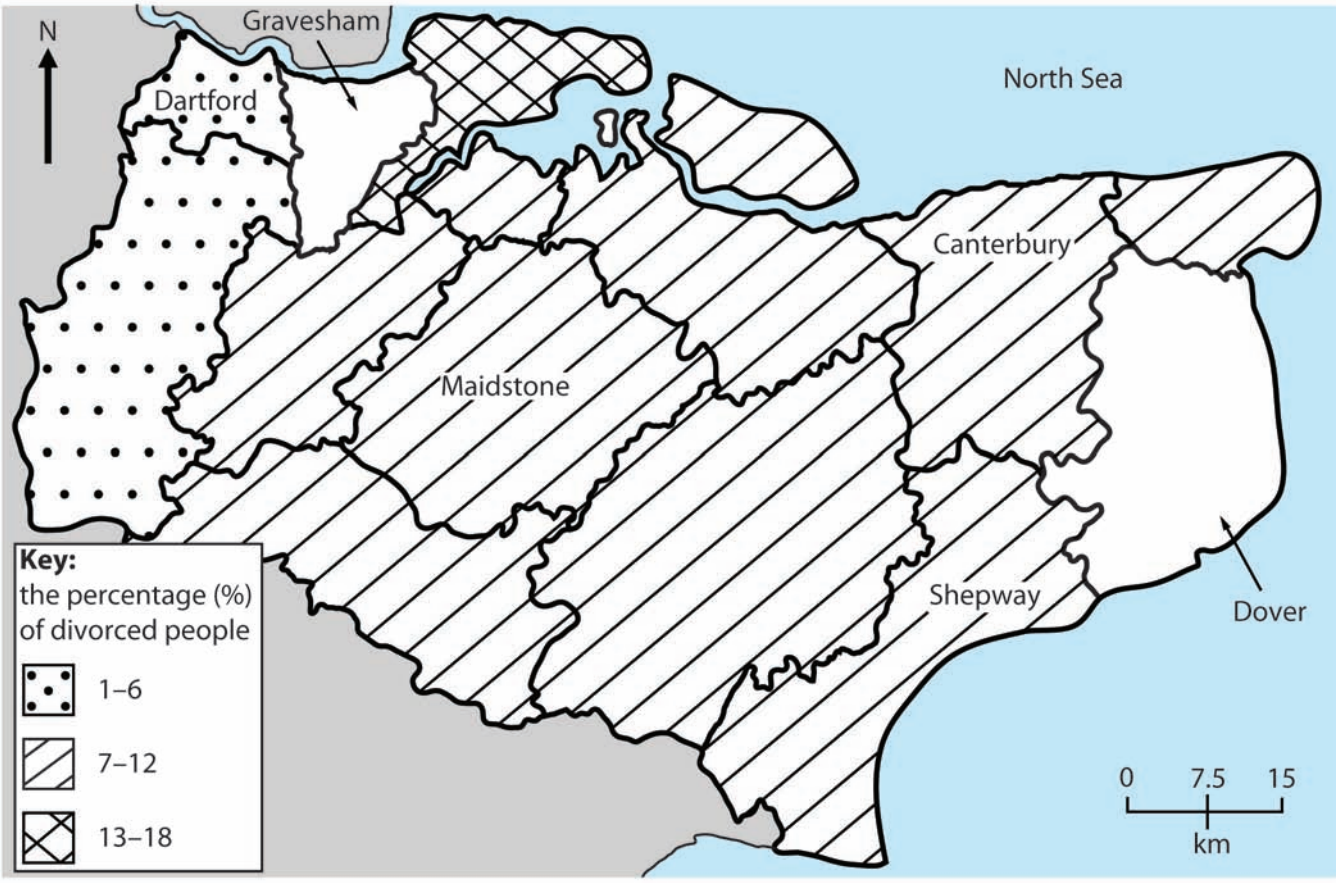

**Figure 3a**

(a) Study Figure 3a.

It shows the percentage (%) of divorced people in the county of Kent.

(i) Complete Figure 3a.

Use the data in the table below.

**(2)**

| Area | Percentage (%) of divorced people |
|---|---|
| Gravesham | 6 |
| Dover | 8 |



P 4 1 3 4 9 A 0 1 4 3 2

(ii) Describe the distribution of divorced people shown in Figure 3a.

Use percentage (%) of divorced people data in your answer.

**(4)**

.....

.....

.....

.....

.....

.....

.....

.....

.....

.....

(iii) Outline how changing social factors have increased the demand for housing.

**(4)**

.....

.....

.....

.....

.....

.....

.....

.....

(b) Study Figure 3b (photograph) in the Resource Booklet.

It shows part of an urban area in Ripon, where de-industrialisation has happened.

Describe how this brownfield site could be developed.

Use evidence from Figure 3b in your answer.

**(4)**

.....

.....

.....

.....

.....

.....

.....

.....

.....

(c) (i) What is meant by the term **nucleated settlement**?

**(1)**

.....

.....

(ii) Explain how physical factors can affect the site of a settlement.

**(4)**

.....

.....

.....

.....

.....

.....

.....

.....

.....

(d) Explain the reasons for the rapid growth of urban areas in Low Income Countries (LICs).

Use examples in your answer.

**(6)**

**(Total for Question 3 = 25 marks)**

**Topic 4 – Population Change**

**If you answer Question 4 put a cross in the box** ☒

**4**

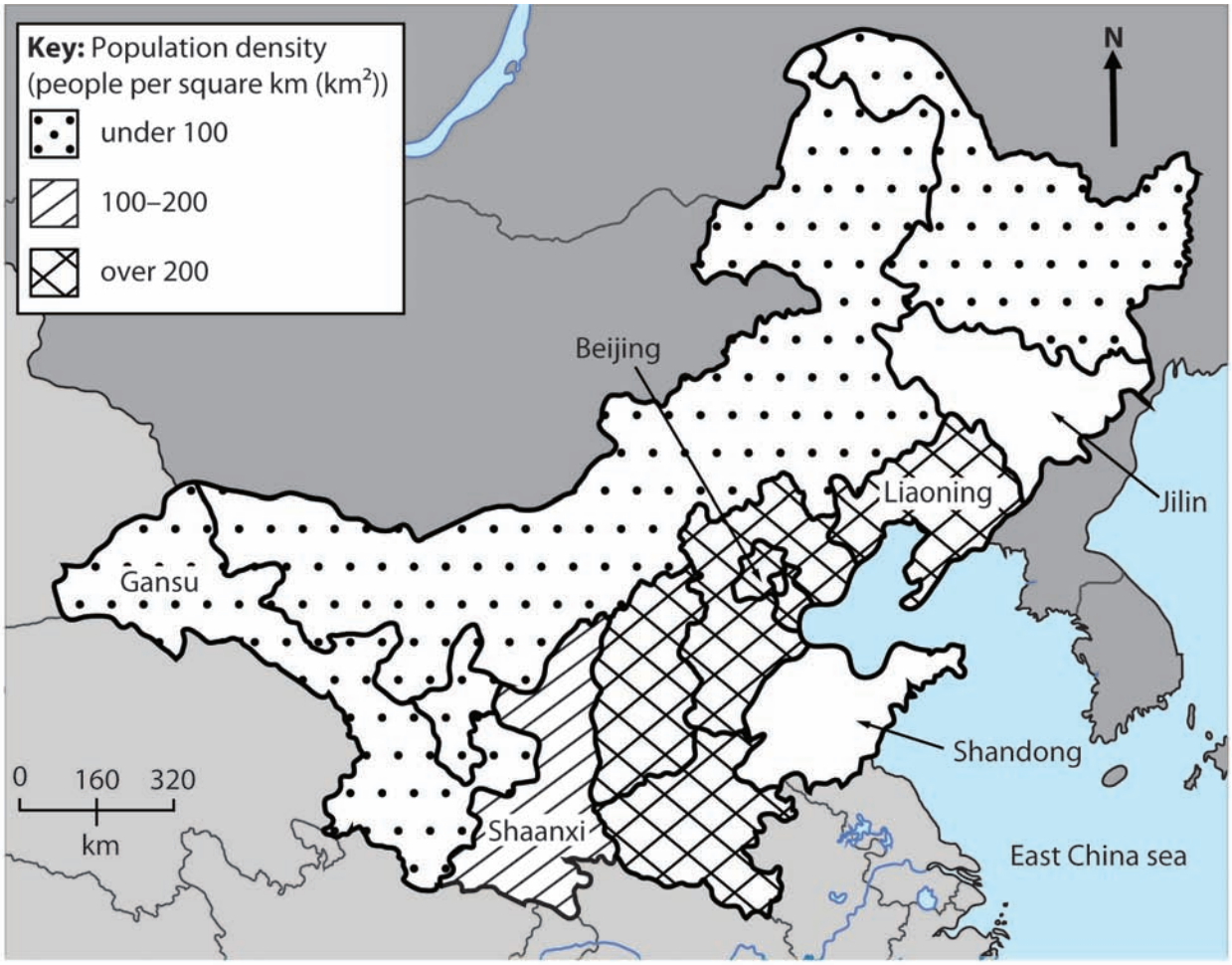

**Figure 4a**

(a) Study Figure 4a.

It shows the population density in some areas of China.

(i) Complete Figure 4a.

Use the data in the table below.

**(2)**

| Area | People per square km (km²) |
|---|---|
| Jilin | 146 |
| Shandong | 579 |



P 4 1 3 4 9 A 0 1 8 3 2

(ii) Describe the population density shown in Figure 4a.

Use people per square km ($km^2$) data in your answer.

**(4)**

.....

.....

.....

.....

.....

.....

.....

.....

(iii) Outline the human factors that lead to a high population density.

**(4)**

.....

.....

.....

.....

.....

.....

.....

.....

(b) Study Figure 4b (photographs) in the Resource Booklet.

(i) Which photograph shows a consequence of a youthful population?

**(1)**

.....

(ii) Describe the consequences of an ageing population in a country.

Use evidence from Figure 4b in your answer.

**(4)**

.....

.....

.....

.....

.....

.....

.....

.....

(c) Explain why the death rate in a country may fall.

**(4)**

.....

.....

.....

.....

.....

.....

.....

.....

.....

.....

.....

.....

(d) Choose **one** country you have studied which is trying to decrease its birth rate.

Explain the incentives and disincentives used by this country to decrease its birth rate.

**(6)**

Chosen country .....

**(Total for Question 4 = 25 marks)**

**TOTAL FOR SECTION A = 25 MARKS**

**SECTION B – PEOPLE ISSUES**

**Answer EITHER Question 5 OR Question 6.**

**Topic 5 – A Moving World**

**If you answer Question 5 put a cross in the box** ☒

**Spelling, punctuation and grammar will be assessed in *(d).**

**5**

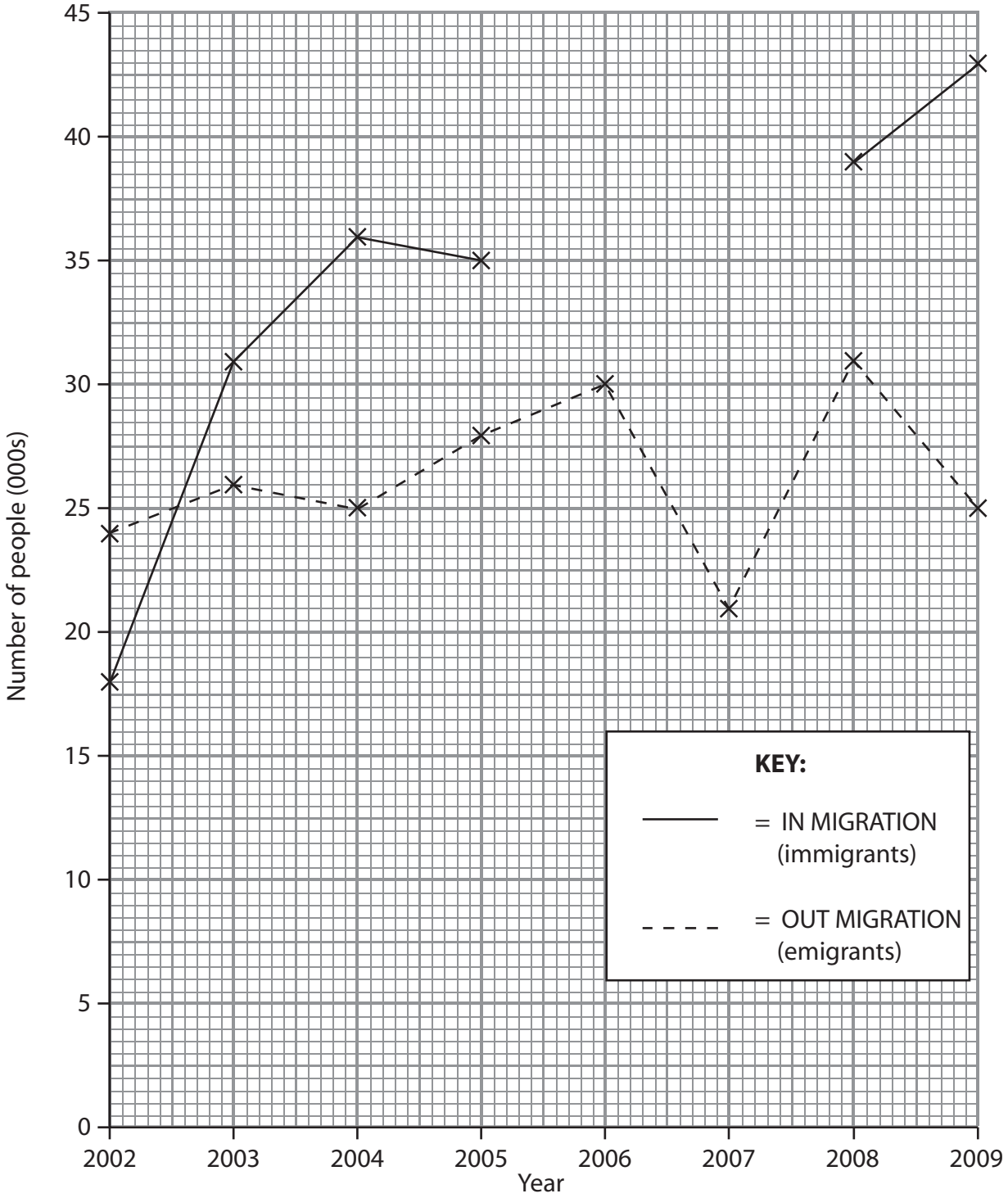

**Figure 5a**

(a) Study Figure 5a.

It shows population movements in and out of Scotland.

P 4 1 3 4 9 A 0 2 2 3 2

(i) Complete the graph (Figure 5a).

Use the data in the table below.

**(2)**

| Year | Number of immigrants (000s) |
|---|---|
| 2006 | 42 |
| 2007 | 38 |

(ii) How many immigrants were there in 2009?

**(1)**

.....

(iii) Describe the changes in the number of emigrants shown in Figure 5a.

Use number of people data in your answer.

**(3)**

.....

.....

.....

.....

.....

.....

.....

.....

(iv) Some immigrants who come to the UK are refugees.

What is meant by the term **refugee**?

**(1)**

.....

.....

(b) Study Figure 5b (aerial photograph) in the Resource Booklet.

It shows Bournemouth, which is a retirement destination.

(i) Identify **one** pull factor for retirement migrants shown on Figure 5b.

**(1)**

.....

.....

(ii) Choose a study you have made of retirement migration.

Explain the consequences of this migration on the destination.

**(4)**

Chosen destination .....

.....

.....

.....

.....

.....

.....

.....

.....

(c) (i) Migrants from outside the EU looking for work are considered on a points basis before they can enter.

Describe how this points system works.

**(3)**

.....

.....

.....

.....

.....

.....

(ii) Explain how developments in transport have enabled people to move.

**(4)**

.....

.....

.....

.....

.....

.....

.....

.....

*(d) Choose a study of a short-term population flow.

Explain the specific motives (reasons) of the migrants for this population flow.

**(6)**

Chosen study .....

**(Total for spelling, punctuation and grammar = 3 marks)**

**(Total for Question 5 = 28 marks)**

**BLANK PAGE**

**Question 6 is on the next page**

**Topic 6 – A Tourist's World**

**If you answer Question 6 put a cross in the box** ☒

**Spelling, punctuation and grammar will be assessed in *(e).**

**6**

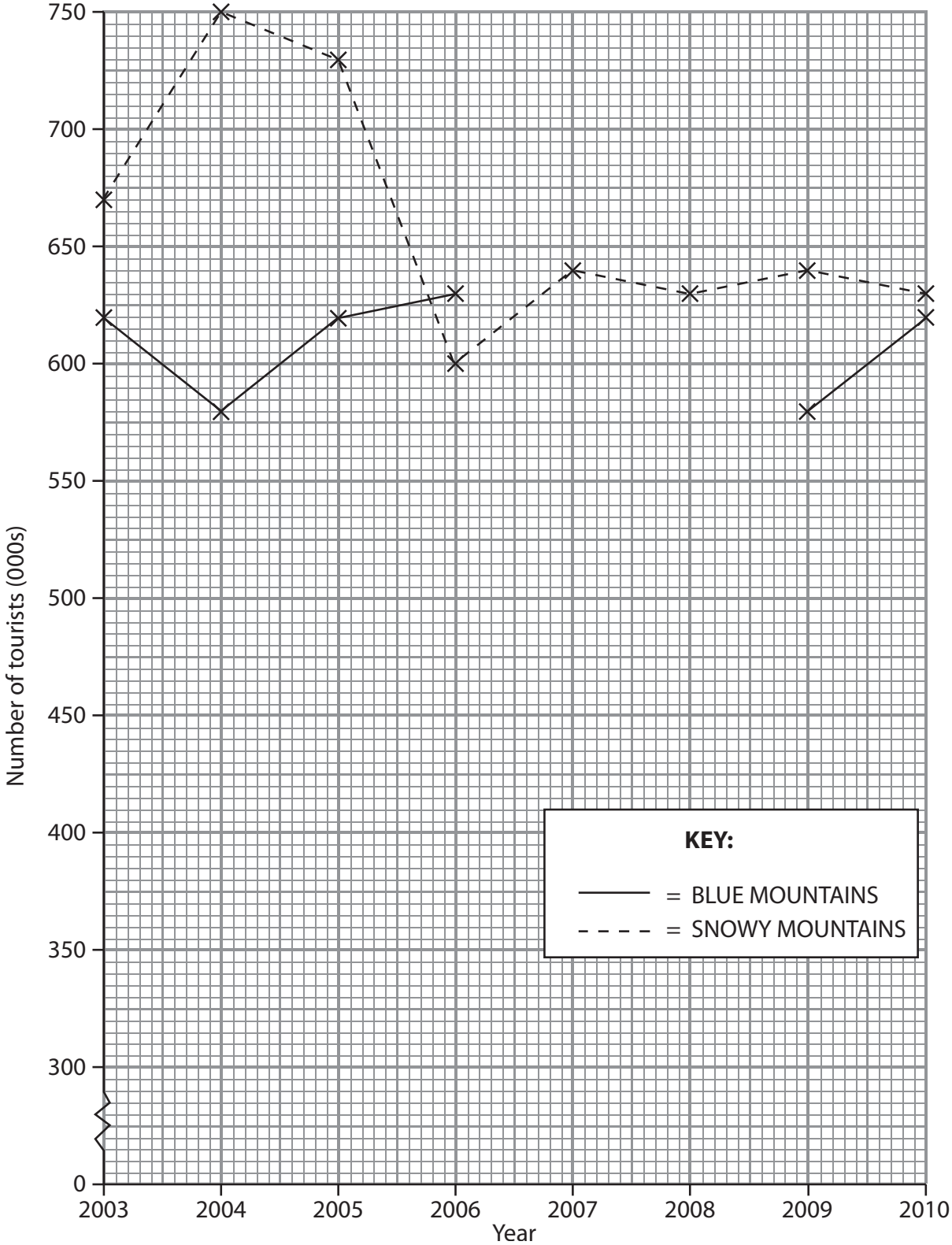

**Figure 6a**

(a) Study Figure 6a.

It shows the number of tourists visiting two holiday destinations in Australia.

P 4 1 3 4 9 A 0 2 8 3 2

(i) Complete the graph for the Blue Mountains (Figure 6a).

Use the data in the table below.

**(2)**

| Year | Number of tourists (000s) |
|---|---|
| 2007 | 700 |
| 2008 | 670 |

(ii) How many tourists visited the Blue Mountains in 2005?

**(1)**

.....

(iii) Describe the changes in the number of tourists visiting the Snowy Mountains shown on Figure 6a.

Use number of tourists data in your answer.

**(3)**

.....

.....

.....

.....

.....

.....

(b) Explain the social factors causing the global growth in tourism.

**(3)**

.....

.....

.....

.....

.....

.....

(c) Study Figure 6b (aerial photograph) in the Resource Booklet.

It shows Skegness, a holiday destination in the UK.

(i) Identify **one** physical attraction shown on Figure 6b.

**(1)**

.....

(ii) One stage of the Butler model of resort development is the decline stage.

State **one** characteristic of the decline stage.

**(1)**

.....

.....

(iii) Choose a study of the development of an EU resort.

Describe how this resort developed during the **rejuvenation** stage of the Butler model.

**(4)**

Chosen study .....

.....

.....

.....

.....

.....

.....

.....

.....

.....

.....

.....

.....

.....

.....

(d) Explain how eco-tourism can protect the environment.

You may use an example in your answer.

**(4)**

.....

.....

.....

.....

.....

.....

.....

.....

*(e) Explain the positive effects (impacts) of tourism.

Use examples from different countries in your answer.

**(6)**

.....

.....

.....

.....

.....

.....

.....

.....

.....

.....

.....

.....

.....

.....

.....

.....

.....

.....

.....

**(Total for spelling, punctuation and grammar = 3 marks)**
**(Total for Question 6 = 28 marks)**

**TOTAL FOR SECTION B = 28 MARKS**
**TOTAL FOR PAPER = 53 MARKS**

# Edexcel GCSE

# Geography A

## Unit 3: The Human Environment

**Paper 3F and 3H**

Wednesday 30 January 2013 – Morning
**Resource Booklet**

Paper Reference
**5GA3F/01**
**5GA3H/01**

**Do not return the resource booklet with the question paper.**

### Information

This Resource Booklet contains photographs needed for use with the Unit 3: The Human Environment examination.
This Resource Booklet is for use with both foundation and higher tiers.

*Turn over*

P41348A

©2013 Pearson Education Ltd.

6/8/6/6

P 4 1 3 4 8 A

PEARSON

## SECTION A – THE HUMAN WORLD

### Topic 1 – Economic Change

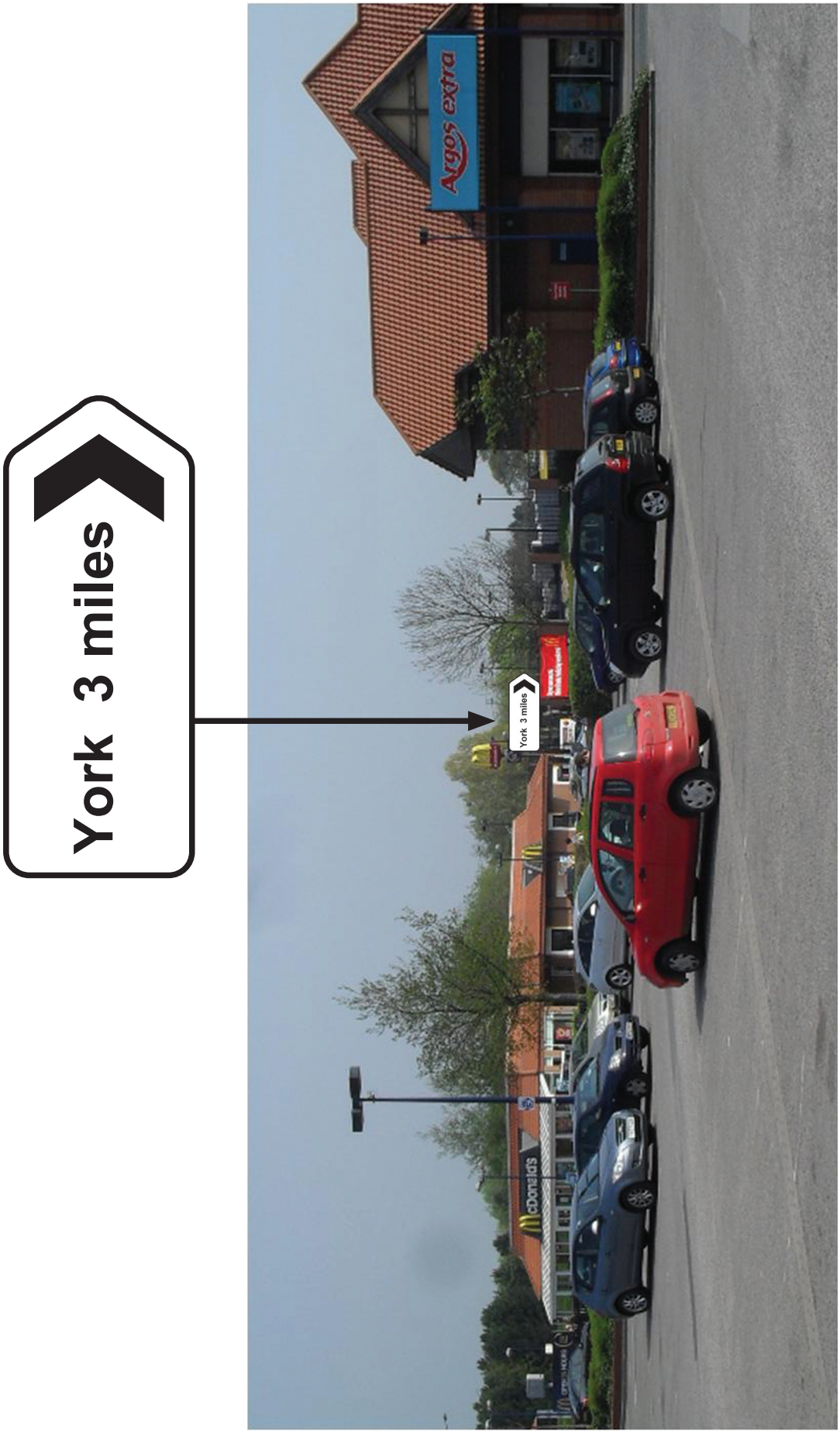


(Source: A. Childe)

**Figure 1b**

## Topic 2 – Farming and the Countryside

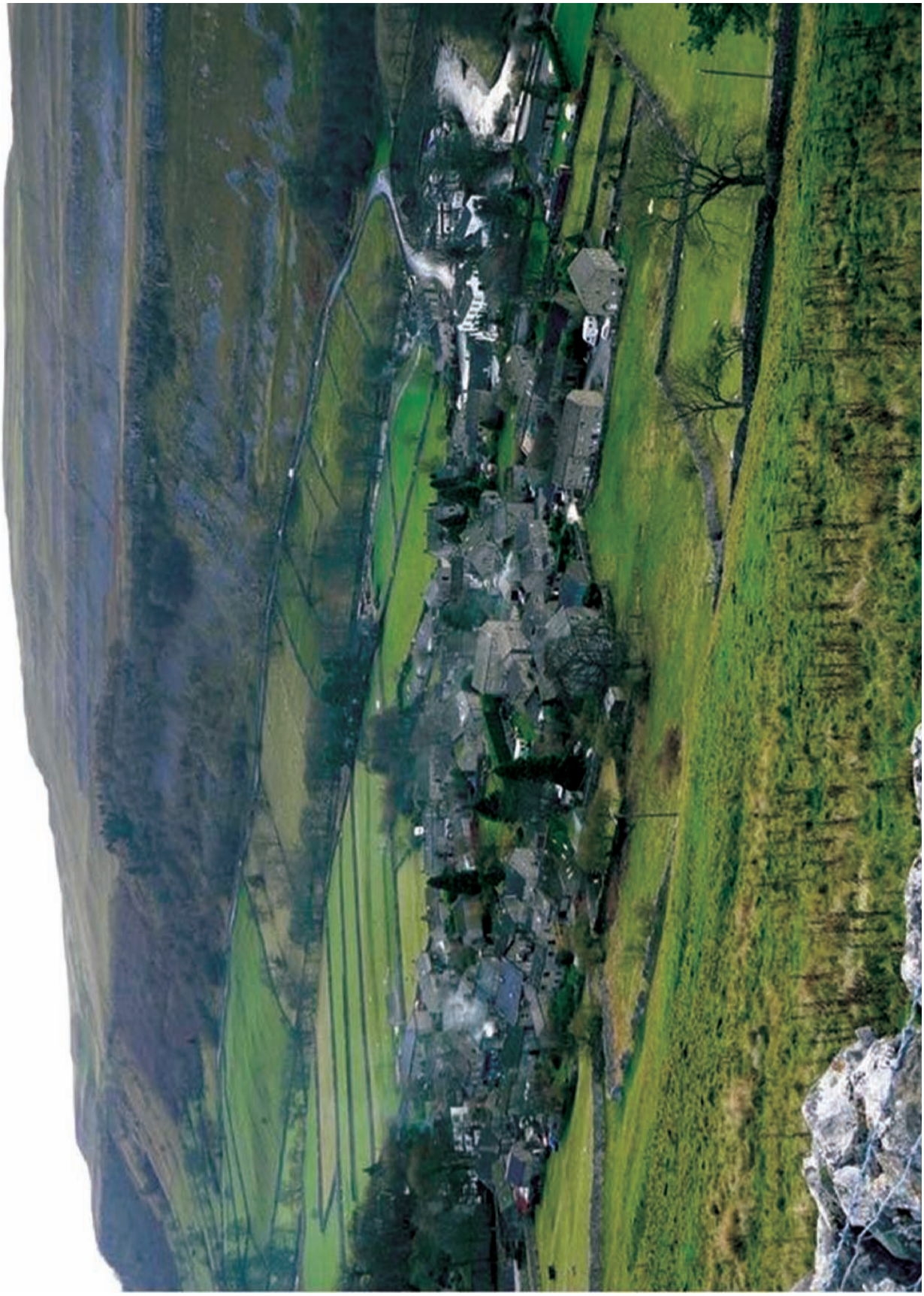

(Source: theyorkshiredales.webs.com)

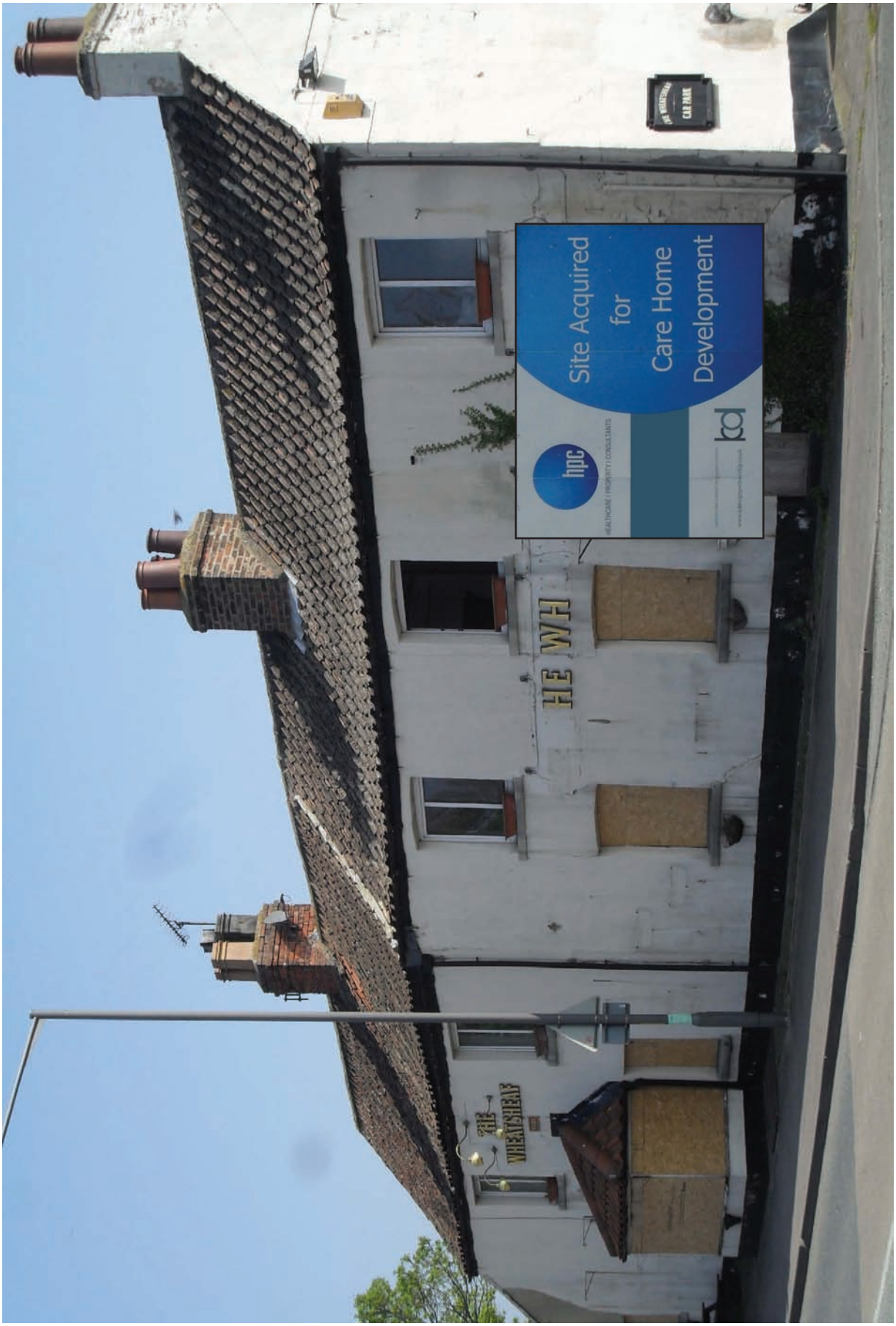

**Figure 2b**

(Source: A. Childe)

**Figure 3b**

## Topic 4 – Population Change

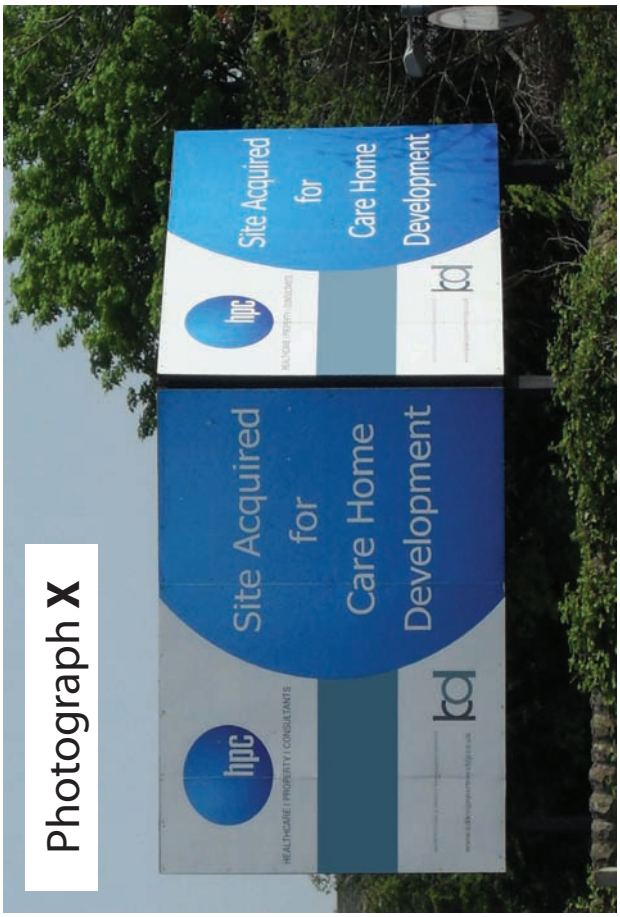


Photograph **X**

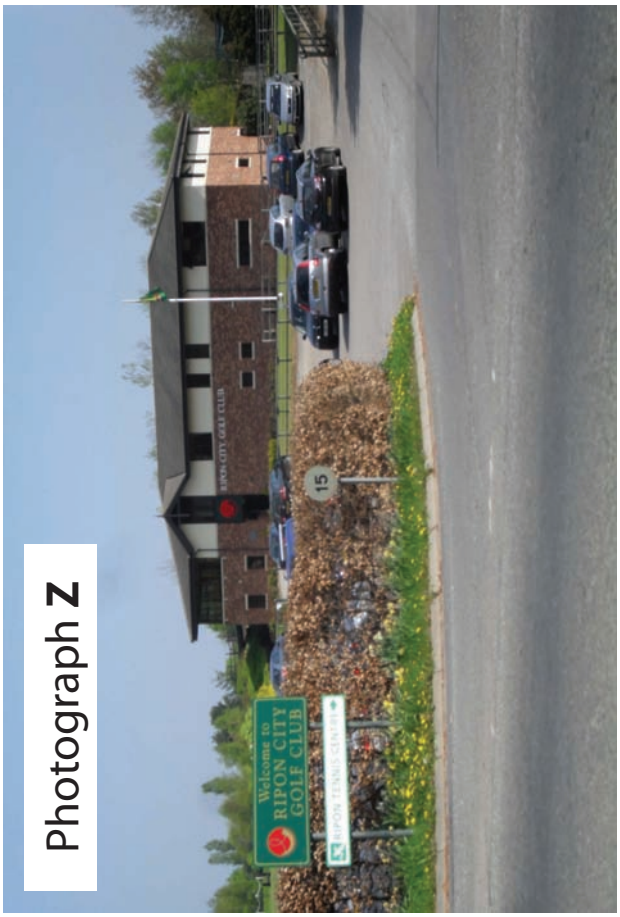


Photograph **Z**

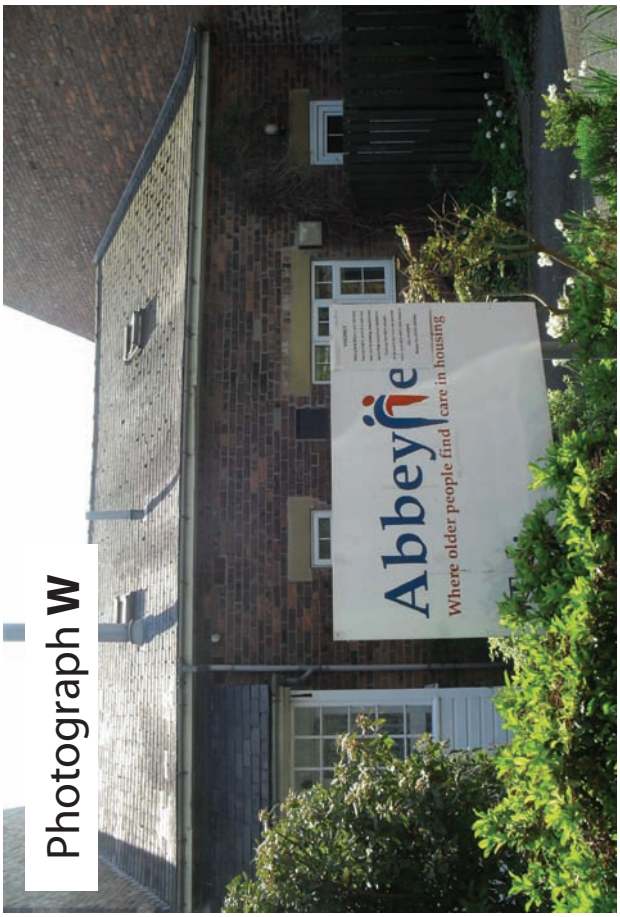


Photograph **W**

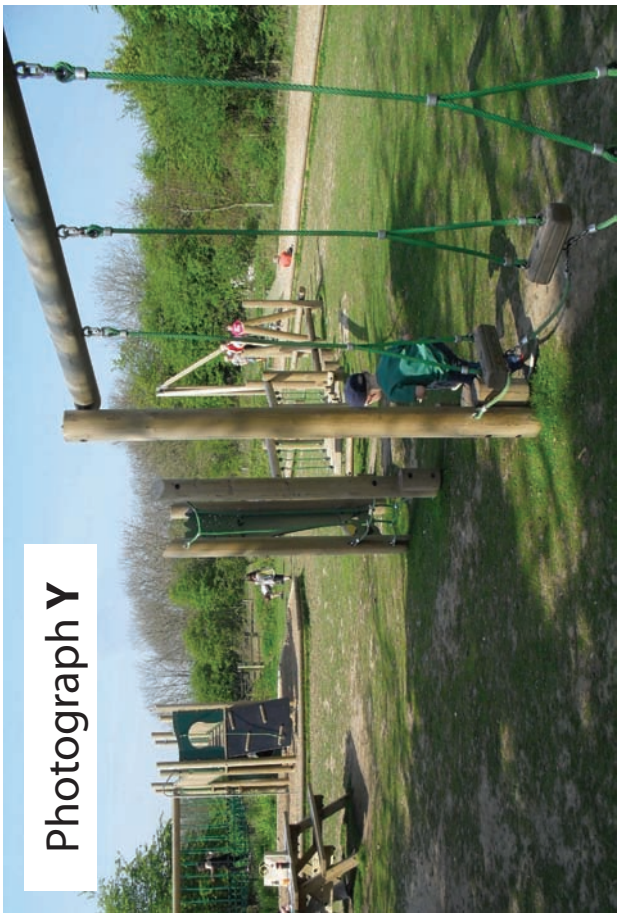

Photograph **Y**

(Source: A. Childe)

**Figure 4b**

## SECTION B – PEOPLE ISSUES

### Topic 5 – A Moving World

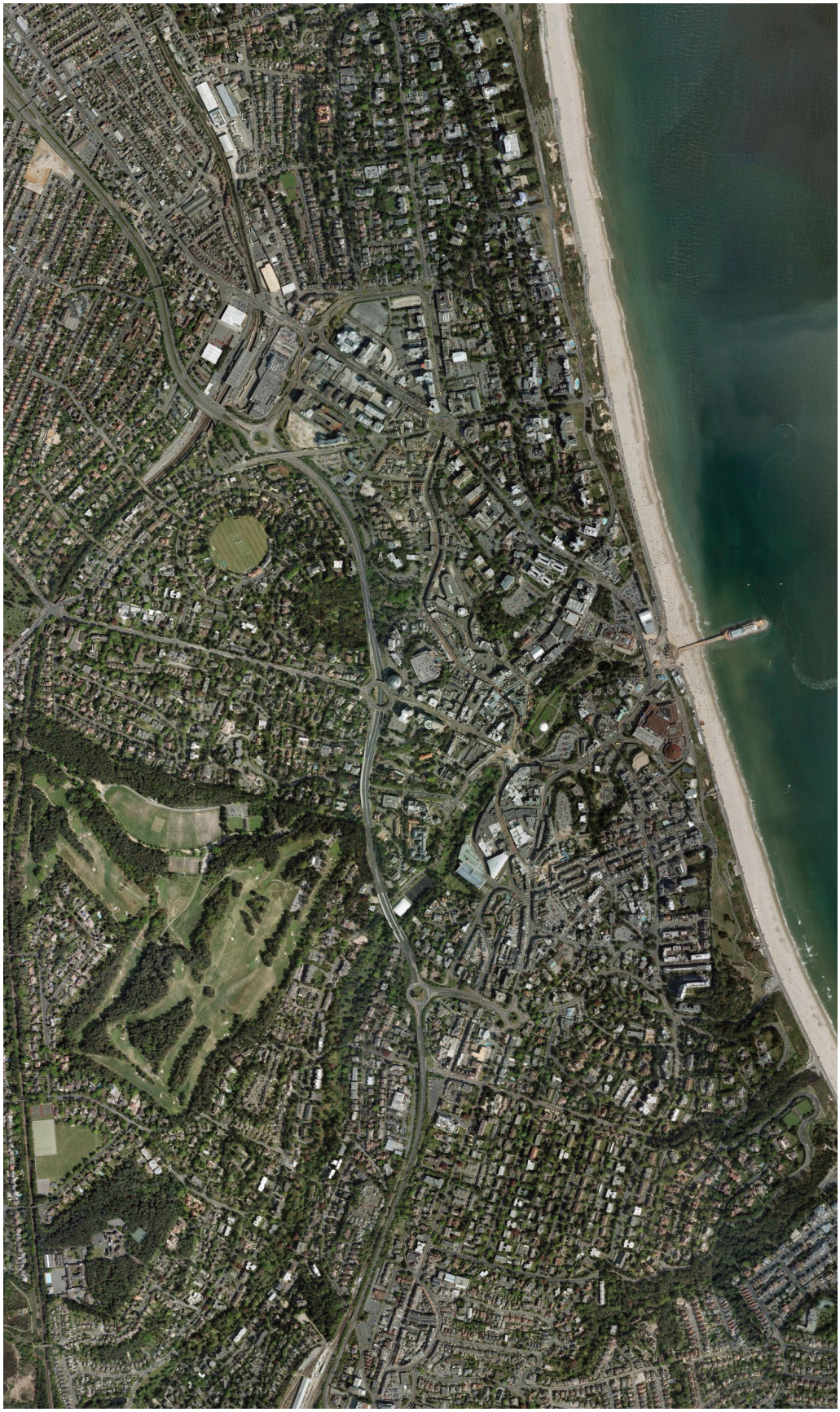

(Source: Google)

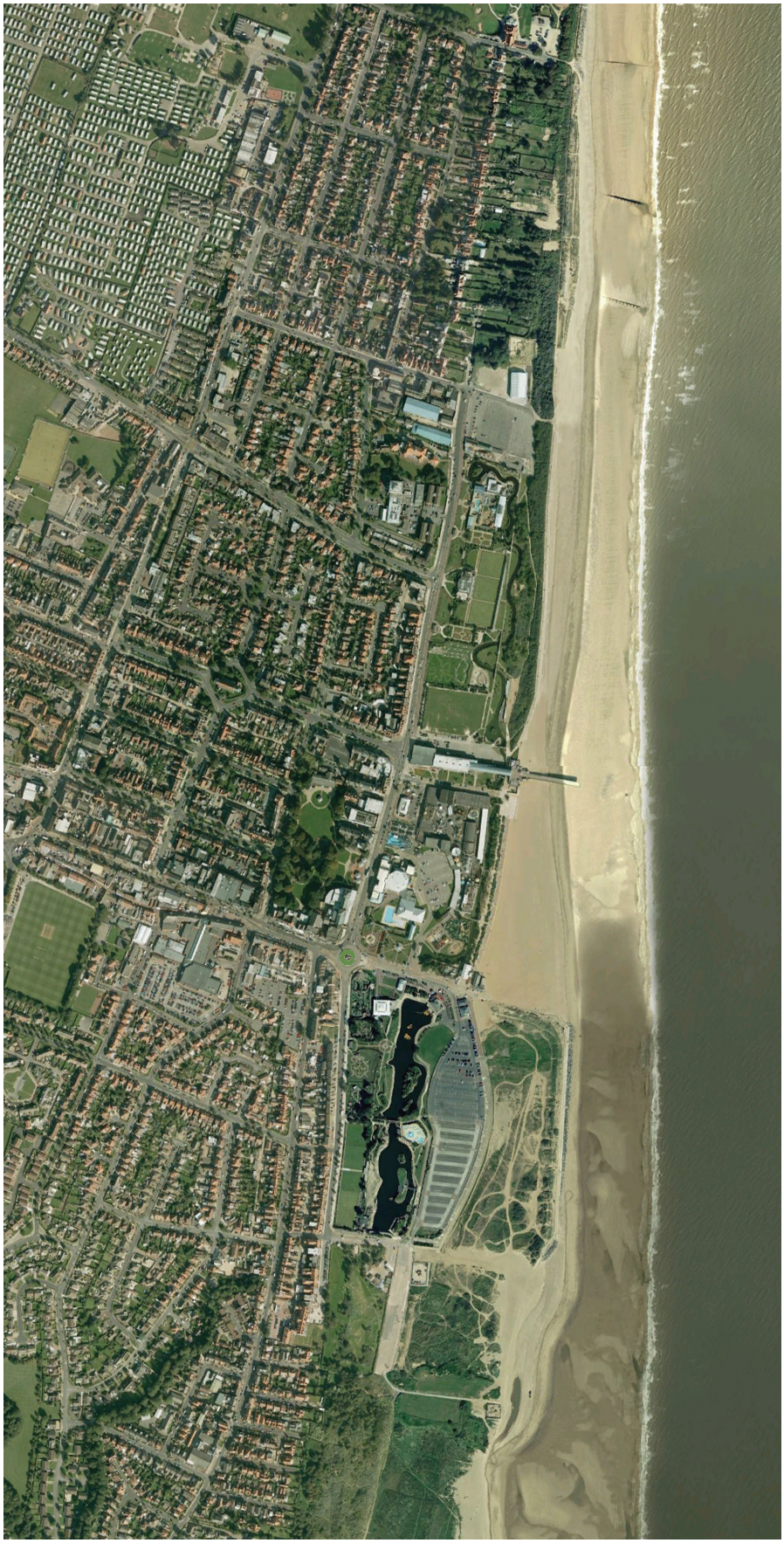

**Figure 5b**

(Source: Google)

**Figure 6b**

**BLANK PAGE**