OCR
RECOGNISING ACHIEVEMENT

H

GENERAL CERTIFICATE OF SECONDARY EDUCATION

ENVIRONMENTAL AND LAND-BASED SCIENCE

B493/02

Management of the Natural Environment
(Higher Tier)

Candidates answer on the question paper

OCR Supplied Materials:
None

Other Materials Required:
- Electronic calculator
- Pencil
- Ruler (cm/mm)

Wednesday 20 May 2009
Afternoon

Duration: 45 minutes

Candidate Forename		Candidate Surname	

Centre Number						Candidate Number				

INSTRUCTIONS TO CANDIDATES

- Write your name clearly in capital letters, your Centre Number and Candidate Number in the boxes above.
- Use black ink. Pencil may be used for graphs and diagrams only.
- Read each question carefully and make sure that you know what you have to do before starting your answer.
- Answer **all** the questions.
- Do **not** write in the bar codes.
- Write your answer to each question in the space provided, however additional paper may be used if necessary.
- There are no separate marks for the quality of written communication, but make sure that your answers are written in clear and well-structured English.

INFORMATION FOR CANDIDATES

- The number of marks is given in brackets **[ ]** at the end of each question or part question.
- The total number of marks for this paper is **36**.
- This document consists of **20** pages. Any blank pages are indicated.

© OCR 2009 [M/103/7720]
DC (CW/SW) 14932/2
OCR is an exempt Charity

Answer **all** the questions.

1 The pictures show four different landscapes.
They are being formed by either by **erosion** or **deposition**.

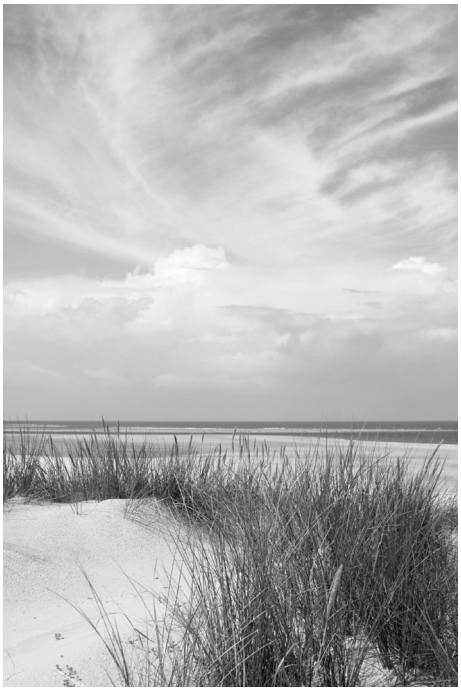

A

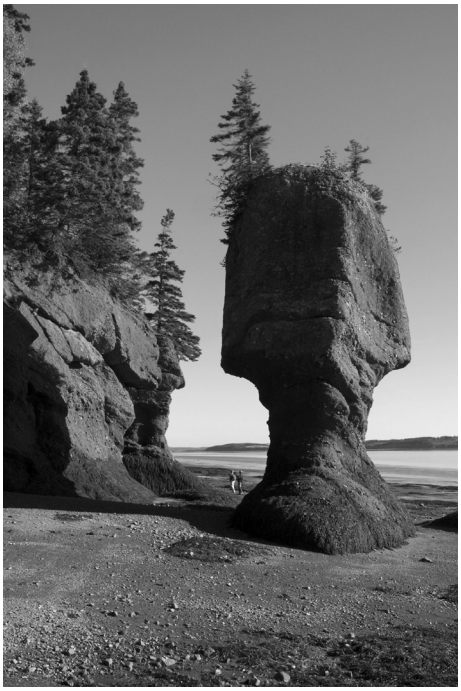

B

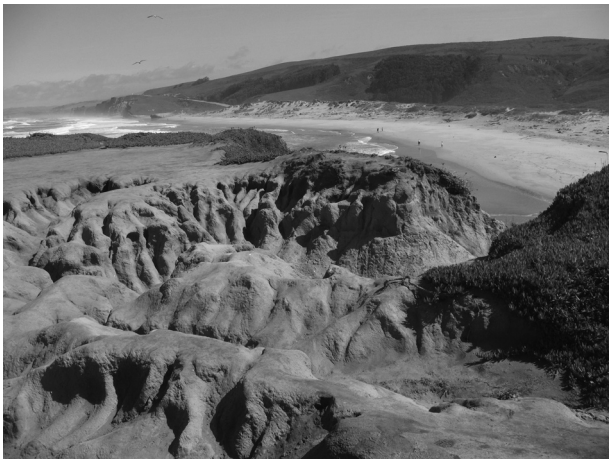

C

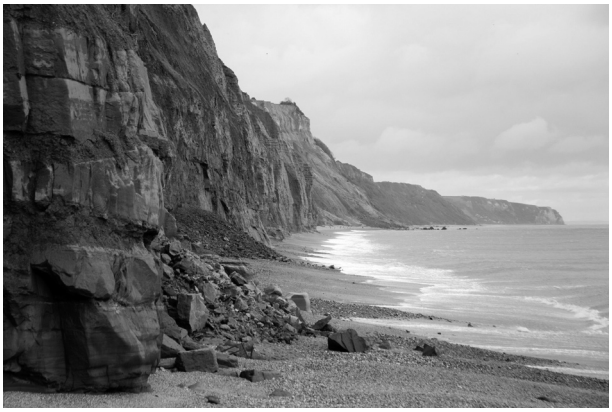

D

Which one of these landscapes is being formed by **deposition**?

Answer **A**, **B**, **C** or **D** ..... **[1]**

© OCR 2009

2 The table is about the features of clay soil and sandy soil.

clay soil	sandy soil

Put the statements about clay soil and sandy soil into the correct column in the table.

cold in Spring

heavy to dig

well aerated

drains quickly

consists of small particles

small air spaces

[3]

© OCR 2009

3 Some people are concerned that the growing of GM crops may affect the wild flowers growing in hedgerows.

What is the most likely reason for their concern?

A Disease from GM plants infects wild flowers.

B Leaves from GM plants shade wild plants.

C Pollen from GM plants pollinates wild flowers.

D Roots from GM plants compete with wild flowers.

Answer **A**, **B**, **C** or **D** ..... **[1]**

4

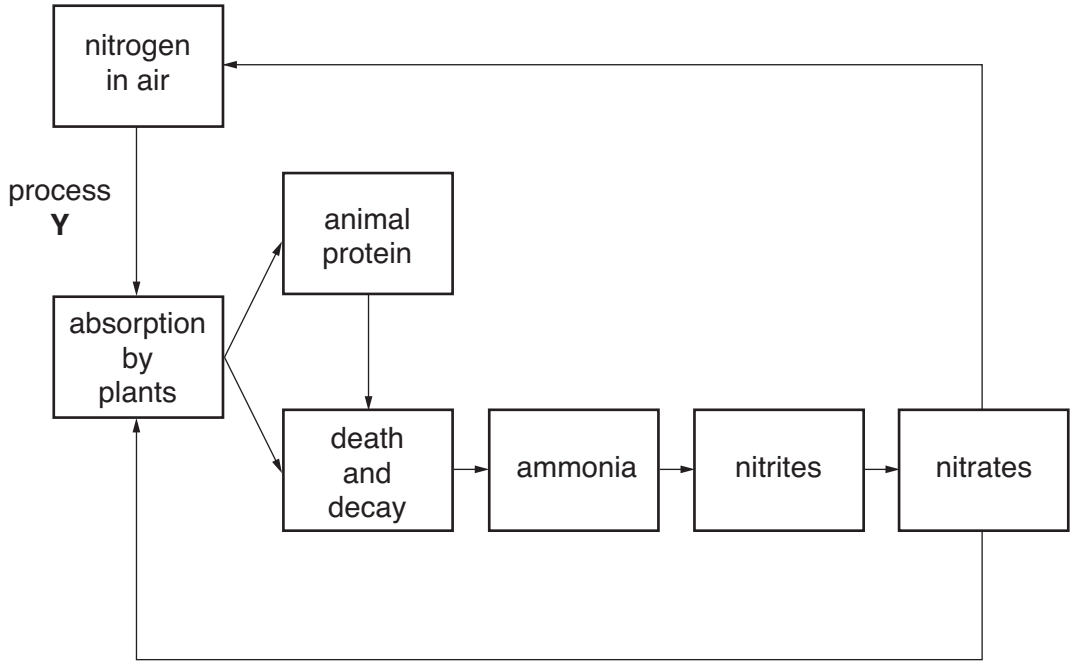

The diagram shows stages in the nitrogen cycle.

What is process **Y**?

A decomposition

B fixation

C nitrification

D respiration

Answer **A**, **B**, **C** or **D** ..... **[1]**

© OCR 2009

5

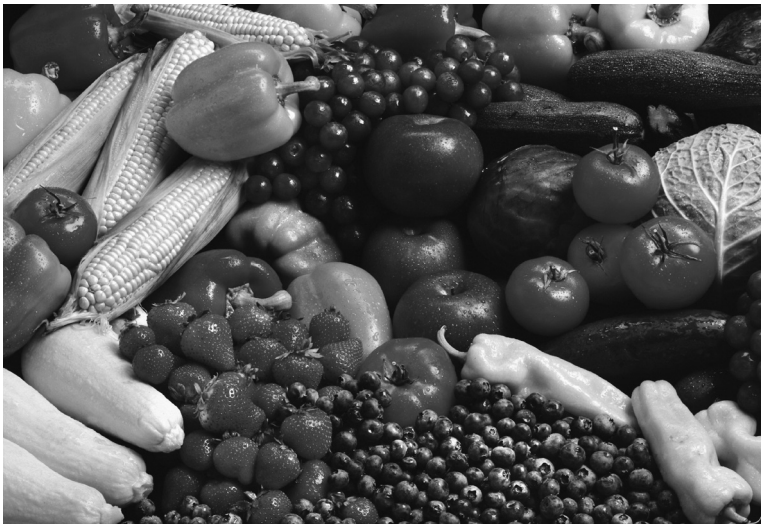

The photograph shows organic vegetables.

Which statement is true for **all** vegetables that are produced as 'organic'?

A They are grown without using fertiliser.

B They are grown without using chemical herbicides.

C They are grown from old natural varieties.

D They are grown in loam soil with a lot of organic matter.

Answer **A**, **B**, **C** or **D** ..... **[1]**

© OCR 2009

6

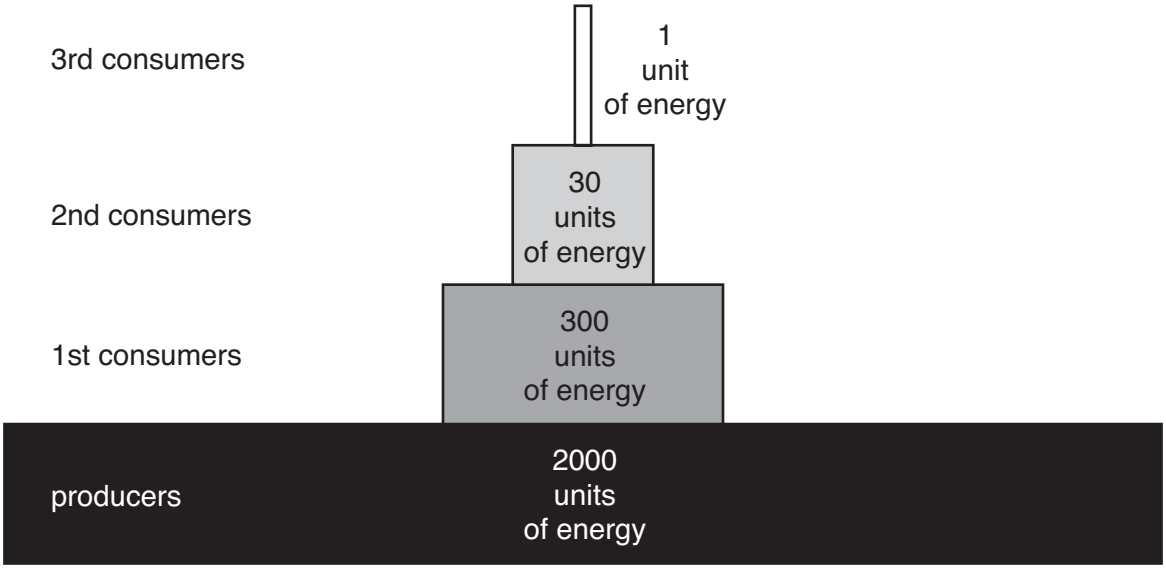

The diagram shows a pyramid of energy.

Choose **two** words from the list below to complete the following sentence.

assimilation

excretion

evaporation

fixation

respiration

Energy is 'lost' at each stage of the food chain through .....

and ..... .

[2]

© OCR 2009

7

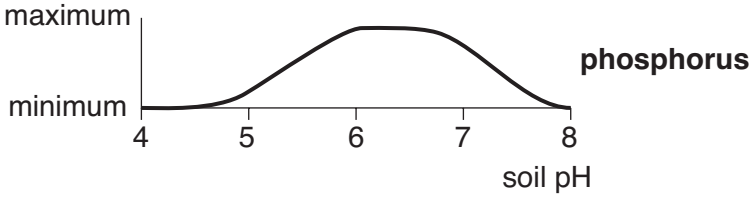

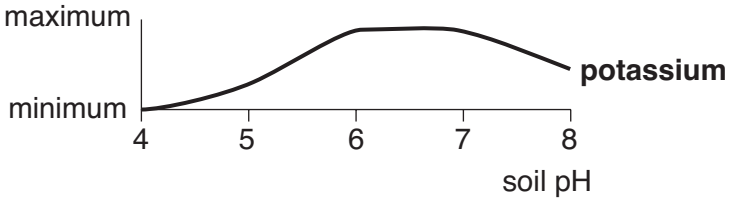

The graphs show how the availability of phosphate ions and potassium ions changes with soil pH.

How would adding lime to a soil of pH 7 affect the availability of phosphate and potassium ions?

A availability of phosphate and potassium ions remains the same

B both phosphate and potassium ions become less available

C both phosphate and potassium ions become more available

D phosphate ions become more available, potassium ions become less available

Answer **A**, **B**, **C** or **D** ..... **[1]**

© OCR 2009

8

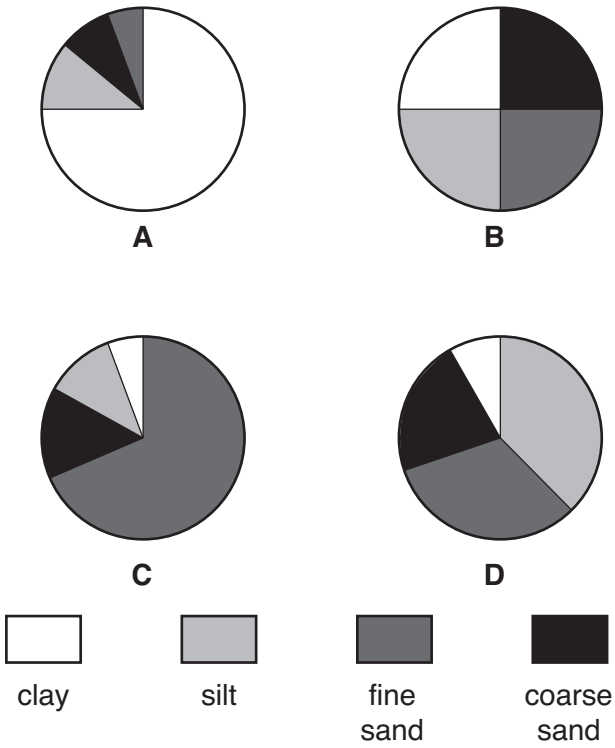

The pie charts show the composition of four soils.

Which pie chart represents a loam soil?

A

B

C

D

Answer **A**, **B**, **C** or **D** ..... **[1]**

© OCR 2009

9

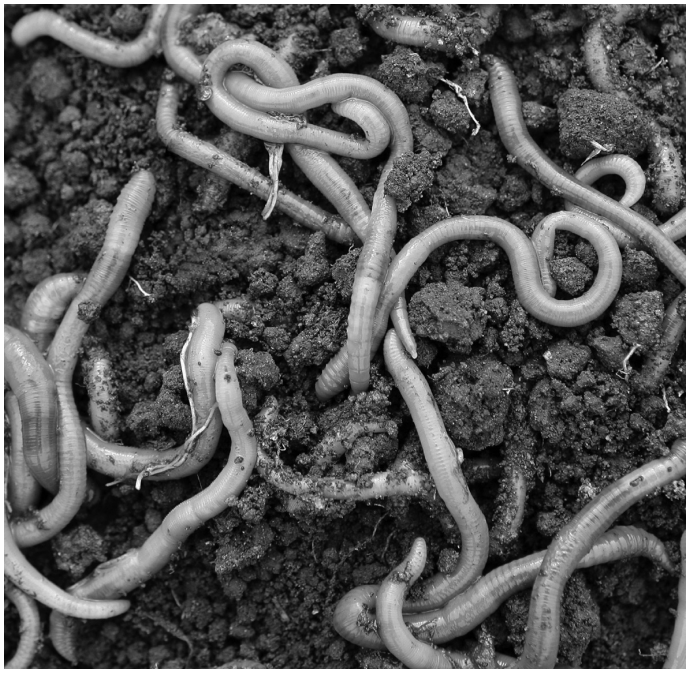

The photograph shows earthworms.

Give **two** ways earthworms help to maintain the soil environment.

1 .....

.....

2 .....

..... **[2]**

© OCR 2009

10

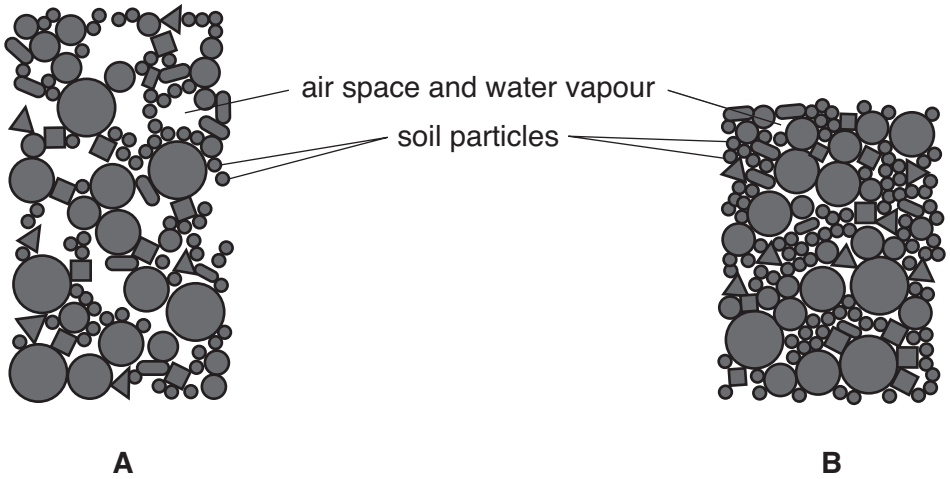

The diagram shows two soil habitats in profile.
Soil in diagram **B** is compacted.
This was caused by the use of heavy farm machinery.

State **two** ways the farmer could reduce compaction of the soil when using heavy machinery.

1 .....

.....

2 .....

..... **[2]**

© OCR 2009

11

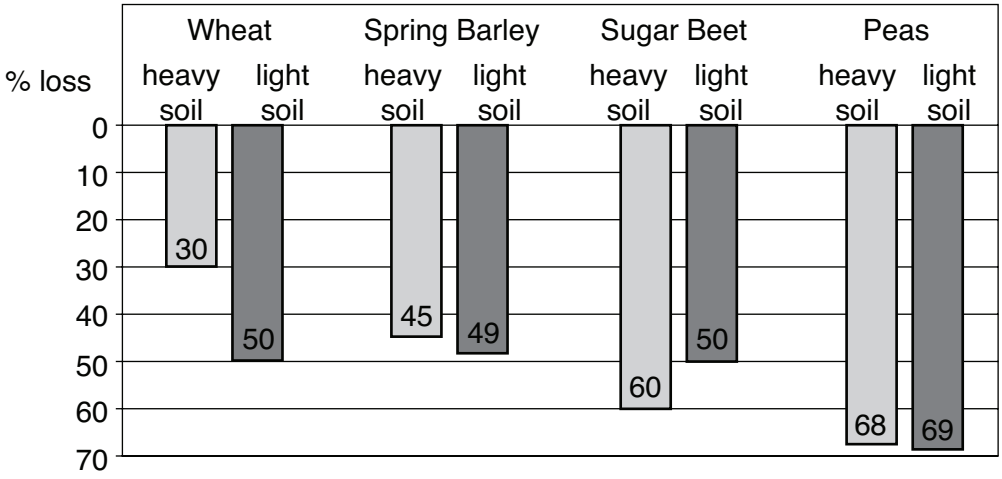

Soil compaction reduces crop yields.
The bar chart compares the percentage loss of yield in four crops when grown in heavy and light compacted soils.

(a) Consider the yield of the four crops in heavy and light soils.
State **two** conclusions the data shows about crop yields in heavy and light soils.

1 .....

.....

2 .....

..... **[2]**

(b) Soil compaction reduces yields most in Peas, a legume crop.

Suggest a reason for this.

.....

..... **[1]**

© OCR 2009

12

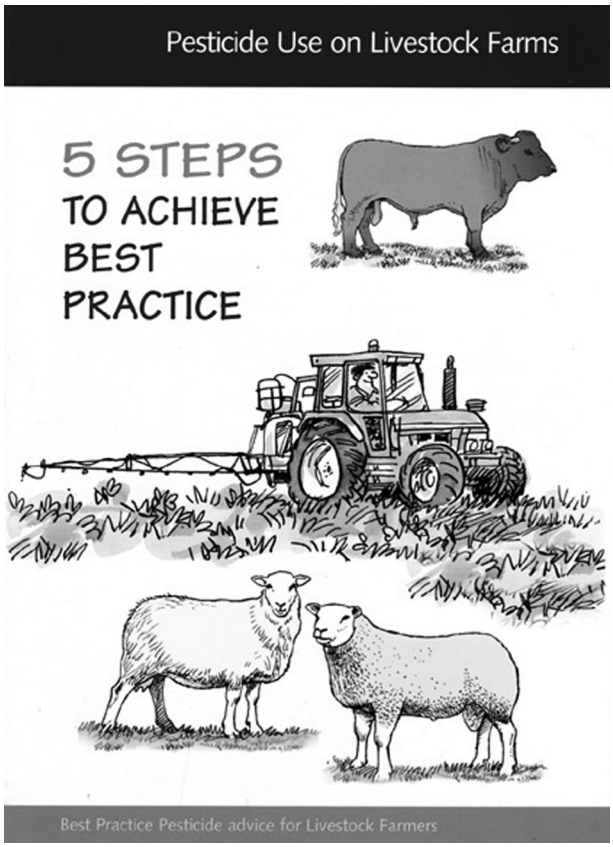

The Government has produced a leaflet to advise on 'best practice' when using pesticides on the farm.

(a) State **two** precautions that can be taken when applying pesticide in order to protect the environment and water courses.

1 .....

.....

2 .....

..... **[2]**

© OCR 2009

(b) Pesticides can be dangerous to people using them.

Suggest **three** different precautions that might be included in a **personal risk** assessment before using the pesticide.

1 .....

.....

2 .....

.....

3 .....

..... **[3]**

13 'Green belts' are the areas of countryside on the edges of large towns.

For fifty years the Government has prevented any building on 'green belt' land to prevent 'urban sprawl'.

There are now proposals to allow building on the 'green belt'.

Explain why this could lead to both local flooding and a lack of water resources.

.....

.....

.....

..... **[2]**

© OCR 2009

14 A school keeps an accident book for use with field trips.
The table shows the number and nature of accidents which happened over several years.

causes of accidents	**levels of injuries sustained**		
	serious	**minor**	**no injury**
poor behaviour	3	19	38
not following instructions	5	15	20
misuse of equipment	12	6	2

(a) What was the **overall** percentage of accidents which resulted in no injury?

..... **[1]**

© OCR 2009

(b)

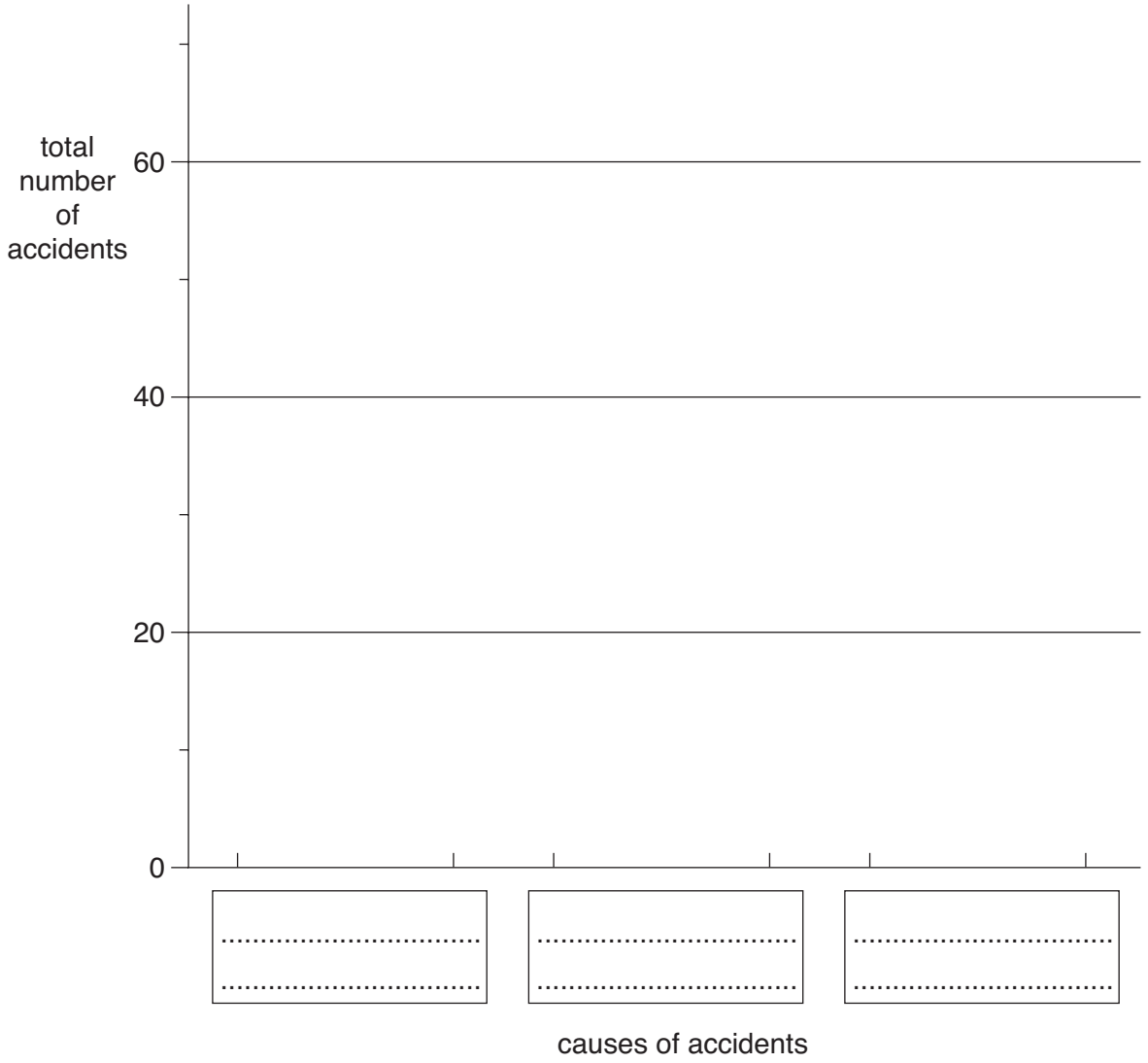

Complete the bar chart to show the total number of accidents that resulted from each cause.

[2]

© OCR 2009

15

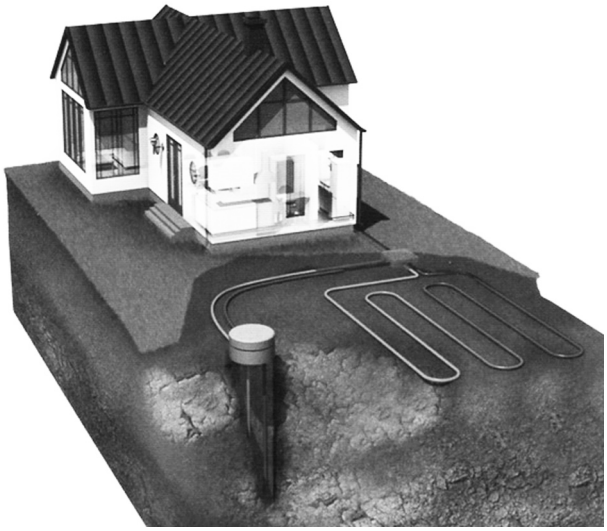

The picture shows a heat pump in front of a house.
A heat pump is a new alternative method of heating a house.
Heat from the soil is taken up by water in underground pipes.
These pipes connect to the house heating system.

Heat pumps are an example of an alternative energy source.

Describe **three** other forms of alternative energy that may be used to produce electricity.

1 .....

.....

2 .....

.....

3 .....

..... **[3]**

© OCR 2009

16 A pesticide used on a crop got into the nearby water course.

Small water organisms and fish were unaffected but large birds, which ate fish, died.

Explain why the pesticide killed the birds but not the fish.

.....

.....

.....

..... **[2]**

© OCR 2009

17

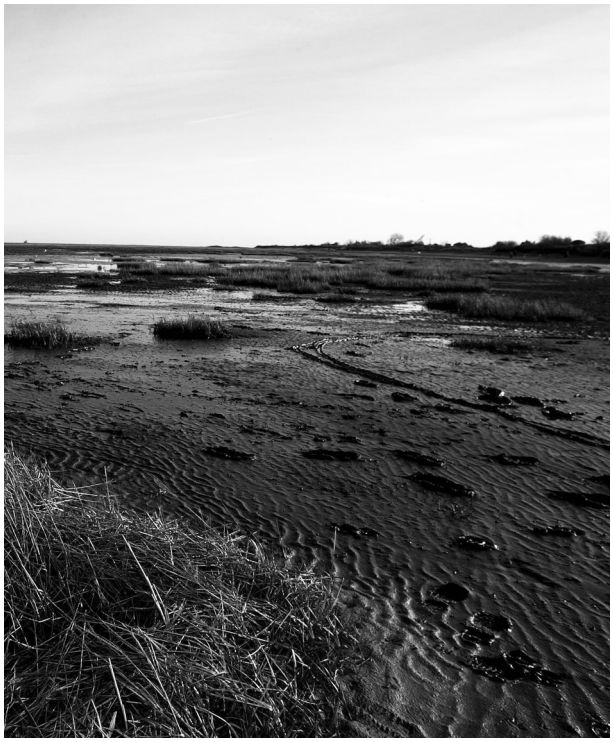

Salt marsh vegetation is spreading in the Humber estuary.
This wetland vegetation is protected under British and EU law.
The vegetation has begun to invade the nearby holiday beaches.

Natural England would like to protect the salt marsh.
Local councillors want to protect the beach.
Imagine you are **either** an official of Natural England **or** a local councillor.
Outline the argument you would use to support your case.

.....

.....

.....

.....

.....

..... **[3]**

END OF QUESTION PAPER

© OCR 2009

BLANK PAGE

PLEASE DO NOT WRITE ON THIS PAGE

© OCR 2009

PLEASE DO NOT WRITE ON THIS PAGE

RECOGNISING ACHIEVEMENT

Copyright Information

OCR is committed to seeking permission to reproduce all third-party content that it uses in its assessment materials. OCR has attempted to identify and contact all copyright holders whose work is used in this paper. To avoid the issue of disclosure of answer-related information to candidates, all copyright acknowledgements are reproduced in the OCR Copyright Acknowledgements Booklet. This is produced for each series of examinations, is given to all schools that receive assessment material and is freely available to download from our public website (www.ocr.org.uk) after the live examination series.

If OCR has unwittingly failed to correctly acknowledge or clear any third-party content in this assessment material, OCR will be happy to correct its mistake at the earliest possible opportunity.

For queries or further information please contact the Copyright Team, First Floor, 9 Hills Road, Cambridge CB2 1PB.

OCR is part of the Cambridge Assessment Group; Cambridge Assessment is the brand name of University of Cambridge Local Examinations Syndicate (UCLES), which is itself a department of the University of Cambridge.

© OCR 2009