OCR
RECOGNISING ACHIEVEMENT

**GCSE**

# ADDITIONAL APPLIED SCIENCE A

**F** **A324/01**

AP1 Life Care

**Specimen Paper**

45 mins

Candidates answer on the question paper:
Additional materials: ruler (cm/mm), calculator

| Candidate Name | |
|---|---|

| Centre Number | | | | | | Candidate Number | | | | |
|---|---|---|---|---|---|---|---|---|---|---|

**TIME** 45 mins

## INSTRUCTIONS TO CANDIDATES

- Write your name, centre number and candidate number in the boxes above.
- Answer **all** the questions.
- Write your answers on the dotted lines unless the question says otherwise.
- Use blue or black ink. Pencil may be used for graphs and diagrams only.
- Read each question carefully and make sure you know what you have to do before starting your answer.
- There is a space after most questions. Use it to do your working. In many questions marks will be given for a correct method even if the answer is incorrect.
- Do not write in the bar code. Do not write in the grey area between the pages.
- DO NOT WRITE IN THE AREA OUTSIDE THE BOX BORDERING EACH PAGE. ANY WRITING IN THIS AREA WILL NOT BE MARKED.

## INFORMATION FOR CANDIDATES

- The number of marks is given in brackets [ ] at the end of each question or part question.
- The total number of marks for this paper is **36.**

**This specimen paper consists of 20 printed pages.**

© OCR 2005

Registered Charity Number: 1066969

**BLANK PAGE**

**Answer all questions.**

**1.**

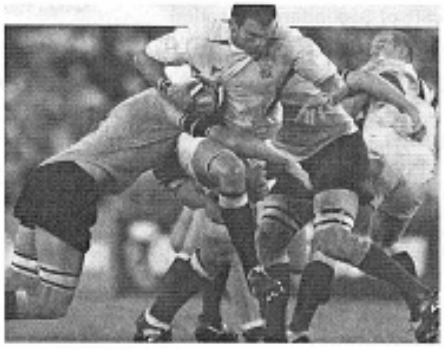

Johnny is injured whilst playing rugby.

The Sunday Times ©

The physiotherapist says that Johnny has damaged a leg muscle.

The physiotherapist carries out treatment on the injured muscle straight away.

The stages of treatment are shown below.

They are in the wrong order.

**A** Compression

**B** Ice

**C** Elevation

**D** Rest

**(a)** Fill in the boxes to show the right order. The first one has been done for you.

| | | | |
|---|---|---|---|
| **D** | | | |

[2]

**(b)** When the swelling stops, Johnny is told to do some exercises.

Describe a set of exercises Johnny can carry out to help his injured muscles.

.....

.....

.....

.....[2]

[Total: 4]

**2.**

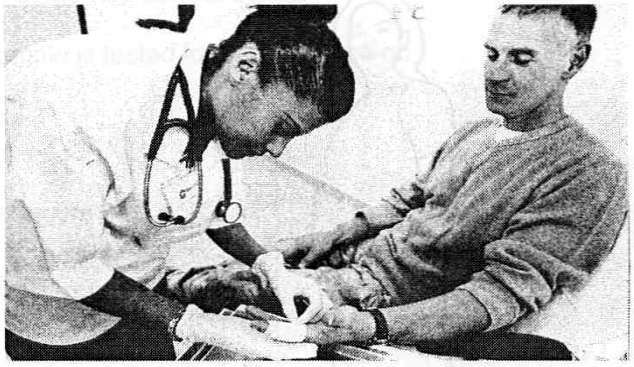

In October 2003, the government introduced private casualty departments.

**cost of the cure**

| sprained ankle | | general treatments | | cut hand | | fainting | |
|---|---|---|---|---|---|---|---|
| consultation/ examination | £29 | consultation/ examination | £29 | tetanus injection | £10 | blood tests, antibiotics and consultation | £73 |
| compression bandage | £10 | physiotherapy | £29 | stitches | £25 | | |
| rental of crutches | £10 | health screening | £29 | dressing | £20 | **chest infection** | |
| refundable deposit | £10 | | | | | consultation, medication | £48 |

**(a)** Mr Clark has cut his finger.

The injury needs stitches and the wound is dressed.

He is given a tetanus injection.

Calculate the cost of Mr Clark's treatment.

You must show how you worked out your answer.

.....

.....[2]

**(b)** Mr Clark could have received this treatment free of charge.

Write down one organisation that would have offered Mr Clark free treatment.

.....[1]

**(c)** Several people help in the treatment of injuries.

Write down the job title of one of these people and describe what their job involves.

**(i)** Job title.....[1]

**(ii)** Job description.....

.....

.....[2]

[Total: 6]

**3.**

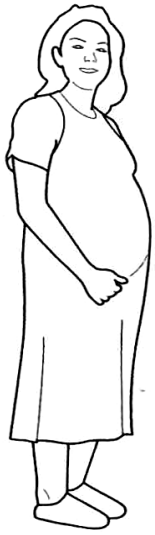

Sharon is pregnant.

**(a)** Her midwife needs to check her health by carrying out some observations.

The lists show what is measured and the equipment used.

Draw a straight line from each **observation** to the **equipment used.**

| **Observation** | **Equipment used** |
|---|---|
| | sphygmomanometer |
| temperature | |
| | meter rule |
| pulse rate | |
| | Clinical thermometer |
| Blood pressure | |
| | Stop watch |

[3]

**(b)** During her pregnancy, Sharon will need to visit her midwife several times.

Explain why.

.....

.....[1]

**(c)** Sharon needs to give a urine sample so the midwife can carry out some tests.

Put ticks (✓) in the **two** correct boxes.

The urine sample is tested for the presence of:

| | |
|---|---|
| acid | |
| blood pressure | |
| glucose | |
| protein | |
| urea | |

[2]

**(d)**

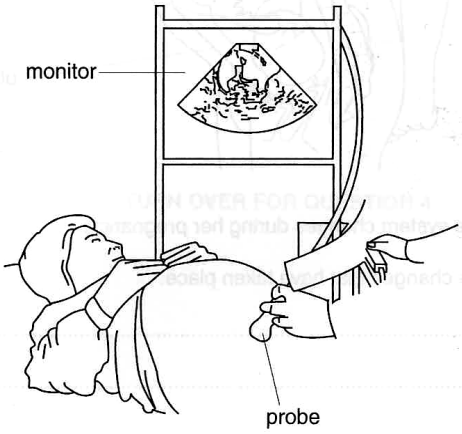

Sharon visits her hospital for an ultrasound scan.

**(i)** Suggest **one** reason why Sharon needs to have an ultrasound scan.

.....

.....[1]

**(ii)** Suggest why Sharon should not have an X-ray taken.

.....

.....[1]

**(e)**

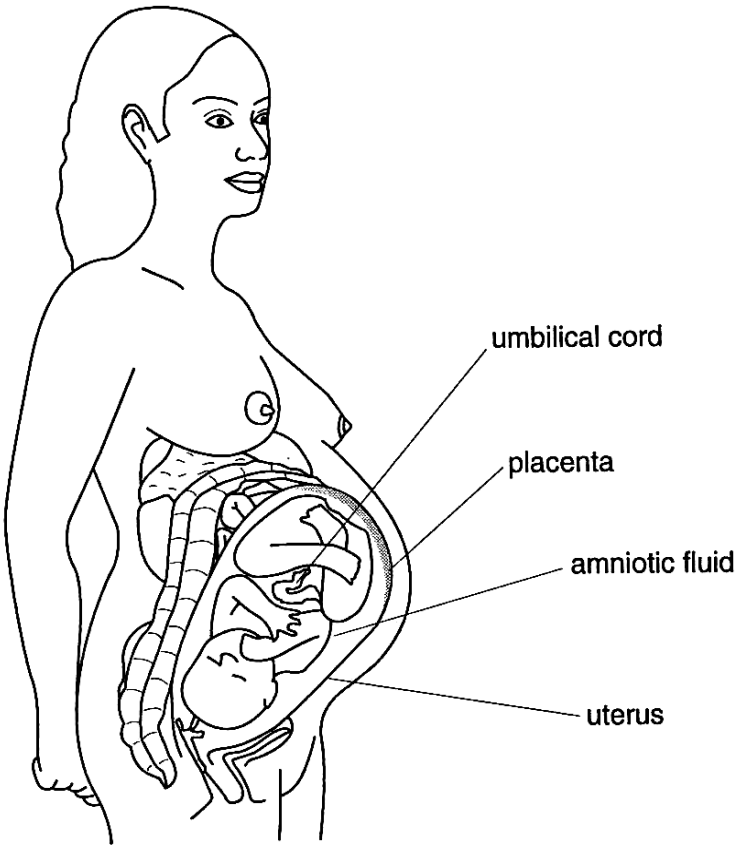

The diagram shows Sharon's reproductive system and fetus.

Sharon's reproductive system changes during her pregnancy.

Describe **three** of the changes that have taken place.

1 .....

.....

2 .....

.....

3 .....

.....[3]

[Total: 11]

**4.** Ruth fell down a hole and injured her arm.

She is taken to the accident and emergency unit.

**(a)** A nurse asks Ruth some questions.

The nurse has a good medical knowledge but he also needs other skills to help him assess the problem.

Describe one **other** skill this nurse must have to enable him to carry out his job.

.....

.....[1]

**(b)** Ruth is kept waiting whilst other people are rushed in before her.

Suggest why other people would be treated before Ruth.

.....

.....[1]

**(c)**

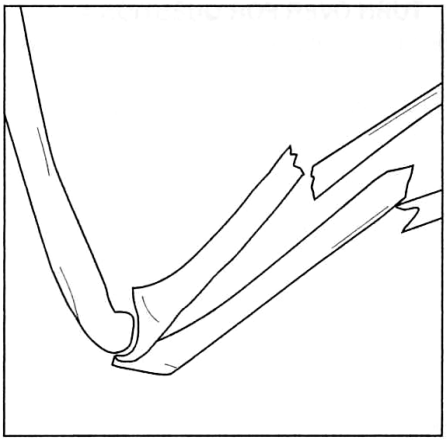

Ruth is taken for an X-ray.

This X-ray shows the damage to Ruth's arm.

Describe what is wrong with Ruth's arm.

.....

.....[1]

**(d)**

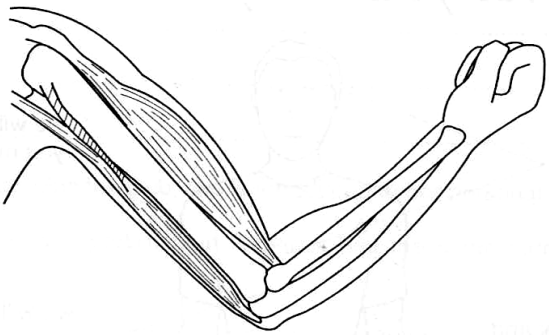

The doctor drew a diagram of Ruth's arm to explain the problem.

Add labels to the diagram to show the **humerus** and **radius**.

[2]

**(e)** The doctor explains that Ruth has also damaged the ligaments and tendons.

Describe the difference between ligaments and tendons.

.....

.....

.....

.....[2]

[Total: 7]

**5.**

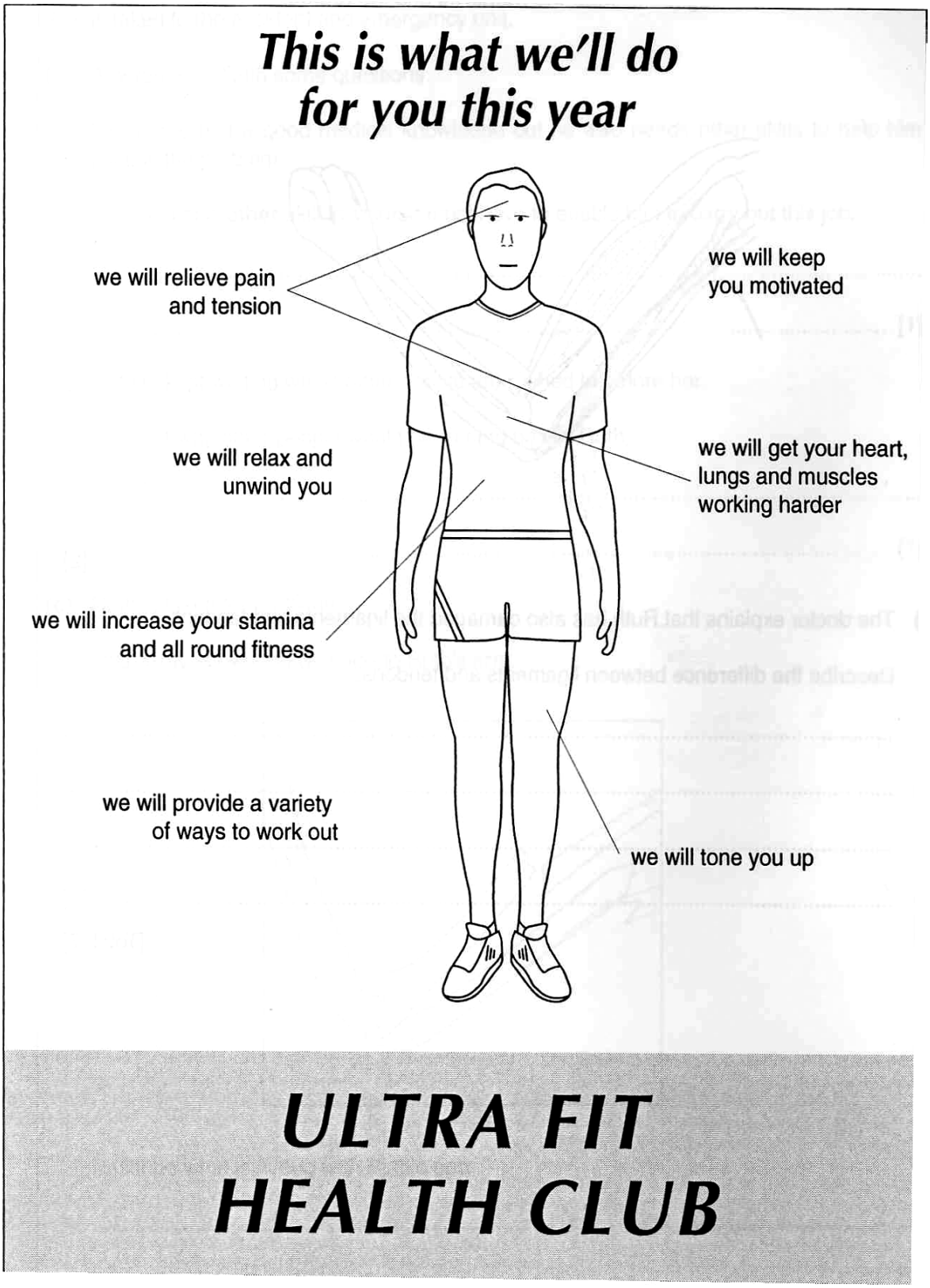

Rebecca received this leaflet from a Health and Fitness Club.

Rebecca thinks the best reason for joining would be to get her heart, lungs and muscles working harder.

**(a)** Explain why this will be good for Rebecca.

.....

.....

.....

.....[2]

**(b)** When Rebecca joins the club, she is introduced to her personal trainer.

Suggest why it is important that Rebecca has the same trainer during her training programme.

.....

.....[1]

**(c)** Rebecca fills in a questionnaire. She is surprised to see questions about her family medical history and the number of cigarettes she smokes each day.

Explain why the club needs this information.

**(i)** family medical history .....

.....

.....

.....[1]

**(ii)** number of cigarettes smoked each day .....

.....

.....

.....[1]

**(d)** The trainer needs to calculate Rebecca's body mass index.

**(i)** What **two** measurements will the trainer need, in order to calculate Rebecca's body mass index?

.....

.....[2]

**(ii)** Describe what the body mass index is used for.

.....

.....[1]

[Total: 8]

**BLANK PAGE**

**BLANK PAGE**

OCR
RECOGNISING ACHIEVEMENT

**GCSE**

# ADDITIONAL APPLIED SCIENCE A

**F** **A324/01**

AP1 Life Care

**Specimen Mark Scheme**

45 mins

Maximum mark for this paper is [36]

**This specimen mark scheme consists of 4 printed pages.**

© OCR 2005 Registered Charity Number: 1066969

| Question Number | Answer | Max Mark |
|---|---|---|
| 1(a) | B somewhere before A;<br>A somewhere before C;<br>B A C = 2 marks | [2] |
| 1(b) | simple stretching routines;<br>to regain mobility;<br>then gradual introduction to aerobic exercising;<br>(1 mark for brief, vague answer,<br>**2 marks for more detailed answer.)** | [2] |
| | **Total marks** | [4] |
| 2(a) | stitches £25<br>dressing £20<br>tetanus injection £10<br><br>25 + 20 + 10 = ;<br>£55<br><br>**full marks for correct answer without working. Accept inclusion of £29 for consultation £84** | [2] |
| 2(b) | Any one from:<br>hospital; accident and emergency dept; walk in centre; doctor's surgery<br>**Accept NHS** | [1] |
| 2(c)i | nurse; doctor; junior doctor; general practitioner (GP); paramedic; | [1] |
| 2(c)ii | job description suited to that stated in (c).i<br>**(if no response to (c).i. accept description of medical staff)**<br>**(1 mark for brief, vague answer,2 marks for more detailed answer.)** | [2] |
| | **Total marks** | [6] |

| | | |
|---|---|---|
| **3(a)** | 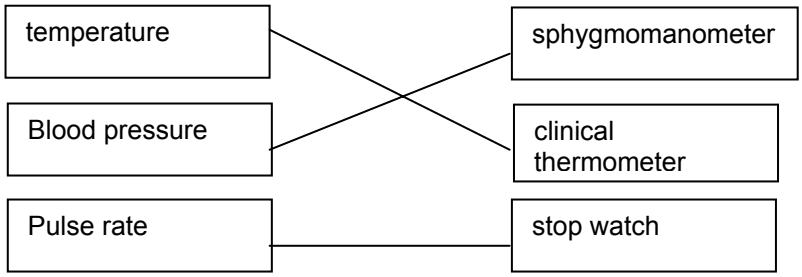 | **[3]** |
| **3(b)** | monitor progress of baby;<br>monitor Sharon's progress;<br>develop midwife-client relationship;<br>midwife will know when something is wrong; **(Accept any reasonable attempt)** | **[1]** |
| **3(c)** | Tick in 3rd and 4th boxes<br>glucose;<br>protein; | **[2]** |
| **3(d)i** | Any one from:<br>check on growth/development of baby/fetus;<br>take measurements of baby's size; | **[1]** |
| **3(d)ii** | X-rays would damage/harm the baby/fetus | **[1]** |
| **3(e)** | Any three from:<br>uterus stretched;<br>placenta developed;<br>umbilical cord developed;<br>amniotic fluid present;<br>ovaries stopped producing ova;<br>breasts enlarge/breast with milk | **[3]** |
| | **Total marks** | **[11]** |
| **4(a)** | Any one from:<br>communication; patience; tact; trust; **(Accept any reasonable attempt)** | **[1]** |
| **4(b)** | their condition may be more life threatening;<br>younger children in pain; | **[1]** |
| **4(c)** | description of broken arm | **[1]** |
| **4(d)** | humerus labelled correctly;<br>radius labelled correctly; | **[2]** |
| **4(e)** | ligaments hold bones together;<br>tendons attach muscle to bone; | **[2]** |
| | **Total marks** | **[7]** |

| | | |
|---|---|---|
| **5(a)** | improve circulation;<br>strengthen heart muscles;<br>strengthen muscles;<br>increase stamina;<br>improve general health; | **[2]** |
| **5(b)** | trainer can monitor progress;<br>be familiar with any health problems;can change exercise routines to suit Rebecca's progress; | |
| **5(c)i** | to be aware of any inherited medical conditions;<br>that may affect Rebecca's health;<br>that may affect Rebecca's ability to use some of the machines/exercise routines; | **[1]** |
| **5(c)ii** | smoking will affect health;<br>adapted version of exercise programme needed;<br>more monitoring of progress will be needed;<br>some routines may not be suitable; | **[1]** |
| **5(d)i** | body mass (in kg);<br>Height (in m); | **[1]** |
| **5(d)ii** | Any one from<br>BMI provides a good range of acceptable weights;<br>provides a reliable comparison of weight conditions;<br>to check to see if overweight; | **[2]**<br><br><br>**[1]** |
| | **Total marks** | **[8]** |
| | **Overall marks** | **[36]** |