StudentBounty.com

**Q.1 – Q.20 Carry One Mark Each.**

1. The rank of the matrix

$$\begin{bmatrix} 1 & 1 & 1 \\ 1 & -1 & 0 \\ 1 & 1 & 1 \end{bmatrix} \text{ is:}$$

(A) 0
(B) 1
(C) 2
(D) 3

2. $\nabla \times \nabla \times P$, where $P$ is a vector, is equal to

(A) $P \times \nabla \times P - \nabla^2 P$
(B) $\nabla^2 P + \nabla(\nabla \bullet P)$
(C) $\nabla^2 P + \nabla \times P$
(D) $\nabla(\nabla \bullet P) - \nabla^2 P$

GATE Forum

3. $\iint (\nabla \times P) \bullet ds$, where $P$ is a vector, is equal to

(A) $\oint P \bullet dl$
(B) $\oint \nabla \times \nabla \times P \bullet dl$
(C) $\oint \nabla \times P \bullet dl$
(D) $\iiint \nabla \bullet P dv$

4. A probability density function is of the form

$$p(x) = Ke^{-\alpha|x|}, x \in (-\infty, \infty).$$

The value of $K$ is

(A) 0.5
(B) 1
(C) 0.5α
(D) α

5. A solution for the differential equation

$$\dot{x}(t) + 2x(t) = \delta(t)$$

with initial condition $x(0-) = 0$ is:

Join **All India Mock GATE Classroom Test Series - 2007** conducted by GATE Forum in over 25 cities all over India. Question Papers including section tests and full tests are designed by IISc alumni according to the latest syllabus. Percentile, All India Rank, interaction with IISc alumni in our online discussion forums, and more. For more details, visit

www.StudentBounty.com
Homework Help & Pastpapers

StudentBounty.com

(A) $e^{-2t}u(t)$

(B) $e^{2t}u(t)$

(C) $e^{-t}u(t)$

(D) $e^{t}u(t)$

6. A low-pass filter having a frequency response $H(j\omega) = A(\omega)e^{j\phi(\omega)}$ does not produce any phase distortion if

(A) $A(\omega) = C\omega^2, \phi(\omega) = k\omega^3$

(B) $A(\omega) = C\omega^2, \phi(\omega) = k\omega$

(C) $A(\omega) = C\omega, \phi(\omega) = k\omega^2$

(D) $A(\omega) = C,\ \phi(\omega) = k\omega^{-1}$

7. The values of voltage $(V_D)$ across a tunnel-diode corresponding to peak and valley currents are $V_P$ and $V_V$ respectively. The range of tunnel-diode voltage $V_D$ for which the slope of its $I - V_D$ characteristics is negative would be

(A) $V_D < 0$

(B) $0 \le V_D < V_P$

(C) $V_P \le V_D < V_V$

(D) $V_D \ge V_V$

8. The concentration of minority carriers in an extrinsic semiconductor under equilibrium is:

(A) directly proportional to the doping concentration

(B) inversely proportional to the doping concentration

(C) directly proportional to the intrinsic concentration

(D) inversely proportional to the intrinsic concentration

9. Under low level injection assumption, the injected minority carrier current for an extrinsic semiconductor is essentially the

(A) diffusion current

(B) drift current

(C) recombination current

(D) induced current

Join **All India Mock GATE Classroom Test Series - 2007** conducted by GATE Forum in over 25 cities all over India. Question Papers including section tests and full tests are designed by IISc alumni according to the latest syllabus. Percentile, All India Rank, interaction with IISc alumni in our online discussion forums, and more. For more details, visit

www.StudentBounty.com
Homework Help & Pastpapers

StudentBounty.com

10. The phenomenon known as "Early Effect" in a bipolar transistor refers reduction of the effective base-width caused by
    (A) electron-hole recombination at the base
    (B) the reverse biasing of the base-collector junction
    (C) the forward biasing of emitter-base junction
    (D) the early removal of stored base charge during saturation-to-cutoff switching.

11. The input impedance $(Z_i)$ and the output impedance $(Z_0)$ of an ideal trans-conductance (voltage controlled current source) amplifier are
    (A) $Z_i = 0, Z_0 = 0$
    (B) $Z_i = 0, Z_0 = \infty$
    (C) $Z_i = \infty, Z_0 = 0$
    (D) $Z_i = \infty, Z_0 = \infty$

12. An n-channel depletion MOSFET has following two points on its $I_D - V_{GS}$ curve:
    (i) $V_{GS} = 0$ at $I_D = 12mA$ and
    (ii) $V_{GS} = -6$ Volts at $I_D = 0$
    Which of the following Q-points will give the highest trans-conductance gain for small signals?
    (A) $V_{GS} = -6$ Volts
    (B) $V_{GS} = -3$ Volts
    (C) $V_{GS} = 0$ Volts
    (D) $V_{GS} = 3$ Volts

13. The number of product terms in the minimized sum-of-product expression obtained through the following K-map is (where "d" denotes don't care states)

| | | | |
|---|---|---|---|
| 1 | 0 | 0 | 1 |
| 0 | d | 0 | 0 |
| 0 | 0 | d | 1 |
| 1 | 0 | 0 | 1 |

    (A) 2
    (B) 3
    (C) 4
    (D) 5

Join **All India Mock GATE Classroom Test Series - 2007** conducted by GATE Forum in over 25 cities all over India. Question Papers including section tests and full tests are designed by IISc alumni according to the latest syllabus. Percentile, All India Rank, interaction with IISc alumni in our online discussion forums, and more. For more details, visit

www.StudentBounty.com
Homework Help & Pastpapers

StudentBounty.com

14. Let $x(t) \leftrightarrow X(j\omega)$ be Fourier Transform pair. The Fourier Transform of the sig $x(5t-3)$ in terms of $X(j\omega)$ is given as

(A) $\frac{1}{5}e^{-\frac{j3\omega}{5}}X\left(\frac{j\omega}{5}\right)$

(B) $\frac{1}{5}e^{\frac{j3\omega}{5}}X\left(\frac{j\omega}{5}\right)$

(C) $\frac{1}{5}e^{-j3\omega}X\left(\frac{j\omega}{5}\right)$

(D) $\frac{1}{5}e^{j3\omega}X\left(\frac{j\omega}{5}\right)$

15. The Dirac delta function $\delta(t)$ is defined as

(A) $\delta(t) = \begin{cases} 1 & t = 0 \\ 0 & \text{otherwise} \end{cases}$

(B) $\delta(t) = \begin{cases} \infty & t = 0 \\ 0 & \text{otherwise} \end{cases}$

(C) $\delta(t) = \begin{cases} 1 & t = 0 \\ 0 & \text{otherwise} \end{cases}$ and $\int_{-\infty}^{\infty} \delta(t)\,dt = 1$

(D) $\delta(t) = \begin{cases} \infty & t = 0 \\ 0 & \text{otherwise} \end{cases}$ and $\int_{-\infty}^{\infty} \delta(t)\,dt = 1$

16. If the region of convergence of $x_1[n] + x_2[n]$ is $\frac{1}{3} < |z| < \frac{2}{3}$, then the region of convergence of $x_n[n] - x_2[n]$ includes

(A) $\frac{1}{3} < |z| < 3$

(B) $\frac{2}{3} < |z| < 3$

(C) $\frac{3}{2} < |z| < 3$

(D) $\frac{1}{3} < |z| < \frac{2}{3}$

17. The open-loop transfer function of a unity-gain feedback control system is given by

Join **All India Mock GATE Classroom Test Series - 2007** conducted by GATE Forum in over 25 cities all over India. Question Papers including section tests and full tests are designed by IISc alumni according to the latest syllabus. Percentile, All India Rank, interaction with IISc alumni in our online discussion forums, and more. For more details, visit

www.StudentBounty.com
Homework Help & Pastpapers

StudentBounty.com

$$G(s) = \frac{K}{(s+1)(s+2)}.$$

The gain margin of the system in dB is given by

(A) 0

(B) 1

(C) 20

(D) ∞

18.

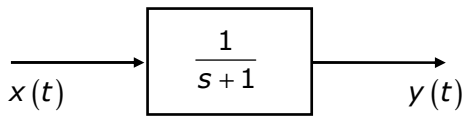

In the system shown below, $x(t) = (\sin t)u(t)$. In steady-sate, the response $y(t)$ will be:

(A) $\frac{1}{\sqrt{2}}\sin\left(t - \frac{\pi}{4}\right)$

(B) $\frac{1}{\sqrt{2}}\sin\left(t + \frac{\pi}{4}\right)$

(C) $\frac{1}{\sqrt{2}}e^{-t}\sin t$

(D) $\sin t - \cos t$

19. The electric field of an electromagnetic wave propagating in the positive z-direction is given by

$$E = \hat{a}_x \sin(\omega t - \beta z) + \hat{a}_y \sin\left(\omega t - \beta z + \frac{\pi}{2}\right).$$

The wave is

(A) linearly polarized in the z-direction

(B) elliptically polarized

(C) left-hand circularly polarized

(D) right-hand circularly polarized

20. A transmission line is feeding 1 Watt of power to a horn antenna having a gain of 10 dB. The antenna is matched to the transmission line. The total power radiated by the horn antenna into the free-space is:

(A) 10 Watts

Join **All India Mock GATE Classroom Test Series - 2007** conducted by GATE Forum in over 25 cities all over India. Question Papers including section tests and full tests are designed by IISc alumni according to the latest syllabus. Percentile, All India Rank, interaction with IISc alumni in our online discussion forums, and more. For more details, visit

www.StudentBounty.com
Homework Help & Pastpapers

StudentBounty.com

(B) 1 Watt
(C) 0.1 Watt
(D) 0.01 Watt

21. The eigenvalues and the corresponding eigenvectors of a $2 \times 2$ matrix are given by

| Eigenvalue | Eigenvector |
|---|---|
| $\lambda_1 = 8$ | $v_1 = \begin{bmatrix} 1 \\ 1 \end{bmatrix}$ |
| $\lambda_2 = 4$ | $v_2 = \begin{bmatrix} 1 \\ -1 \end{bmatrix}$ |

The matrix is:

(A) $\begin{bmatrix} 6 & 2 \\ 2 & 6 \end{bmatrix}$

(B) $\begin{bmatrix} 4 & 6 \\ 6 & 4 \end{bmatrix}$

(C) $\begin{bmatrix} 2 & 4 \\ 4 & 2 \end{bmatrix}$

(D) $\begin{bmatrix} 4 & 8 \\ 8 & 4 \end{bmatrix}$

GATE Forum

22. For the function of a complex variable $W = \ln Z$ (where, $W = u + jv$ and $Z = x + jy$), the $u =$ constant lines get mapped in Z-plane as

(A) set of radial straight lines
(B) set of concentric circles
(C) set of confocal hyperbolas
(D) set of confocal ellipses

23. The value of the contour integral $\oint_{|z-j|=2} \frac{1}{z^2+4} dz$ in posiive sense is

(A) $\frac{j\pi}{2}$

(B) $\frac{-\pi}{2}$

(C) $\frac{-j\pi}{2}$

Join **All India Mock GATE Classroom Test Series - 2007** conducted by GATE Forum in over 25 cities all over India. Question Papers including section tests and full tests are designed by IISc alumni according to the latest syllabus. Percentile, All India Rank, interaction with IISc alumni in our online discussion forums, and more. For more details, visit

www.StudentBounty.com
Homework Help & Pastpapers

StudentBounty.com

(D) $\frac{\pi}{2}$

24. The integral $\int_0^{\pi} \sin^3 \theta \, d\theta$ is given by

(A) $\frac{1}{2}$

(B) $\frac{2}{3}$

(C) $\frac{4}{3}$

(D) $\frac{8}{3}$

25. Three companies, X, Y and Z supply computers to a university. The percentage of computers supplied by them and the probability of those being defective are tabulated below.

| Company | % of computers supplied | Probability of being defective |
|---|---|---|
| X | 60% | 0.01 |
| Y | 30% | 0.02 |
| Z | 10% | 0,03 |

Given that a computer is defective, the probability that it was supplied by Y is:

(A) 0.1

(B) 0.2

(C) 0.3

(D) 0.4

26. For the matrix $\begin{bmatrix} 4 & 2 \\ 2 & 4 \end{bmatrix}$ the eigenvalue corresponding to the eigenvector $\begin{bmatrix} 101 \\ 101 \end{bmatrix}$ is:

(A) 2

(B) 4

(C) 6

(D) 8

27. For the differential equation $\frac{d^2y}{dx^2} + k^2 y = 0$ the boundary conditions are

Join **All India Mock GATE Classroom Test Series - 2007** conducted by GATE Forum in over 25 cities all over India. Question Papers including section tests and full tests are designed by IISc alumni according to the latest syllabus. Percentile, All India Rank, interaction with IISc alumni in our online discussion forums, and more. For more details, visit

www.StudentBounty.com
Homework Help & Pastpapers

StudentBounty.com

(i) $y = 0$ for $x = 0$ and

(ii) $y = 0$ for $x = a$

The form of non-zero solutions of $y$ (where $m$ varies over all integers) are

(A) $y = \sum_m A_m \sin\frac{m\pi x}{a}$

(B) $y = \sum_m A_m \cos\frac{m\pi x}{a}$

(C) $y = \sum_m A_m x^{\frac{m\pi}{a}}$

(D) $y = \sum_m A_m e^{-\frac{m\pi x}{a}}$

28. Consider the function $f(t)$ having Laplace transform

$$F(s) = \frac{\omega_0}{s^2 + \omega_0^2} \quad \text{Re}[s] > 0$$

The final value of $f(t)$ would be:

(A) 0

(B) 1

(C) $-1 \le f(\infty) \le 1$

(D) $\infty$

29. As $x$ is increased from $-\infty$ to $\infty$, the function

$$f(x) = \frac{e^x}{1 + e^x}$$

(A) monotonically increases

(B) monotonically decreases

(C) increases to a maximum value and then decreases

(D) decreases to a minimum value and then increases

30. A two port network is represented by ABCD parameters given by

$$\begin{bmatrix} V_1 \\ I_1 \end{bmatrix} = \begin{bmatrix} A & B \\ C & D \end{bmatrix} \begin{bmatrix} V_2 \\ -I_2 \end{bmatrix}$$

If port-2 is terminated by $R_L$, the input impedance seen at port-1 is given by

(A) $\frac{A + BR_L}{C + DR_L}$

Join **All India Mock GATE Classroom Test Series - 2007** conducted by GATE Forum in over 25 cities all over India. Question Papers including section tests and full tests are designed by IISc alumni according to the latest syllabus. Percentile, All India Rank, interaction with IISc alumni in our online discussion forums, and more. For more details, visit

www.StudentBounty.com
Homework Help & Pastpapers

StudentBounty.com

(B) $\dfrac{AR_L + C}{BR_L + D}$

(C) $\dfrac{DR_L + A}{BR_L + C}$

(D) $\dfrac{B + AR_L}{D + CR_L}$

31.

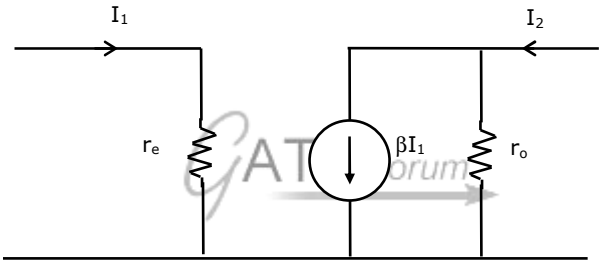

In the two port network shown in the figure below, $z_{12}$ and $z_{21}$ are, respectively

(A) $r_c$ and $\beta r_0$

(B) 0 and $-\beta r_0$

(C) 0 and $\beta r_0$

(D) $r_c$ and $-\beta r_0$

32. The first and the last critical frequencies (singularities) of a driving point impedance function of a passive network having two kinds of elements, are a pole and a zero respectively. The above property will be satisfied by

(A) RL network only

(B) RC network only

(C) LC network only

(D) RC as well as RL networks

33.

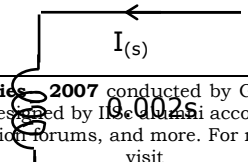

A 2mH inductor with some initial current can be represented as shown below, where $s$ is the Laplace Transform variable. The value of initial current is:

Join **All India Mock GATE Classroom Test Series - 2007** conducted by GATE Forum in over 25 cities all over India. Question Papers including section tests and full tests are designed by IISc alumni according to the latest syllabus. Percentile, All India Rank, interaction with IISc alumni in our online discussion forums, and more. For more details, visit

www.StudentBounty.com
Homework Help & Pastpapers

StudentBounty.com

(A) 0.5 A
(B) 2.0 A
(C) 1.0 A
(D) 0.0 A

34.

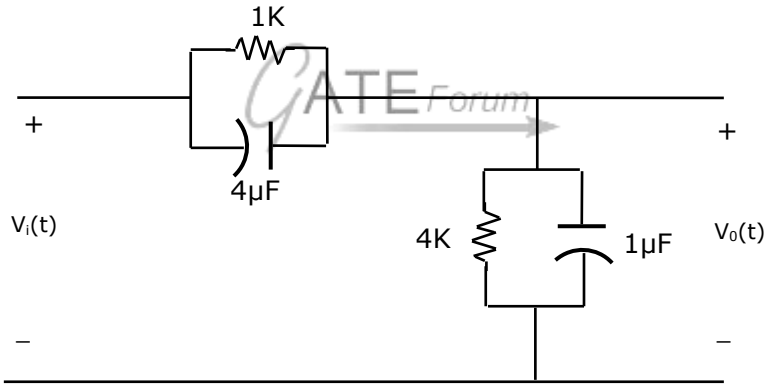

In the figure shown below, assume that all the capacitors are initially uncharged. If $v_i(t) = 10u(t)$ Volts, $v_0(t)$ is given by

(A) $8e^{-0.004t}$ Volts
(B) $8\left(1 - e^{-0.004t}\right)$ Volts
(C) $8u(t)$ Volts
(D) 8 Volts

35. Consider two transfer functions

$$G_1(s) = \frac{1}{s^2 + as + b} \text{ and } G_2(s) = \frac{s}{s^2 + as + b}.$$

The 3-dB bandwidths of their frequency responses are, respectively

(A) $\sqrt{a^2 - 4b}, \sqrt{a^2 + 4b}$
(B) $\sqrt{a^2 + 4b}, \sqrt{a^2 - 4b}$

Join **All India Mock GATE Classroom Test Series - 2007** conducted by GATE Forum in over 25 cities all over India. Question Papers including section tests and full tests are designed by IISc alumni according to the latest syllabus. Percentile, All India Rank, interaction with IISc alumni in our online discussion forums, and more. For more details, visit

www.StudentBounty.com
Homework Help & Pastpapers

StudentBounty.com

(C) $\sqrt{a^2 - 4b}, \sqrt{a^2 - 4b}$

(D) $\sqrt{a^2 + 4b}, \sqrt{a^2 + 4b}$

36.

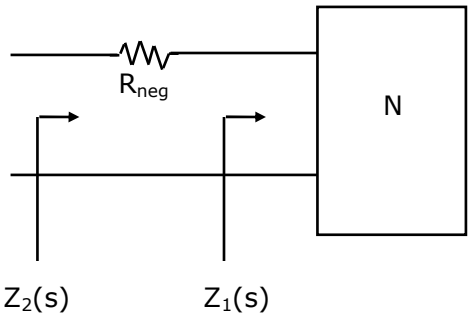

A negative resistance $R_{neg}$ is connected to a passive network N having driving point impedance $Z_1(s)$ as shown below. For $Z_2(s)$ to be positive real,

(A) $|R_{neg}| \le \text{Re}\, Z_1(j\omega), \forall \omega$

(B) $|R_{neg}| \le |Z_1(j\omega)|, \forall \omega$

(C) $|R_{neg}| \le \text{Im}\, Z_1(j\omega), \forall \omega$

(D) $|R_{neg}| \le \angle Z_1(j\omega), \forall \omega$

37.

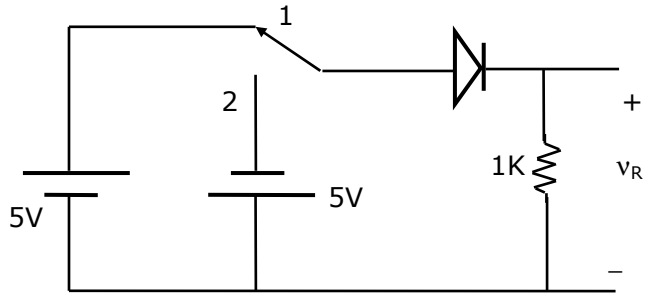

In the circuit shown below, the switch was connected to position 1 at $t < 0$ and at $t = 0$, it is changed to position 2. Assume that the diode has zero voltage drop and a storage time $t_s$. For $0 < t \le t_s, v_R$ is given by (all in Volts)

(A) $v_R = -5$

(B) $v_R = +5$

(C) $0 \le v_R < 5$

Join **All India Mock GATE Classroom Test Series - 2007** conducted by GATE Forum in over 25 cities all over India. Question Papers including section tests and full tests are designed by IISc alumni according to the latest syllabus. Percentile, All India Rank, interaction with IISc alumni in our online discussion forums, and more. For more details, visit

www.StudentBounty.com
Homework Help & Pastpapers

StudentBounty.com

(D) $-5 < v_R < 0$

38. The majority carriers in an n-type semiconductor have an average drift velocity **v** in a direction perpendicular to a uniform magnetic field **B**. the electric field **E** induced due to Hall effect acts in the direction

(A) $\mathbf{v} \times \mathbf{B}$

(B) $\mathbf{B} \times \mathbf{v}$

(C) along **v**

(D) opposite to **v**

39. Find the correct match between Group 1 and Group 2:

| Group 1 | Group 2 |
|---|---|
| (E) Varactor diode | (1) Voltage reference |
| (F) PIN diode | (2) High frequency switch |
| (G) Zener diode | (3) Tuned circuits |
| (H) Schottky diode | (4) Current controlled attenuator |

GATE Forum

(A) E - 4 F - 2 G - 1 H - 3

(B) E - 2 F - 4 G - 1 H - 3

(C) E - 3 F - 4 G - 1 H - 2

(D) E - 1 F - 3 G - 2 H - 4

40. A heavily doped $n-$type semiconductor has the following data:

Hole-electron mobility ratio : 0.4

Doping concentration : $4.2 \times 10^8$ atoms/m$^3$

Intrinsic concentration : $1.5 \times 10^4$ atoms/m$^3$

The ratio of conductance of the $n-$type semiconductor to that of the intrinsic semiconductor of same material and at the same temperature is given by

(A) 0.00005

(B) 2,000

(C) 10,000

(D) 20,000

41.

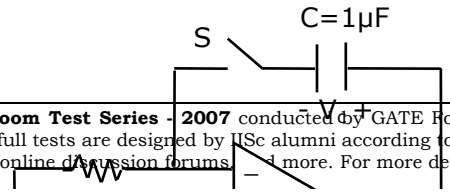

For the circuit shown in the following figure, the capacitor C is initially uncharged. At $t = 0$, the switch $S$ is closed. The voltage $V_C$ across the capacitor at $t = 1$ millisecond is:

Join **All India Mock GATE Classroom Test Series - 2007** conducted by GATE Forum in over 25 cities all over India. Question Papers including section tests and full tests are designed by IISc alumni according to the latest syllabus. Percentile, All India Rank, interaction with IISc alumni in our online discussion forums, and more. For more details,

www.StudentBounty.com
Homework Help & Pastpapers

StudentBounty.com

In the figure shown above, the OP-AMP is supplied with ±15V and the ground has been shown by the symbol ∇.

(A) 0 Volt

(B) 6.3 Volts

(C) 9.45 Volts

(D) 10 Volts

42.

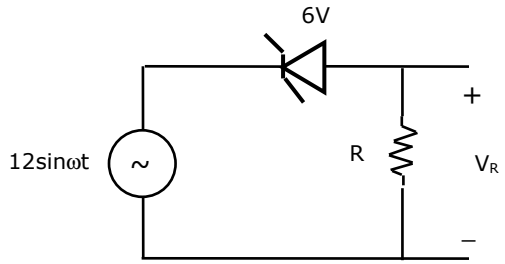

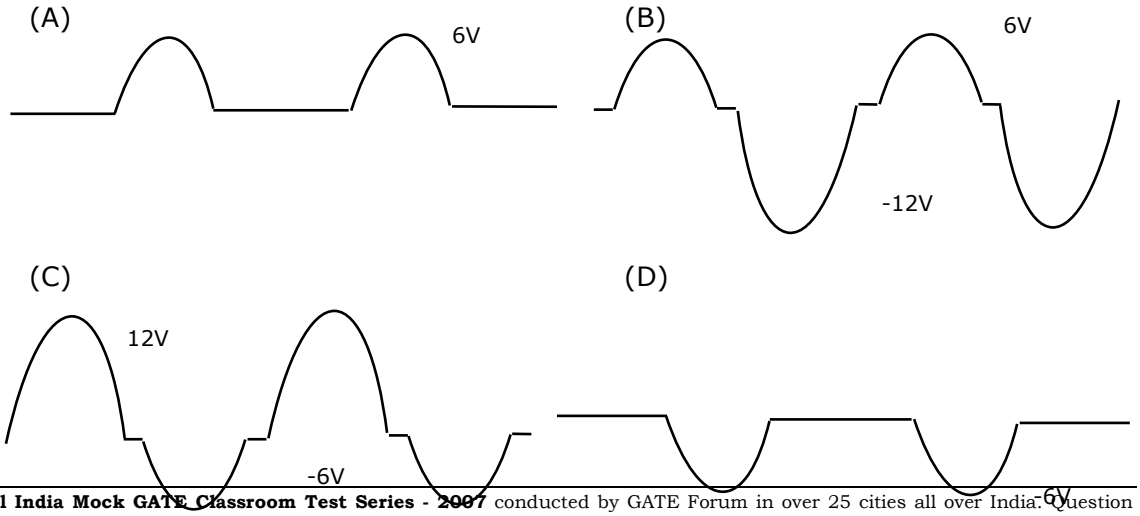

For the circuit shown below, assume that the zener diode is ideal with a breakdown voltage of 6 Volts. The waveform observed across R is:

Join **All India Mock GATE Classroom Test Series - 2007** conducted by GATE Forum in over 25 cities all over India. Question Papers including section tests and full tests are designed by IISc alumni according to the latest syllabus. Percentile, All India Rank, interaction with IISc alumni in our online discussion forums, and more. For more details, visit

www.StudentBounty.com
Homework Help & Pastpapers

StudentBounty.com

43. A new Binary Coded Pentary (BCP) number system is proposed in which every digit of a base-5 number is represented by its corresponding 3-bit binary code. For example, the base-5 number 24 will be represented by its BCP code 010100. In this numbering system, the BCP code 100010011001 corresponds to the following number in base-5 system

(A) 423

(B) 1324

(C) 2201

(D) 4231

44.

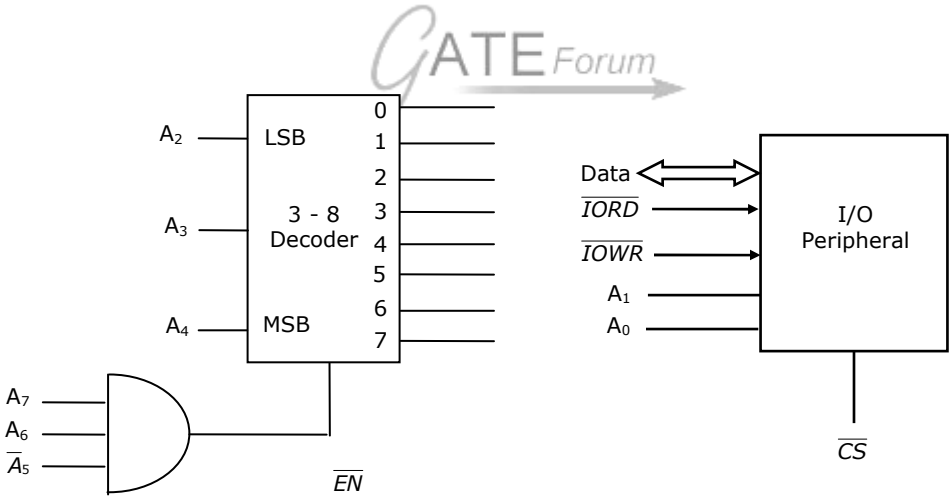

An I/O peripheral device shown in figure (b) below is to be interfaced to an 8085 microprocessor. To select the I/O device in the I/O address range D4 H – D7 H, its chip-select $(\overline{CS})$ should be connected to the output of the decoder shown in figure (a) below:

Fig. (a) Fig. (b)

(A) output 7

(B) output 5

(C) output 2

(D) output 0

45.

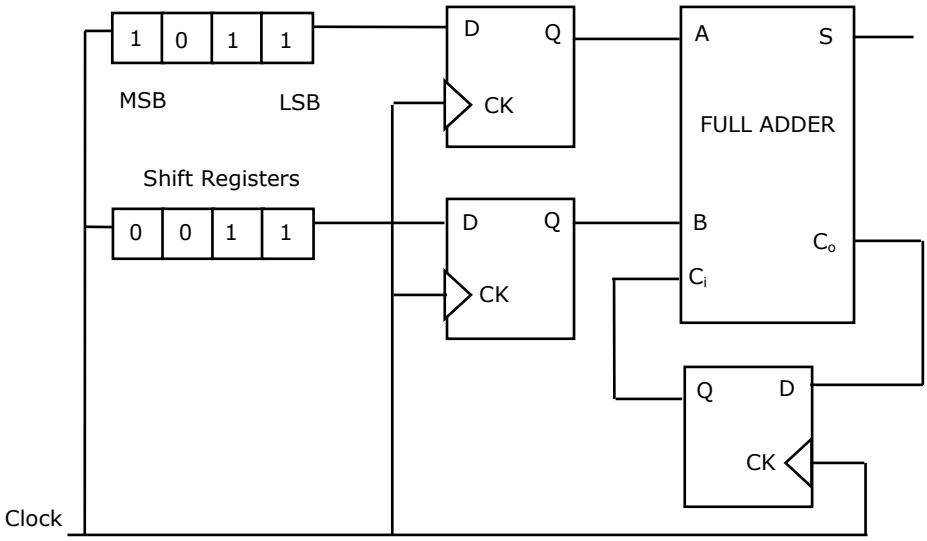

For the circuit shown in figure below, two 4-bit parallel-in serial-out shift registers loaded with the data shown are used to feed the data to a full adder. Initially, all

Join **All India Mock GATE Classroom Test Series - 2007** conducted by GATE Forum in over 25 cities all over India. Question Papers including section tests and full tests are designed by IISc alumni according to the latest syllabus. Percentile, All India Rank, interaction with IISc alumni in our online discussion forums, and more. For more details, visit

www.StudentBounty.com
Homework Help & Pastpapers

StudentBounty.com

the flip-flops are in clear state. After applying two clock pulses, the outputs full-adder should be

(A) $S = 0 \quad C_0 = 0$

(B) $S = 0 \quad C_0 = 1$

(C) $S = 1 \quad C_0 = 0$

(D) $S = 1 \quad C_0 = 1$

46.

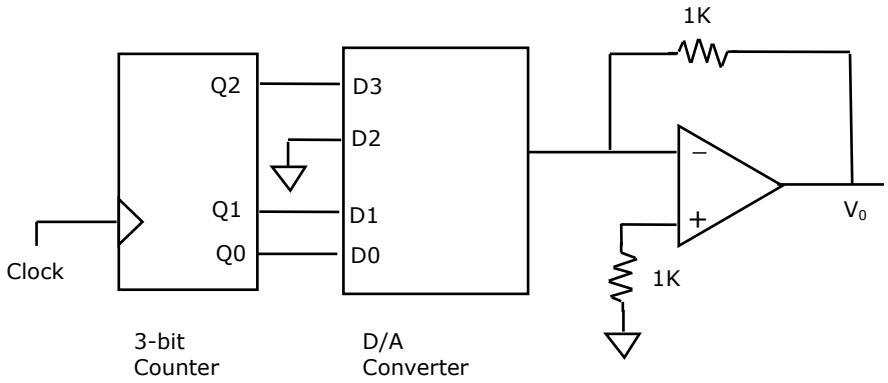

A 4-bit D/A converter is connected to a free-running 3-bit UP counter, as shown in the following figure. Which of the following waveforms will be observed at $V_o$ ?

In the figure shown above, the ground has been shown by the symbol ∇

(A)

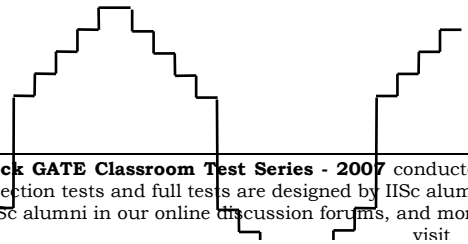

(B)

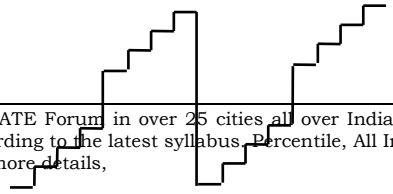

Join **All India Mock GATE Classroom Test Series - 2007** conducted by GATE Forum in over 25 cities all over India. Question Papers including section tests and full tests are designed by IISc alumni according to the latest syllabus. Percentile, All India Rank, interaction with IISc alumni in our online discussion forums, and more. For more details, visit

www.StudentBounty.com
Homework Help & Pastpapers

StudentBounty.com

(C)

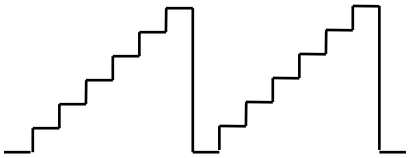

(D)

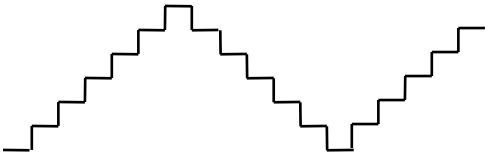

47.

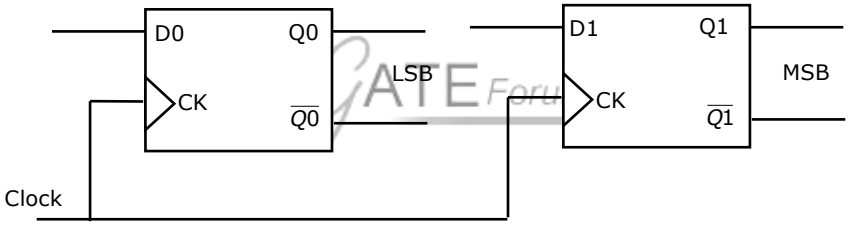

Two D-flip-flops, as shown below, are to be connected as a synchronous counter that goes through the following $Q_1Q_0$ sequence

$00 \rightarrow 01 \rightarrow 11 \rightarrow 10 \rightarrow 00 \rightarrow \cdots\cdots$

The inputs $D_0$ and $D_1$ respectively should be connected as

(A) $\overline{Q}_1$ and $Q_0$

(B) $\overline{Q}_0$ and $Q_1$

(C) $\overline{Q}_1Q_0$ and $\overline{Q}_1Q_0$

(D) $\overline{Q}_1\overline{Q}_0$ and $Q_1Q_0$

48. Following is the segment of a 8085 assembly language program:

```
            LXI SP, EFFF H
            CALL 3000 H
              ⋮
              ⋮
3000 H :    LXI H, 3CF4 H
            PUSH PSW
            SPHL
            POP PSW
            RET
```

Join **All India Mock GATE Classroom Test Series - 2007** conducted by GATE Forum in over 25 cities all over India. Question Papers including section tests and full tests are designed by IISc alumni according to the latest syllabus. Percentile, All India Rank, interaction with IISc alumni in our online discussion forums, and more. For more details, visit

www.StudentBounty.com
Homework Help & Pastpapers

StudentBounty.com

On completion of RET execution, the contents of SP is:

(A) 3CFO H

(B) 3CF8 H

(C) 3FFD H

(D) EFFF H

49.

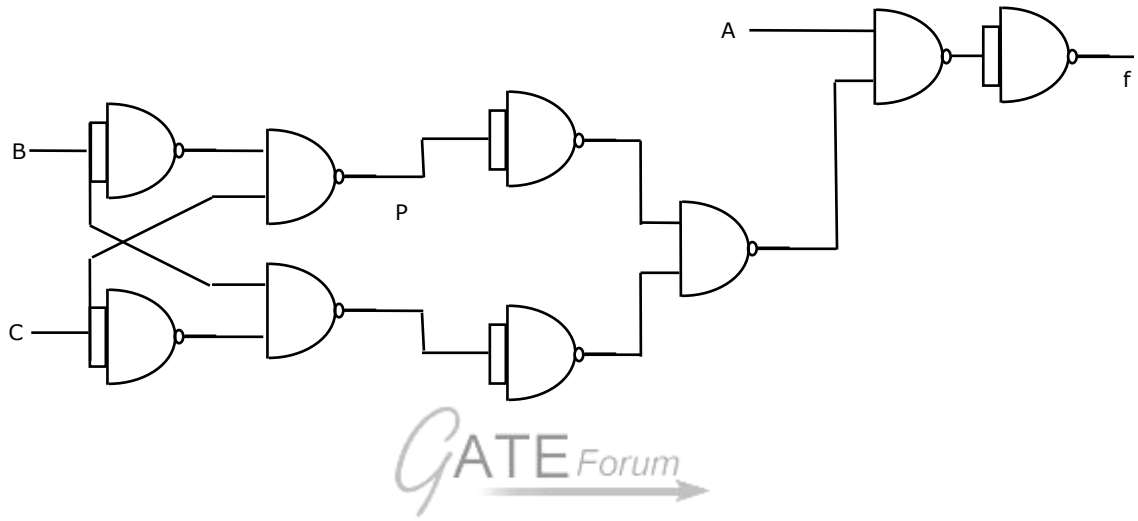

The point P in the following figure is stuck-at-1. The output $f$ will be

(A) $\overline{AB\overline{C}}$

(B) $\overline{A}$

(C) $AB\overline{C}$

(D) $A$

50. A signal $m(t)$ with bandwidth 500 Hz is first multiplied by a signal $g(t)$ where

$$g(t) = \sum_{R=-\infty}^{\infty} (-1)^k \, \delta\left(t - 0.5 \times 10^{-4} k\right)$$

The resulting signal is then passed through an ideal lowpass filter with bandwidth 1 kHz. The output of the lowpass filter would be:

(A) $\delta(t)$

(B) $m(t)$

(C) 0

(D) $m(t)\delta(t)$

Join **All India Mock GATE Classroom Test Series - 2007** conducted by GATE Forum in over 25 cities all over India. Question Papers including section tests and full tests are designed by IISc alumni according to the latest syllabus. Percentile, All India Rank, interaction with IISc alumni in our online discussion forums, and more. For more details, visit

www.StudentBounty.com
Homework Help & Pastpapers

StudentBounty.com

51. The minimum sampling frequency (in samples/sec) required to reconstru following signal from its samples without distortion.

$x(t) = 5\left(\frac{\sin 2\pi 1000t}{\pi t}\right)^3 + 7\left(\frac{\sin 2\pi 1000t}{\pi t}\right)^2$ would be:

(A) $2\times10^3$

(B) $4\times10^3$

(C) $6\times10^3$

(D) $8\times10^3$

52.

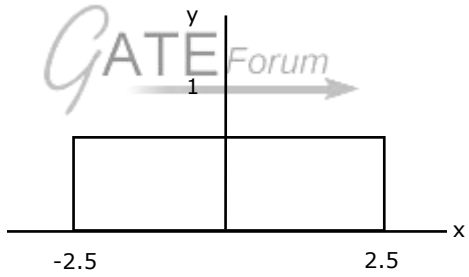

A uniformly distributed random variable X with probability density function

$$f_x(x) = \frac{1}{10}\left(u(x+5) - u(x-5)\right)$$

Where $u(.)$ is the unit step function is passed through a transformation given in the figure below. The probability density function of the transformed random variable Y would be

(A) $f_Y(y) = \frac{1}{5}\left(u(y+2.5) - u(y-2.5)\right)$

(B) $f_Y(y) = 0.5\delta(y) + 0.5\delta(y-1)$

(C) $f_Y(y) = 0.25\delta(y+2.5) + 0.25\delta(y-2.5) + 0.5\delta(y)$

(D) $f_Y(y) = 0.25\delta(y+2.5) + 0.25\delta(y-2.5) + \frac{1}{10}\left(u(y+2.5) - u(y-2.5)\right)$

53. A system with input $x[n]$ and output $y[n]$ is given as $y[n] = \left(\sin\frac{5}{6}\pi n\right)x(n)$. The system is:

(A) linear, stable and invertible

(B) non-linear, stable and non-invertible

Join **All India Mock GATE Classroom Test Series - 2007** conducted by GATE Forum in over 25 cities all over India. Question Papers including section tests and full tests are designed by IISc alumni according to the latest syllabus. Percentile, All India Rank, interaction with IISc alumni in our online discussion forums, and more. For more details, visit

www.StudentBounty.com
Homework Help & Pastpapers

StudentBounty.com

(C) linear, stable and non-invertible
(D) linear, unstable and invertible

54. The unit-step response of a system starting from rest is given by

$$c(t) = 1 - e^{-2t} \text{ for } t \geq 0$$

The transfer function of the system is:

(A) $\frac{1}{1+2s}$

(B) $\frac{2}{2+s}$

(C) $\frac{1}{2+s}$

(D) $\frac{2s}{1+2s}$

55. The Nyquist plot of $G(j\omega)H(j\omega)$ for a closed loop control system, passes through $(-1, j0)$ point in the GH plane. The gain margin of the system in dB is equal to

(A) infinite
(B) greater than zero
(C) less than zero
(D) zero

56.

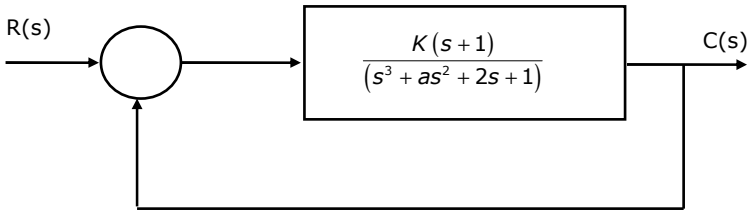

The positive values of "K" and "a" so that the system shown in the figure below oscillates at a frequency of 2 rad/sec respectively are

(A) 1, 0.75
(B) 2, 0.75
(C) 1, 1

Join **All India Mock GATE Classroom Test Series - 2007** conducted by GATE Forum in over 25 cities all over India. Question Papers including section tests and full tests are designed by IISc alumni according to the latest syllabus. Percentile, All India Rank, interaction with IISc alumni in our online discussion forums, and more. For more details, visit

www.StudentBounty.com
Homework Help & Pastpapers

StudentBounty.com

(D) 2, 2

57. The unit impulse response of a system is:

$$h(t) = e^{-t},\ t \geq 0$$

For this system, the steady-state value of the output for unit step input is equal to

(A) -1

(B) 0

(C) 1

(D) ∞

58. The transfer function of a phase-lead compensator is given by

$$G_c(s) = \frac{1+3Ts}{1+Ts} \text{ where } T > 0$$

The maximum phase-shift provided by such a compensator is:

(A) $\frac{\pi}{2}$

(B) $\frac{\pi}{3}$

(C) $\frac{\pi}{4}$

(D) $\frac{\pi}{6}$

59. A linear system is described by the following state equation

$$\dot{X}(t) = AX(t) + BU(t),\ A = \begin{bmatrix} 0 & 1 \\ -1 & 0 \end{bmatrix}$$

The state-transition matrix of the system is:

(A) $\begin{bmatrix} \cos t & \sin t \\ -\sin t & \cos t \end{bmatrix}$

(B) $\begin{bmatrix} -\cos t & \sin t \\ -\sin t & -\cos t \end{bmatrix}$

(C) $\begin{bmatrix} -\cos t & -\sin t \\ -\sin t & \cos t \end{bmatrix}$

(D) $\begin{bmatrix} \cos t & -\sin t \\ \cos t & \sin t \end{bmatrix}$

Join **All India Mock GATE Classroom Test Series - 2007** conducted by GATE Forum in over 25 cities all over India. Question Papers including section tests and full tests are designed by IISc alumni according to the latest syllabus. Percentile, All India Rank, interaction with IISc alumni in our online discussion forums, and more. For more details, visit

www.StudentBounty.com
Homework Help & Pastpapers

StudentBounty.com

60. The minimum step-size required for a Delta-Modulator operating at samples/sec to track the signal (here $u(t)$ is the unit-step function)

$$x(t) = 125t\left(u(t) - u(t-1)\right) + (250 - 125t)\left(u(t-1) - u(t-2)\right)$$

So that slope-overload is avoided, would be

(A) $2^{-10}$

(B) $2^{-8}$

(C) $2^{-6}$

(D) $2^{-4}$

61. A zero-mean white Gaussian noise is passed through an ideal lowpass filter of bandwidth 10 kHz. The output is then uniformly sampled with sampling period $t_s = 0.03$ msec. The samples so obtained would be

(A) correlated

(B) statistically independent

(C) uncorrelated

(D) orthogonal

62. A source generates three symbols with probabilities 0.25, 0.25, 0.50 at a rate of 3000 symbols per second. Assuming independent generation of symbols, the most efficient source encoder would have average bit rate as

(A) 6000 bits/sec

(B) 4500 bits/sec

(C) 3000 bits/sec

(D) 1500 bits/sec

63. The diagonal clipping in Amplitude Demodulation (using envelope detector) can be avoided if RC time-constant of the envelope detector satisfies the following condition, (here W is message bandwidth and $\omega_c$ is carrier frequency both in rad/sec)

(A) $RC < \frac{1}{W}$

(B) $RC > \frac{1}{W}$

(C) $RC < \frac{1}{\omega_c}$

(D) $RC > \frac{1}{\omega_c}$

Join **All India Mock GATE Classroom Test Series - 2007** conducted by GATE Forum in over 25 cities all over India. Question Papers including section tests and full tests are designed by IISc alumni according to the latest syllabus. Percentile, All India Rank, interaction with IISc alumni in our online discussion forums, and more. For more details, visit

www.StudentBounty.com
Homework Help & Pastpapers

StudentBounty.com

64.

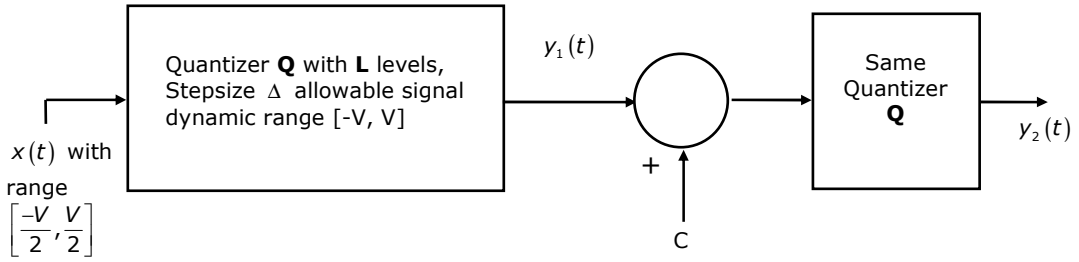

In the following figure the minimum value of the constant "C", which is added to $y_1(t)$ such that $y_1(t)$ and $y_2(t)$ are different, is

(A) $\Delta$

(B) $\frac{\Delta}{2}$

(C) $\frac{\Delta^2}{12}$

(D) $\frac{\Delta}{L}$

65. A message signal with bandwidth 10 kHz is Lower-Side Band SSB modulated with carrier frequency $f_{c1} = 10^6$ Hz. The resulting signal is then passed through a Narrow-Band Frequency Modulator with carrier frequency $f_{c2} = 10^9$ Hz.

The bandwidth of the output would be:

(A) $4 \times 10^4$ *Hz*

(B) $2 \times 10^6$ *Hz*

(C) $2 \times 10^9$ *Hz*

(D) $2 \times 10^{10}$ *Hz*

66. A medium of relative permittivity $\varepsilon_{r2} = 2$ forms an interface with free-space. A point source of electromagnetic energy is located in the medium at a depth of 1 meter from the interface. Due to the total internal reflection, the transmitted beam has a circular cross-section over the interface. The area of the beam cross-section at the interface is given by

(A) $2\pi m^2$

(B) $\pi^2 m^2$

(C) $\frac{\pi}{2} m^2$

(D) $\pi m^2$

Join **All India Mock GATE Classroom Test Series - 2007** conducted by GATE Forum in over 25 cities all over India. Question Papers including section tests and full tests are designed by IISc alumni according to the latest syllabus. Percentile, All India Rank, interaction with IISc alumni in our online discussion forums, and more. For more details, visit

www.StudentBounty.com
Homework Help & Pastpapers

StudentBounty.com

67.

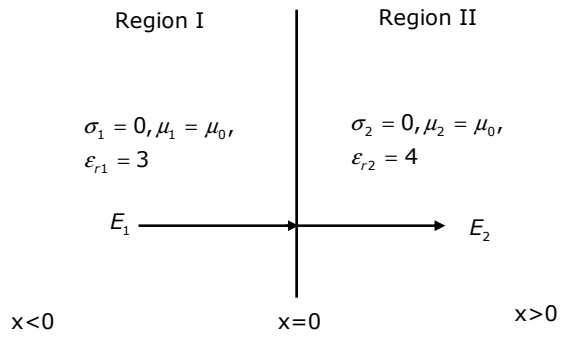

A medium is divided into regions I and II about $x = 0$ plane, as shown figure below. An electromagnetic wave with electric field $E_1 = 4\hat{a}_x + 3\hat{a}_y + 5\hat{a}$ incident normally on the interface form region-I. The electric field $E_2$ in region-II at the interface is:

(A) $E_2 = E_1$

(B) $4\hat{a}_x + 0.75\hat{a}_y - 1.25\hat{a}_z$

(C) $3\hat{a}_x + 3\hat{a}_y + 5\hat{a}_z$

(D) $-3\hat{a}_x + 3\hat{a}_y + 5\hat{a}_z$

68. When a plane wave traveling in free-space is incident normally on a medium having $\varepsilon_r = 4.0$, the fraction of power transmitted into the medium is given by

(A) $\frac{8}{9}$

(B) $\frac{1}{2}$

(C) $\frac{1}{3}$

(D) $\frac{5}{6}$

69. A rectangular waveguide having $TE_{10}$ mode as dominant mode is having a cutoff frequency of 18-GHz for the $TE_{30}$ mode. The inner broad-wall dimension of the rectangular waveguide is:

(A) $\frac{5}{3}$ cms

(B) 5 cms

(C) $\frac{5}{2}$ cms

(D) 10 cms

Join **All India Mock GATE Classroom Test Series - 2007** conducted by GATE Forum in over 25 cities all over India. Question Papers including section tests and full tests are designed by IISc alumni according to the latest syllabus. Percentile, All India Rank, interaction with IISc alumni in our online discussion forums, and more. For more details, visit

www.StudentBounty.com
Homework Help & Pastpapers

StudentBounty.com

70. A mast antenna consisting of a 50 meter long vertical conductor operates ove perfectly conducting ground plane. It is base-fed at a frequency of 600 kHz. The radiation resistance of the antenna in Ohms is:

(A) $\frac{2\pi^2}{5}$

(B) $\frac{\pi^2}{5}$

(C) $\frac{4\pi^2}{5}$

(D) $20\pi^2$

**Common Data Questions:**

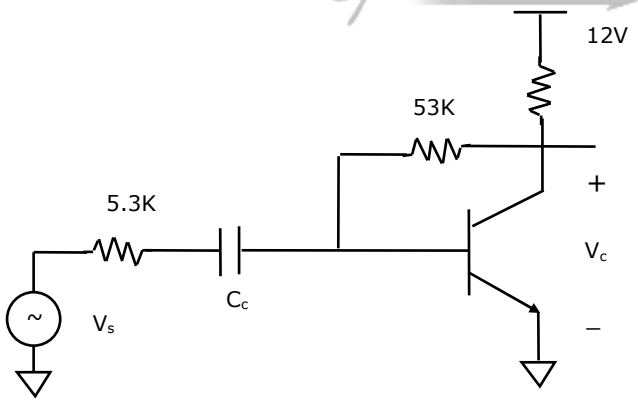

Common Data for Questions 71, 72, 73:

In the transistor amplifier circuit shown in the figure below, the transistor has the following parameters:

$$\beta_{DC} = 60, V_{BE} = 0.7V, h_{ie} \to \infty, h_{fe} \to \infty$$

The capacitance $C_c$ can be assumed to be infinite.

In the figure above, the ground has been shown by the symbol $\nabla$

71. Under the DC conditions, the collector-to-emitter voltage drop is:

(A) 4.8 Volts

(B) 5.3 Volts

(C) 6.0 Volts

(D) 6.6 Volts

72. If $\beta_{DC}$ is increased by 10%, the collector-to-emitter voltage drop

Join **All India Mock GATE Classroom Test Series - 2007** conducted by GATE Forum in over 25 cities all over India. Question Papers including section tests and full tests are designed by IISc alumni according to the latest syllabus. Percentile, All India Rank, interaction with IISc alumni in our online discussion forums, and more. For more details, visit

www.StudentBounty.com
Homework Help & Pastpapers

StudentBounty.com

(A) increases by less than or equal to 10%
(B) decreases by less than or equal to 10%
(C) increases by more than 10%
(D) decreases by more than 10%

73. The small-signal gain of the amplifier $v_c/v_s$ is:
(A) -10
(B) -5.3
(C) 5.3
(D) 10

Common Data for Questions 74, 75:

Let $g(t) = p(t) * p(t)$, where * denotes convolution and $p(t) = u(t) - u(t-1)$ with $u(t)$ being the unit step function

74. The impulse response of filter matched to the signal $s(t) = g(t) - \delta(t-2) * g(t)$ is given as:
(A) $s(1-t)$
(B) $-s(1-t)$
(C) $-s(t)$
(D) $s(t)$

GATE Forum

75. An Amplitude Modulated signal is given as

$$x_{AM}(t) = 100\left(p(t) + 0.5g(t)\right)\cos\omega_c t$$

in the interval $0 \le t \le 1$. One set of possible values of the modulating signal and modulation index would be
(A) $t, 0.5$
(B) $t, 1.0$
(C) $t, 2.0$
(D) $t^2, 0.5$

**Linked Answer Questions: Q.76 to Q.85 Carry Two Marks Each.**

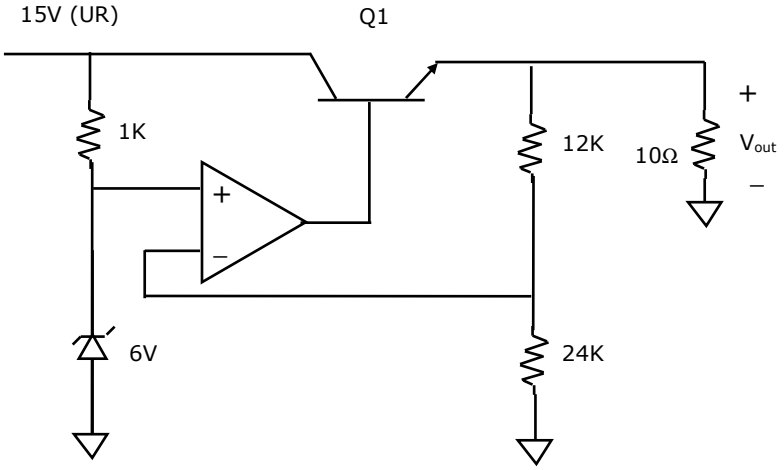

**Statement for Linked Answer Questions 76 & 77:**

Join **All India Mock GATE Classroom Test Series - 2007** conducted by GATE Forum in over 25 cities all over India. Question Papers including section tests and full tests are designed by IISc alumni according to the latest syllabus. Percentile, All India Rank, interaction with IISc alumni in our online discussion forums, and more. For more details, visit

www.StudentBounty.com
Homework Help & Pastpapers

StudentBounty.com

A regulated power supply, shown in figure below, has an unregulated input (UR) Volts and generates a regulated output $V_{out}$. Use the component values shown in figure.

In the figure above, the ground has been shown by the symbol ∇

76. The power dissipation across the transistor Q1 shown in the figure is:
   (A) 4.8 Watts
   (B) 5.0 Watts
   (C) 5.4 Watts
   (D) 6.0 Watts

77. If the unregulated voltage increases by 20%, the power dissipation across the transistor Q1
   (A) increases by 20%
   (B) increases by 50%
   (C) remains unchanged
   (D) decreases by 20%

**Statement for Linked Answer Questions 78 & 79:**

The following two questions refer to wide sense stationary stochastic processes

78. It is desired to generate a stochastic process (as voltage process) with power spectral density

$$S(\omega) = \frac{16}{16 + \omega^2}$$

Join **All India Mock GATE Classroom Test Series - 2007** conducted by GATE Forum in over 25 cities all over India. Question Papers including section tests and full tests are designed by IISc alumni according to the latest syllabus. Percentile, All India Rank, interaction with IISc alumni in our online discussion forums, and more. For more details, visit

www.StudentBounty.com
Homework Help & Pastpapers

StudentBounty.com

By driving a Linear-Time-Invariant system by zero mean white noise (as v process) with power spectral density being constant equal to 1. The system w can perform the desired task could be:

(A) first order lowpass R-L filter

(B) first order highpass R-c filter

(C) tuned L-C filter

(D) series R-L-C filter

79. The parameters of the system obtained in Q.78 would be

(A) first order R-L lowpass filter would have R = 4Ω L = 4H

(B) first order R-C highpass filter would have R = 4Ω C = 0.25F

(C) tuned L-C filter would have L = 4H C = 4F

(D) series R-L-C lowpass filter would have R = 1Ω, L = 4H, C = 4F

**Statement for Linked Answer Questions 80 & 81:**

Consider the following Amplitude Modulated (AM) signal, where $f_m < B$:

$$x_{AM}(t) = 10(1 + 0.5\sin 2\pi f_m t)\cos 2\pi f_c t$$

80. The average side band power for the AM signal given above is:

(A) 25

(B) 12.5

(C) 6.25

(D) 3.125

81.

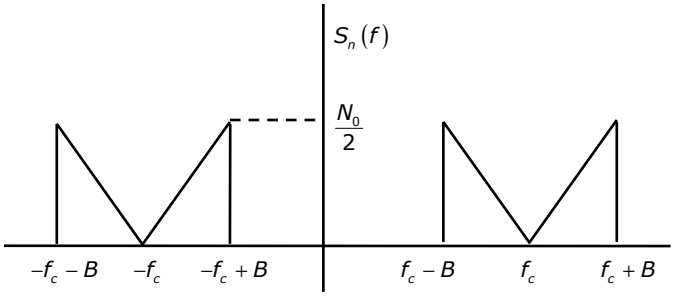

The AM signal gets added to a noise with Power Spectral Density $S_n(f)$ given in the figure below. The ratio of average sideband power to mean noise power would be:

(A) $\frac{25}{8N_0B}$

(B) $\frac{25}{4N_0B}$

(C) $\frac{25}{2N_0B}$

(D) $\frac{25}{N_0B}$

**Statement for Linked Answer Questions 82 & 83:**

Consider a unity-gain feedback control system whose open-loop transfer function is:

Join **All India Mock GATE Classroom Test Series - 2007** conducted by GATE Forum in over 25 cities all over India. Question Papers including section tests and full tests are designed by IISc alumni according to the latest syllabus. Percentile, All India Rank, interaction with IISc alumni in our online discussion forums, and more. For more details, visit

www.StudentBounty.com
Homework Help & Pastpapers

StudentBounty.com

$$G(s) = \frac{as+1}{s^2}$$

82. The value of "a" so that the system has a phase margin equal to $\frac{\pi}{4}$ is approximately equal to
(A) 2.40
(B) 1.40
(C) 0.84
(D) 0.74

83. With the value of "a" set for a phase-margin of $\frac{\pi}{4}$, the value of unit-impulse response of the open-loop system at $t = 1$ second is equal to
(A) 3.40
(B) 2.40
(C) 1.84
(D) 1.74

**Statement for Linked Answer Questions 84 & 85:**

A 30-Volts battery with zero source resistance is connected to a coaxial line of characteristic impedance of 50 Ohms at $t = 0$ second terminated in an unknown resistive load. The line length is that it takes 400 μs for an electromagnetic wave to travel from source end to load end and vice-versa. At $t = 400\mu s$, the voltage at the load end is found to be 40 Volts.

84. The load resistance is
(A) 25 Ohms
(B) 50 Ohms
(C) 75 Ohms
(D) 100 Ohms

85. The steady-state current through the load resistance is:
(A) 1.2 Amps
(B) 0.3 Amps
(C) 0.6 Amps
(D) 0.4 Amps

Join **All India Mock GATE Classroom Test Series - 2007** conducted by GATE Forum in over 25 cities all over India. Question Papers including section tests and full tests are designed by IISc alumni according to the latest syllabus. Percentile, All India Rank, interaction with IISc alumni in our online discussion forums, and more. For more details,
visit

www.StudentBounty.com
Homework Help & Pastpapers

StudentBounty.com

Join **All India Mock GATE Classroom Test Series - 2007** conducted by GATE Forum in over 25 cities all over India. Question Papers including section tests and full tests are designed by IISc alumni according to the latest syllabus. Percentile, All India Rank, interaction with IISc alumni in our online discussion forums, and more. For more details,
visit

www.StudentBounty.com
Homework Help & Pastpapers