www.XtremePapers.com

Cambridge Pre-U

Cambridge International Examinations
Cambridge Pre-U Certificate

GEOGRAPHY **9768/04**

Paper 4 Research Topic **For Examination from 2016**

SPECIMEN INSERT

1 hour 30 minutes

READ THESE INSTRUCTIONS FIRST

This Insert contains all the Figures and the Photograph referred to in the Question Paper.

The syllabus is approved for use in England, Wales and Northern Ireland as a Cambridge International Level 3 Pre-U Certificate.

This document consists of **11** printed pages and **1** blank page.

© UCLES 2014

CAMBRIDGE International Examinations

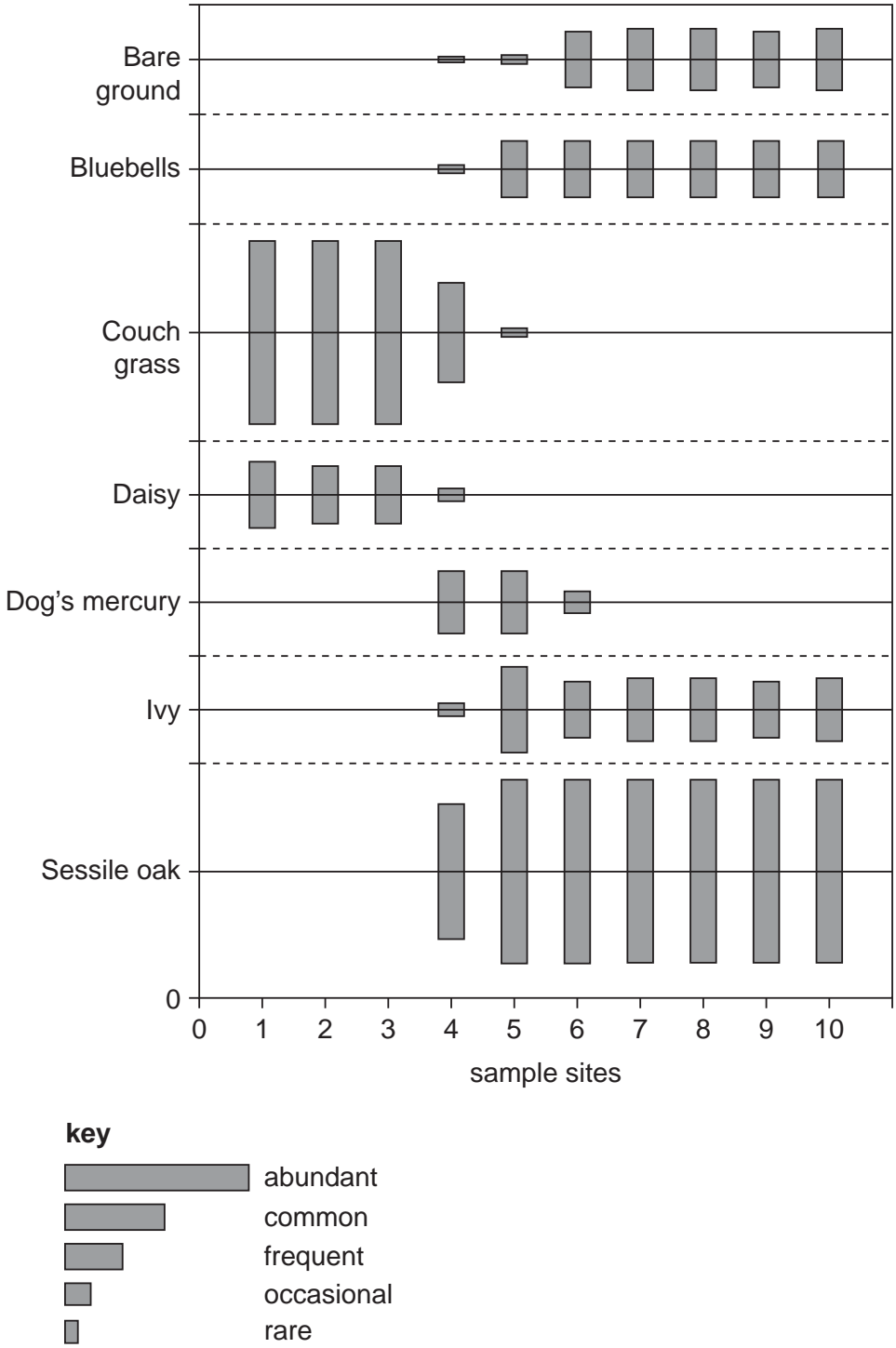

Fig. 1 for Question 1

Plant species along a woodland transect

Fig. 2 for Question 1

Distance and soil moisture pH along a transect through a sand dune ecosystem

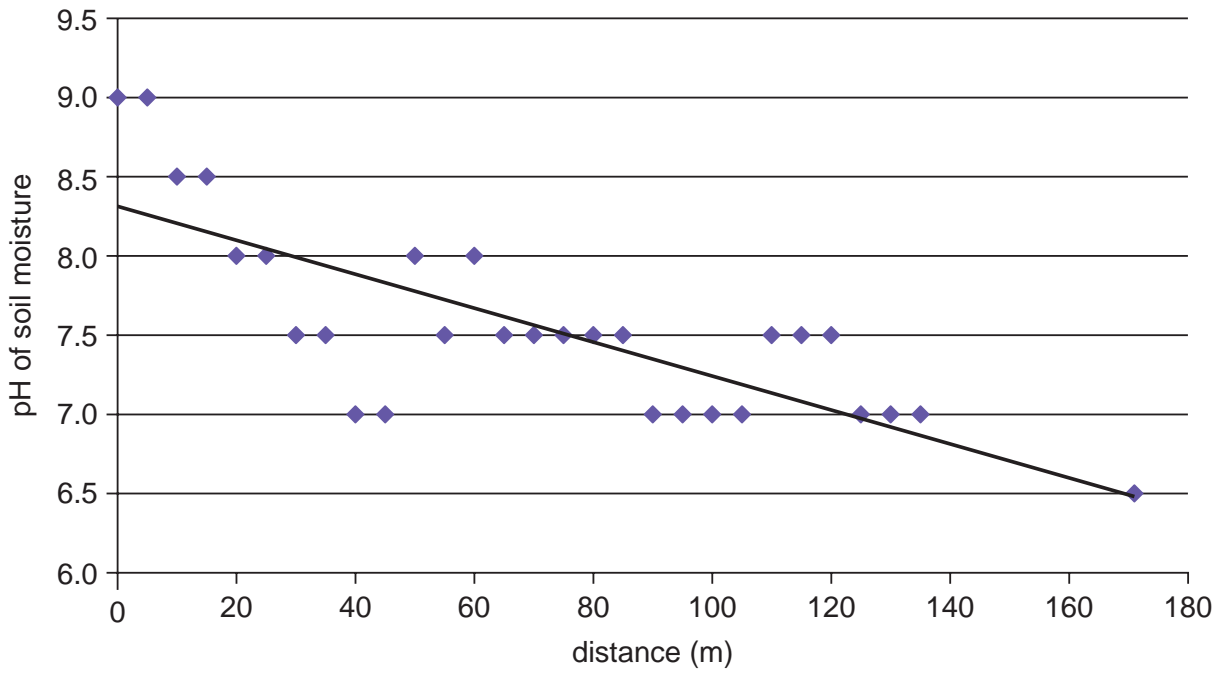

Fig. 3 for Question 2

Location of bluebells in the Borough of Halton, near Liverpool, England in 2007

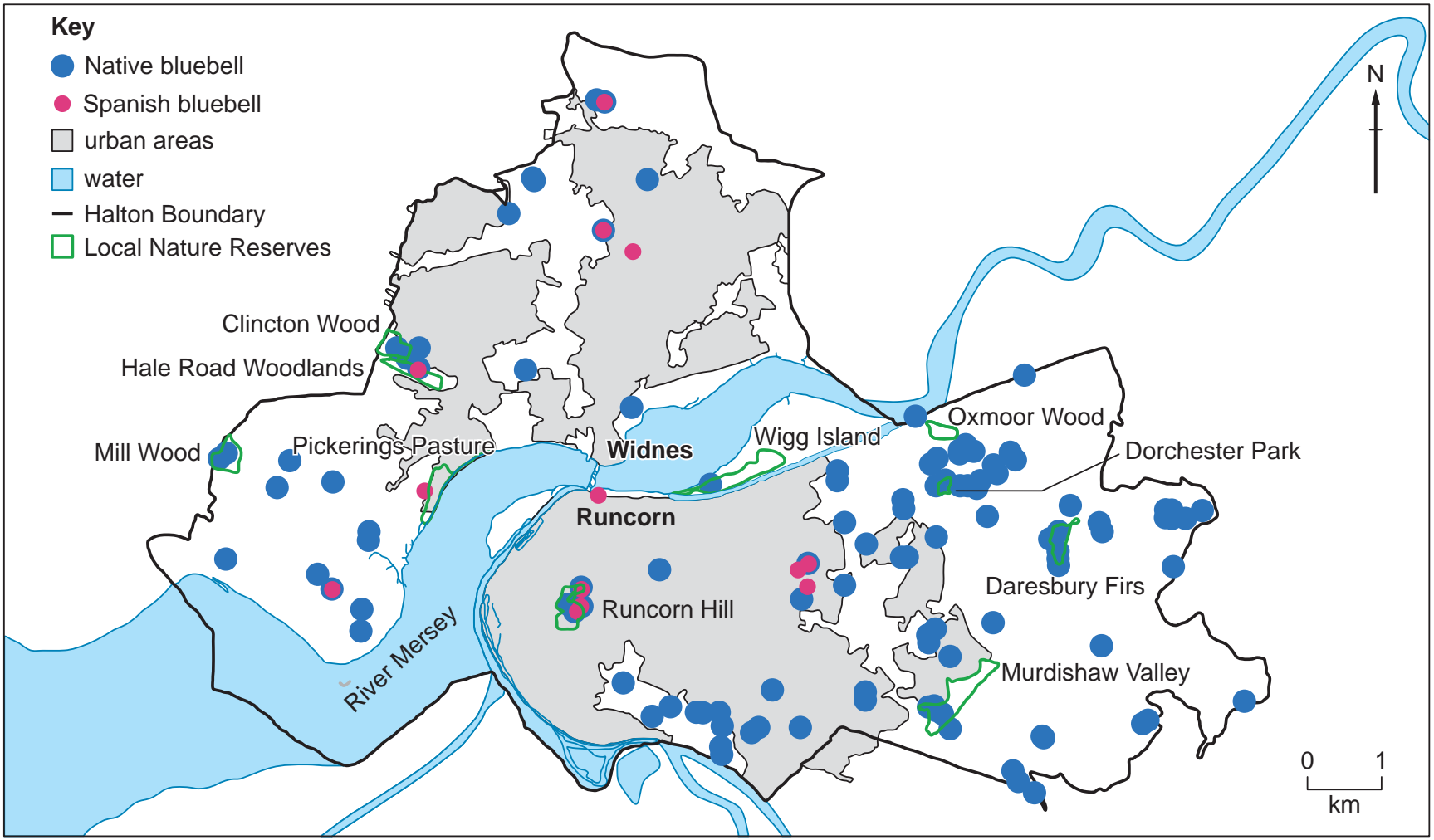

© UCLES 2014

BLANK PAGE

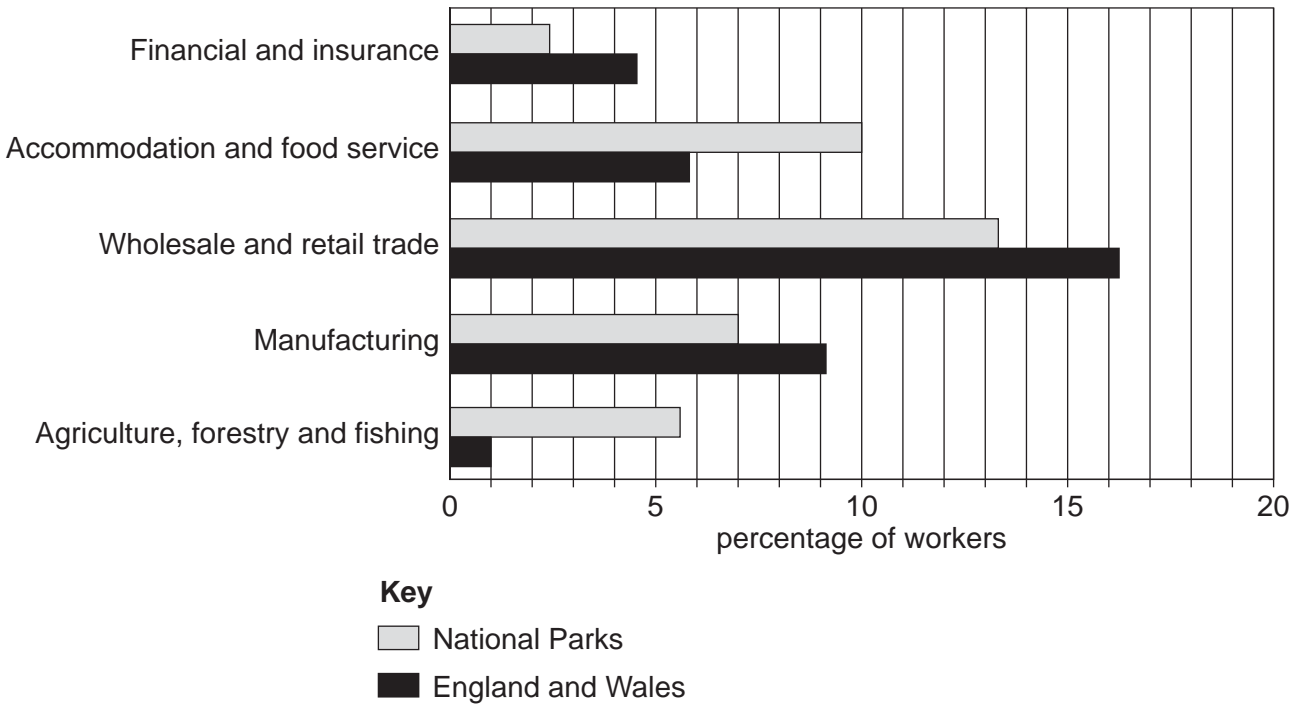

Fig. 4 for Question 5

Employment type in National Parks and in England and Wales, 2011

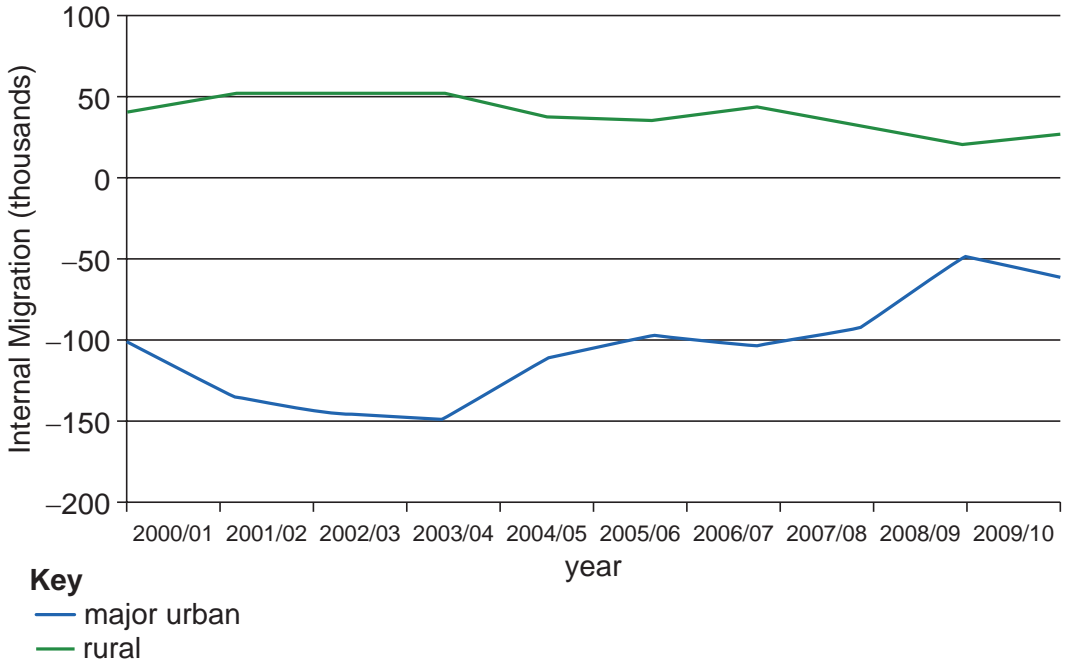

Fig. 5 for Question 5

Internal migration for rural and major urban areas, England, 2000 to 2010

© UCLES 2014

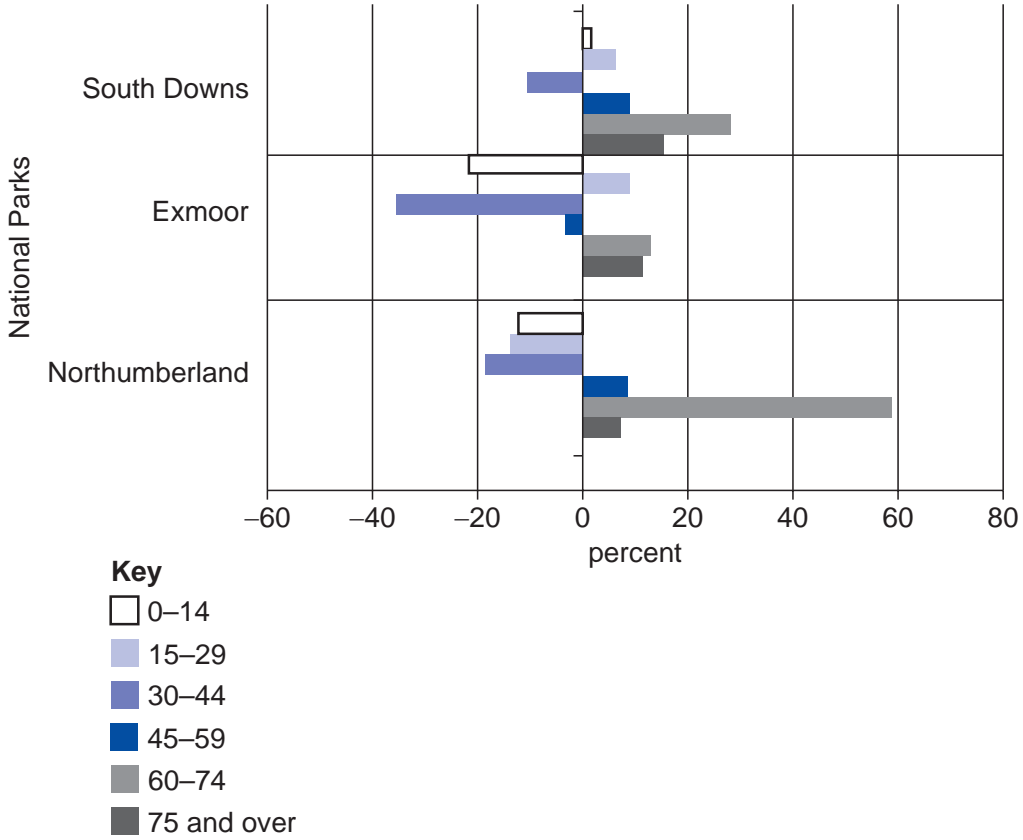

Fig. 6 for Question 5

Changes in population size by age for selected National Parks, England, 2001 to 2011

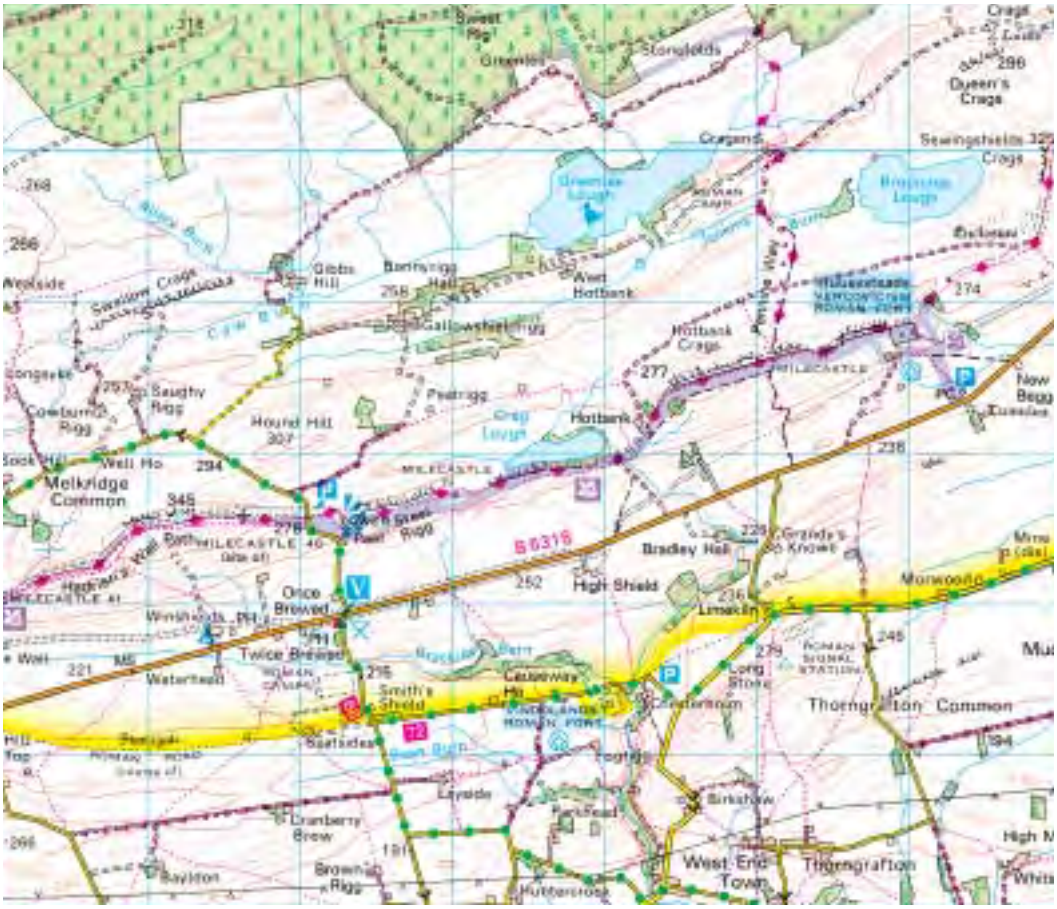

Fig. 7 for Question 6

1 : 50,000 OS map extract, SW Northumberland, England

Key for Fig. 7 [OS map]

Scale 1: 50 000

2 centimetres to 1 kilometre (one grid square)

2 1 0 Kilometres 1 2 3

1 0 Miles 1 2

1 kilometre = 0·6214 mile

1 mile = 1·6093 kilometres

ROADS AND PATHS

Not necessarily rights of way

B 4518

Secondary road

Bridge

Road generally more than 4m wide

Road generally less than 4m wide

Path / Other road, drive or track

Gradient: steeper than 20% (1 in 5), 14% to 20% (1 in 7 to 1 in 5)

RAILWAYS

Viaduct, embankment

HEIGHTS

1 metre = 3·2808 feet

Contours are at 10 metres vertical interval

144 Heights are to the nearest metre above mean sea level

Where two heights are shown the first height is to the base of the triangulation pillar and the second (in brackets) to the highest natural point of the hill

ROCK FEATURES

Outcrop

Cliff

Scree

PUBLIC RIGHTS OF WAY

Footpath

Bridleway

Byway open to all traffic

The symbols show the defined route so far as the scale of mapping will allow.

The representation on this map of any other road, track or path is no evidence of the existence of a right of way. Not shown on maps of Scotland

OTHER PUBLIC ACCESS

On-road cycle route

National Cycle Network number

National Trail, European Long Distance Path, Long Distance Route, selected Recreational Routes

BOUNDARIES

National Park

ANTIQUITIES

VILLA Roman

Non-Roman

TOURIST INFORMATION

Camp site / caravan site

Nature reserve

Parking, Park and ride (all year / seasonal)

Picnic site

Selected places of tourist interest

Viewpoint

Visitor centre

World Heritage site or area

LAND FEATURES

Buildings

Important building (selected)

Triangulation pillar

Coniferous wood

National Trust (always open / limited access, observe local signs)

ABBREVIATIONS

MS Milestone

PC Public convenience (in rural areas)

PH Public house

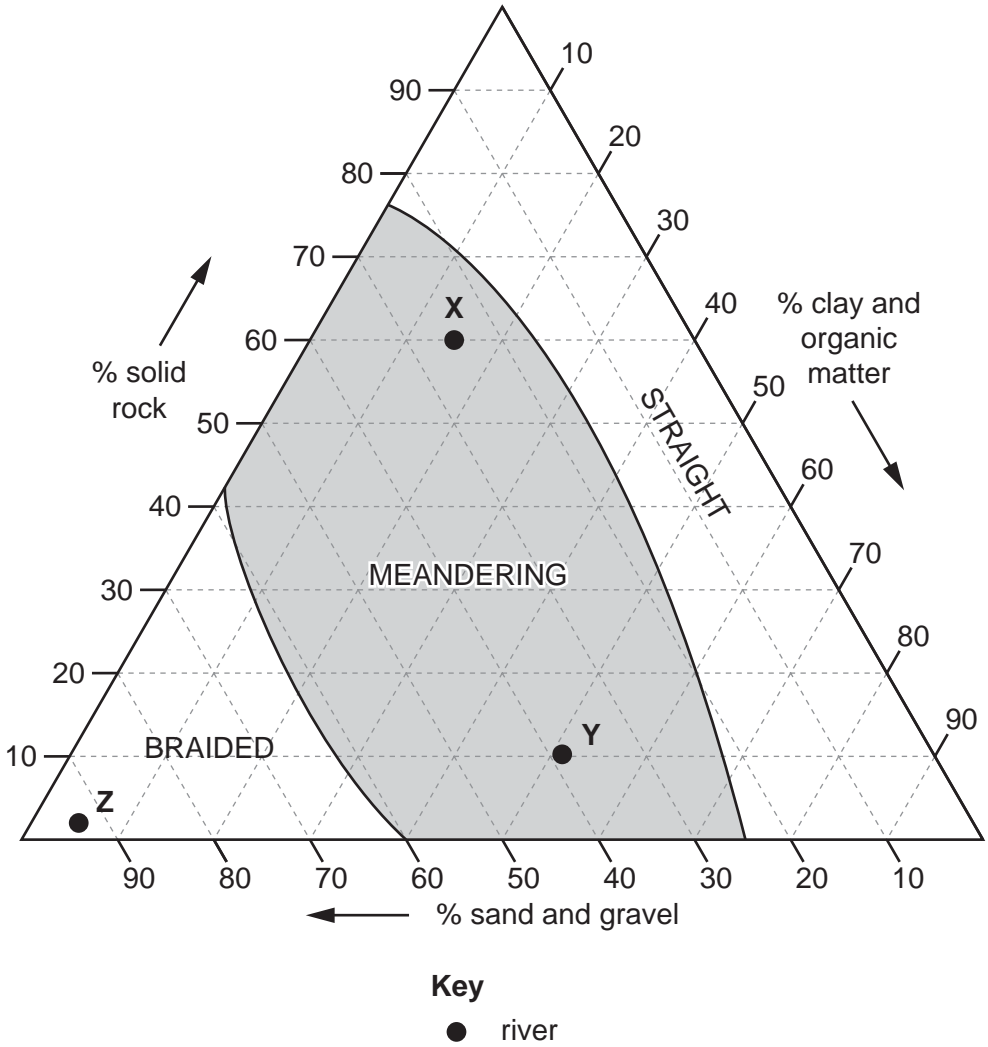

Fig. 8 for Question 9

The relationship between river bed material and river channel pattern

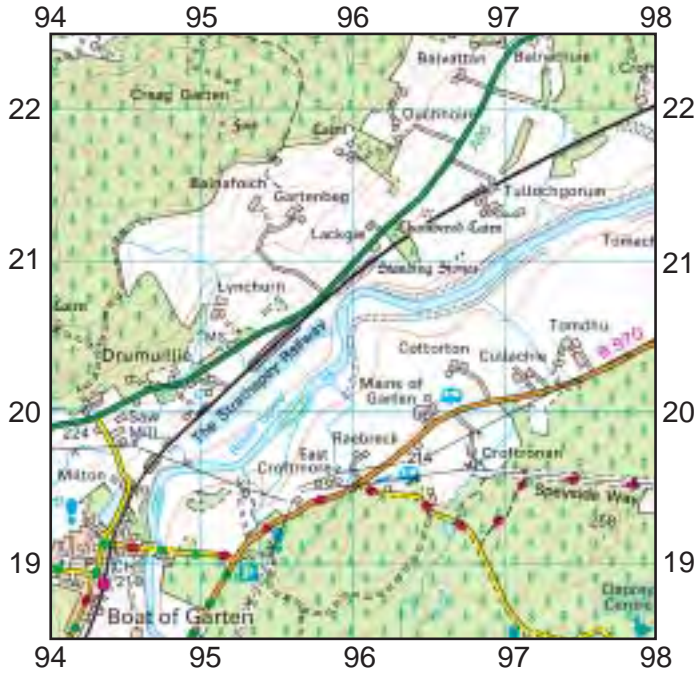

Fig. 9 for Question 9

1 : 50,000 OS map extract of the River Spey, Scotland

Photograph A for Question 9

Part of the River Spey shown on Fig. 9

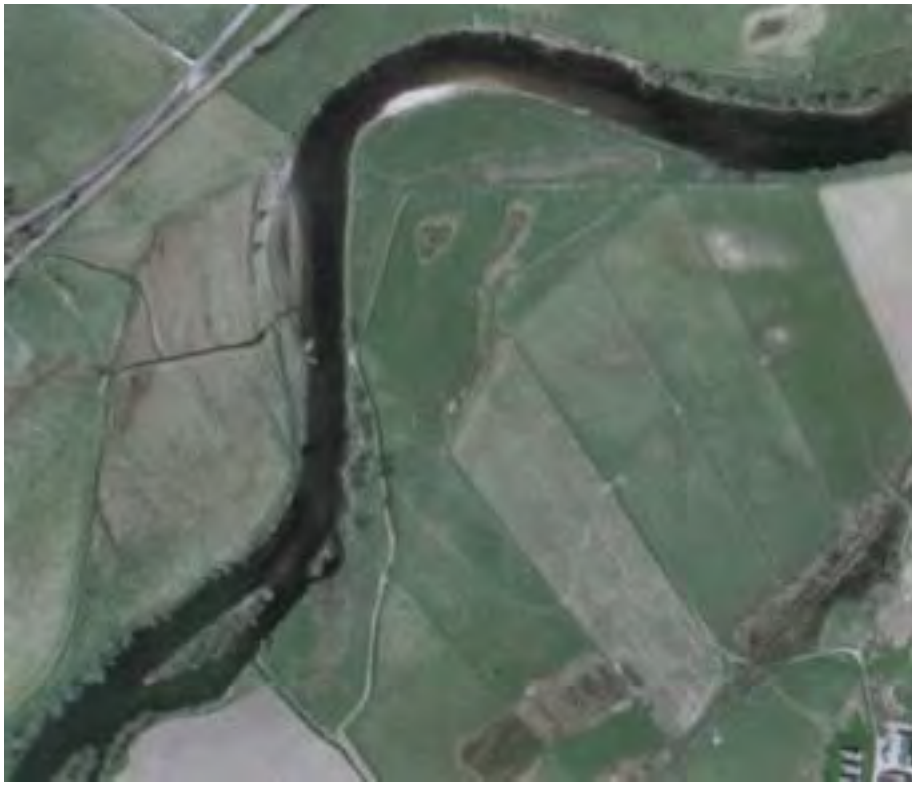

Fig. 10 for Question 10

Bedload particle diameter and distance from the source

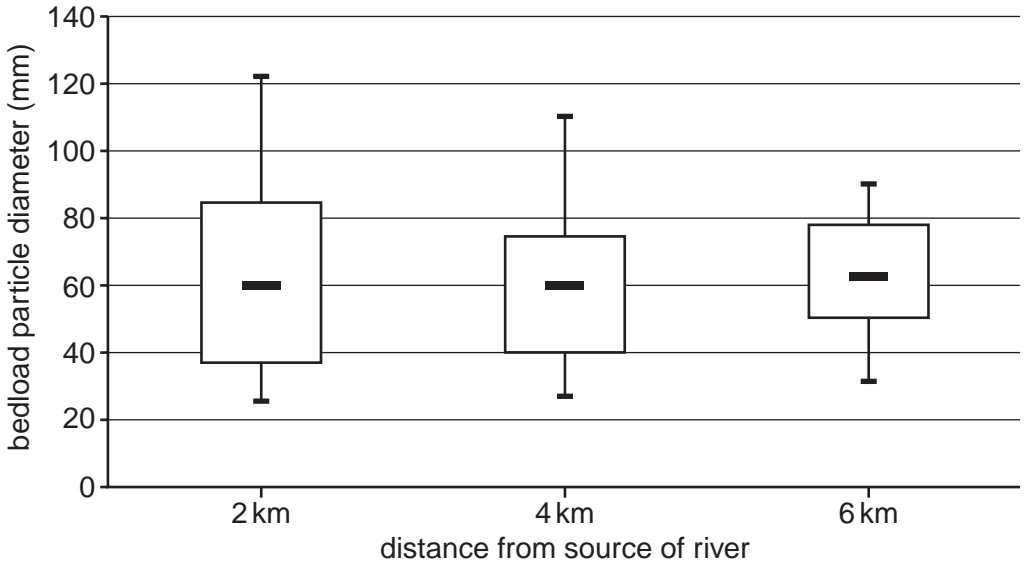

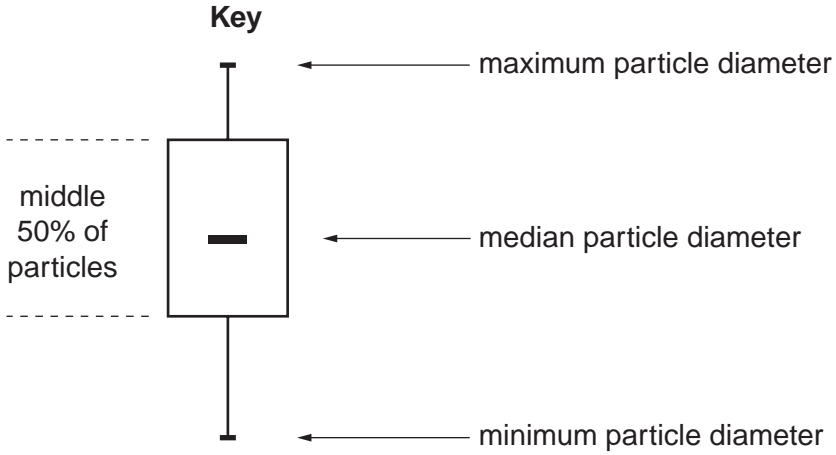

Copyright Acknowledgements:

Question 1	Figure 1	© adapted: Alan Cadogan & Malcolm Ingram; *Maths for Advanced Biology*; Nelson Thornes Ltd; 2002.
Question 2	Figure 3	© Dr Samantha Langdon; *Halton Bluebell Survey Report*; http://www.record-lrc.co.uk/Downloads/bluebell%20project/WEB%20August%202007%20report.pdf; 22 May 2013.
Question 5	Figure 4	© *National Parks in England and Wales*; http://youtube.com/watch?v=UnVxNzXggMQ; 23 May 2013.
Question 5	Figure 5	© *DEFRA statistical digest of rural England 2012*; https://www.gov.uk/government/uploads/system/uploads/attachment_data/file/69493/pb13642-rural-digest-2012.pdf; 23 May 2013.
Question 5	Figure 6	© *Characteristics of National Parks*; Office for National Statistics; 23 May 2013.
Question 6	Figure 7	© *Hexham and Haltwhistle*; OS Landranger 87; Ordnance Survey; 2009.
Question 9	Figure 8	© K Hilton; *Process and Pattern in Physical Geography*; University Tutorial Press; 1985.
Question 9	Figure 9	© *Extract of River Spey*; Ordnance Survey.
Question 9	Figure 10	© *River Spey between Drumuillie and Culachie*; http://www.multi-map.net/.

Permission to reproduce items where third-party owned material protected by copyright is included has been sought and cleared where possible. Every reasonable effort has been made by the publisher (UCLES) to trace copyright holders, but if any items requiring clearance have unwittingly been included, the publisher will be pleased to make amends at the earliest possible opportunity.

Cambridge International Examinations is part of the Cambridge Assessment Group. Cambridge Assessment is the brand name of University of Cambridge Local Examinations Syndicate (UCLES), which is itself a department of the University of Cambridge.

© UCLES 2014