www.XtremePapers.com

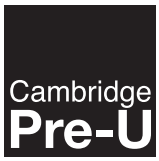

UNIVERSITY OF CAMBRIDGE INTERNATIONAL EXAMINATIONS
Cambridge International Level 3 Pre-U Certificate
Principal Subject

GEOGRAPHY **9768/01**

Paper 1 Geographical Issues **October/November 2013**

INSERT

2 hours 30 minutes

READ THESE INSTRUCTIONS FIRST

This Insert contains all the Figures referred to in the questions.

This document consists of **5** printed pages and **3** blank pages.

DC (CW/SW) 73520/6
© UCLES 2013

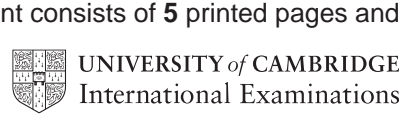

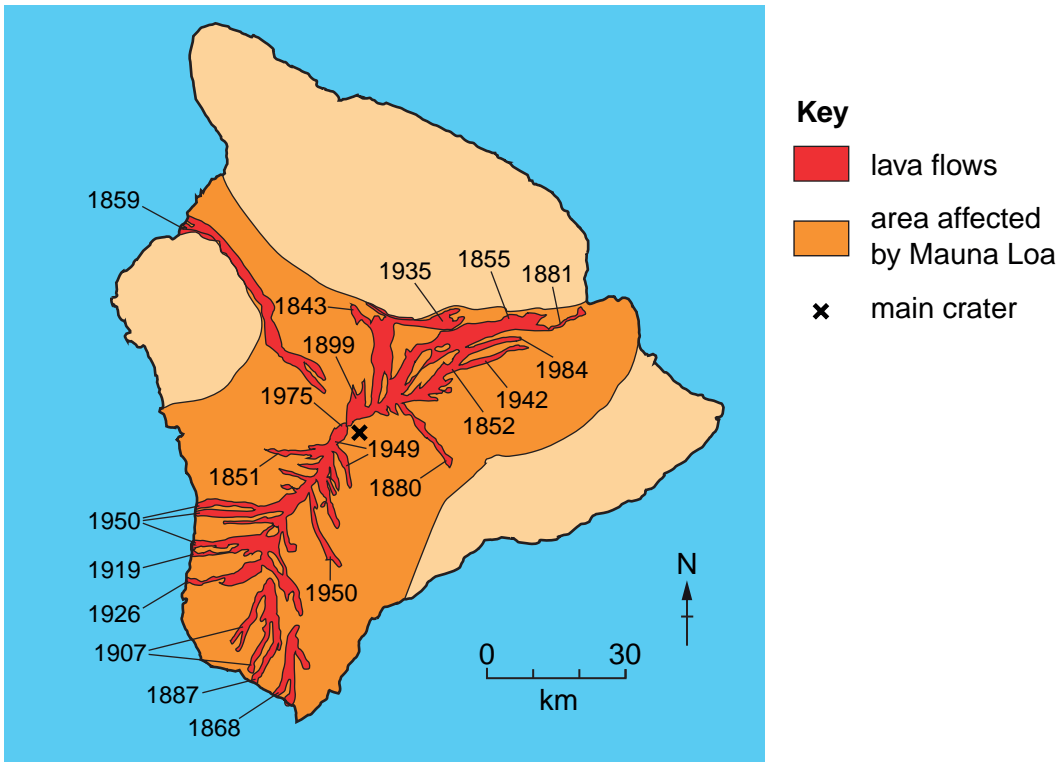

Fig. 1 for Question 1

The extent of lava flows from the Mauna Loa volcano, Hawaii, USA, since 1843

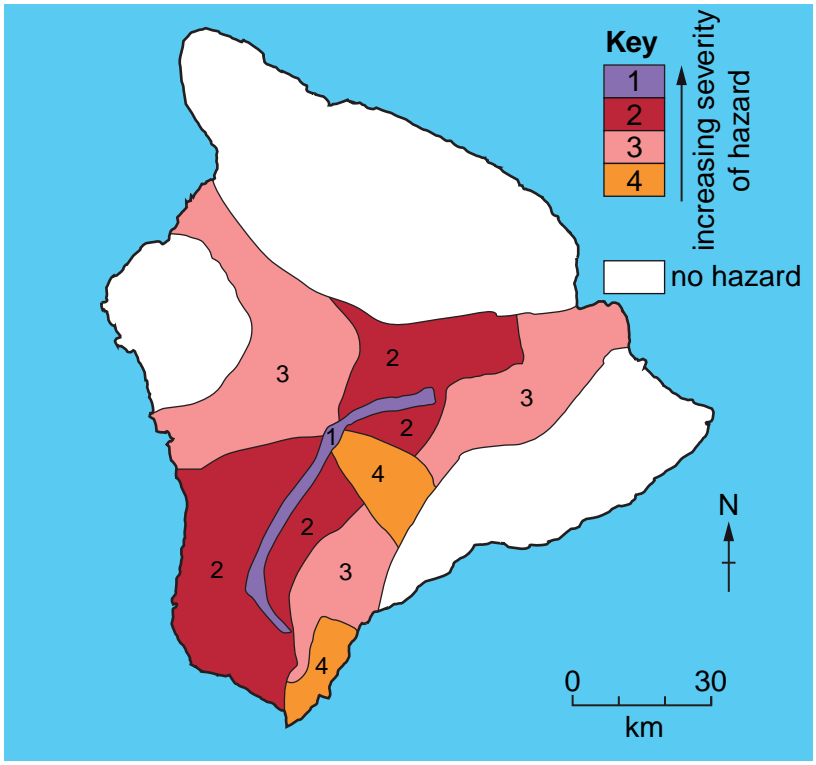

Fig. 2 for Question 1

Hazard map for Mauna Loa volcano, Hawaii

© UCLES 2013

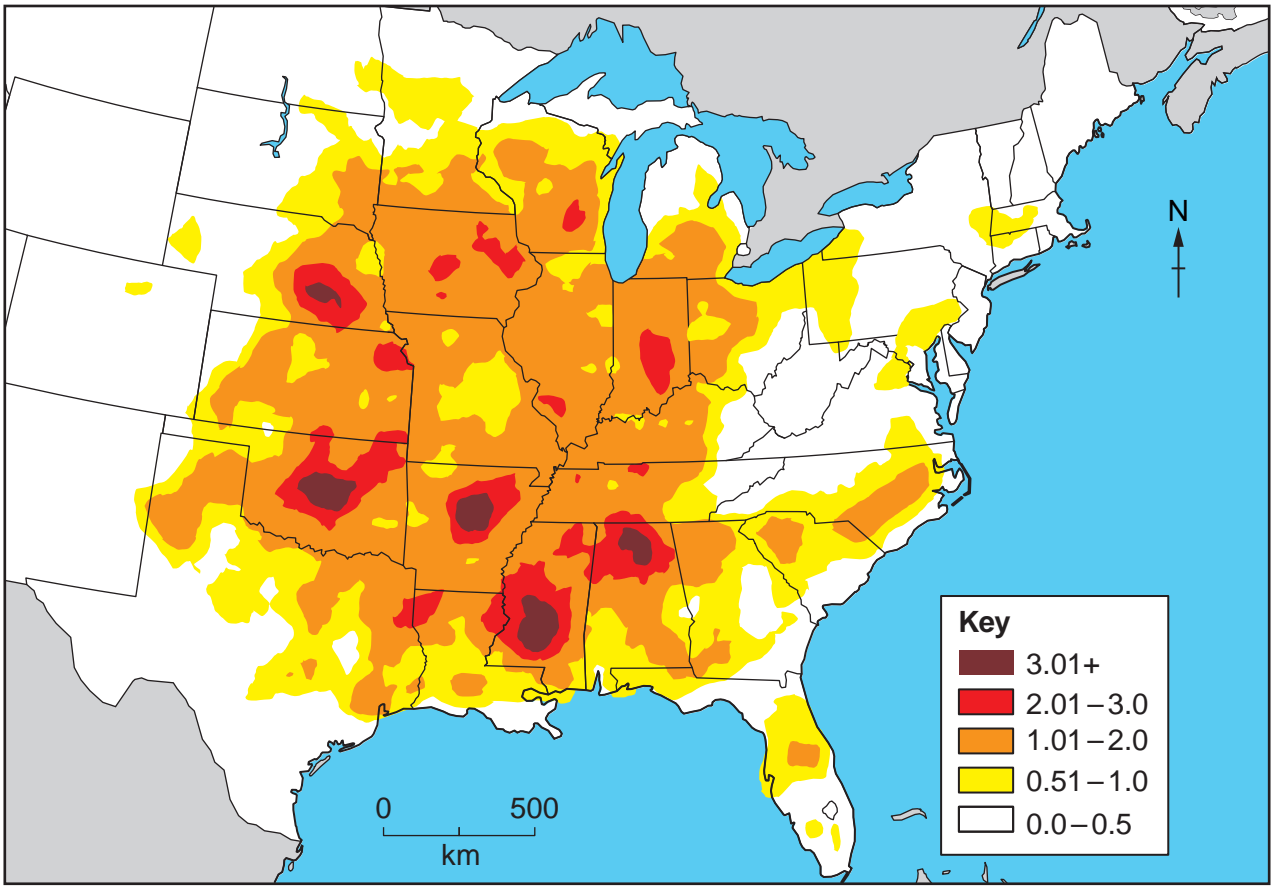

Fig. 3 for Question 2

Average number of tornado reports, per 100 square miles, in part of the USA, 1957–2006

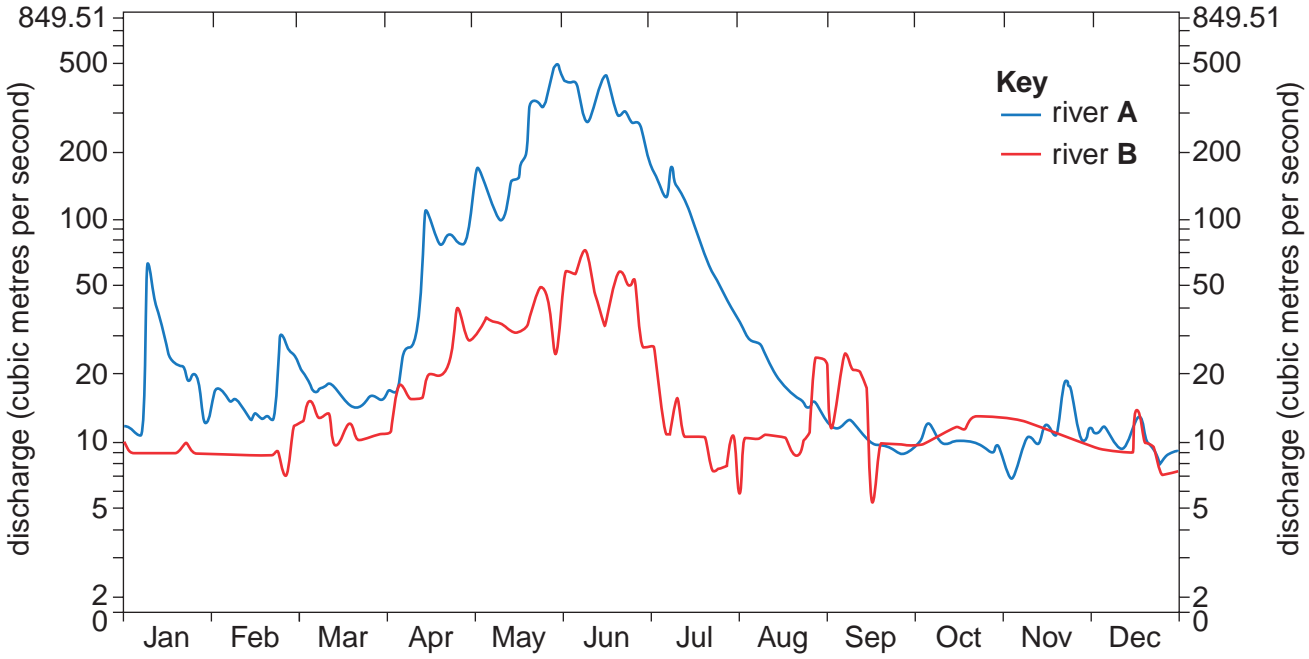

Fig. 4 for Question 3

River regimes for two mountain rivers in Washington State, USA, 2002

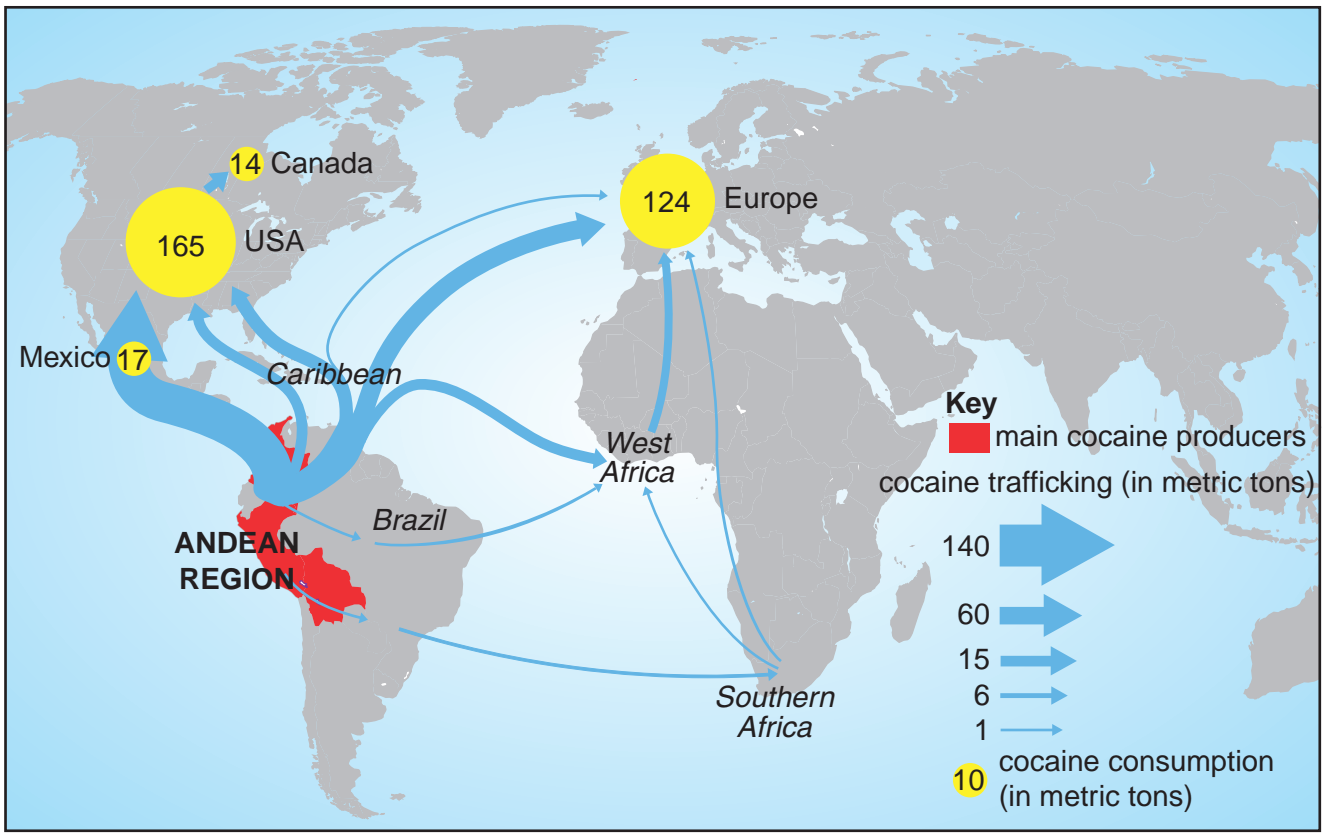

Fig. 5 for Question 4

Some of the main global flows of cocaine, and cocaine consumption, for 2008

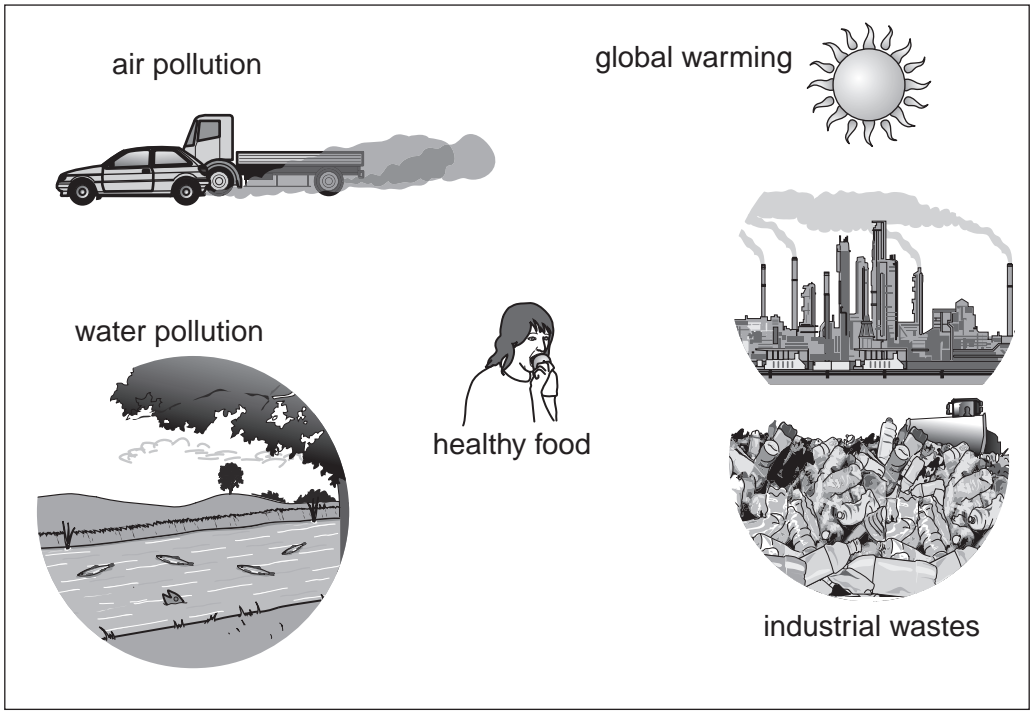

Fig. 6 for Question 5

Factors where affluence might affect health

© UCLES 2013

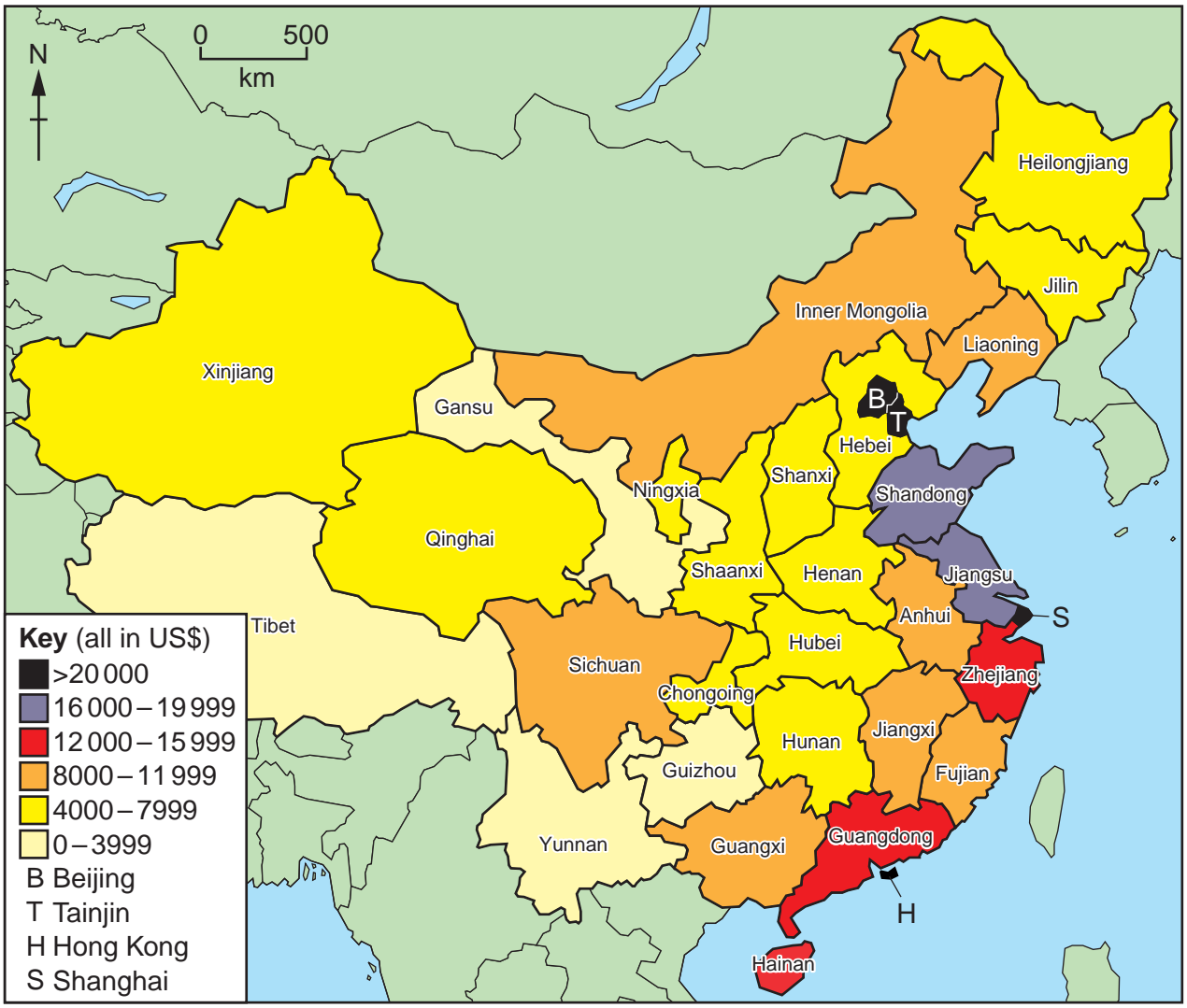

Fig. 7 for Question 6

Per capita Gross Domestic Product (GDP) for the provinces of China (in US dollars), in 2009

BLANK PAGE

BLANK PAGE

© UCLES 2013

BLANK PAGE

Permission to reproduce items where third-party owned material protected by copyright is included has been sought and cleared where possible. Every reasonable effort has been made by the publisher (UCLES) to trace copyright holders, but if any items requiring clearance have unwittingly been included, the publisher will be pleased to make amends at the earliest possible opportunity.

University of Cambridge International Examinations is part of the Cambridge Assessment Group. Cambridge Assessment is the brand name of University of Cambridge Local Examinations Syndicate (UCLES), which is itself a department of the University of Cambridge.

© UCLES 2013