www.XtremePapers.com

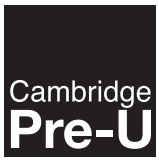

UNIVERSITY OF CAMBRIDGE INTERNATIONAL EXAMINATIONS
Cambridge International Level 3 Pre-U Certificate
Principal Subject

**GEOGRAPHY** **9768/01**

Paper 1 Geographical Issues **May/June 2013**

INSERT

**2 hours 30 minutes**

**READ THESE INSTRUCTIONS FIRST**

This Insert contains all the Figures, Photographs and the Table referred to in the questions.

This document consists of **10** printed pages and **2** blank pages.

DC (NH/JG) 65776/7
© UCLES 2013

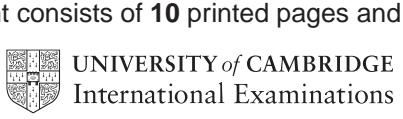

**Fig. 1 for Question 1**

**The global distribution of earthquake depths for the last 100 years**

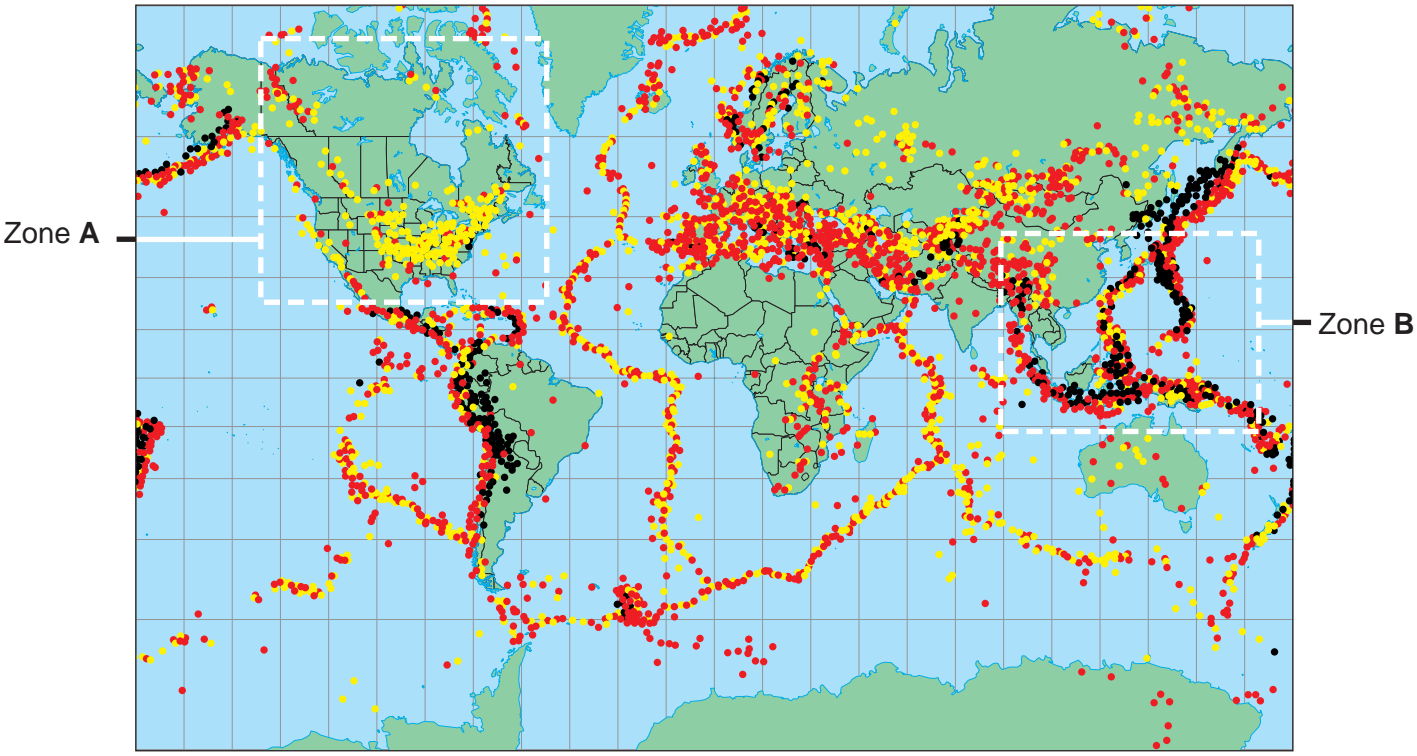


**Key**

- shallow (0–25 km)
- intermediate (26–75 km)
- deep (76–660 km)

© UCLES 2013

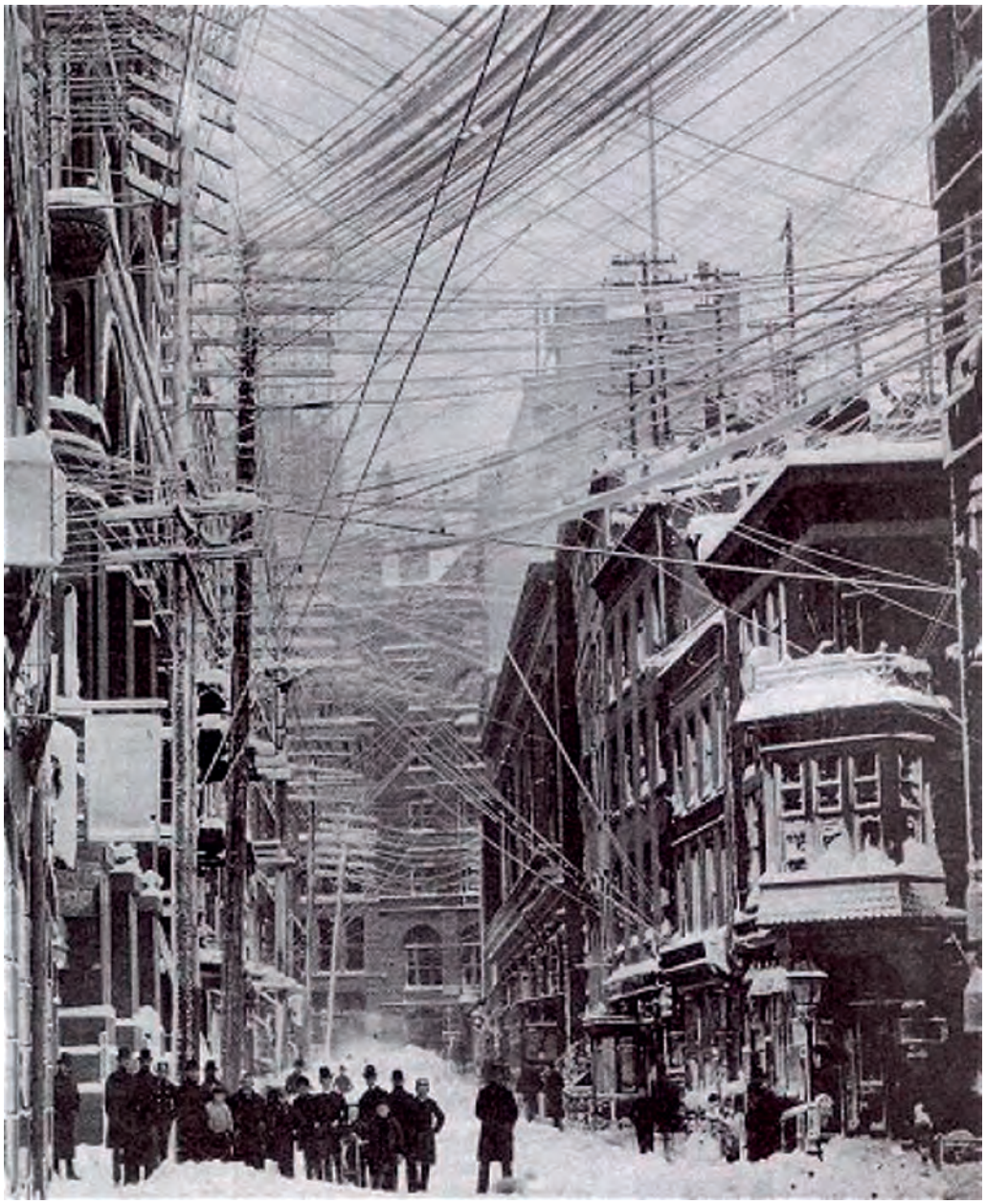

**Fig. 2A for Question 2**

**The number of blizzard events and associated injuries for the state of Wisconsin, USA, between 1982 and 2009**

**Photograph A for Question 2**

**A street in New York after the blizzard of 1888**

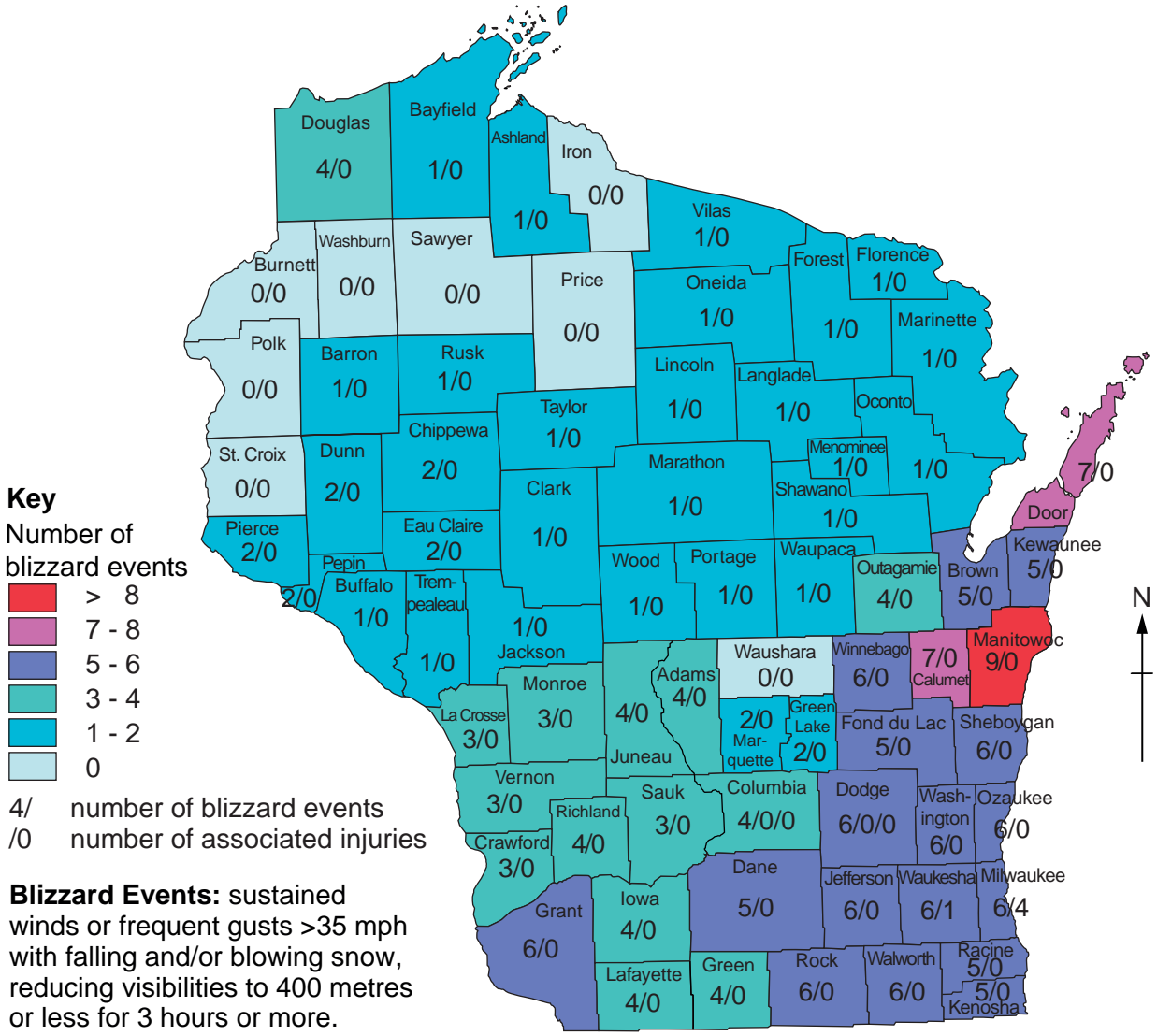


**Fig. 2B for Question 2**

**The location of Wisconsin**

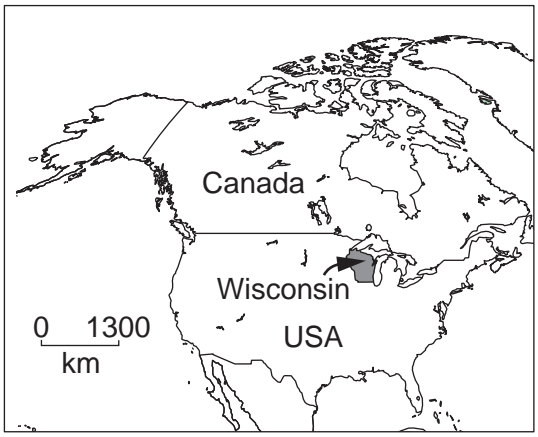


© UCLES 2013

**Fig. 3 for Question 3**

**The main components of a storm hydrograph**

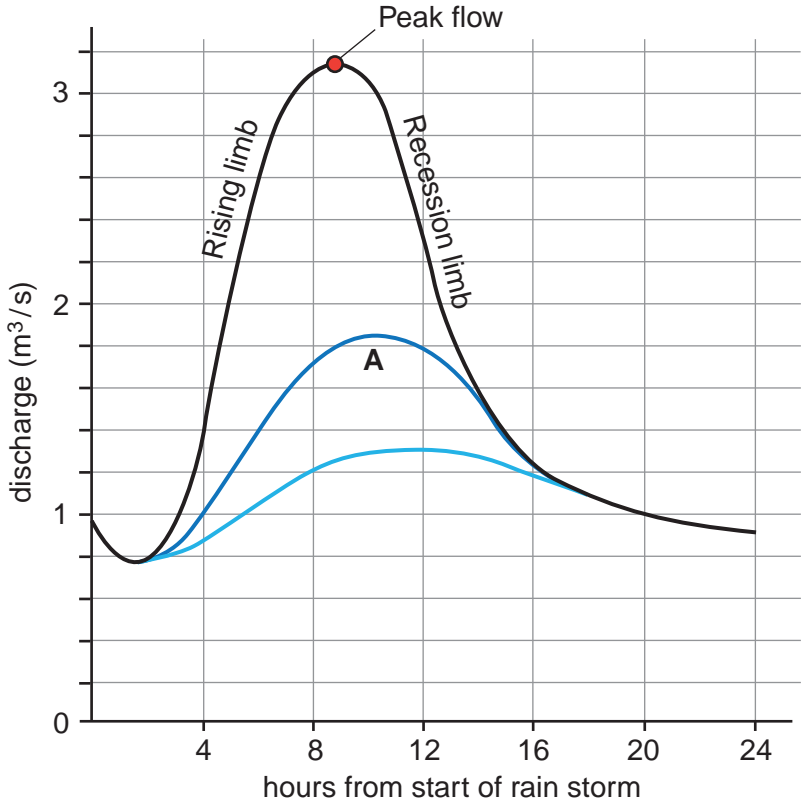

## Fig. 4 for Question 3

### The relative frequency of extreme flood events for the period 1985 to 2008

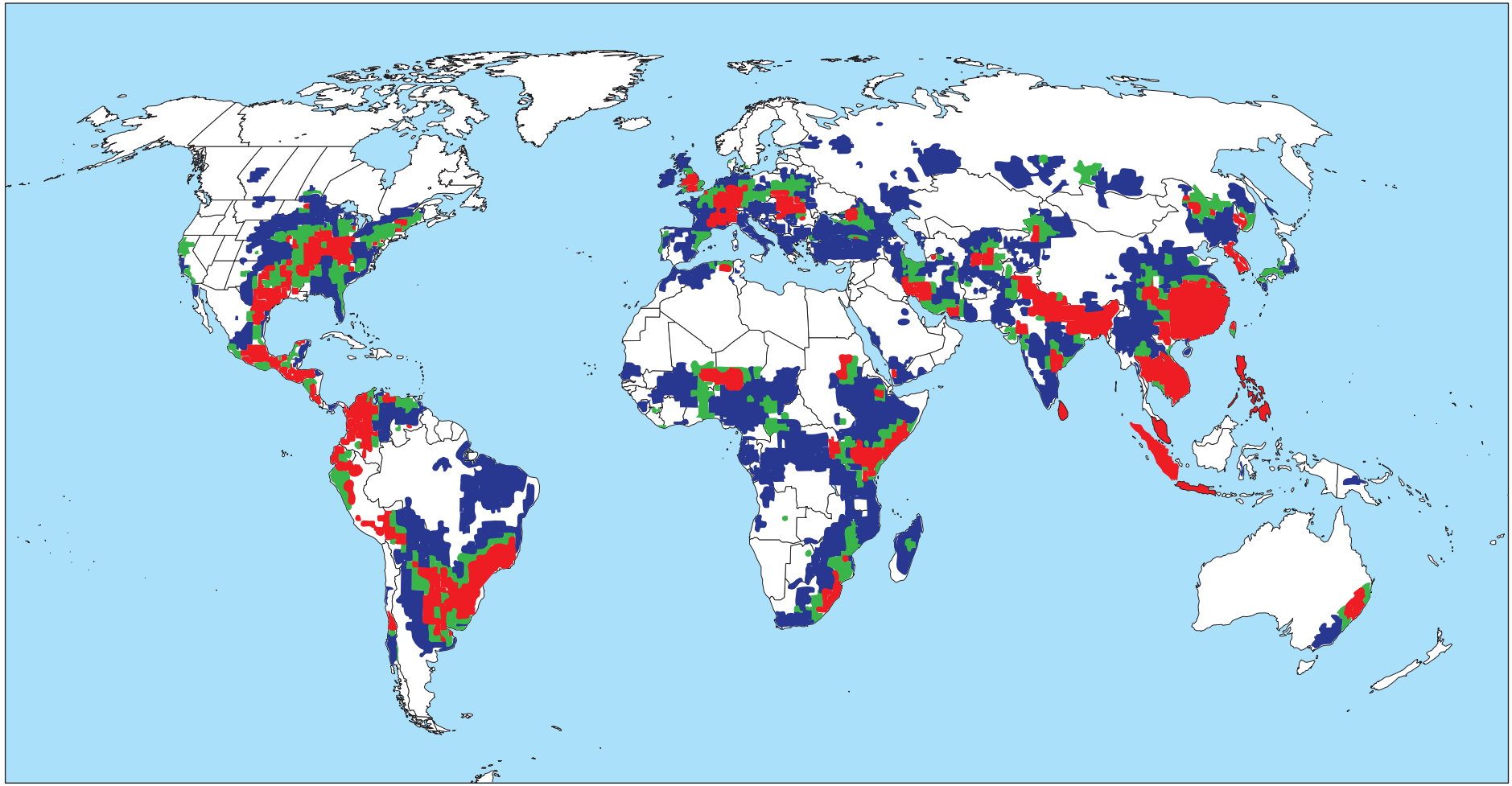

**Key**

- high
- medium
- low



© UCLES 2013

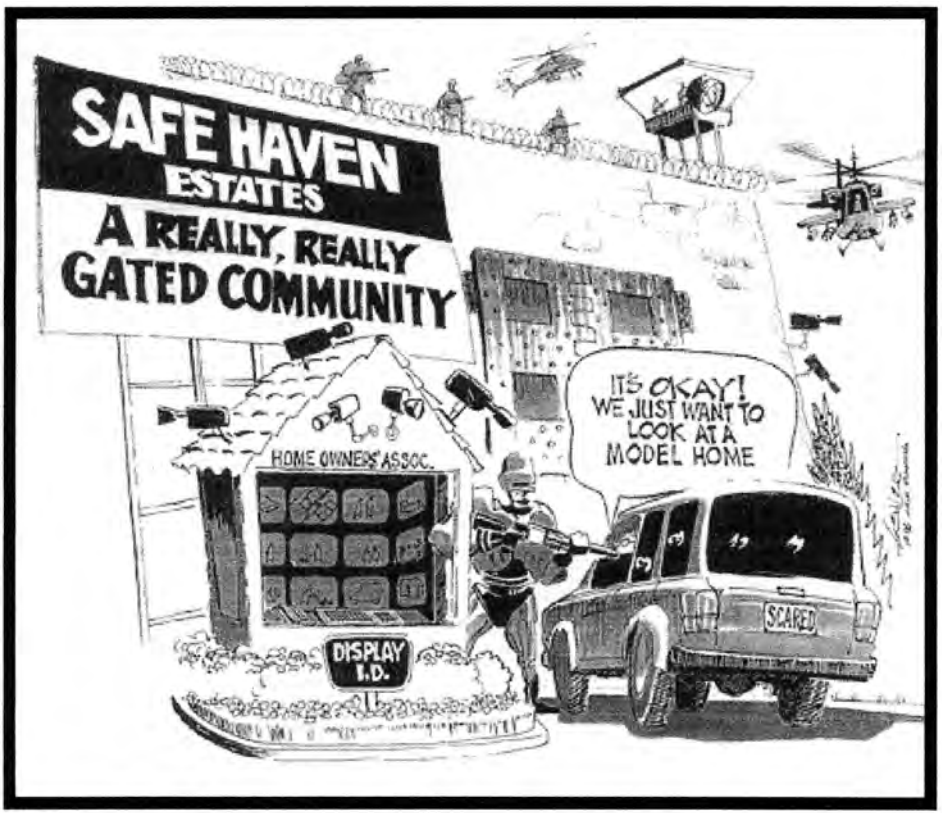

**Fig. 5 for Question 4**

**A cartoon illustrating defensible space**

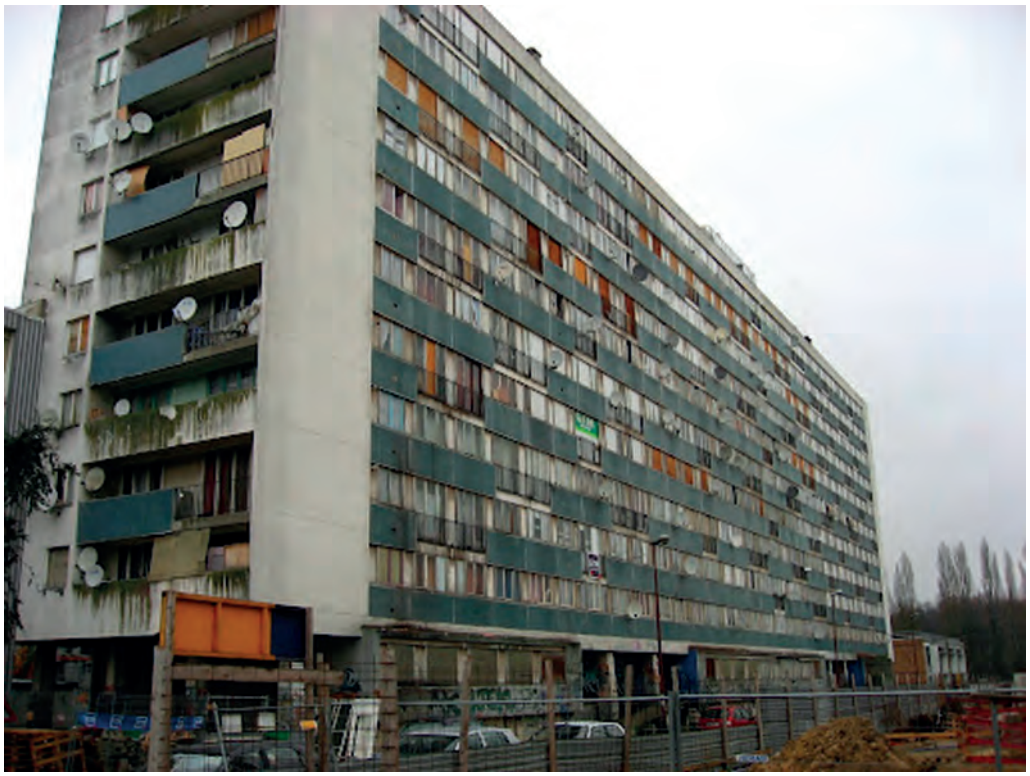

**Fig. 6 for Question 5**

**Life expectancy by country for 2008**

**Photograph B for Question 4**

**An inner city housing development**

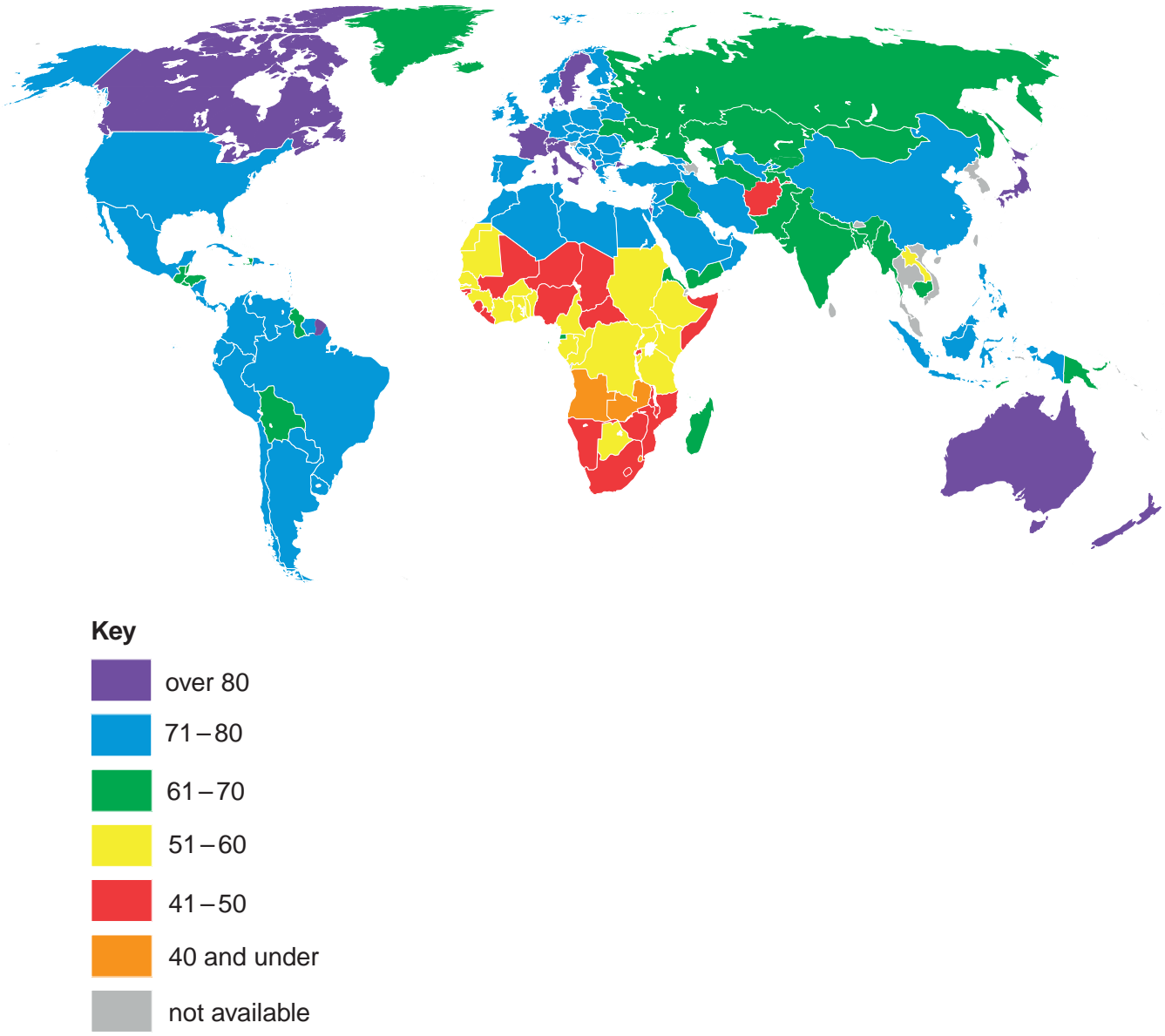


© UCLES 2013

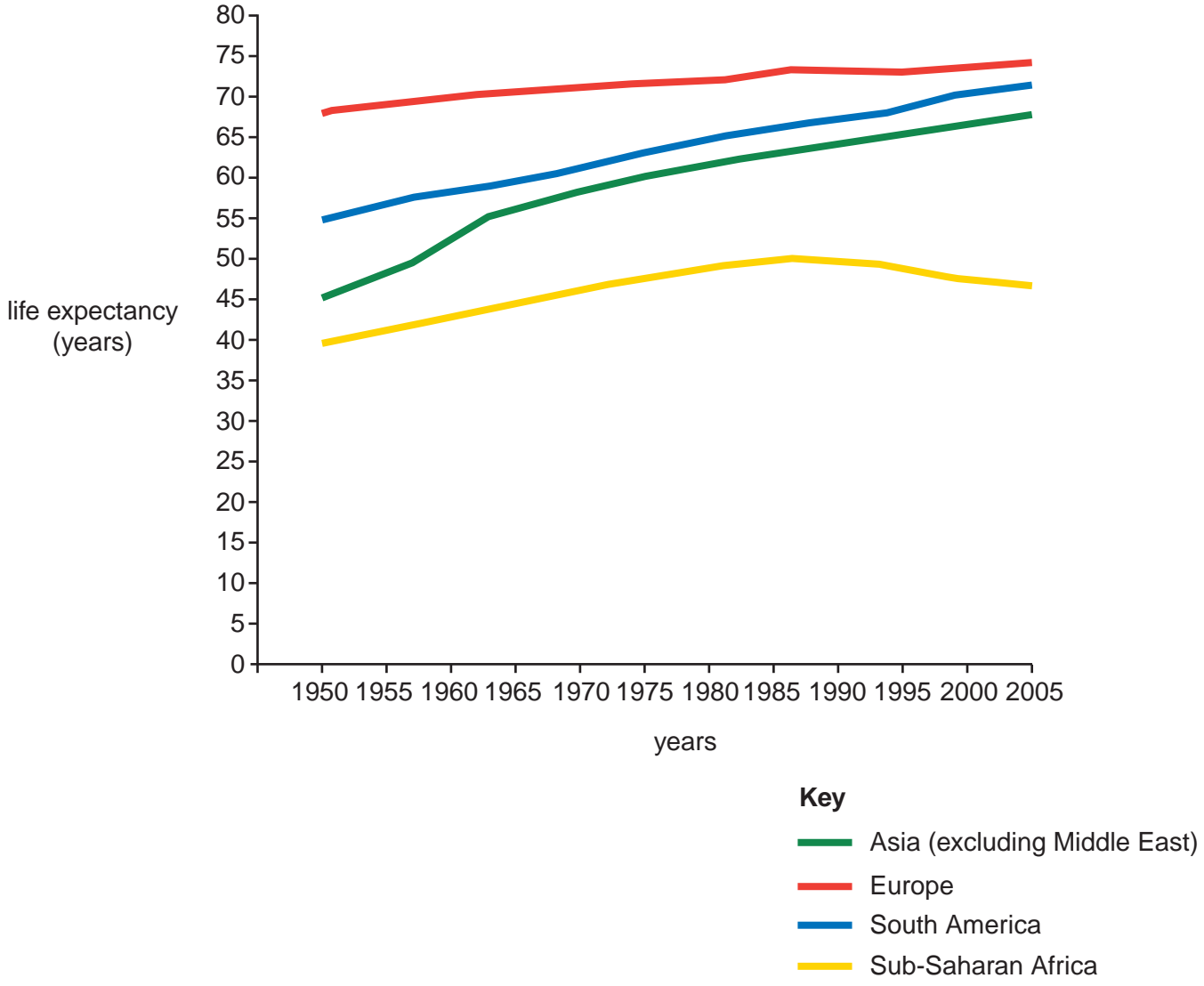

**Fig. 7 for Question 5**

**Trends in life expectancy, by selected world regions, between 1950 and 2005**

© UCLES 2013

**Table 1 for Question 6**

**Selected countries ranked by Human Development Index (HDI) and percentage of the population living on less than US$1.25 a day in 2008**

| Country | HDI Rank | % of population living on less than US$1.25 a day |
|---|---|---|
| Brazil | 85 | 4.3 |
| Indonesia | 125 | 24.6 |
| Morocco | 130 | 2.5 |
| Cambodia | 140 | 28.3 |
| Bangladesh | 147 | 49.6 |
| Cameroon | 151 | 9.6 |
| Tanzania | 154 | 67.9 |
| Uganda | 161 | 28.7 |
| Central African Republic | 180 | 62.8 |
| Niger | 186 | 43.1 |

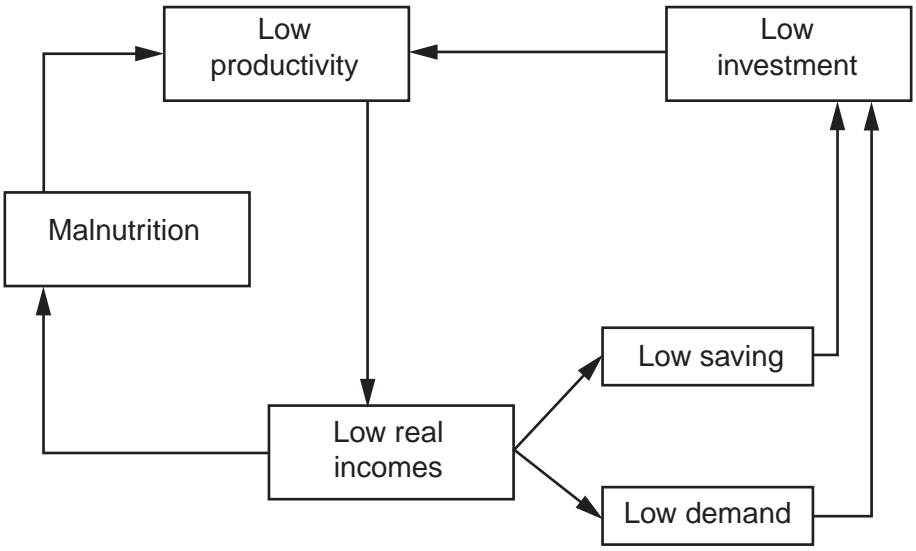

**Fig. 8 for Question 6**

**The vicious poverty cycle**

**BLANK PAGE**

**BLANK PAGE**

Permission to reproduce items where third-party owned material protected by copyright is included has been sought and cleared where possible. Every reasonable effort has been made by the publisher (UCLES) to trace copyright holders, but if any items requiring clearance have unwittingly been included, the publisher will be pleased to make amends at the earliest possible opportunity.

University of Cambridge International Examinations is part of the Cambridge Assessment Group. Cambridge Assessment is the brand name of University of Cambridge Local Examinations Syndicate (UCLES), which is itself a department of the University of Cambridge.

© UCLES 2013