PHYSICS

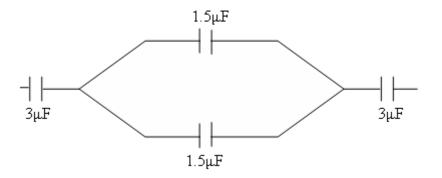
Paper – 1

Three hours and a quarter

	PHYSICS Paper – 1 (THEORY)
	Paper – 1
	(THEORY)
	Three hours and a quarter
	(The first 15 minutes of the examination are for reading the paper only.
	Candidates must NOT start writing during this time).
n	wer all questions in Part I. From Part II, answer any four questions from Section A, any three questions from Section B and any two questions from Section C.
ll	workings, including rough work, should be done on the same sheet as, and adjacent to th rest of the answer.
	The intended marks for questions are given in brackets [].
	A list of useful physical constants is given at the end of the question paper.
	PART I (40 marks) Answer all questions.
es	tion 1.
)	Each question is followed by four possible choices of answers. Choose the correct
	answer and write it in your answer sheet.
	Kirchhoff's first law deals with the conservation of
	A charge. B energy.
	C momentum.

This booklet contains 12 pages. Page 1 of 12

- (ii) When light travels from one medium to another the characteristic which does not change is the
 - A wavelength.
 - B amplitude.
 - C frequency.
 - D velocity.
- (iii) In forward bias, the width of depletion layer in a p-n junction
 - A increases.
 - B decreases.
 - C remains unchanged.
 - D first decreases and then increases.
- (iv) What is the equivalent capacitance of the following circuit?

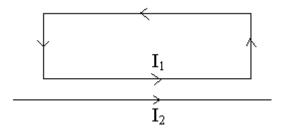


- A $3\mu F$
- B $2\mu F$
- C $1.5\mu F$
- D $1\mu F$

BHSEC/11A/2010 Page 2 of 12

Student Bounts, com

- (v) The magnetic field lines
 - A cannot intersect at all.
 - B intersect at the neutral point.
 - C intersect near the north and south poles.
 - D depend upon the position of the magnet.
- (vi) A rectangular loop carrying a current I_1 is placed near a long straight wire as shown in the figure.



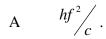
If the wire carries a current I_2 and is parallel to one of the sides of the loop, then the loop will

- A rotate about the axis parallel to the wire.
- B move away from the wire.
- C move towards the wire.
- D remain stationary.
- (vii) A single slit diffraction pattern is obtained using a beam of red light. What will happen if the red light is replaced by blue light?
 - A Diffraction fringes become narrow and crowded together.
 - B Diffraction fringes become broad and farther apart.
 - C There is no change in diffraction pattern.
 - D Diffraction pattern disappears.

DUCDC/11 / /0010

BHSEC/11A/2010 Page 3 of 12

THE THEOUNEY. COM If c is the velocity of light then momentum of photon of frequency f is



B
$$\frac{hf}{c}$$
.

C
$$f/c$$
.

D
$$hfc^2$$
.

(ix) The energy of an electron in the first orbit of an atom is -27.2 eV. What will be the energy in the third orbit?

A
$$3.02eV$$

C
$$-3.02eV$$

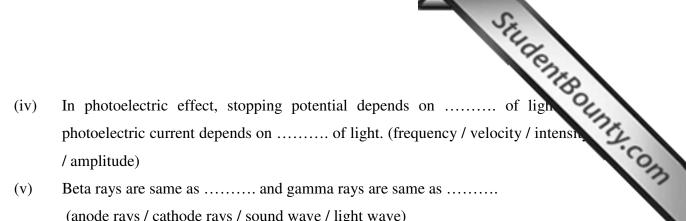
- The critical mass of a fission reaction is the (x)
 - A size of the reactor core.
 - В minimum mass for a chain reaction.
 - \mathbf{C} maximum mass for a chain reaction.
 - D size of the fuel and the size of the moderator.

(b) Choose the correct word/s given in the brackets and write them in your answer sheets. [6]

- (i) The of the material of a prism for any two colours may be defined as the ratio of angular dispersion for these two colours to the suffered by the mean light. (chromatic aberration / dispersive power / deviation / dispersion)
- The path difference for maxima is and for minima is (ii)

$$(n\lambda/2n\lambda/(2n+1)\frac{\lambda}{2}/(3n+1)\frac{\lambda}{2})$$

The base of a transistor is always and doped compared to the (iii) emitter and collector. (thicker / thinner / lightly / heavily)



- (v) Beta rays are same as and gamma rays are same as (anode rays / cathode rays / sound wave / light wave)
- The depolarizer used in a Leclanche cell is while is used in a (vi) Daniel cell. (NH₄Cl / MnO₂ / CuSO₄ / H₂SO₄)

Match the items of column A with the items in column B. Rewrite the correct (c) pairs in your answer sheet.

(a) longitudinal wave
(b) energy to mass
(c) $f_0 < f_e$
(d) transverse wave
(e) $f_0 > f$
. 2
(f) Δmc^2
(e) $f_0 > f_e$ (f) Δmc^2 (g) $C = \frac{\mathcal{E}_0 A}{d}$
(h) stationary orbit
(i) heat wave
(j) $C = 4\pi\varepsilon_0 r$

(d) Write True or False and give reasons for the false statements.

- In LED, the junction diode is reverse biased. (i)
- (ii) Compton shift depends on scattering angle θ of recoil electron.
- (iii) Neutral temperature changes with change in temperature of cold junction of the same thermocouple.
- (iv) Dielectric substance placed between two plates of a capacitor increases the potential energy of the plates.

BHSEC/11A/2010 Page 5 of 12 [4]

[4]

(e) Answer the following questions.

- StudentBounts.com When a current of 2mA flows through a coil, a magnetic flux of 6µWb is (i) produced. What is the self inductance of the coil?
- Derive the relation between the energy and the momentum of a photon. (ii)
- (iii) Deduce the magnetic field 'B' due to a long straight conductor carrying current I using Ampere circuital law.
 - [2]
- (iv) Write the truth table for the combination of the gates shown in the figure. [2]



- (v) Complete the following nuclear reactions. [2]
 - $_{13}A^{27} + _{0}n^{1} \rightarrow _{11}Na^{24} + \dots$
 - $_{1}H^{1} + _{1}H^{1} \rightarrow _{1}H^{2} + \dots$ 2.
- (vi) Write down the relationship between relative permeability and magnetic 1. susceptibility. [1]
 - The decay constant of the radioactive element radium is 4.28×10^{-4} year⁻¹. 2. What will be its half-life? [1]
- (vii) Write any *two* conclusions drawn from Rutherford scattering experiment. [2]
- In Young's double slit experiment, the separation between the (viii) 1. slits is halved. What happens to the fringe width? [1]
 - 2. Write down the relationship between angle of polarization and refractive index of the medium. [1]

Page 6 of 12 BHSEC/11A/2010

PART II

SECTION A (28 marks)

Question 2.

PART II SECTION A (28 marks) Answer any four questions. Question 2. (a) Name the factors on which capacitance of a parallel plate capacitor depends. Give the corresponding relation. (b) An α-particle is accelerated to a potential 10 ⁶ volt from the position of rest. Calculate its energy in electron volt. (c) Write any three differences between Joule's heating effect and Peltiers' effect. (a) State Kirchoff's laws for electrical circuit. (b) A power line of resistance 0.4Ω carries a constant current of 90A. How much energy is lost per day in the form of heat in the line? (c) Distinguish between paramagnetic and diamagnetic substances. (a) Obtain an expression for potential energy of a system of three charges. (a) Obtain an expression for potential energy of a hollow sphere. State how the values of electric intensity E and potential V vary: (i) inside the sphere and (ii) outside the sphere. (c) Mention any two special properties of an LCR circuit at resonance. [2] Question 5. (a) What is the nature of a magnetic field in a moving coil galvanometer? State its importance and briefly explain how it can be achieved. (b) Give two advantages of a moving coil galvanometer over a tangent galvanometer. [2] (c) An induced current has no direction of its own. Explain.		2	
An ame the factors on which capacitance of a parallel plate capacitor depends. Give the corresponding relation. (2) (b) An α-particle is accelerated to a potential 10 ⁶ volt from the position of rest. Calculate its energy in electron volt. (2) (c) Write any three differences between Joule's heating effect and Peltiers' effect. (3) Question 3. (a) State Kirchoff's laws for electrical circuit. (b) A power line of resistance 0.4Ω carries a constant current of 90A. How much energy is lost per day in the form of heat in the line? (c) Distinguish between paramagnetic and diamagnetic substances. (3) Question 4. (a) Obtain an expression for potential energy of a system of three charges. (b) An electric charge is uniformly distributed on the surface of a hollow sphere. State how the values of electric intensity E and potential V vary: (i) inside the sphere and (ii) outside the sphere. (c) Mention any two special properties of an LCR circuit at resonance. [2] Question 5. (a) What is the nature of a magnetic field in a moving coil galvanometer? State its importance and briefly explain how it can be achieved. [3] (b) Give two advantages of a moving coil galvanometer over a tangent galvanometer. [2]		THE	
An an ether factors on which capacitance of a parallel plate capacitor depends. Give the corresponding relation. (b) An α-particle is accelerated to a potential 10 ⁶ volt from the position of rest. Calculate its energy in electron volt. (c) Write any three differences between Joule's heating effect and Peltiers' effect. [2] Question 3. (a) State Kirchoff's laws for electrical circuit. (b) A power line of resistance 0.4Ω carries a constant current of 90A. How much energy is lost per day in the form of heat in the line? (c) Distinguish between paramagnetic and diamagnetic substances. [3] Question 4. (a) Obtain an expression for potential energy of a system of three charges. (a) An electric charge is uniformly distributed on the surface of a hollow sphere. State how the values of electric intensity E and potential V vary: (i) inside the sphere and (ii) outside the sphere. (c) Mention any two special properties of an LCR circuit at resonance. [2] Question 5. (a) What is the nature of a magnetic field in a moving coil galvanometer? State its importance and briefly explain how it can be achieved. [3] (b) Give two advantages of a moving coil galvanometer over a tangent galvanometer. [2]		C. C	6
An an ether factors on which capacitance of a parallel plate capacitor depends. Give the corresponding relation. (b) An α-particle is accelerated to a potential 10 ⁶ volt from the position of rest. Calculate its energy in electron volt. (c) Write any three differences between Joule's heating effect and Peltiers' effect. [2] Question 3. (a) State Kirchoff's laws for electrical circuit. (b) A power line of resistance 0.4Ω carries a constant current of 90A. How much energy is lost per day in the form of heat in the line? (c) Distinguish between paramagnetic and diamagnetic substances. [3] Question 4. (a) Obtain an expression for potential energy of a system of three charges. (a) An electric charge is uniformly distributed on the surface of a hollow sphere. State how the values of electric intensity E and potential V vary: (i) inside the sphere and (ii) outside the sphere. (c) Mention any two special properties of an LCR circuit at resonance. [2] Question 5. (a) What is the nature of a magnetic field in a moving coil galvanometer? State its importance and briefly explain how it can be achieved. [3] (b) Give two advantages of a moving coil galvanometer over a tangent galvanometer. [2]		PART II	SOL
An an ether factors on which capacitance of a parallel plate capacitor depends. Give the corresponding relation. (b) An α-particle is accelerated to a potential 10 ⁶ volt from the position of rest. Calculate its energy in electron volt. (c) Write any three differences between Joule's heating effect and Peltiers' effect. [2] Question 3. (a) State Kirchoff's laws for electrical circuit. (b) A power line of resistance 0.4Ω carries a constant current of 90A. How much energy is lost per day in the form of heat in the line? (c) Distinguish between paramagnetic and diamagnetic substances. [3] Question 4. (a) Obtain an expression for potential energy of a system of three charges. (a) An electric charge is uniformly distributed on the surface of a hollow sphere. State how the values of electric intensity E and potential V vary: (i) inside the sphere and (ii) outside the sphere. (c) Mention any two special properties of an LCR circuit at resonance. [2] Question 5. (a) What is the nature of a magnetic field in a moving coil galvanometer? State its importance and briefly explain how it can be achieved. [3] (b) Give two advantages of a moving coil galvanometer over a tangent galvanometer. [2]		SECTION A (28 marks)	34
An an ether factors on which capacitance of a parallel plate capacitor depends. Give the corresponding relation. (b) An α-particle is accelerated to a potential 10 ⁶ volt from the position of rest. Calculate its energy in electron volt. (c) Write any three differences between Joule's heating effect and Peltiers' effect. [2] Question 3. (a) State Kirchoff's laws for electrical circuit. (b) A power line of resistance 0.4Ω carries a constant current of 90A. How much energy is lost per day in the form of heat in the line? (c) Distinguish between paramagnetic and diamagnetic substances. [3] Question 4. (a) Obtain an expression for potential energy of a system of three charges. (a) An electric charge is uniformly distributed on the surface of a hollow sphere. State how the values of electric intensity E and potential V vary: (i) inside the sphere and (ii) outside the sphere. (c) Mention any two special properties of an LCR circuit at resonance. [2] Question 5. (a) What is the nature of a magnetic field in a moving coil galvanometer? State its importance and briefly explain how it can be achieved. [3] (b) Give two advantages of a moving coil galvanometer over a tangent galvanometer. [2]		Answer any four questions.	. Col
(a) Name the factors on which capacitance of a parallel plate capacitor depends. Give the corresponding relation. (b) An α-particle is accelerated to a potential 10 ⁶ volt from the position of rest. Calculate its energy in electron volt. (c) Write any three differences between Joule's heating effect and Peltiers' effect. (a) State Kirchoff's laws for electrical circuit. (b) A power line of resistance 0.4Ω carries a constant current of 90A. How much energy is lost per day in the form of heat in the line? (c) Distinguish between paramagnetic and diamagnetic substances. (3) Question 4. (a) Obtain an expression for potential energy of a system of three charges. (a) Obtain an expression for potential energy of a hollow sphere. State how the values of electric intensity E and potential V vary: (i) inside the sphere and (ii) outside the sphere. (c) Mention any two special properties of an LCR circuit at resonance. [2] Question 5. (a) What is the nature of a magnetic field in a moving coil galvanometer? State its importance and briefly explain how it can be achieved. [3] (b) Give two advantages of a moving coil galvanometer over a tangent galvanometer. [2]	0		13
Give the corresponding relation. (b) An α-particle is accelerated to a potential 10 ⁶ volt from the position of rest. Calculate its energy in electron volt. (c) Write any three differences between Joule's heating effect and Peltiers' effect. [2] Question 3. (a) State Kirchoff's laws for electrical circuit. (b) A power line of resistance 0.4Ω carries a constant current of 90A. How much energy is lost per day in the form of heat in the line? (c) Distinguish between paramagnetic and diamagnetic substances. [3] Question 4. (a) Obtain an expression for potential energy of a system of three charges. (b) An electric charge is uniformly distributed on the surface of a hollow sphere. State how the values of electric intensity E and potential V vary: (i) inside the sphere and (ii) outside the sphere. (c) Mention any two special properties of an LCR circuit at resonance. [2] Question 5. (a) What is the nature of a magnetic field in a moving coil galvanometer? State its importance and briefly explain how it can be achieved. [3] (b) Give two advantages of a moving coil galvanometer over a tangent galvanometer. [2]	_		
 (b) An α-particle is accelerated to a potential 10⁶ volt from the position of rest. Calculate its energy in electron volt. (c) Write any three differences between Joule's heating effect and Peltiers' effect. [2] (c) Write any three differences between Joule's heating effect and Peltiers' effect. [3] Question 3. (a) State Kirchoff's laws for electrical circuit. (b) A power line of resistance 0.4Ω carries a constant current of 90A. How much energy is lost per day in the form of heat in the line? (c) Distinguish between paramagnetic and diamagnetic substances. [3] Question 4. (a) Obtain an expression for potential energy of a system of three charges. (b) An electric charge is uniformly distributed on the surface of a hollow sphere. State how the values of electric intensity E and potential V vary: (i) inside the sphere and (ii) outside the sphere. (c) Mention any two special properties of an LCR circuit at resonance. [2] Question 5. (a) What is the nature of a magnetic field in a moving coil galvanometer? State its importance and briefly explain how it can be achieved. [3] (b) Give two advantages of a moving coil galvanometer over a tangent galvanometer. [2] 	(a)		
Calculate its energy in electron volt. (c) Write any three differences between Joule's heating effect and Peltiers' effect. [3] Question 3. (a) State Kirchoff's laws for electrical circuit. (b) A power line of resistance 0.4Ω carries a constant current of 90A. How much energy is lost per day in the form of heat in the line? (c) Distinguish between paramagnetic and diamagnetic substances. [3] Question 4. (a) Obtain an expression for potential energy of a system of three charges. (b) An electric charge is uniformly distributed on the surface of a hollow sphere. State how the values of electric intensity E and potential V vary: (i) inside the sphere and (ii) outside the sphere. (c) Mention any two special properties of an LCR circuit at resonance. [2] Question 5. (a) What is the nature of a magnetic field in a moving coil galvanometer? State its importance and briefly explain how it can be achieved. [3] (b) Give two advantages of a moving coil galvanometer over a tangent galvanometer. [2]			[2]
Question 3. (a) State Kirchoff's laws for electrical circuit. [2] (b) A power line of resistance 0.4Ω carries a constant current of 90A. How much energy is lost per day in the form of heat in the line? [2] (c) Distinguish between paramagnetic and diamagnetic substances. [3] Question 4. (a) Obtain an expression for potential energy of a system of three charges. [3] (b) An electric charge is uniformly distributed on the surface of a hollow sphere. State how the values of electric intensity E and potential V vary: [2] (i) inside the sphere and (ii) outside the sphere. [2] (c) Mention any two special properties of an LCR circuit at resonance. [2] Question 5. (a) What is the nature of a magnetic field in a moving coil galvanometer? State its importance and briefly explain how it can be achieved. [3] (b) Give two advantages of a moving coil galvanometer over a tangent galvanometer. [2]	(b)	An α -particle is accelerated to a potential 10° volt from the position of rest.	
 Question 3. (a) State Kirchoff's laws for electrical circuit. (b) A power line of resistance 0.4Ω carries a constant current of 90A. How much energy is lost per day in the form of heat in the line? (c) Distinguish between paramagnetic and diamagnetic substances. Question 4. (a) Obtain an expression for potential energy of a system of three charges. (b) An electric charge is uniformly distributed on the surface of a hollow sphere. State how the values of electric intensity E and potential V vary: (i) inside the sphere and (ii) outside the sphere. (c) Mention any two special properties of an LCR circuit at resonance. Question 5. (a) What is the nature of a magnetic field in a moving coil galvanometer? State its importance and briefly explain how it can be achieved. [3] (b) Give two advantages of a moving coil galvanometer over a tangent galvanometer. [2] 		Calculate its energy in electron volt.	[2]
 (a) State Kirchoff's laws for electrical circuit. (b) A power line of resistance 0.4Ω carries a constant current of 90A. How much energy is lost per day in the form of heat in the line? (c) Distinguish between paramagnetic and diamagnetic substances. [3] Question 4. (a) Obtain an expression for potential energy of a system of three charges. (b) An electric charge is uniformly distributed on the surface of a hollow sphere. State how the values of electric intensity E and potential V vary: (i) inside the sphere and (ii) outside the sphere. (c) Mention any two special properties of an LCR circuit at resonance. [2] Question 5. (a) What is the nature of a magnetic field in a moving coil galvanometer? State its importance and briefly explain how it can be achieved. [3] (b) Give two advantages of a moving coil galvanometer over a tangent galvanometer. [2] 	(c)	Write any <i>three</i> differences between Joule's heating effect and Peltiers' effect.	[3]
 (b) A power line of resistance 0.4Ω carries a constant current of 90A. How much energy is lost per day in the form of heat in the line? [2] (c) Distinguish between paramagnetic and diamagnetic substances. [3] Question 4. (a) Obtain an expression for potential energy of a system of three charges. [3] (b) An electric charge is uniformly distributed on the surface of a hollow sphere. State how the values of electric intensity E and potential V vary: [2] (i) inside the sphere and (ii) outside the sphere. (c) Mention any two special properties of an LCR circuit at resonance. [2] Question 5. (a) What is the nature of a magnetic field in a moving coil galvanometer? State its importance and briefly explain how it can be achieved. [3] (b) Give two advantages of a moving coil galvanometer over a tangent galvanometer. [2] 	Ques	stion 3.	
is lost per day in the form of heat in the line? [2] (c) Distinguish between paramagnetic and diamagnetic substances. [3] Question 4. (a) Obtain an expression for potential energy of a system of three charges. [3] (b) An electric charge is uniformly distributed on the surface of a hollow sphere. State how the values of electric intensity E and potential V vary: [1] (i) inside the sphere and (ii) outside the sphere. (c) Mention any two special properties of an LCR circuit at resonance. [2] Question 5. (a) What is the nature of a magnetic field in a moving coil galvanometer? State its importance and briefly explain how it can be achieved. [3] (b) Give two advantages of a moving coil galvanometer over a tangent galvanometer. [2]	(a)	State Kirchoff's laws for electrical circuit.	[2]
(c) Distinguish between paramagnetic and diamagnetic substances. [3] Question 4. (a) Obtain an expression for potential energy of a system of three charges. [3] (b) An electric charge is uniformly distributed on the surface of a hollow sphere. State how the values of electric intensity E and potential V vary: [2] (i) inside the sphere and (ii) outside the sphere. (c) Mention any two special properties of an LCR circuit at resonance. [2] Question 5. (a) What is the nature of a magnetic field in a moving coil galvanometer? State its importance and briefly explain how it can be achieved. [3] (b) Give two advantages of a moving coil galvanometer over a tangent galvanometer. [2]	(b)	A power line of resistance 0.4Ω carries a constant current of 90A. How much energy	
Question 4. (a) Obtain an expression for potential energy of a system of three charges. (b) An electric charge is uniformly distributed on the surface of a hollow sphere. State how the values of electric intensity E and potential V vary: (i) inside the sphere and (ii) outside the sphere. (c) Mention any two special properties of an LCR circuit at resonance. [2] Question 5. (a) What is the nature of a magnetic field in a moving coil galvanometer? State its importance and briefly explain how it can be achieved. [3] (b) Give two advantages of a moving coil galvanometer over a tangent galvanometer. [2]		is lost per day in the form of heat in the line?	[2]
(a) Obtain an expression for potential energy of a system of three charges. (b) An electric charge is uniformly distributed on the surface of a hollow sphere. State how the values of electric intensity E and potential V vary: (i) inside the sphere and (ii) outside the sphere. (c) Mention any <i>two</i> special properties of an LCR circuit at resonance. [2] Question 5. (a) What is the nature of a magnetic field in a moving coil galvanometer? State its importance and briefly explain how it can be achieved. [3] (b) Give <i>two</i> advantages of a moving coil galvanometer over a tangent galvanometer. [2]	(c)	Distinguish between paramagnetic and diamagnetic substances.	[3]
(a) Obtain an expression for potential energy of a system of three charges. (b) An electric charge is uniformly distributed on the surface of a hollow sphere. State how the values of electric intensity E and potential V vary: (i) inside the sphere and (ii) outside the sphere. (c) Mention any <i>two</i> special properties of an LCR circuit at resonance. [2] Question 5. (a) What is the nature of a magnetic field in a moving coil galvanometer? State its importance and briefly explain how it can be achieved. [3] (b) Give <i>two</i> advantages of a moving coil galvanometer over a tangent galvanometer. [2]	Ques	stion 4.	
(b) An electric charge is uniformly distributed on the surface of a hollow sphere. State how the values of electric intensity E and potential V vary: (i) inside the sphere and (ii) outside the sphere. (c) Mention any <i>two</i> special properties of an LCR circuit at resonance. [2] Question 5. (a) What is the nature of a magnetic field in a moving coil galvanometer? State its importance and briefly explain how it can be achieved. [3] (b) Give <i>two</i> advantages of a moving coil galvanometer over a tangent galvanometer. [2]			[3]
State how the values of electric intensity E and potential V vary: (i) inside the sphere and (ii) outside the sphere. (c) Mention any <i>two</i> special properties of an LCR circuit at resonance. [2] Question 5. (a) What is the nature of a magnetic field in a moving coil galvanometer? State its importance and briefly explain how it can be achieved. [3] (b) Give <i>two</i> advantages of a moving coil galvanometer over a tangent galvanometer. [2]			
 (i) inside the sphere and (ii) outside the sphere. (c) Mention any two special properties of an LCR circuit at resonance. [2] Question 5. (a) What is the nature of a magnetic field in a moving coil galvanometer? State its importance and briefly explain how it can be achieved. [3] (b) Give two advantages of a moving coil galvanometer over a tangent galvanometer. [2] 	` '	-	[2]
(ii) outside the sphere. (c) Mention any <i>two</i> special properties of an LCR circuit at resonance. [2] Question 5. (a) What is the nature of a magnetic field in a moving coil galvanometer? State its importance and briefly explain how it can be achieved. [3] (b) Give <i>two</i> advantages of a moving coil galvanometer over a tangent galvanometer. [2]		* * *	
(c) Mention any <i>two</i> special properties of an LCR circuit at resonance. [2] Question 5. (a) What is the nature of a magnetic field in a moving coil galvanometer? State its importance and briefly explain how it can be achieved. [3] (b) Give <i>two</i> advantages of a moving coil galvanometer over a tangent galvanometer. [2]			
(a) What is the nature of a magnetic field in a moving coil galvanometer? State its importance and briefly explain how it can be achieved. [3] (b) Give <i>two</i> advantages of a moving coil galvanometer over a tangent galvanometer. [2]	(c)	•	[2]
importance and briefly explain how it can be achieved. [3] (b) Give <i>two</i> advantages of a moving coil galvanometer over a tangent galvanometer. [2]	Ques	stion 5.	
(b) Give <i>two</i> advantages of a moving coil galvanometer over a tangent galvanometer. [2]	(a)	What is the nature of a magnetic field in a moving coil galvanometer? State its	
(b) Give <i>two</i> advantages of a moving coil galvanometer over a tangent galvanometer. [2]		importance and briefly explain how it can be achieved.	[3]
	(b)	Give <i>two</i> advantages of a moving coil galvanometer over a tangent galvanometer.	[2]
	(c)	An induced current has no direction of its own. Explain.	[2]

BHSEC/11A/2010 Page 7 of 12

Student Bounty.com

Question 6.

- What is magnetic Lorentz force? (a)
- (b) The magnetic induction (B) and magnetizing field (H) in a sample of magnetic material are 1.2T and 2000 Am⁻¹ respectively. Find the:

- magnetic permeability (μ), (i)
- (ii) relative magnetic permeability (μ_r) and
- (iii) magnetic susceptibility (χ_m) .
- Derive the expression for force per unit length between two long parallel current (c) carrying wires.

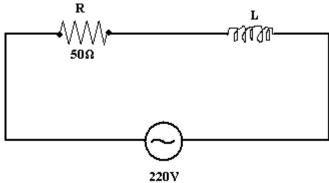
[3]

Question 7.

Explain with the help of a circuit diagram, how potentiometer is used to compare the (a) emfs of the cells.

[3]

In the circuit diagram given below, the current is found to lag behind the voltage (b) by an angle 60°.



Calculate the: [3]

- (i) inductive reactance,
- impedance of the circuit and (ii)
- (iii) current flowing in the circuit.
- Write down the definition of an ampere based on the force between two current (c) [1] carrying wires.

BHSEC/11A/2010 Page 8 of 12

SECTION B (18 marks)

	SECTION B (18 marks) Answer any three questions.	
	TELL	
	CATE	
		OLL V
	SECTION B (18 marks)	12
	Answer any three questions.	On
Ques	etion 8.	
(a)	Define luminous intensity. State its S.I unit.	[2]
(b)	Explain the formation of rainbow with the help of a sketch diagram.	[2]
(c)	Obtain an expression for the diffraction of the first minima in the diffraction pattern.	[2]
Ωυρο	stion 9.	
(a)	State the necessary conditions for sustained interference pattern.	[3]
(b)	A ray of light passes through an equilateral glass prism such that the angle of incidence	
, ,	is equal to the angle of emergence. If the angle of emergence is $\frac{4}{5}$ times the angle	
	of the prism, calculate the refractive index of the glass prism.	[3]
Ques	ation 10.	
(a)	A blue light of wavelength 4000 Å from a narrow slit is incident on a double slit.	
	The distance of the 10 th fringe from the centre is 2 cm and a screen is placed 200 cm aw	/ay
	from the slits. Find the slit separation.	[2]
(b)	Can a converging lens in one medium behave as a diverging lens in some other medium	n?
	Support your answer.	[2]
(c)	Why is a reflecting telescope preferred in astronomy?	[2]
Ques	stion 11.	
(a)	Diffraction is common in sound but not common in light waves. Why?	[3]
(b)	Derive the expression for the magnifying power of a simple microscope in normal	
	adjustment.	[3]

BHSEC/11A/2010 Page 9 of 12

SECTION C (14 marks)

Question 12.

		S	
		SECTION C (14 marks) Answer any two questions.	
			2
			OHJ.
		SECTION C (14 marks)	2
		Answer any two questions.	OM
Ques	stion 12	•	
(a)	With	the help of a diagram, describe G.P Thomson's experiment to prove	`
	wave	nature of electrons.	[3]
(b)	An X	-ray tube is operated at 18 kV. Calculate the maximum velocity of the striking	
	elect	ons and the minimum wavelength of the X-ray produced.	[3]
(c)	Defin	ne threshold frequency.	[1]
Ques	stion 13	•	
(a)	How	is the intensity of X-rays increased in an X-ray tube?	[1]
(b)	(i)	What is the depletion layer in a p-n junction diode?	[1]
	(ii)	Draw a labelled circuit diagram of a transistor oscillator.	[2]
	(iii)	Why does a p-n junction diode offer low resistance in forward bias and a	
		high resistance in reverse bias?	[2]
	(iv)	Is it possible to measure the potential barrier of a p-n junction by using a	
		sensitive voltmeter across its terminal? Support your answer.	[1]
Ques	stion 14	•	
(a)	Disti	nguish between the following pairs.	[3]
	(i)	pair production and nuclear annihilation,	
	(ii)	nuclear fusion and nuclear fission reactions	
	(iii)	free neutron and bound neutron.	
(b)	Dedu	ce the relation $N = N_0 e^{-\lambda t}$.	[3]
(c)	What is meant by binding energy of the nucleus?		[1]

Page 10 of 12 BHSEC/11A/2010

[PHYSICAL CONSTANTS]

Permittivity of free space	$\varepsilon_0 = 8.85 \times 10^{-12} \text{Fm}^{-1}$
1 CHILLIANT OF THE Space	$\mathcal{E}_0 = 0.000 \times 100^{\circ}$

Student Bounty.com

Planck's constant
$$h = 6.63 \times 10^{-34} \text{J.s}$$

Electron charge
$$e = 1.6 \times 10^{-19} \,\mathrm{C}$$

1 electron volt
$$1eV = 1.6 \times 10^{-19} J$$


Speed of electromagnetic wave
$$c = 3 \times 10^8 \text{ ms}^{-1}$$

Energy equivalent of
$$1u = 931 \text{ MeV}$$

Mass of an electron
$$M_e = 9.1 \times 10^{-31} \text{ kg}$$

Absolute magnetic permeability
$$\mu_0 = 4\pi \times 10^{-7} \text{ SI unit}$$

BHSEC/11A/2010 Page 11 of 12



BHSEC/11A/2010 Page 12 of 12