AQA

DRAFT SPECIMEN MATERIAL

A-level
PHYSICAL EDUCATION

Paper 2 Factors affecting optimal performance in physical activity and sport

Draft Specimen 2018 Morning Time allowed: 2 hours

Materials
For this paper you may have:
- a calculator.

Instructions
- Use black ink or black ball-point pen. Pencil should only be used for drawing.
- Fill in the boxes at the bottom of this page.
- Answer **all** questions. You must answer the questions in the spaces provided. Do **not** write on blank pages.
- Do all rough work in this book. Cross through any work you do not want to be marked.

Information
- The marks for questions are shown in brackets.
- The maximum mark for this paper is 105.
- Questions should be answered in continuous prose. You will be assessed on your ability to:
  - use good English
  - organise information clearly
  - use specialist vocabulary where appropriate.

Draft

Please write clearly, in block capitals, to allow character computer recognition.

Centre number ☐☐☐☐☐ Candidate number ☐☐☐☐

Surname ☐☐☐☐☐☐☐☐☐☐☐☐☐☐☐☐☐☐☐☐☐☐☐☐☐☐

Forename(s) ☐☐☐☐☐☐☐☐☐☐☐☐☐☐☐☐☐☐☐☐☐☐☐☐☐☐

Candidate signature _____

This draft qualification has not yet been accredited by Ofqual. It is published to enable teachers to have early sight of our proposed approach to A-level Physical Education. Further changes may be required and no assurance can be given that this proposed qualification will be made available in its current form, or that it will be accredited in time for first teaching in September 2016 and first award in August 2018.

Section A

Exercise physiology and biomechanics

Answer **all** questions in this section.

For questions with four responses only **one** answer per question is allowed.

For each answer completely fill in the circle alongside the appropriate answer.

CORRECT METHOD ● WRONG METHODS ⊗ ⊙ ≈ ✓

If you want to change your answer you must cross out your original answer as shown. ⊠

If you wish to return to an answer previously crossed out, ring the answer you now wish to select as shown. ⊗

0 1

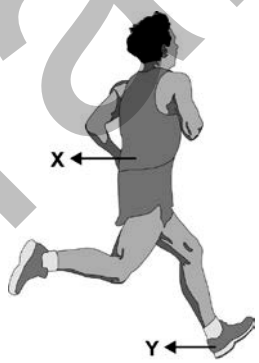

Figure 1

Identify the forces labelled **X and Y** in **Figure 1** that act on the runner during a race.

A X: Air resistance Y: Friction ○

B X: Friction Y: Air resistance ○

C X: Gravity Y: Air resistance ○

D X: Weight Y: Friction ○

[1 mark]

Draft

0 2 Training methods are used to improve physical fitness.

Which **one** of the following training methods would be used to improve aerobic endurance?

A Circuit training ⬭

B Continuous training ⬭

C PNF ⬭

D Weight training ⬭

[1 mark]

Turn over for the next question

Draft

0 3

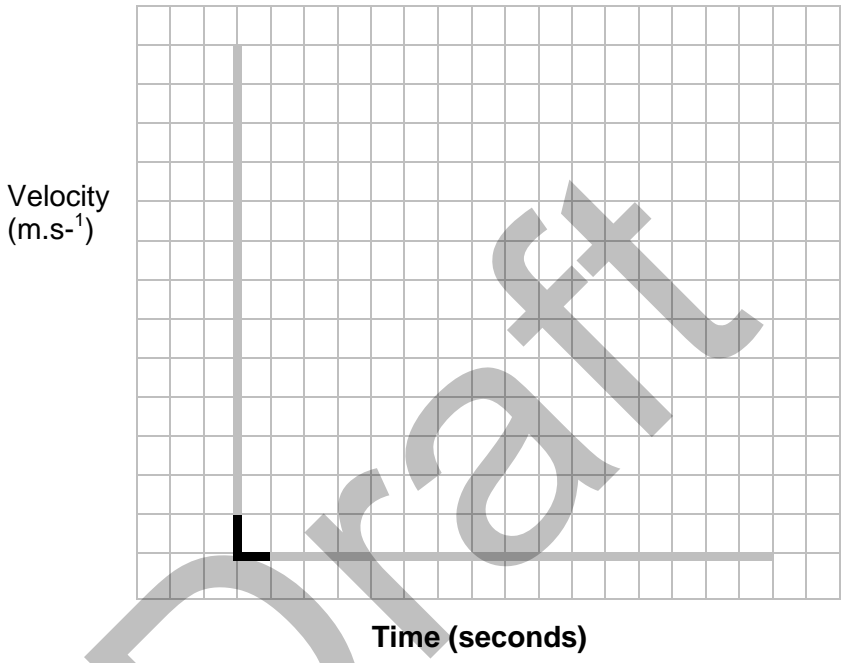

Table 1 shows time and velocity data for the first 6 seconds of a 100m sprint.

Table 1

Time (seconds)	0	1	2	3	4	5	6
Velocity ($m.s^{-1}$)	0	7	8.5	9	9.5	10	9.5

Time/Velocity Graph

Draft

0 3 . 1 Plot the points from **Table 1** on the time/velocity graph.

[2 marks]

0 3 . 2 Identify the period of time when acceleration was the greatest.

[1 mark]

0 4 . 1 Discus is another athletic event.

Describe how a lift force can be generated by a discus in flight.

[4 marks]

0 4 . 2 Explain how a high angle of attack will affect the distance travelled by the discus.

[3 marks]

Draft

Turn over for the next question

0 5 Explain why a warm-up is an important part of an exercise session.

[8 marks]

Draft

0 6

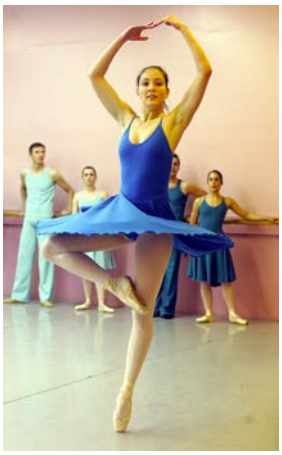

Figure 2

Figure 2 shows a dancer performing a spin as part of a routine.

Explain Newton's Laws of Motion in relation to the dancer spinning **and** how the dancer can alter her rate of spin.

[15 marks]

Draft

Extra space

Draft

Section B

Sports psychology

Answer **all** questions in this section.

0 7 The inverted U theory suggests optimal arousal can improve performance.

Which **one** of the following statements is correct?

A Complex skills require lower levels of arousal ⬭

B Experienced performers require lower levels of arousal ⬭

C Introverts require higher levels of arousal ⬭

D Simple skills require lower levels of arousal ⬭

[1 mark]

0 8 The Theory of Achievement Motivation suggests there are **two** personality types: Need to Achieve and Need to Avoid Failure.

Which **one** of the following statements best describes the characteristics of a performer with a Need to Achieve personality?

A Complete task quickly, attribute failure to external factors, choose challenging tasks, enjoy performing in front of others ⬭

B Complete task quickly, persevere, choose challenging tasks, enjoy performing in front of others ⬭

C Complete task quickly, persevere, choose easy or hard tasks, enjoy performing in front of others ⬭

D Complete task quickly, worry about failure, choose challenging tasks, enjoy performing in front of others ⬭

[1 mark]

Turn over for the next question

DRAFT

0 9 Motivation is used to increase the effort and persistence of a performer.

Explain how a coach can use different forms of motivation to improve performance. Use examples to support your answer.

[3 marks]

1 0 Fiedler suggests that a task-orientated style of leadership should be used if the situation is classed as favourable.

Using an example, outline the characteristics of a favourable situation.

[3 marks]

Draft

1 1 **Figure 3** shows Weiner's Model of attribution.

Figure 3

		Locus of Causality	
		Internal	External
Locus of Stability	Stable	Ability	**C**
	Unstable	**B**	**D**

Define the term attribution **and,** using sporting examples, describe the different attributions labelled **B**, **C** and **D**.

[4 marks]

Draft

Turn over for the next question

1 2 Elite performers need to display a positive attitude to training and competition to be successful.

Explain the term attitude **and** using named psychological theories, outline how the negative attitude of a performer towards training could be changed. Use examples to support your answer.

[8 marks]

Draft

1 3 Successful teams often display cohesion.

Explain the importance of cohesion on group productivity **and** suggest strategies a coach can use to improve the actual productivity of a team.

[15 marks]

Draft

Extra space

Draft

Section C

Sport and society and technology in sport

Answer **all** questions in this section.

1 4 Which **one** of the following definitions best describes the term deviancy?

A Behaviour which goes against society's norms and values ⬭

B Not playing by the unwritten rules ⬭

C Not showing opponents respect ⬭

D Taking drugs to enhance performance ⬭

[1 mark]

1 5 Which **one** of the following definitions best describes the term sponsorship?

A An athlete's money held by a national governing body until retirement from sport ⬭

B Athletes personally endorse a company's merchandise ⬭

C Disposable income ⬭

D Financial support provided to an individual performer or event of a mutual return ⬭

[1 mark]

Draft

Turn over for the next question

1 6 Explain how the structure of the World Class Performance Pathway supports the development of elite athletes.

[3 marks]

1 7 State how the technological development of facilities and equipment can help to optimise elite performance.

[4 marks]

Draft

1 8 Evaluate the reasons why elite athletes will resort to taking illegal performance enhancing drugs.

[3 marks]

1 9 Many elite sports are now commercialised and seen as a form of entertainment.

Discuss the suggestion that an increase in the commercialisation of sport has been beneficial for performers and the sport.

[8 marks]

Draft

2 0 Explain the potential benefits of the law becoming more closely linked to the world of sport and the issues which may cause this to occur.

[15 marks]

Draft

Extra space

Draft

END OF QUESTIONS

There are no questions printed on this page

DO NOT WRITE ON THIS PAGE
ANSWER IN THE SPACES PROVIDED

Draft

Copyright Information

For confidentiality purposes, from the November 2015 examination series, acknowledgements of third party copyright material will be published in a separate booklet rather than including them on the examination paper or support materials. This booklet is published after each examination series and is available for free download from www.aqa.org.uk after the live examination series

Permission to reproduce all copyright material has been applied for. In some cases, efforts to contact copyright-holders may have been unsuccessful and AQA will be happy to rectify any omissions of acknowledgements. If you have any queries please contact the Copyright Team, AQA, Stag Hill House, Guildford, GU2 7XJ.

Figure 2: © The Washington Post / Getty Images

Copyright © 2015 AQA and its licensors. All rights reserved