GCSE

4762/01

LEISURE AND TOURISM

UNIT 2: Leisure and Tourism Destinations

A.M. TUESDAY, 24 May 2016

1 hour 30 minutes plus your additional time allowance

Surname _____

Other Names _____

Centre Number _____

Candidate Number 0 _____

© WJEC CBAC Ltd.

	For Examiner's use only		
	Question	Maximum Mark	Mark Awarded
Section A	1.	8	
	2.	10	
	3.	12	
Section B	4.	14	
	5.	20	
	6.	26	
	Total	90	

INSTRUCTIONS TO CANDIDATES

Use black ink, black ball-point pen or your usual method.

Write your name, centre number and candidate number in the spaces provided on the front cover.

Answer ALL questions in Section A and Section B.

Write your answers in the spaces provided in this booklet.

If you run out of space, use the continuation page at the back of the booklet, taking care to number the question(s) correctly.

INFORMATION FOR CANDIDATES

The number of marks is given in brackets at the end of each question or part-question.

You are reminded that assessment will take into account the quality of written communication used in your answers that involve extended writing.

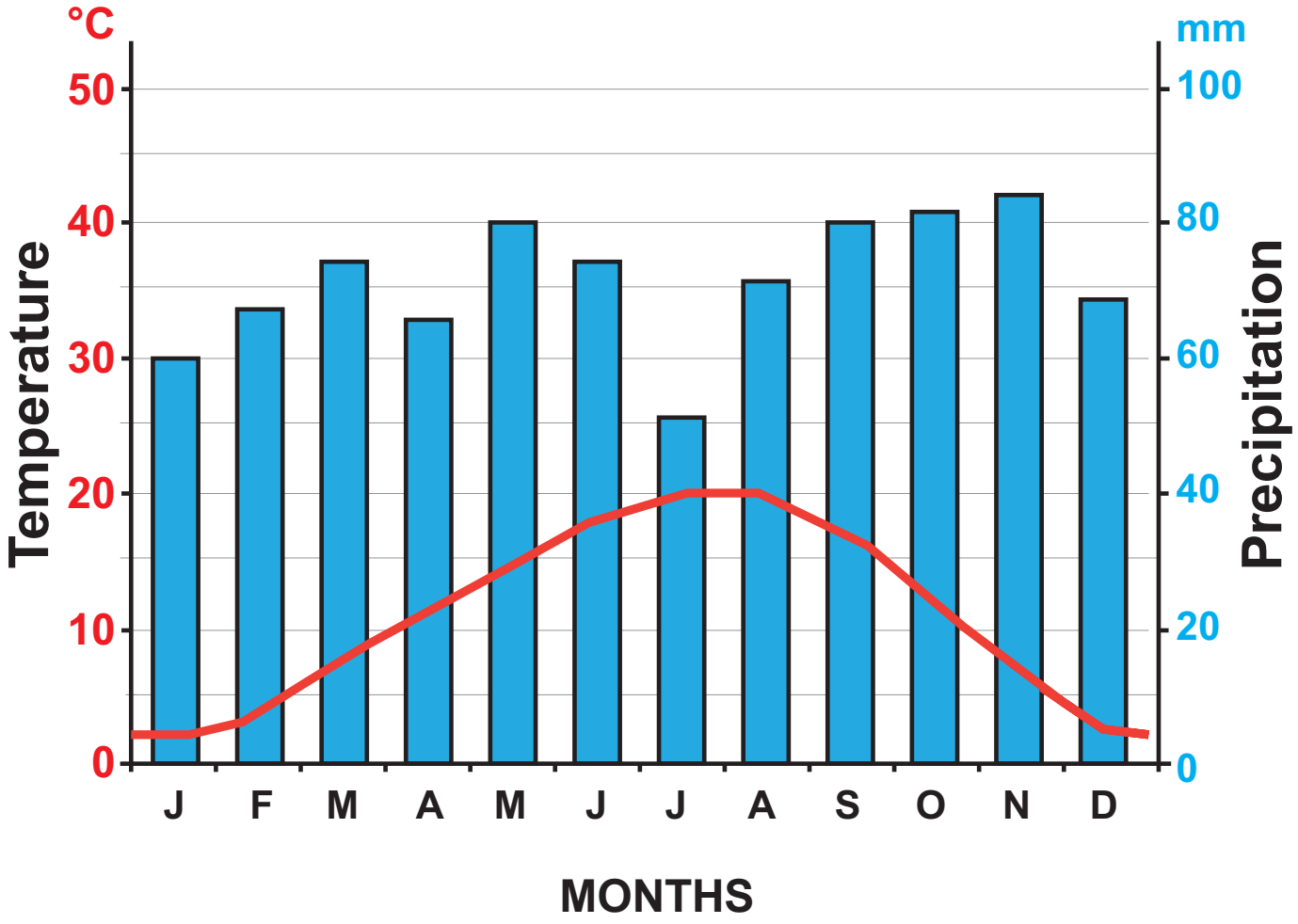

FIG. 1

°C
mm
50
40
30
20
10
0
100
80
60
40
20
0
Temperature
Precipitation
J
F
M
A
M
J
J
A
S
O
N
D
MONTHS

SECTION A

You are advised to spend approximately 30 MINUTES on this section.
Answer ALL the questions, writing your answers in the spaces provided.

1. Study FIG. 1 opposite which shows a climate chart for Grenoble, France. The town of Grenoble is located in the French Alps mountain range.

Using FIG. 1, identify:

(a) (i) which month has the highest temperature. [1]

_____

_____

(ii) which month has the highest precipitation (rainfall, snow). [1]

_____

_____

Tourists who enjoy adventure and activity holidays visit the Grenoble area for a range of different leisure and tourism activities.

(b) Suggest TWO leisure and tourism activities which can be enjoyed in mountain areas. [2]

1. _____

_____

2. _____

_____

Jack and Yasmin are a couple who enjoy a range of outdoor activities throughout the year.

(c) Using FIG. 1, explain when might be the best times for Jack and Yasmin to visit the Grenoble area. [4]

_____

_____

_____

_____

_____

6

8

2. There are different types of leisure travel including sport, education and health.

(a) Complete the following table with 'TRUE OR FALSE' to indicate whether or not the statements involve sports tourism. [4]

STATEMENTS	TRUE OR FALSE
Playing cricket for a local club	
Going to watch the Cricket World Cup	
Participating in the Netball World Cup	
A season ticket holder watching their rugby team playing at the home stadium	

Education travel involves a range of visits to cultural attractions.

2(b) Outline TWO different examples of cultural attractions which might be visited by secondary school children studying history. [4]

1. _____

_____

_____

_____

_____

_____

_____

2. _____

_____

_____

_____

_____

_____

_____

2(c) Outline ONE example of health travel. [2]

10

FIG. 2

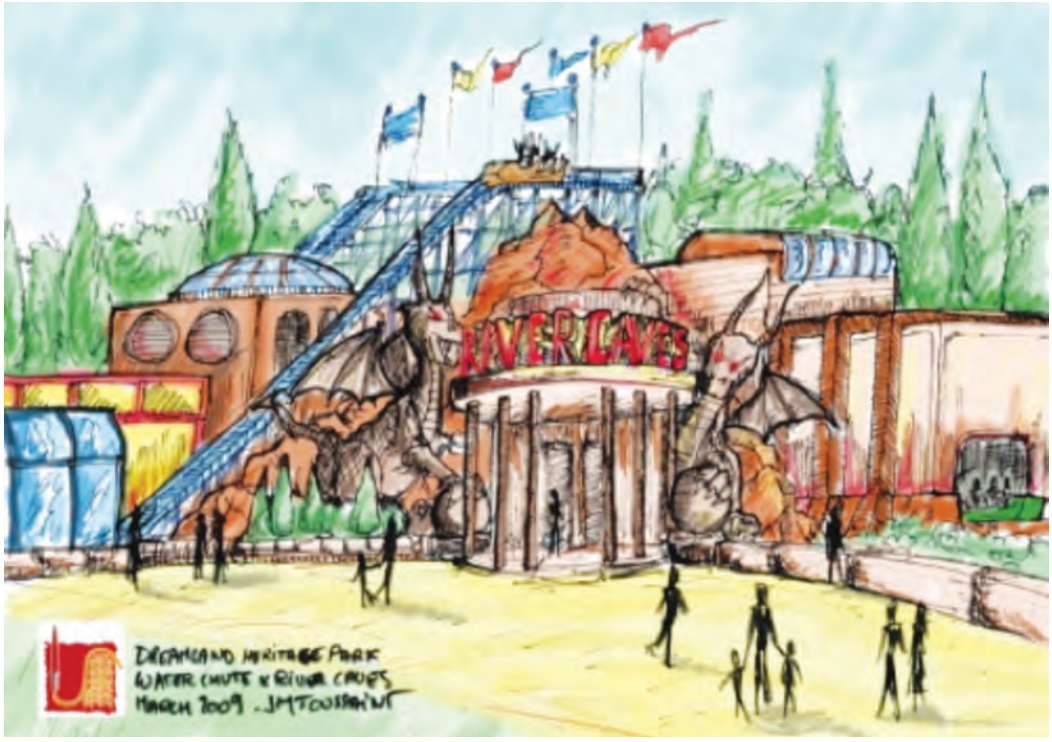

Margate was one of the UK's most popular seaside resorts but visitor numbers gradually declined over many years. However, the town's main visitor attraction, Dreamland Pleasure Park, has now been fully renovated and the town is seeing an increase in visitor numbers.

An artist's impression of the new-look Dreamland Pleasure Park

Many other UK seaside resorts have built new attractions and modernised existing ones in order to be more competitive with seaside resorts in destinations such as Spain and Portugal.

3. Study FIG. 2 opposite, which is about seaside resorts.

There are many seaside resorts in the UK and in Europe.

(a) Complete the following table by identifying TWO UK seaside resorts and TWO European seaside resorts. Indicate your answer with a tick (✓). [4]

SEASIDE RESORT	UK	EUROPE
Bournemouth		
Bath		
Benidorm		
Nice		
Milan		
Tenby		

3(b) Assess the appeal of ONE UK seaside resort you have studied. [4]

3(c) Explain why it is important for UK seaside resorts to build new attractions or to modernise existing ones. [4]

12

SECTION B

You are advised to spend approximately 60 MINUTES on this section.
Answer ALL the questions, writing your answers in the spaces provided.

4. Leisure and tourism activities can have NEGATIVE ENVIRONMENTAL IMPACTS on tourism destinations.

(a) Identify which TWO of the following are examples of NEGATIVE ENVIRONMENTAL IMPACTS.
Tick (✓) TWO boxes only. [2]

A. An increase in hotel prices ☐

B. Erosion of footpaths ☐

C. Vehicle emissions ☐

D. The loss of traditional customs ☐

E. A change in exchange rates ☐

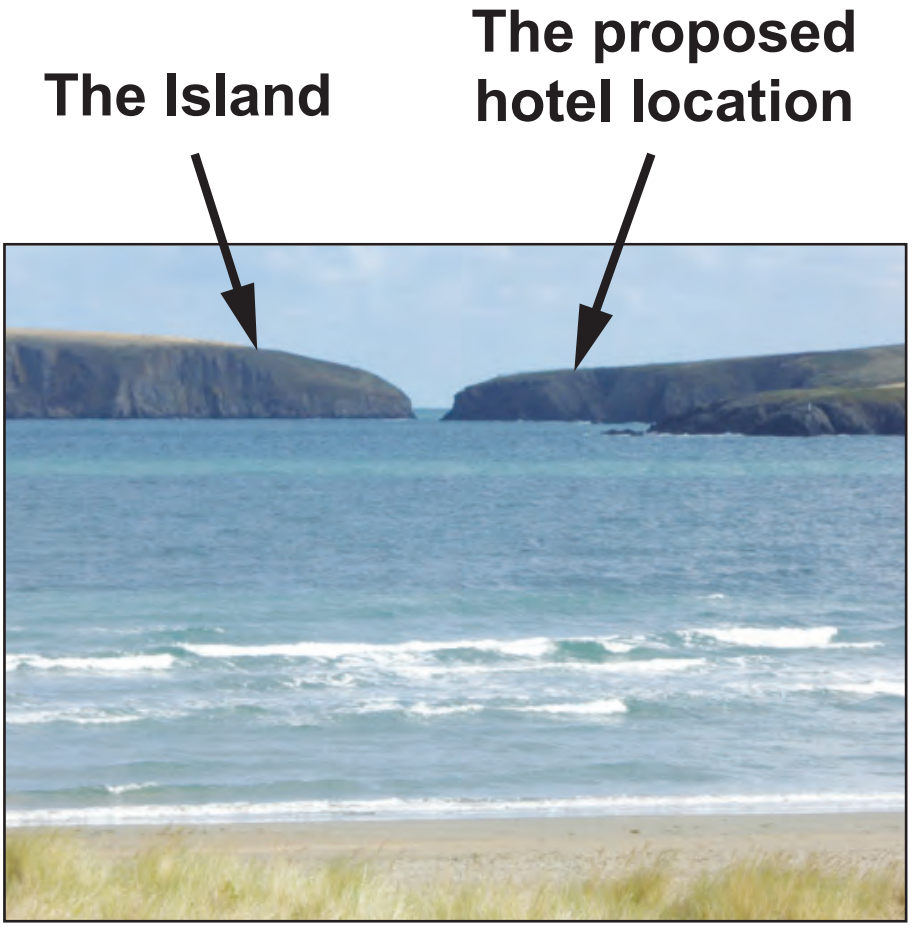

FIG. 3

Study FIG. 3 opposite which shows information and an image about tourism development.

A business person has applied to the local council for planning permission to build a luxury hotel. The hotel would include:

60 rooms

Spa and indoor pool facilities

Restaurant

Bar

Meeting rooms

9 hole golf course

Boat trips.

The hotel development would take place in a beautiful coastal location overlooking the sea and an island. Hotel guests would be able to make use of the hotel's facilities, local beaches and coastal walks.

The boat trips would involve a visit to the island which is home to rare plants and an abundance of birdlife. Dolphins and seals can also be seen in the bay.

Some local people have objected to the proposed hotel development as it might have NEGATIVE ENVIRONMENTAL IMPACTS on the coastal destination.

4(b) Describe the NEGATIVE ENVIRONMENTAL IMPACTS that the proposed hotel development might have on the coastal destination. [6]

The business person has suggested that the proposed hotel development could result in a number of POSITIVE ECONOMIC IMPACTS for the local people.

4(c) Outline the possible POSITIVE ECONOMIC IMPACTS which might result from the proposed hotel development. [6]

14

5. Most tourism destinations offer a wide range of accommodation for tourists.

(a) Name TWO types of self-catering accommodation (DO NOT INCLUDE GLAMPING). [2]

1. _____

_____

2. _____

_____

FIG. 4

Glamping is a more luxurious form of camping. Caravan and camping sites are increasingly offering glamping holidays in luxury tents and pods.

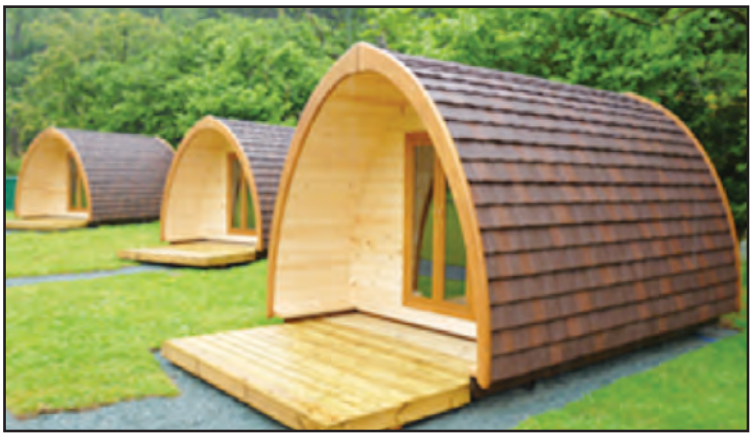

GLAMPING PODS

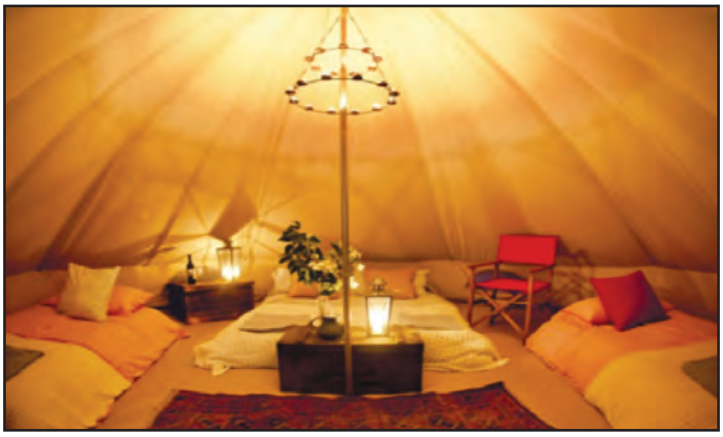

GLAMPING TENT

5(b) Study FIG. 4 which shows some information and images about glamping holidays.

Explain ONE reason why an increasing number of caravan and camping sites are offering accommodation in glamping tents and pods. [2]

_____

_____

_____

_____

_____

_____

_____

The number of people taking holidays in the UK has increased in recent years.

5(c) Suggest how this increase might affect accommodation providers. [4]

5(d) For ONE UK city or countryside tourism destination you have studied, evaluate the range of accommodation provided. Give named examples to support your answer. [6]

NAME OF DESTINATION:

In recent years an increasing number of accommodation providers have introduced a range of SUSTAINABLE TOURISM practices.

5(e) Describe THREE SUSTAINABLE TOURISM practices which accommodation providers might have introduced. [6]

1. _____

_____

_____

_____

_____

_____

_____

5(e) 2.

3.

20

6.

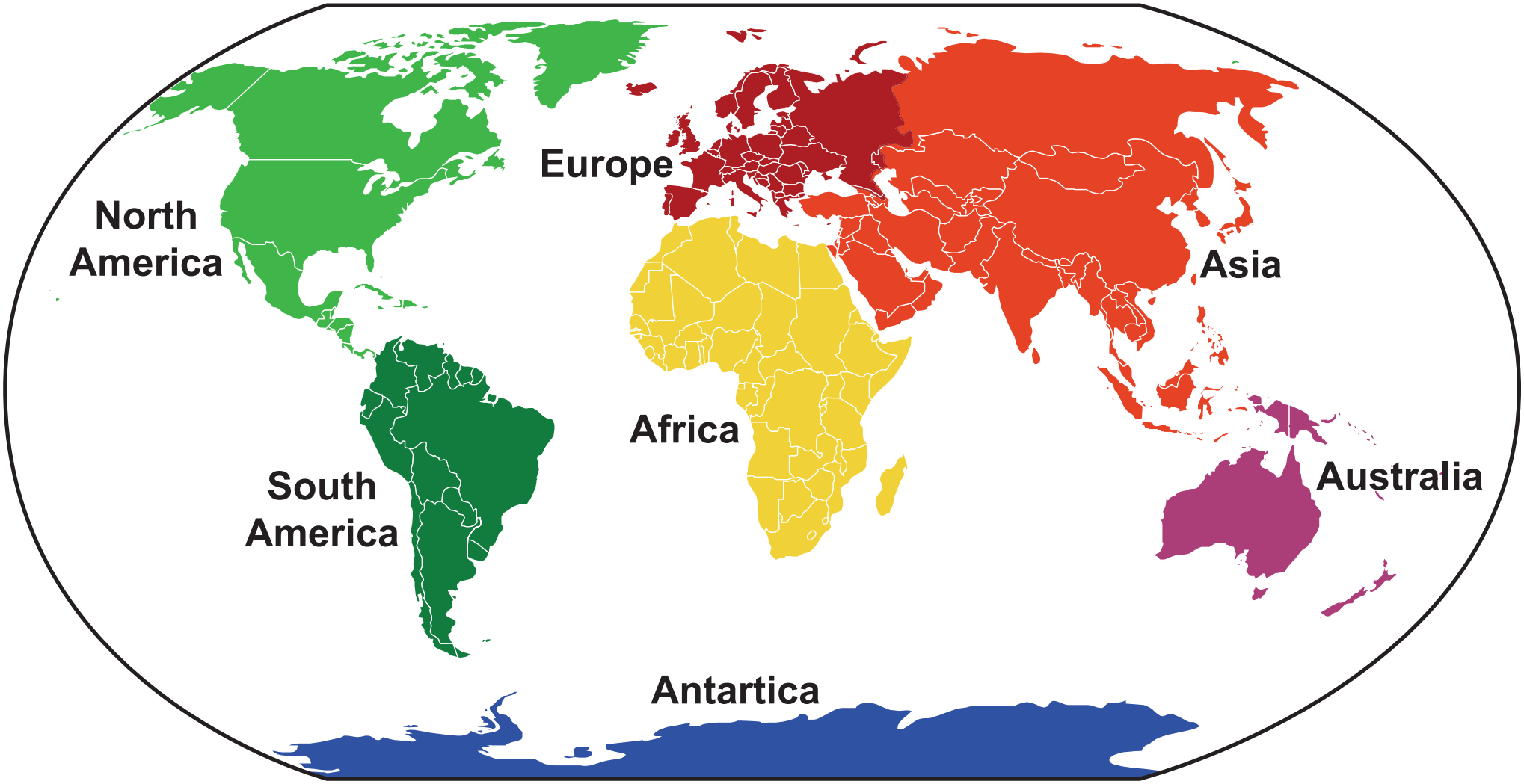

FIG. 5

LONG HAUL tourism destinations are increasingly popular with many UK tourists.

Study FIG. 5 opposite which shows the world's seven continents.

(a) Complete the following table by inserting an appropriate city or country. [4]

STATEMENT	CITY OR COUNTRY
Name one CITY destination in North America which is popular with UK tourists	
Name one COUNTRY in South America which is visited by UK tourists	
Name one COUNTRY in Asia which is visited by UK tourists	
Name one CITY destination in Australia which is popular with UK tourists	

Europe
North America
Asia
Africa
Australia
South America
Antartica

The McDonald family, visiting the UK from Australia, consists of Mum, Dad and twin brothers aged 13. They plan to spend three days in London and tour around the rest of the UK for two weeks using a variety of transport methods.

6(b) Discuss suitable transport methods that the McDonald family might use during their visit. [8]

6(c) For one LONG HAUL tourism destination you have studied, outline why it appeals to different types of UK tourists. [8]

NAME OF DESTINATION:

Tourism can have POSITIVE and NEGATIVE SOCIO-CULTURAL IMPACTS on the way of life of people living in some LONG HAUL tourism destinations.

6(d) Explain the POSITIVE and NEGATIVE SOCIO-CULTURAL IMPACTS on people living in some LONG HAUL tourism destinations. [6]

26

END OF PAPER

Question number	Additional page, if required. Write the question numbers in the left-hand margin.

Question number	Additional page, if required. Write the question numbers in the left-hand margin.

Question number	Additional page, if required. Write the question numbers in the left-hand margin.