Surname	Centre Number	Candidate Number
Other Names		0

WJEC CBAC

GCSE

4321/02

HUMANITIES

UNIT 1: PATTERNS AND PLACES

A.M. MONDAY, 28 May 2012

1 hour

Questions answered	Examiner's use only
Question 1 (Section A)	
Question 2 or 3 (Section B)	
TOTAL	50

4321 020001

INSTRUCTIONS TO CANDIDATES

Use black ink or black ball-point pen.

Write your name, centre number and candidate number in the spaces at the top of this page.

Answer Question 1 (Section A) **and** *either* Question 2 *or* Question 3 (Section B).

Write your answers in the spaces provided in this booklet. Use supplementary sheets when there is insufficient room in this booklet. Write your name at the top of each supplementary sheet, indicating clearly the number of the question you answer. Put the supplementary sheets inside this booklet.

INFORMATION FOR CANDIDATES

The number of marks is given in brackets at the end of each question or part-question.

You will be awarded marks for the quality of your written communication.

Your answers must be relevant and must make full use of the information given to be awarded full marks for a question.

You are reminded that you should always support your answers using your knowledge and understanding of the topic chosen.

Examiner only

PATTERNS AND PLACES

Answer Question 1 (Section A) **and either** *Question 2* **or** *Question 3 (Section B).*

SECTION A

Answer **all** *parts of this question.*

1. This question is about life in urban areas.

Study Source A and answer the question that follows.

Source A – Inner city housing in the UK

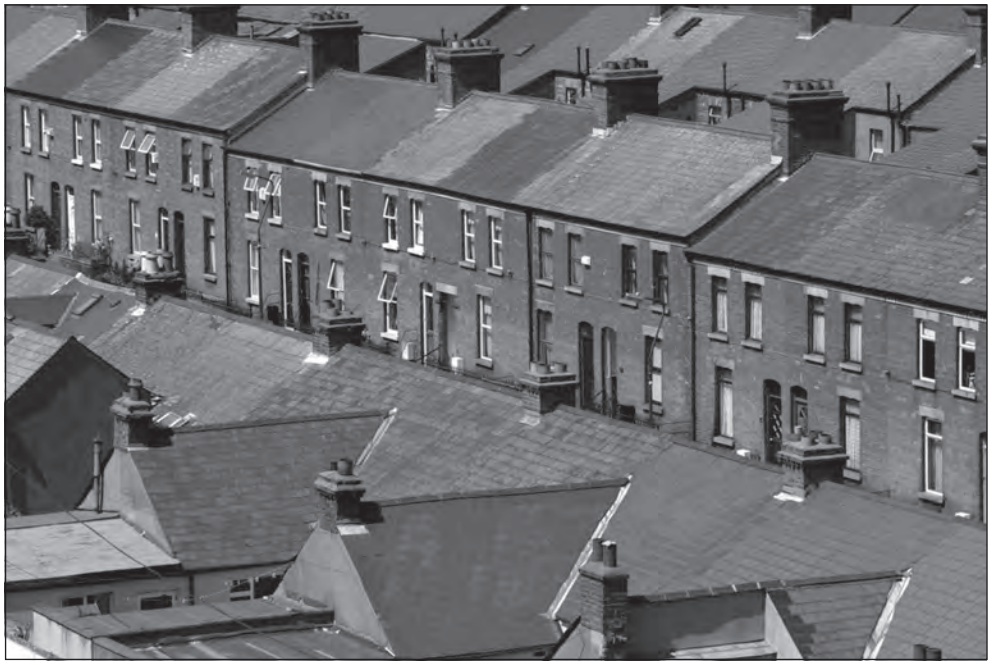

© Shutterstock Images/Eoghan McNally

(a) Use Source A **and your own knowledge** to describe the type of housing found in many inner city areas. [2]

.....

.....

.....

.....

.....

.....

Examiner only

(b) Describe advantages of living in the inner city. [4]

.....

.....

.....

.....

.....

.....

.....

.....

.....

.....

.....

.....

4321 020003

Examiner only

Study Source B and answer the question that follows.

Source B – The population of a town in Northern England since 1851

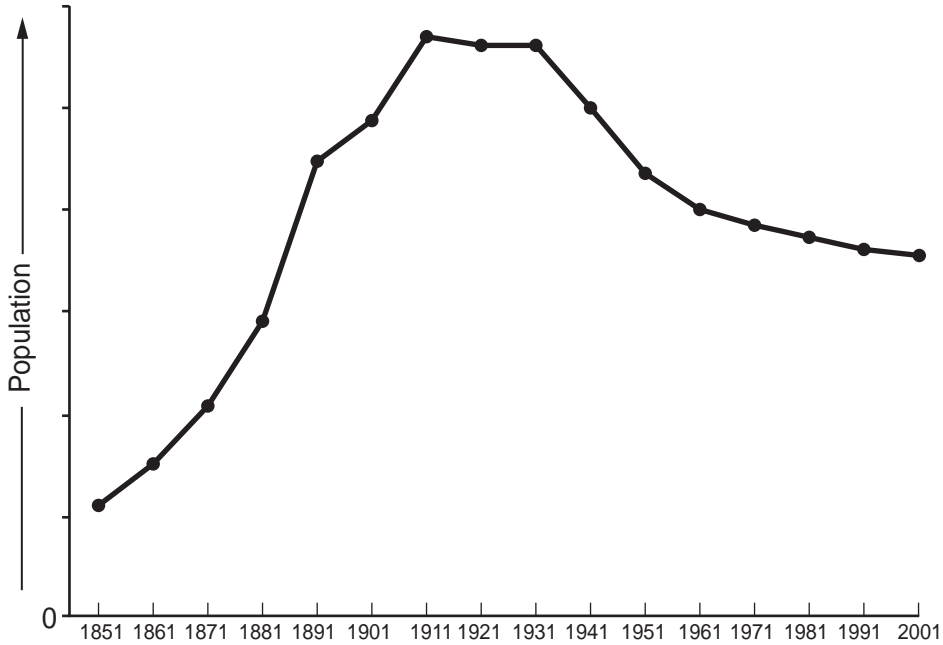

(c) Explain why the population of many urban areas in the UK has changed. [4]

.....

.....

.....

.....

.....

.....

.....

.....

.....

.....

.....

.....

Examiner only

(d) What has been done to regenerate many inner city areas in the UK? [6]

4321 020005

Turn over.

Examiner only

Study Source C and answer the question that follows.

Source C – Quality of Life in London in 2007

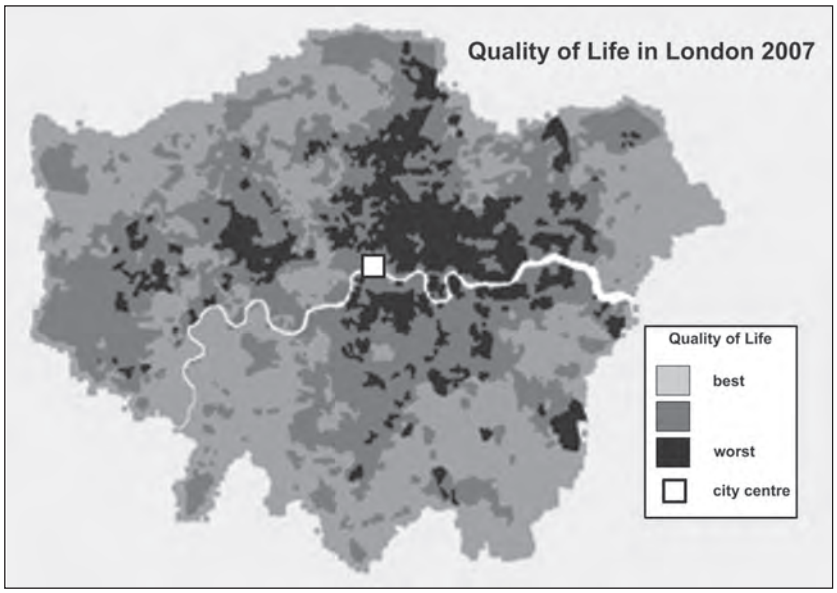

© Crown copyright

(e) Use Source C **and your own knowledge** to explain how quality of life varies within cities in the UK. [6]

.....

.....

.....

.....

.....

.....

.....

.....

.....

.....

Examiner only

.....

.....

.....

.....

.....

.....

.....

.....

4321 020007

Turn over.

Examiner only

(f) "Traffic congestion in our cities is so bad that the only solution is to ban cars completely." To what extent do you agree with this statement? [8]

Give arguments for and against this statement by:

describing problems caused by too many cars in cities;
considering solutions to the problem of traffic congestion.
Conclude by saying how far you agree with the statement.

END OF SECTION A

Examiner only

SECTION B

Answer **either** *Question 2* **or** *Question 3.*

2. This question is about issues connected with the world's climate.

Study Source A and answer the question that follows.

Source A – A poster to raise awareness of the climate change problem

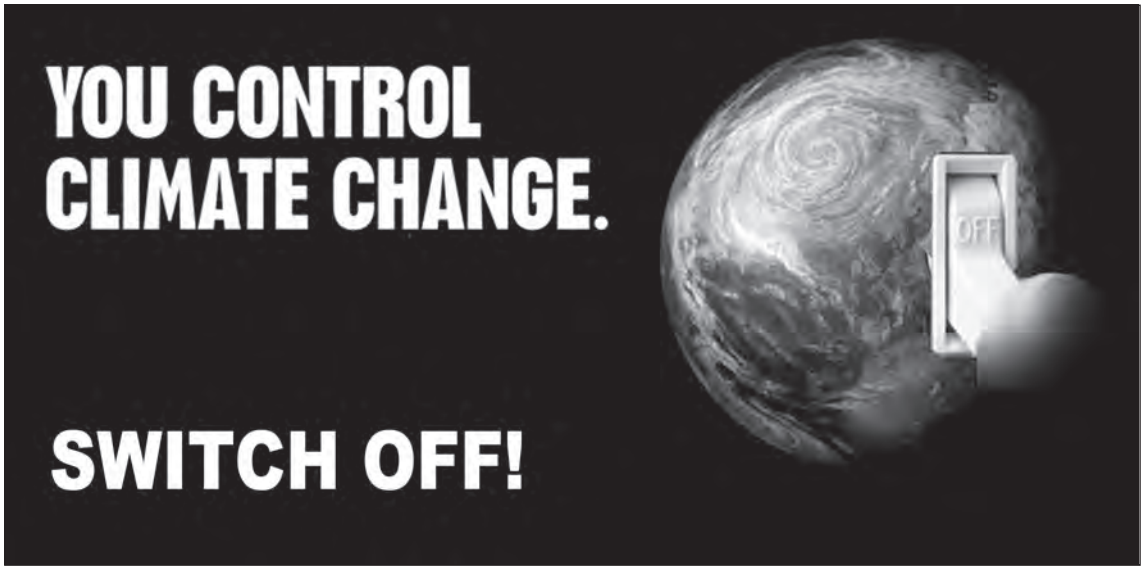

www.climatechange.eu.com

(a) Use Source A **and your own knowledge** to describe what people can do to control climate change. [2]

.....

.....

.....

.....

.....

.....

Examiner only

Study Source B and answer the question that follows.

Source B – Changes to Arctic sea ice 1982-2007

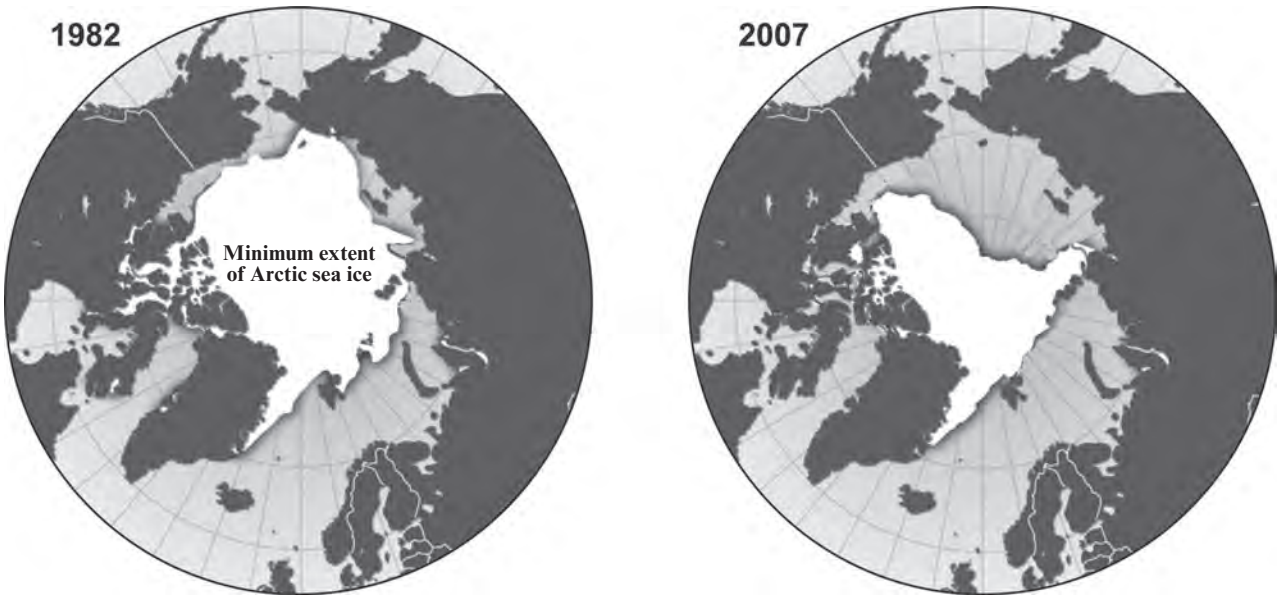

(b) Use Source B **and your own knowledge** to describe the effects of climate change. [4]

.....

.....

.....

.....

.....

.....

.....

.....

.....

.....

.....

.....

Examiner only

(c) Explain the causes of climate change. [6]

.....

.....

.....

.....

.....

.....

.....

.....

.....

.....

.....

.....

.....

.....

.....

.....

.....

.....

Examiner only

(d) "Nuclear power is the best way to solve the problem of climate change."
To what extent do you agree with this statement? [8]

Give arguments for and against this statement by:

describing advantages of using nuclear power to generate electricity;
considering why some people are against the use of nuclear power.
Conclude by saying how far you agree with the statement.

END OF QUESTION 2

Examiner only

If you have answered Question 2 you **must not** *answer Question 3.*

3. This question is about the influence of the physical environment on the distribution and activities of people.

Study Source A and answer the question that follows.

Source A – World population distribution 2009

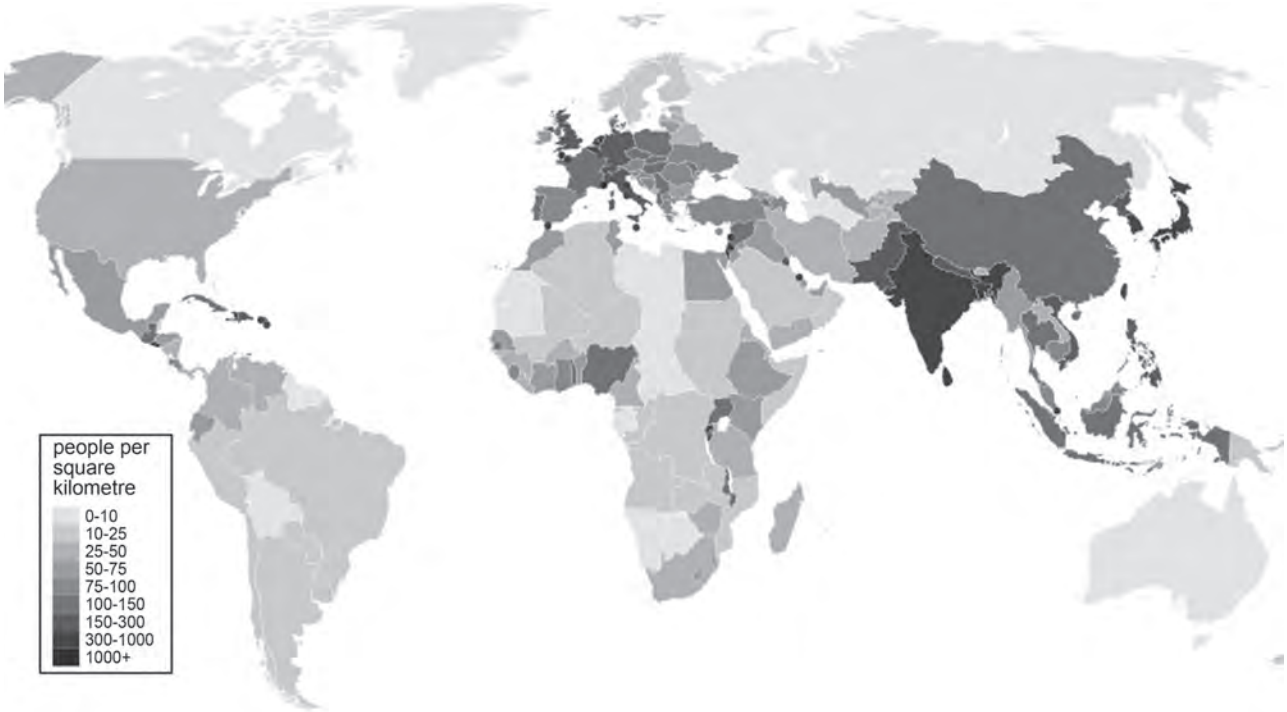

(a) Use Source A **and your own knowledge** to describe the distribution of world population. [2]

.....

.....

.....

.....

.....

.....

Examiner only

Study Source B and answer the question that follows.

Source B – Predicted change to India's population structure 2000-2050

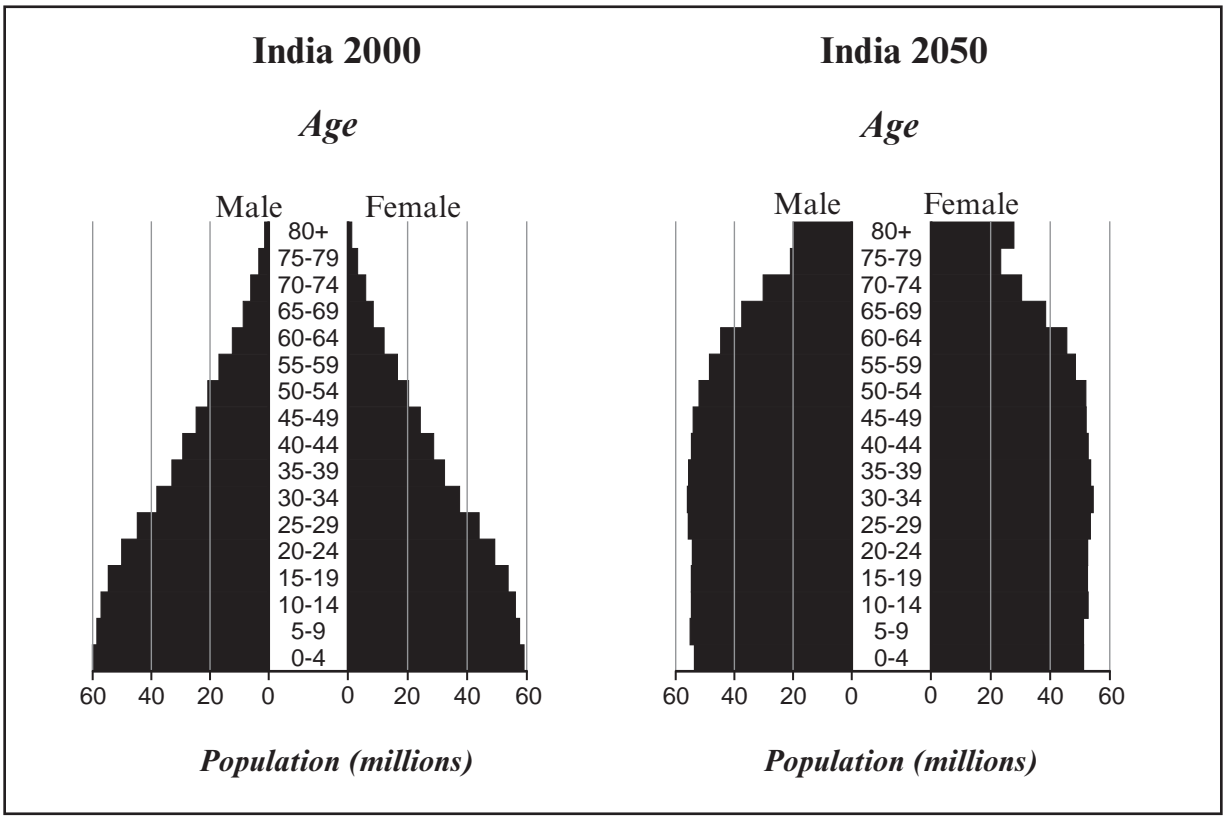

Source: US Census Bureau

(b) Use Source B **and your own knowledge** to explain why India's population structure is predicted to change. [4]

.....

.....

.....

.....

.....

.....

.....

.....

.....

.....

.....

Examiner only

(c) Using an example you have studied, describe how people were affected by a major hurricane. [6]

.....

.....

.....

.....

.....

.....

.....

.....

.....

.....

.....

.....

.....

.....

.....

.....

.....

.....

Examiner only

(d) "If a strong earthquake strikes a large city there is little anyone can do to prevent huge numbers of deaths and injuries."
To what extent do you agree with this view? [8]

Give arguments for and against this statement by:

describing measures that can be taken to protect people from earthquakes;
considering the effectiveness of these measures in different parts of the world.
Conclude by saying how far you agree with the statement.

END OF SECTION B