Surname	Centre Number	Candidate Number
Other Names		2

GCE AS/A level

1213/01

S16-1213-01

GEOLOGY – GL3

Geology and the Human Environment

A.M. MONDAY, 23 May 2016

1 hour 15 minutes

	For Examiner's use only		
	Question	**Maximum Mark**	**Mark Awarded**
Section A	**1.**	**13**	
	2.	**12**	
Section B	**3.**	**25**	
	4.		
	5.		
	Total	**50**	

1213 010001

ADDITIONAL MATERIALS

In addition to this examination paper, you will need a calculator.

INSTRUCTIONS TO CANDIDATES

Use black ink or black ball-point pen.

Write your name, centre number and candidate number in the spaces at the top of this page.

Answer **all** questions from Section **A** and **one** from Section **B**.

Write your answers in the spaces provided in this booklet.

INFORMATION FOR CANDIDATES

The number of marks is given in brackets at the end of each question or part-question.

Candidates are reminded that marking will take into account the use of examples and the quality of communication used in answers, especially in the structured essay.

© WJEC CBAC Ltd.

SECTION A

Answer **both** *questions* **1** *and* **2** *on the lines provided in the questions.*

1.

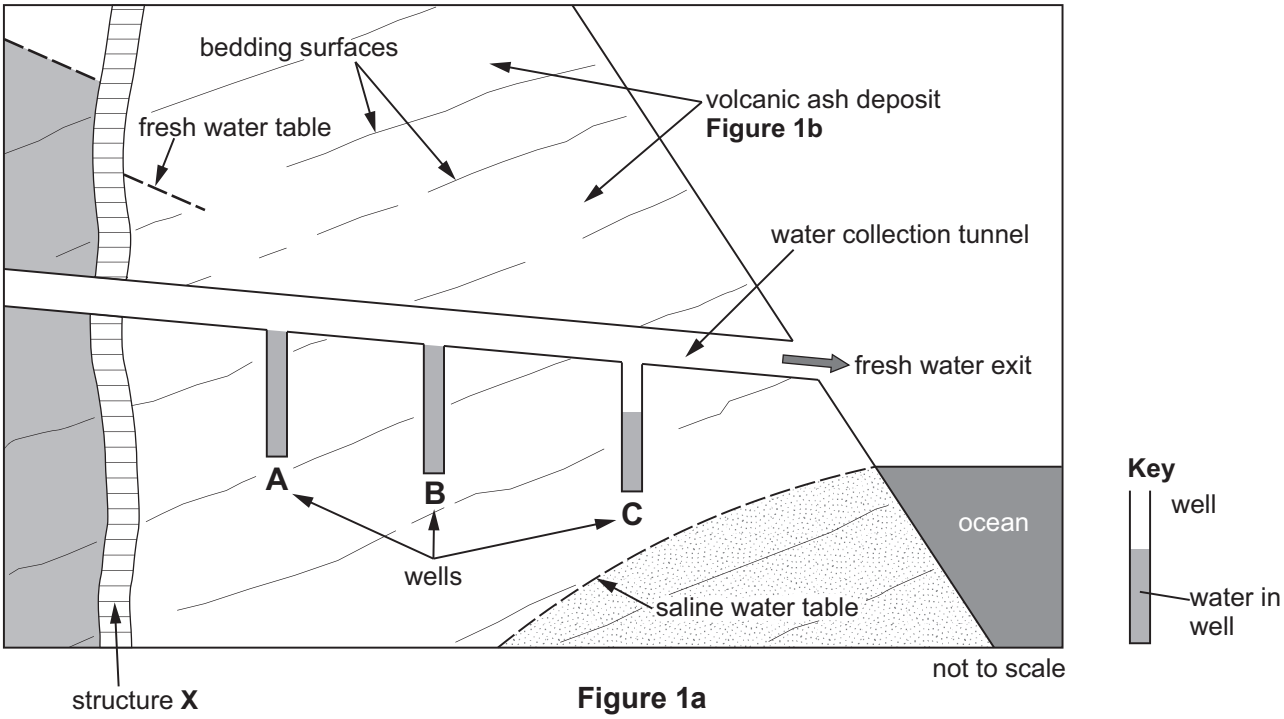

Figure 1a

Figure 1a is a simplified geological section through part of a volcanic island. It shows one method used to extract the island's fresh water by pumping from wells.

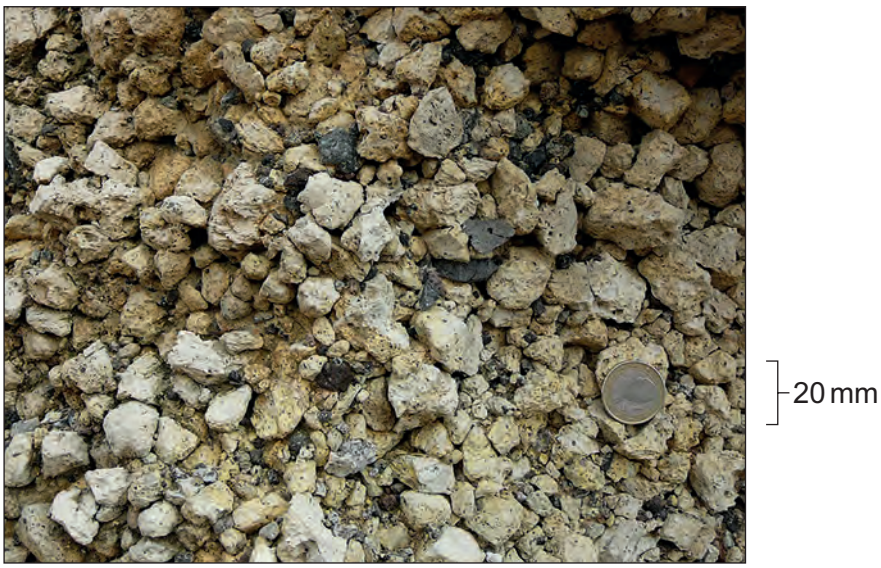

Figure 1b

Examiner only

(a) (i) State the type of igneous body represented by structure **X** in **Figure 1a**. Give **one** reason for your answer. [2]

Structure **X** .....

Reason .....

(ii) Explain why the fresh water table is at different heights on either side of structure **X**. [2]

.....

.....

.....

(iii) Draw a line on **Figure 1a** to show the continuation of the fresh water table. [2]

(b) (i) Describe the texture of the volcanic ash in **Figure 1b**. [2]

.....

.....

.....

(ii) Explain why the volcanic ash makes a good aquifer. [2]

.....

.....

.....

(c) Explain why the over-extraction of fresh water in **Figure 1a** might lead to a future water supply problem. [3]

.....

.....

.....

.....

1213 010003

13

Examiner only

2.

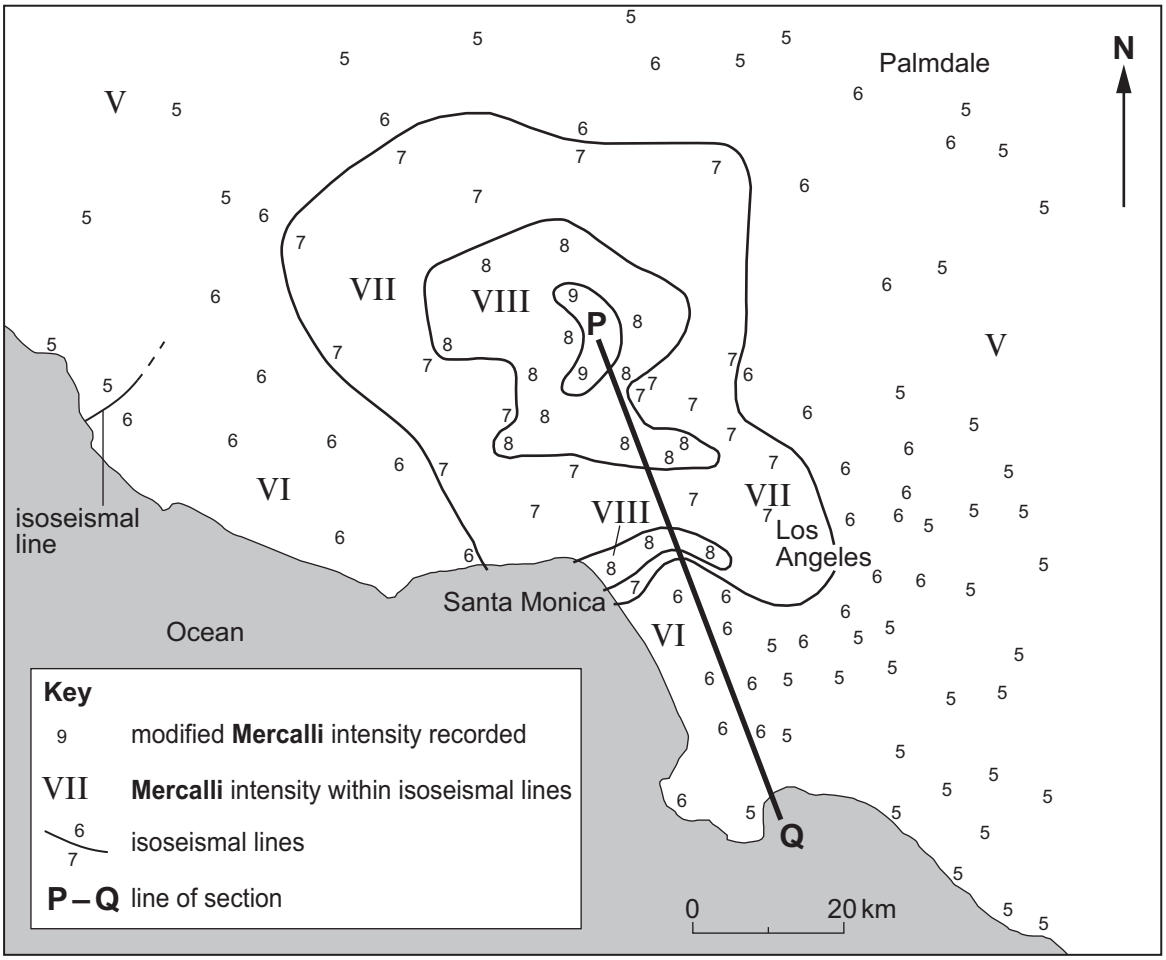

Figure 2a

Figure 2a is a simplified map of Southern California showing intensity data from the 1994 Northridge earthquake (magnitude 6.7).

Refer to **Figure 2a**.

(a) (i) Using a labelled arrow (↓**E**), mark the most likely position of the earthquake epicentre on **Figure 2a**. [1]

(ii) Complete **Figure 2a** by drawing in the intensity contour (isoseismal line) to represent the modified Mercalli intensity value **VI (6)**. [2]

Examiner only

(b) For each of the Mercalli intensity descriptions below, complete the chart by assigning the correct Mercalli intensity value from the following: VI, IX, XII. [2]

Modified Mercalli intensity descriptions	Modified Mercalli intensity value
vibrations - similar to a passing lorry	III
waves form on ground surface	
ground cracks, pipes break	
trees sway, falling objects	

(c)

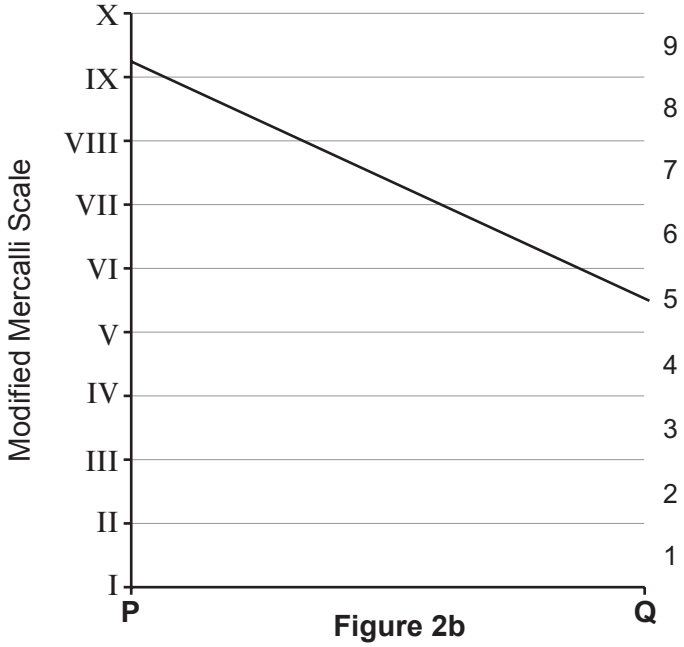

Figure 2b

Figure 2b shows the expected relationship between modified Mercalli intensity values and distance along the line **P–Q** on **Figure 2a**.

(i) Describe and explain the relationship on **Figure 2b**. [2]

.....

.....

.....

.....

1213 010005

Examiner only

(ii) Using **Figure 2a**, draw a line on **Figure 2b** to show how the **observed** Mercalli intensity varies with distance along the transect **P–Q**. [2]

(iii) With reference to **Figure 2a** and **Figure 2b**, explain why Mercalli values do not always follow the expected relationship. [3]

.....

.....

.....

.....

12

BLANK PAGE

SECTION B

Answer **one** *question from this section on the following pages.*

The marks you will be awarded in your essay take into account:

evidence of geological knowledge and understanding;
the use of geological examples;
legibility, accuracy of spelling, punctuation and grammar;
the selection of an appropriate form and style of writing;
the organisation of material, and use of geological vocabulary.

EITHER,

3. *(a)* Describe the geological factors that need to be considered in order to avoid ground instability in major civil engineering works. [10]

(b) Explain how civil engineering can be used to avoid interference with the coastal system (coastal erosion and deposition, longshore drift). [15]

OR,

4. *(a)* Describe how surface groundwater pollution can result from **each** of the following human activities.

(i) Waste disposal
(ii) Mining [10]

(b) For **one** of the human activities in *(a)*, explain how the problems associated with groundwater pollution might be overcome or reduced. [15]

OR,

5. *(a)* Describe the extent to which **two** of the following can be used to predict earthquakes.

(i) Groundwater levels and pressure
(ii) Ground movement
(iii) Radon gas emissions [10]

(b) Using one or more case studies explain the relationship between earthquakes and active fault zones. [15]

Examiner only

Examiner only

Examiner only

Examiner only

END OF PAPER