THIS IS A NEW SPECIFICATION

OCR
RECOGNISING ACHIEVEMENT

ADVANCED SUBSIDIARY GCE

GEOGRAPHY

F762/I

Managing Change in Human Environments

INSERT

Tuesday 25 May 2010
Afternoon

Duration: 1 hour 30 minutes

OCE/11259

INFORMATION FOR CANDIDATES

- This document consists of **4** pages. Any blank pages are indicated.

INSTRUCTIONS TO EXAMS OFFICER / INVIGILATOR

- Do not send this Insert for marking; it should be retained in the centre or destroyed.

© OCR 2010 [J/500/8457]
DC (DR/DR) 11259/4

OCR is an exempt Charity

Fig. 1 Two districts of the city of São Paulo, Brazil (2005)

District	Population earning below minimum wage (%)	Service provision (% population)			Adult literacy (%)
		Electricity	Piped water	Main sewers	
Lapa	29	86	91	92	96
Guaianazes	58	32	71	11	54

Fig. 2 Two rural villages in the Peak District, Derbyshire (2008)

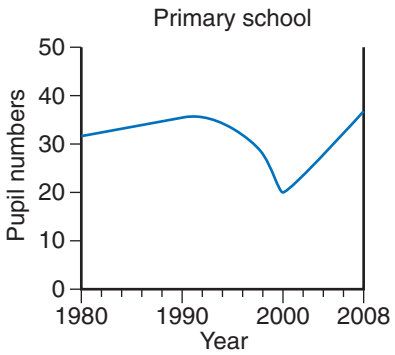

Village A

Functions

- Public house
- Village hall
- Post office
- Convenience store
- Café
- Small hotel
- Car park

Employment
58% of employed villagers work in the local area.

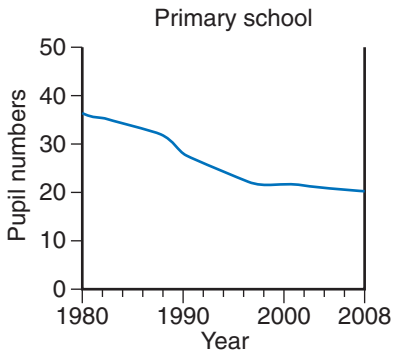

Village B

Functions

- Public house
- Village hall
- Post office / shop

Employment
84% of employed villagers commute at least 15km to work.

© OCR 2010

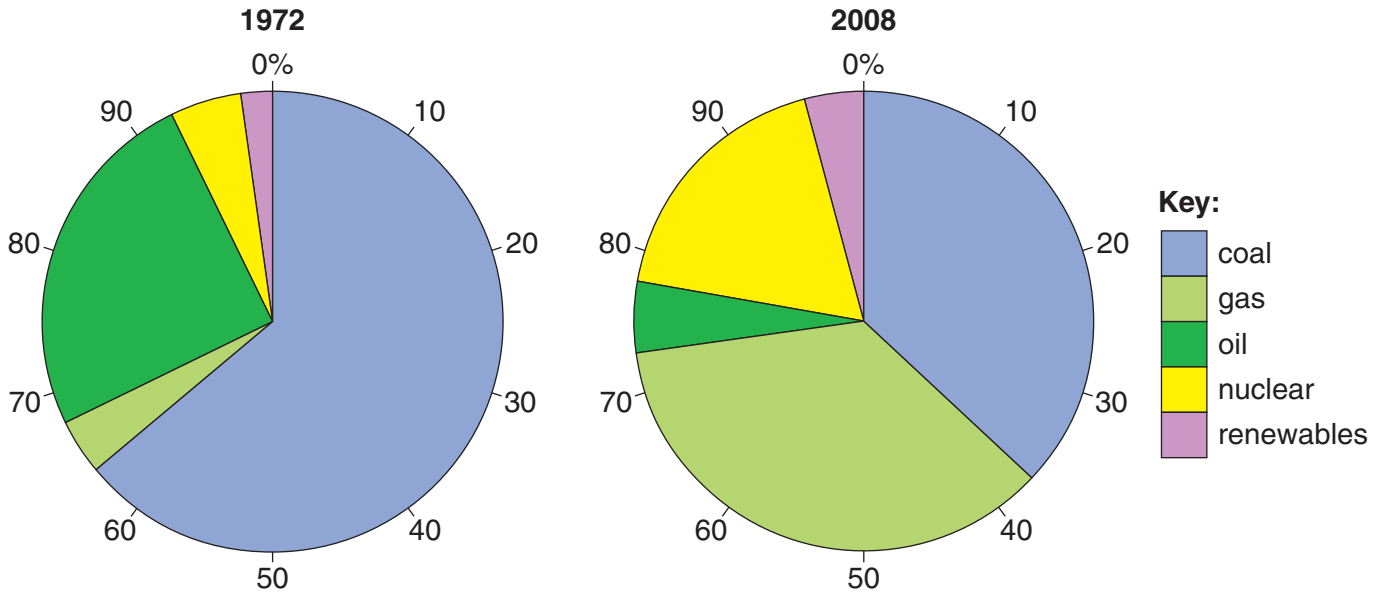

Fig. 3 Energy mix for electricity generation in 1972 and 2008 in the UK (%)

OCR
RECOGNISING ACHIEVEMENT

Copyright Information

OCR is committed to seeking permission to reproduce all third-party content that it uses in its assessment materials. OCR has attempted to identify and contact all copyright holders whose work is used in this paper. To avoid the issue of disclosure of answer-related information to candidates, all copyright acknowledgements are reproduced in the OCR Copyright Acknowledgements Booklet. This is produced for each series of examinations, is given to all schools that receive assessment material and is freely available to download from our public website (www.ocr.org.uk) after the live examination series.

If OCR has unwittingly failed to correctly acknowledge or clear any third-party content in this assessment material, OCR will be happy to correct its mistake at the earliest possible opportunity.

For queries or further information please contact the Copyright Team, First Floor, 9 Hills Road, Cambridge CB2 1GE.

OCR is part of the Cambridge Assessment Group; Cambridge Assessment is the brand name of University of Cambridge Local Examinations Syndicate (UCLES), which is itself a department of the University of Cambridge.

© OCR 2010

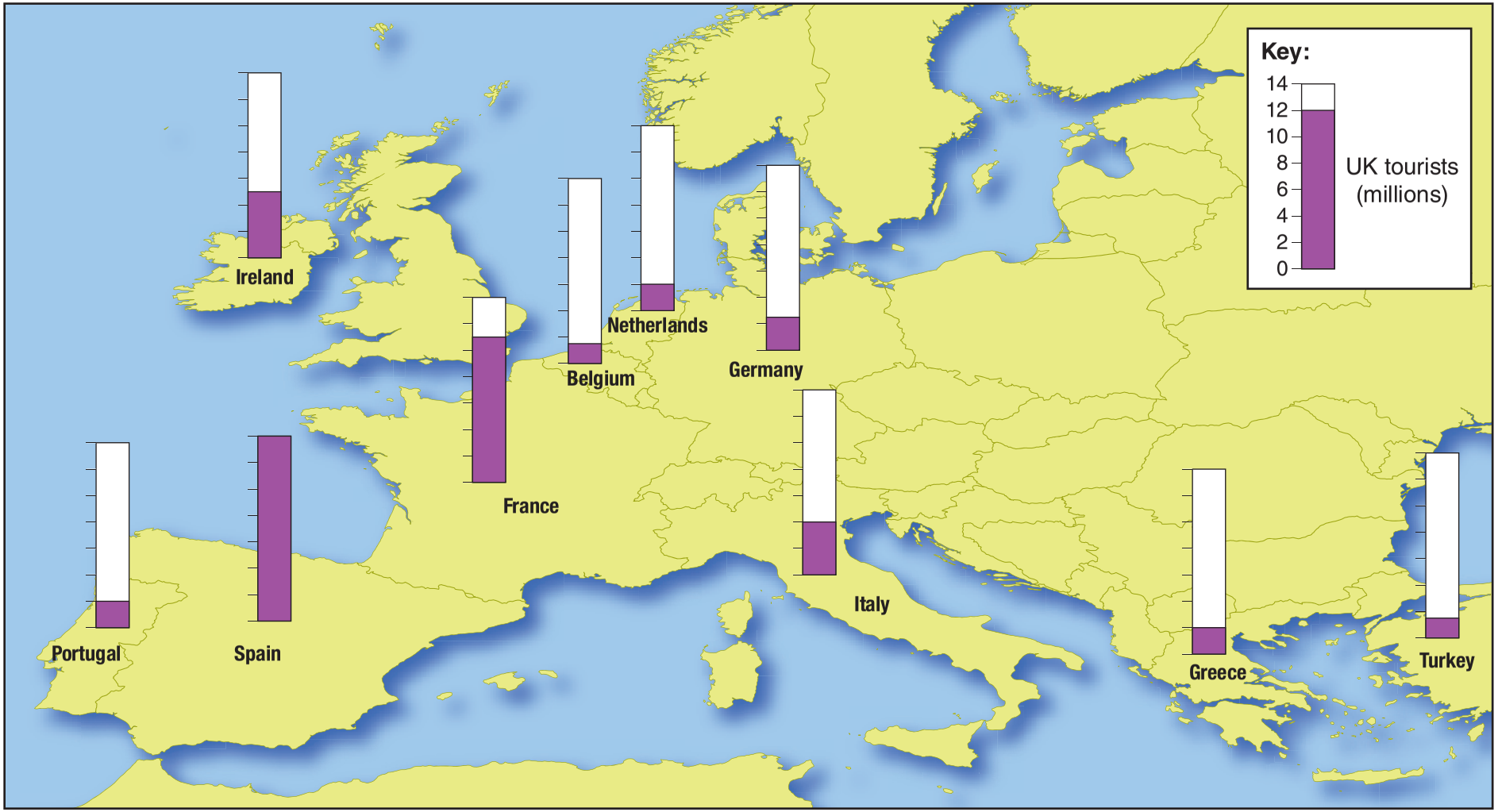

Fig. 4 Top ten European destinations for UK tourists (2006)

© OCR 2010