Cambridge International AS & A Level

Cambridge International Examinations
Cambridge International Advanced Subsidiary and Advanced Level

GEOGRAPHY **9696/32**

Paper 3 Advanced Human Options **May/June 2014**

INSERT

1 hour 30 minutes

READ THESE INSTRUCTIONS FIRST

This Insert contains all the Figures and the Table referred to in the questions.

This document consists of **4** printed pages.

DC (NF/CGW) 81404/3
© UCLES 2014

CAMBRIDGE International Examinations

[Turn over

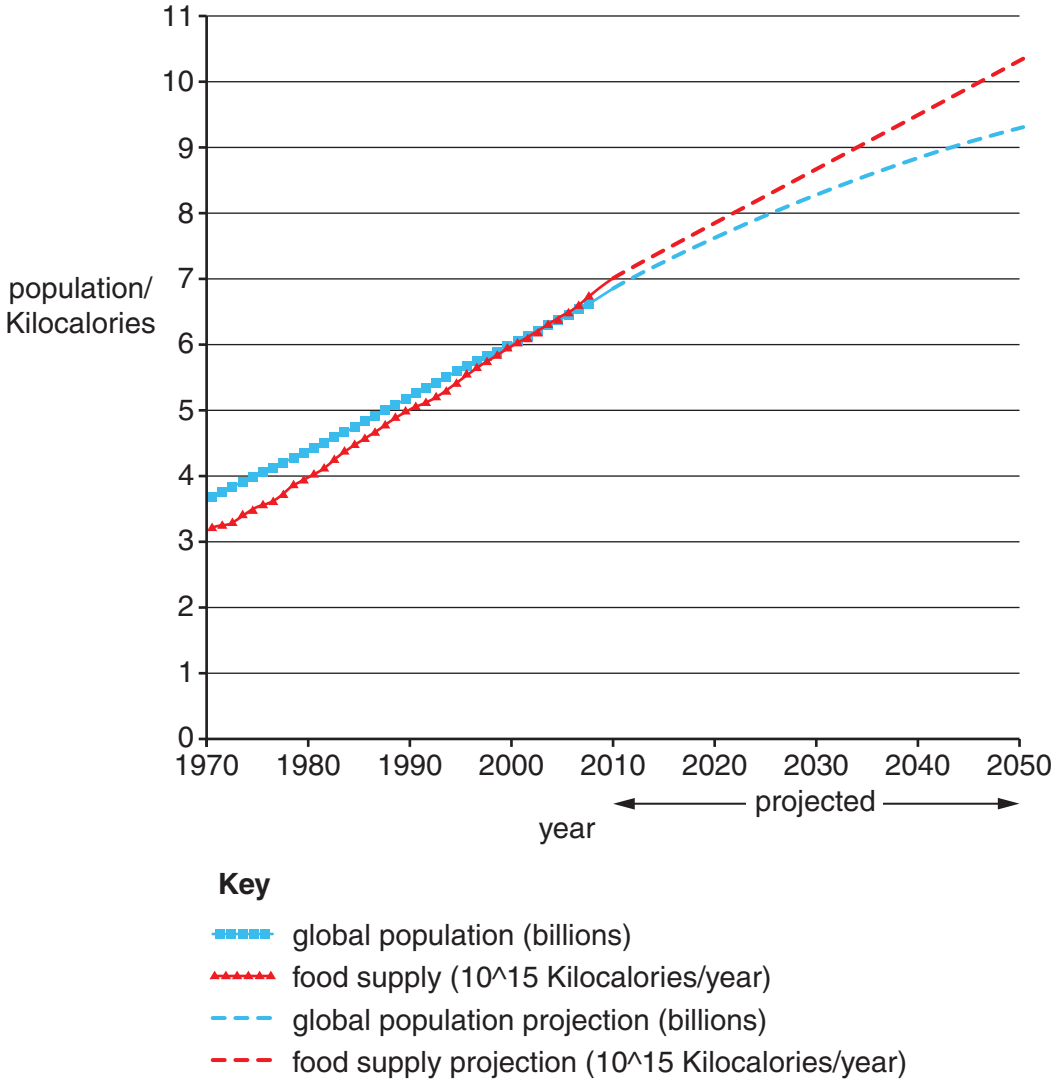

Fig. 1 for Question 1

Global population and food supply, 1970–2050, actual and projected trends

© UCLES 2014

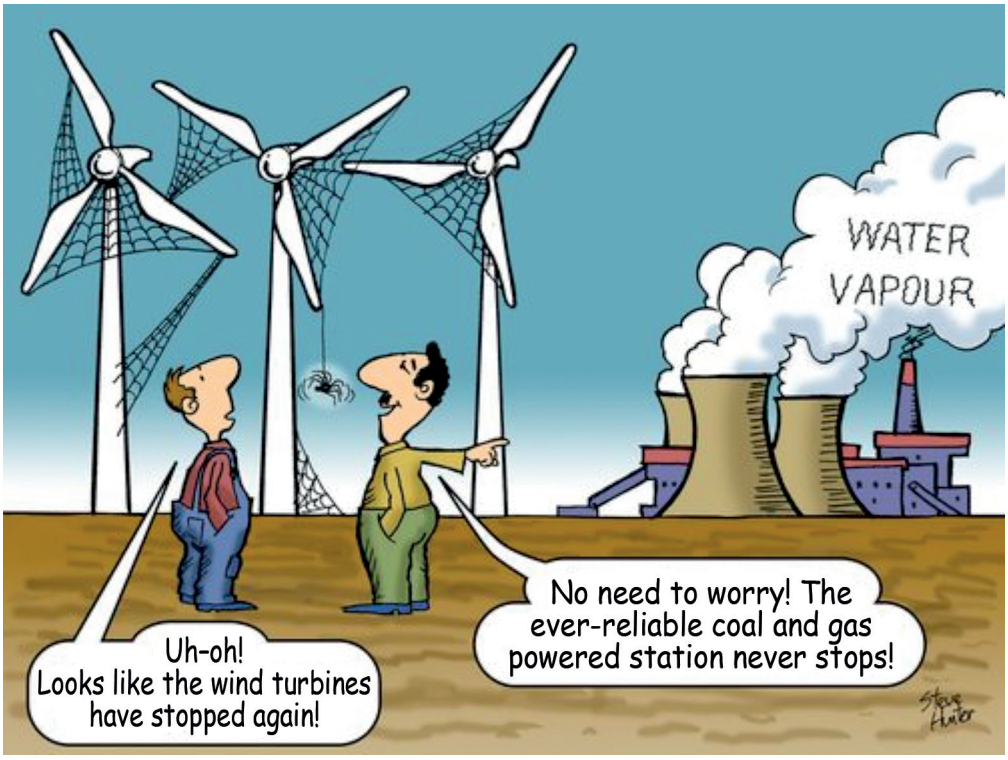

Fig. 2 for Question 3

Cartoon about the generation of electricity

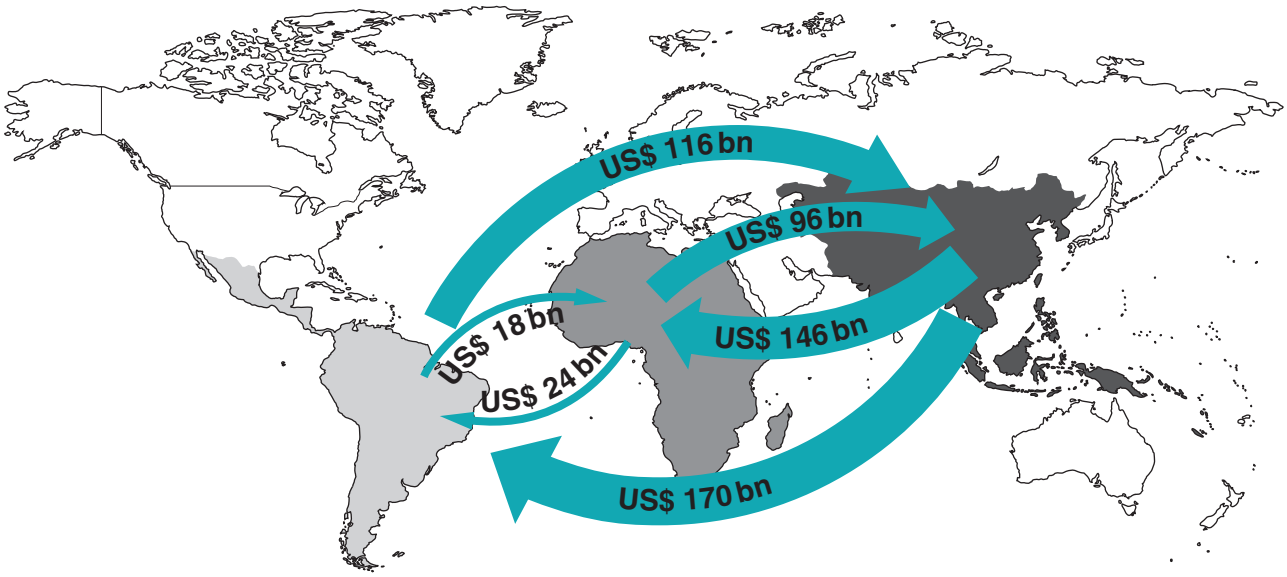

Fig. 3 for Question 5

Selected trade flows within the global south, 2008

Key
bn = billions

Table 1 for Question 7

Average inflows of foreign direct investment (FDI) to LEDCs in selected world regions, 1970–2009

Period	FDI as percentage of world inflows		
	Africa	South and Central America	Asia
1970–79	5.2	11.7	7.7
1980–89	2.6	8.4	14.2
1990–99	1.9	9.7	19.1
2000–09	3.0	8.6	17.8

Copyright Acknowledgements:

Question 1 Fig. 1 © www.tasteofsustainability.com.
Question 3 Fig. 2 © andysrant.com.
Question 5 Fig. 3 © www.oecd.org.
Question 7 Table 1 © www.unctad.org.

Permission to reproduce items where third-party owned material protected by copyright is included has been sought and cleared where possible. Every reasonable effort has been made by the publisher (UCLES) to trace copyright holders, but if any items requiring clearance have unwittingly been included, the publisher will be pleased to make amends at the earliest possible opportunity.

Cambridge International Examinations is part of the Cambridge Assessment Group. Cambridge Assessment is the brand name of University of Cambridge Local Examinations Syndicate (UCLES), which is itself a department of the University of Cambridge.

© UCLES 2014