www.XtremePapers.com

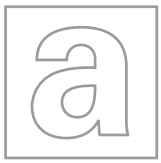

UNIVERSITY OF CAMBRIDGE INTERNATIONAL EXAMINATIONS
General Certificate of Education Advanced Subsidiary Level and Advanced Level

GEOGRAPHY **9696/32**

Paper 3 Advanced Human Options **October/November 2013**

INSERT

1 hour 30 minutes

READ THESE INSTRUCTIONS FIRST

This Insert contains the Table, Photograph and Figures referred to in the questions.

This document consists of **4** printed pages.

DC (SLM) 81163
© UCLES 2013

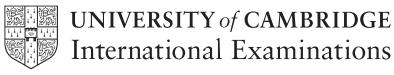

UNIVERSITY *of* CAMBRIDGE
International Examinations

Table 1 for Question 1

Estimated annual production from cattle in selected types of agriculture in sub-Saharan Africa, 2006

agricultural system	herd growth rate (%)	average meat production (kg/animal)	average milk production (kg/animal)
pastoral in arid/semi-arid areas	0.1	11.8	41.1
mixed in sub-humid areas	3.0	12.1	26.6
mixed in humid areas	3.3	12.6	25.5
mixed in highland areas	0.2	6.8	24.8
small scale dairy	1.7	18.3	599.8

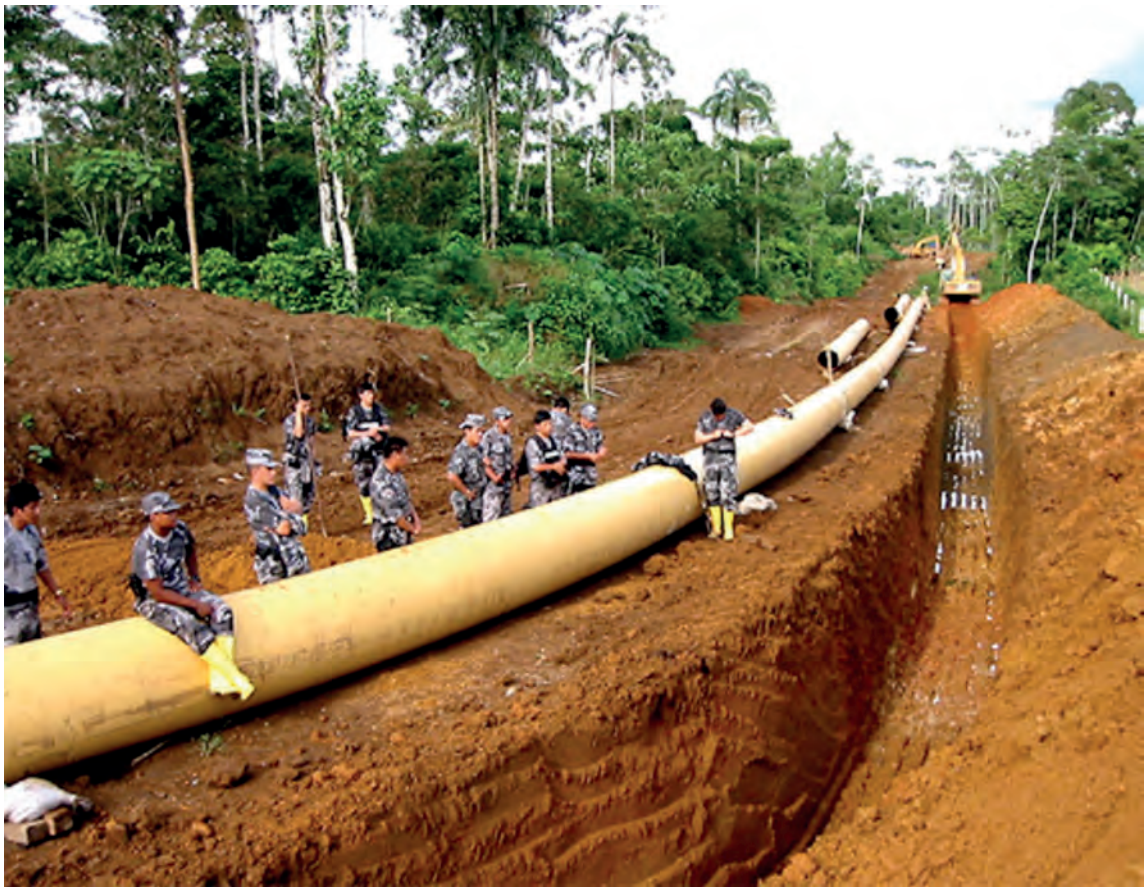

Photograph A for Question 4

Construction of oil pipeline, Ecuador, South America, 2003

© UCLES 2013

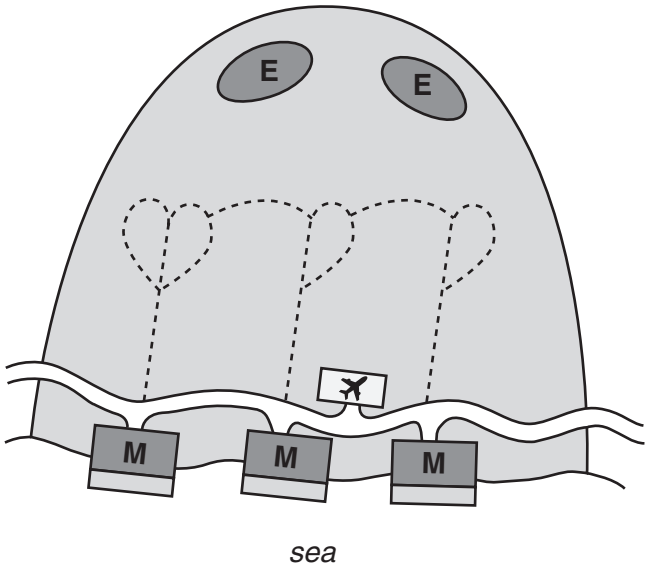

Fig. 1 for Question 6

A model of integrated tourism development in an LEDC

Key

✈	international airport
⌒⌒	coastal highway
- - - - - -	corridors of low density 'alternative' tourism
E	ecotourism in remote areas
M	mass tourism in resort enclaves

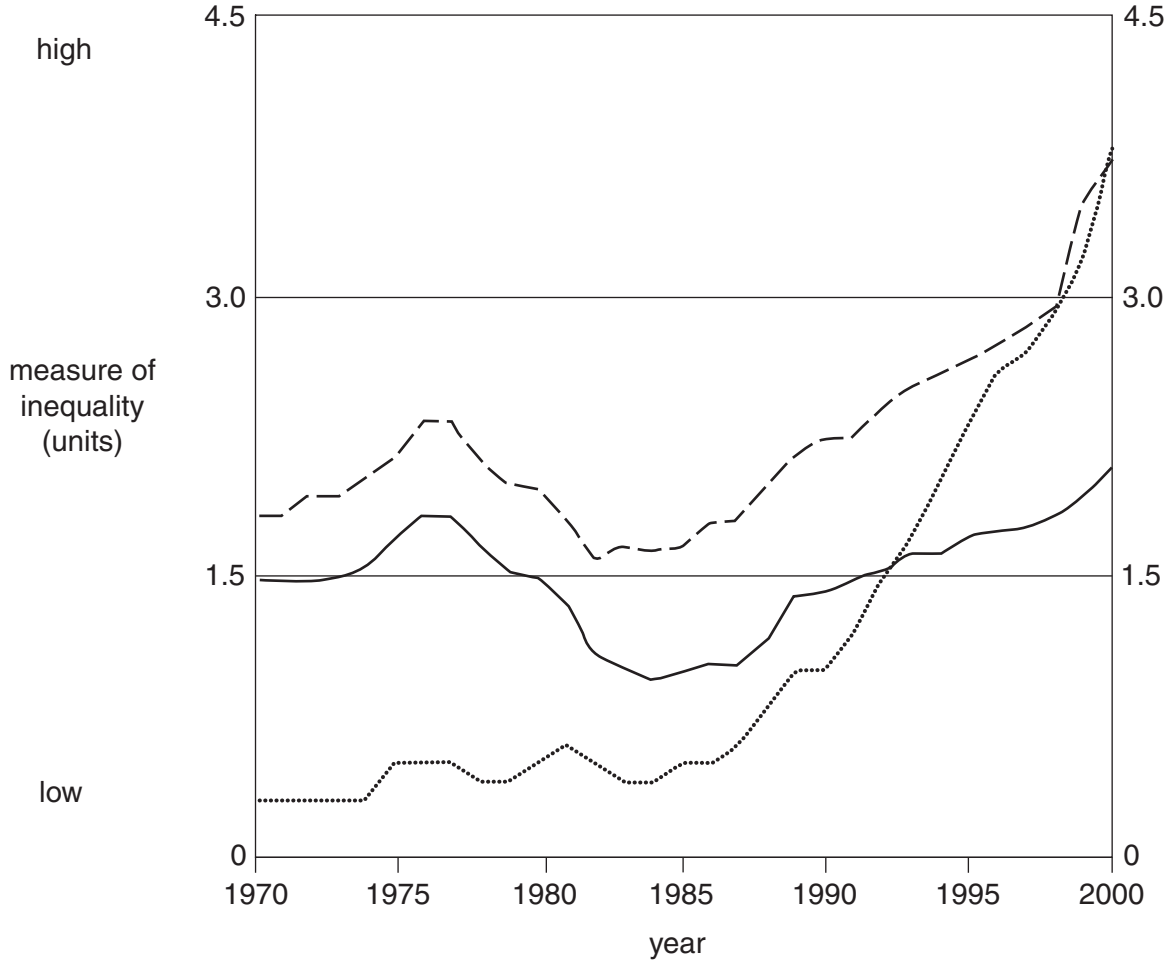

Fig. 2 for Question 8

Spatial disparities in wealth in China, an NIC in Asia, 1970–2000

Key

— — — — disparity in wealth between provinces

——— rural-urban disparity in wealth

····· inland-coastal disparity in wealth

Permission to reproduce items where third-party owned material protected by copyright is included has been sought and cleared where possible. Every reasonable effort has been made by the publisher (UCLES) to trace copyright holders, but if any items requiring clearance have unwittingly been included, the publisher will be pleased to make amends at the earliest possible opportunity.

University of Cambridge International Examinations is part of the Cambridge Assessment Group. Cambridge Assessment is the brand name of University of Cambridge Local Examinations Syndicate (UCLES), which is itself a department of the University of Cambridge.

© UCLES 2013