www.XtremePapers.com

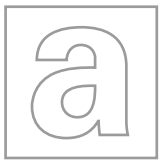

UNIVERSITY OF CAMBRIDGE INTERNATIONAL EXAMINATIONS
General Certificate of Education Advanced Subsidiary Level and Advanced Level

GEOGRAPHY **9696/22**

Paper 2 Advanced Physical Options **October/November 2013**

INSERT

1 hour 30 minutes

READ THESE INSTRUCTIONS FIRST

This Insert contains all the Figures and the Photographs referred to in the questions.

This document consists of **5** printed pages and **3** blank pages.

DC (JF/SW) 81883
© UCLES 2013

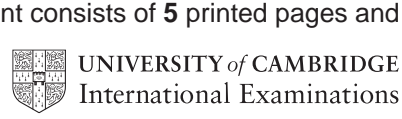

UNIVERSITY *of* CAMBRIDGE
International Examinations

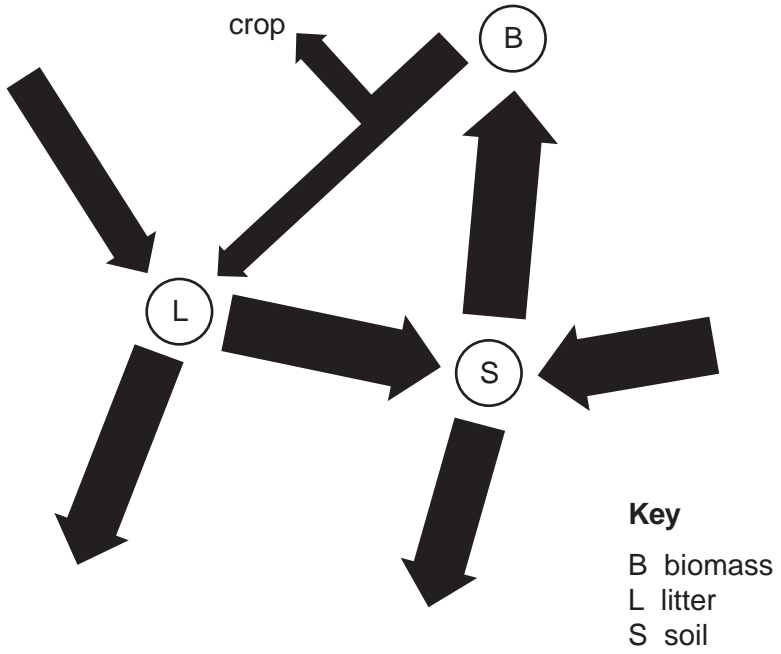

Fig. 1 for Question 1

Nutrient cycling in an area of tropical rainforest that has been cleared for shifting cultivation

© UCLES 2013

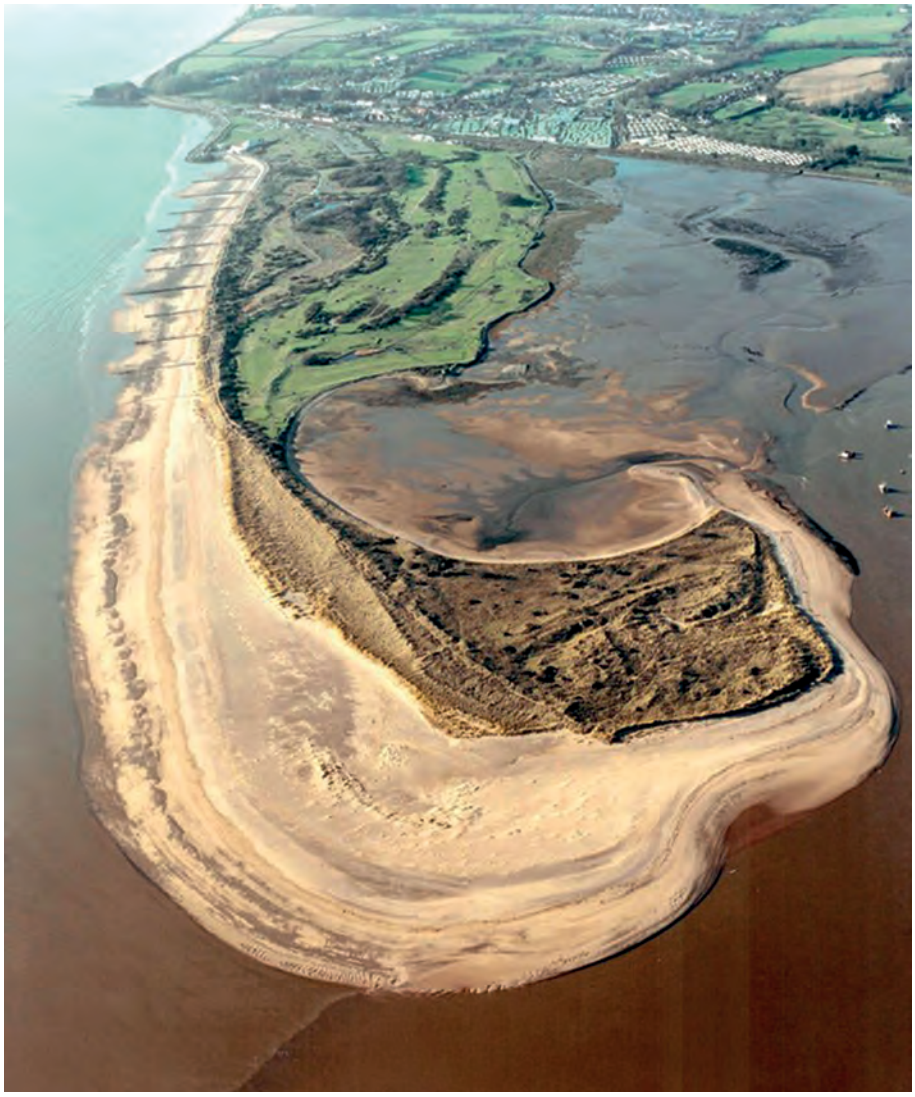

Fig. 2 for Question 5

Hazards associated with Nevado del Ruiz volcano, Colombia

Photograph A for Question 3

Some coastal landforms

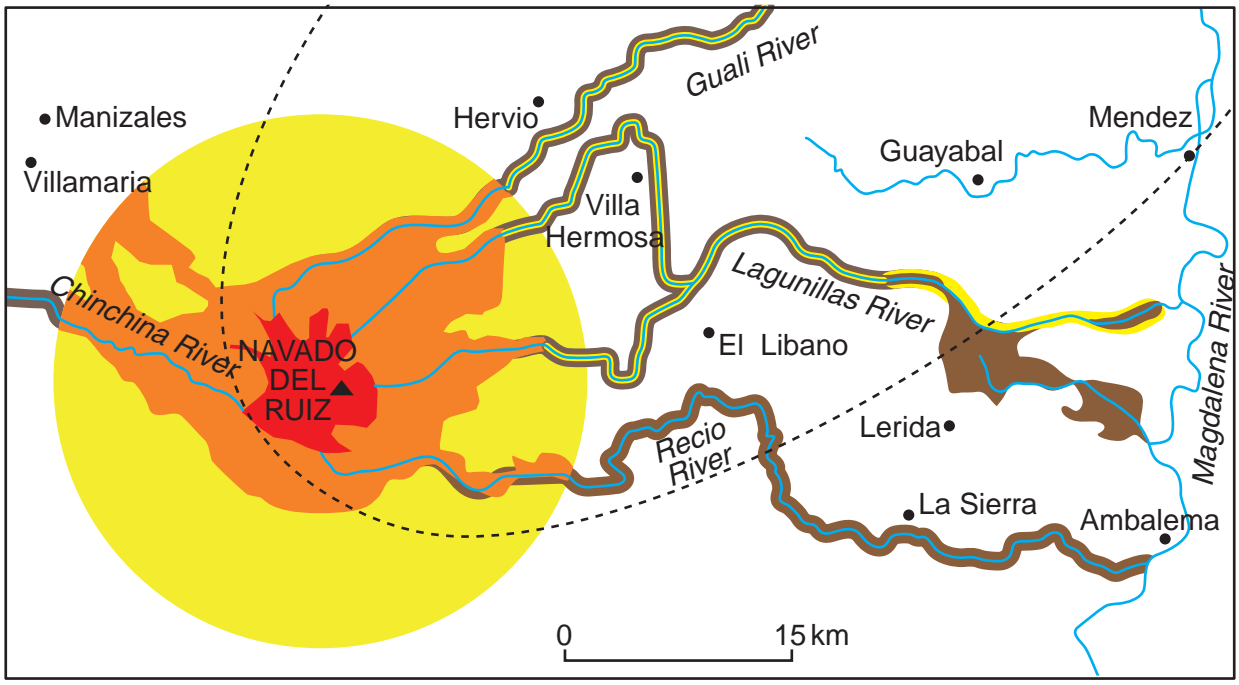

Key

- high lava flow hazard
- high pyroclastic-flow hazard
- moderate pyroclastic-flow hazard
- high mudflow hazard
- rivers
- actual extent of ash-fall

© UCLES 2013

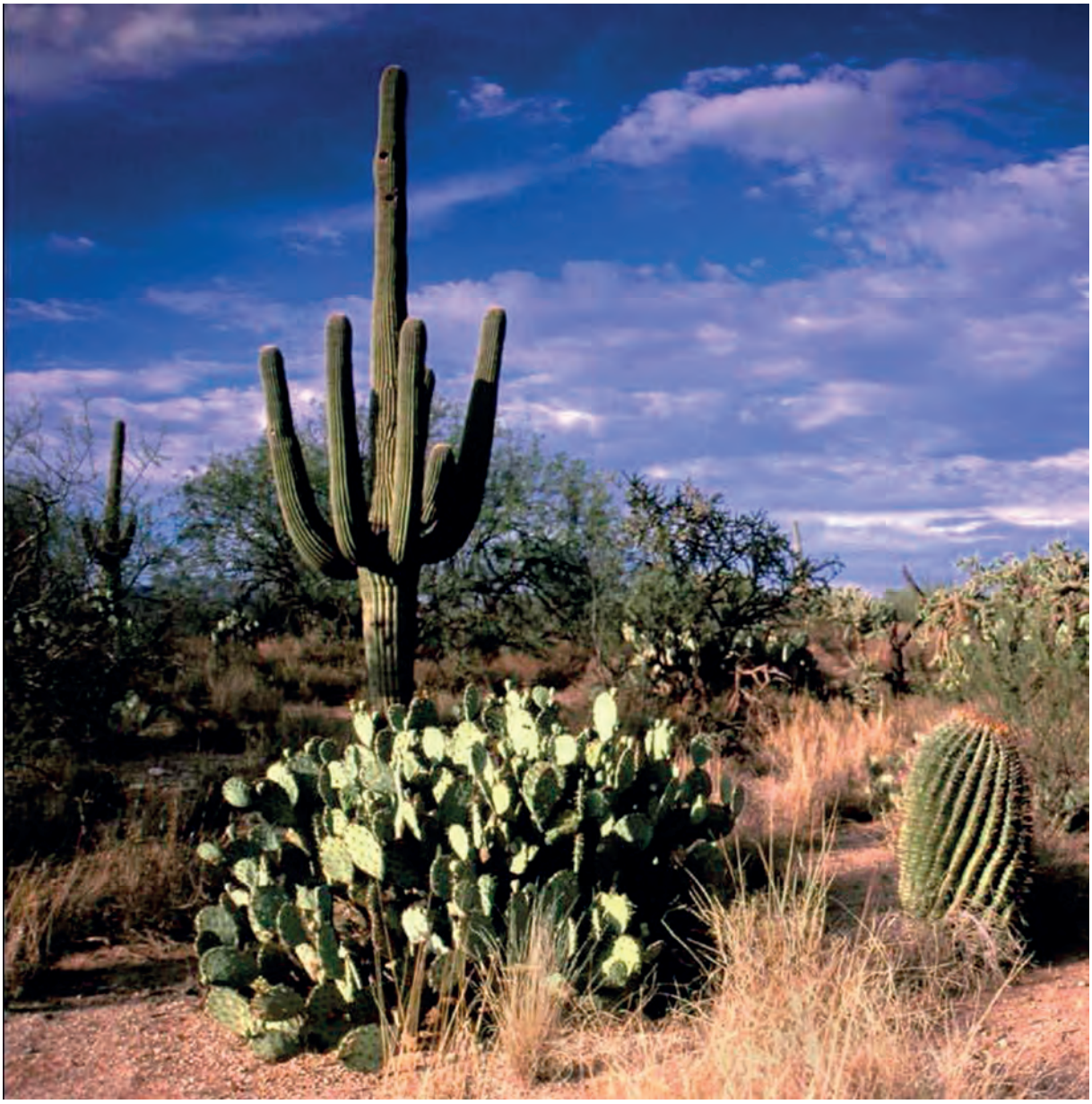

Photograph B for Question 7

Vegetation found in a hot arid environment

© UCLES 2013

BLANK PAGE

© UCLES 2013

BLANK PAGE

© UCLES 2013

BLANK PAGE

Permission to reproduce items where third-party owned material protected by copyright is included has been sought and cleared where possible. Every reasonable effort has been made by the publisher (UCLES) to trace copyright holders, but if any items requiring clearance have unwittingly been included, the publisher will be pleased to make amends at the earliest possible opportunity.

University of Cambridge International Examinations is part of the Cambridge Assessment Group. Cambridge Assessment is the brand name of University of Cambridge Local Examinations Syndicate (UCLES), which is itself a department of the University of Cambridge.

© UCLES 2013