www.XtremePapers.com

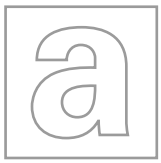

UNIVERSITY OF CAMBRIDGE INTERNATIONAL EXAMINATIONS
General Certificate of Education Advanced Subsidiary Level and Advanced Level

GEOGRAPHY **9696/11**

Paper 1 Core Geography **October/November 2013**

INSERT

3 hours

READ THESE INSTRUCTIONS FIRST

This Insert contains all the Figures and the Photographs referred to in the questions.

This document consists of **7** printed pages and **1** blank page.

DC (LEG/JG) 64738/3
© UCLES 2013

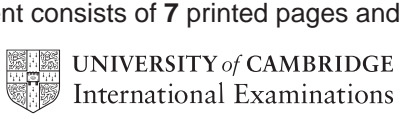

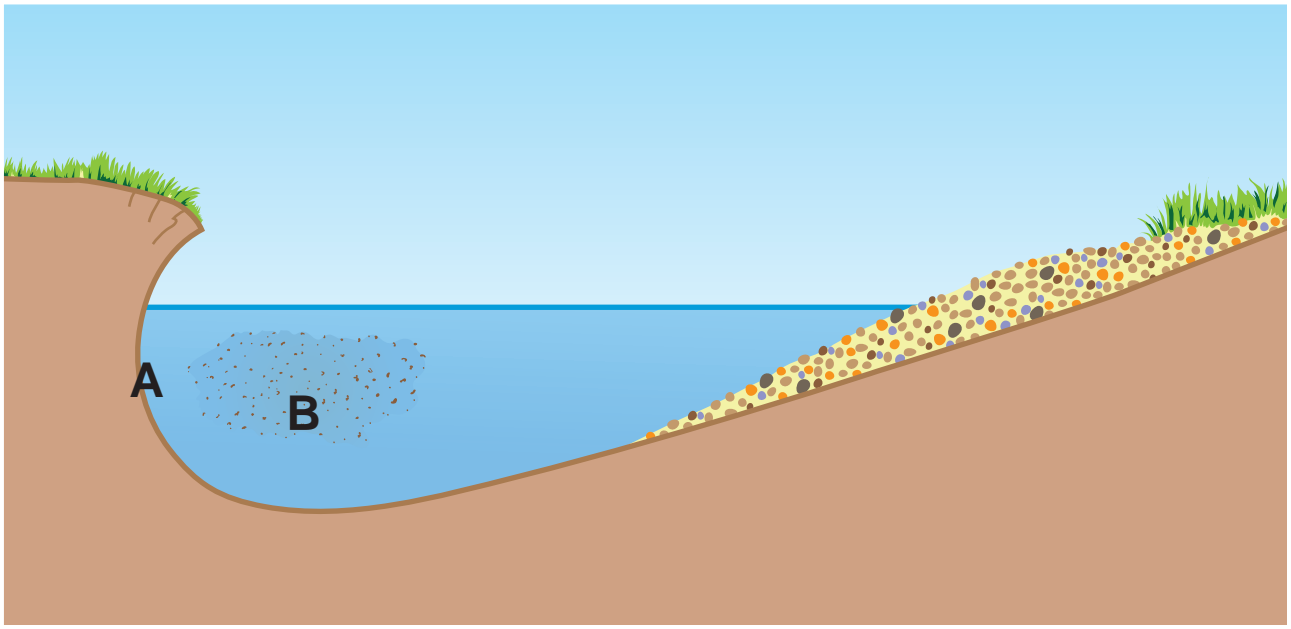

Fig. 1 for Question 1

A cross-section of a meandering river channel

© UCLES 2013

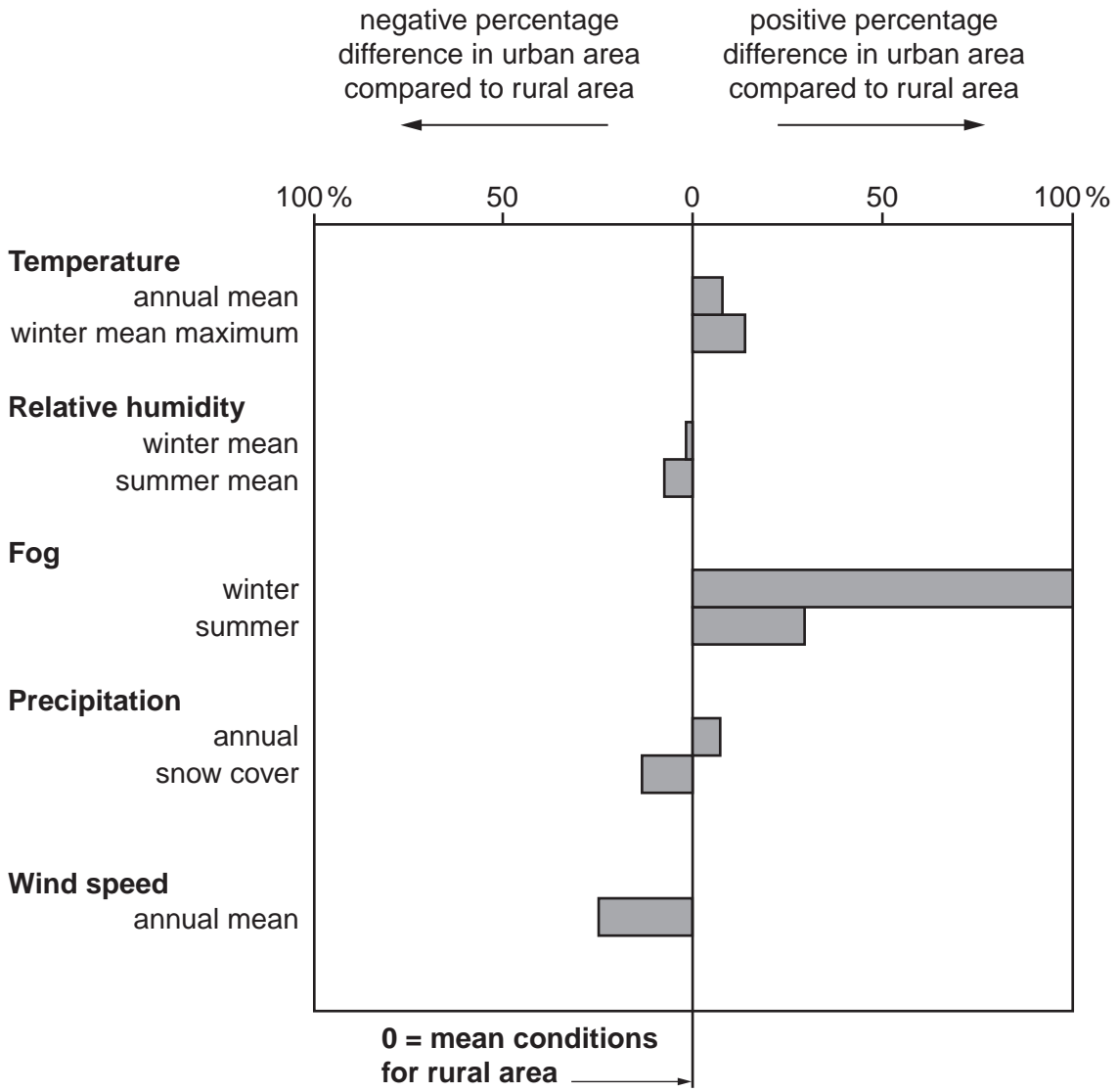

Fig. 2 for Question 2

Weather differences between a large urban area and a nearby rural area

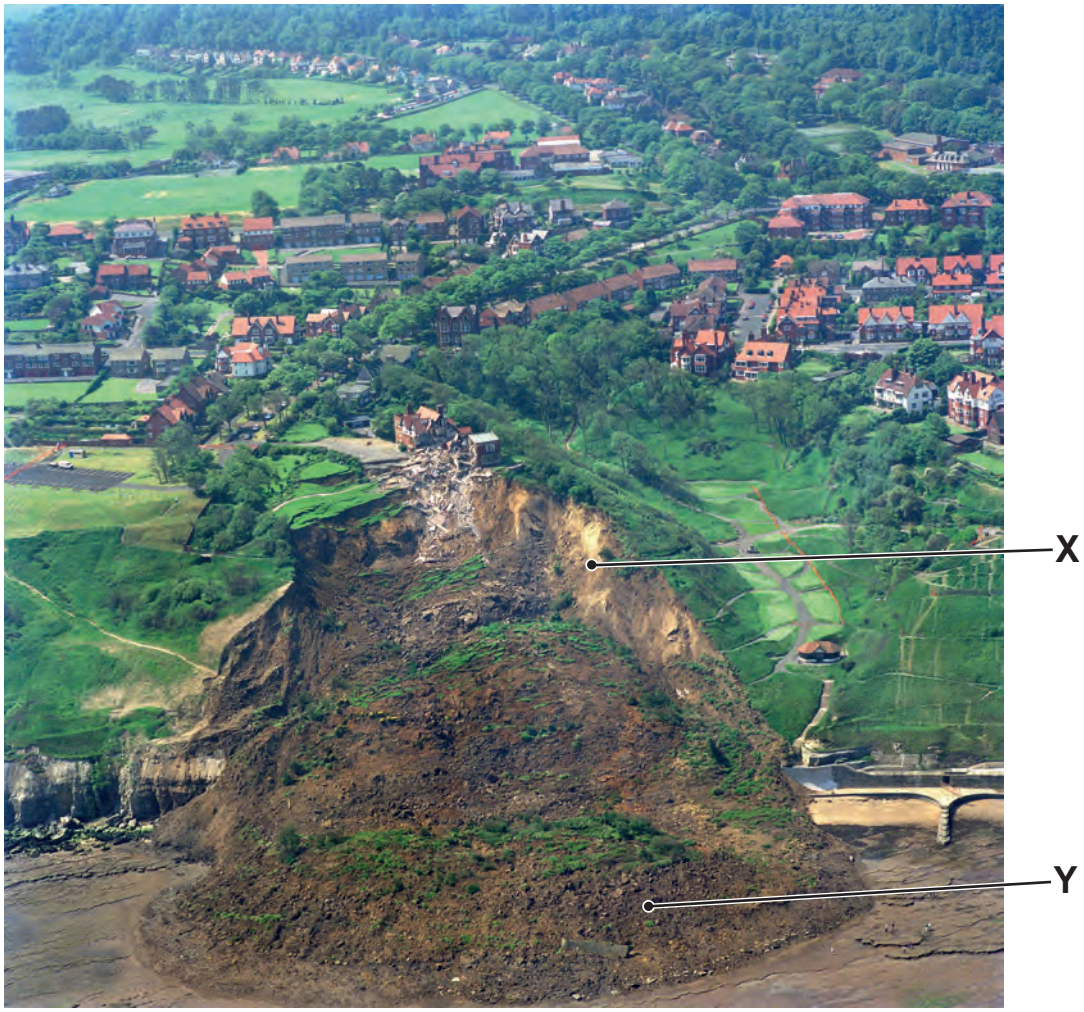

Photograph A for Question 3

Mass movement in East Yorkshire, UK

© UCLES 2013

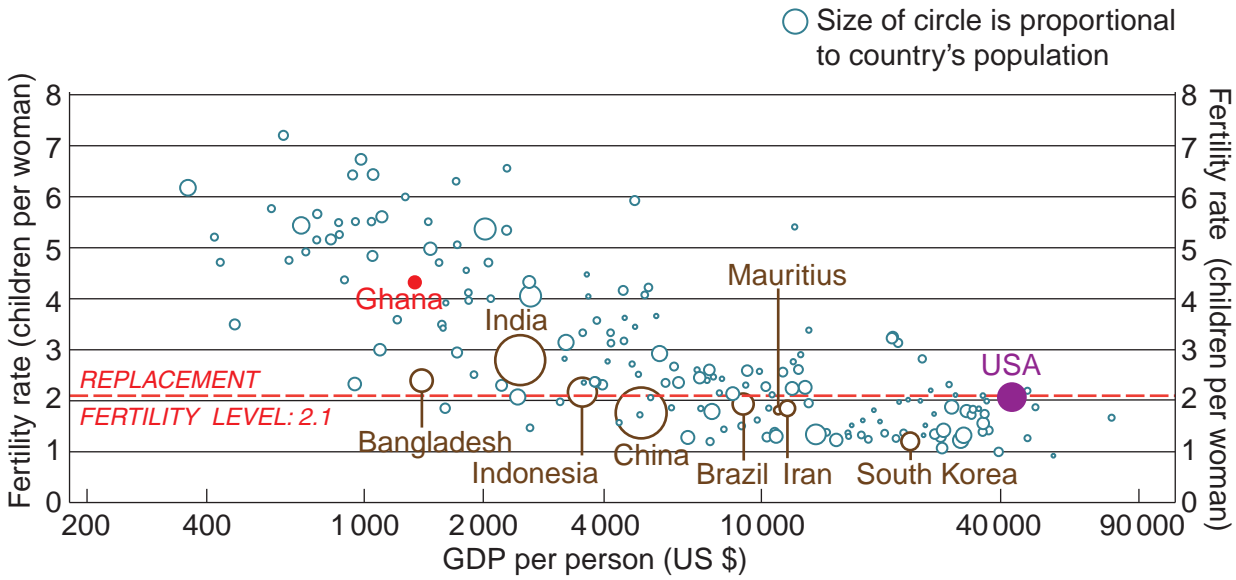

Fig. 3 for Question 4

Fertility rate and GDP per person, 2007

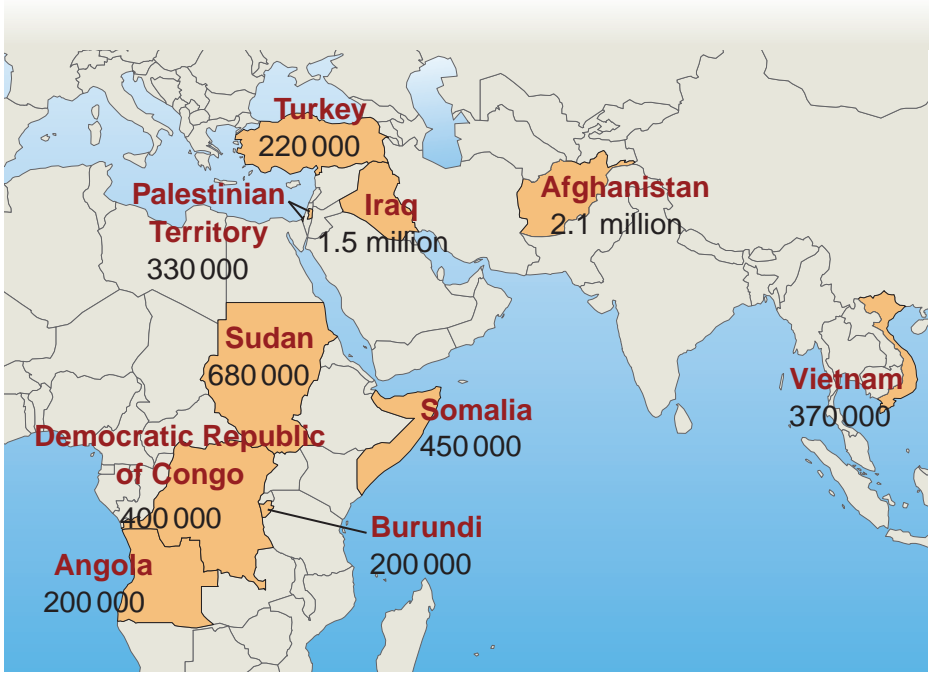

Fig. 4 for Question 5

Top 10 source countries of refugees, 2006

Key

Vietnam	source country
370 000	estimated number of refugees

© UCLES 2013

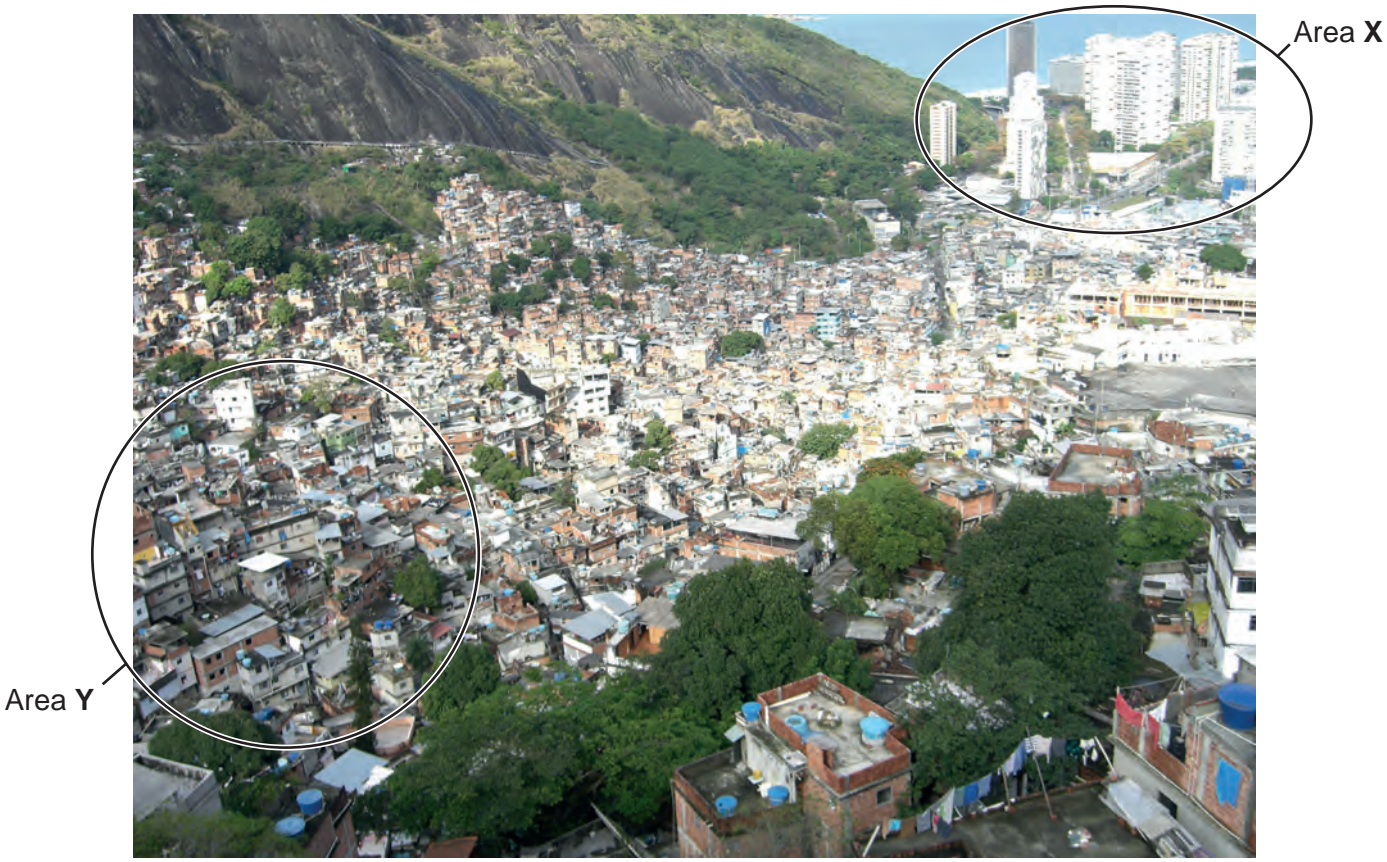

Photograph B for Question 6

Part of Rio de Janeiro, Brazil, an NIC in South America

© UCLES 2013

BLANK PAGE

Permission to reproduce items where third-party owned material protected by copyright is included has been sought and cleared where possible. Every reasonable effort has been made by the publisher (UCLES) to trace copyright holders, but if any items requiring clearance have unwittingly been included, the publisher will be pleased to make amends at the earliest possible opportunity.

University of Cambridge International Examinations is part of the Cambridge Assessment Group. Cambridge Assessment is the brand name of University of Cambridge Local Examinations Syndicate (UCLES), which is itself a department of the University of Cambridge.

© UCLES 2013