www.XtremePapers.com

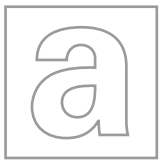

UNIVERSITY OF CAMBRIDGE INTERNATIONAL EXAMINATIONS
General Certificate of Education Advanced Subsidiary Level and Advanced Level

GEOGRAPHY **9696/12**

Paper 1 Core Geography **May/June 2013**

INSERT

3 hours

READ THESE INSTRUCTIONS FIRST

This Insert contains all the Figures and the Tables referred to in the questions.

This document consists of **6** printed pages and **2** blank pages.

DC (SJF/CGW) 64253/2
© UCLES 2013

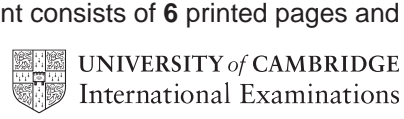

UNIVERSITY of CAMBRIDGE
International Examinations

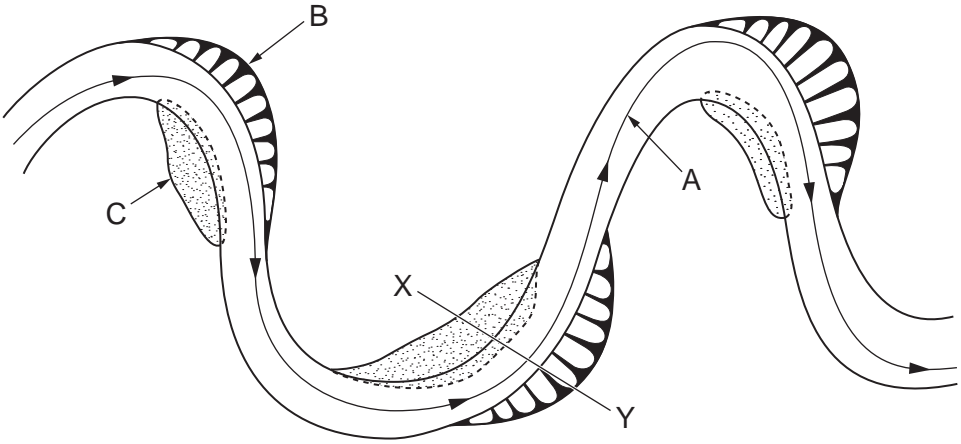

Fig. 1 for Question 1

Some features of a meandering river channel

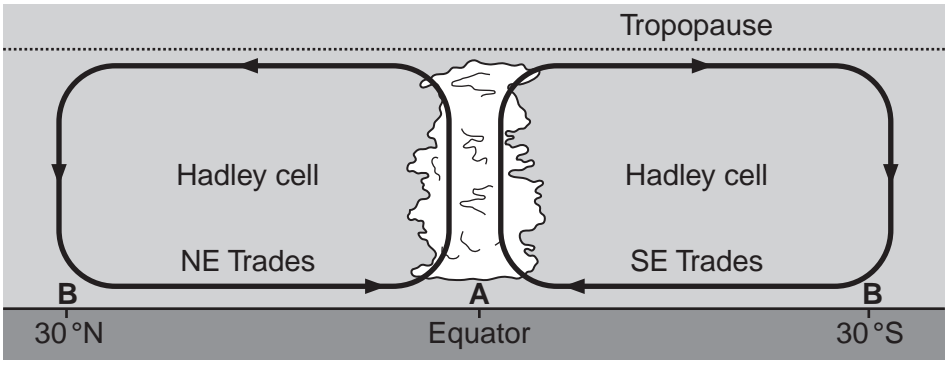

Fig. 2 for Question 2

Hadley cells

© UCLES 2013

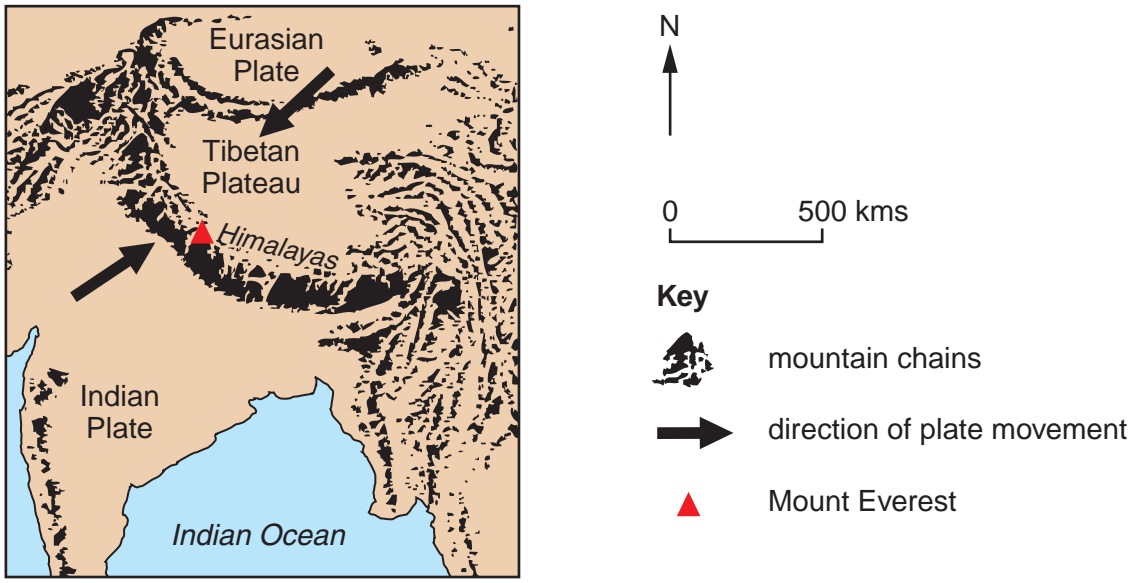

Fig. 3 for Question 3

Some landforms at a plate boundary

Tables 1A and 1B for Question 4

Highest and lowest mortality rates, for ages 15–60 years, 2010

Table 1A

Highest mortality rates

country	male mortality rate per 1000	country	female mortality rate per 1000
Swaziland	764	Zambia	605
Zambia	733	Swaziland	595
Lesotho	727	Zimbabwe	577
Zimbabwe	725	Lesotho	524
Malawi	696	Malawi	517

Table 1B

Lowest mortality rates

country	male mortality rate per 1000	country	female mortality rate per 1000
Switzerland	74	Italy	41
Netherlands	73	Greece	41
Malta	73	Japan	41
Sweden	71	South Korea	40
Iceland	65	Cyprus	38

© UCLES 2013

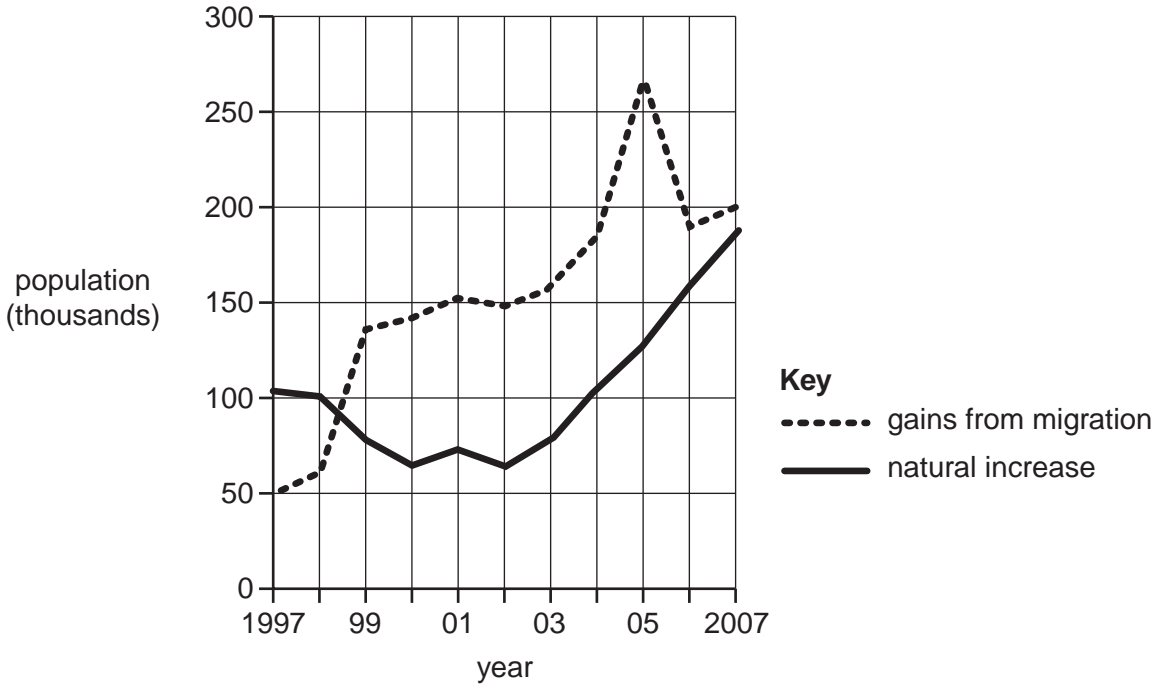

Fig. 4 for Question 5

Population increase in an MEDC in Europe, 1997–2007

Fig. 5 for Question 6

A model of urban development

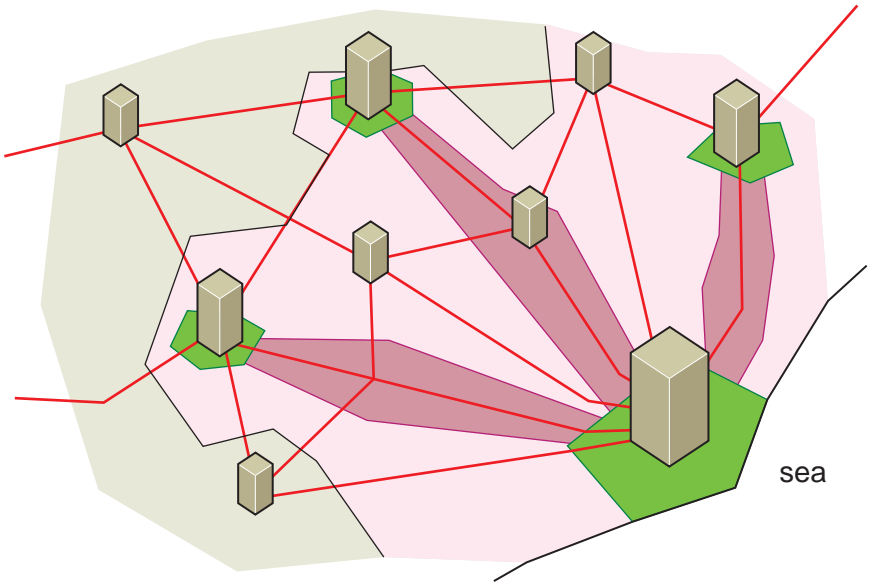

Key

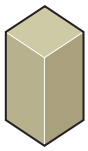
major city

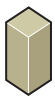
secondary city

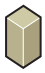
small city or town

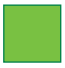
urban periphery

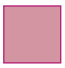
urban sprawl

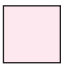
densely populated rural area

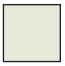
sparsely populated frontier area

main road

© UCLES 2013

BLANK PAGE

© UCLES 2013

BLANK PAGE

Permission to reproduce items where third-party owned material protected by copyright is included has been sought and cleared where possible. Every reasonable effort has been made by the publisher (UCLES) to trace copyright holders, but if any items requiring clearance have unwittingly been included, the publisher will be pleased to make amends at the earliest possible opportunity.

University of Cambridge International Examinations is part of the Cambridge Assessment Group. Cambridge Assessment is the brand name of University of Cambridge Local Examinations Syndicate (UCLES), which is itself a department of the University of Cambridge.

© UCLES 2013