www.XtremePapers.com

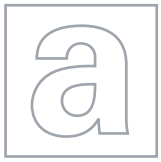

UNIVERSITY OF CAMBRIDGE INTERNATIONAL EXAMINATIONS
General Certificate of Education Advanced Subsidiary Level and Advanced Level

GEOGRAPHY **9696/22**

Paper 2 Advanced Physical Options **October/November 2012**

INSERT

1 hour 30 minutes

READ THESE INSTRUCTIONS FIRST

This Insert contains all the Figures referred to in the questions.

This document consists of **4** printed pages.

© UCLES 2012

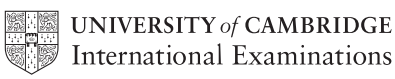

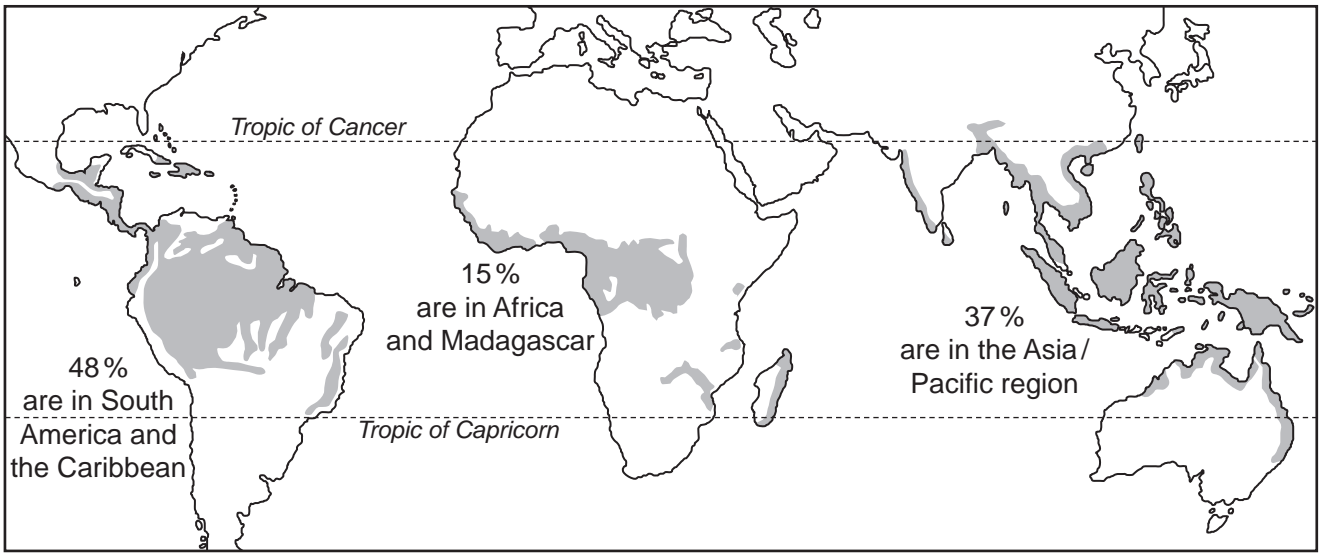

Fig. 1 for Question 1

The destruction of tropical rainforests

15 %
of man-made
CO_2 emissions
are absorbed
by the forests

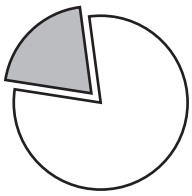

An area of tropical
forest the size of
England (130 000 km^2)
is lost every year

20 bn
tonnes of water
rise daily from the
Amazon rainforest

How we are destroying the rainforests

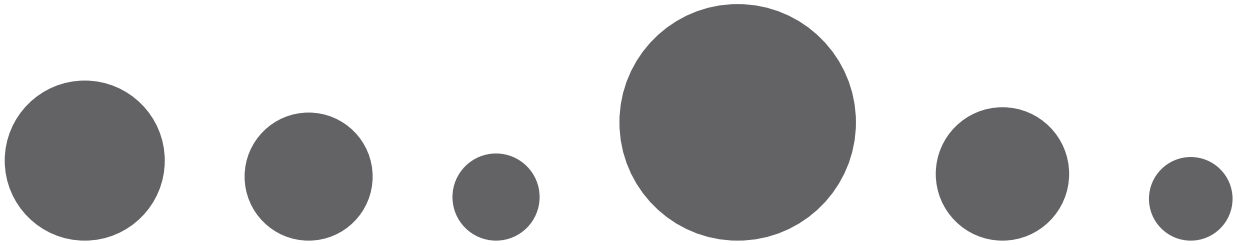

commercial
crops
20 %

cattle
ranching
12 %

fuel wood and
non-timber
products for
domestic use
6 %

smallholder
farming
42.5 %

commercial
logging
14 %

fuel wood
and charcoal
(traded)
5.5 %

© UCLES 2012

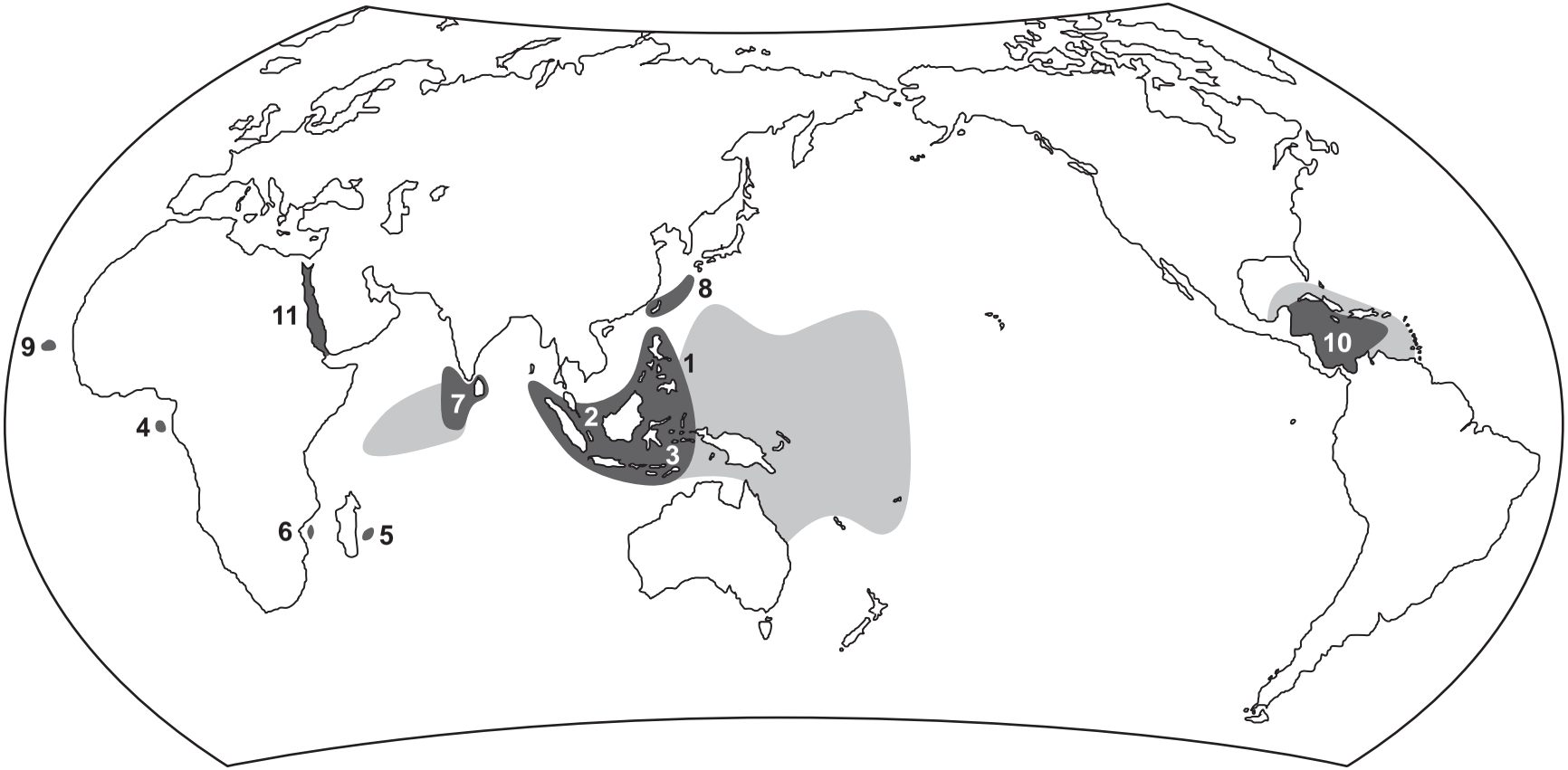

Fig. 2 for Question 3

Coral reefs under threat

Key

- serious threat
- moderate threat

1 Philippines
2 Sundaland
3 Wallacea
4 Gulf of Guinea
5 Southern Mascarene Islands
6 Eastern Southern Africa
7 North Indian Ocean
8 Southern Japan, Taiwan and Southern China
9 Cape Verde Islands
10 Western Caribbean
11 The Red Sea and Gulf of Aden

© UCLES 2012

[Turn over

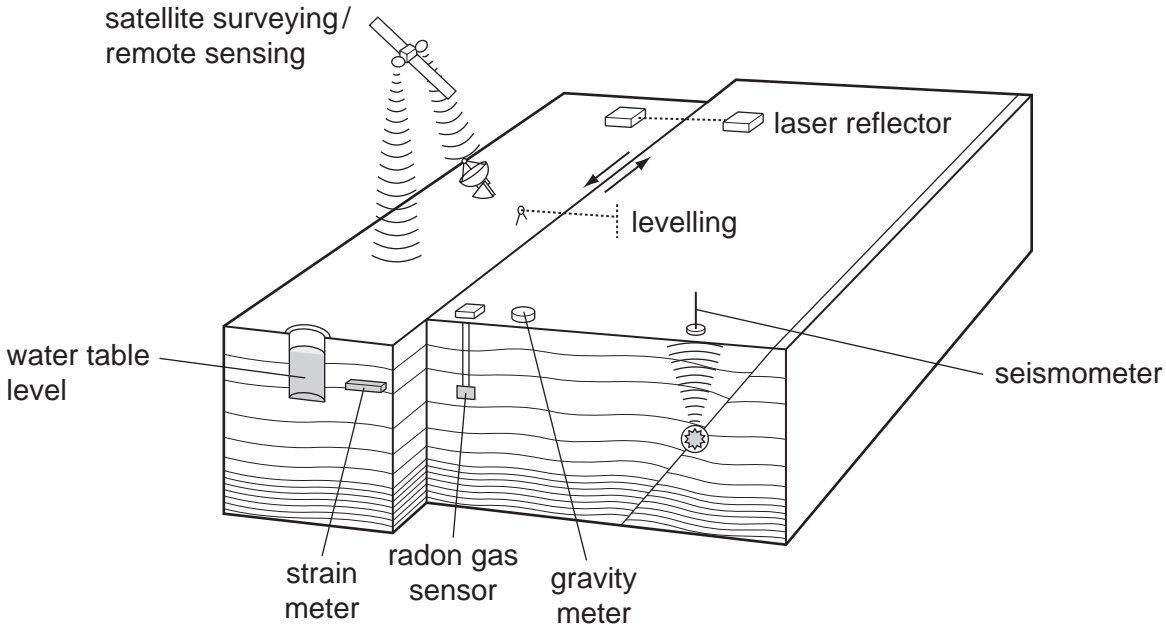

Fig. 3 for Question 5

Some methods to predict and monitor earthquakes

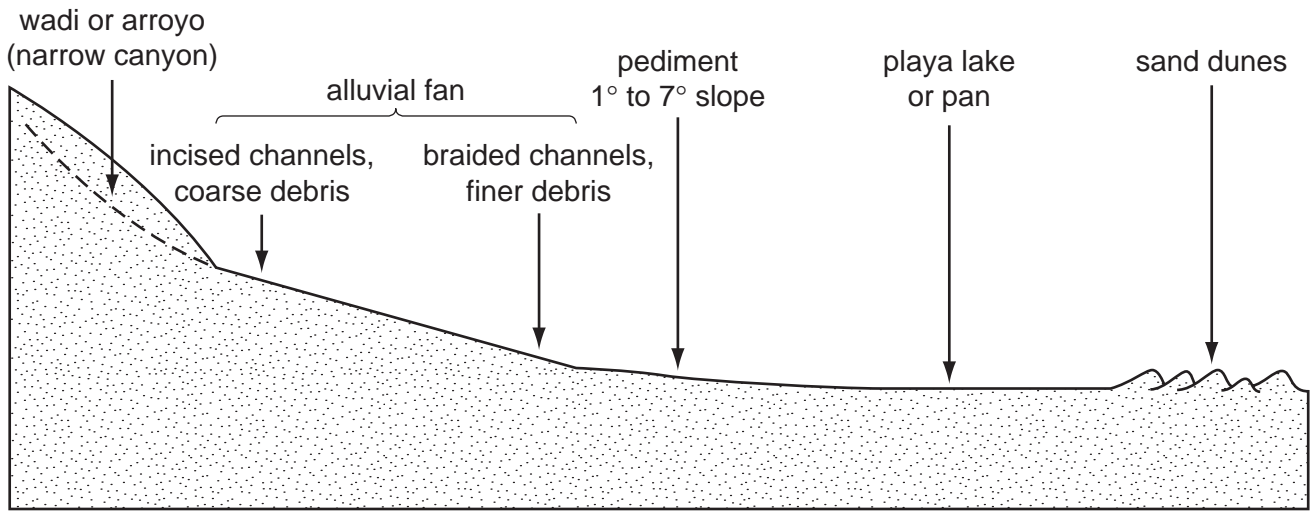

Fig. 4 for Question 7

Some landforms in a hot arid environment

Permission to reproduce items where third-party owned material protected by copyright is included has been sought and cleared where possible. Every reasonable effort has been made by the publisher (UCLES) to trace copyright holders, but if any items requiring clearance have unwittingly been included, the publisher will be pleased to make amends at the earliest possible opportunity.

University of Cambridge International Examinations is part of the Cambridge Assessment Group. Cambridge Assessment is the brand name of University of Cambridge Local Examinations Syndicate (UCLES), which is itself a department of the University of Cambridge.

© UCLES 2012