UNIVERSITY OF CAMBRIDGE INTERNATIONAL EXAMINATIONS
General Certificate of Education Advanced Subsidiary Level and Advanced Level

GEOGRAPHY **9696/12**

Paper 1 Core Geography **May/June 2012**

INSERT

3 hours

READ THESE INSTRUCTIONS FIRST

This Insert contains all the Figures and the Photograph referred to in the questions.

This document consists of **7** printed pages and **1** blank page.

© UCLES 2012

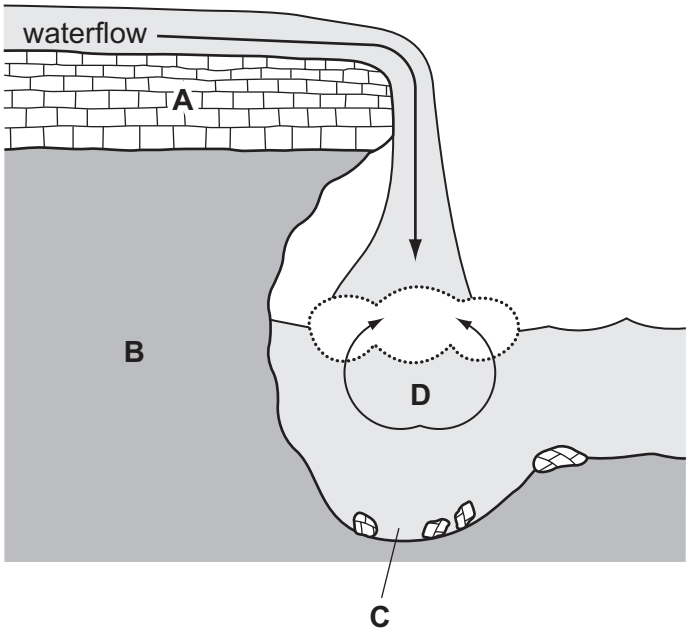

Fig. 1 for Question 1

Cross section of a waterfall

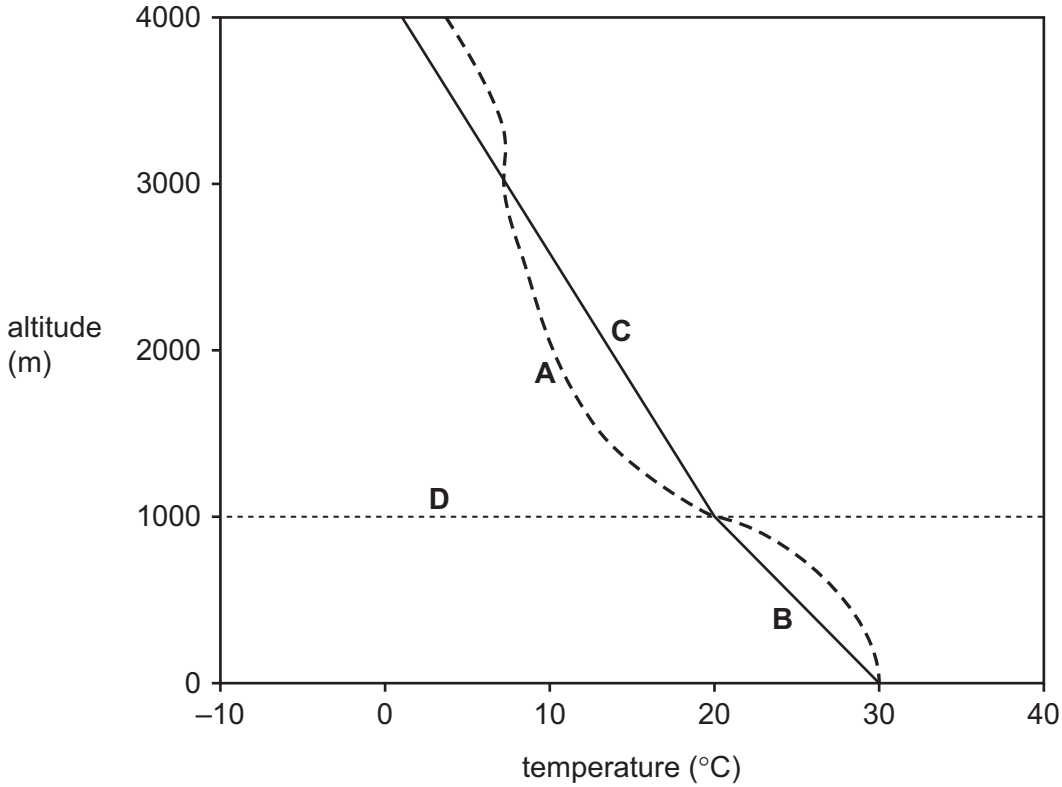

Fig. 2 for Question 2

Lapse rates showing conditional instability

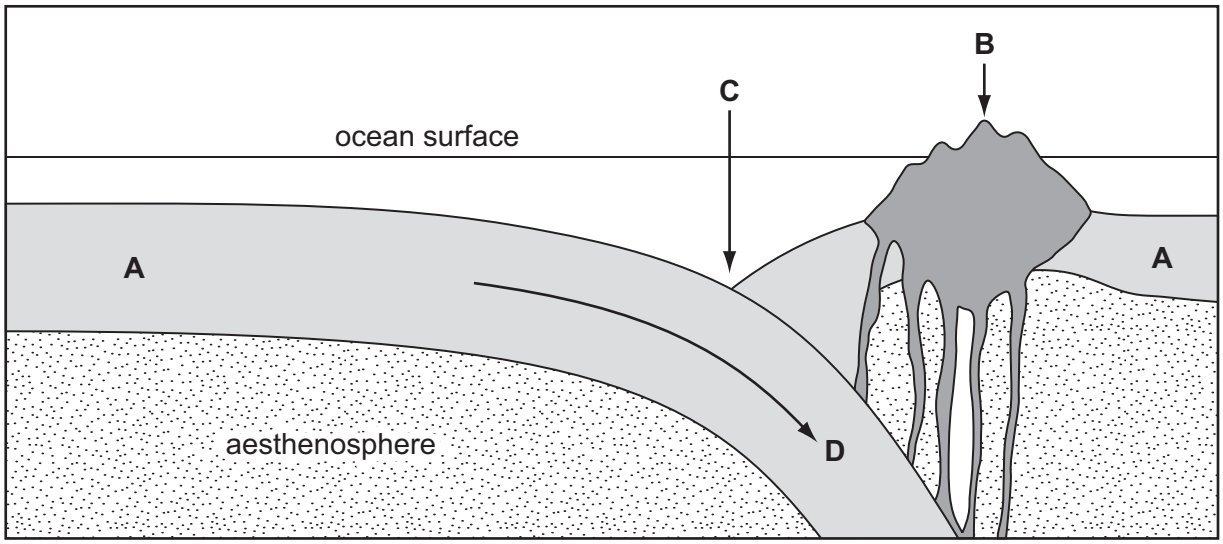

Fig. 3 for Question 3

A destructive (convergent) plate boundary

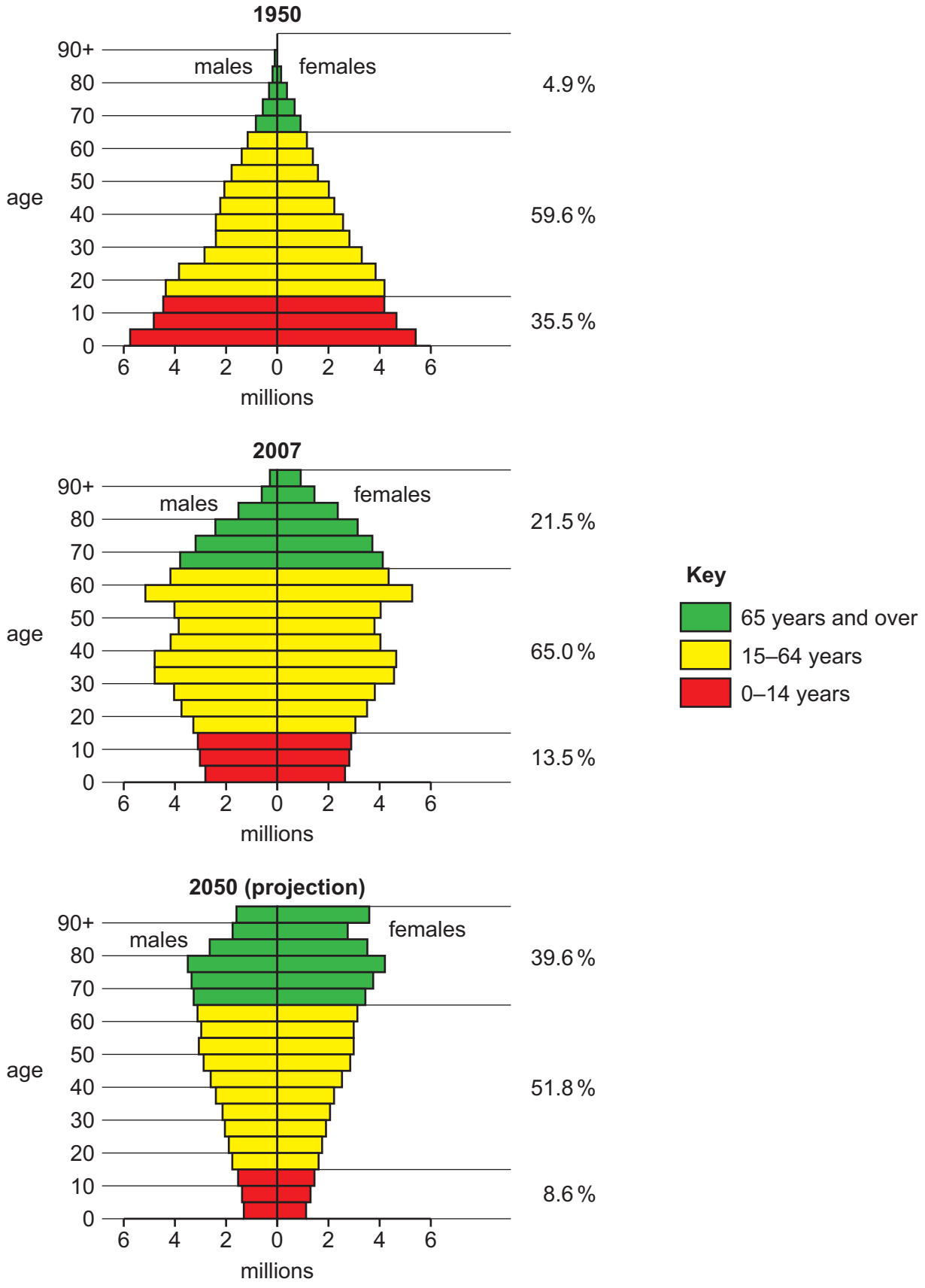

Fig. 4 for Question 4

Age / sex pyramids for Japan

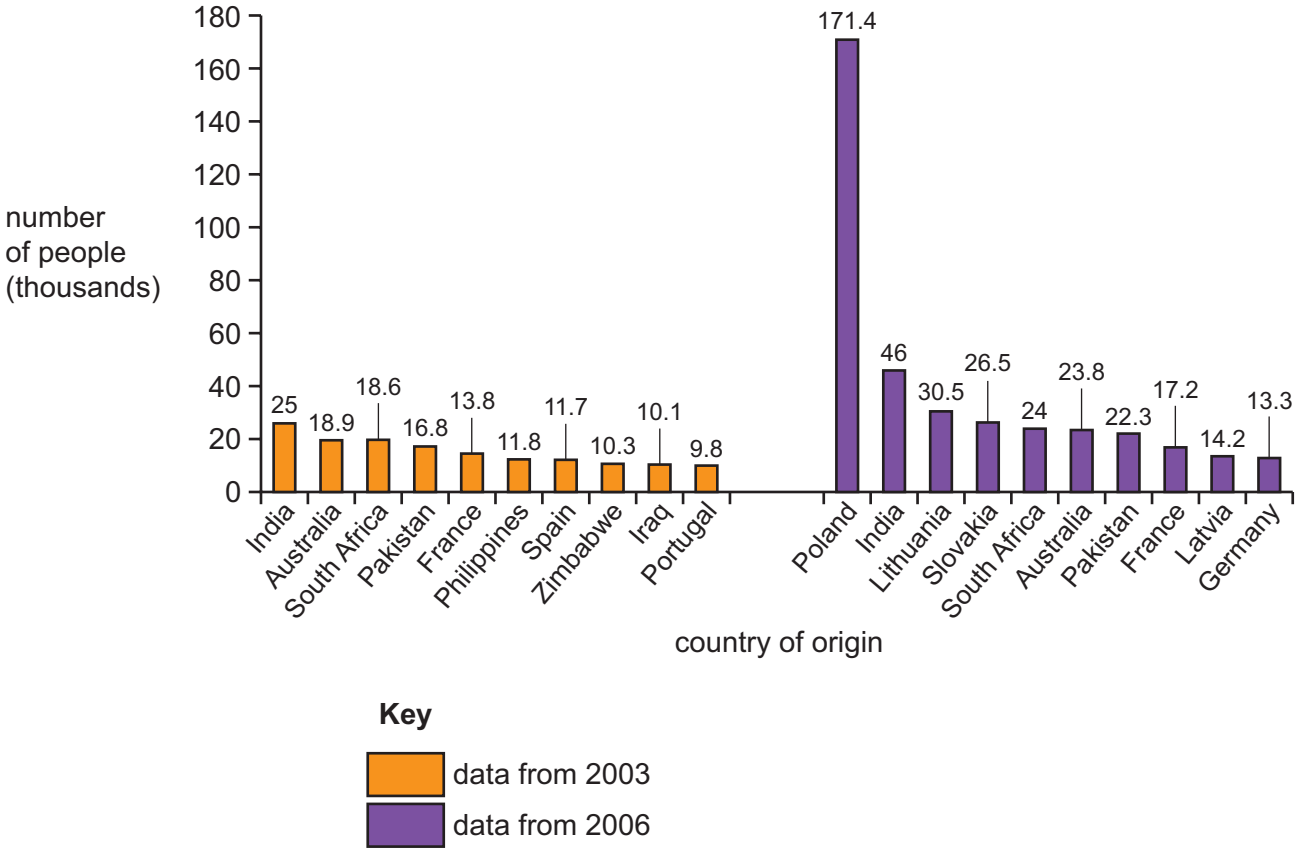

Fig. 5 for Question 5

Country of origin of immigrants to the UK, 2003-2006

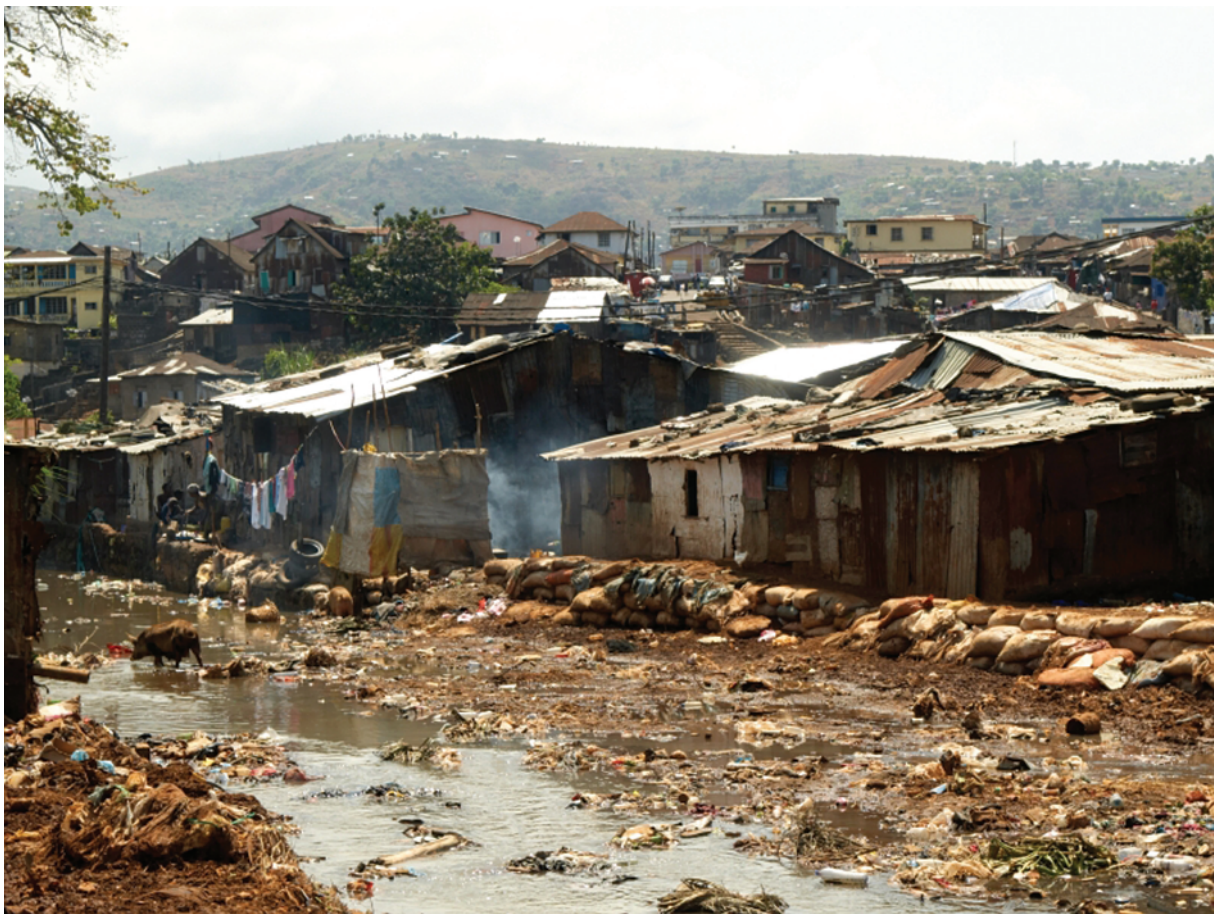

Photograph A for Question 6

A squatter settlement in Freetown, Sierra Leone

© UCLES 2012

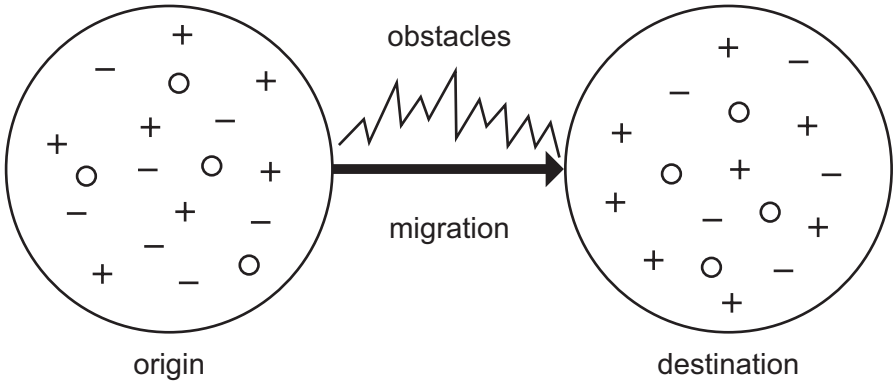

Fig. 6 for Question 11

A model of migration

Key

+ positive factor

– negative factor

○ neutral factor

BLANK PAGE

Permission to reproduce items where third-party owned material protected by copyright is included has been sought and cleared where possible. Every reasonable effort has been made by the publisher (UCLES) to trace copyright holders, but if any items requiring clearance have unwittingly been included, the publisher will be pleased to make amends at the earliest possible opportunity.

University of Cambridge International Examinations is part of the Cambridge Assessment Group. Cambridge Assessment is the brand name of University of Cambridge Local Examinations Syndicate (UCLES), which is itself a department of the University of Cambridge.

© UCLES 2012