UNIVERSITY OF CAMBRIDGE INTERNATIONAL EXAMINATIONS
General Certificate of Education Advanced Subsidiary Level and Advanced Level

GEOGRAPHY **9696/31**

Paper 3 Advanced Human Options **May/June 2011**

INSERT

1 hour 30 minutes

READ THESE INSTRUCTIONS FIRST

This Insert contains all the Figures referred to in the questions.

This document consists of **4** printed pages.

© UCLES 2011

www.XtremePapers.net

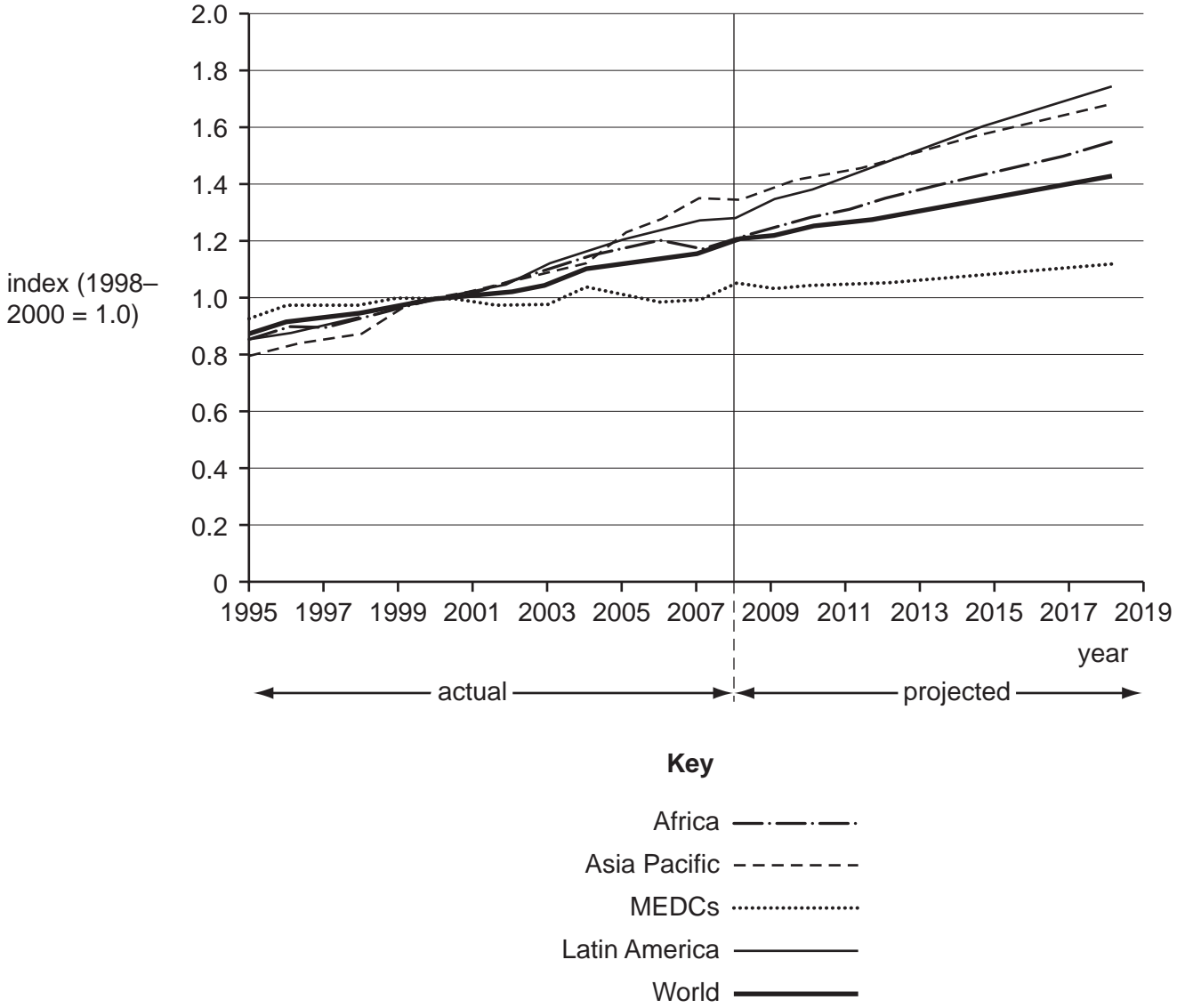

Fig. 1 for Question 1

Actual and projected trends in world food production, 1995–2018

© UCLES 2011

www.XtremePapers.net

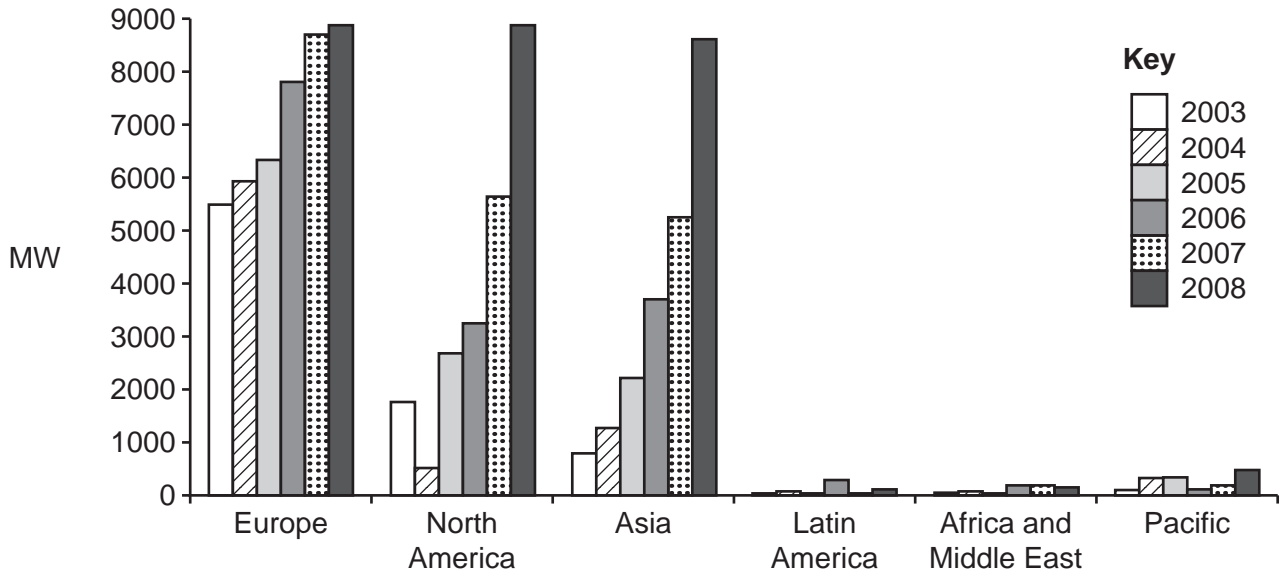

Fig. 2 for Question 3

Capacity of wind turbines installed each year by world region, 2003–2008

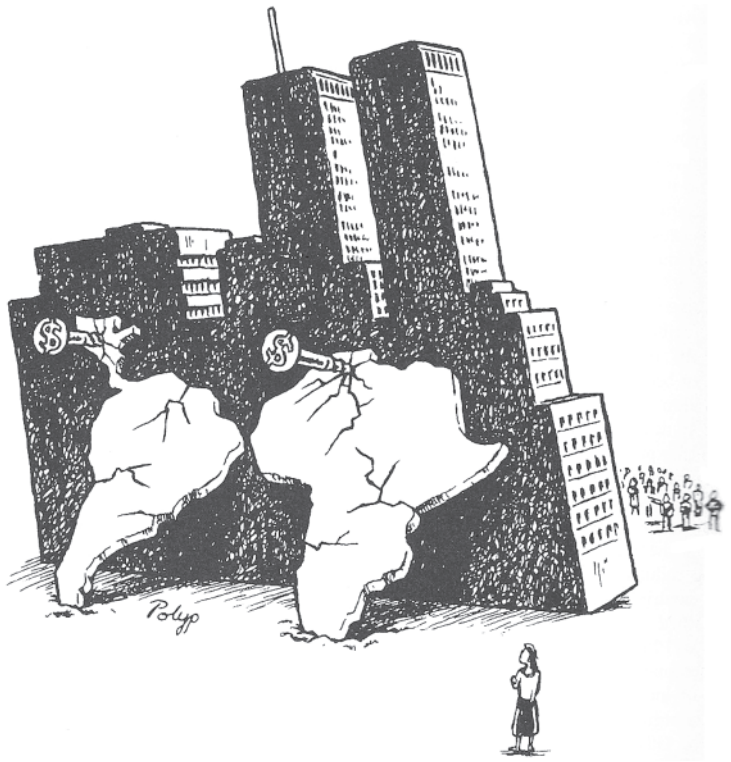

Fig. 3 for Question 5

Global interdependence as seen by one cartoonist

www.XtremePapers.net

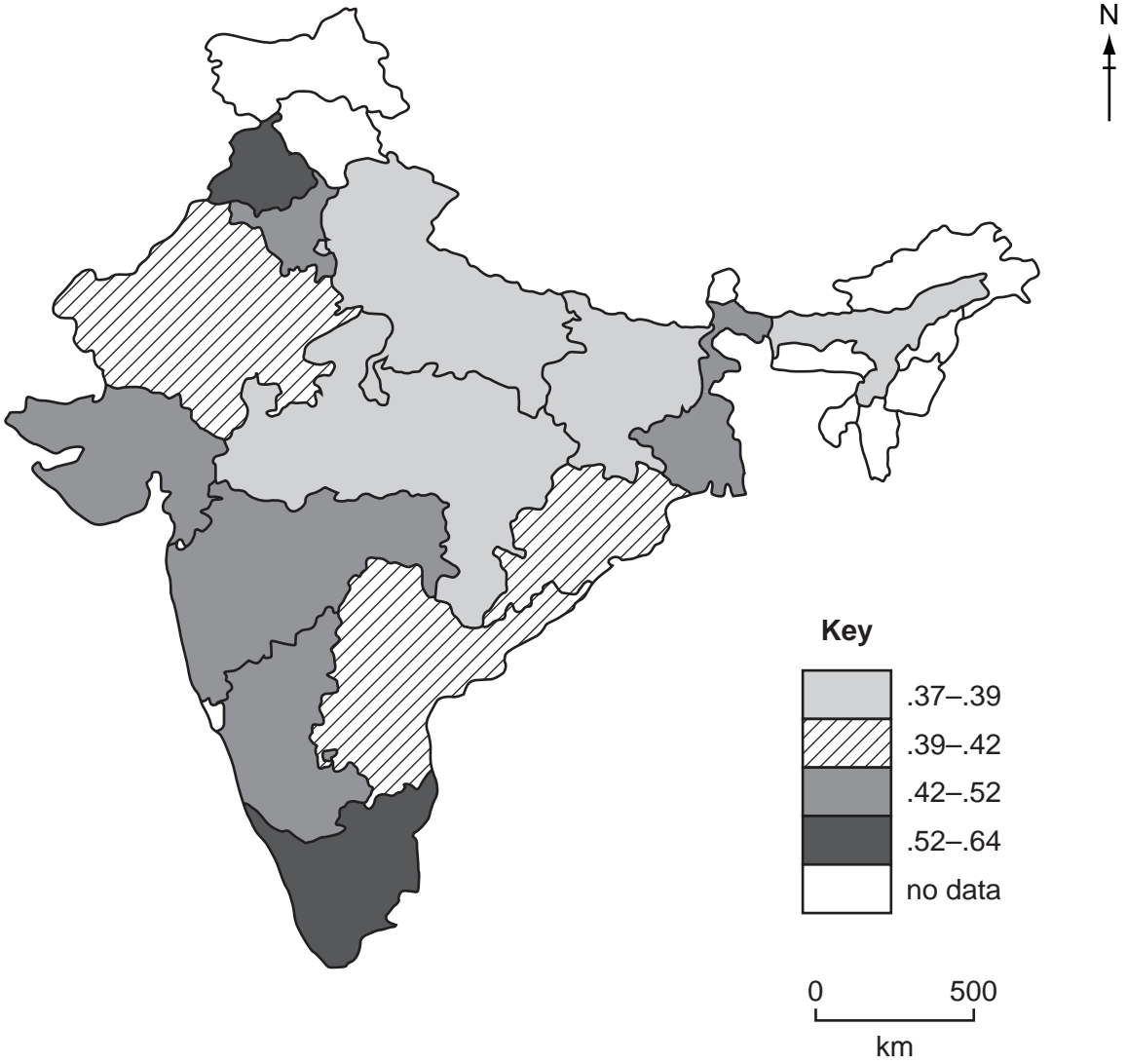

Fig. 4 for Question 8

Human Development Index (HDI) for India, 2001

Permission to reproduce items where third-party owned material protected by copyright is included has been sought and cleared where possible. Every reasonable effort has been made by the publisher (UCLES) to trace copyright holders, but if any items requiring clearance have unwittingly been included, the publisher will be pleased to make amends at the earliest possible opportunity.

University of Cambridge International Examinations is part of the Cambridge Assessment Group. Cambridge Assessment is the brand name of University of Cambridge Local Examinations Syndicate (UCLES), which is itself a department of the University of Cambridge.

© UCLES 2011

www.XtremePapers.net