UNIVERSITY OF CAMBRIDGE INTERNATIONAL EXAMINATIONS
General Certificate of Education Advanced Subsidiary Level and Advanced Level

GEOGRAPHY **9696/32**

Paper 3 Advanced Human Options **May/June 2010**

INSERT

1 hour 30 minutes

READ THESE INSTRUCTIONS FIRST

This Insert contains all the Figures referred to in the questions.

This document consists of **4** printed pages.

IB10 06_9696_32_INSERT/3RP
© UCLES 2010

UNIVERSITY of CAMBRIDGE
International Examinations

WWW.XTREMEPAPERS.NET

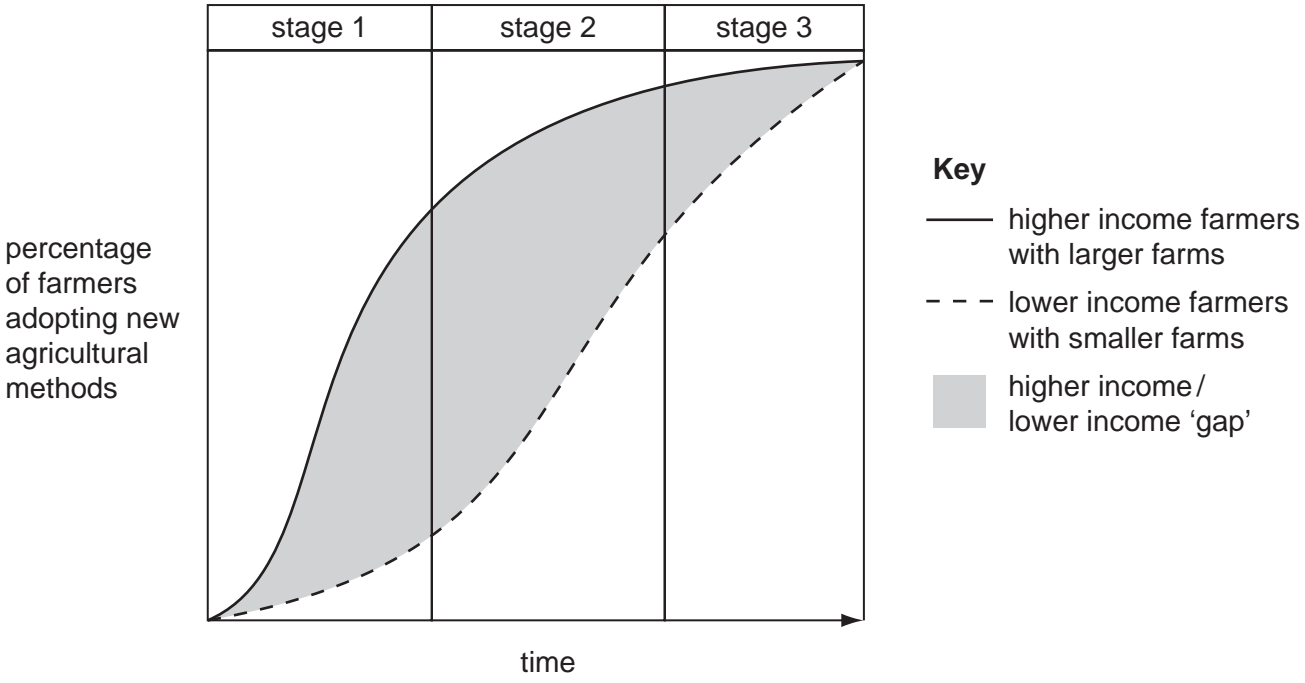

Fig. 1 for Question 1

Model linking agricultural change to inequalities between farmers

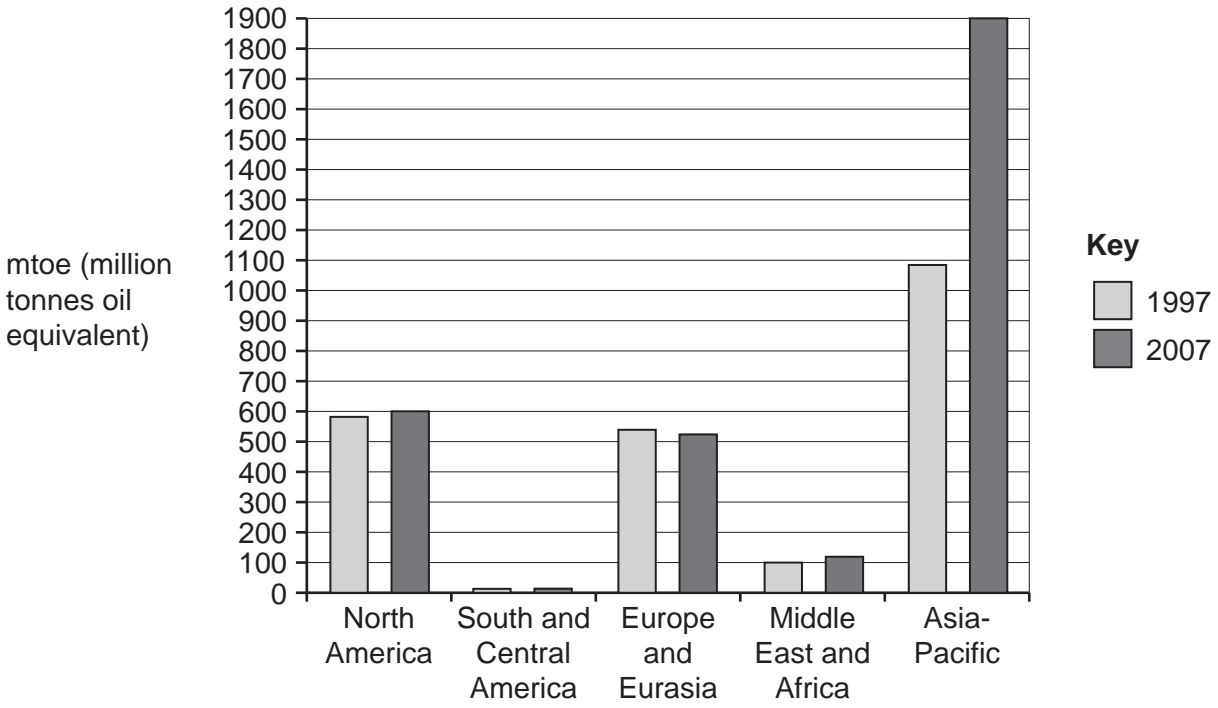

Fig. 2 for Question 3

Global consumption of coal, 1997 and 2007

© UCLES 2010

WWW.XTREMEPAPERS.NET

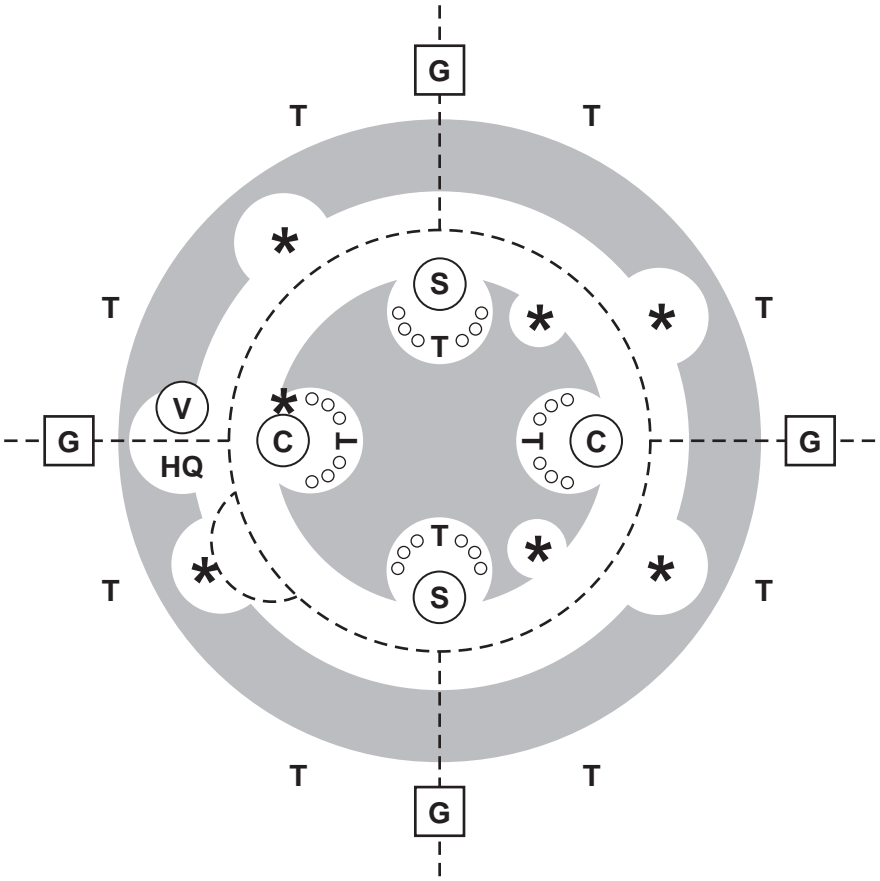

Fig. 3 for Question 6

A model for the management of national parks in the USA

Key

	backcountry or wilderness	T	wilderness trail starting point
	front country or developed corridor	HQ	park headquarters
	surfaced road	C	campsite
*	car park with information point	S	services
G	gateway settlement	V	visitor centre
	marked trail		

WWW.XTREMEPAPERS.NET

Fig. 4 for Question 7

Human Poverty Index*, by country, 2008

* The Human Poverty Index (HPI) comprises a number of indicators of basic deprivation: low life expectancy, lack of basic education and lack of access to resources.

Key

- low human poverty
- medium human poverty
- high human poverty
- not ranked

Permission to reproduce items where third-party owned material protected by copyright is included has been sought and cleared where possible. Every reasonable effort has been made by the publisher (UCLES) to trace copyright holders, but if any items requiring clearance have unwittingly been included, the publisher will be pleased to make amends at the earliest possible opportunity.

University of Cambridge International Examinations is part of the Cambridge Assessment Group. Cambridge Assessment is the brand name of University of Cambridge Local Examinations Syndicate (UCLES), which is itself a department of the University of Cambridge.

© UCLES 2010

WWW.XTREMEPAPERS.NET